Counting Animals (A)

Count the number of animals in each group.

____

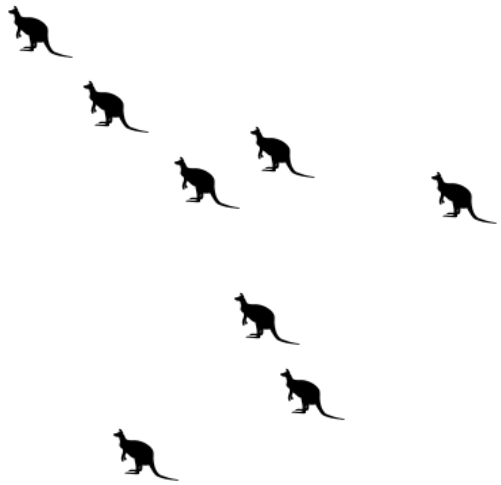

____

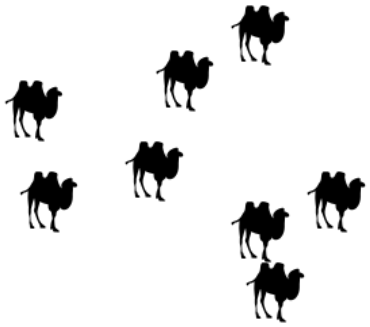

____

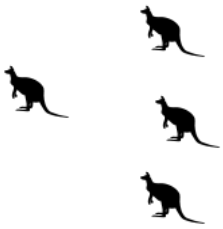

____

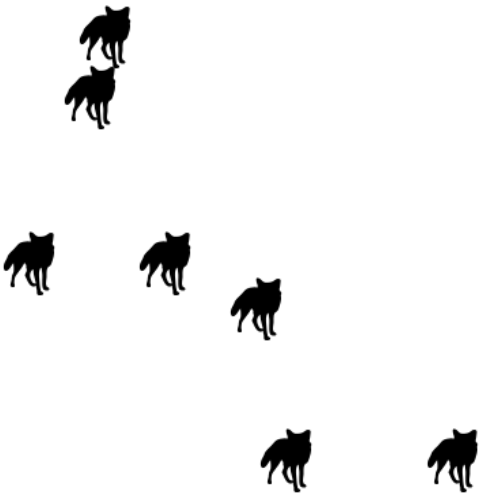

Counting Animals (A) Answers

Count the number of animals in each group.

8

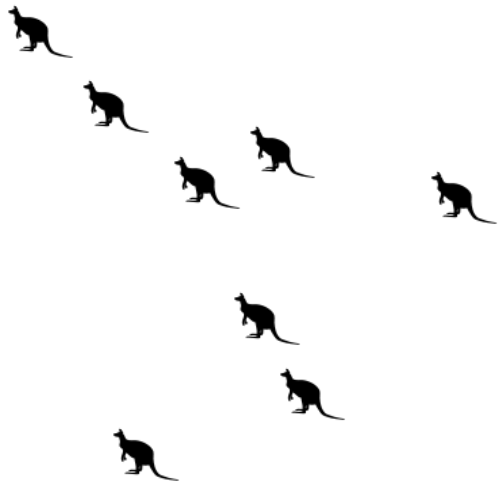

8

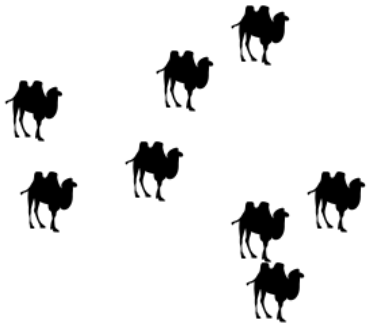

4

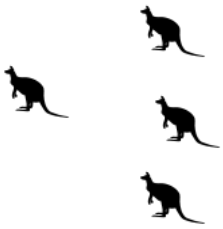

7

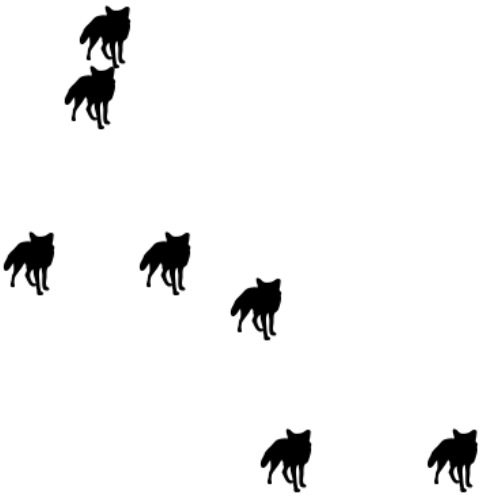