Counting by 7's (B)

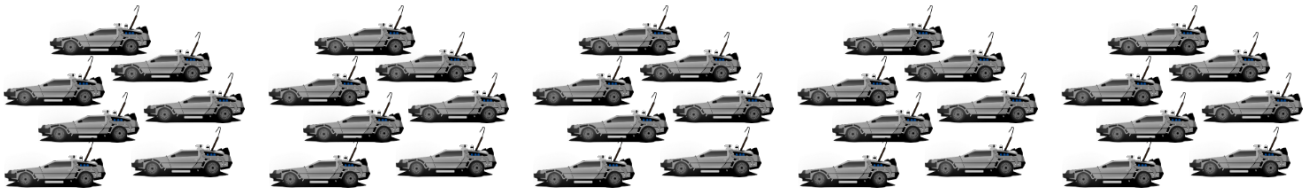

Fill in the blanks.

7 ___ 21 ___ ___

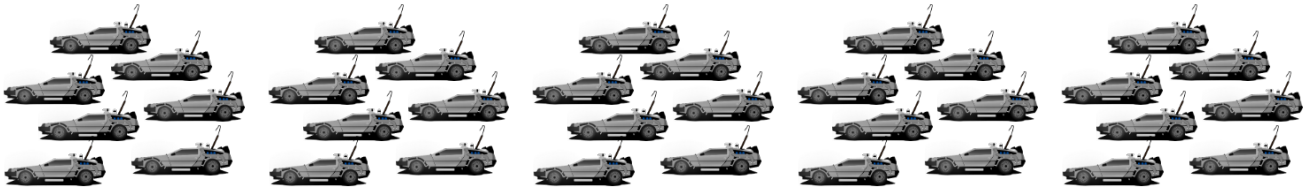

___ ___ ___ ___ ___

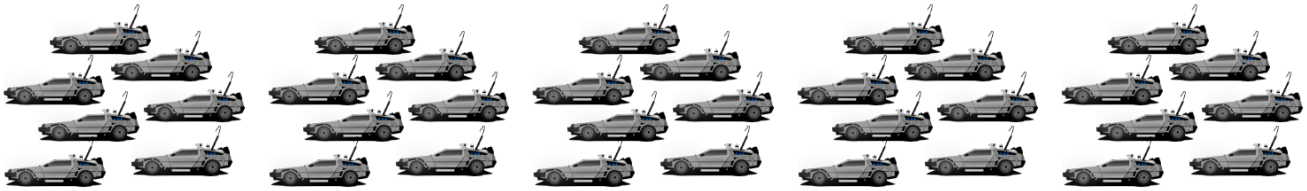

___ ___ ___ ___ 105

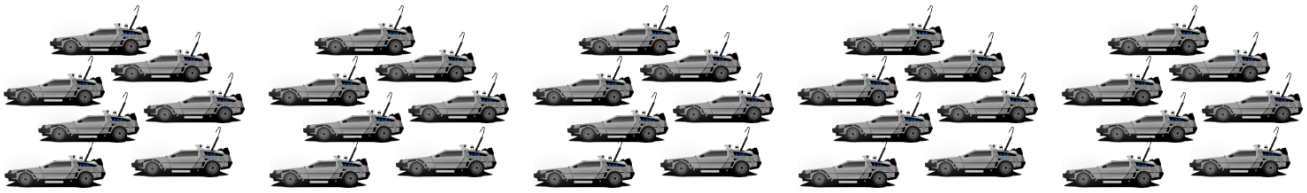

___ ___ ___ 133 ___

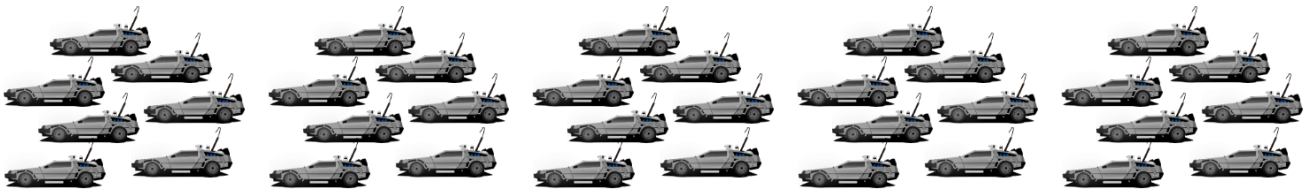

___ ___ ___ ___ 175

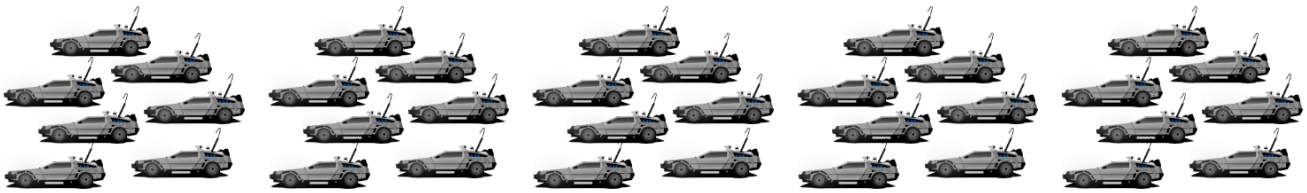

___ ___ ___ 203 ___

Images from Openclipart.org