Counting by 7's (D)

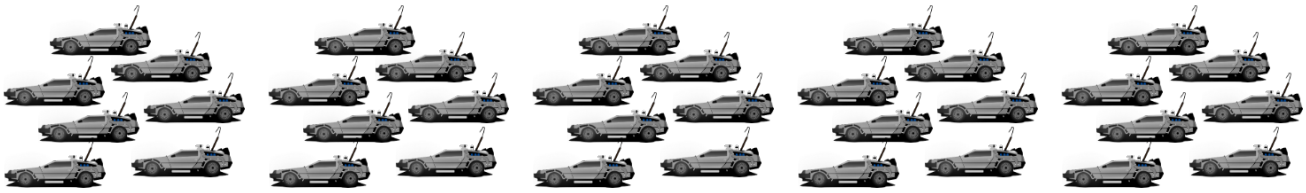

Fill in the blanks.

7 ___ ___ ___ ___

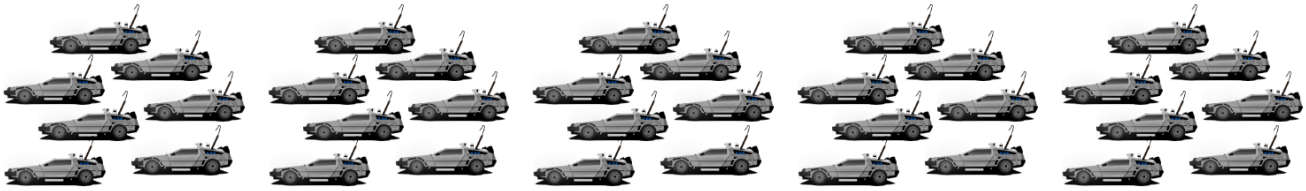

___ ___ 56 ___ 70

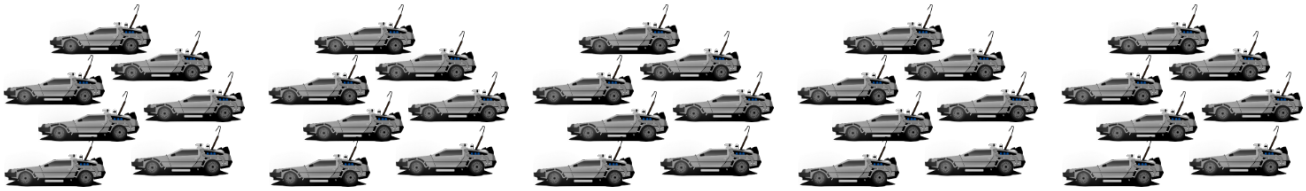

___ ___ ___ ___ 105

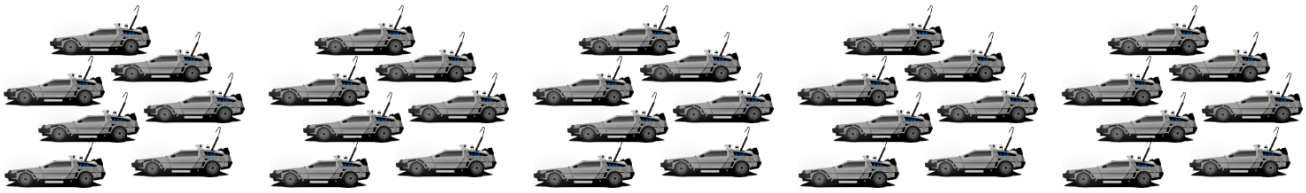

___ ___ ___ ___ ___

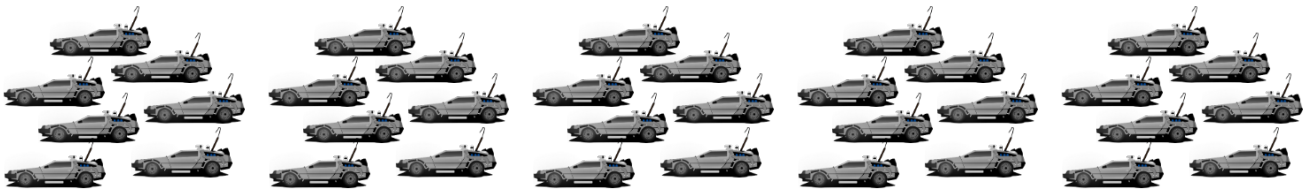

___ ___ ___ ___ ___

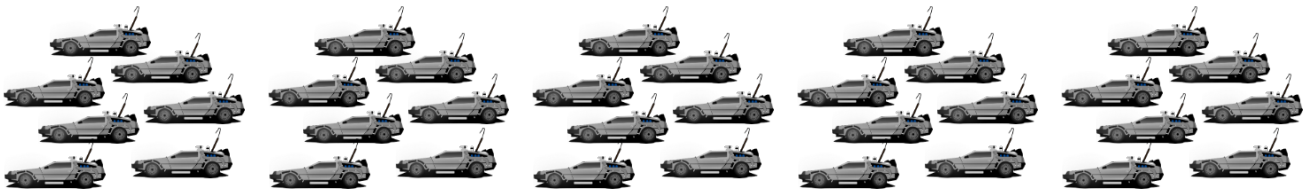

___ ___ ___ ___ ___

Images from Openclipart.org

Counting by 7's (D) Answers

Fill in the blanks.

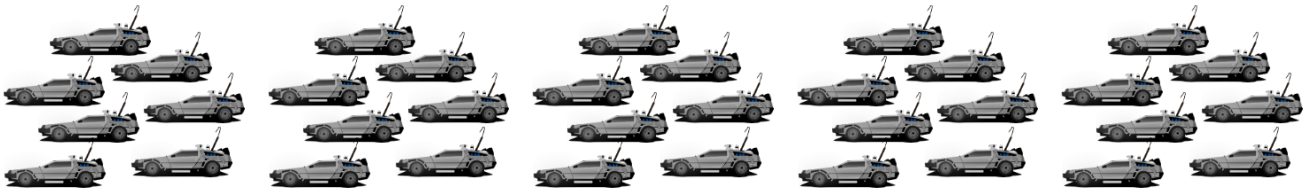

7 14 21 28 35

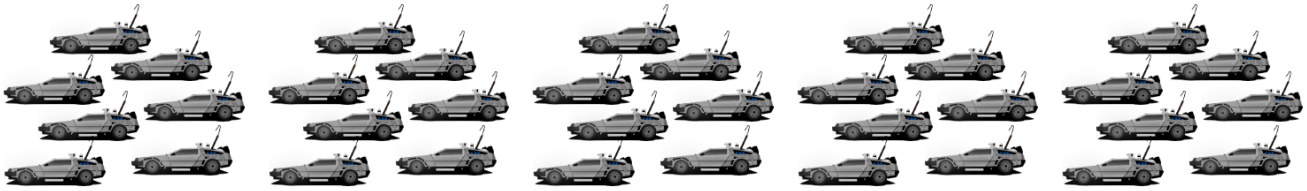

42 49 56 63 70

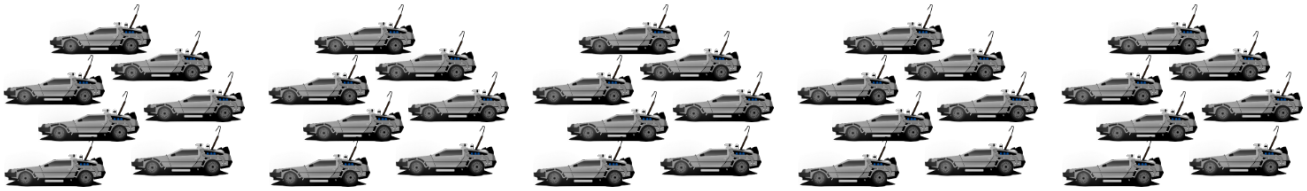

77 84 91 98 105

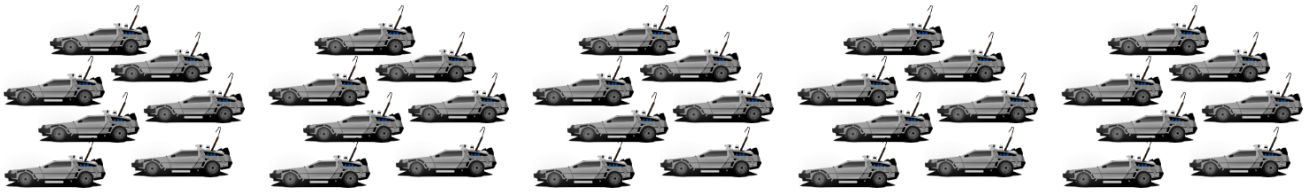

112 119 126 133 140

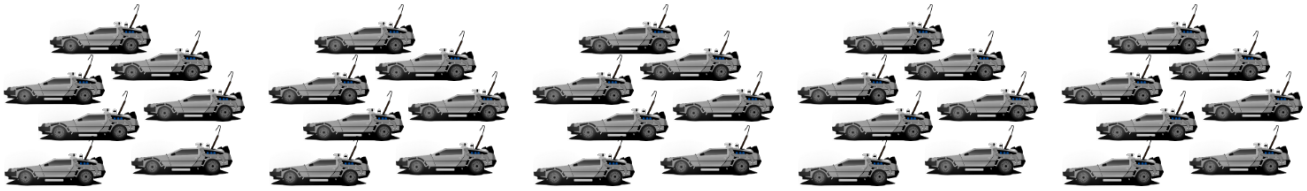

147 154 161 168 175

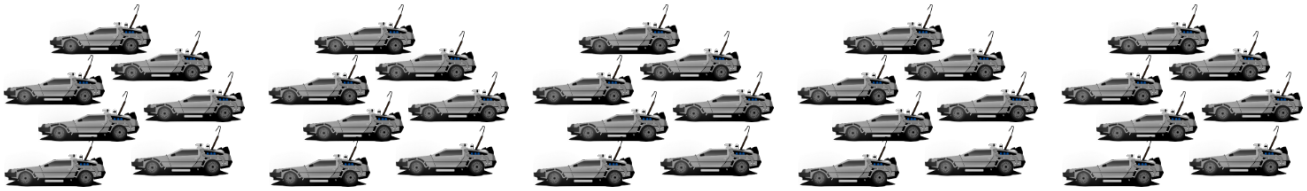

182 189 196 203 210

Images from Openclipart.org