Counting by 7's (E)

Fill in the blanks.

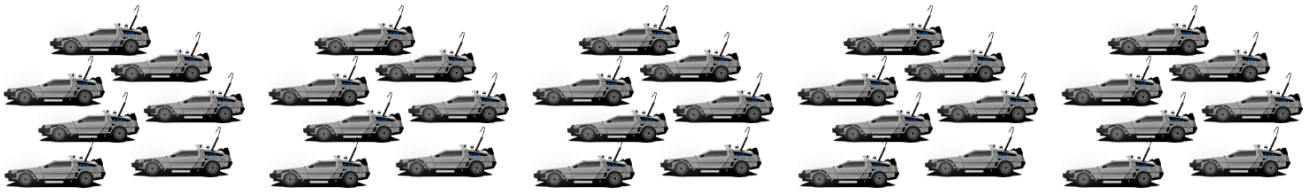

7 ___ ___ ___ ___

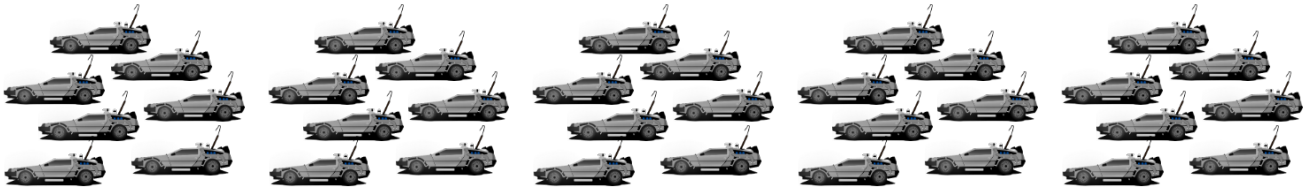

___ ___ ___ 63 70

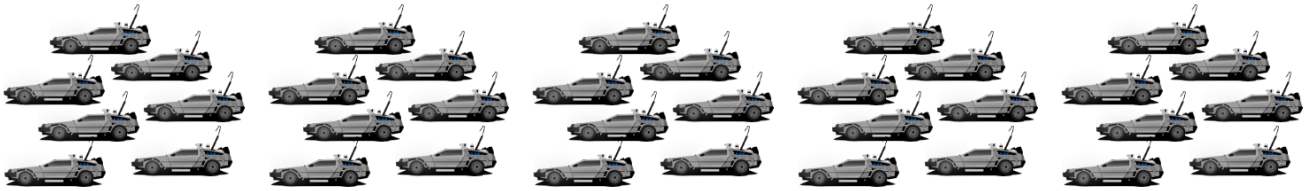

77 ___ 91 ___ 105

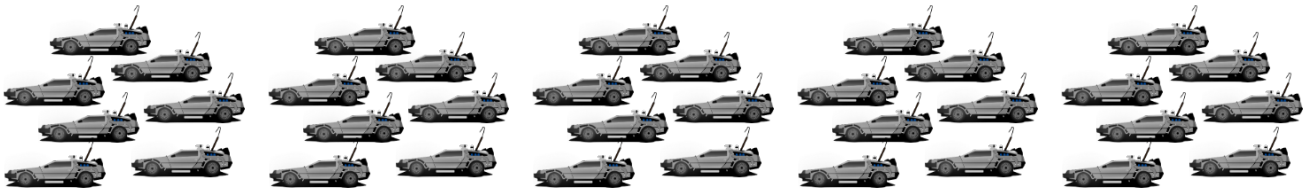

___ ___ ___ ___ 140

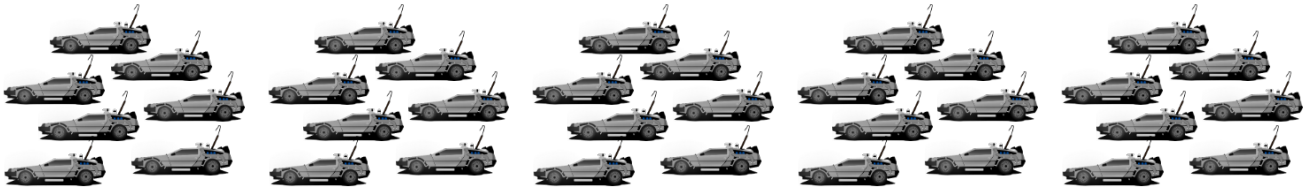

147 ___ 161 ___ 175

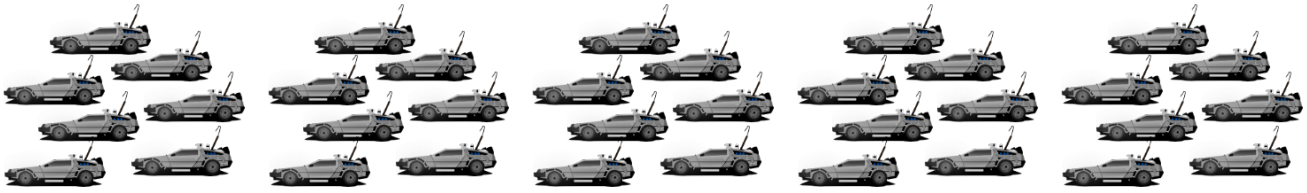

___ 189 ___ ___ ___

Images from Openclipart.org