Counting by 7's (F)

Fill in the blanks.

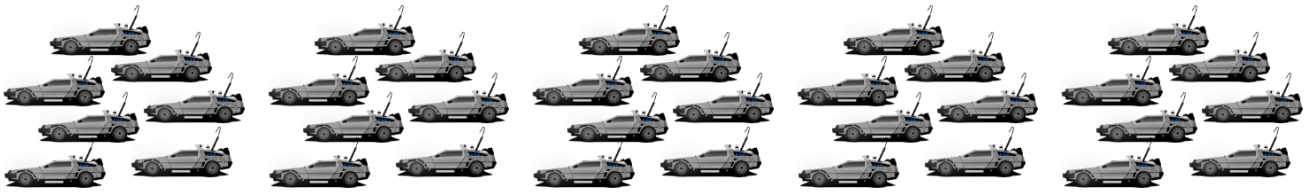

7 14 ___ ___ ___

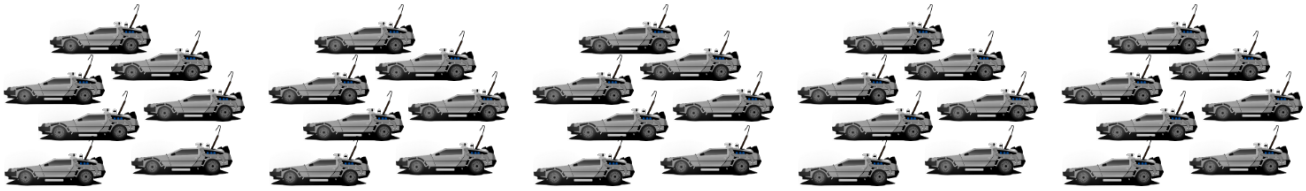

___ ___ ___ ___ ___

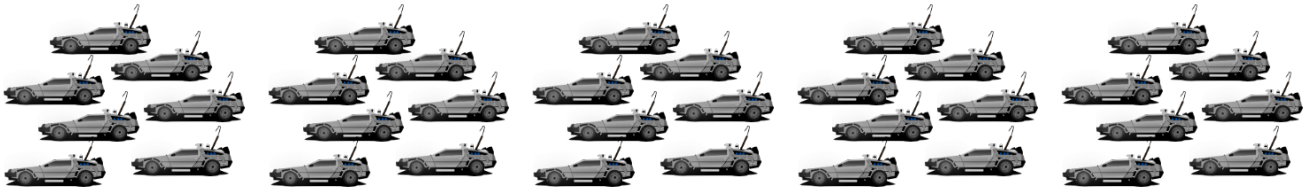

77 ___ ___ ___ ___

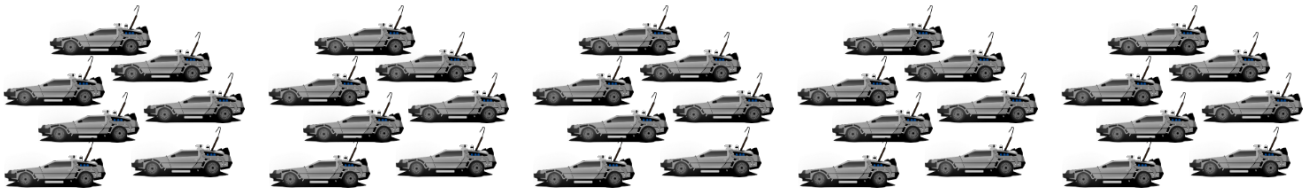

___ ___ ___ ___ ___

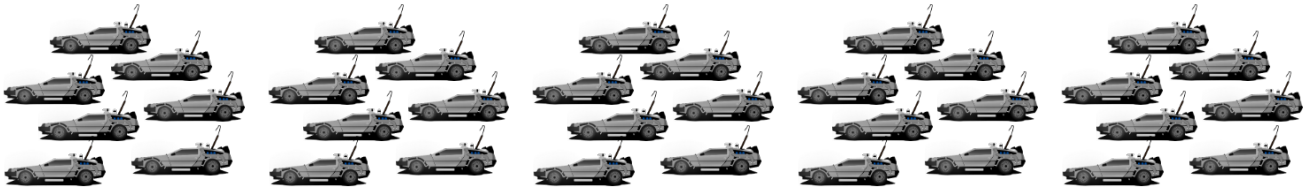

___ ___ ___ 168 ___

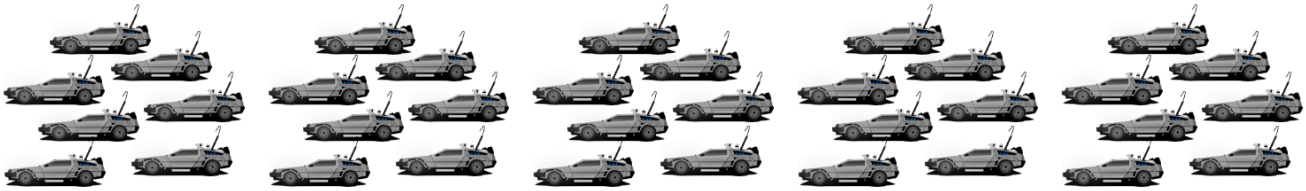

182 ___ ___ 203 ___

Images from Openclipart.org