Counting by 7's (H)

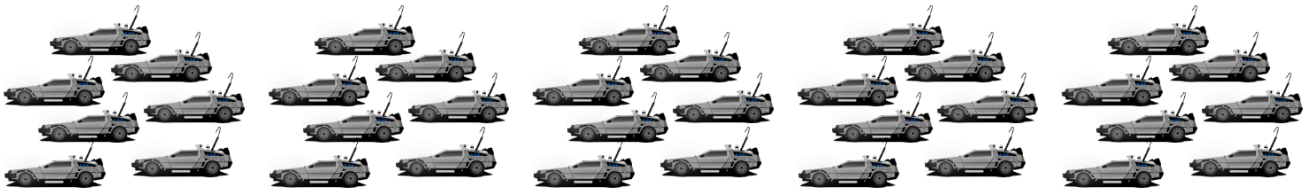

Fill in the blanks.

7 ___

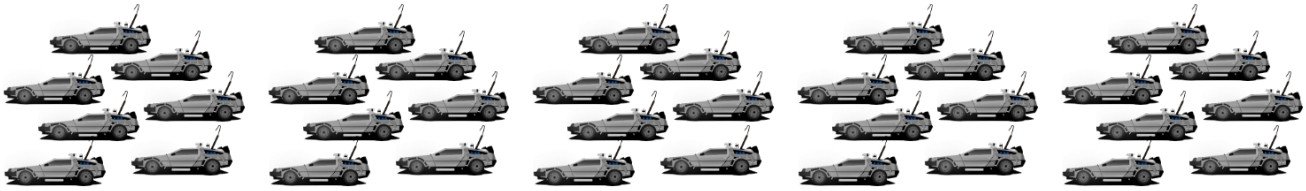

21 ___ 35

___ ___ 56 ___ ___

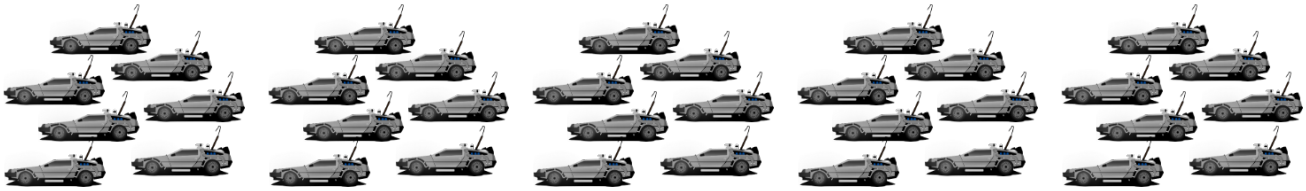

___ ___ 91 ___ ___

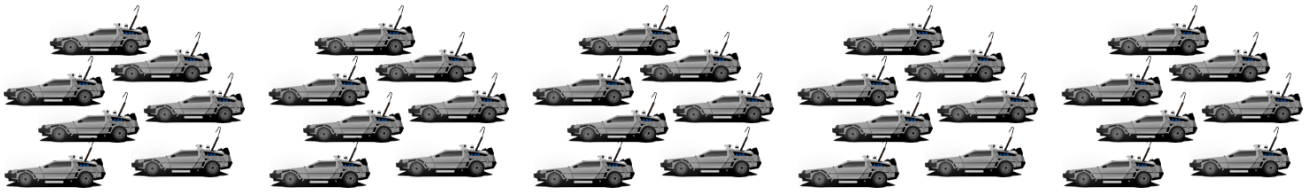

112 ___ ___ ___ ___

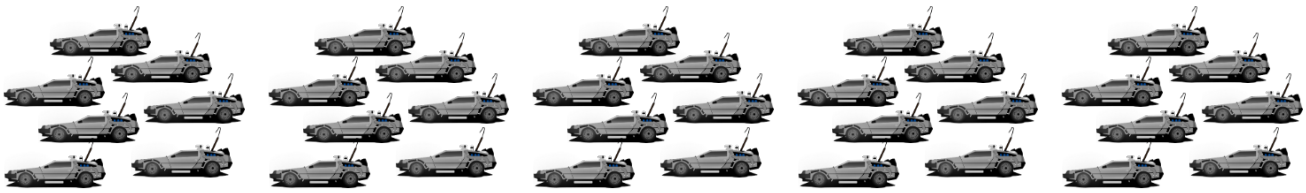

___ ___ ___ 168 ___

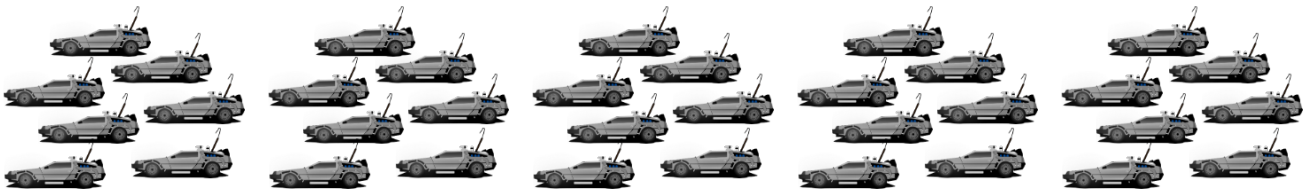

___ ___ ___ ___ ___

Images from Openclipart.org