Counting by 7's (J)

Fill in the blanks.

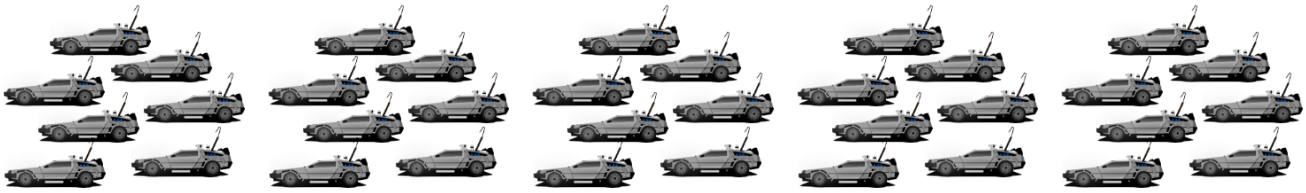

7 14 ___ ___ ___

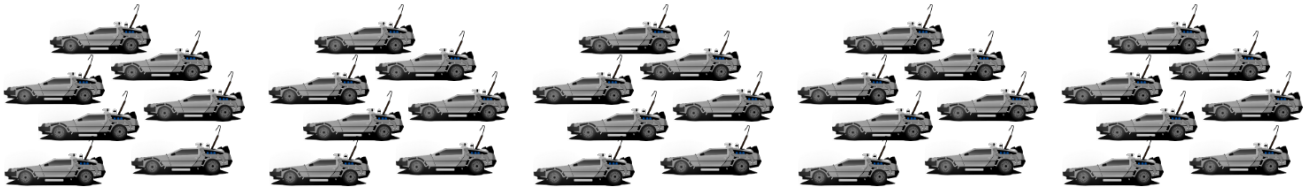

42 ___ ___ ___ 70

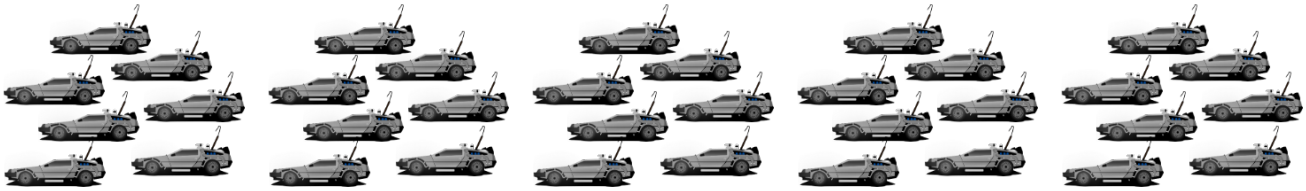

___ ___ ___ ___ ___

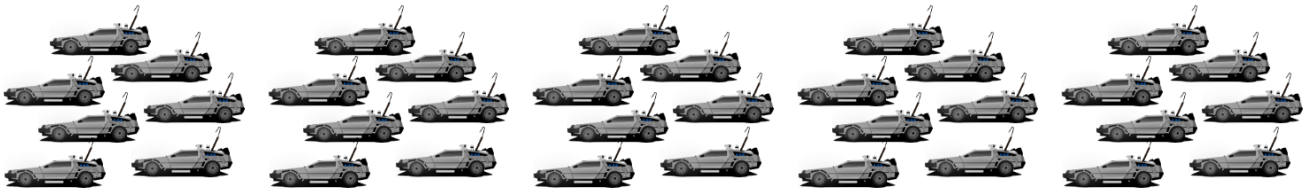

___ ___ ___ 133 ___

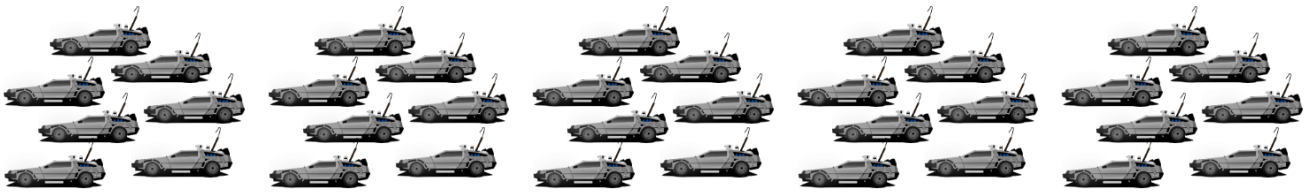

___ ___ ___ ___ ___

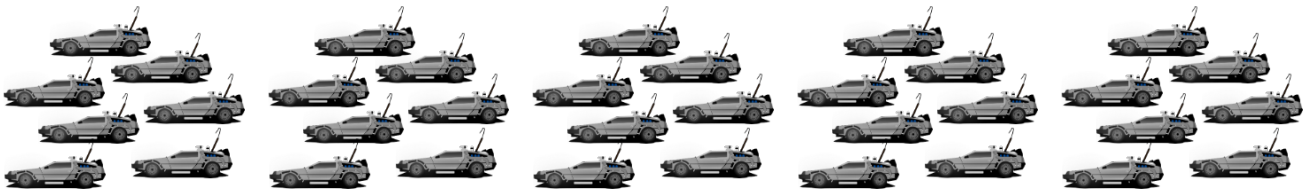

___ ___ ___ ___ ___

Images from Openclipart.org