Counting by 11's (D)

Fill in the blanks.

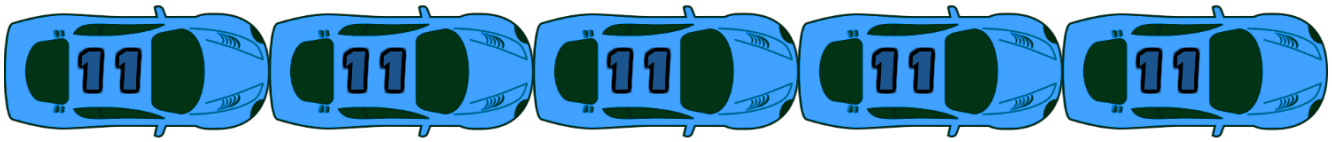

11 ___ ___ ___ ___

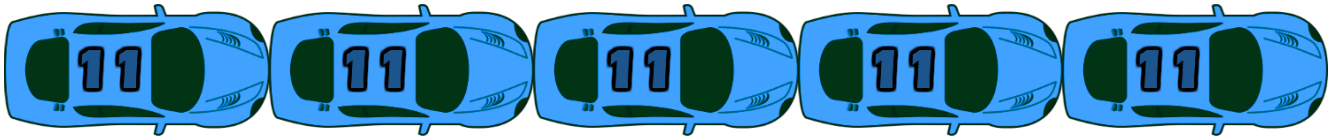

___ 77 ___ ___ ___

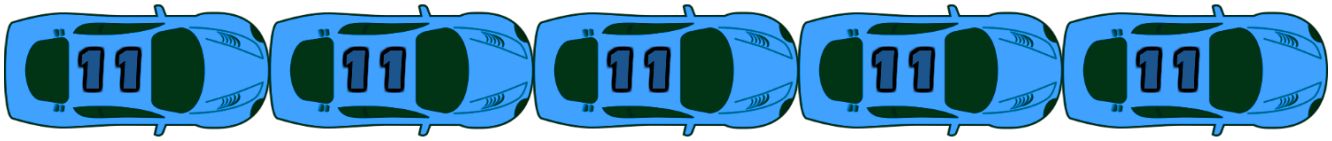

121 ___ ___ ___ ___

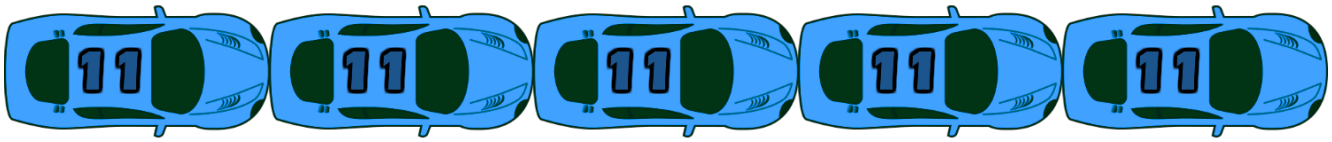

176 187 ___ ___ 220

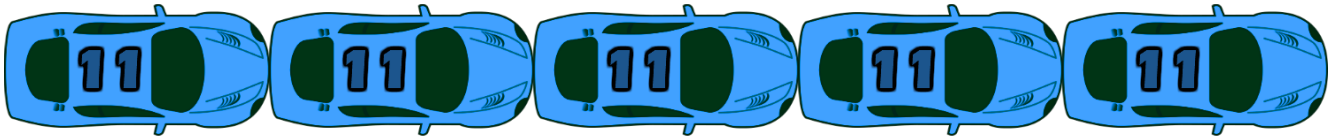

___ ___ ___ ___ ___

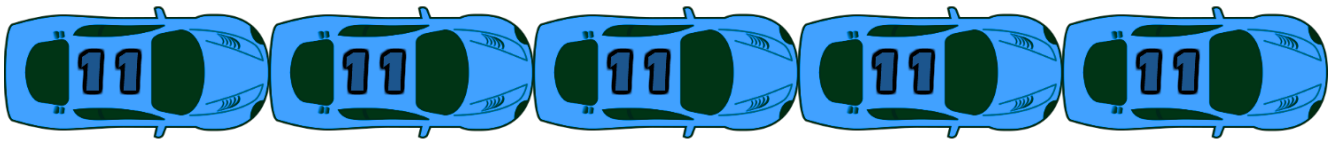

286 ___ ___ ___ ___

Images from Openclipart.org