Counting by 11's (F)

Fill in the blanks.

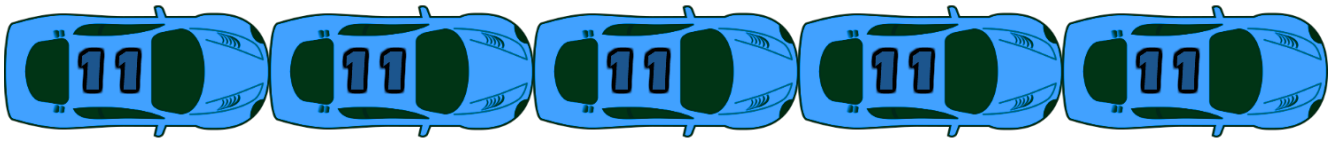

11 ___ ___ ___ ___

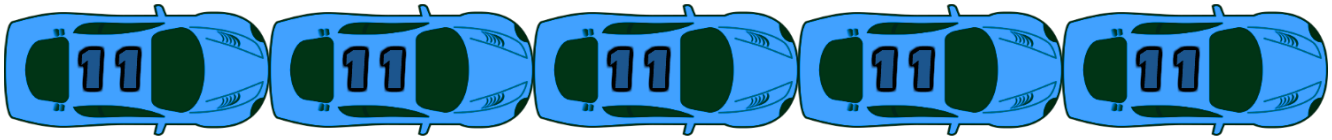

___ 77 ___ 99 110

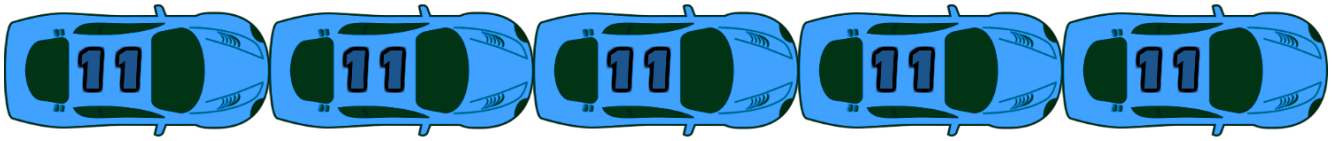

121 132 ____ ____ ____

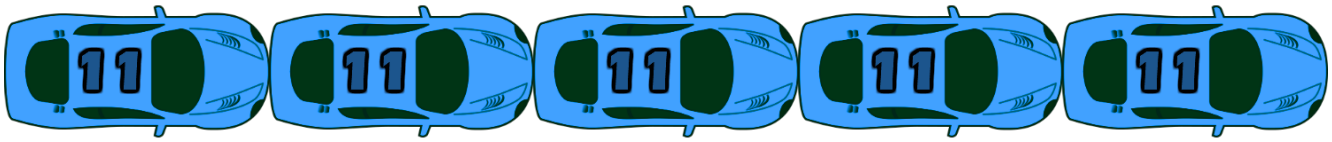

176 187 198 ____ ____

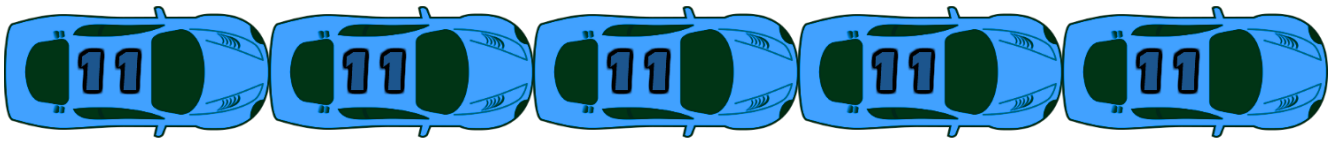

____ 242 ____ ____ ____

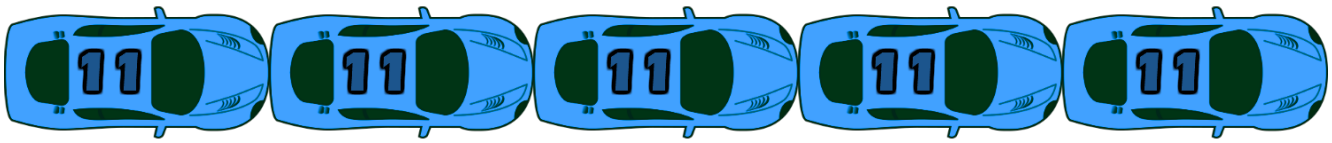

____ 297 ____ ____ ____

Images from Openclipart.org

Counting by 11's (F) Answers

Fill in the blanks.

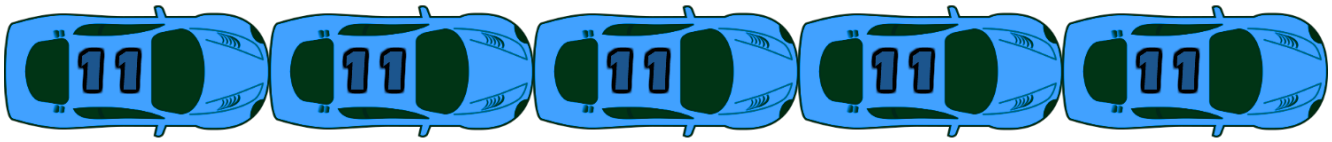

11 22 33 44 55

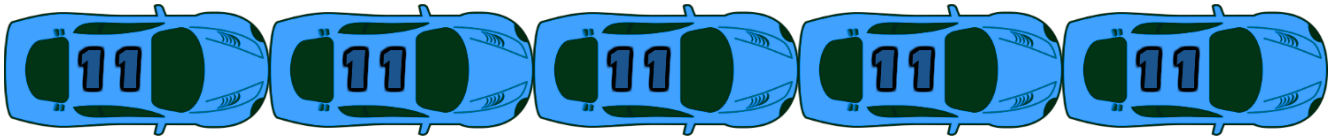

66 77 88 99 110

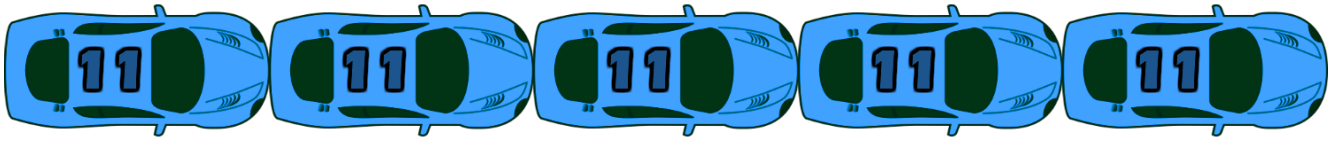

121 132 143 154 165

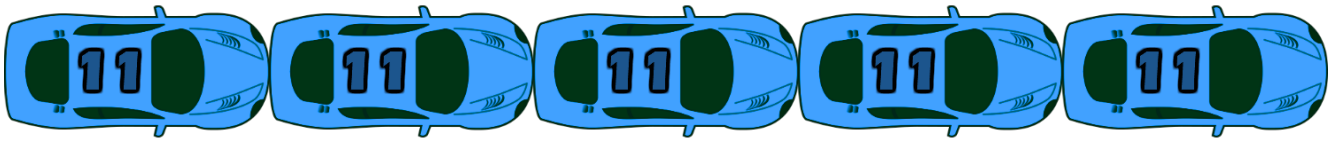

176 187 198 209 220

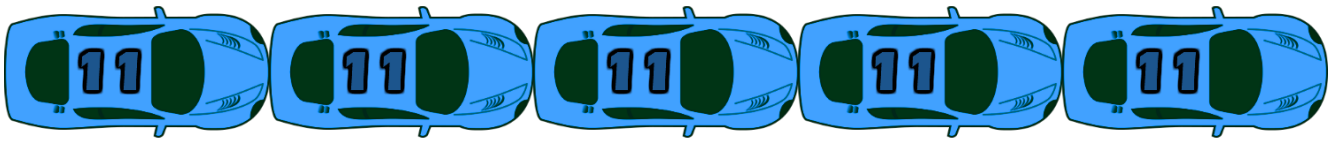

231 242 253 264 275

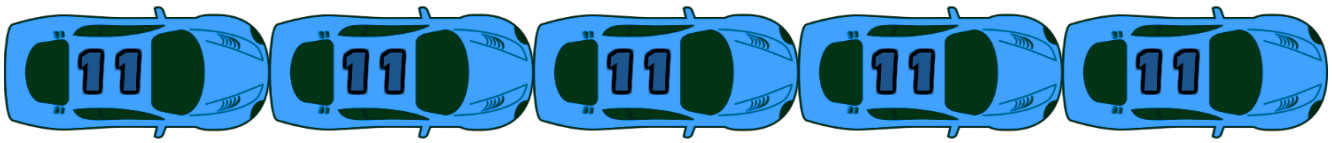

286 297 308 319 330

Images from Openclipart.org