Counting by 11's (H)

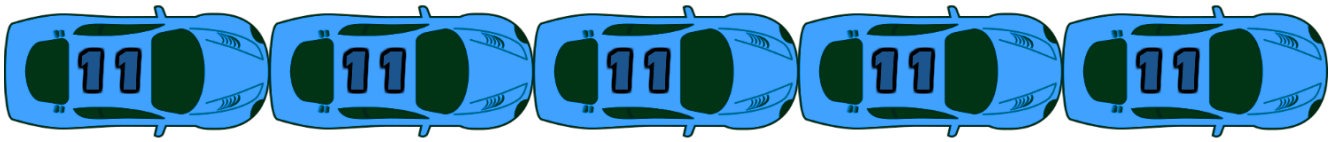

Fill in the blanks.

11 ___ ___ ___ ___

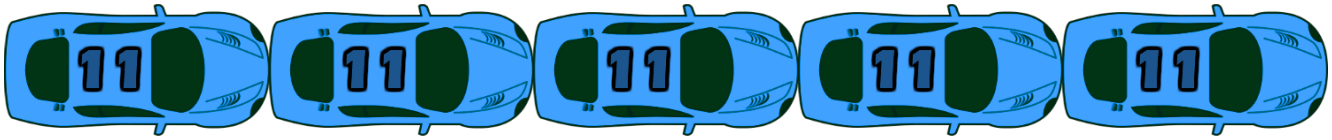

66 ___ ___ ___ ___

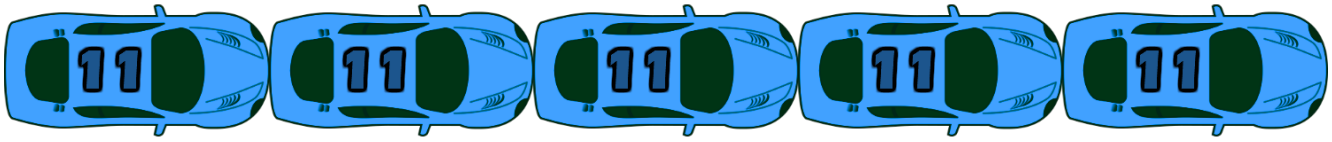

___ 132 ___ ___ ___

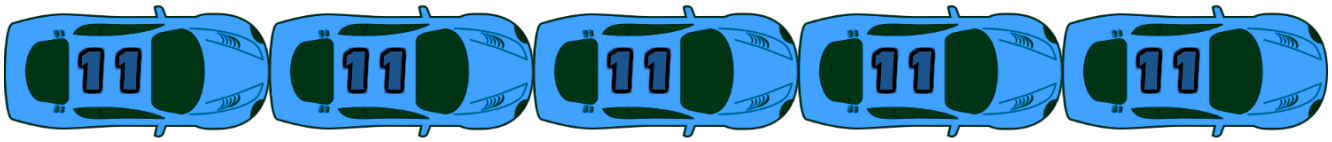

___ ___ ___ ___ ___

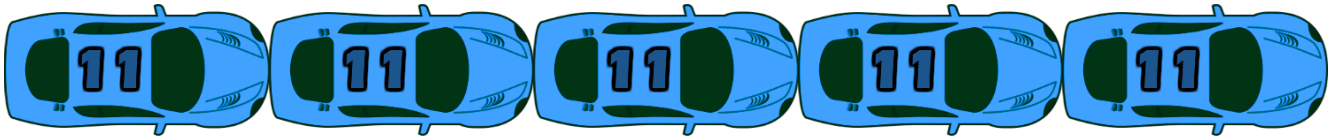

___ ___ ___ ___ ___

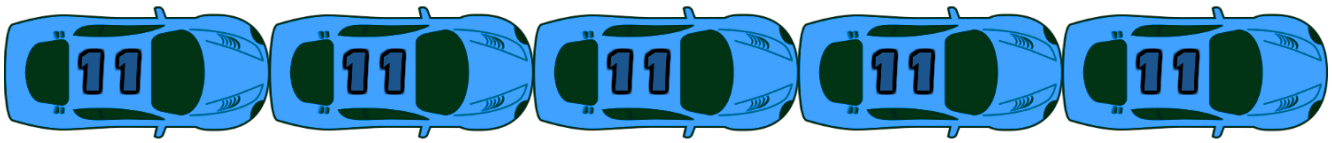

___ ___ ___ ___ ___

Images from Openclipart.org

Counting by 11's (H) Answers

Fill in the blanks.

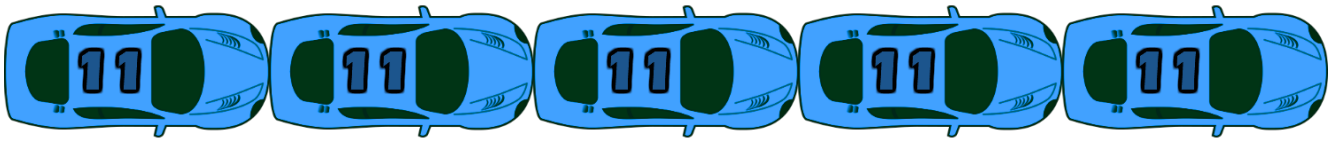

11 22 33 44 55

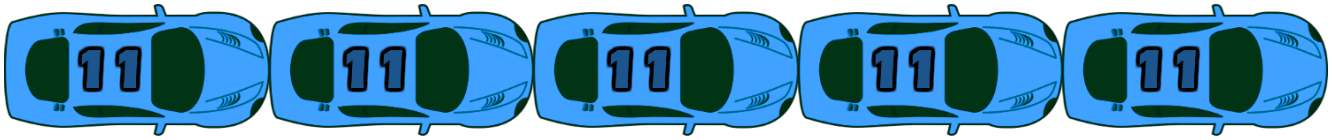

66 77 88 99 110

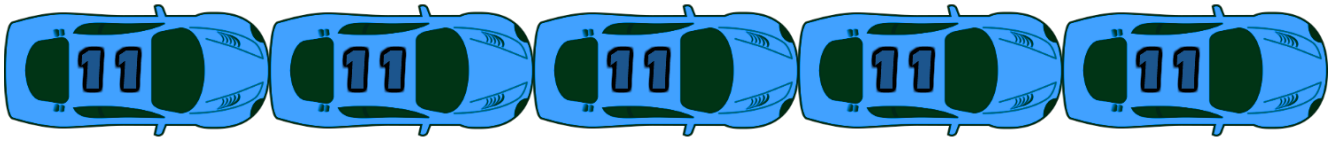

121 132 143 154 165

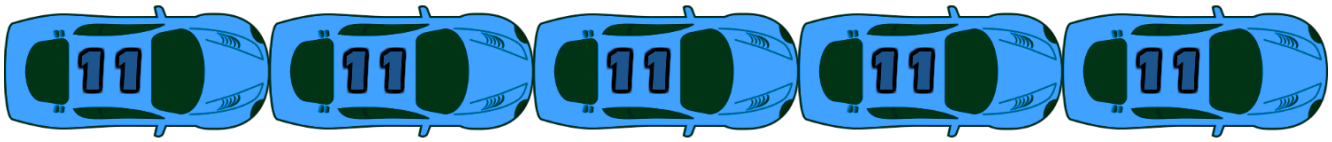

176 187 198 209 220

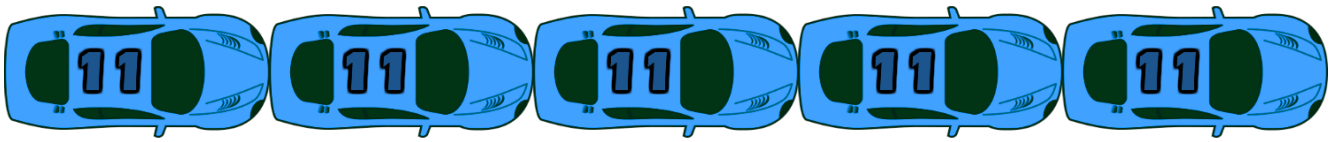

231 242 253 264 275

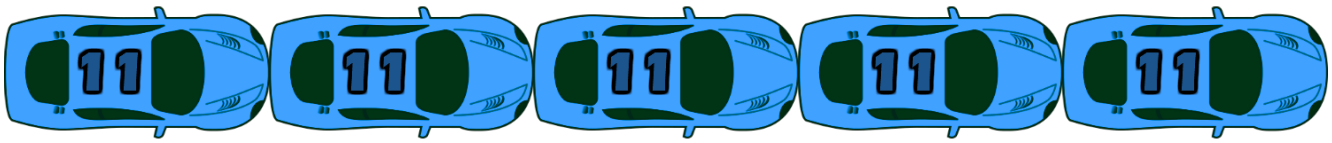

286 297 308 319 330

Images from Openclipart.org