Counting by 11's (H)

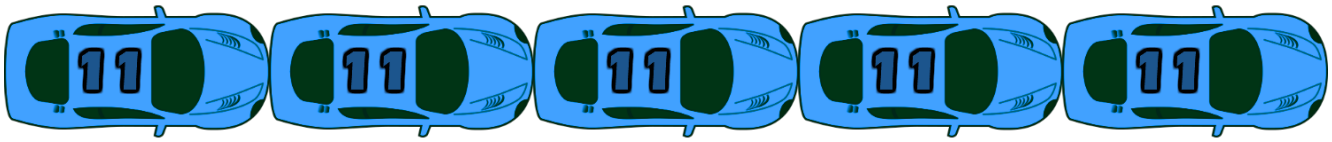

Fill in the blanks.

11 ___ ___ ___ ___

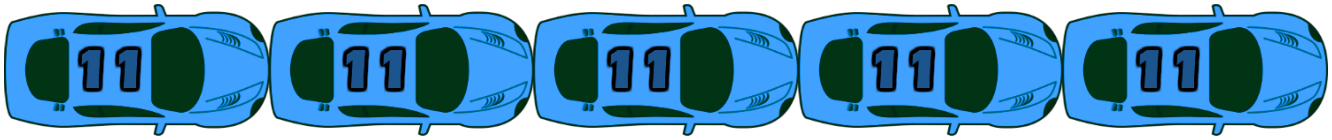

66 ___ ___ ___ ___

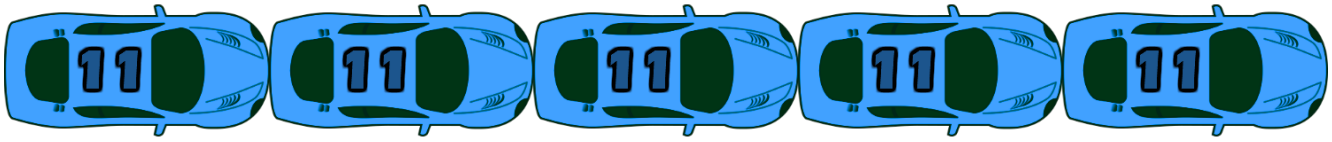

___ 132 ___ ___ ___

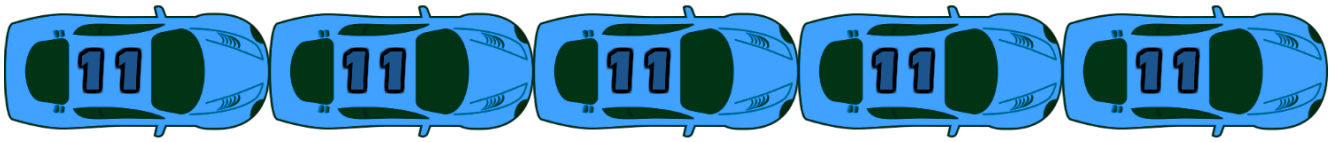

___ ___ ___ ___ ___

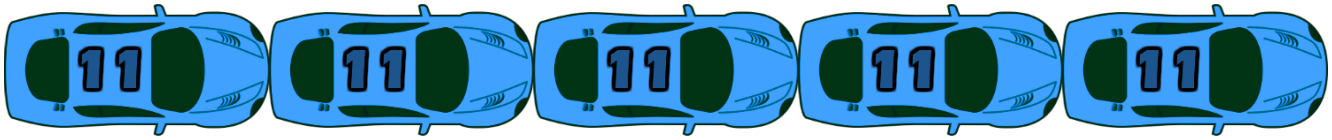

___ ___ ___ ___ ___

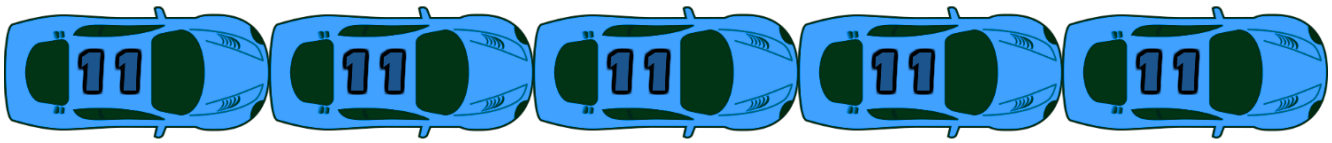

___ ___ ___ ___ ___

Images from Openclipart.org