Counting by 11's (A)

Fill in the blanks.

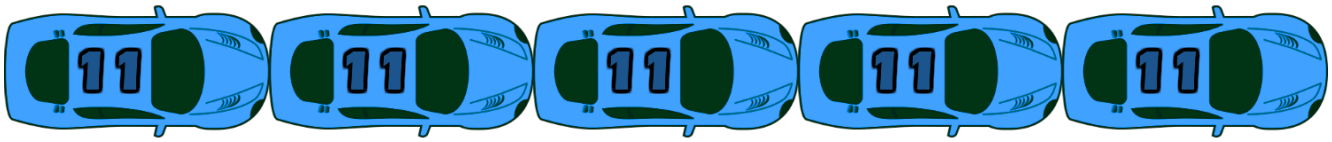

11 22 ___ ___ ___

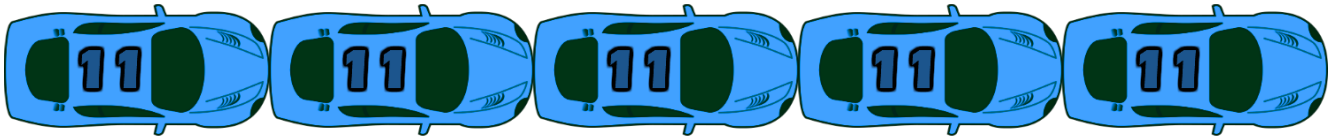

___ 77 ___ ___ ___

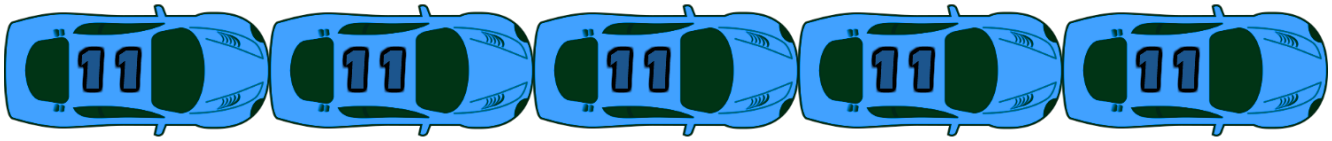

121 ___ ___ ___ ___

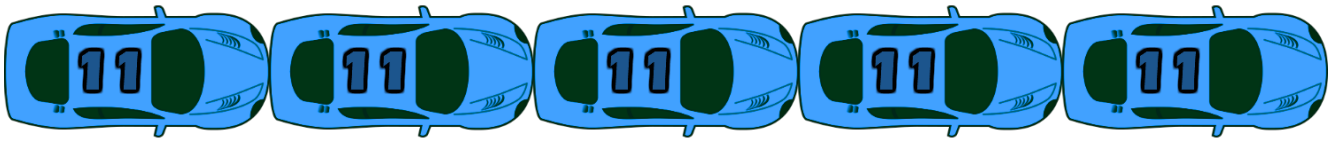

___ 187 ___ ___ ___

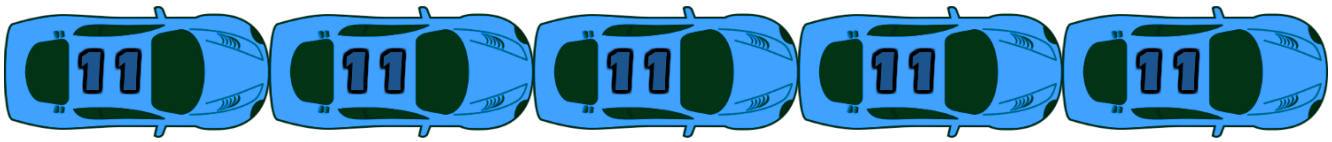

___ ___ ___ 264 ___

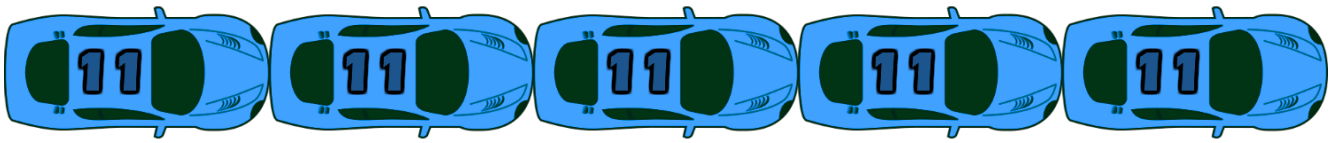

___ 297 ___ ___ ___

Images from Openclipart.org

Counting by 11's (A) Answers

Fill in the blanks.

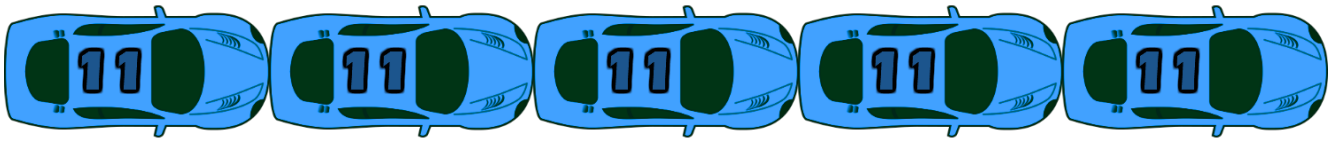

11 22 33 44 55

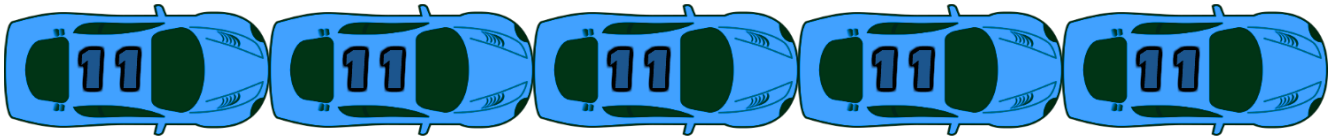

66 77 88 99 110

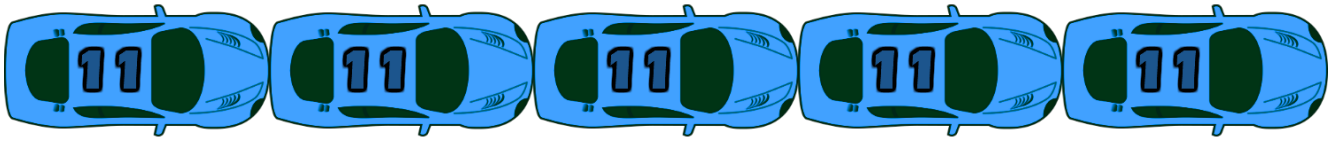

121 132 143 154 165

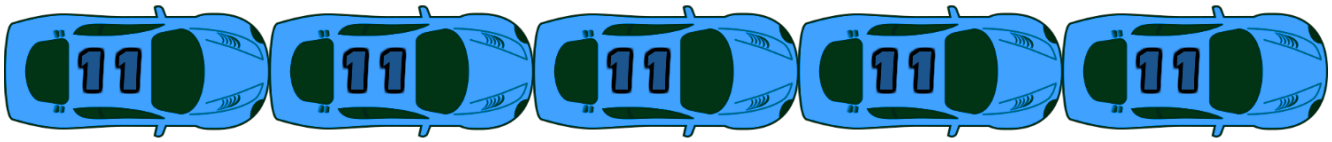

176 187 198 209 220

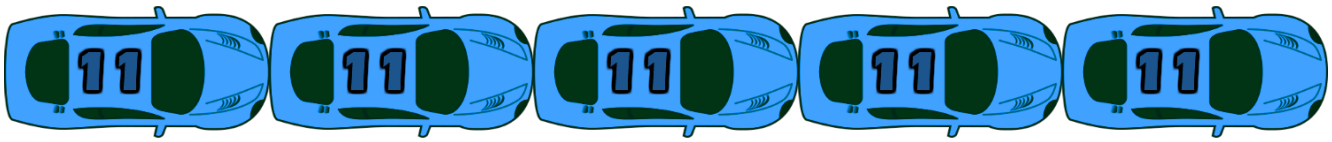

231 242 253 264 275

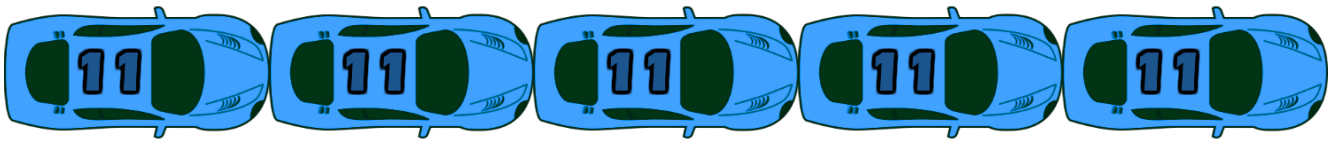

286 297 308 319 330

Images from Openclipart.org

Counting by 11's (B)

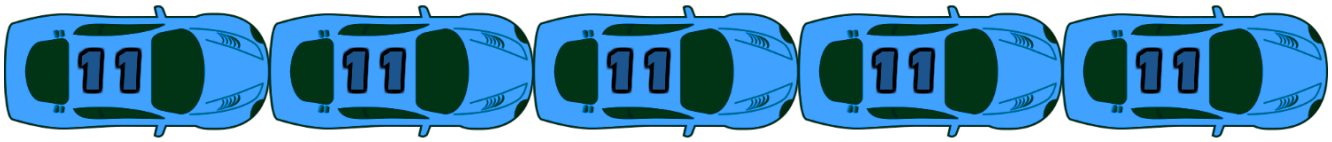

Fill in the blanks.

11 ___ ___ ___ ___

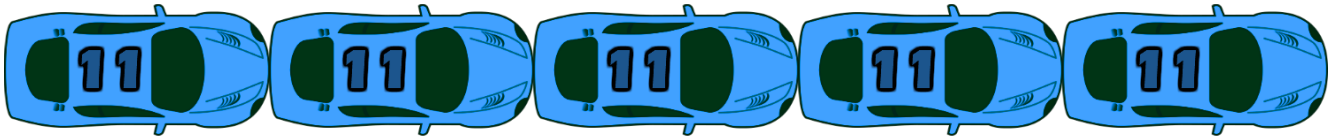

___ ___ ___ ___ ___

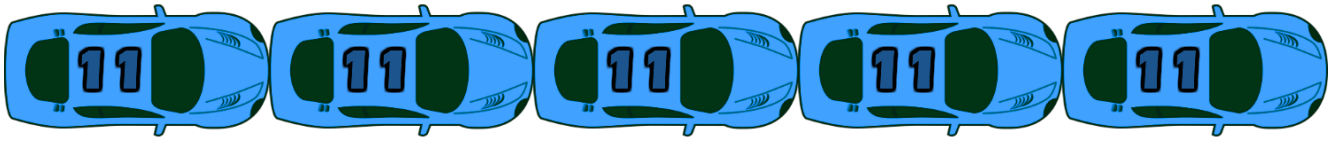

___ ___ ___ ___ ___

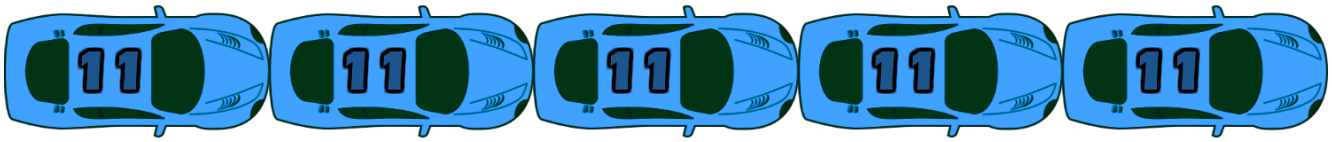

___ ___ ___ ___ ___

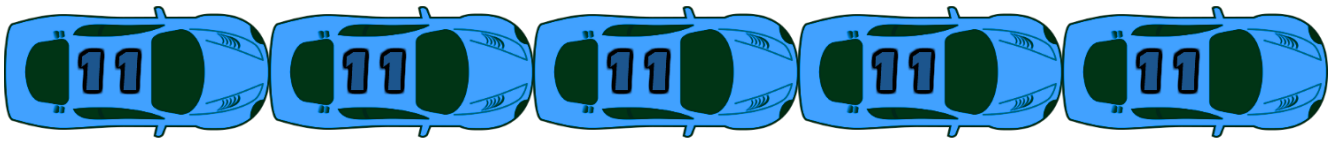

___ ___ ___ ___ ___

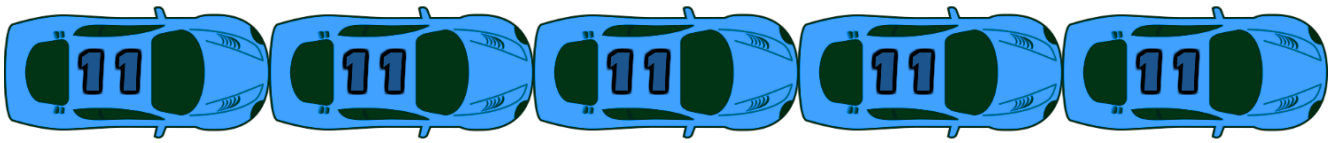

___ ___ 308 ___ ___

Images from Openclipart.org

Counting by 11's (B) Answers

Fill in the blanks.

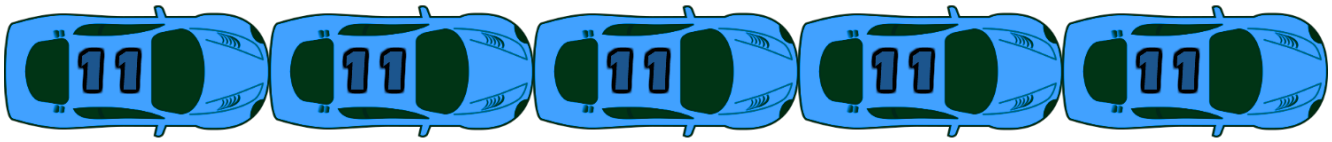

11 22 33 44 55

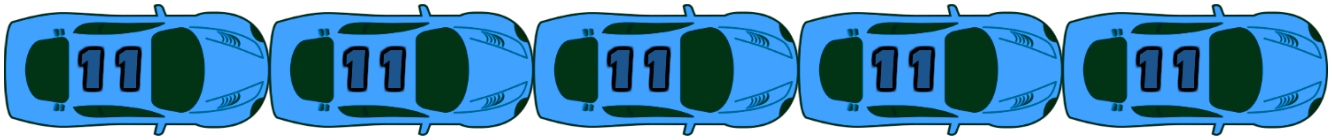

66 77 88 99 110

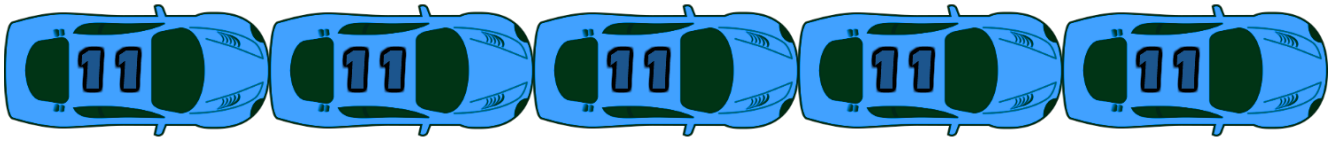

121 132 143 154 165

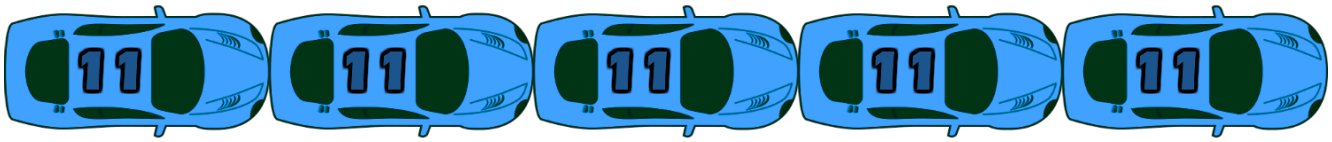

176 187 198 209 220

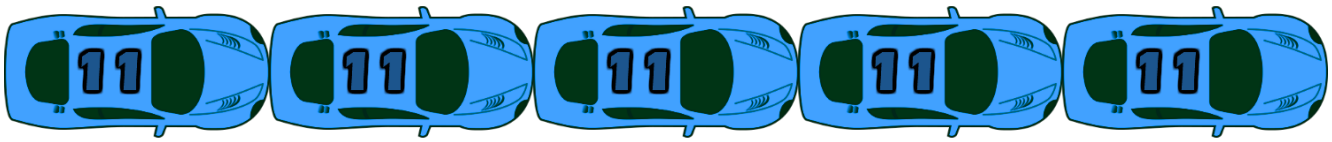

231 242 253 264 275

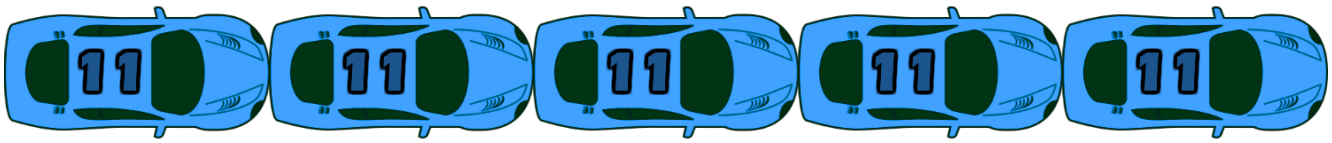

286 297 308 319 330

Images from Openclipart.org

Counting by 11's (C)

Fill in the blanks.

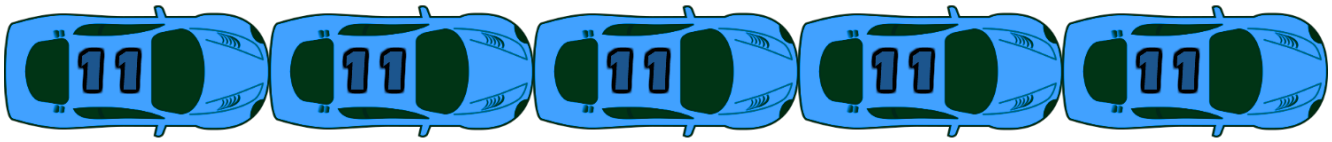

11 22 ___ ___ ___

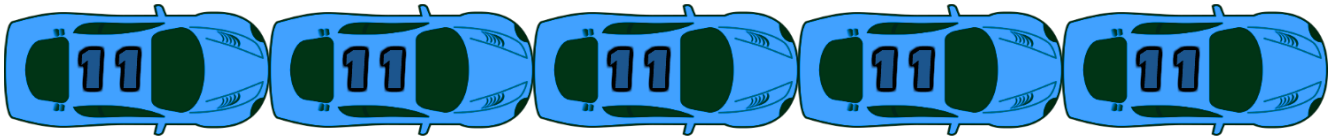

___ ___ ___ ___ ___

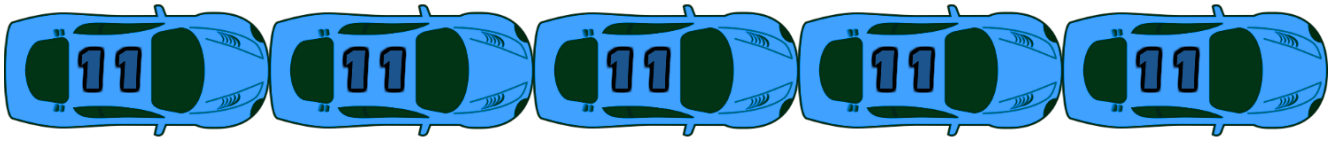

121 ___ ___ ___ ___

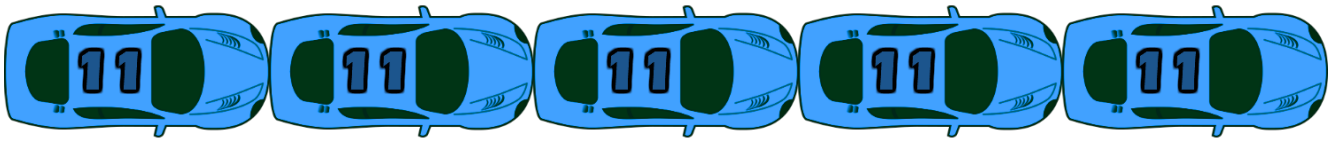

___ ___ ___ ___ ___

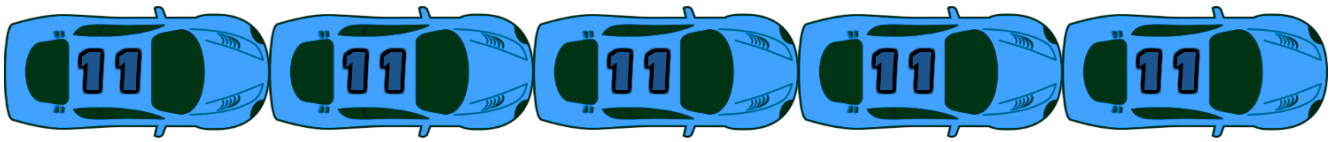

231 242 ___ ___ ___

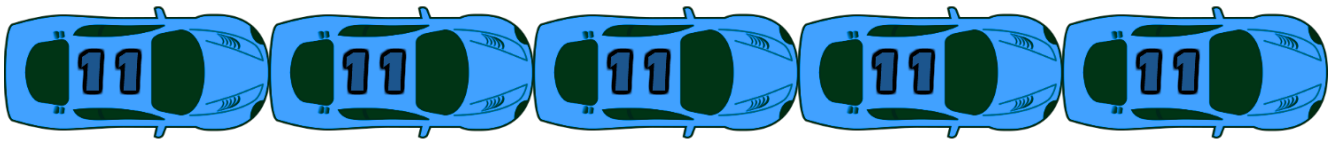

___ 297 308 ___ ___

Images from Openclipart.org

Counting by 11's (C) Answers

Fill in the blanks.

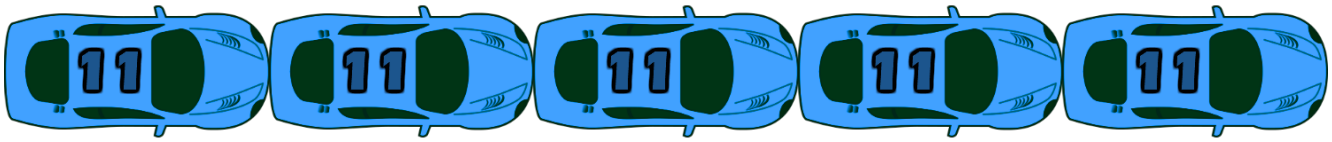

11 22 33 44 55

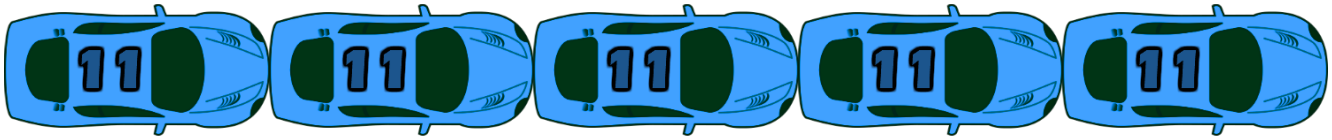

66 77 88 99 110

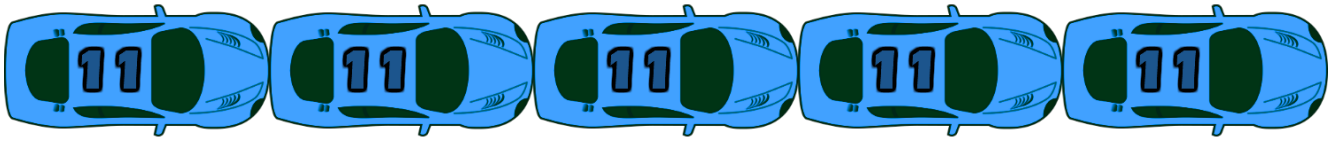

121 132 143 154 165

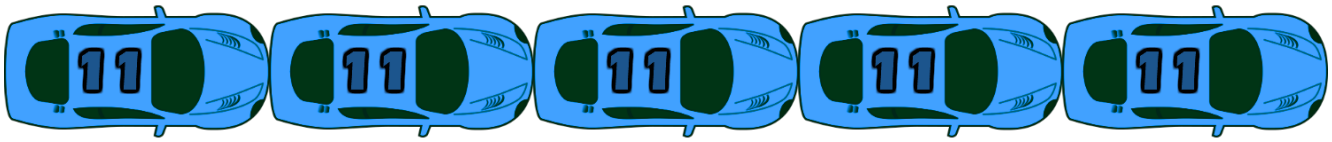

176 187 198 209 220

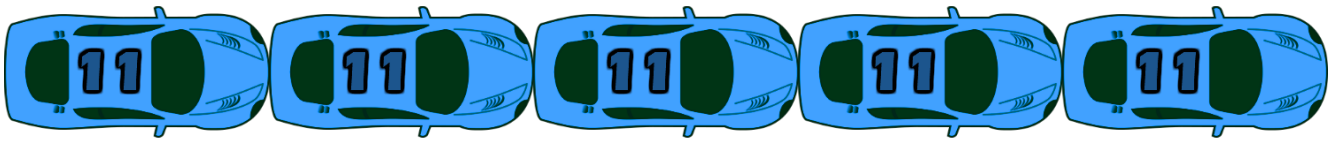

231 242 253 264 275

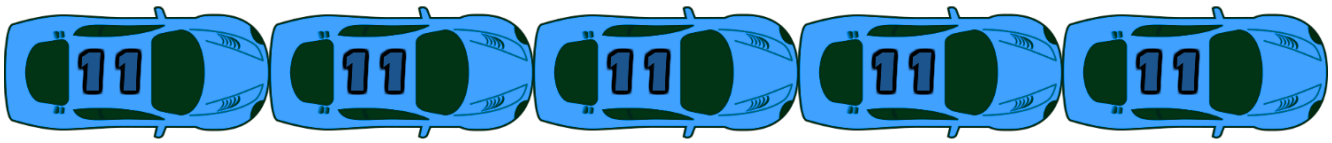

286 297 308 319 330

Images from Openclipart.org

Counting by 11's (D)

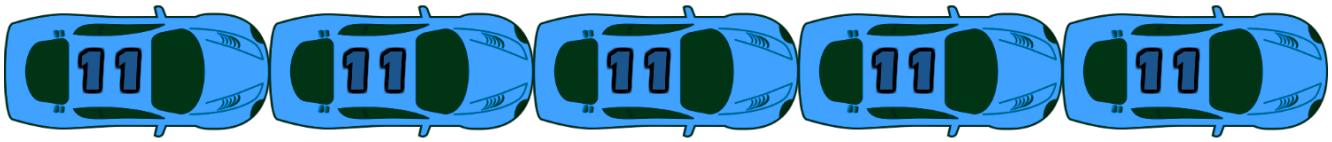

Fill in the blanks.

11 ___ ___ ___ ___

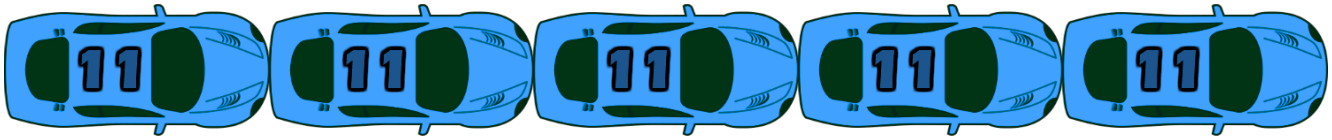

___ 77 ___ ___ ___

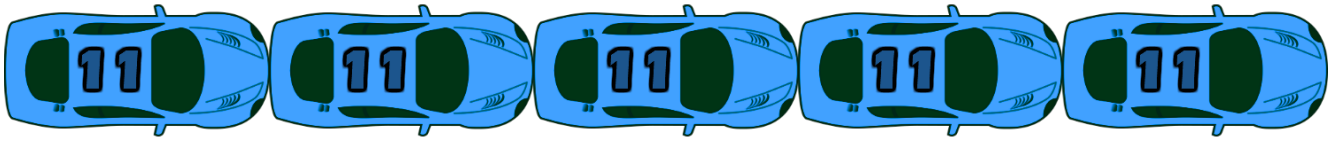

121 ___ ___ ___ ___

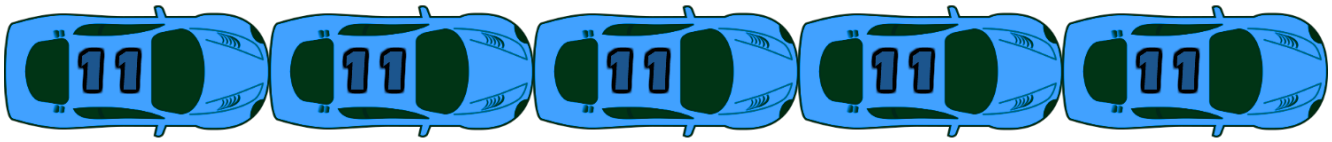

176 187 ___ ___ 220

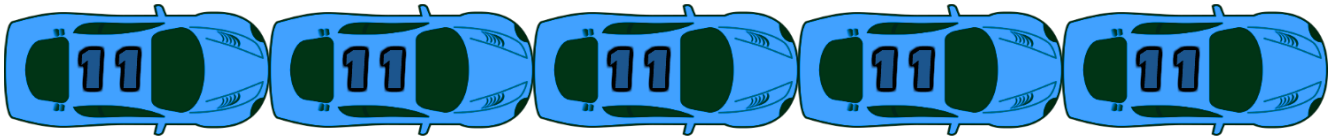

___ ___ ___ ___ ___

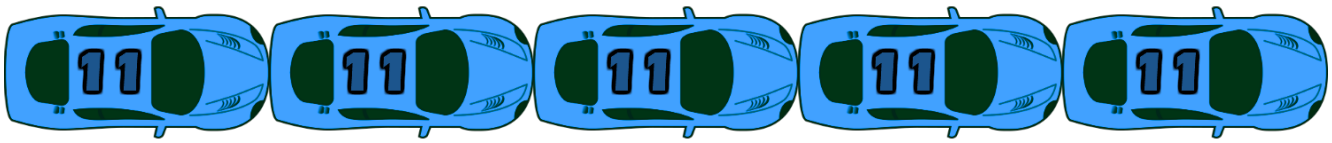

286 ___ ___ ___ ___

Images from Openclipart.org

Counting by 11's (D) Answers

Fill in the blanks.

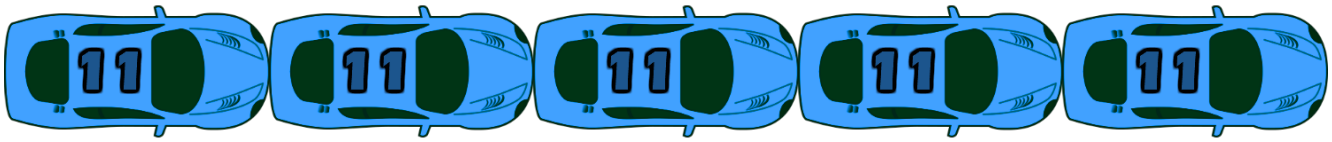

11 22 33 44 55

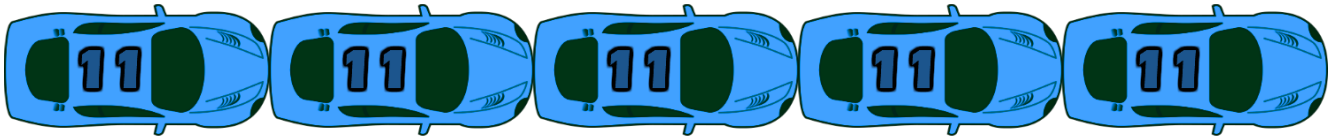

66 77 88 99 110

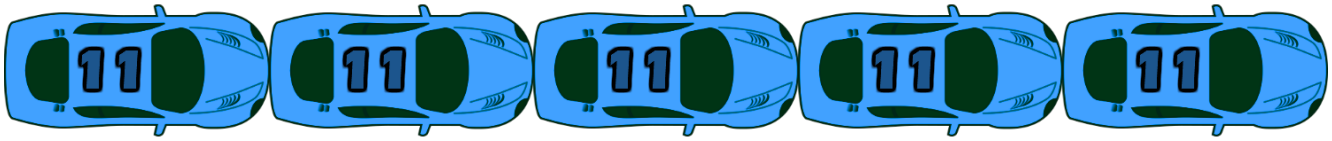

121 132 143 154 165

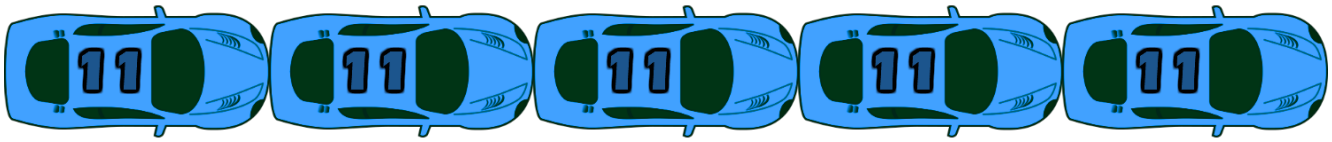

176 187 198 209 220

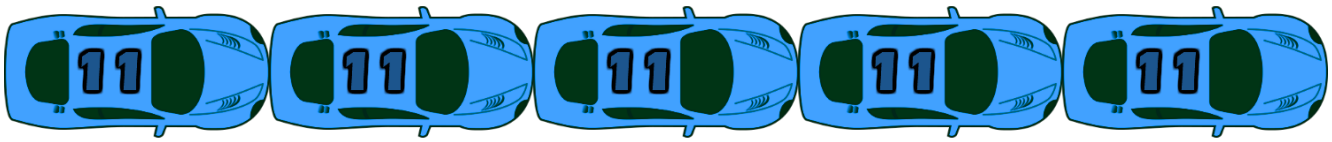

231 242 253 264 275

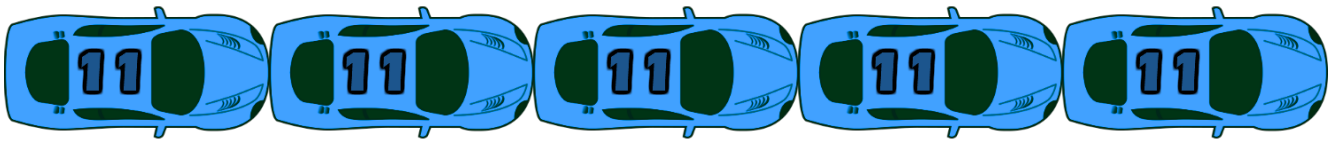

286 297 308 319 330

Images from Openclipart.org

Counting by 11's (E)

Fill in the blanks.

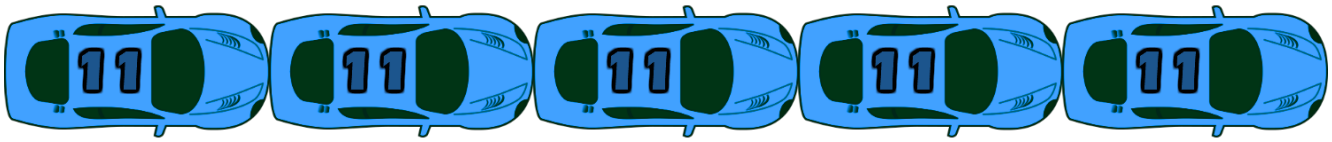

11 ___ 33 44 ___

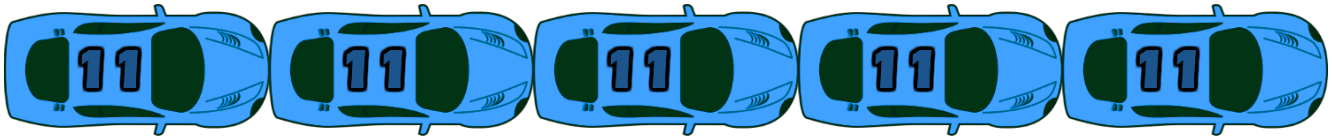

___ ___ ___ ___ 110

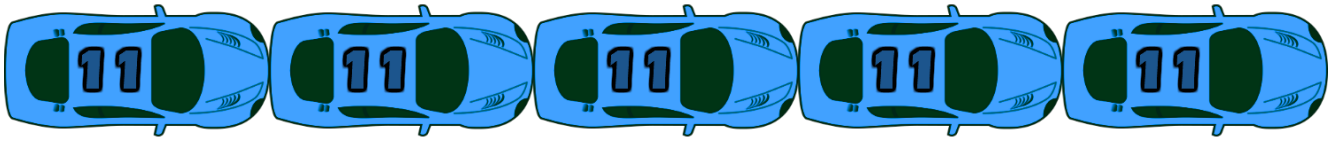

___ 132 ___ ___ ___

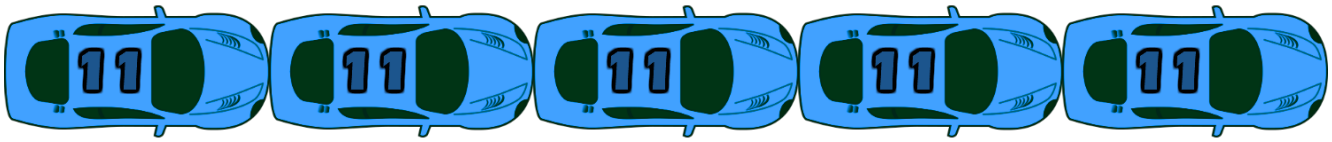

___ ___ ___ 209 ___

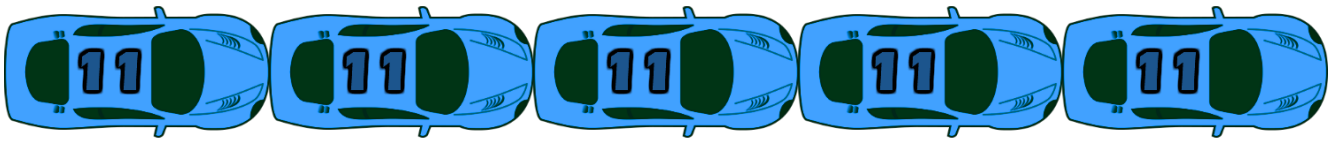

___ 242 ___ 264 ___

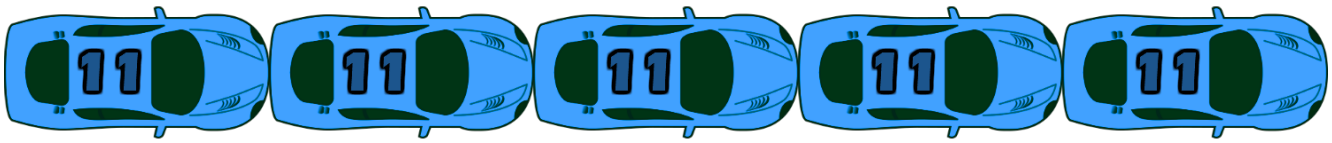

___ ___ 308 ___ ___

Images from Openclipart.org

Counting by 11's (E) Answers

Fill in the blanks.

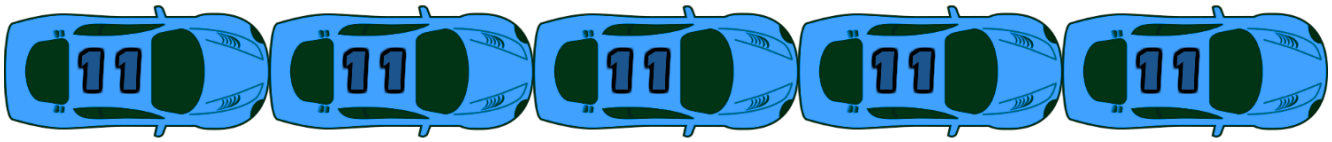

11 22 33 44 55

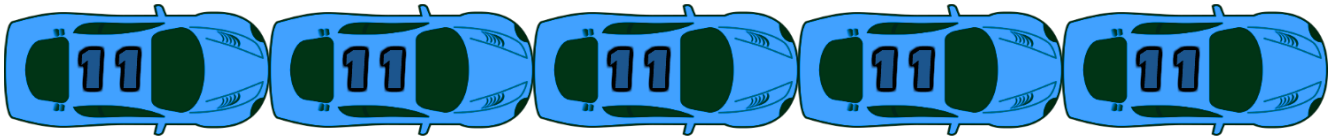

66 77 88 99 110

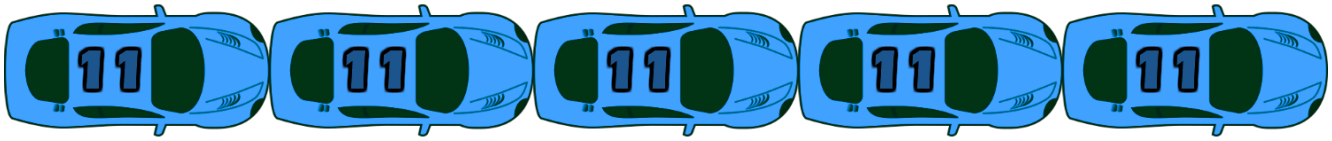

121 132 143 154 165

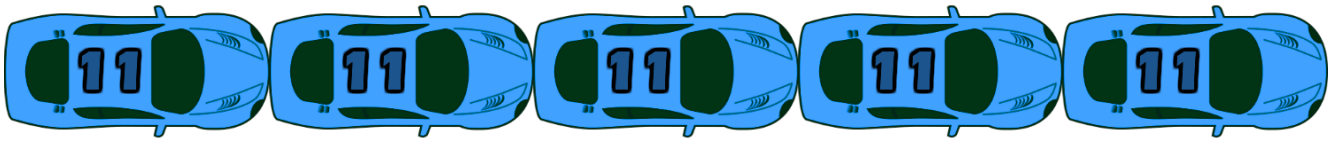

176 187 198 209 220

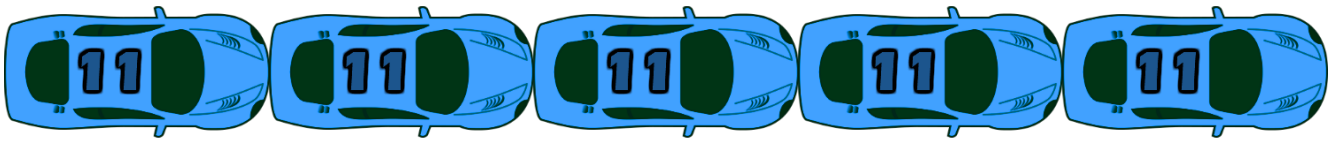

231 242 253 264 275

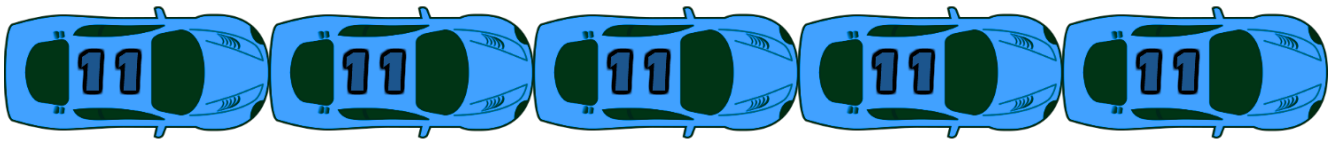

286 297 308 319 330

Images from Openclipart.org

Counting by 11's (F)

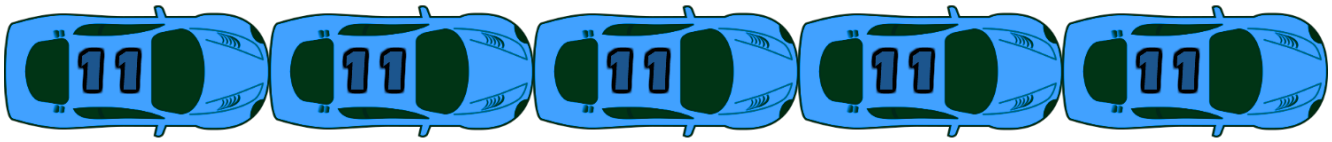

Fill in the blanks.

11 ___ ___ ___ ___

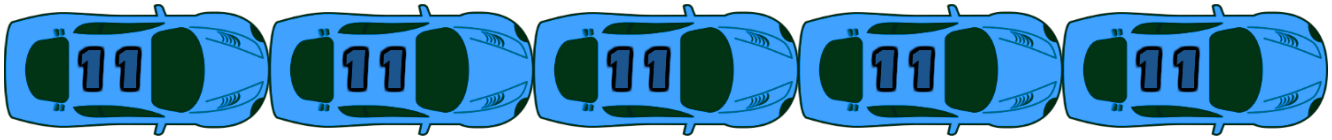

___ 77 ___ 99 110

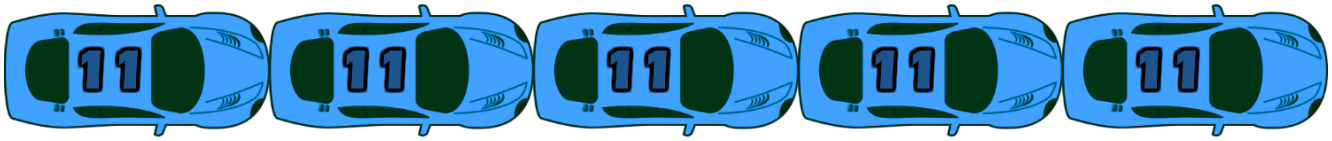

121 132 ____ ____ ____

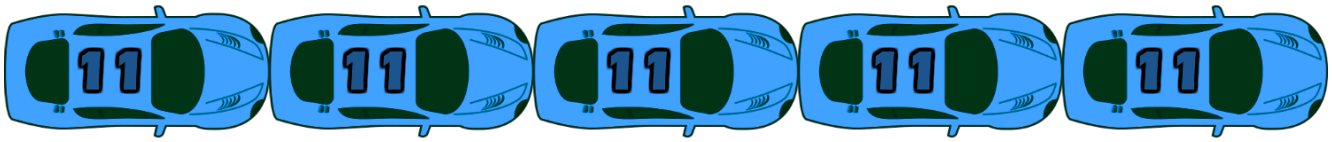

176 187 198 ____ ____

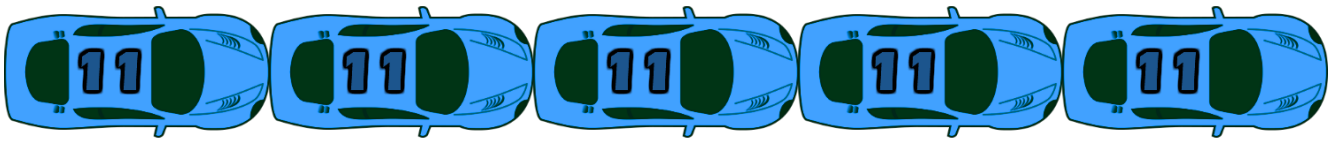

____ 242 ____ ____ ____

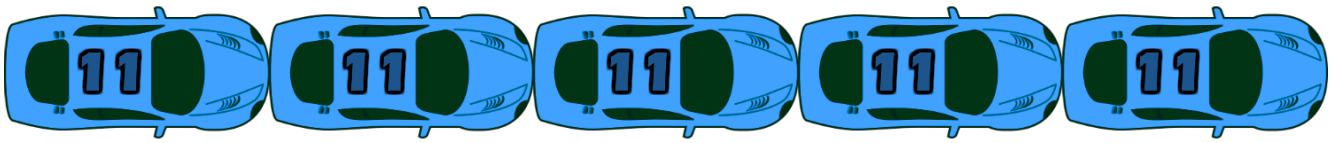

____ 297 ____ ____ ____

Images from Openclipart.org

Counting by 11's (F) Answers

Fill in the blanks.

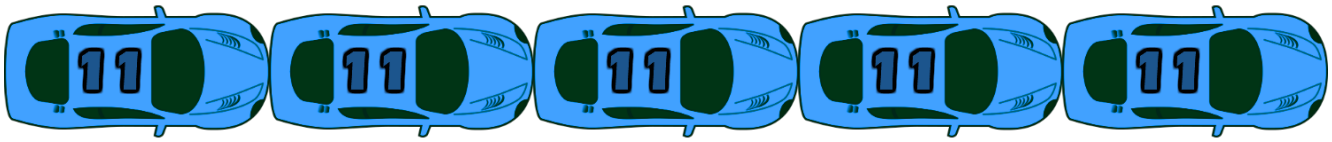

11 22 33 44 55

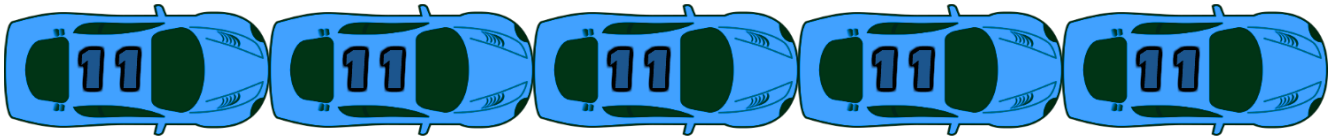

66 77 88 99 110

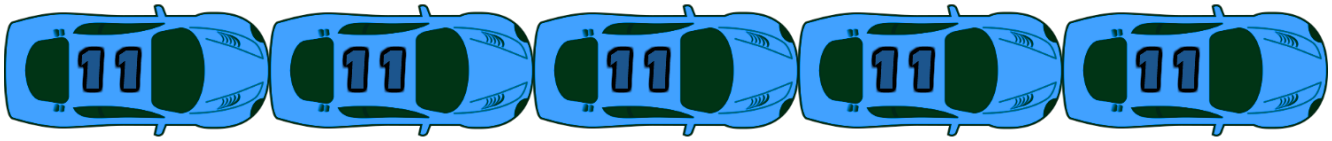

121 132 143 154 165

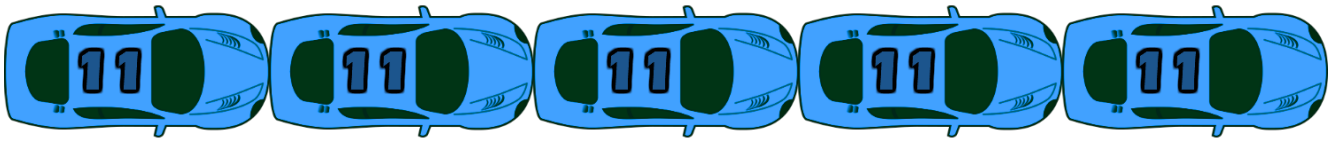

176 187 198 209 220

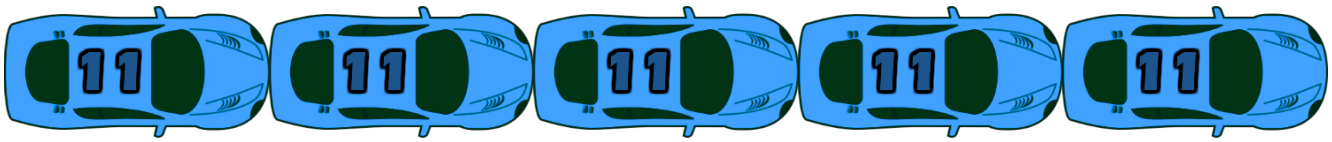

231 242 253 264 275

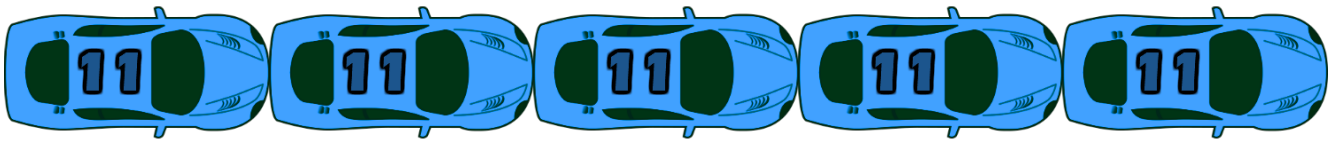

286 297 308 319 330

Images from Openclipart.org

Counting by 11's (G)

Fill in the blanks.

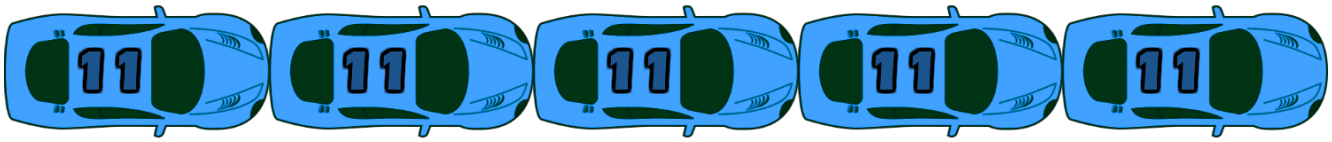

11 22 __ 44 __

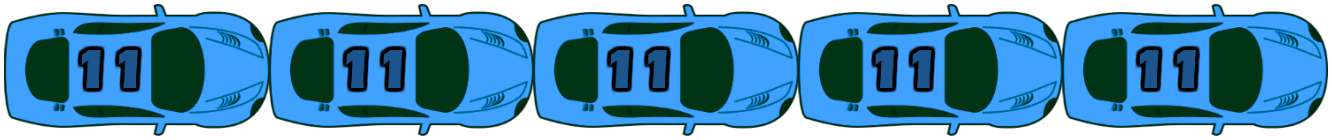

66 __ __ __ 110

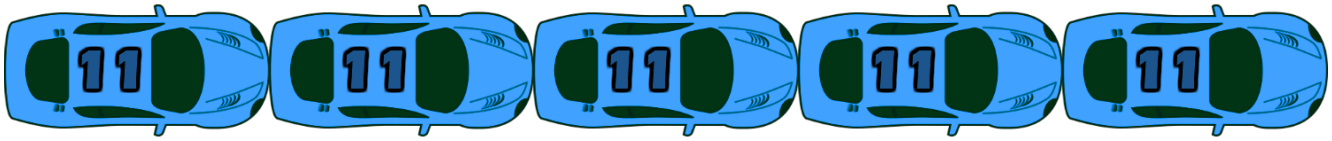

____ ____ ____ 154 ____

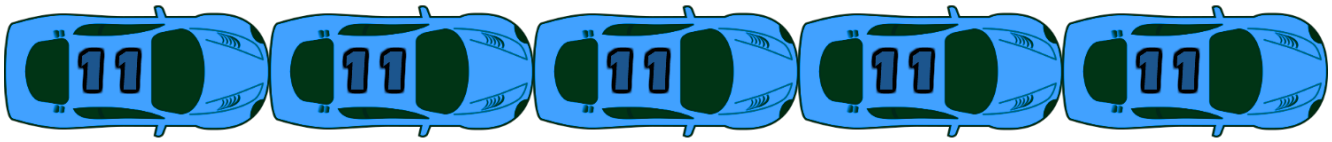

176 187 ____ ____ ____

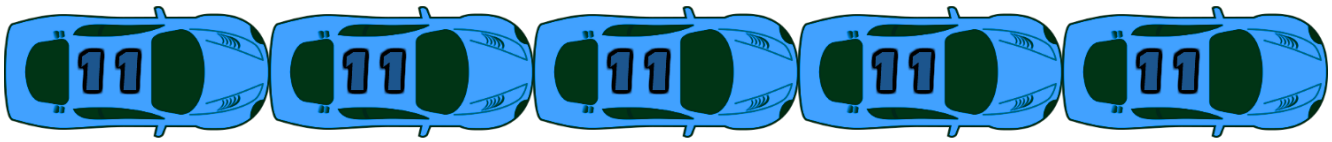

____ ____ ____ ____ ____

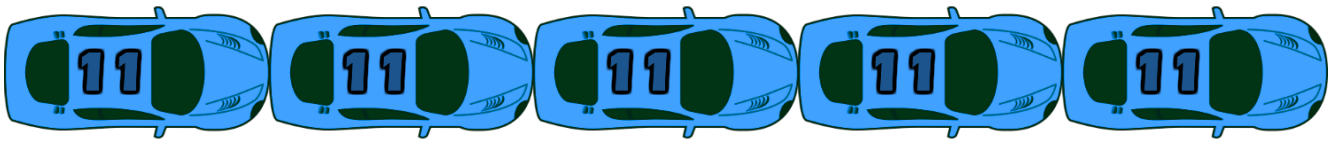

____ ____ ____ ____ ____

Images from Openclipart.org

Counting by 11's (G) Answers

Fill in the blanks.

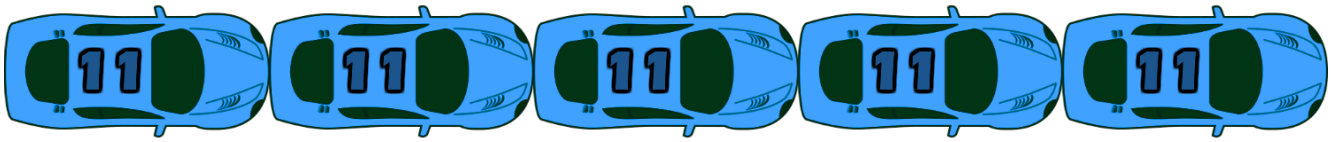

11 22 33 44 55

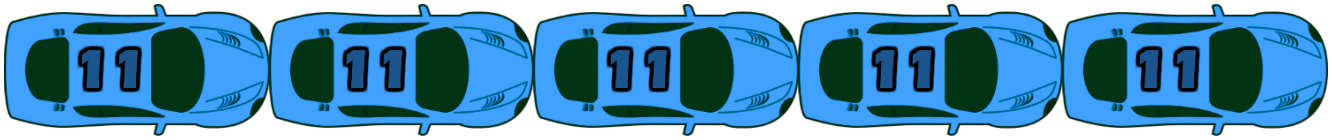

66 77 88 99 110

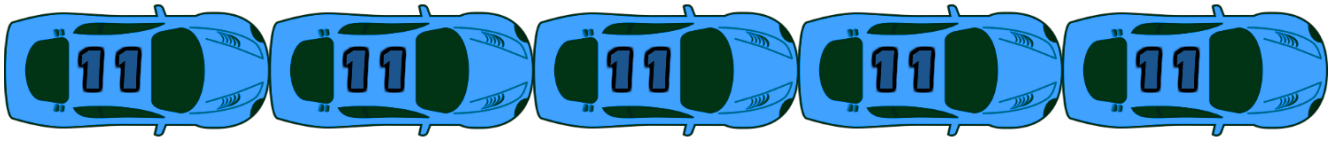

121 132 143 154 165

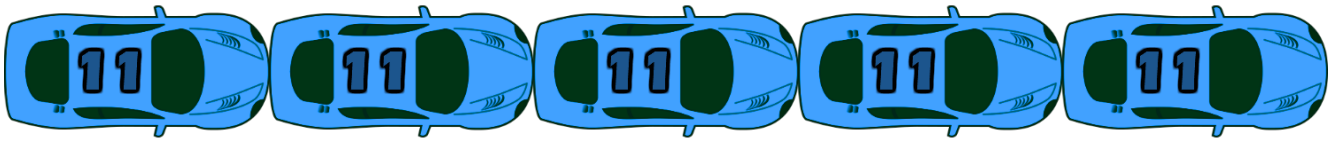

176 187 198 209 220

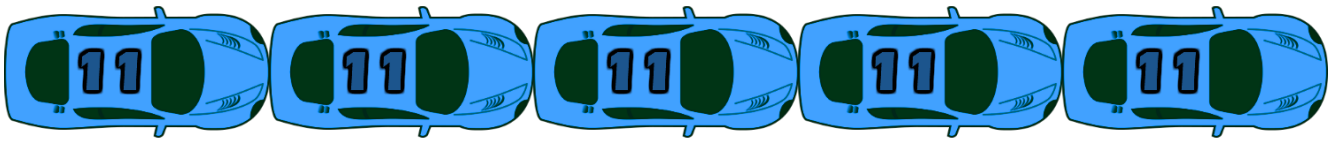

231 242 253 264 275

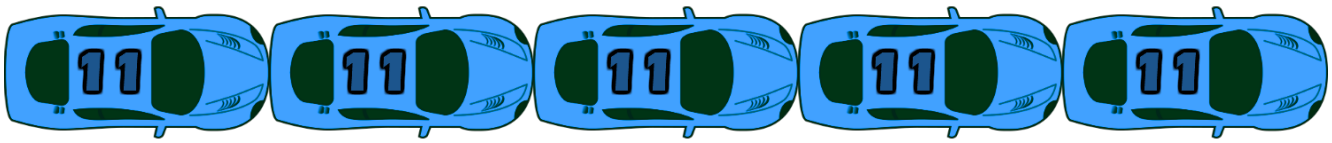

286 297 308 319 330

Images from Openclipart.org

Counting by 11's (H)

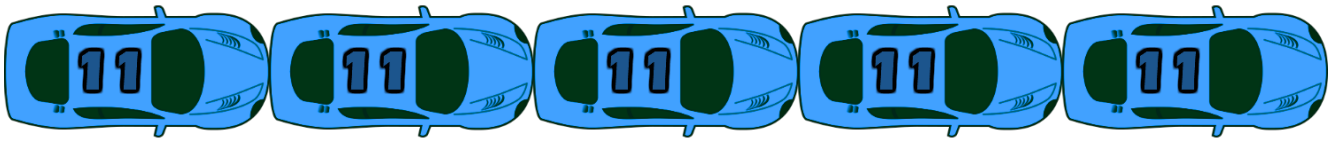

Fill in the blanks.

11 ___ ___ ___ ___

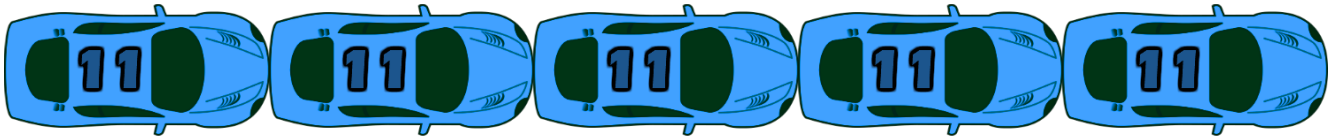

66 ___ ___ ___ ___

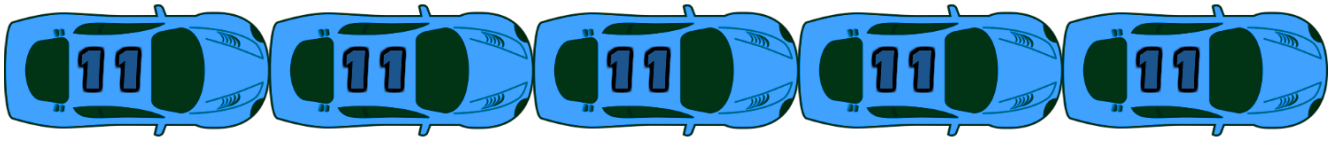

___ 132 ___ ___ ___

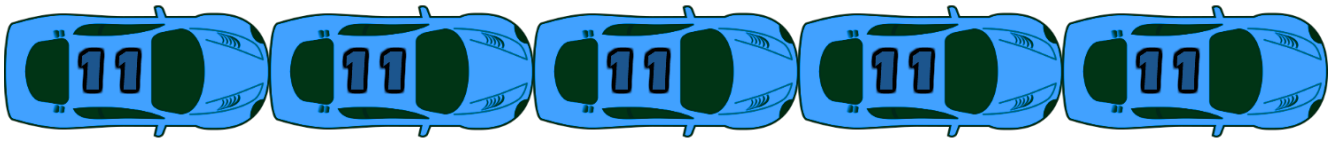

___ ___ ___ ___ ___

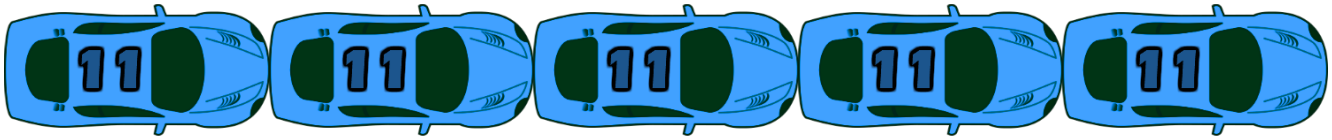

___ ___ ___ ___ ___

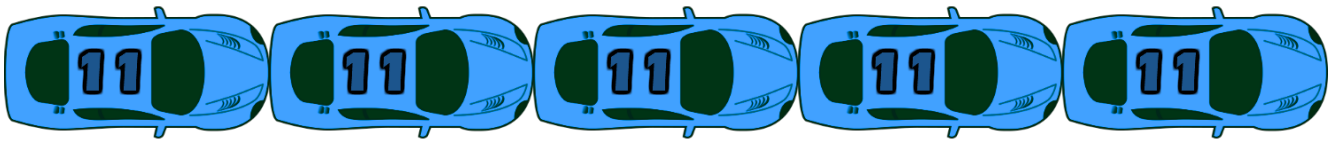

___ ___ ___ ___ ___

Images from Openclipart.org

Counting by 11's (H) Answers

Fill in the blanks.

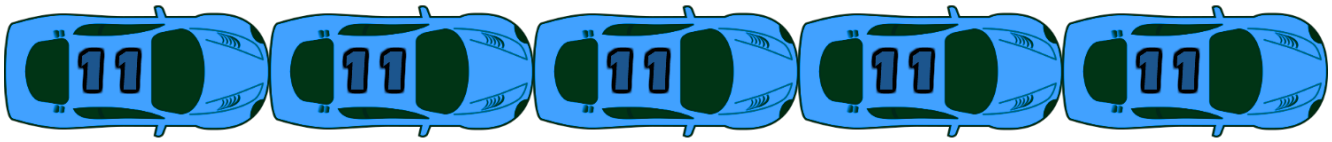

11 22 33 44 55

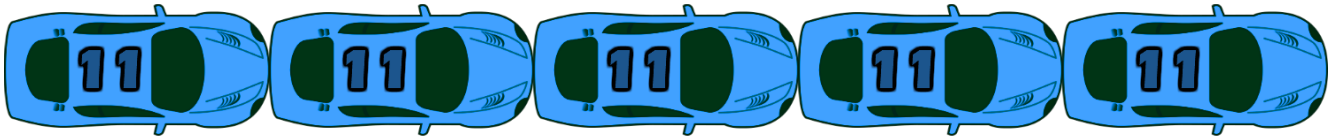

66 77 88 99 110

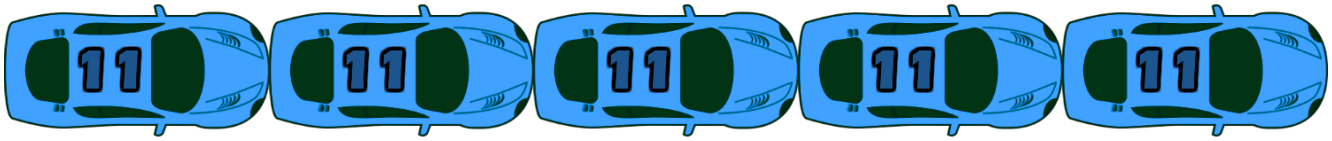

121 132 143 154 165

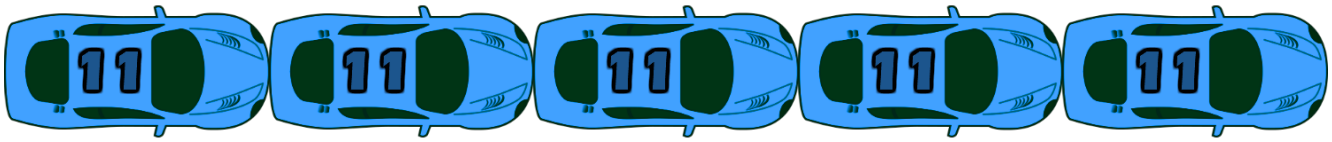

176 187 198 209 220

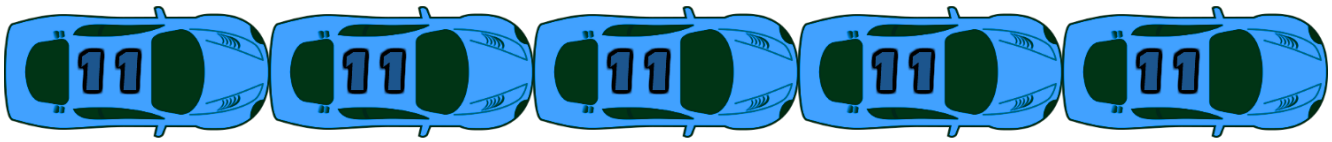

231 242 253 264 275

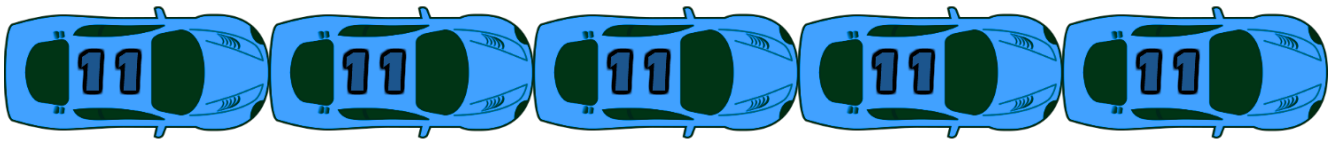

286 297 308 319 330

Images from Openclipart.org

Counting by 11's (I)

Fill in the blanks.

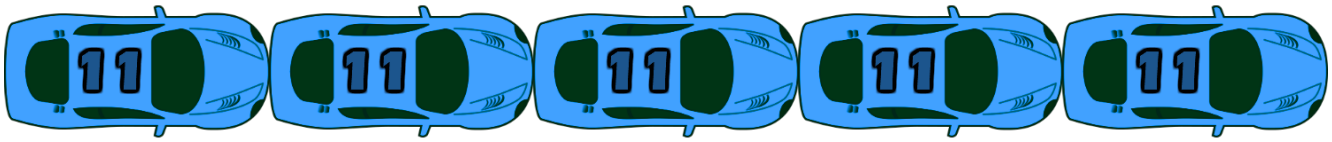

11 22 ___ ___ 55

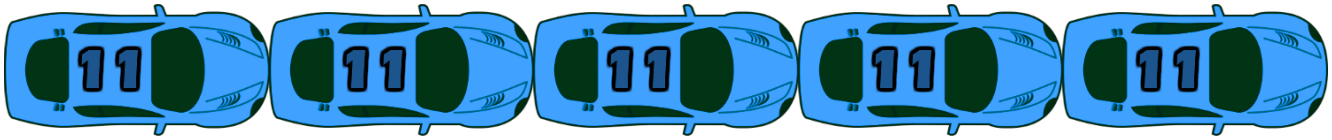

___ ___ 88 ___ ___

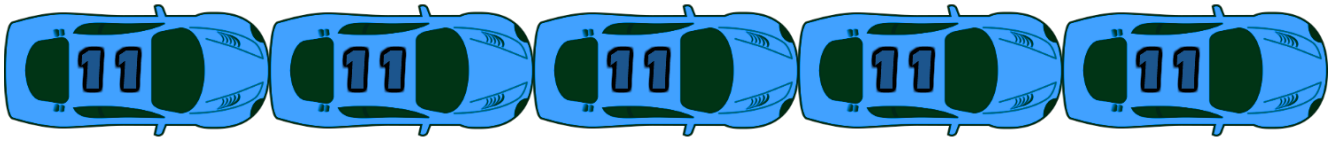

121 ___ ___ ___ ___

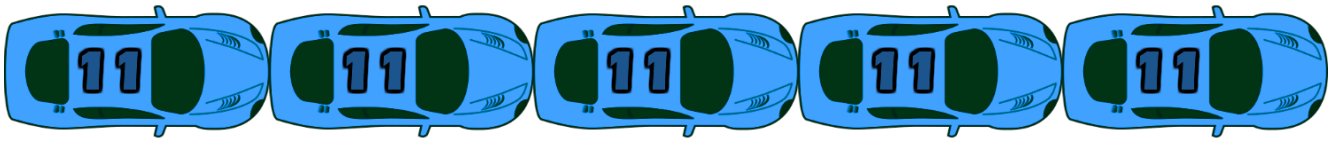

___ ___ 198 209 ___

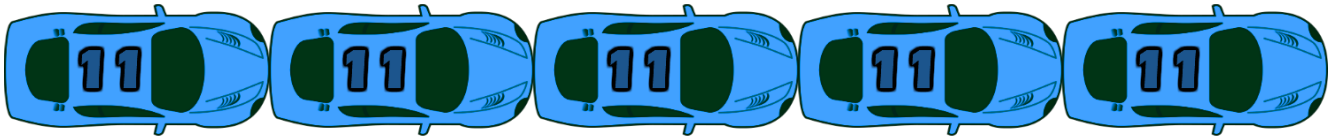

___ 242 ___ ___ ___

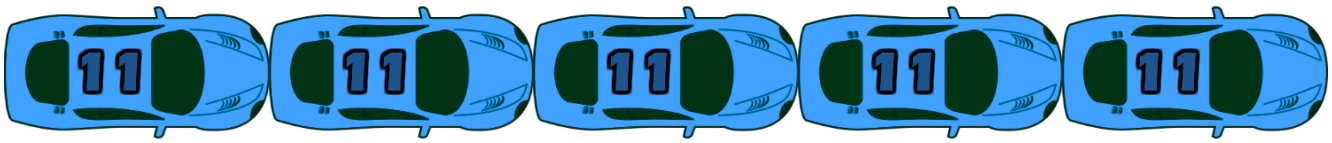

___ ___ 308 ___ ___

Images from Openclipart.org

Counting by 11's (I) Answers

Fill in the blanks.

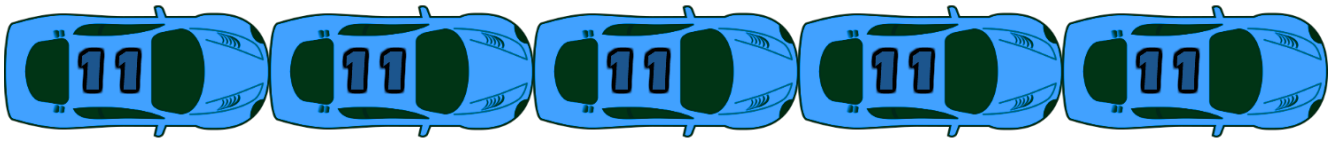

11 22 33 44 55

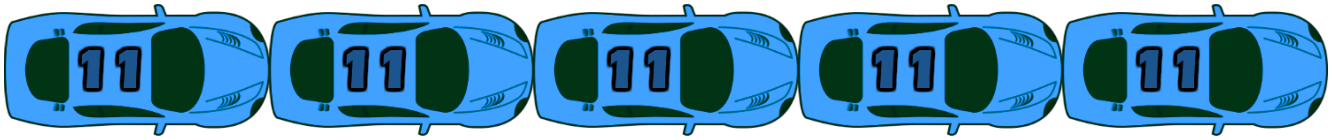

66 77 88 99 110

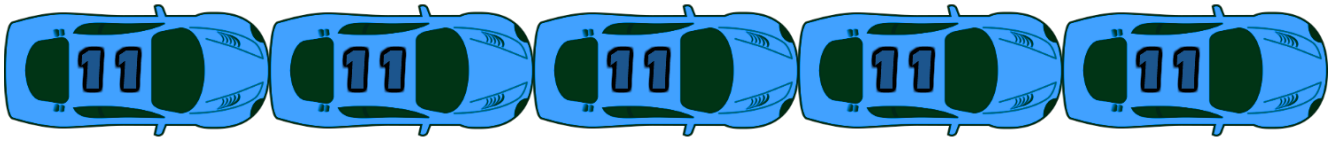

121 132 143 154 165

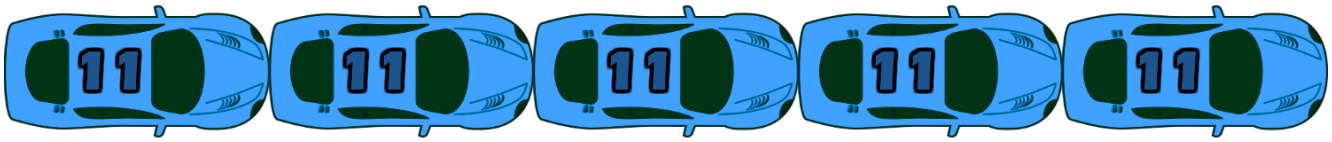

176 187 198 209 220

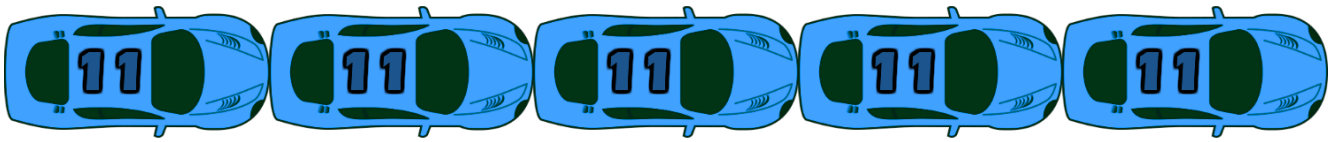

231 242 253 264 275

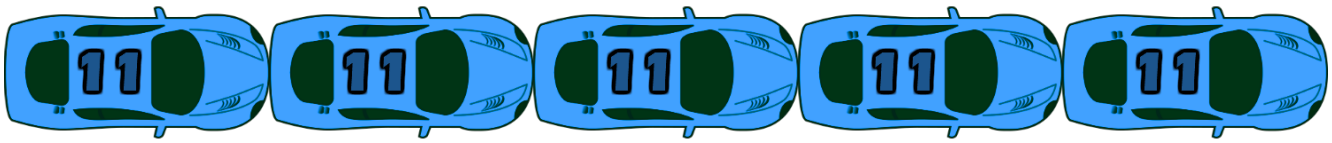

286 297 308 319 330

Images from Openclipart.org

Counting by 11's (J)

Fill in the blanks.

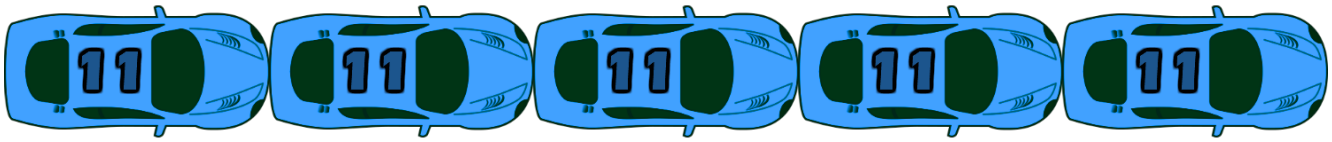

11 ___ ___ ___ 55

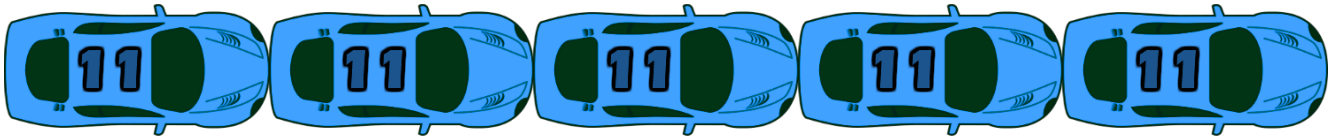

66 ___ ___ ___ ___

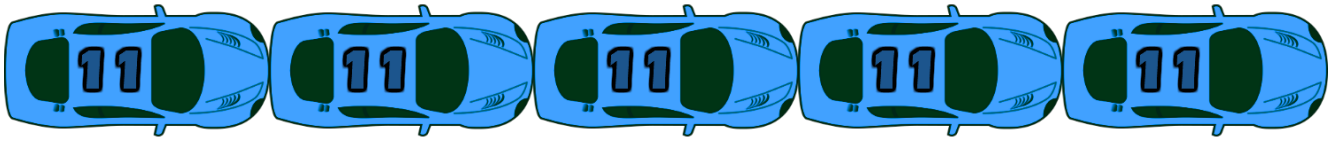

___ ___ ___ ___ 165

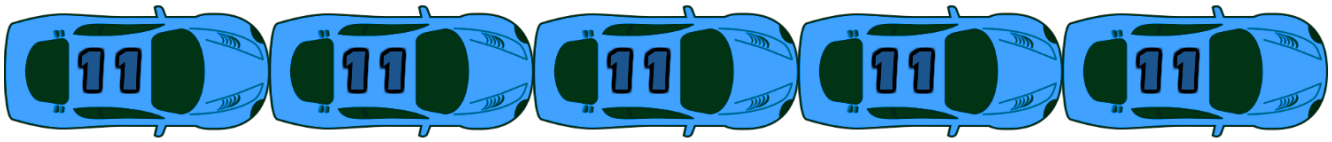

___ 187 ___ ___ 220

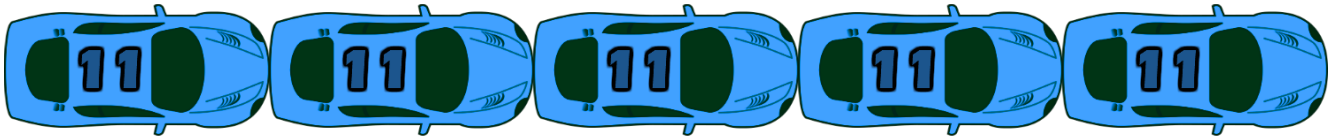

___ ___ ___ 264 ___

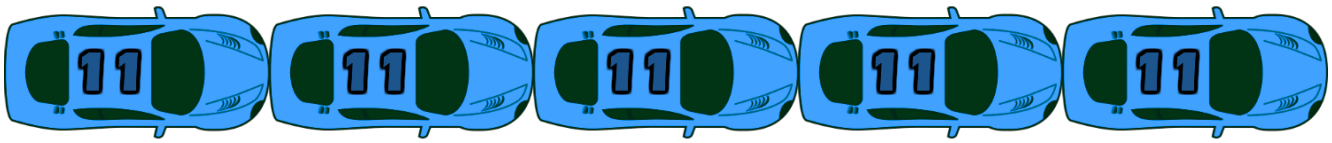

___ ___ ___ ___ ___

Images from Openclipart.org

Counting by 11's (J) Answers

Fill in the blanks.

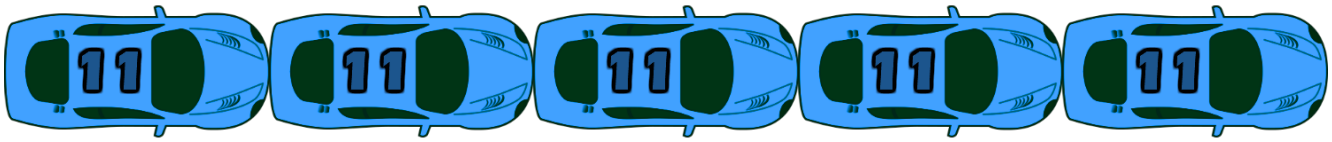

11 22 33 44 55

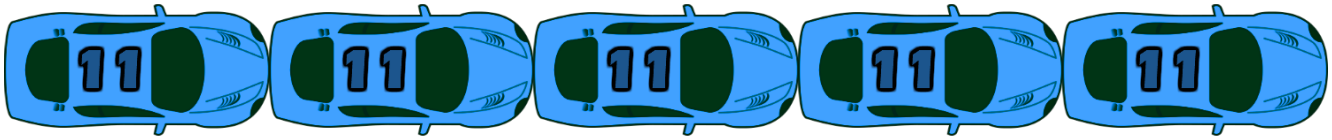

66 77 88 99 110

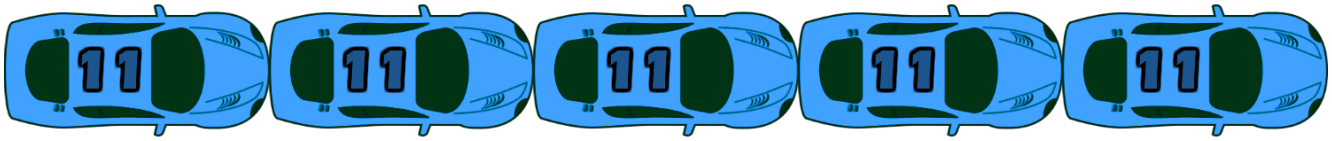

121 132 143 154 165

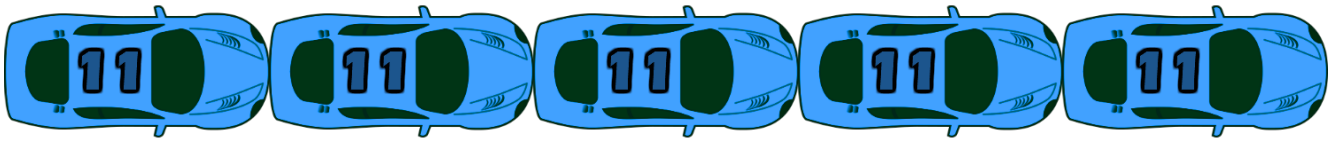

176 187 198 209 220

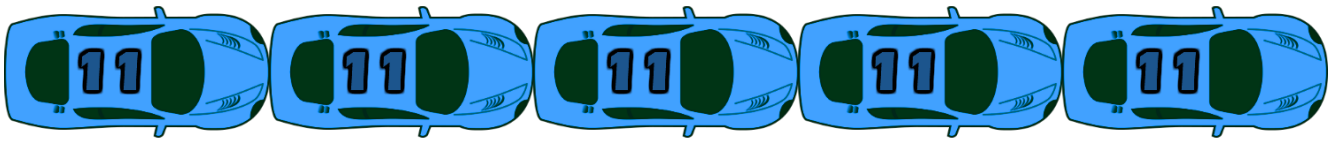

231 242 253 264 275

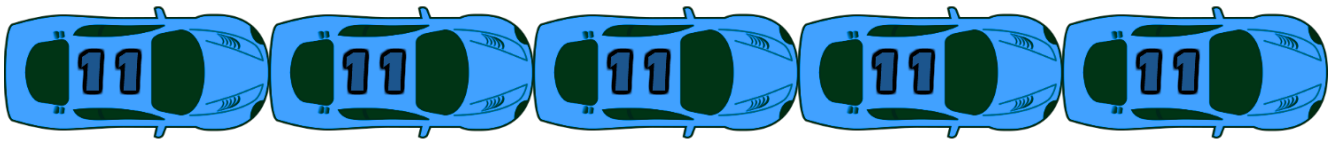

286 297 308 319 330

Images from Openclipart.org