St. Patrick's Day Counting (D)

Count how many Leprechaun hats there are in each group.

1.

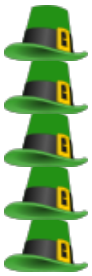

There are _____ leprechaun hats in the group below.

2.

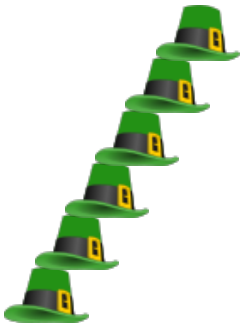

There are _____ leprechaun hats in the group below.

3.

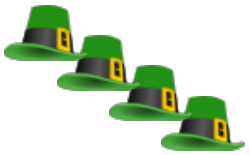

There are _____ leprechaun hats in the group below.

4.

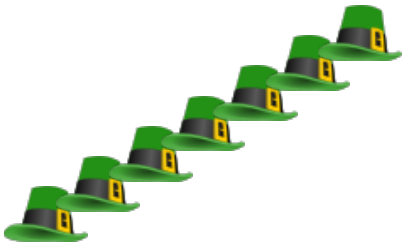

There are _____ leprechaun hats in the group below.

5.

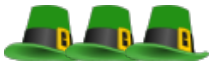

There are _____ leprechaun hats in the group below.

6.

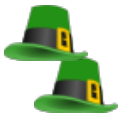

There are _____ leprechaun hats in the group below.

St. Patrick's Day Counting (D) Answers

Count how many Leprechaun hats there are in each group.

1.

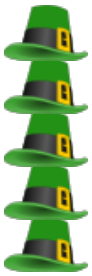

There are __5__ leprechaun hats in the group below.

2.

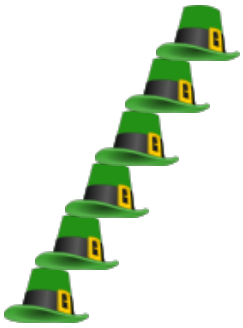

There are __6__ leprechaun hats in the group below.

3.

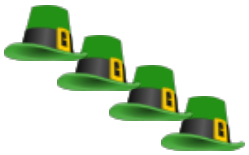

There are __4__ leprechaun hats in the group below.

4.

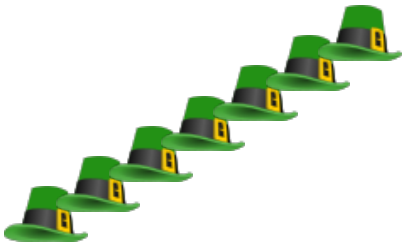

There are __7__ leprechaun hats in the group below.

5.

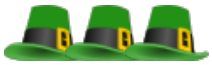

There are __3__ leprechaun hats in the group below.

6.

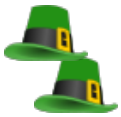

There are __2__ leprechaun hats in the group below.

Happy St. Patrick's Day from Math-Drills.com!