St. Patrick's Day Counting (B)

Count how many Leprechaun hats there are in each group.

1.

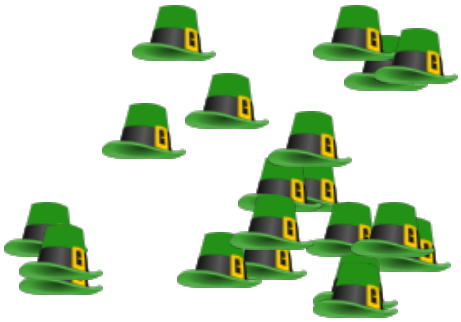

There are _____ leprechaun hats in the group below.

2.

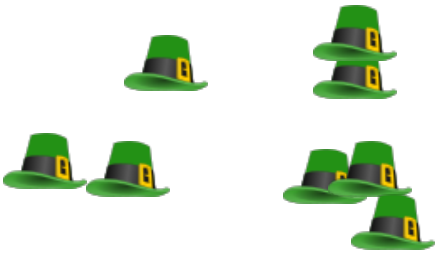

There are _____ leprechaun hats in the group below.

3.

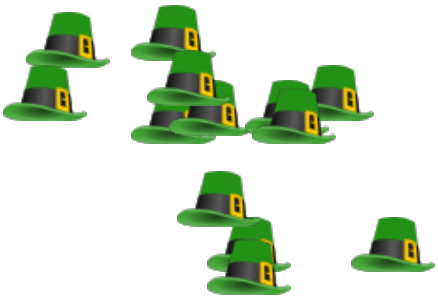

There are _____ leprechaun hats in the group below.

4.

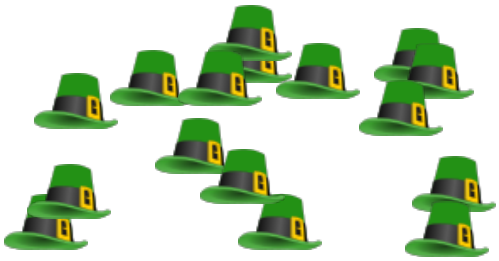

There are _____ leprechaun hats in the group below.

5.

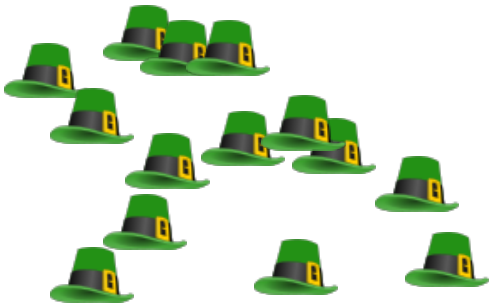

There are _____ leprechaun hats in the group below.

6.

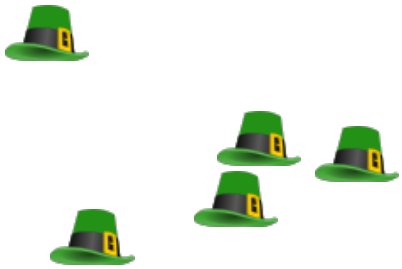

There are _____ leprechaun hats in the group below.

Happy St. Patrick's Day from Math-Drills.com!

St. Patrick's Day Counting (B) Answers

Count how many Leprechaun hats there are in each group.

1.

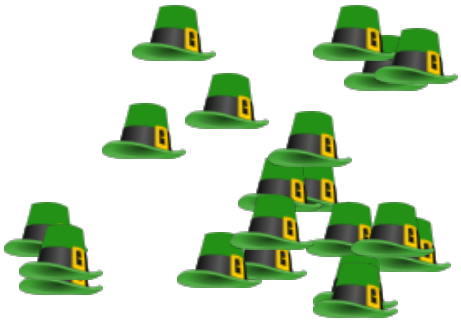

There are __20__ leprechaun hats in the group below.

2.

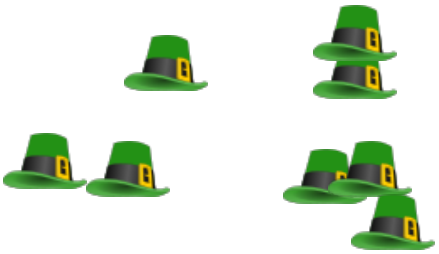

There are __8__ leprechaun hats in the group below.

3.

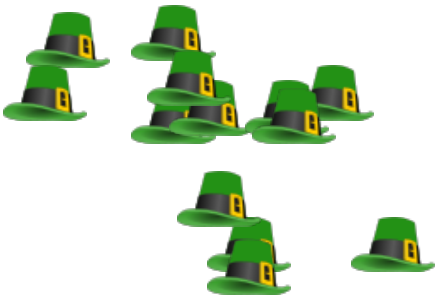

There are __13__ leprechaun hats in the group below.

4.

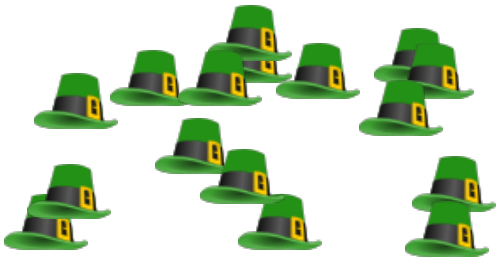

There are __16__ leprechaun hats in the group below.

5.

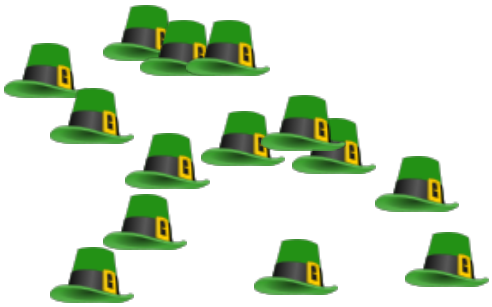

There are __14__ leprechaun hats in the group below.

6.

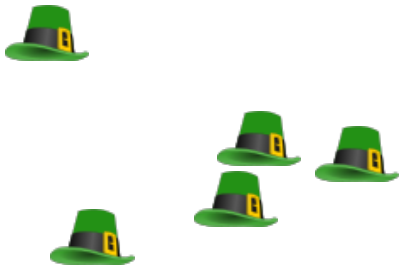

There are __5__ leprechaun hats in the group below.

Happy St. Patrick's Day from Math-Drills.com!