St. Patrick's Day Super Scatter (A)

Name: _____ Date: _____

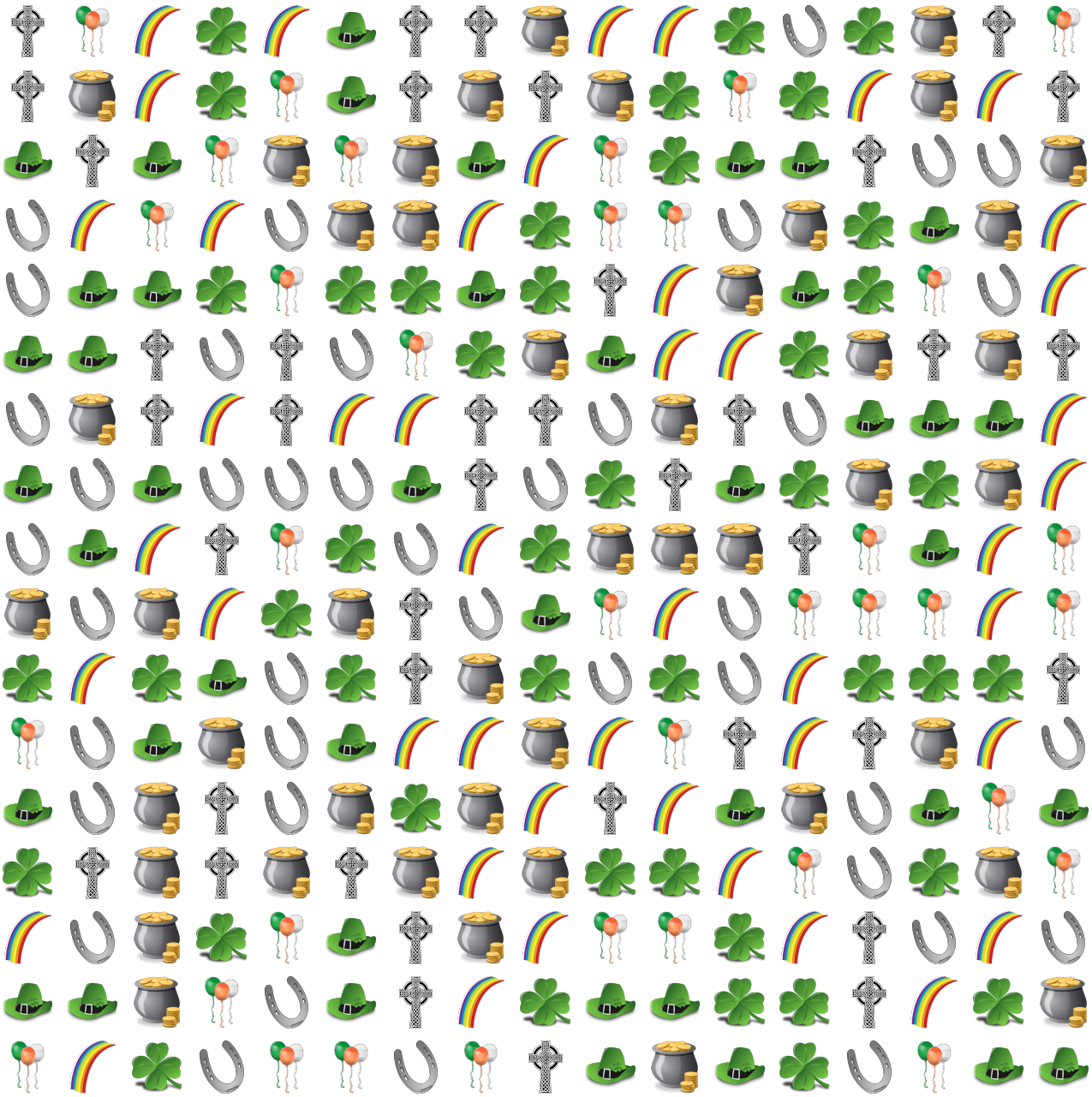

Count how many of each St. Patrick's Day item.

	Bunches of Balloons		Pots of Gold		Horseshoes
	Four Leaf Clovers		Rainbows		
	Leprechaun Hats		Celtic Crosses		

St. Patrick's Day Super Scatter (A) Answers

Name: _____ Date: _____

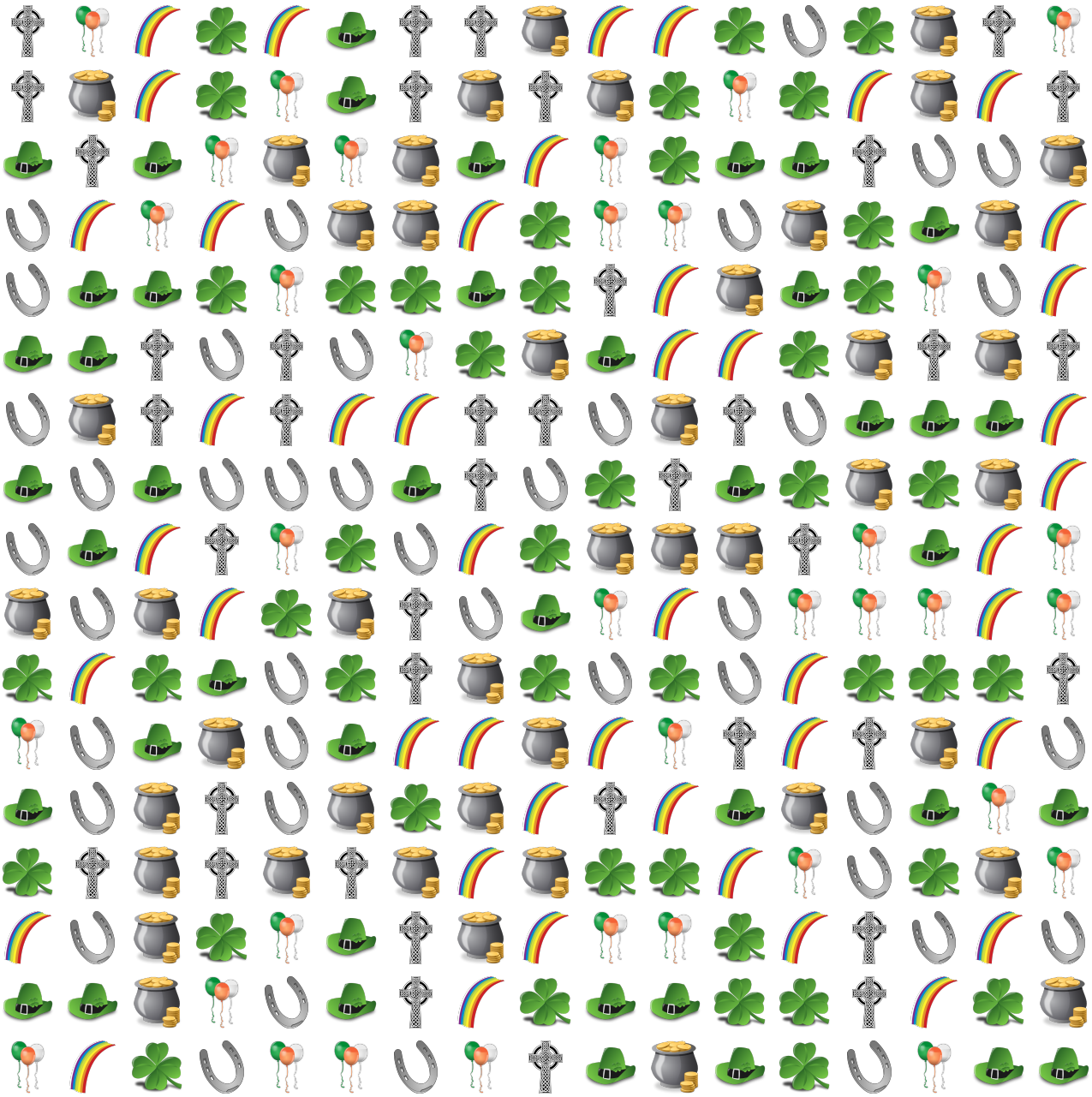

Count how many of each St. Patrick's Day item.

35	Bunches of Balloons	45	Pots of Gold	40	Horseshoes
43	Four Leaf Clovers	45	Rainbows		
42	Leprechaun Hats	39	Celtic Crosses		

St. Patrick's Day Super Scatter (B)

Name: _____ Date: _____

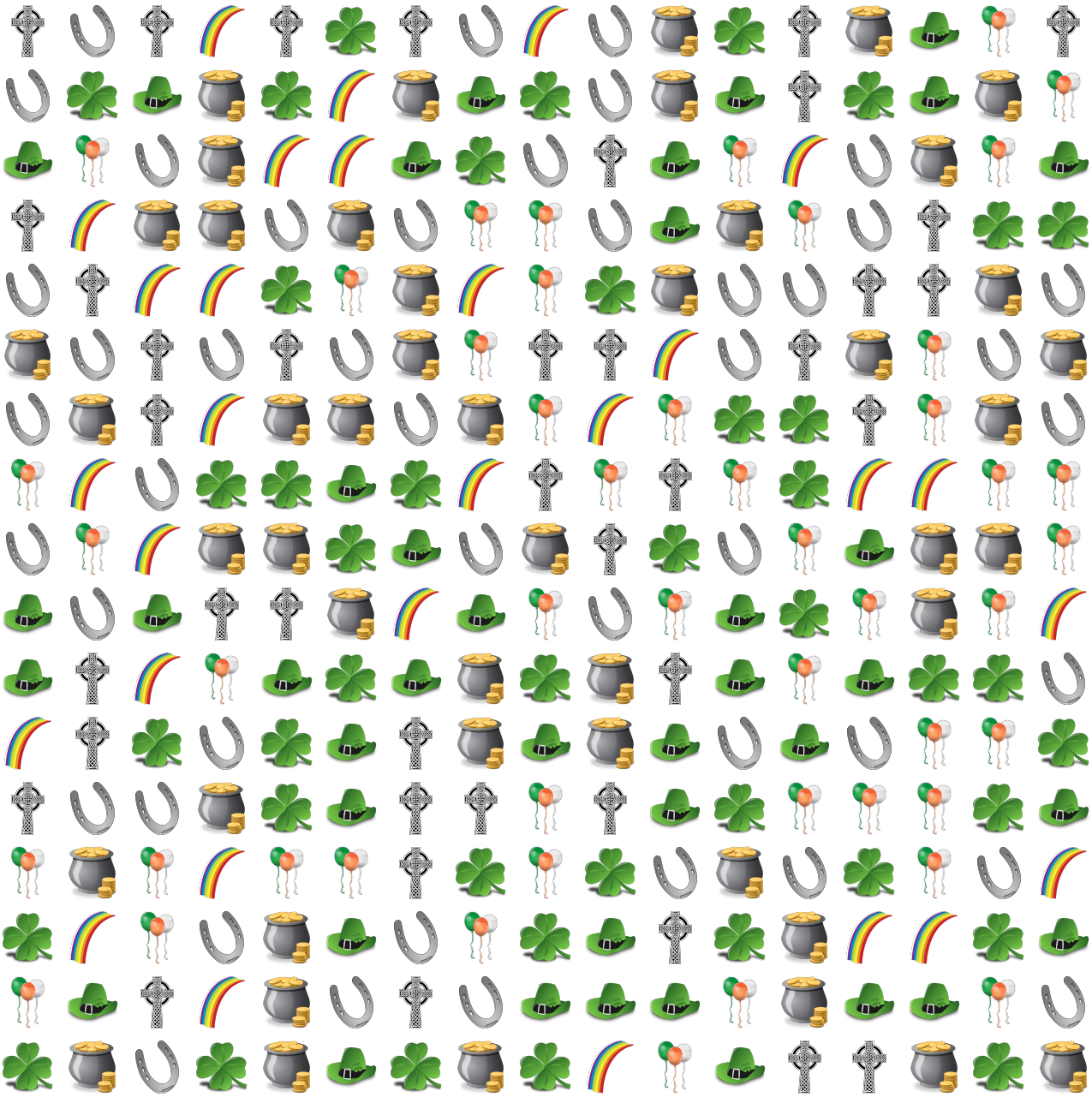

Count how many of each St. Patrick's Day item.

	Bunches of Balloons		Pots of Gold		Horseshoes
	Four Leaf Clovers		Rainbows		
	Leprechaun Hats		Celtic Crosses		

St. Patrick's Day Super Scatter (B) Answers

Name: _____ Date: _____

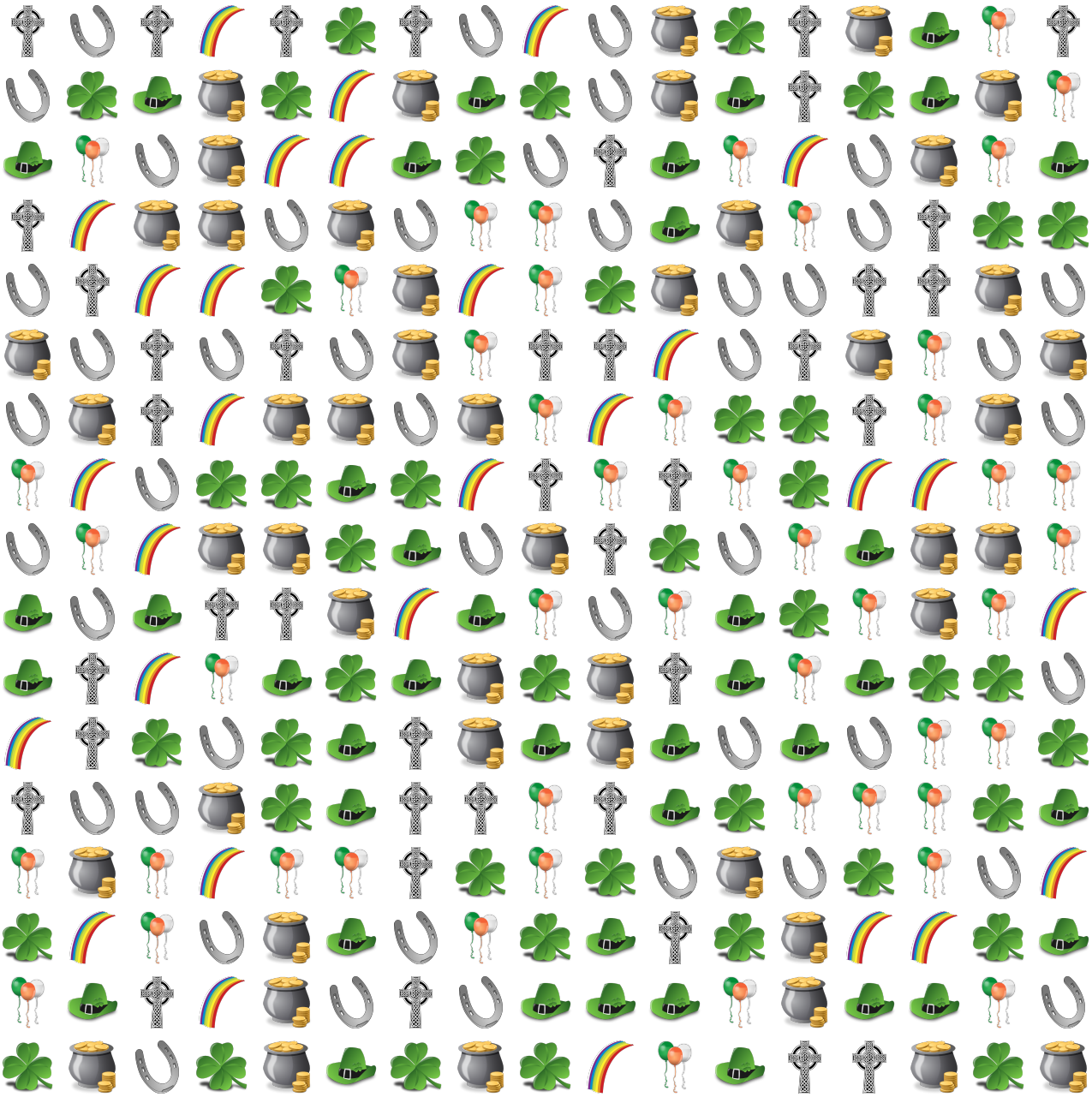

Count how many of each St. Patrick's Day item.

47	Bunches of Balloons	47	Pots of Gold	45	Horseshoes
42	Four Leaf Clovers	29	Rainbows		
40	Leprechaun Hats	39	Celtic Crosses		

St. Patrick's Day Super Scatter (C)

Name: _____ Date: _____

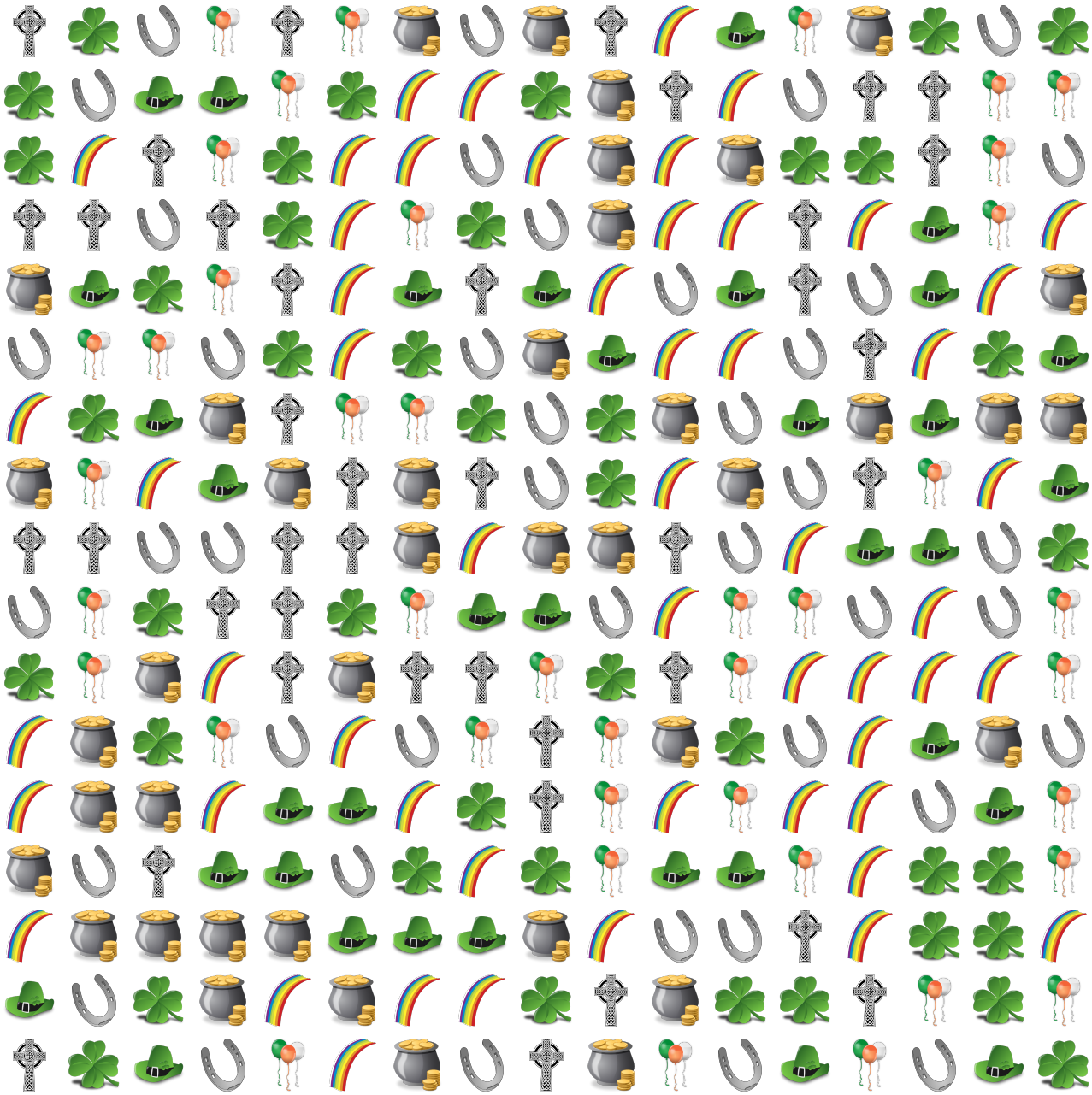

Count how many of each St. Patrick's Day item.

	Bunches of Balloons		Pots of Gold		Horseshoes
	Four Leaf Clovers		Rainbows		
	Leprechaun Hats		Celtic Crosses		

St. Patrick's Day Super Scatter (C) Answers

Name: _____ Date: _____

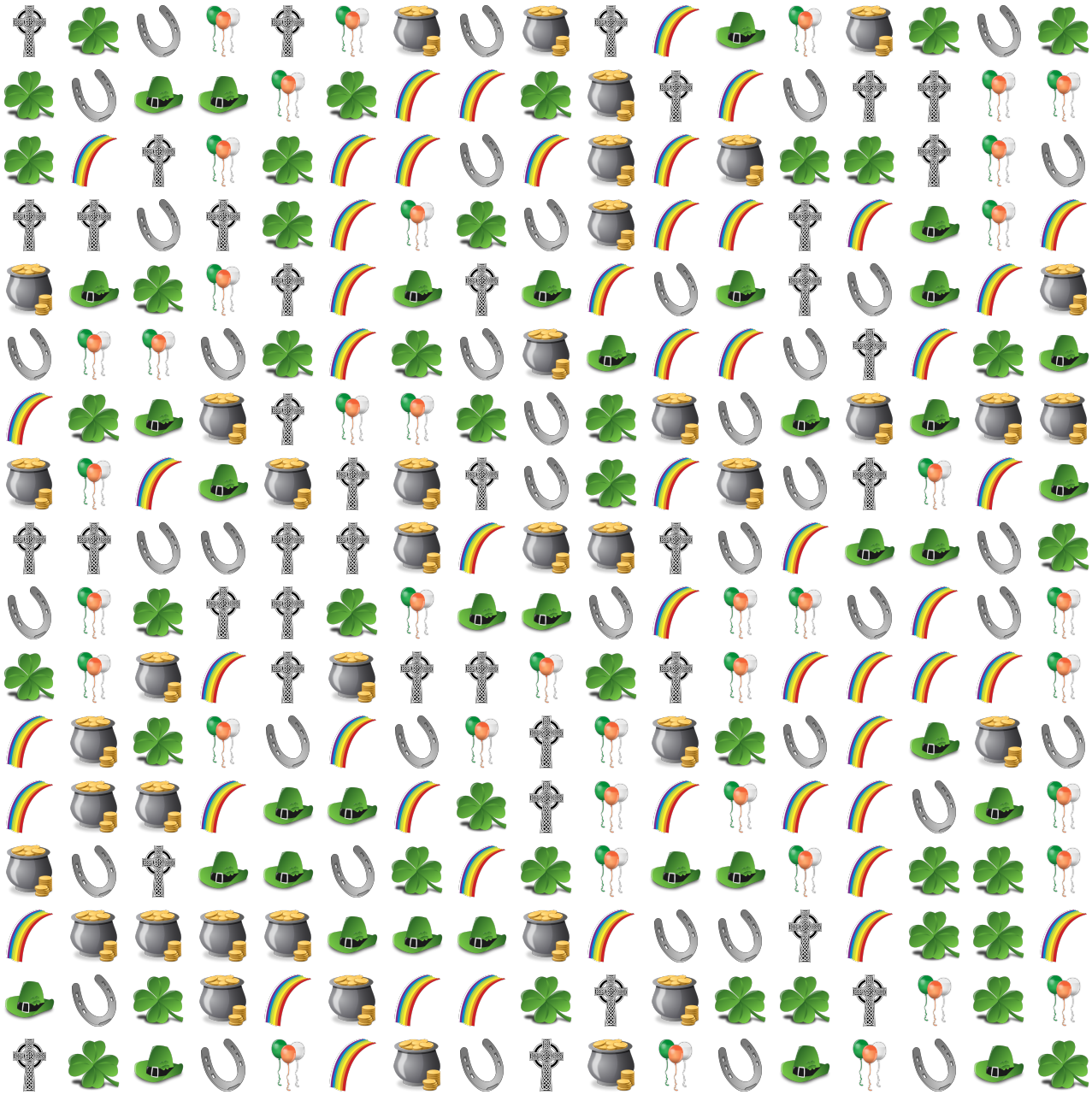

Count how many of each St. Patrick's Day item.

40	Bunches of Balloons	40	Pots of Gold	41	Horseshoes
41	Four Leaf Clovers	53	Rainbows		
35	Leprechaun Hats	39	Celtic Crosses		

St. Patrick's Day Super Scatter (D)

Name: _____ Date: _____

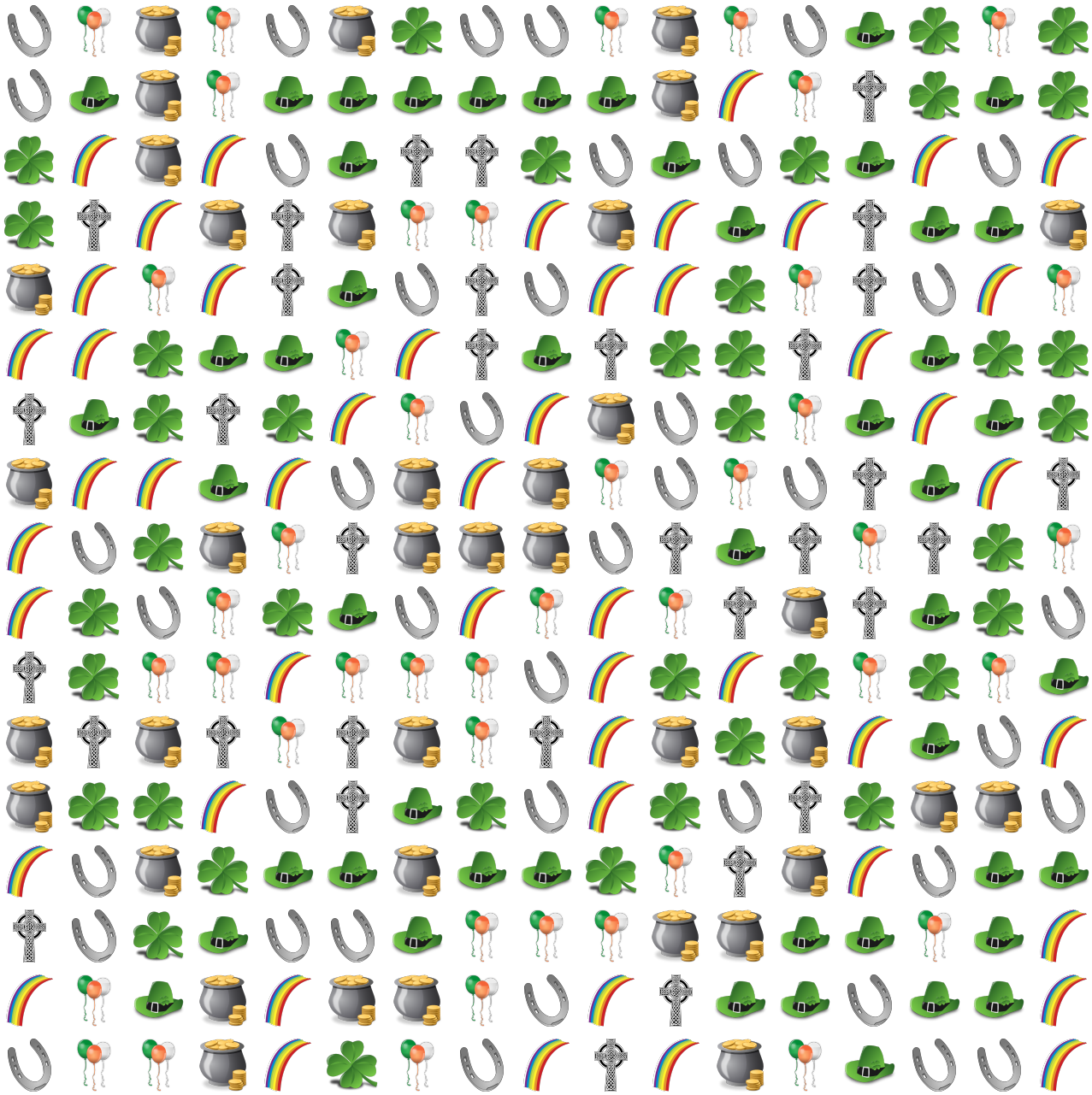

Count how many of each St. Patrick's Day item.

	Bunches of Balloons		Pots of Gold		Horseshoes
	Four Leaf Clovers		Rainbows		
	Leprechaun Hats		Celtic Crosses		

St. Patrick's Day Super Scatter (D) Answers

Name: _____ Date: _____

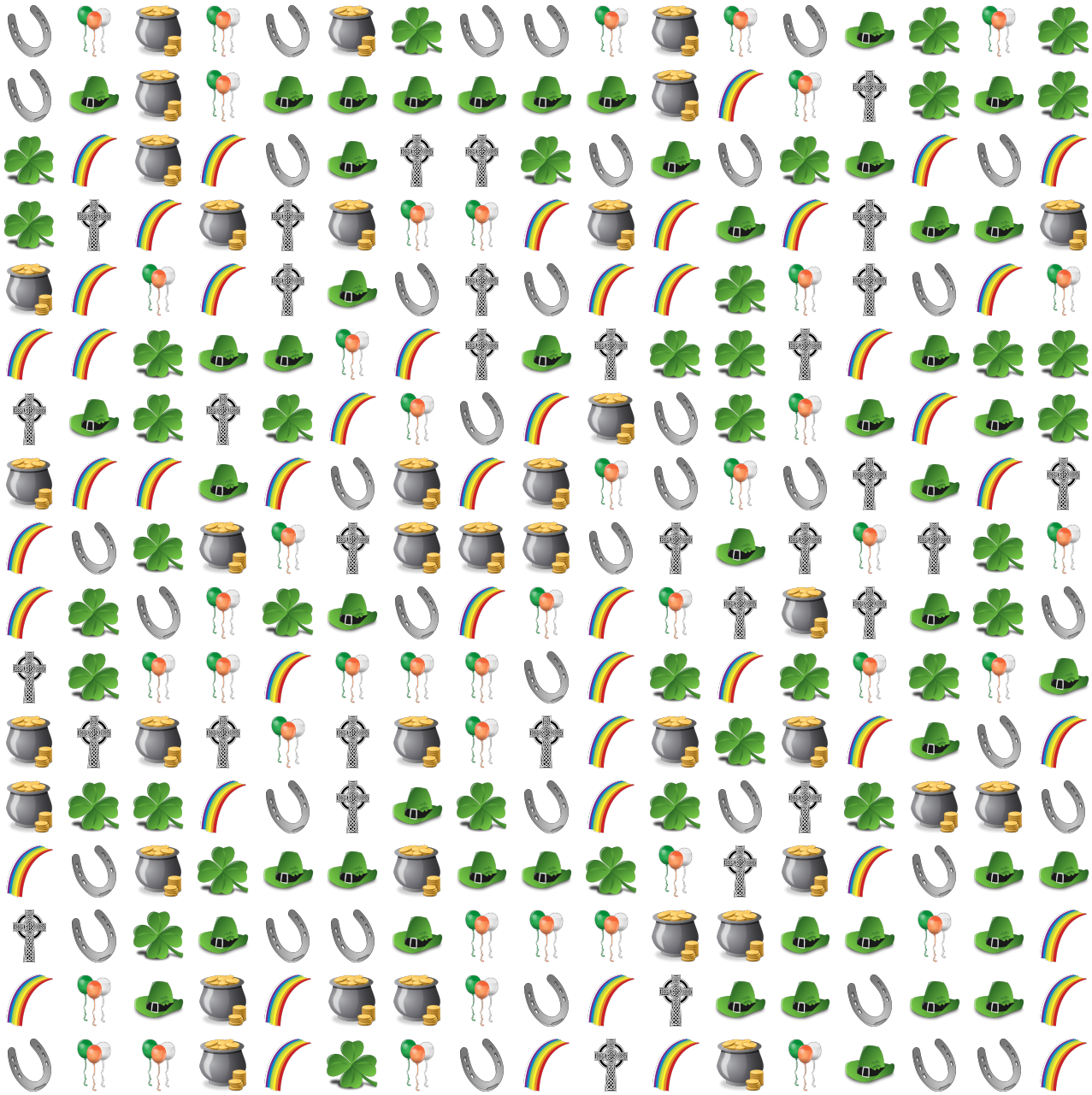

Count how many of each St. Patrick's Day item.

43	Bunches of Balloons	38	Pots of Gold	40	Horseshoes
38	Four Leaf Clovers	49	Rainbows		
48	Leprechaun Hats	33	Celtic Crosses		

Happy St. Patrick's Day from Math-Drills.com!

St. Patrick's Day Super Scatter (E)

Name: _____ Date: _____

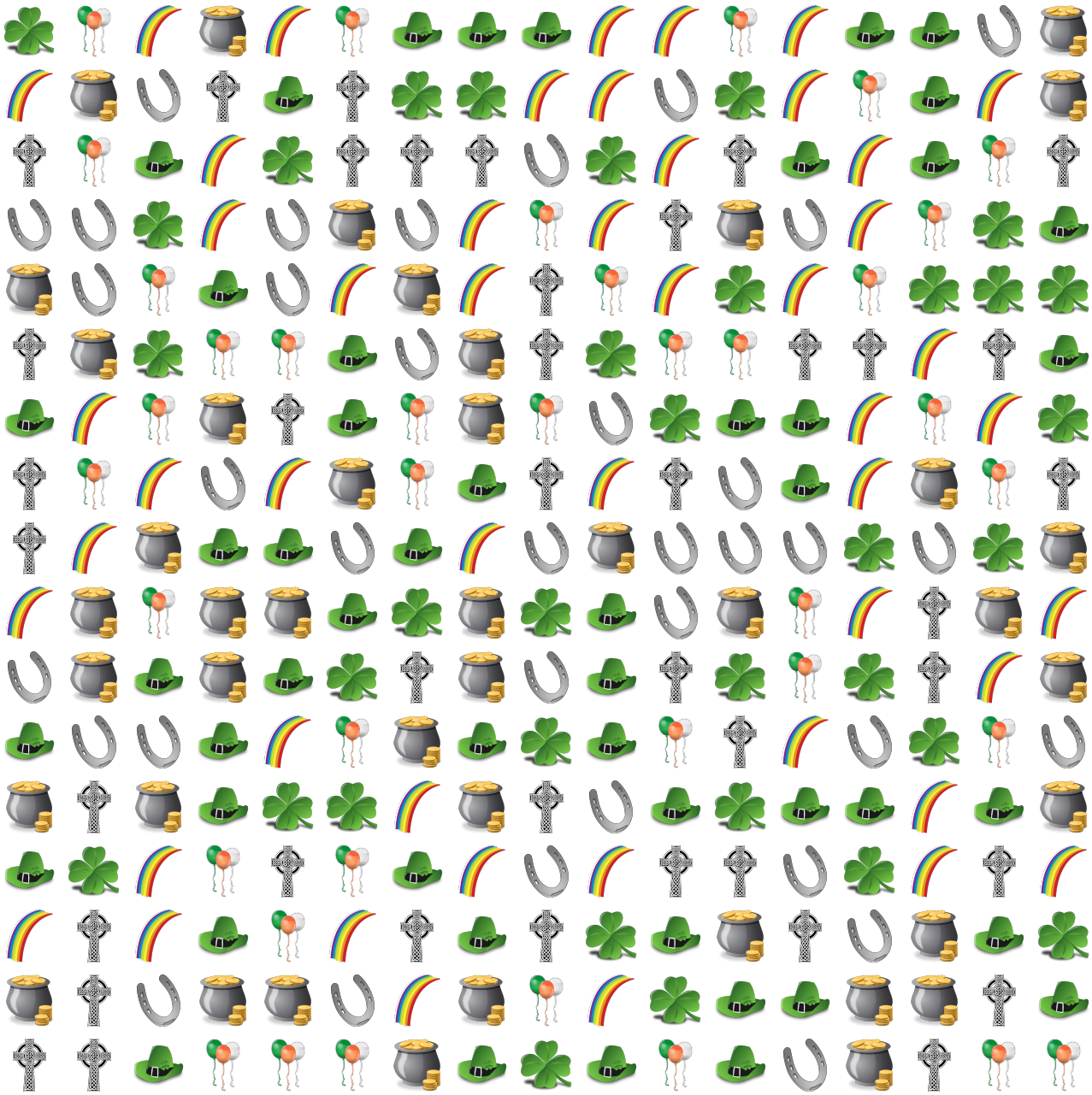

Count how many of each St. Patrick's Day item.

	Bunches of Balloons		Pots of Gold		Horseshoes
	Four Leaf Clovers		Rainbows		
	Leprechaun Hats		Celtic Crosses		

St. Patrick's Day Super Scatter (E) Answers

Name: _____ Date: _____

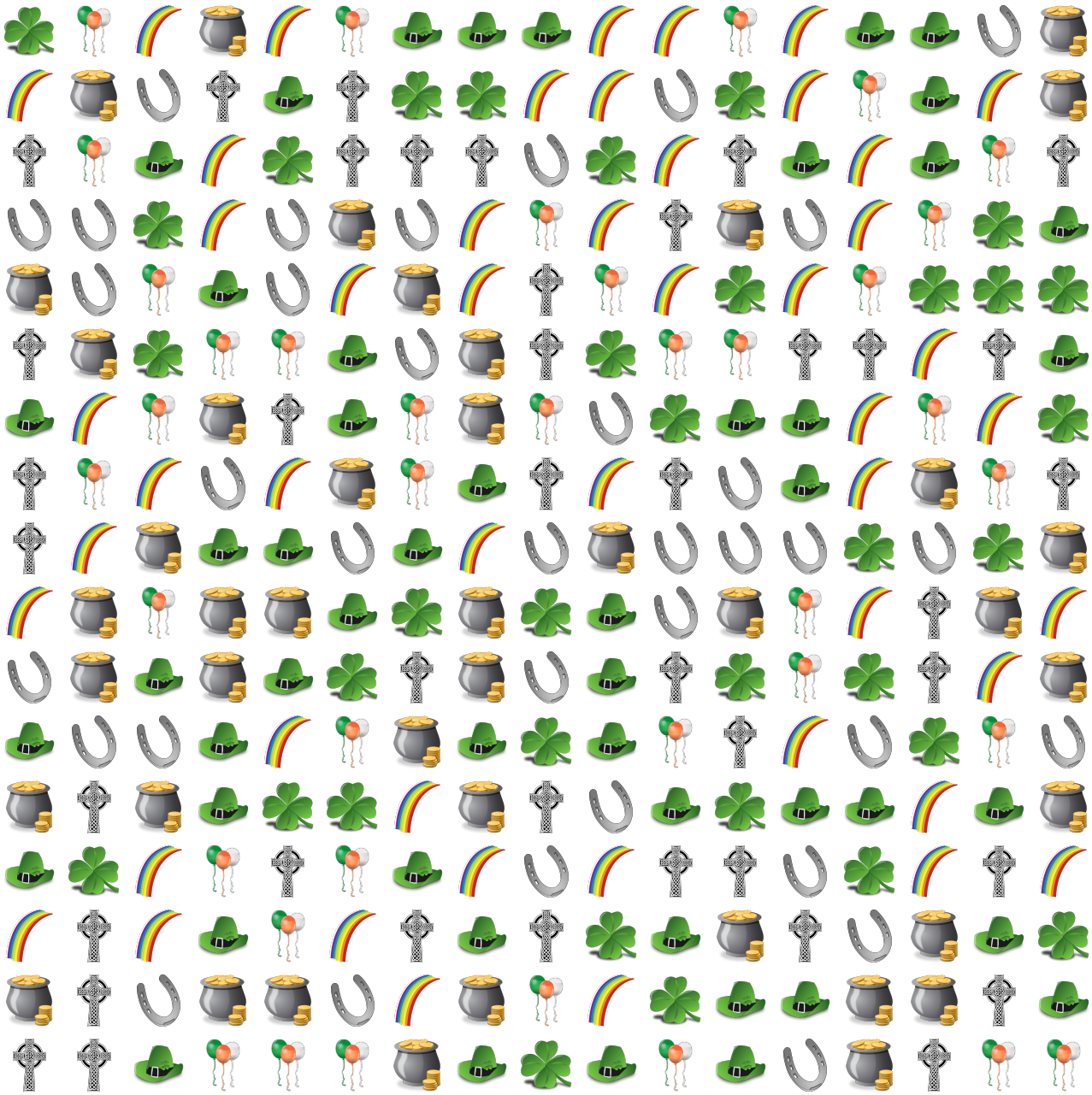

Count how many of each St. Patrick's Day item.

38	Bunches of Balloons	42	Pots of Gold	35	Horseshoes
34	Four Leaf Clovers	49	Rainbows		
50	Leprechaun Hats	41	Celtic Crosses		

St. Patrick's Day Super Scatter (F)

Name: _____ Date: _____

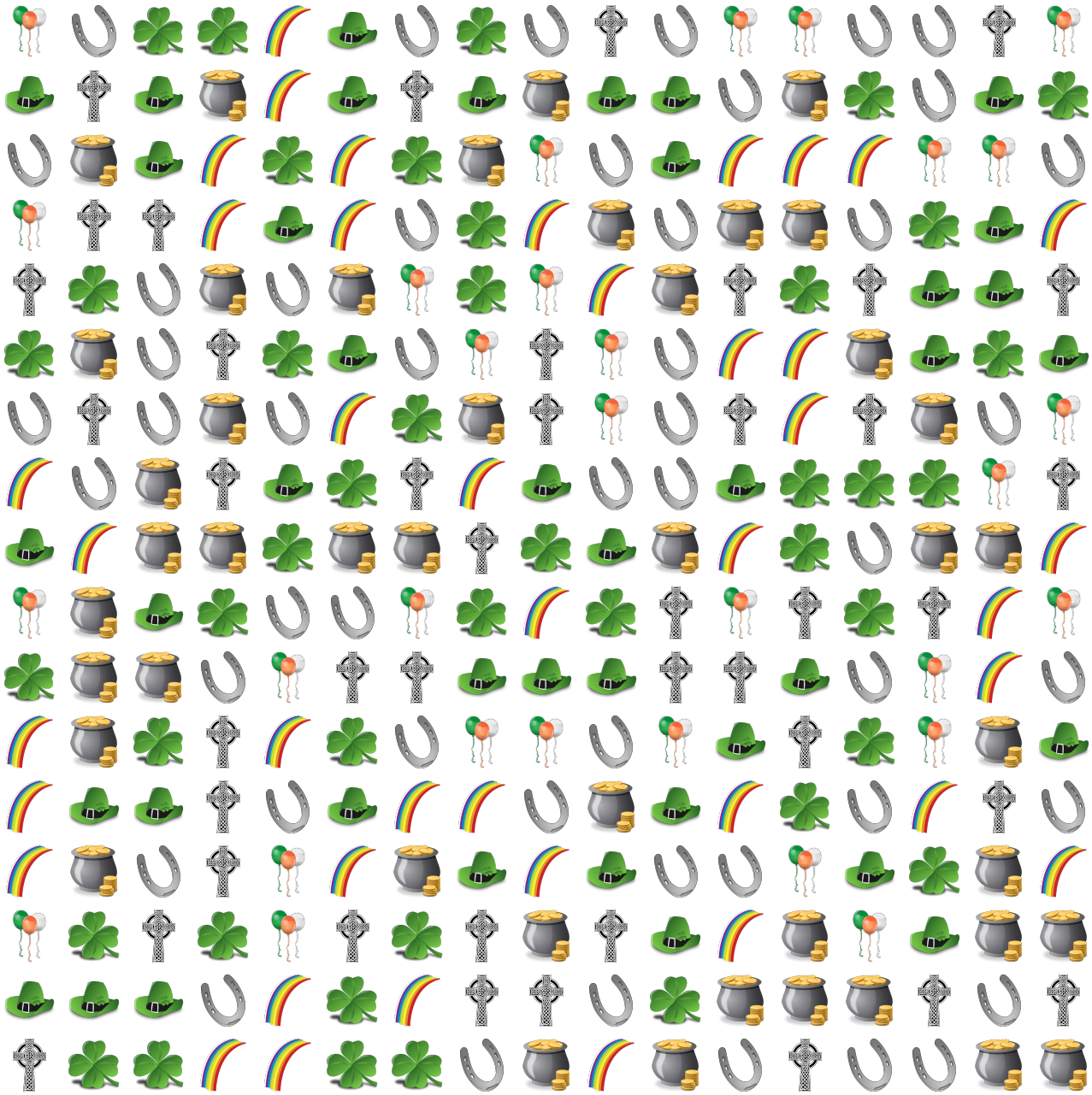

Count how many of each St. Patrick's Day item.

	Bunches of Balloons		Pots of Gold		Horseshoes
	Four Leaf Clovers		Rainbows		
	Leprechaun Hats		Celtic Crosses		

St. Patrick's Day Super Scatter (F) Answers

Name: _____ Date: _____

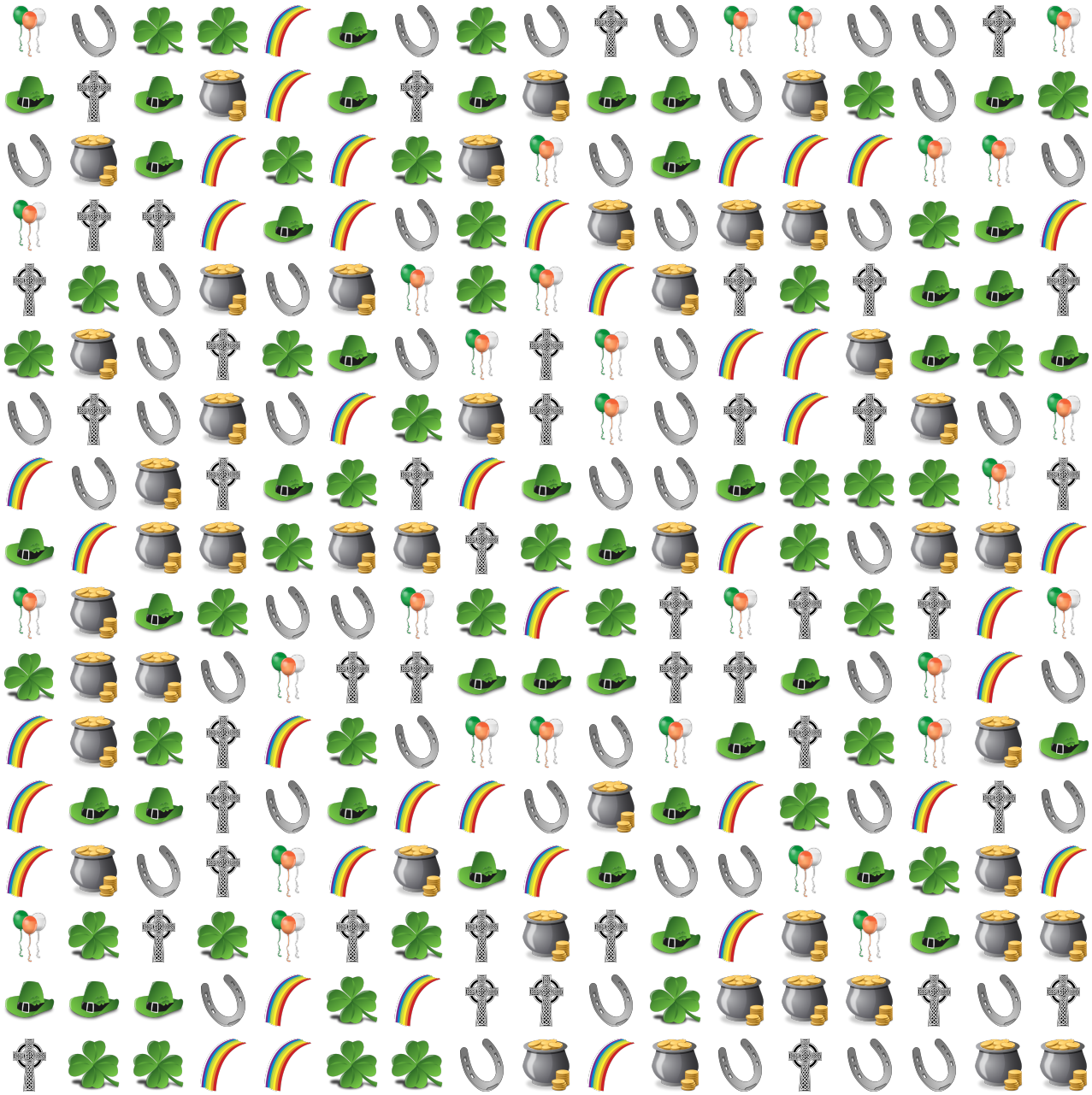

Count how many of each St. Patrick's Day item.

30	Bunches of Balloons	44	Pots of Gold	49	Horseshoes
42	Four Leaf Clovers	41	Rainbows		
41	Leprechaun Hats	42	Celtic Crosses		

St. Patrick's Day Super Scatter (G)

Name: _____ Date: _____

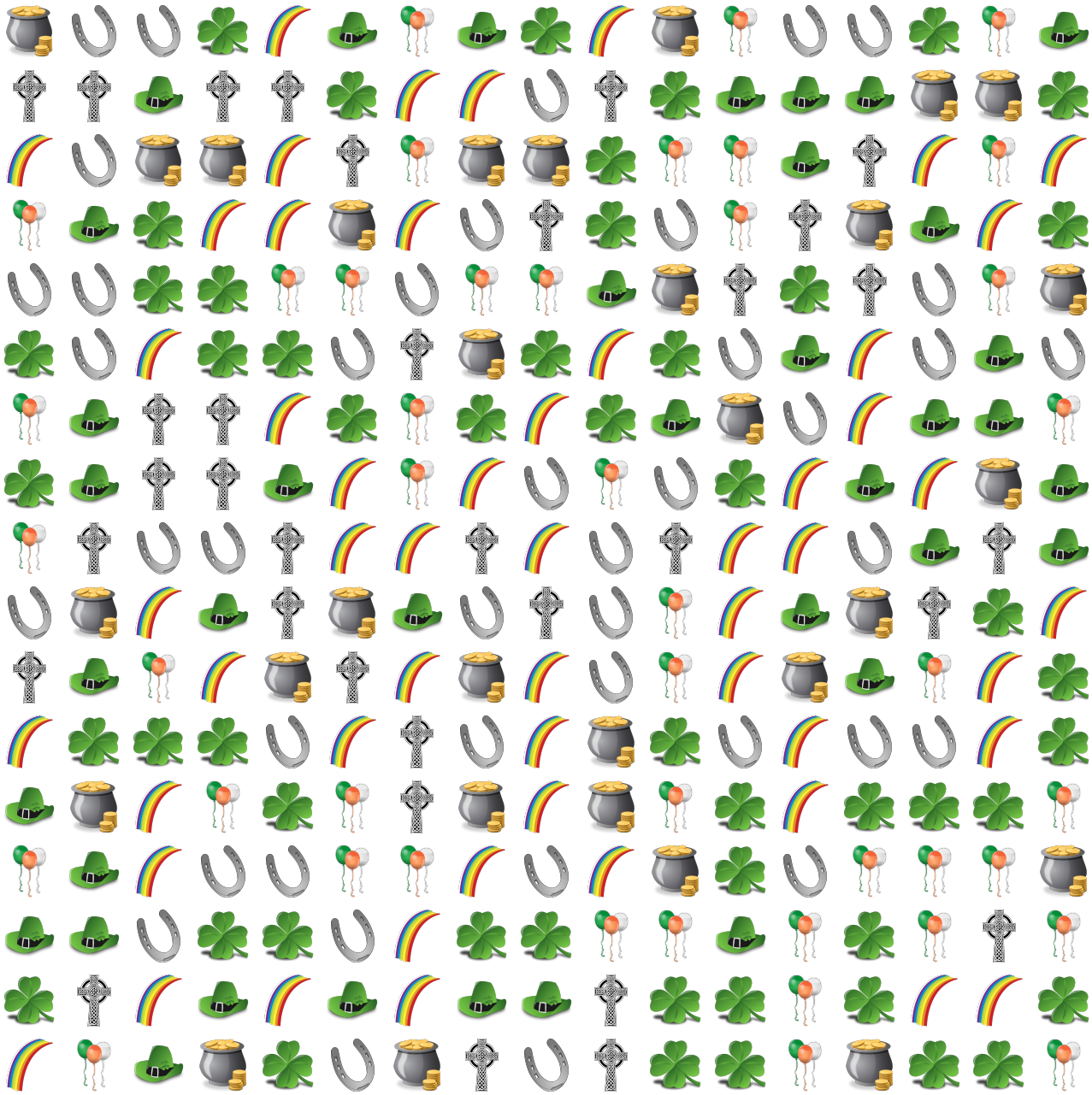

Count how many of each St. Patrick's Day item.

	Bunches of Balloons		Pots of Gold		Horseshoes
	Four Leaf Clovers		Rainbows		
	Leprechaun Hats		Celtic Crosses		

St. Patrick's Day Super Scatter (G) Answers

Name: _____ Date: _____

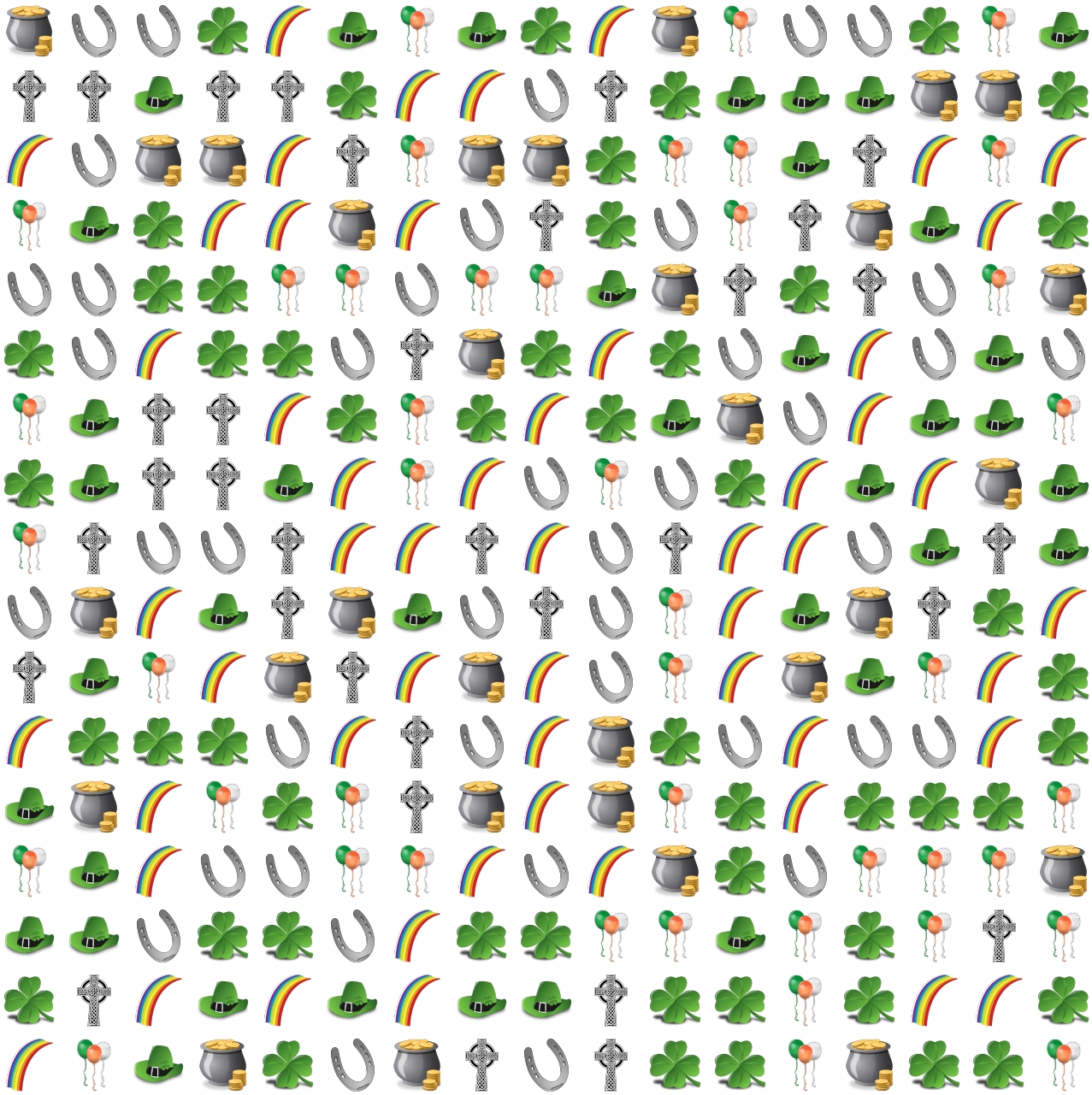

Count how many of each St. Patrick's Day item.

43	Bunches of Balloons	30	Pots of Gold	41	Horseshoes
51	Four Leaf Clovers	53	Rainbows		
38	Leprechaun Hats	33	Celtic Crosses		

St. Patrick's Day Super Scatter (H)

Name: _____ Date: _____

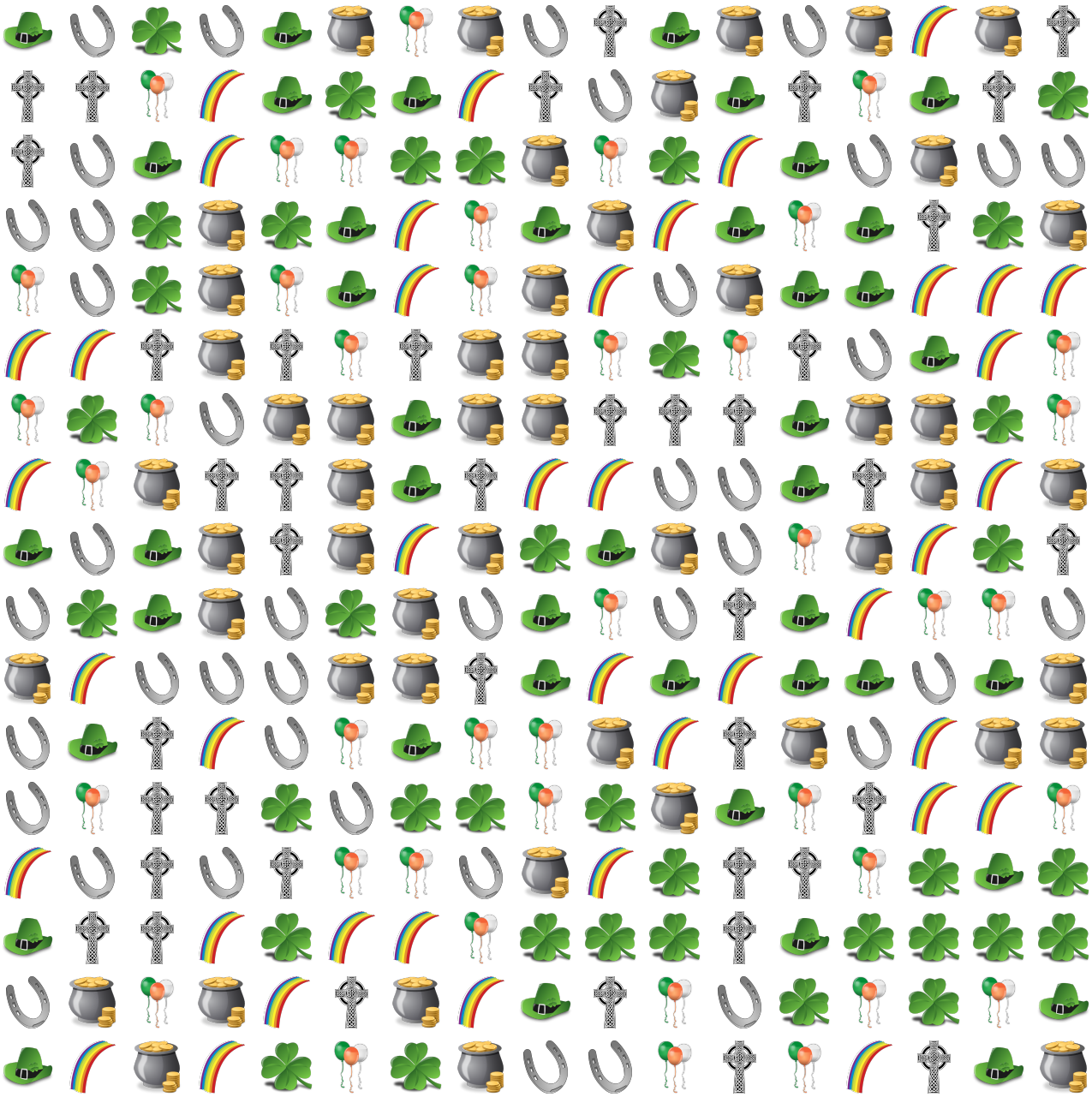

Count how many of each St. Patrick's Day item.

	Bunches of Balloons		Pots of Gold		Horseshoes
	Four Leaf Clovers		Rainbows		
	Leprechaun Hats		Celtic Crosses		

St. Patrick's Day Super Scatter (H) Answers

Name: _____ Date: _____

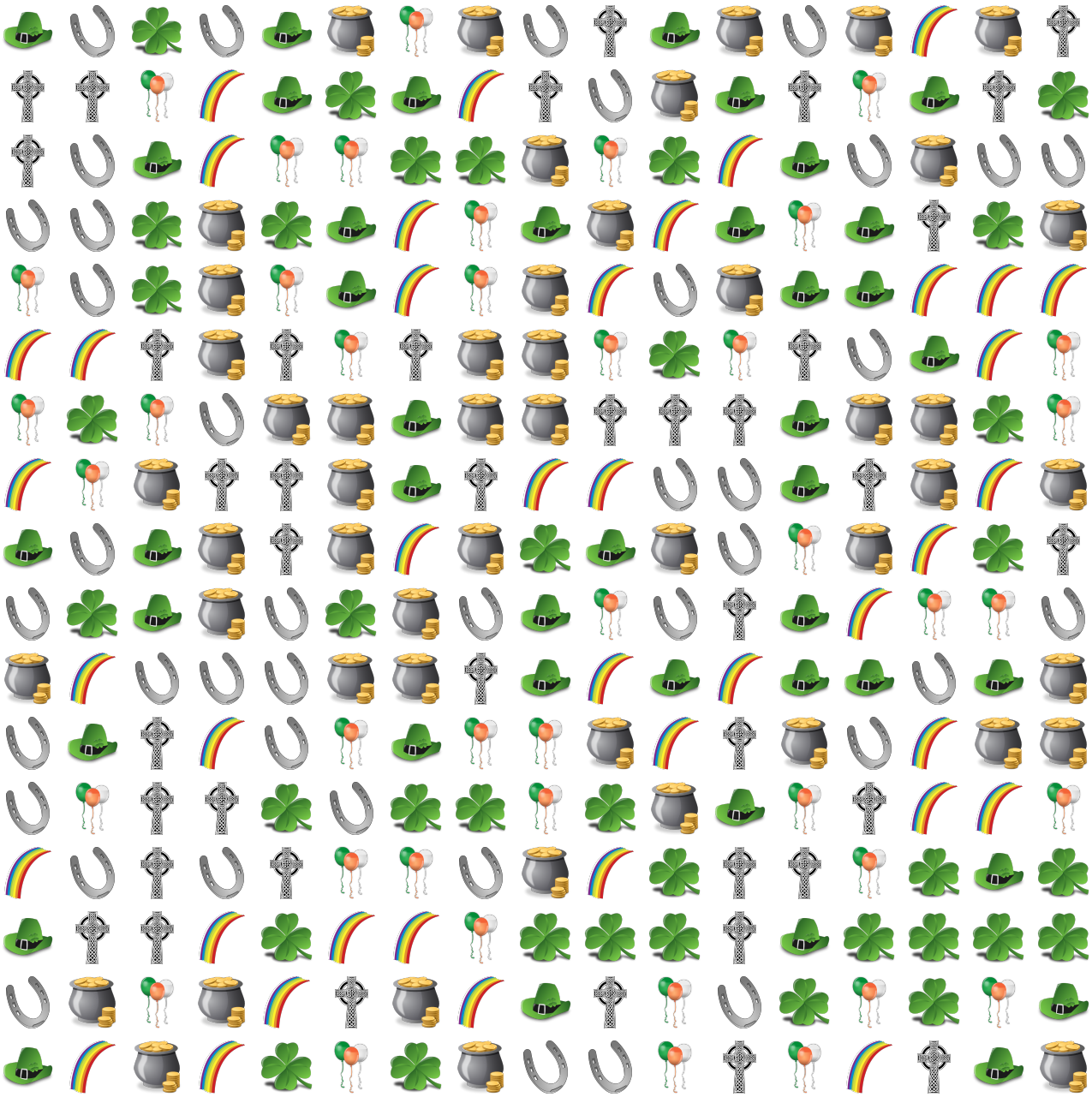

Count how many of each St. Patrick's Day item.

41	Bunches of Balloons	50	Pots of Gold	40	Horseshoes
36	Four Leaf Clovers	40	Rainbows		
42	Leprechaun Hats	40	Celtic Crosses		

Happy St. Patrick's Day from Math-Drills.com!

St. Patrick's Day Super Scatter (1)

Name: _____ Date: _____

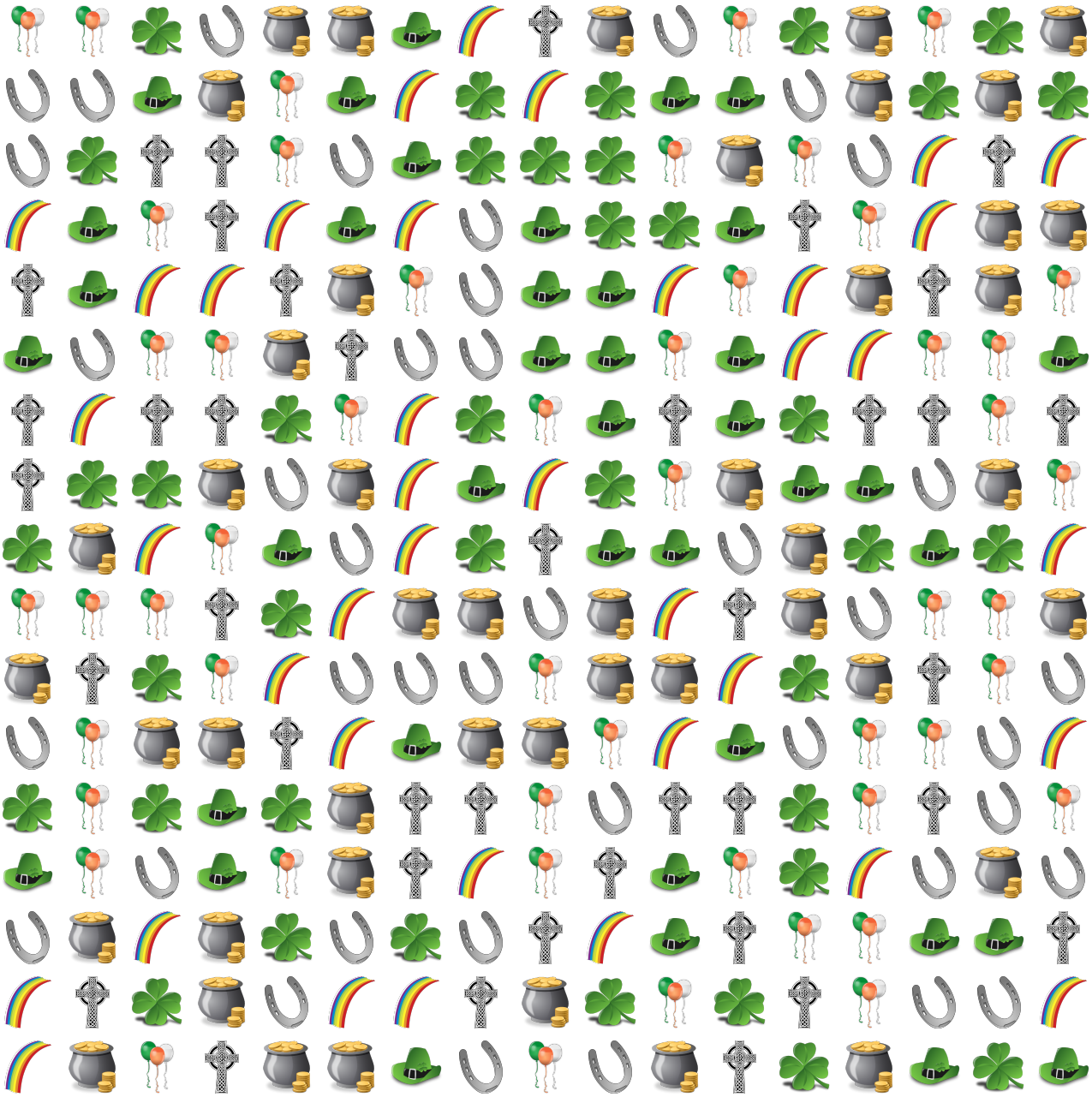

Count how many of each St. Patrick's Day item.

	Bunches of Balloons		Pots of Gold		Horseshoes
	Four Leaf Clovers		Rainbows		
	Leprechaun Hats		Celtic Crosses		

St. Patrick's Day Super Scatter (1) Answers

Name: _____ Date: _____

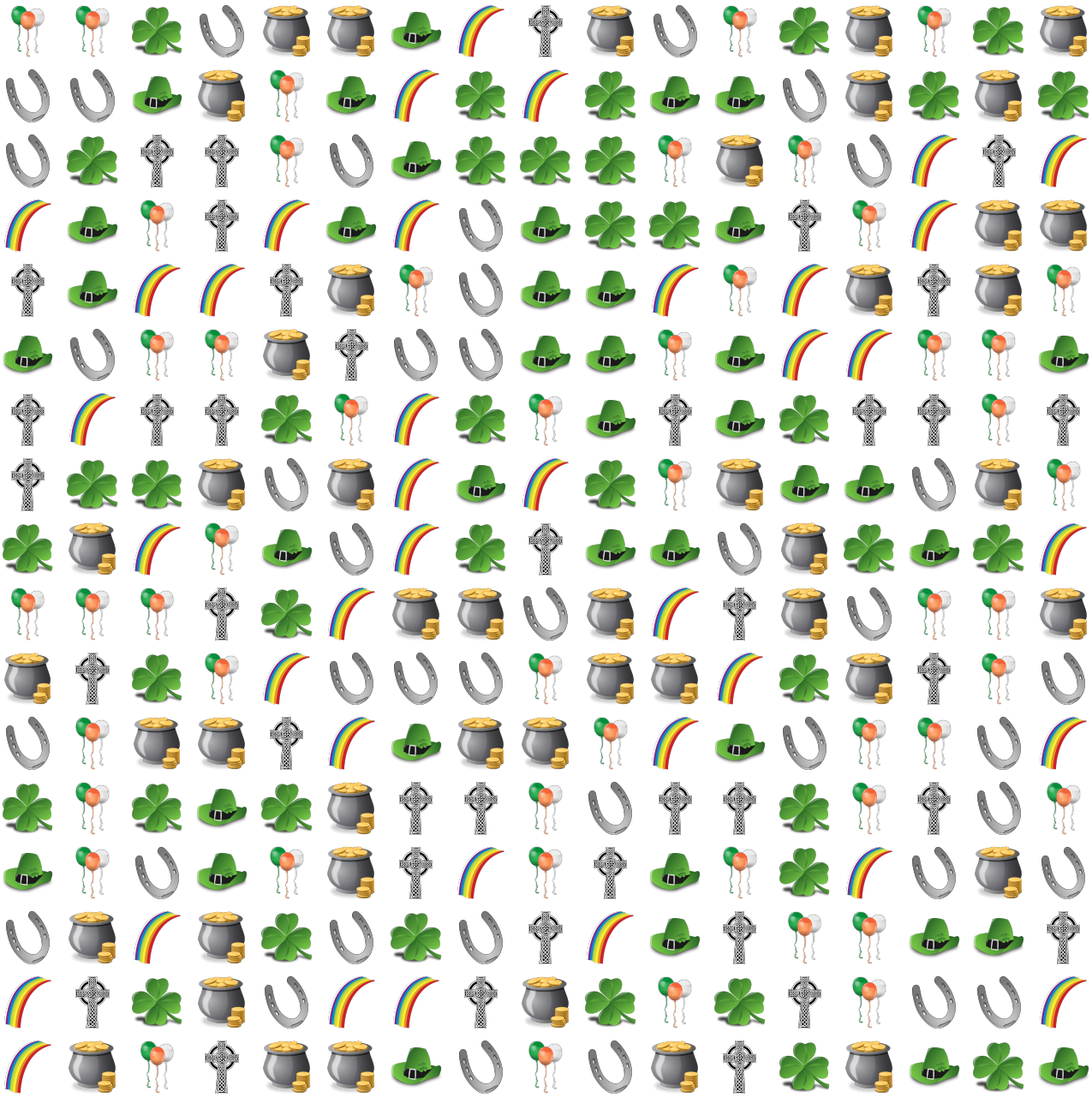

Count how many of each St. Patrick's Day item.

50	Bunches of Balloons	46	Pots of Gold	39	Horseshoes
38	Four Leaf Clovers	38	Rainbows		
39	Leprechaun Hats	39	Celtic Crosses		

St. Patrick's Day Super Scatter (J)

Name: _____ Date: _____

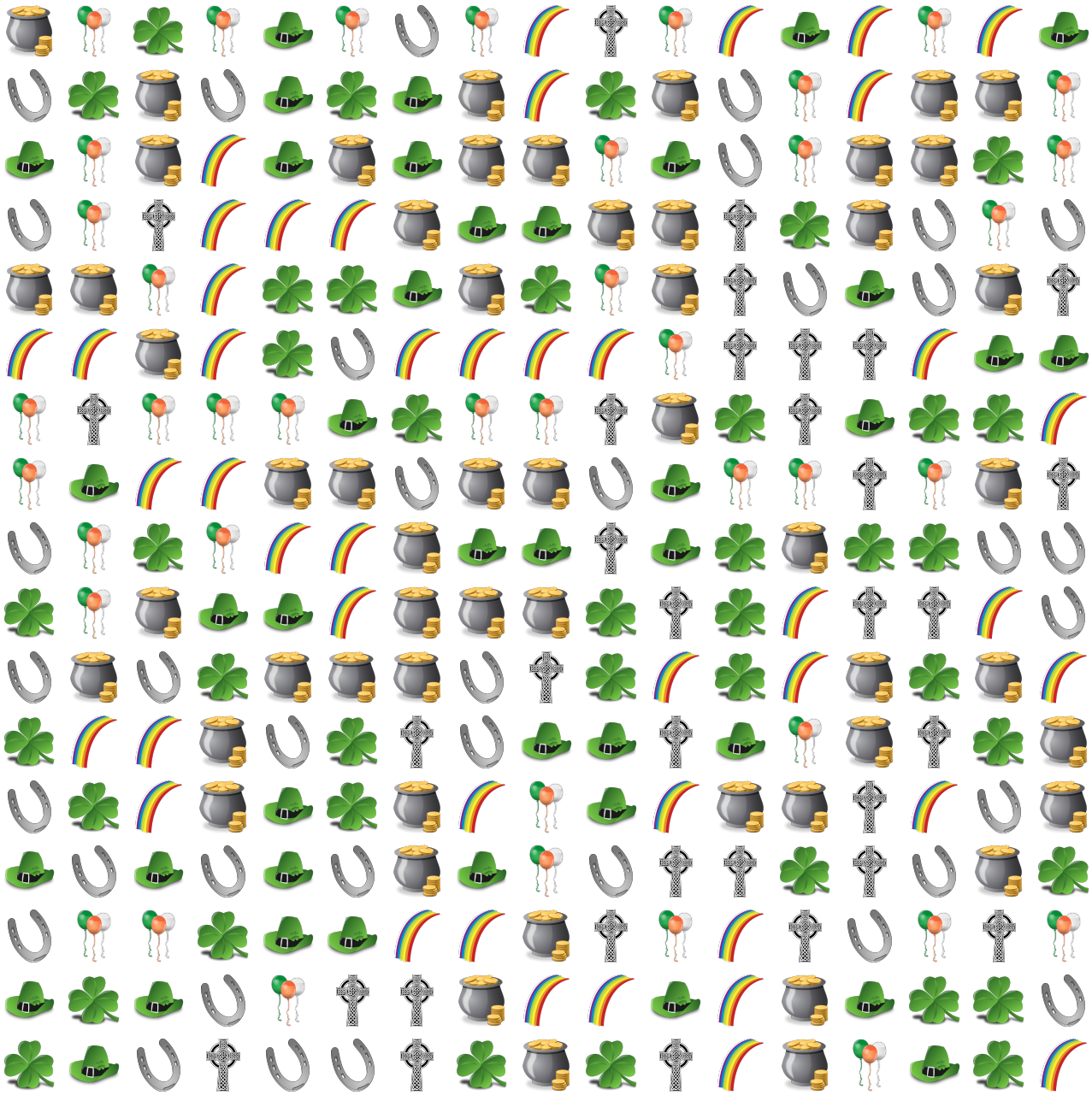

Count how many of each St. Patrick's Day item.

	Bunches of Balloons		Pots of Gold		Horseshoes
	Four Leaf Clovers		Rainbows		
	Leprechaun Hats		Celtic Crosses		

St. Patrick's Day Super Scatter (J) Answers

Name: _____ Date: _____

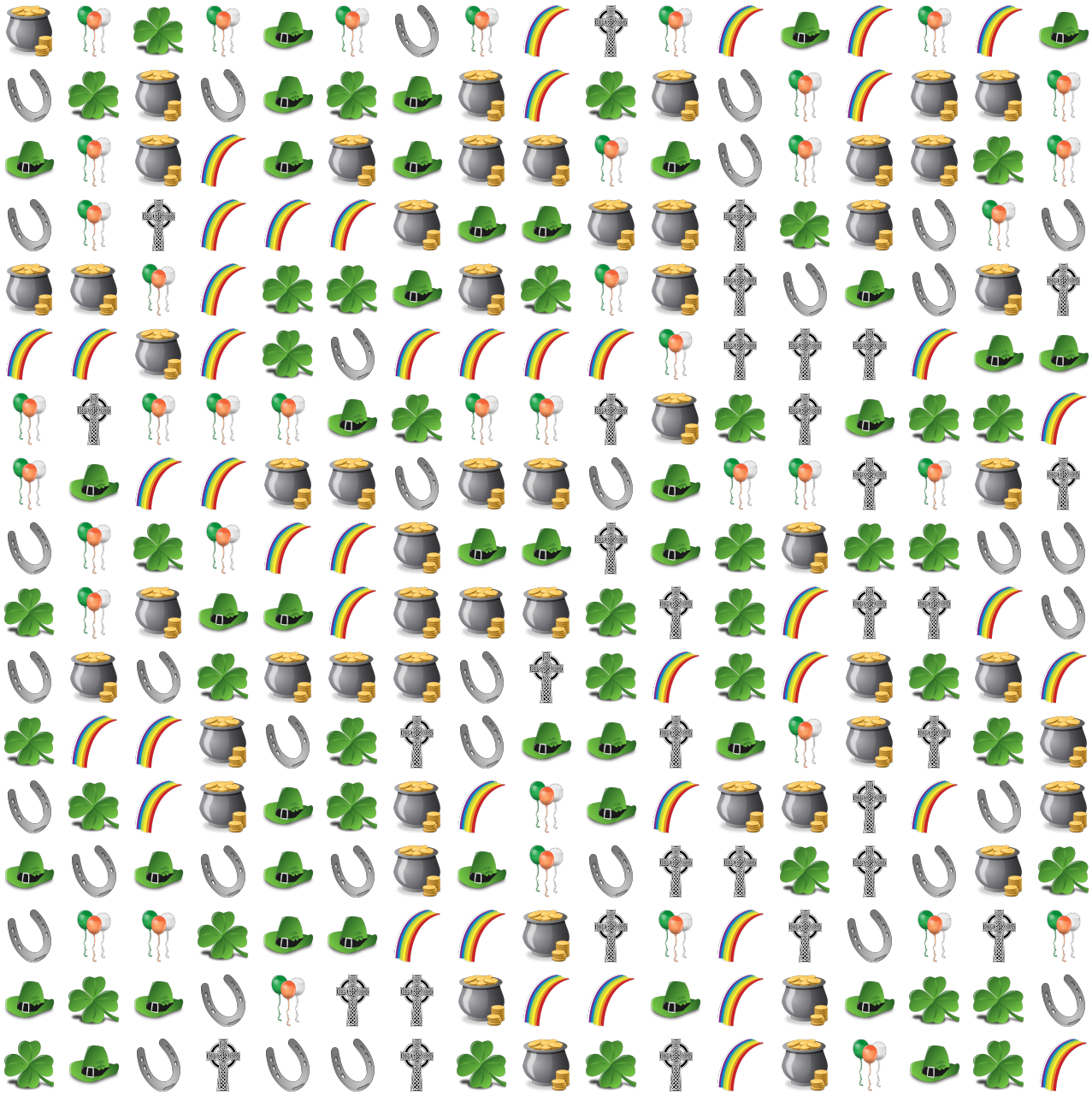

Count how many of each St. Patrick's Day item.

40	Bunches of Balloons	55	Pots of Gold	36	Horseshoes
40	Four Leaf Clovers	44	Rainbows		
41	Leprechaun Hats	33	Celtic Crosses		