Comparing Shamrock Numbers (C)

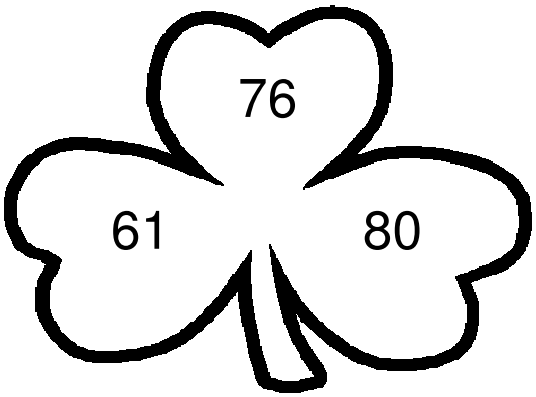

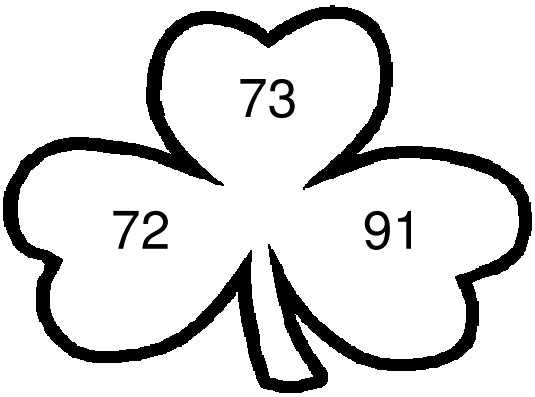

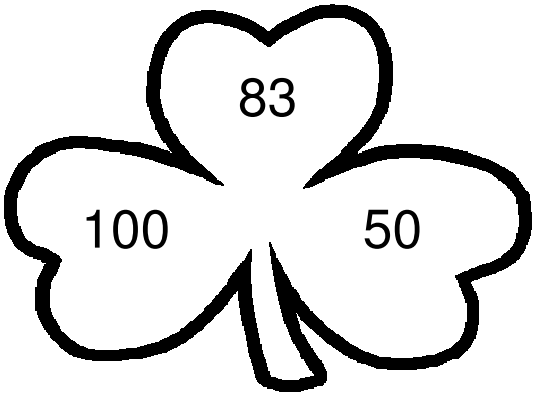

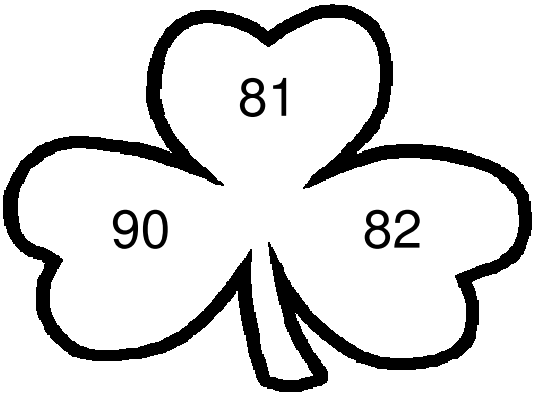

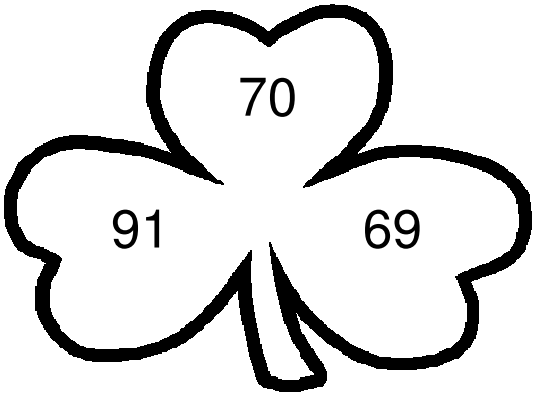

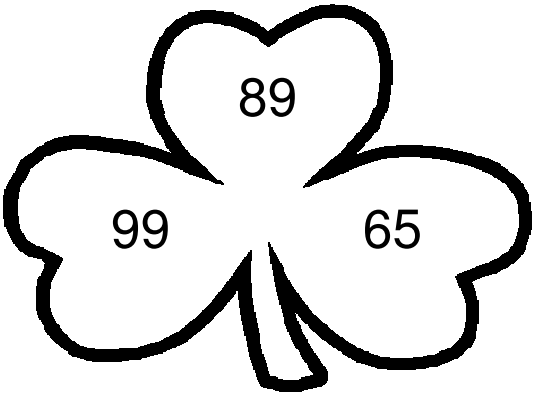

Instructions: Circle the greatest number in each shamrock.

Happy St. Patrick's Day from http://www.math-drills.com

Comparing Shamrock Numbers (C) Answers

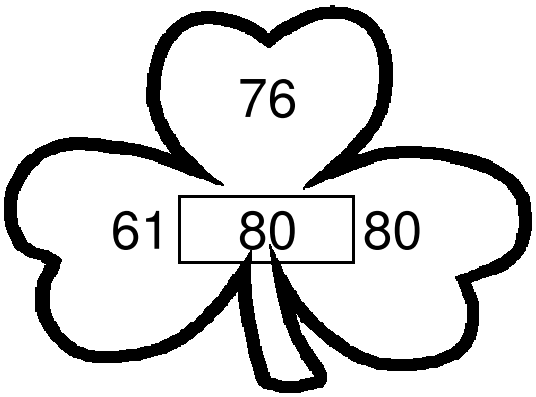

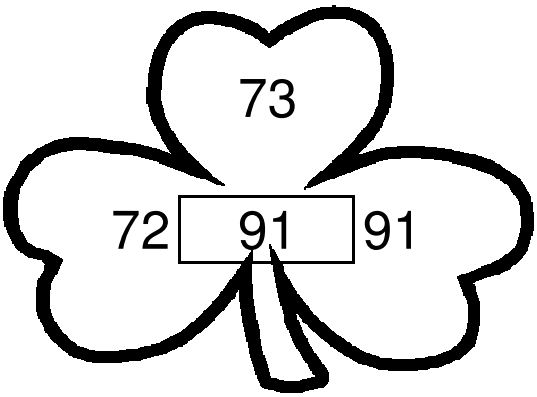

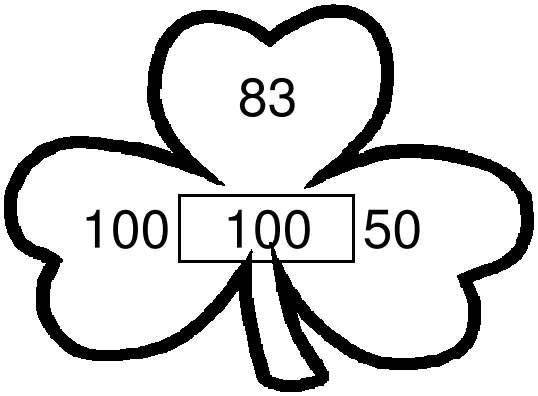

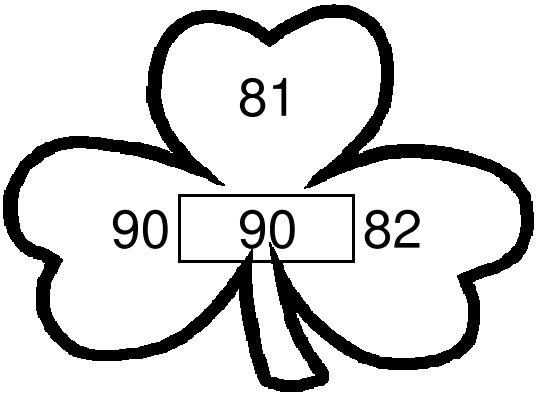

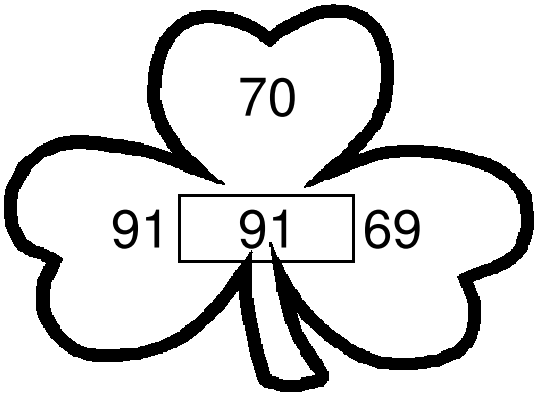

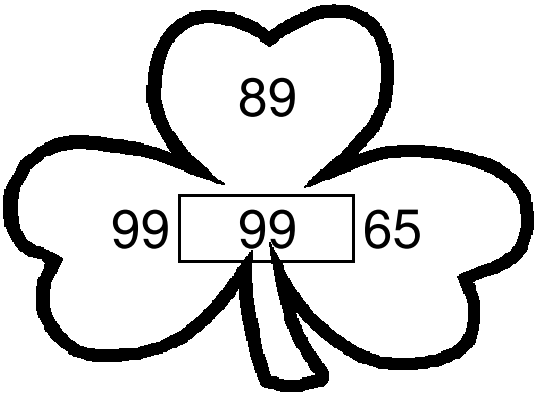

Instructions: Circle the greatest number in each shamrock.

Happy St. Patrick's Day from http://www.math-drills.com