Interpreting Circle Graphs (H)

Answer the questions about the circle graph.

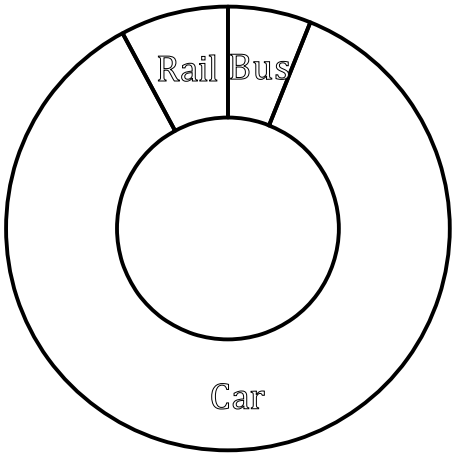

Inland Passenger Transport
Germany 2009

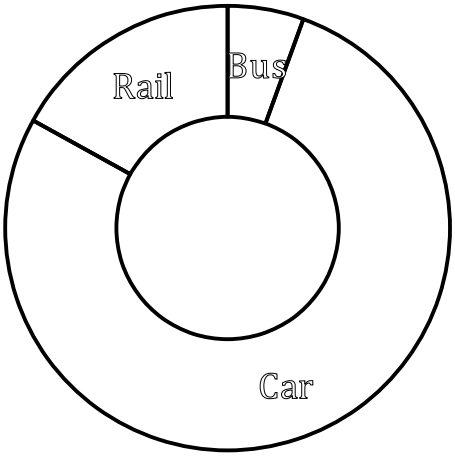

Inland Passenger Transport
Switzerland 2009

Source of data: http://stats.oecd.org

Interpreting Circle Graphs (H) Answers

Answer the questions about the circle graph.

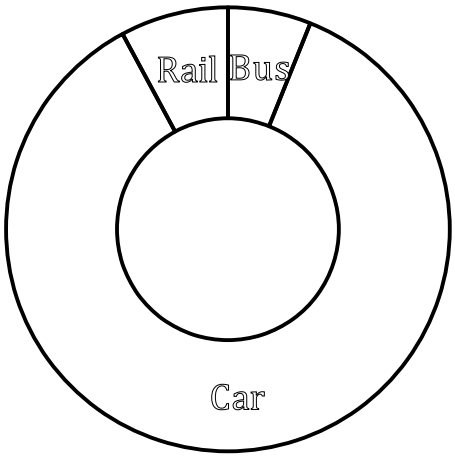

Inland Passenger Transport
Germany 2009

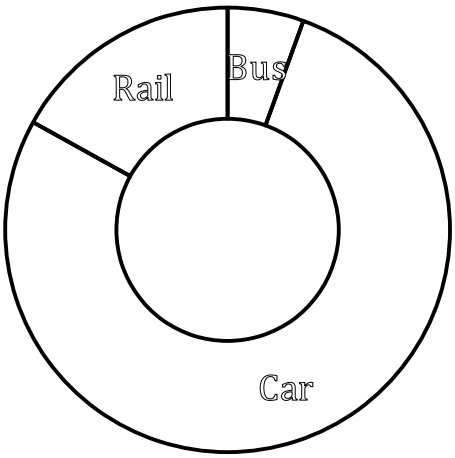

Inland Passenger Transport
Switzerland 2009

Source of data: http://stats.oecd.org