Reading Time on Analog Clocks (A)

Name: _____ Date: _____

Read each time and write it in the space under the clock.

1.
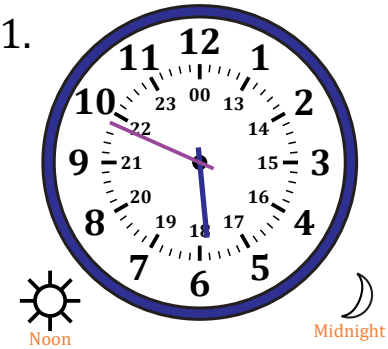

_____

2.
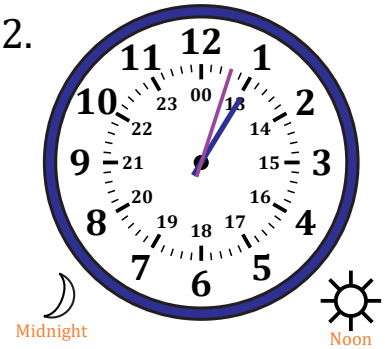

_____

3.
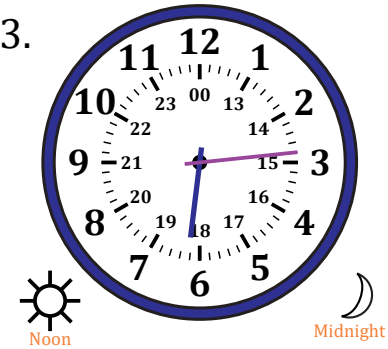

_____

4.
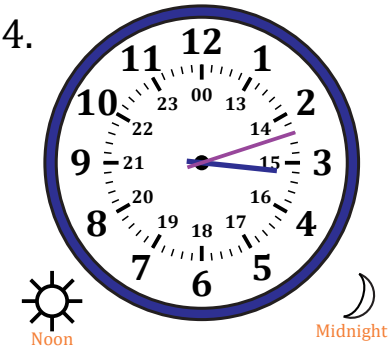

_____

5.
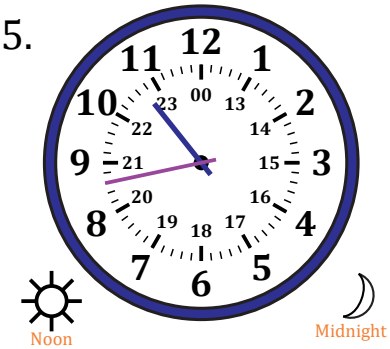

_____

6.
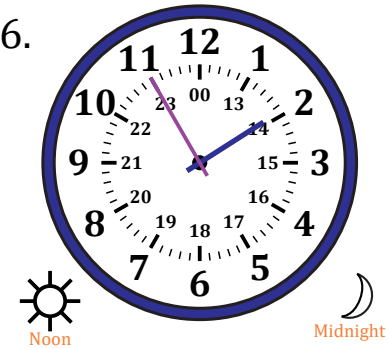

_____

7.
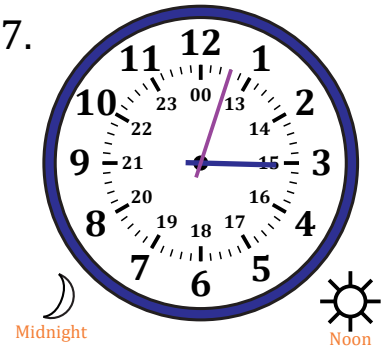

_____

8.
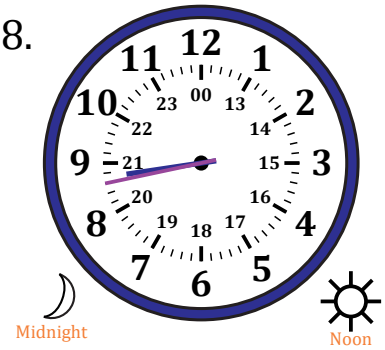

_____

9.
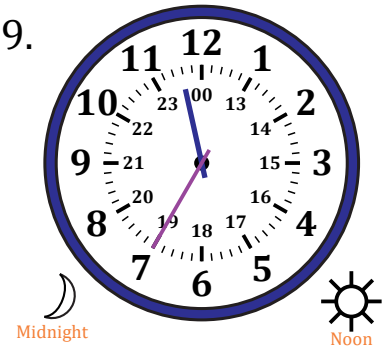

_____

10.
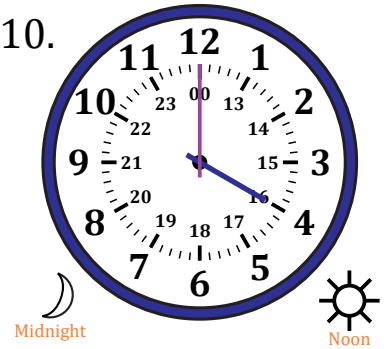

_____

11.
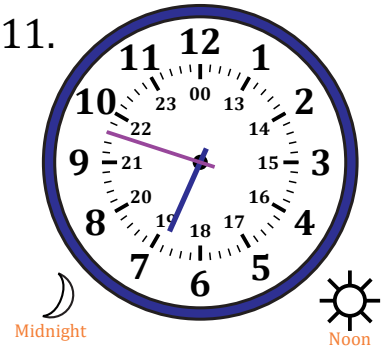

_____

12.
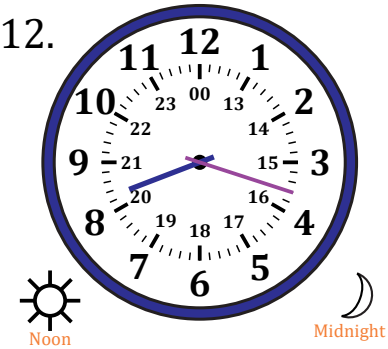

_____

Reading Time on Analog Clocks (A) Answers

Name: _____ Date: _____

Read each time and write it in the space under the clock.

1. 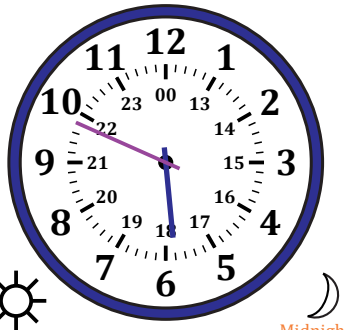

17:49

2. 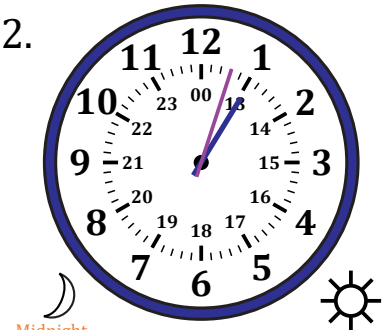

01:03

3. 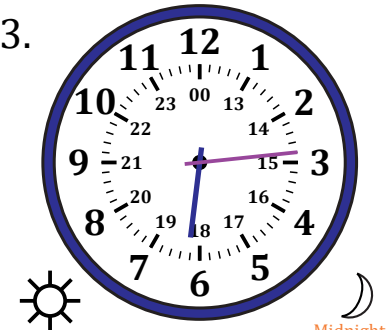

18:14

4. 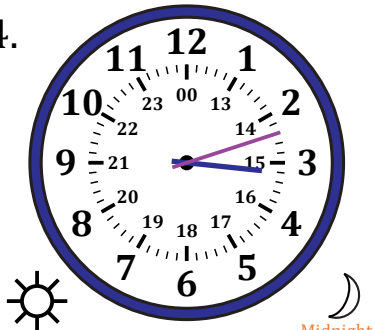

15:12

5. 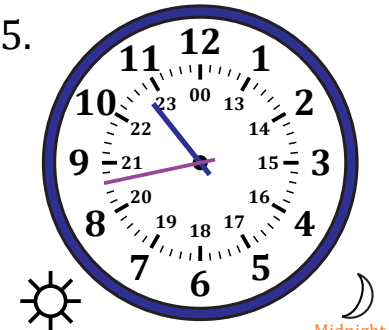

22:43

6. 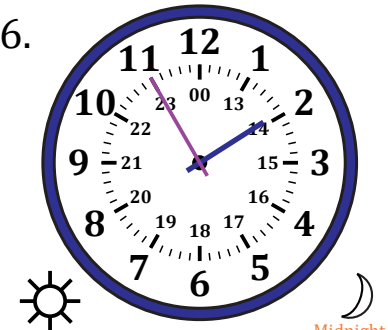

13:55

7. 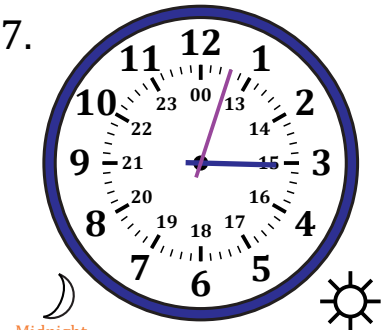

03:03

8. 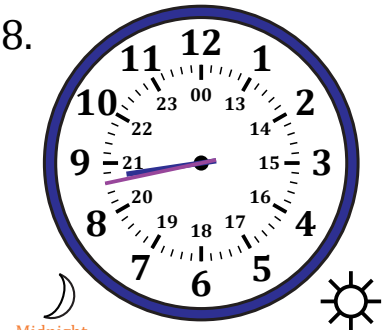

08:43

9. 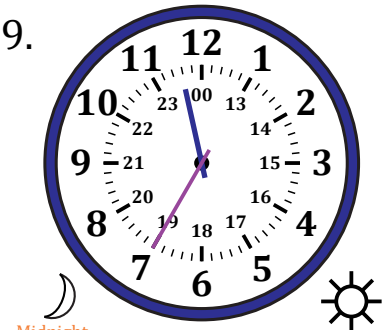

11:35

10. 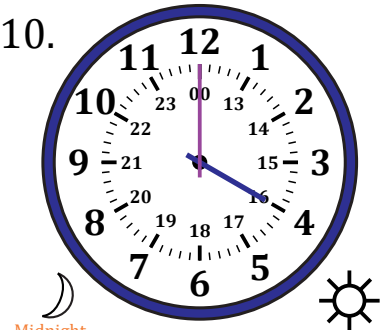

04:00

11. 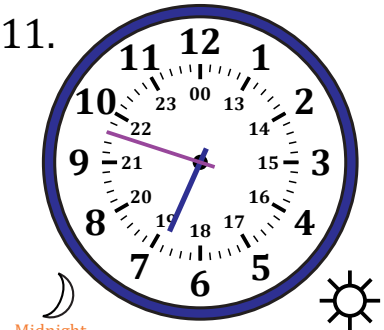

06:48

12. 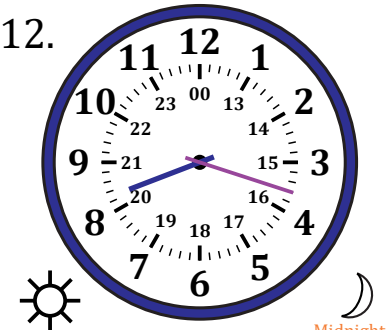

20:18