Reading Time on Analog Clocks (B)

Name: _____ Date: _____

Read each time and write it in the space under the clock.

1.
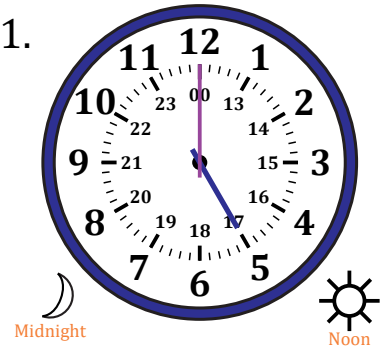

_____

2.
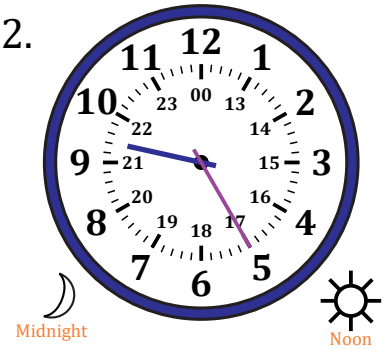

_____

3.
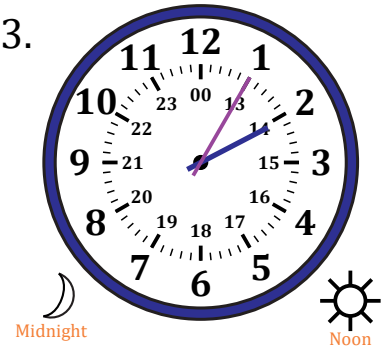

_____

4.
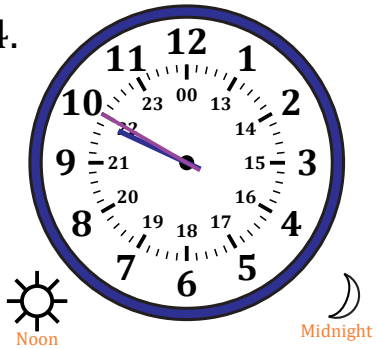

_____

5.
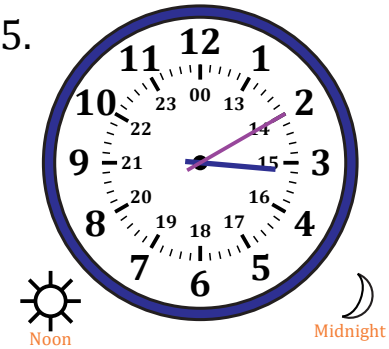

_____

6.
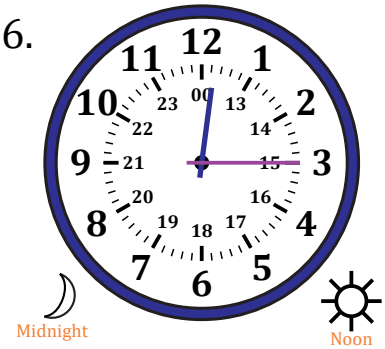

_____

7.
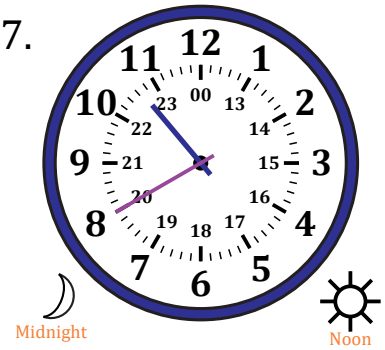

_____

8.
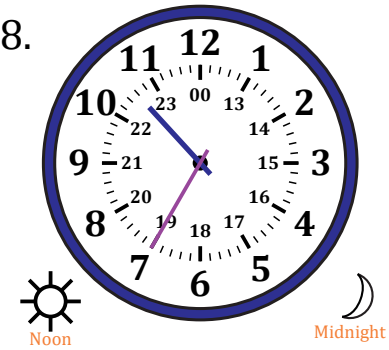

_____

9.
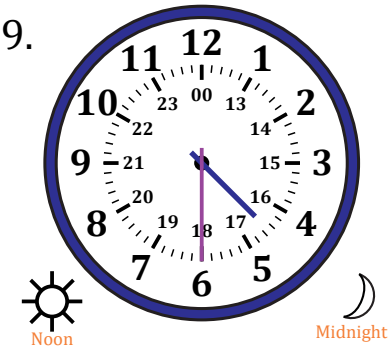

_____

10.
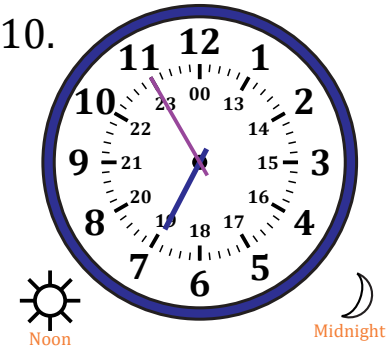

_____

11.
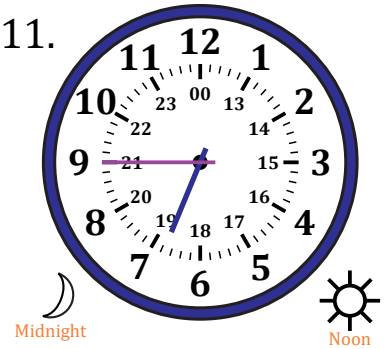

_____

12.
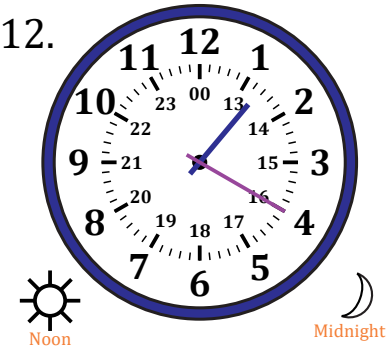

_____

Reading Time on Analog Clocks (B) Answers

Name: _____ Date: _____

Read each time and write it in the space under the clock.

1. 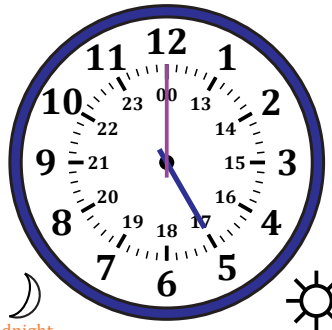

05:00

2. 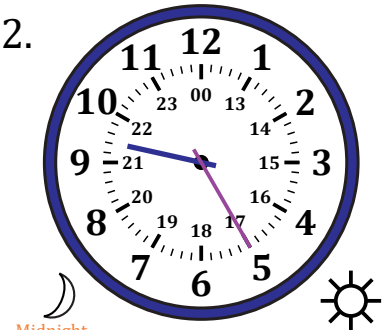

09:25

3. 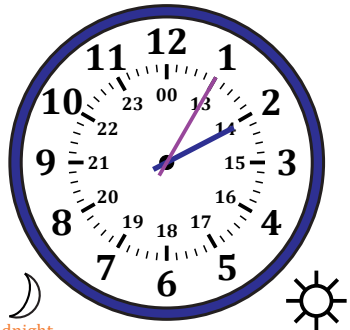

02:05

4. 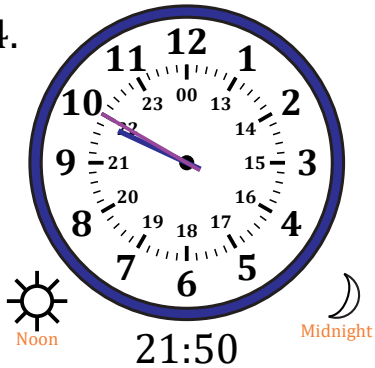

21:50

5. 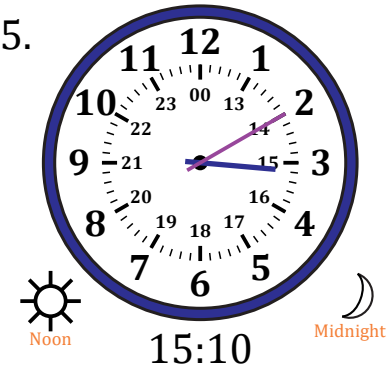

15:10

6. 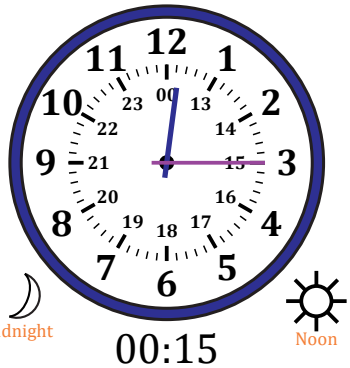

00:15

7. 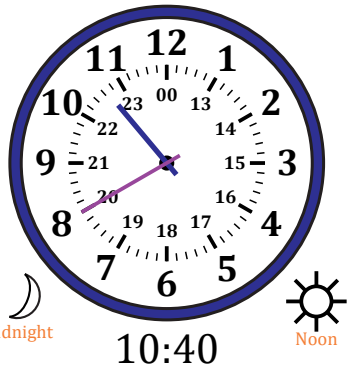

10:40

8. 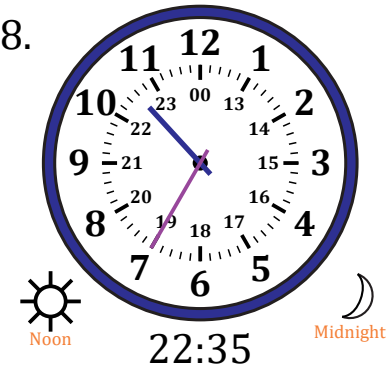

22:35

9. 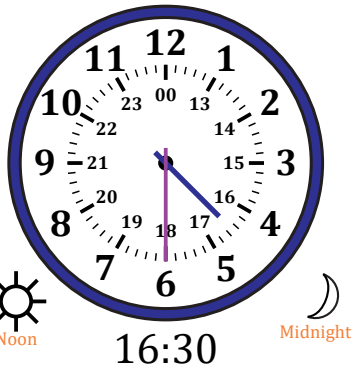

16:30

10. 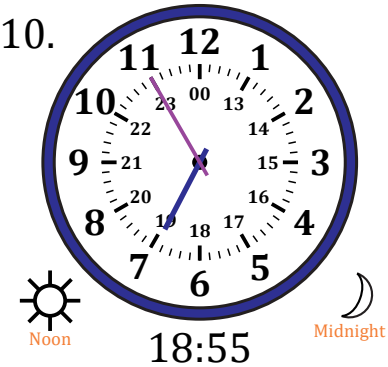

18:55

11. 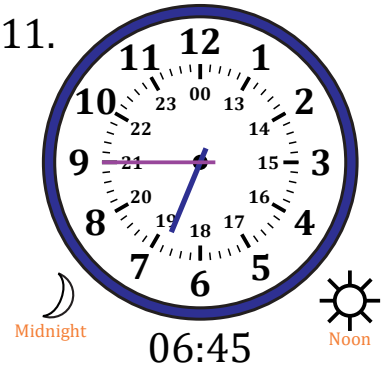

06:45

12. 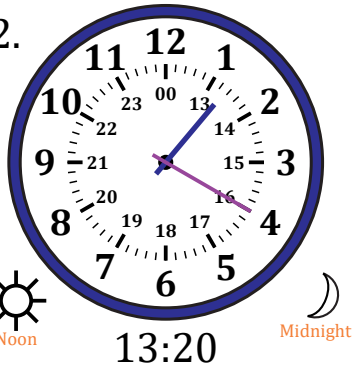

13:20