Reading Time on Analog Clocks (J)

Name: _____ Date: _____

Read each time and write it in the space under the clock.

1.
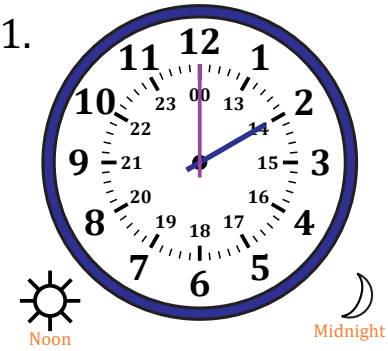

_____

2.
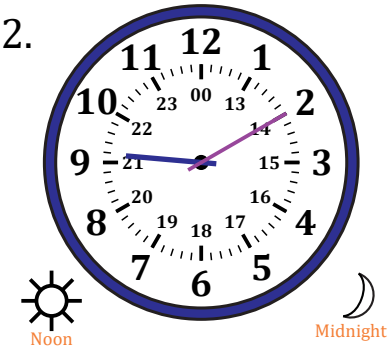

_____

3.
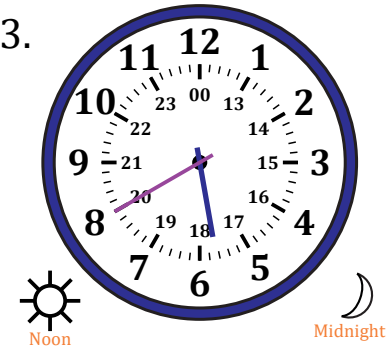

_____

4.
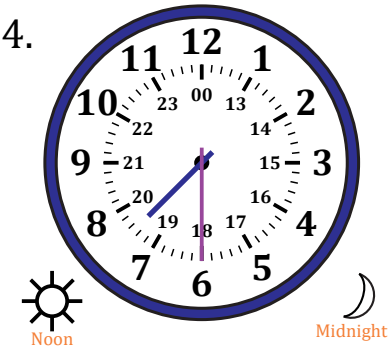

_____

5.
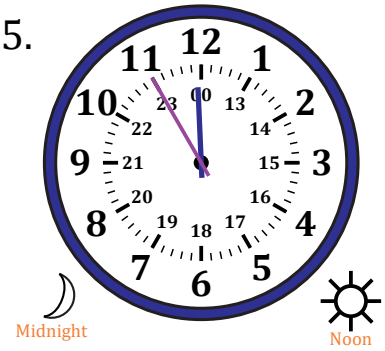

_____

6.
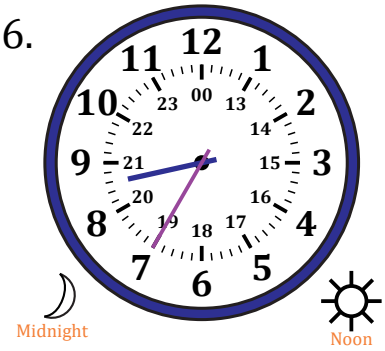

_____

7.
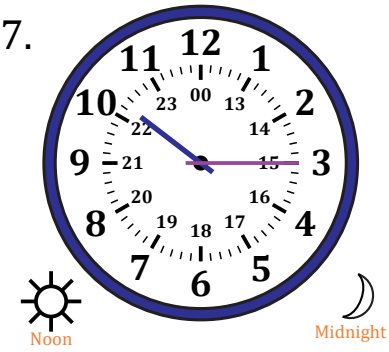

_____

8.
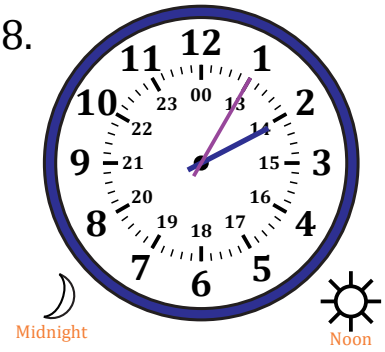

_____

9.
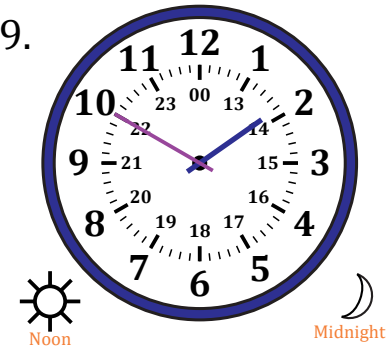

_____

10.
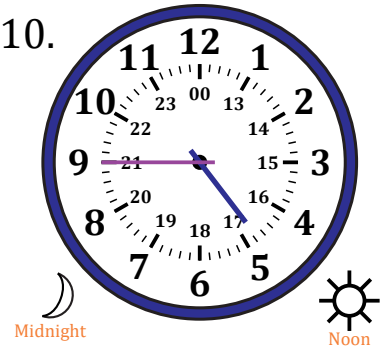

_____

11.
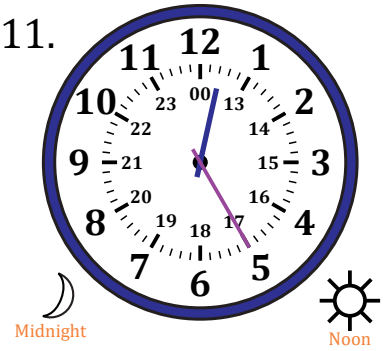

_____

12.
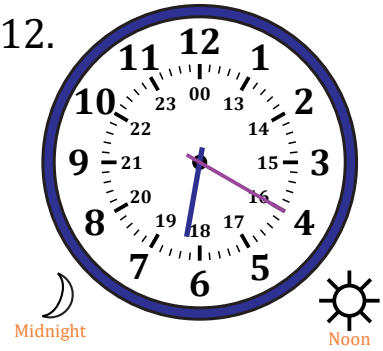

_____

Reading Time on Analog Clocks (J) Answers

Name: _____ Date: _____

Read each time and write it in the space under the clock.

1. 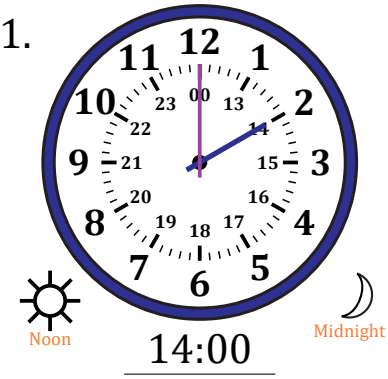

14:00

2. 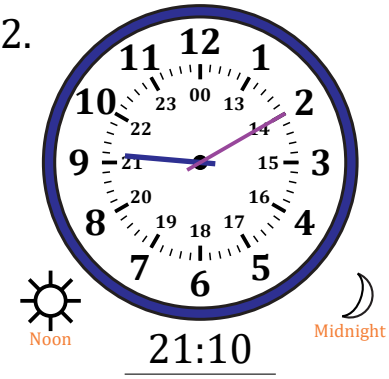

21:10

3. 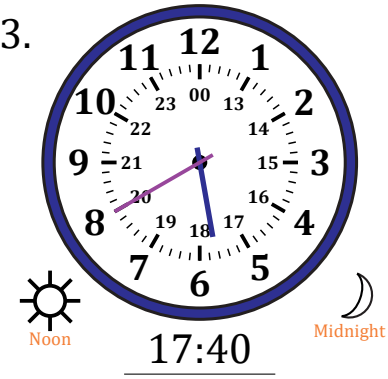

17:40

4. 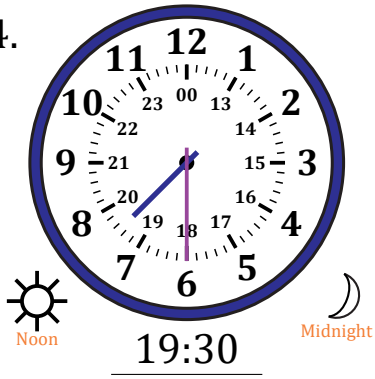

19:30

5. 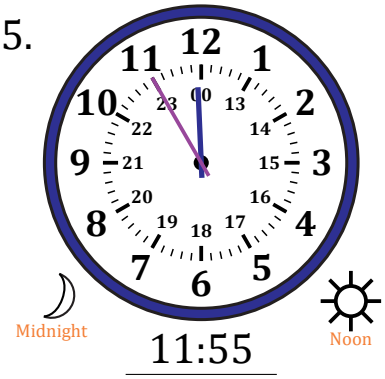

11:55

6. 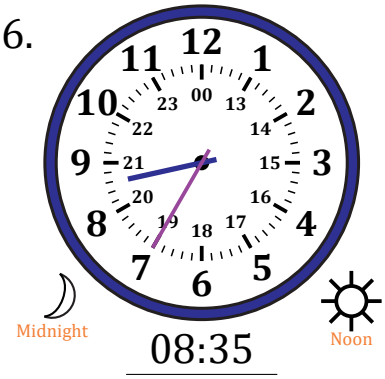

08:35

7. 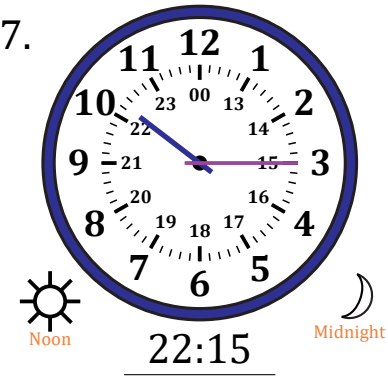

22:15

8. 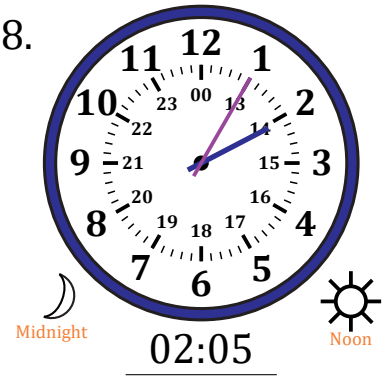

02:05

9. 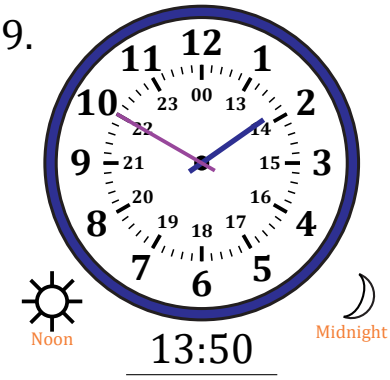

13:50

10. 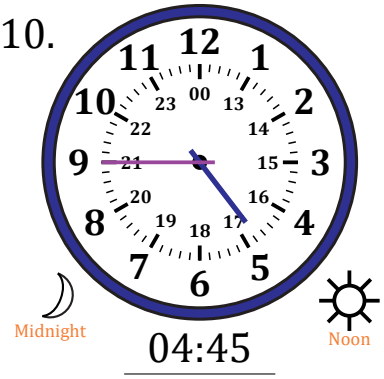

04:45

11. 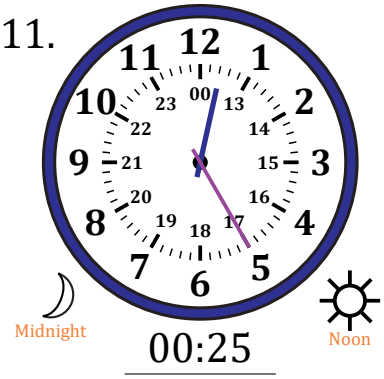

00:25

12. 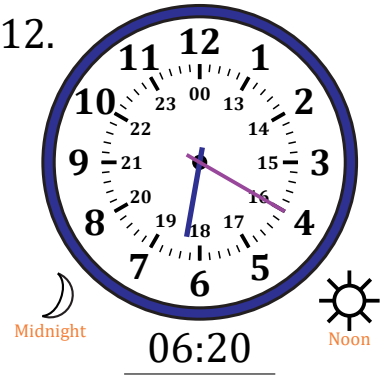

06:20