Reading Time on Analog Clocks (A)

Name: _____ Date: _____

Read each time and write it in the space under the clock.

1.
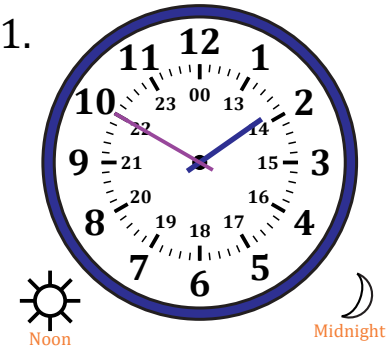

_____

2.
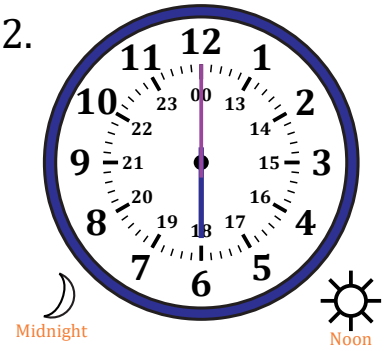

_____

3.
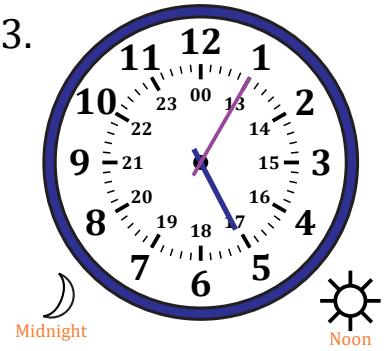

_____

4.
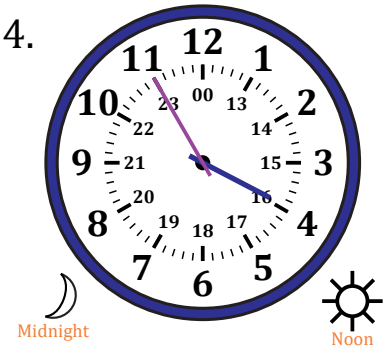

_____

5.
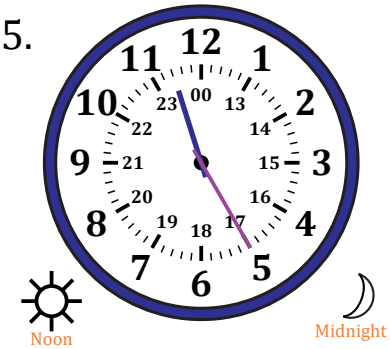

_____

6.
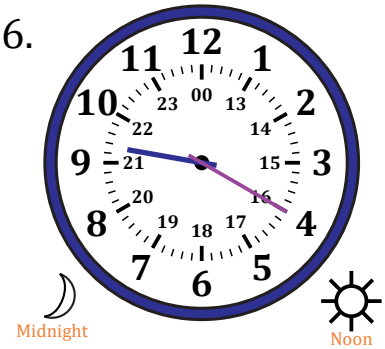

_____

7.
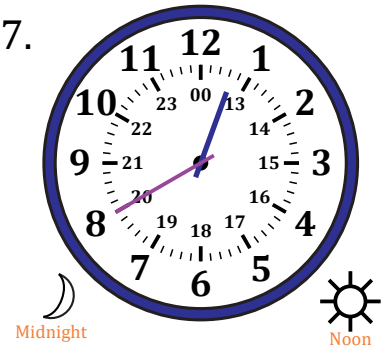

_____

8.
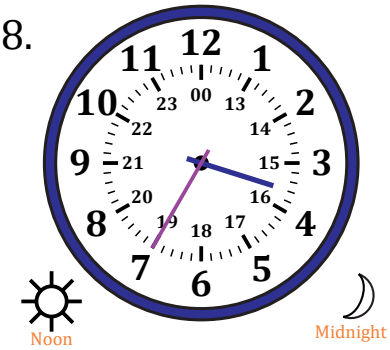

_____

9.
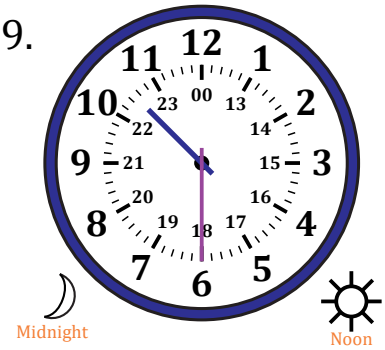

_____

10.
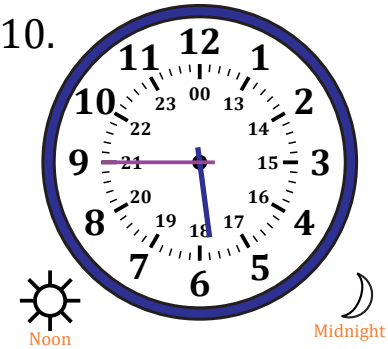

_____

11.
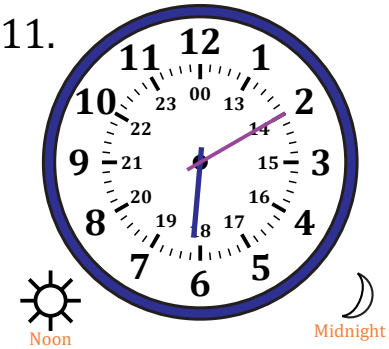

_____

12.
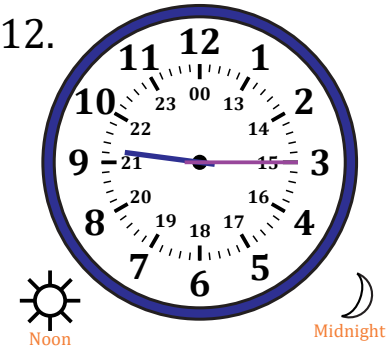

_____

Reading Time on Analog Clocks (A) Answers

Name: _____ Date: _____

Read each time and write it in the space under the clock.

1. 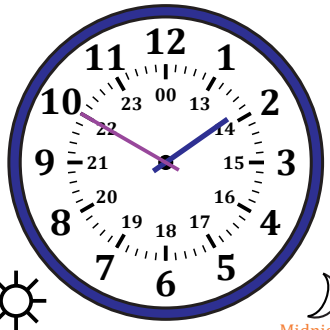

13:50

2. 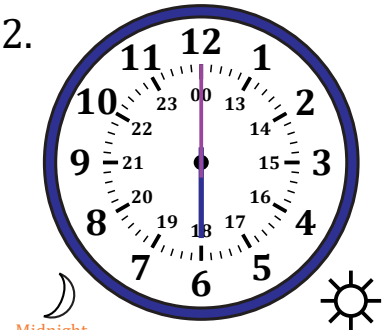

06:00

3. 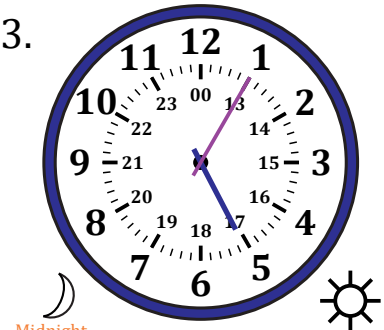

05:05

4. 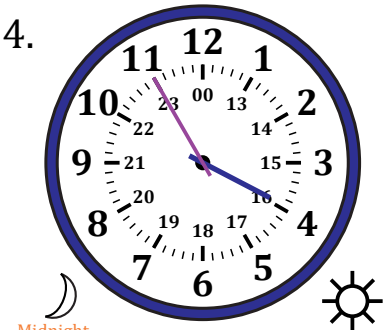

03:55

5. 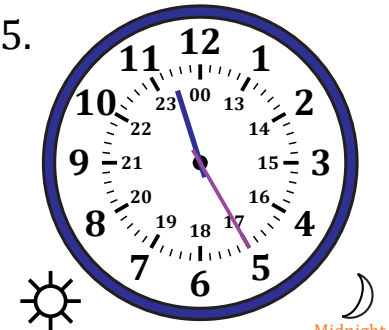

23:25

6. 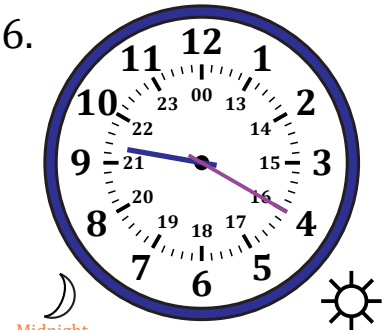

09:20

7. 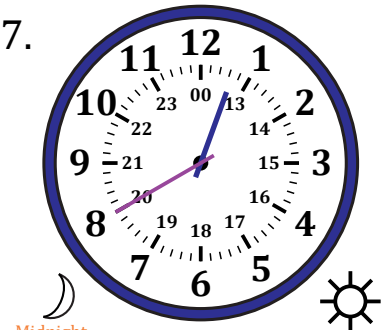

00:40

8. 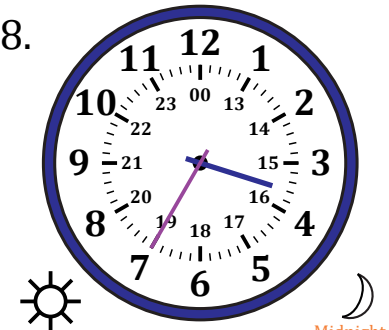

15:35

9. 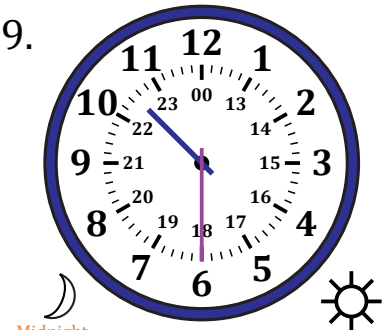

10:30

10. 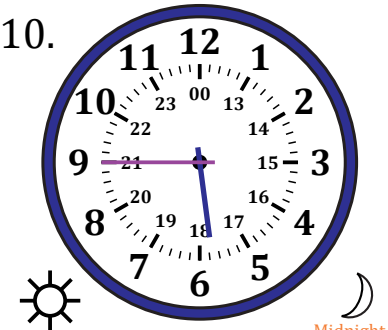

17:45

11. 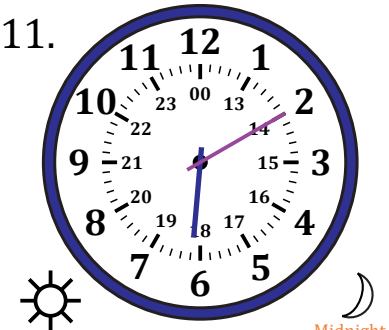

18:10

12. 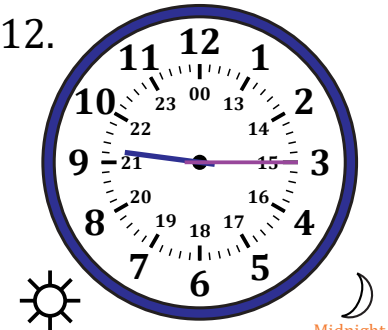

21:15

Reading Time on Analog Clocks (B)

Name: _____ Date: _____

Read each time and write it in the space under the clock.

1.
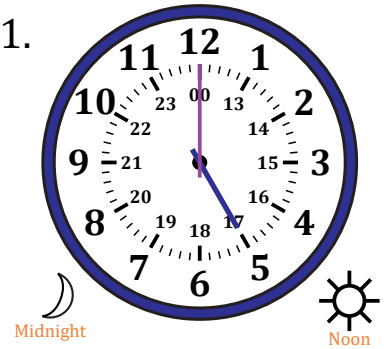

_____

2.
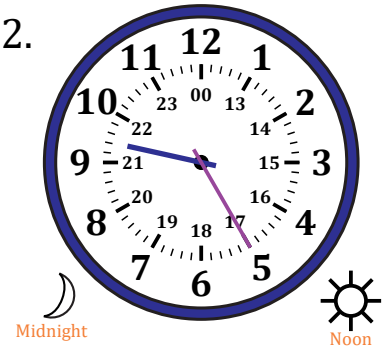

_____

3.
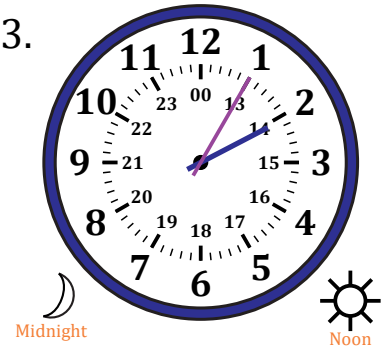

_____

4.
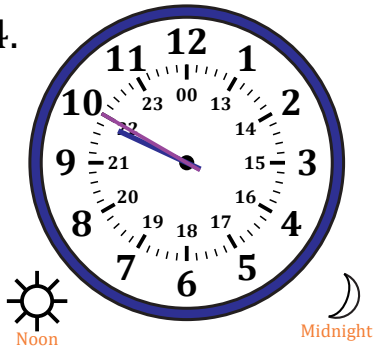

_____

5.
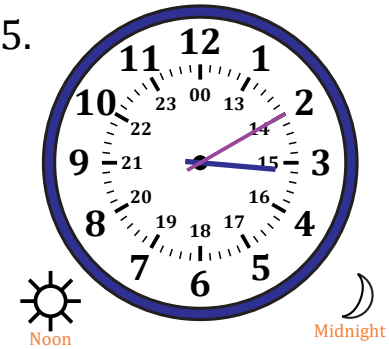

_____

6.
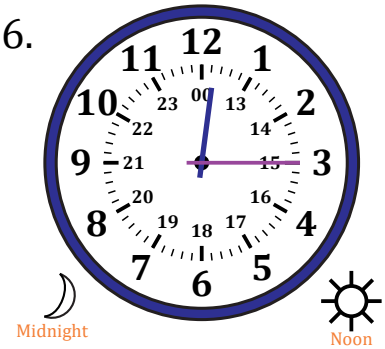

_____

7.
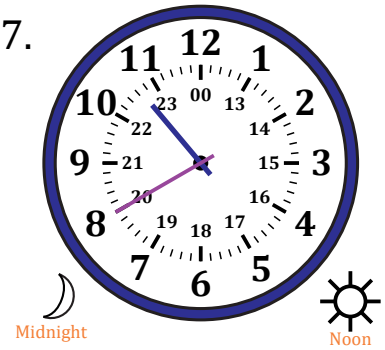

_____

8.
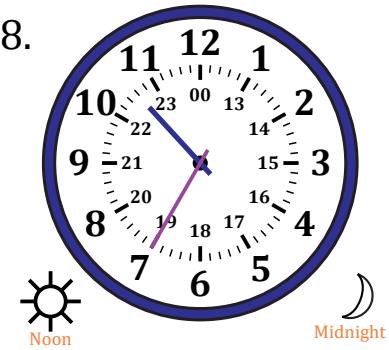

_____

9.
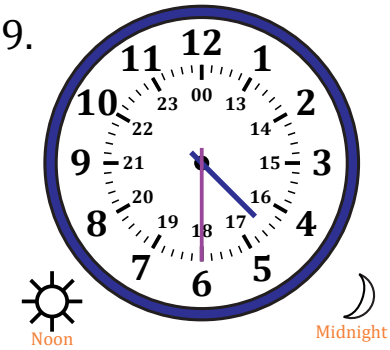

_____

10.
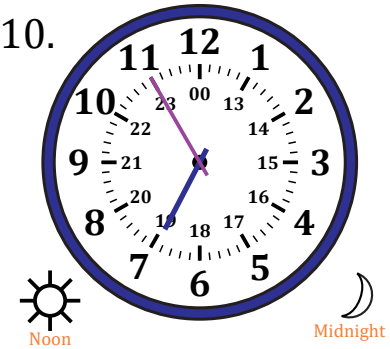

_____

11.
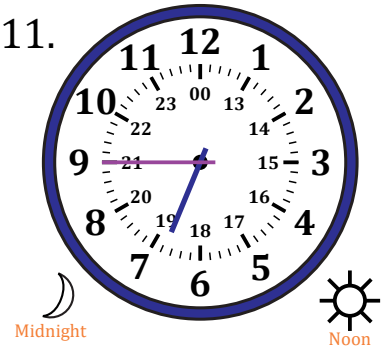

_____

12.
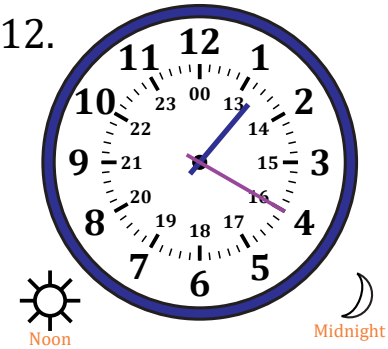

_____

Reading Time on Analog Clocks (B) Answers

Name: _____ Date: _____

Read each time and write it in the space under the clock.

1. 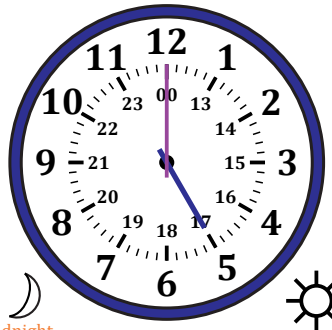

05:00

2. 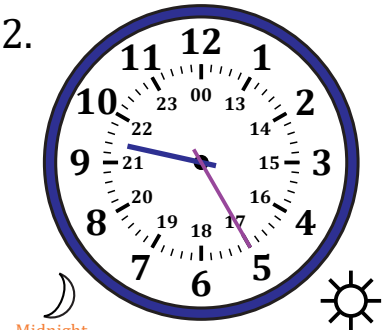

09:25

3. 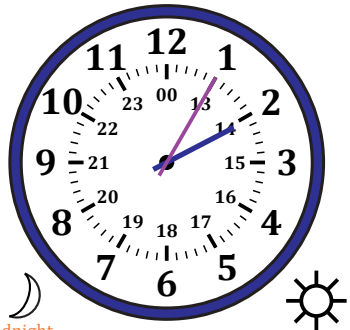

02:05

4. 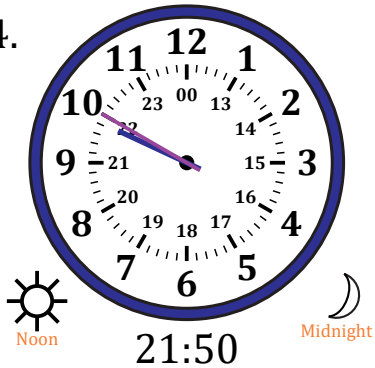

21:50

5. 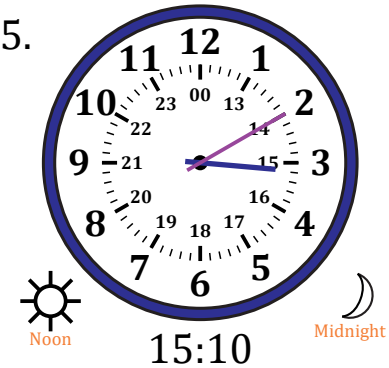

15:10

6. 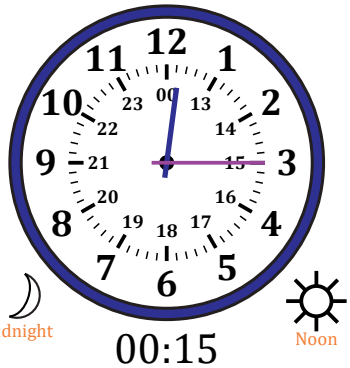

00:15

7. 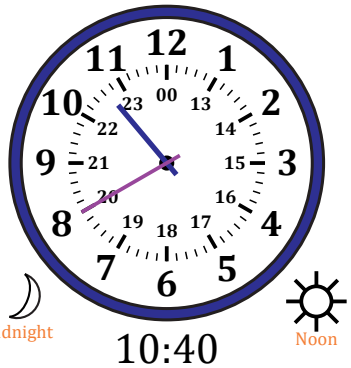

10:40

8. 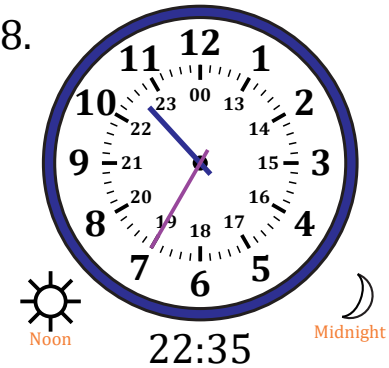

22:35

9. 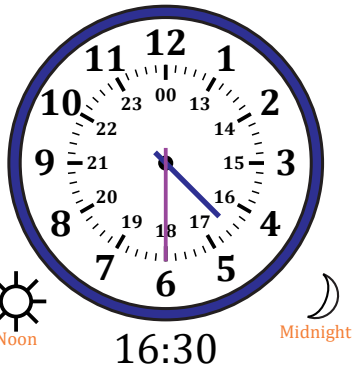

16:30

10. 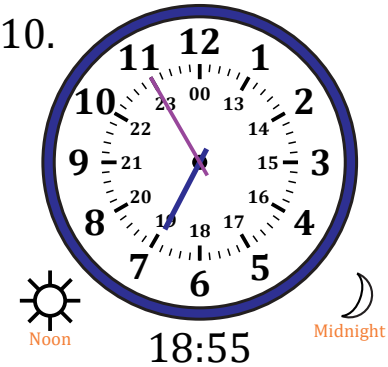

18:55

11. 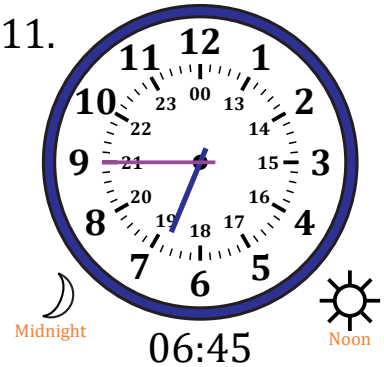

06:45

12. 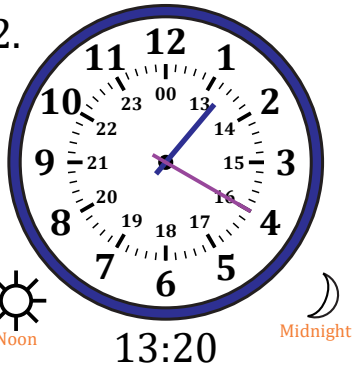

13:20

Reading Time on Analog Clocks (C)

Name: _____ Date: _____

Read each time and write it in the space under the clock.

1.
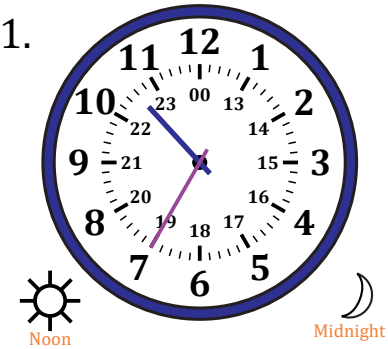

_____

2.
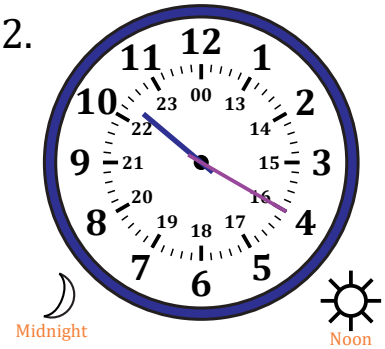

_____

3.
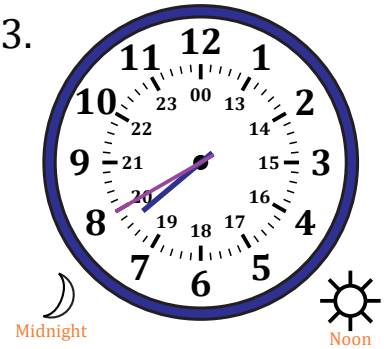

_____

4.
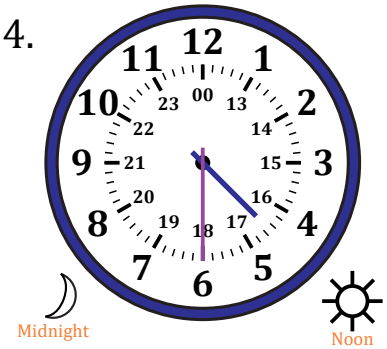

_____

5.
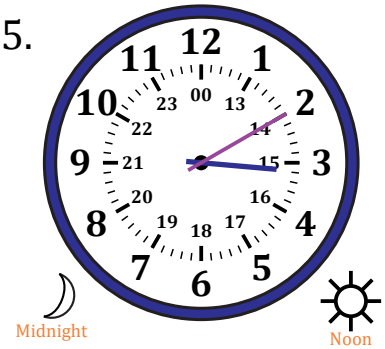

_____

6.
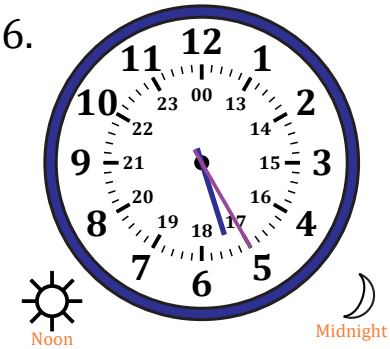

_____

7.
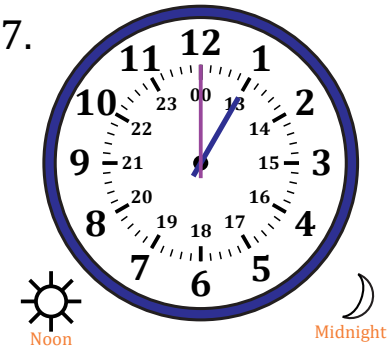

_____

8.
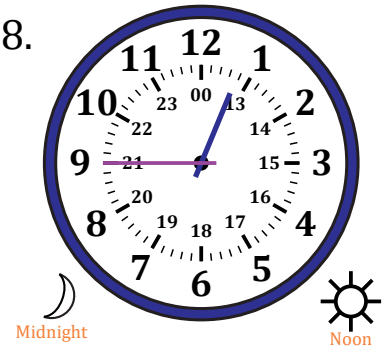

_____

9.
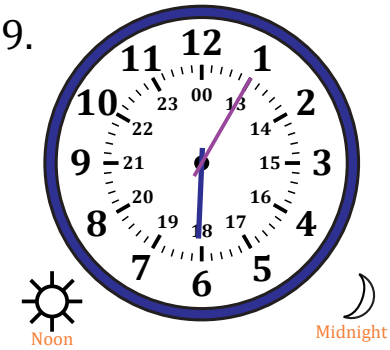

_____

10.
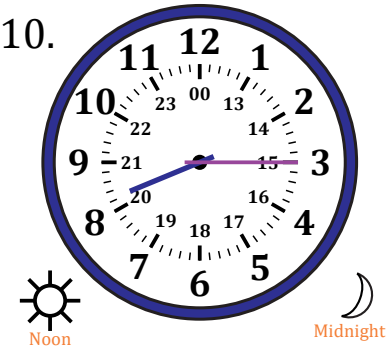

_____

11.
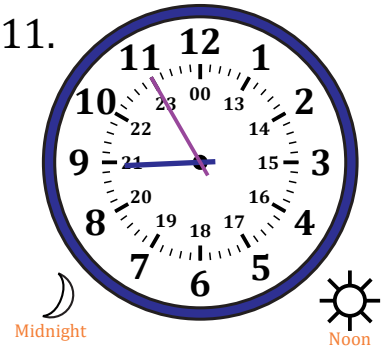

_____

12.
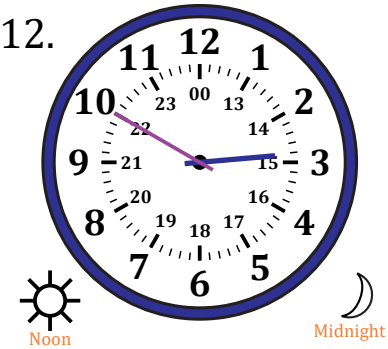

_____

Reading Time on Analog Clocks (C) Answers

Name: _____ Date: _____

Read each time and write it in the space under the clock.

1. 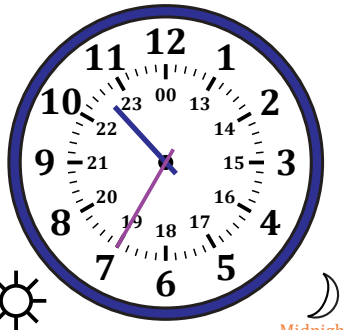

22:35

2. 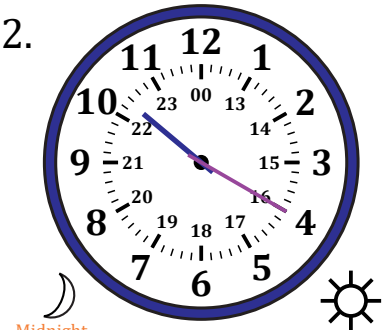

10:20

3. 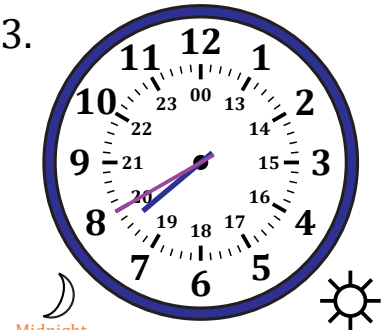

07:40

4. 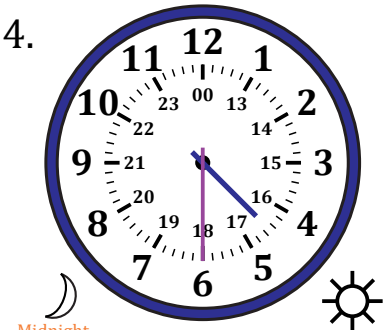

04:30

5. 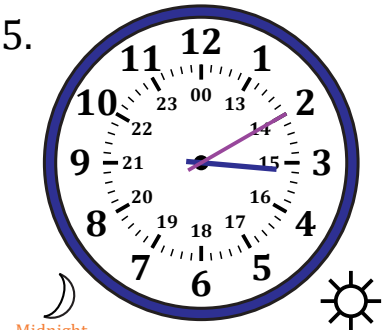

03:10

6. 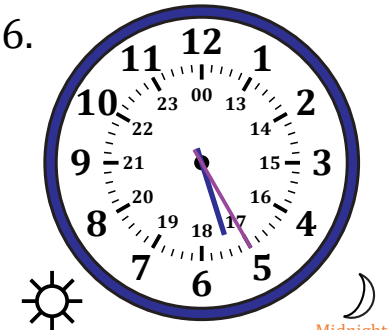

17:25

7. 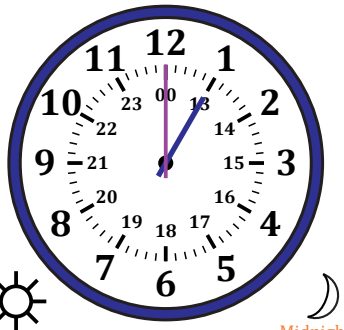

13:00

8. 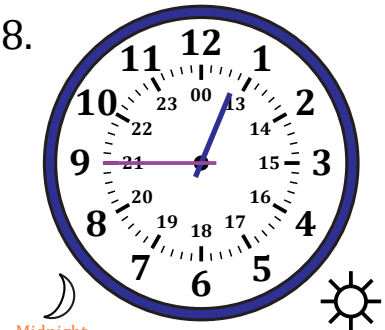

00:45

9. 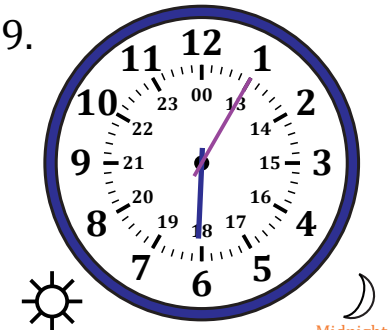

18:05

10. 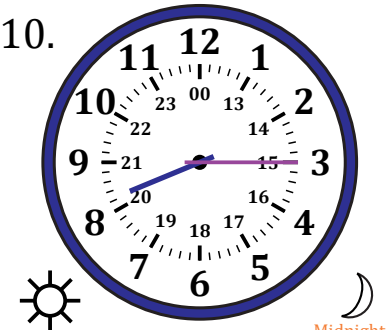

20:15

11. 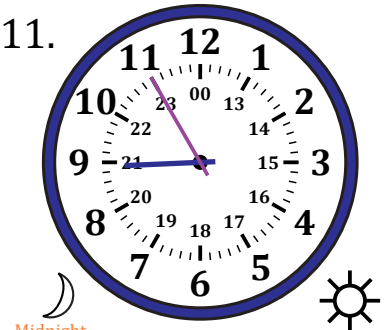

08:55

12. 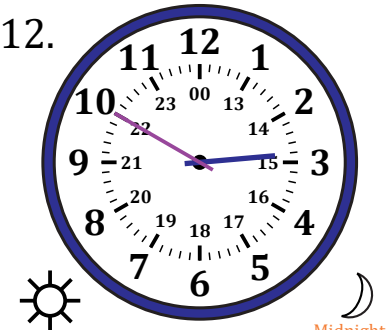

14:50

Reading Time on Analog Clocks (D)

Name: _____ Date: _____

Read each time and write it in the space under the clock.

1.
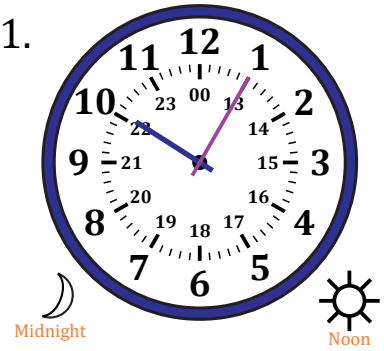

_____

2.
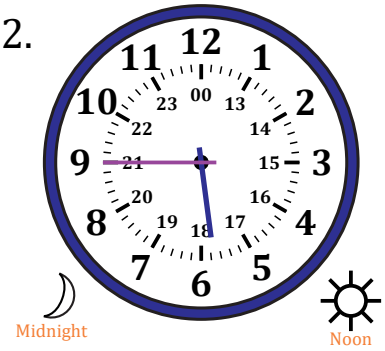

_____

3.
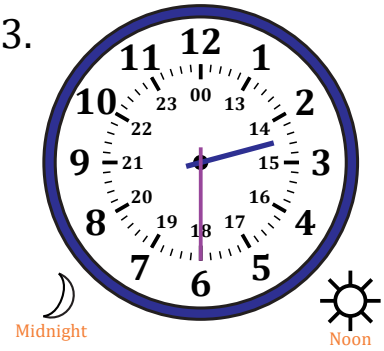

_____

4.
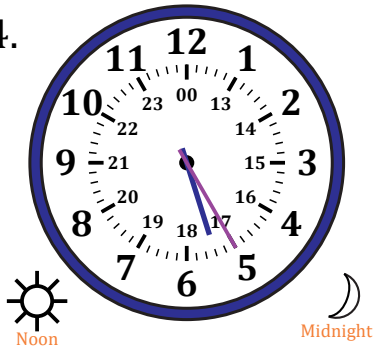

_____

5.
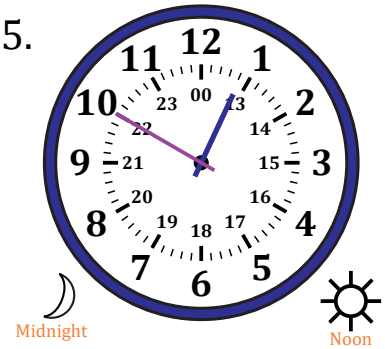

_____

6.
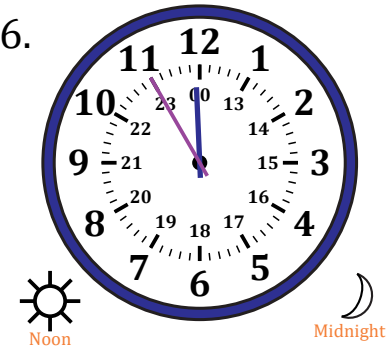

_____

7.
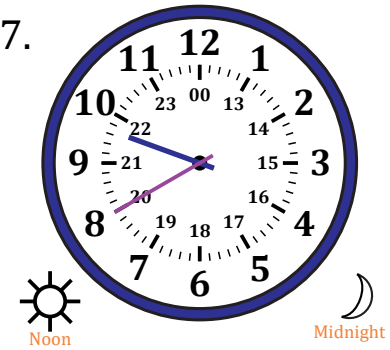

_____

8.
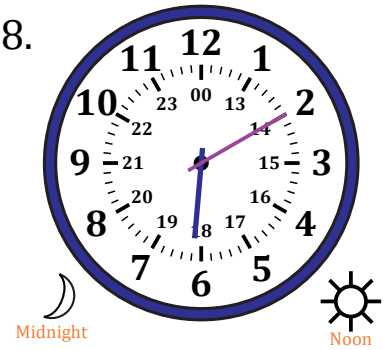

_____

9.
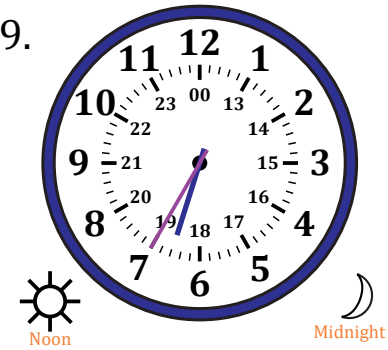

_____

10.
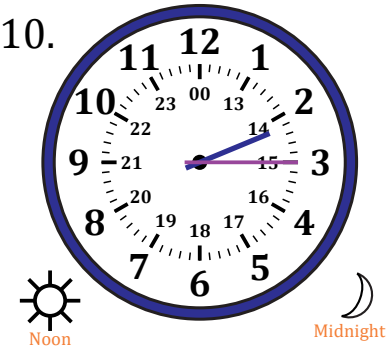

_____

11.
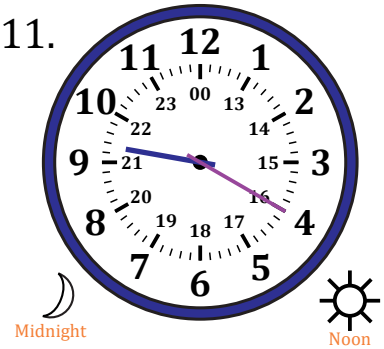

_____

12.
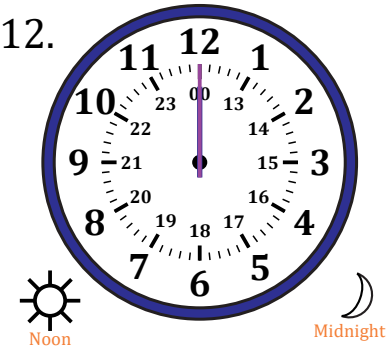

_____

Reading Time on Analog Clocks (D) Answers

Name: _____ Date: _____

Read each time and write it in the space under the clock.

1. 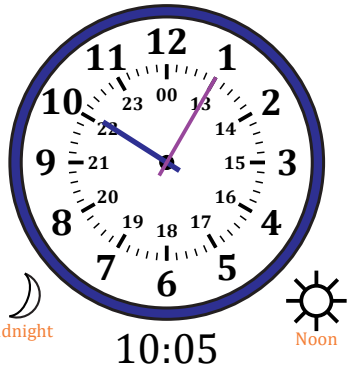

10:05

2. 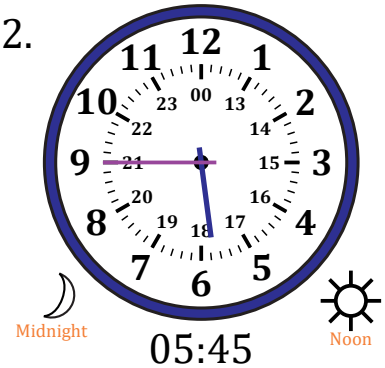

05:45

3. 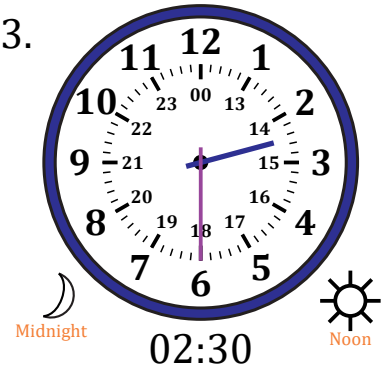

02:30

4. 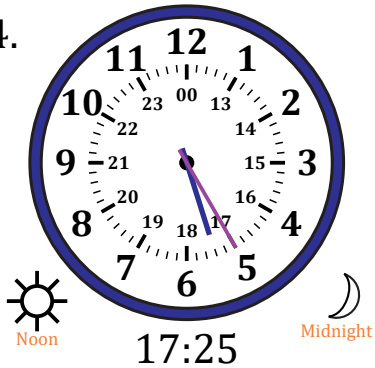

17:25

5. 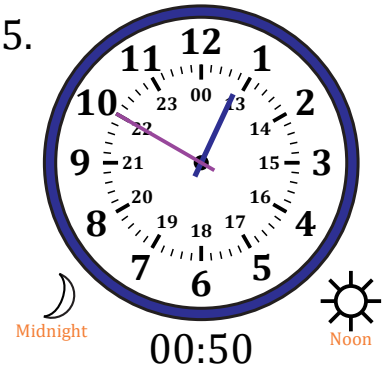

00:50

6. 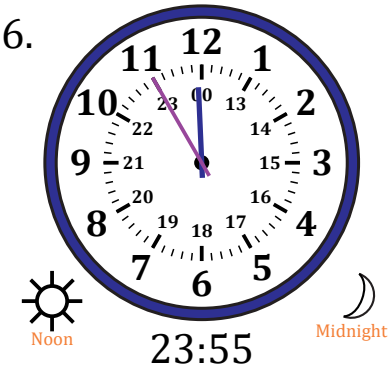

23:55

7. 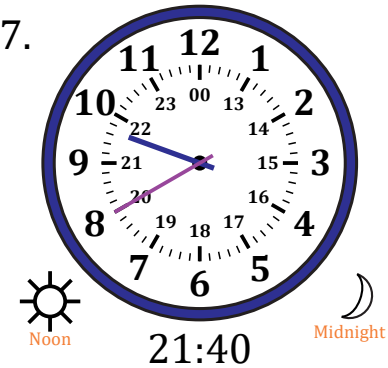

21:40

8. 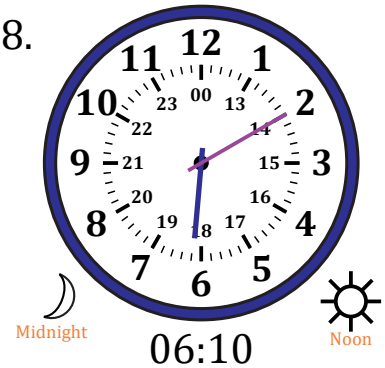

06:10

9. 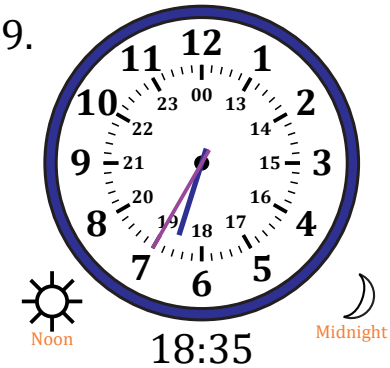

18:35

10. 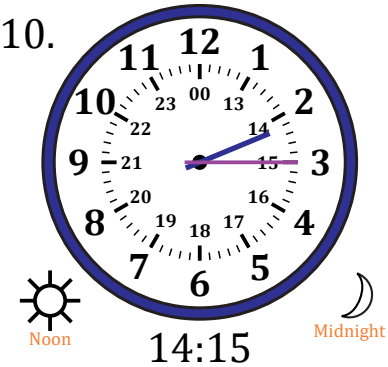

14:15

11. 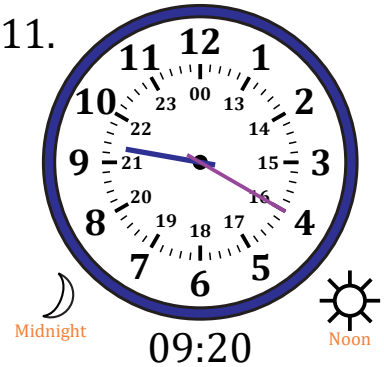

09:20

12. 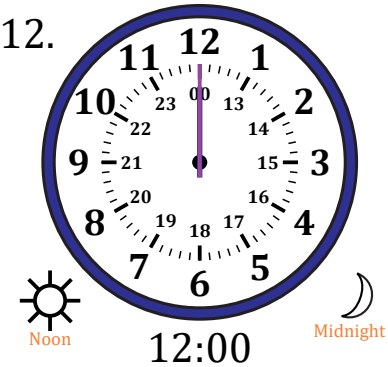

12:00

Reading Time on Analog Clocks (E)

Name: _____ Date: _____

Read each time and write it in the space under the clock.

1.
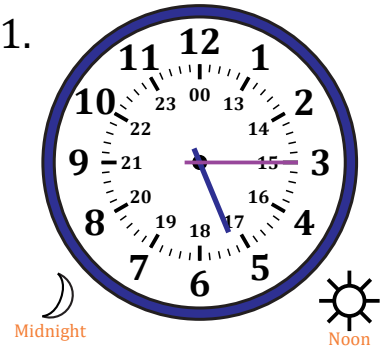

_____

2.
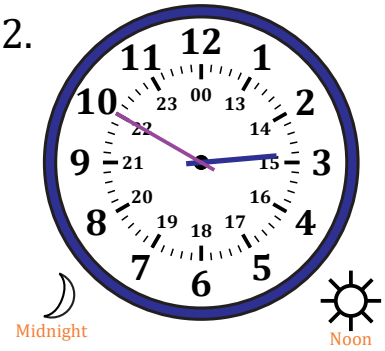

_____

3.
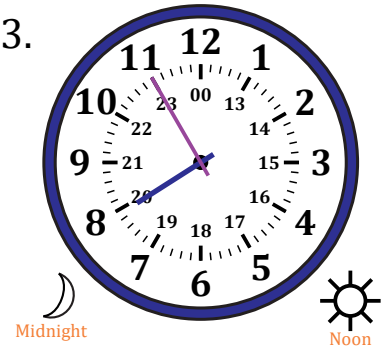

_____

4.
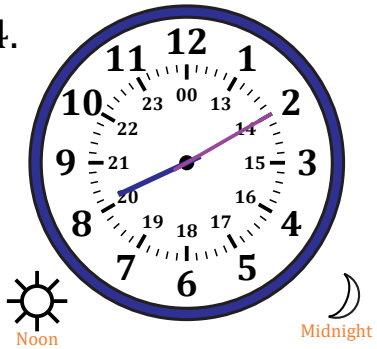

_____

5.
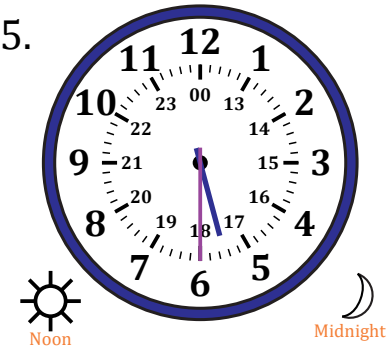

_____

6.
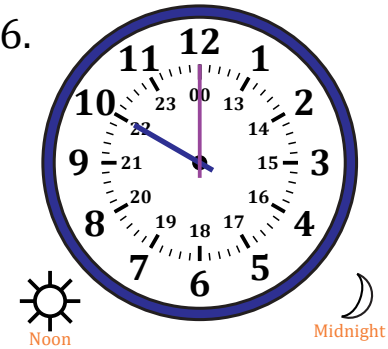

_____

7.
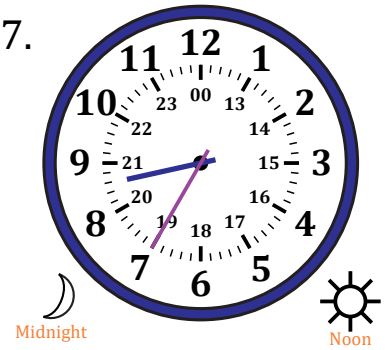

_____

8.
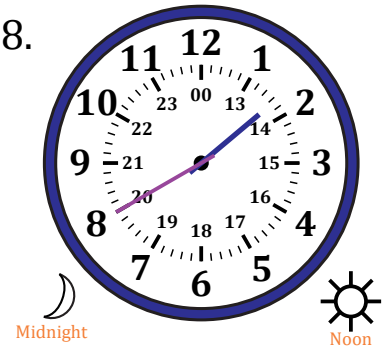

_____

9.
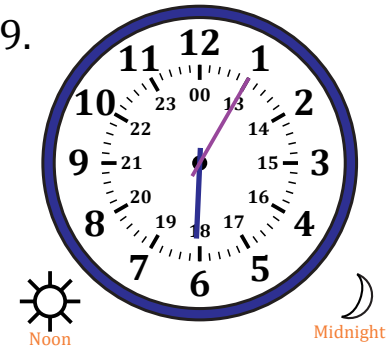

_____

10.
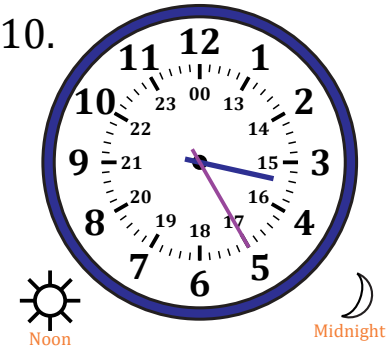

_____

11.
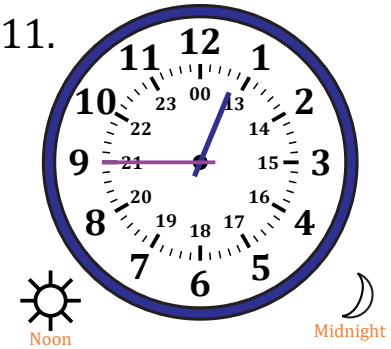

_____

12.
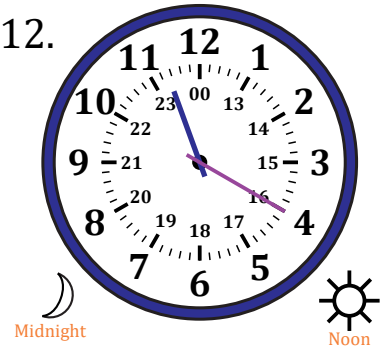

_____

Reading Time on Analog Clocks (E) Answers

Name: _____ Date: _____

Read each time and write it in the space under the clock.

1. 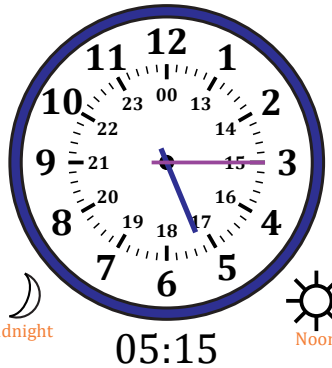

05:15

2. 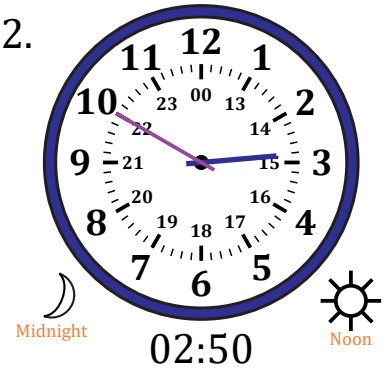

02:50

3. 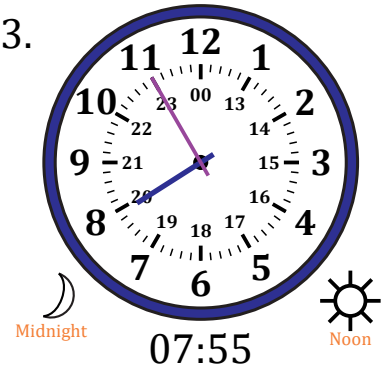

07:55

4. 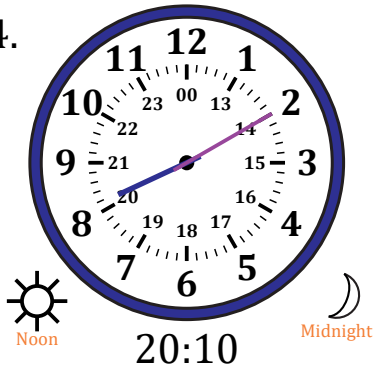

20:10

5. 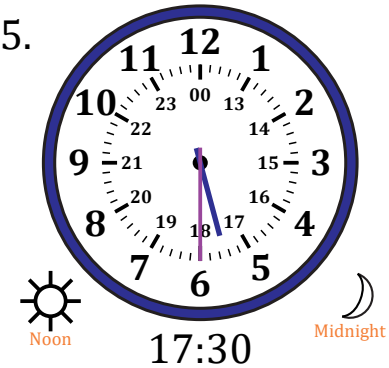

17:30

6. 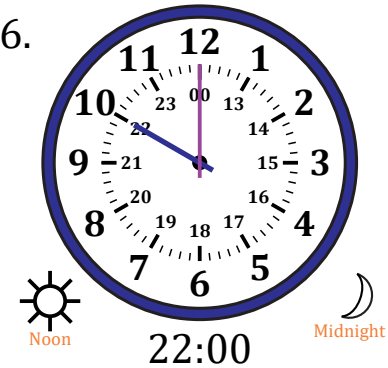

22:00

7. 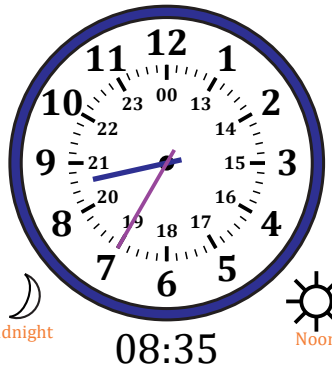

08:35

8. 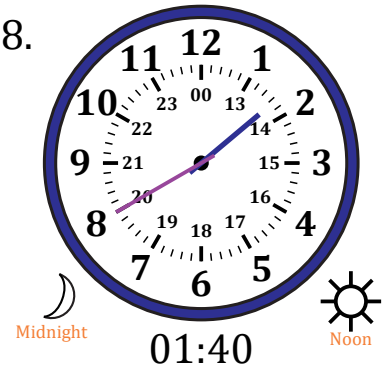

01:40

9. 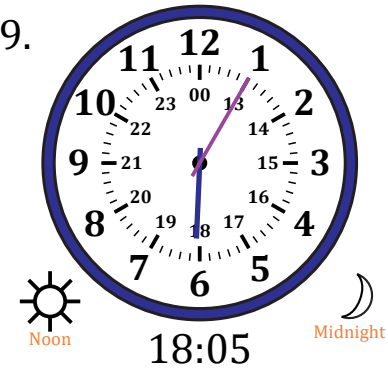

18:05

10. 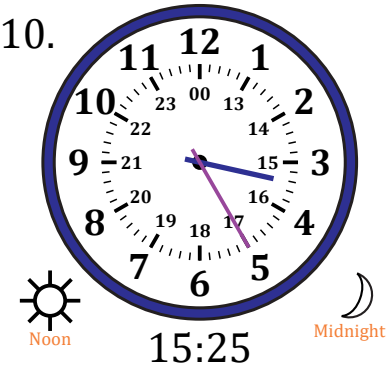

15:25

11. 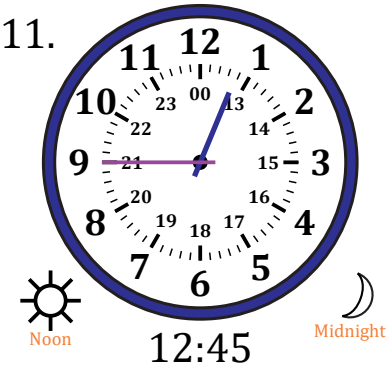

12:45

12. 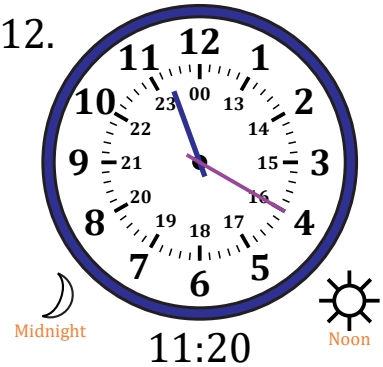

11:20

Reading Time on Analog Clocks (F)

Name: _____ Date: _____

Read each time and write it in the space under the clock.

1.
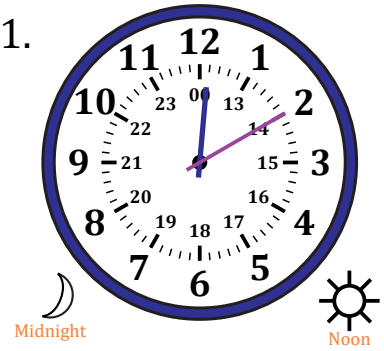

_____

2.
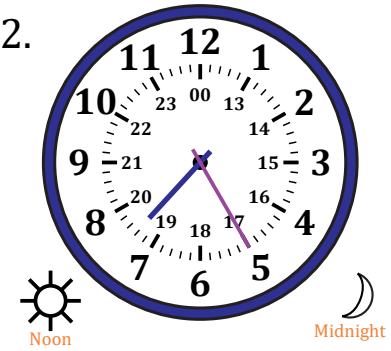

_____

3.
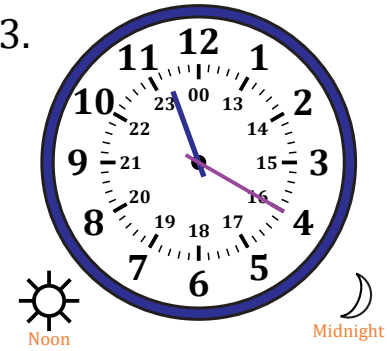

_____

4.
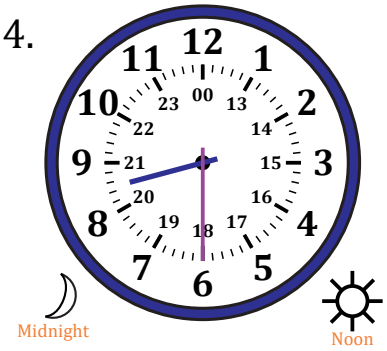

_____

5.
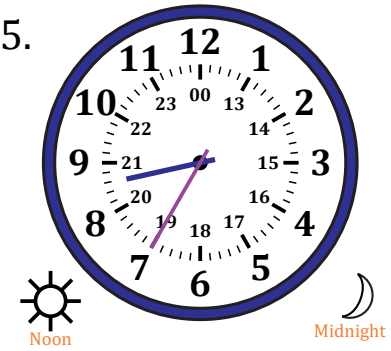

_____

6.
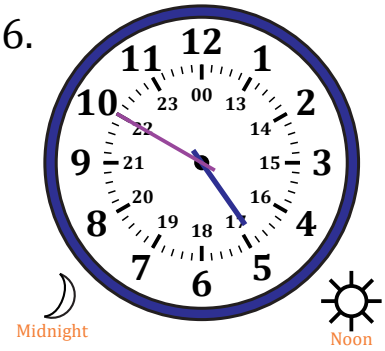

_____

7.
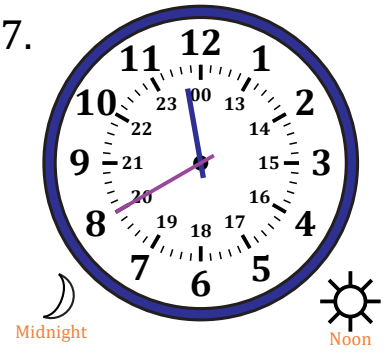

_____

8.
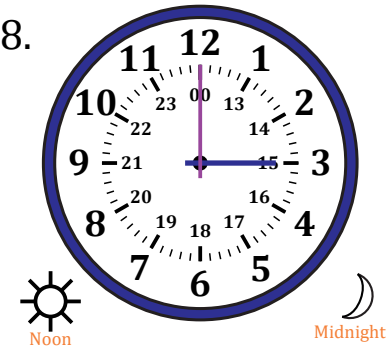

_____

9.
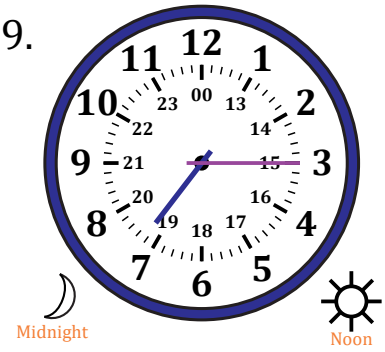

_____

10.
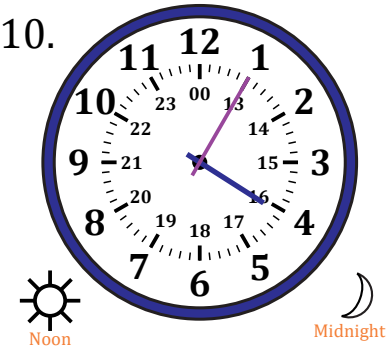

_____

11.
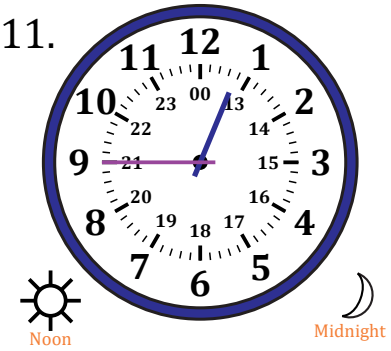

_____

12.
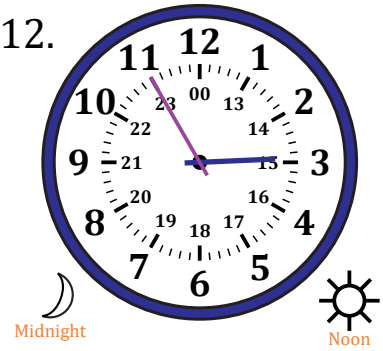

_____

Reading Time on Analog Clocks (F) Answers

Name: _____ Date: _____

Read each time and write it in the space under the clock.

1. 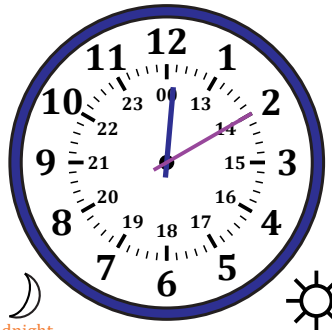

00:10

2. 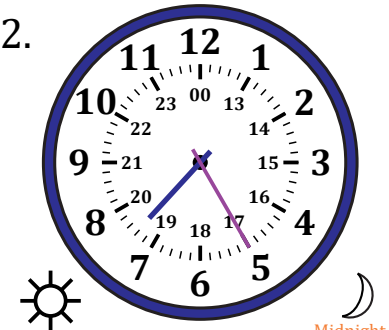

19:25

3. 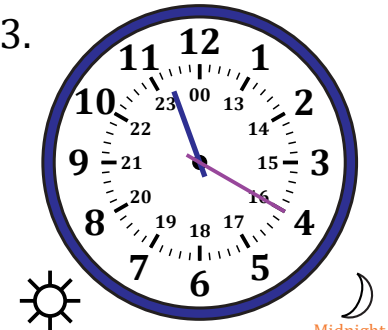

23:20

4. 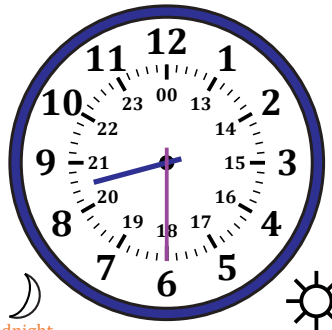

08:30

5. 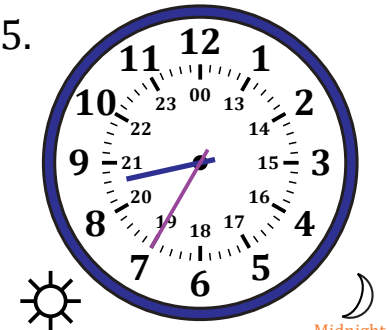

20:35

6. 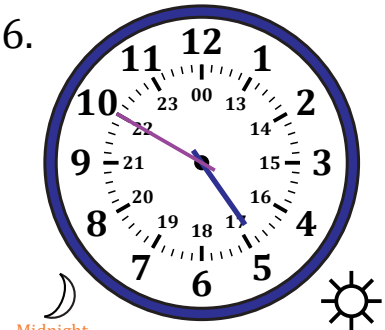

04:50

7. 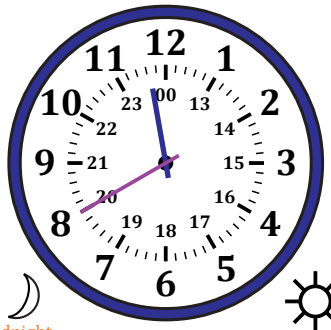

11:40

8. 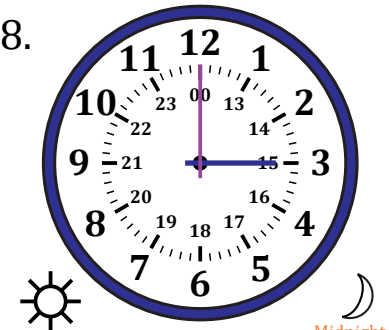

15:00

9. 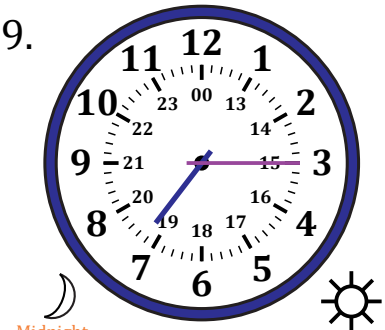

07:15

10. 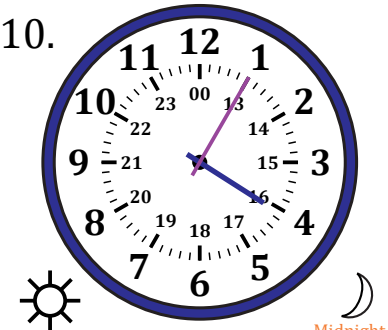

16:05

11. 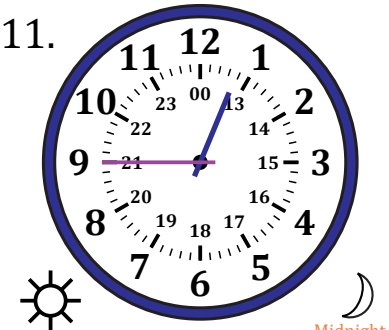

12:45

12. 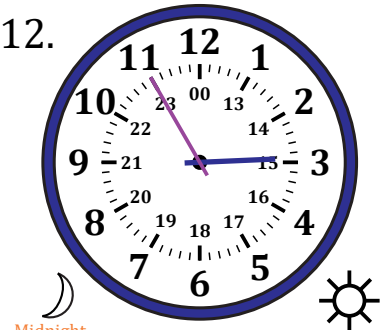

02:55

Reading Time on Analog Clocks (G)

Name: _____ Date: _____

Read each time and write it in the space under the clock.

1.
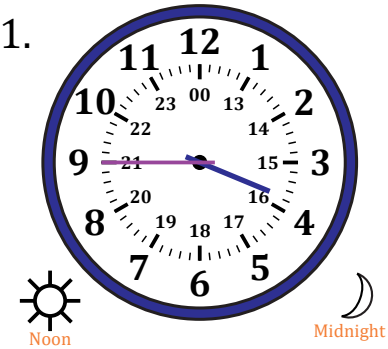

_____

2.
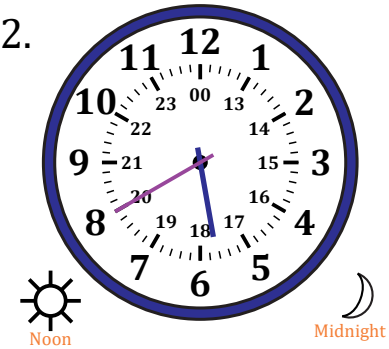

_____

3.
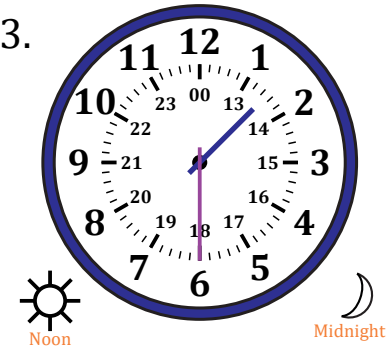

_____

4.
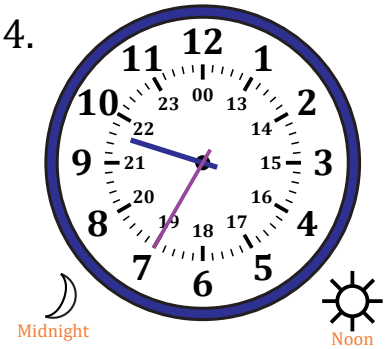

_____

5.
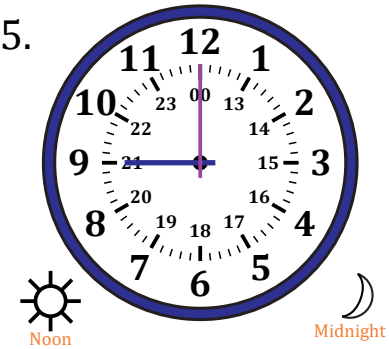

_____

6.
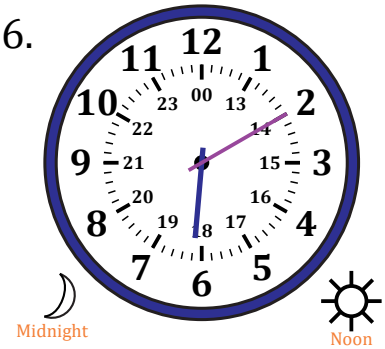

_____

7.
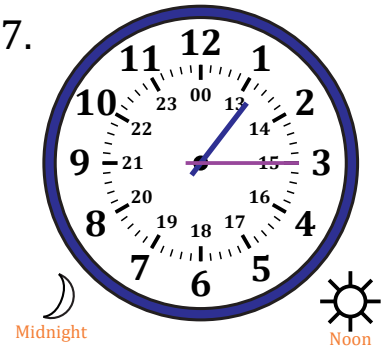

_____

8.
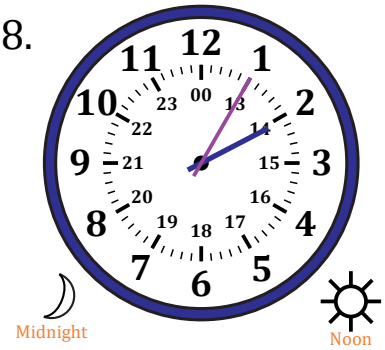

_____

9.
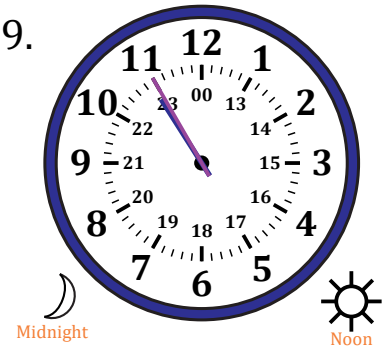

_____

10.
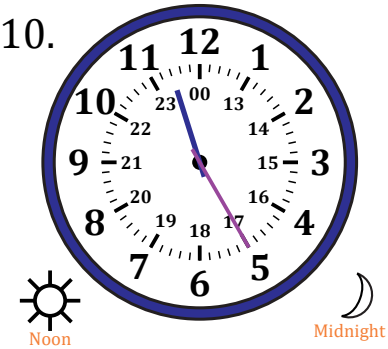

_____

11.
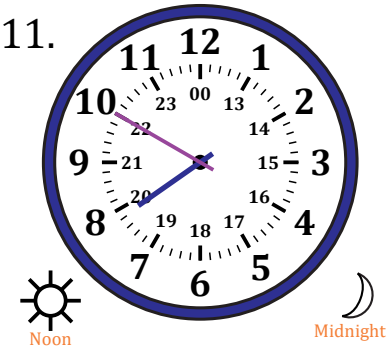

_____

12.
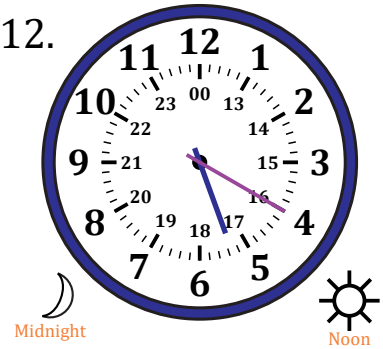

_____

Reading Time on Analog Clocks (G) Answers

Name: _____ Date: _____

Read each time and write it in the space under the clock.

1. 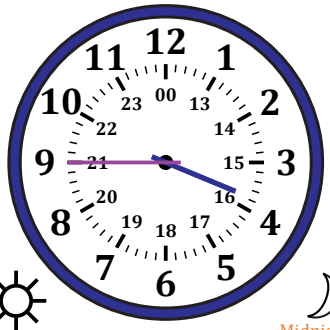

15:45

2. 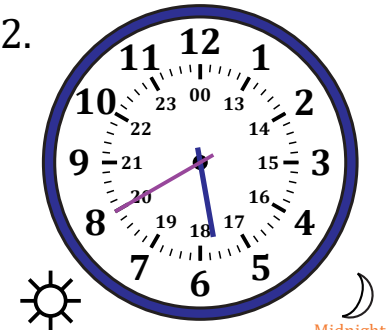

17:40

3. 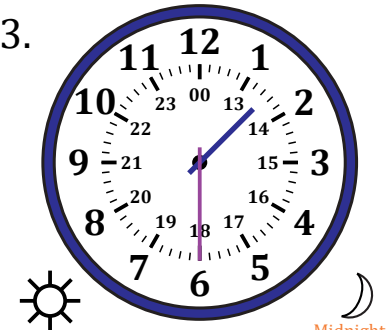

13:30

4. 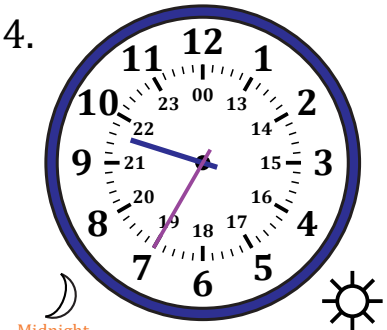

09:35

5. 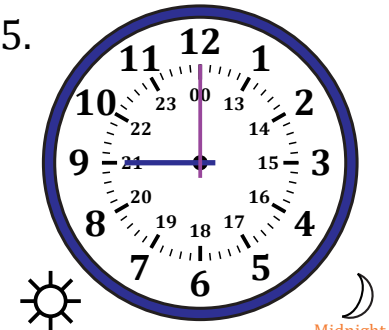

21:00

6. 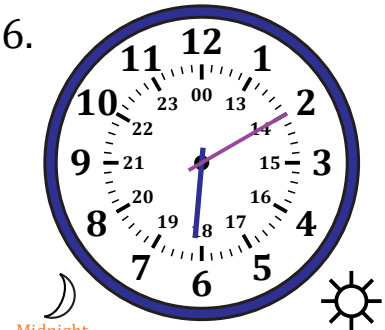

06:10

7. 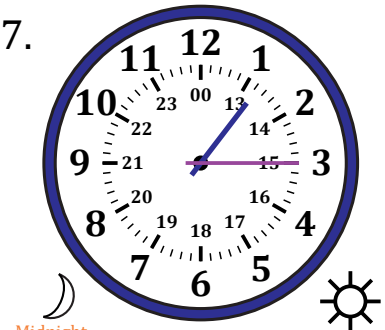

01:15

8. 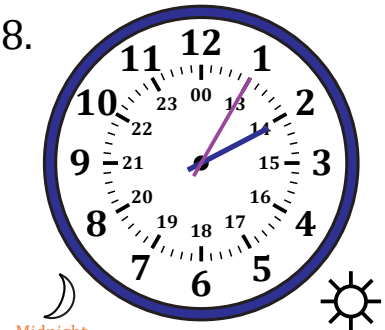

02:05

9. 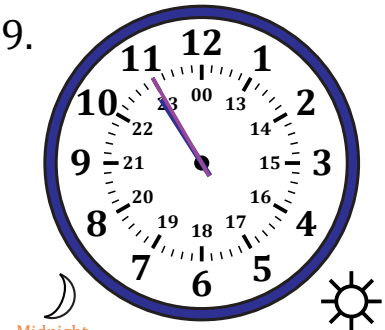

10:55

10. 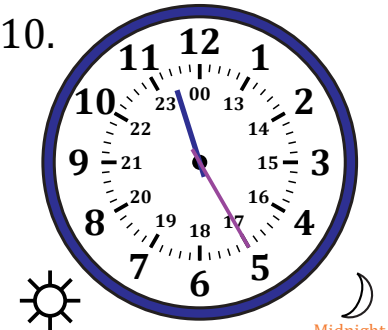

23:25

11. 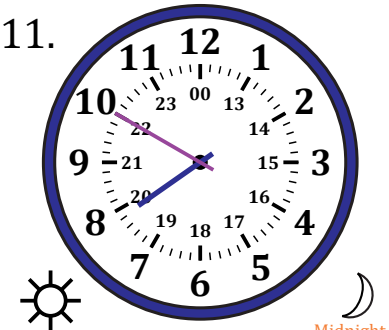

19:50

12. 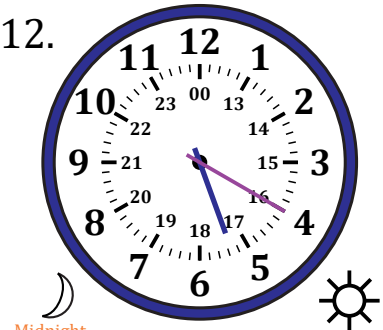

05:20

Reading Time on Analog Clocks (H)

Name: _____ Date: _____

Read each time and write it in the space under the clock.

1.
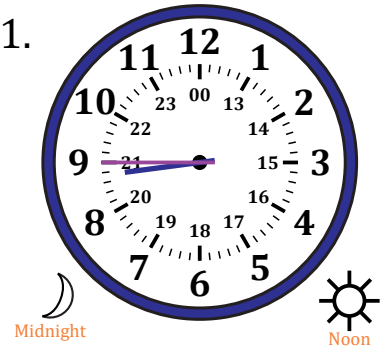

_____

2.
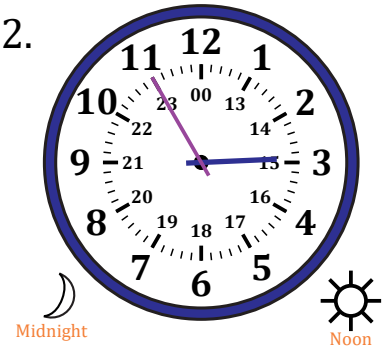

_____

3.
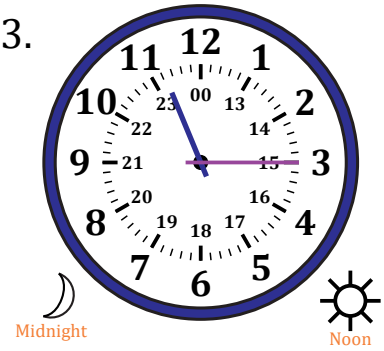

_____

4.
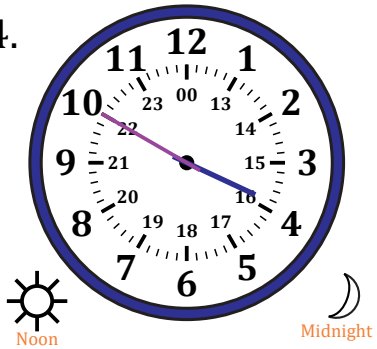

_____

5.
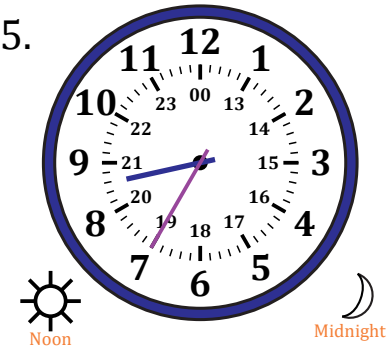

_____

6.
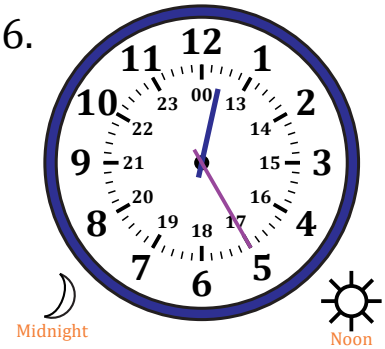

_____

7.
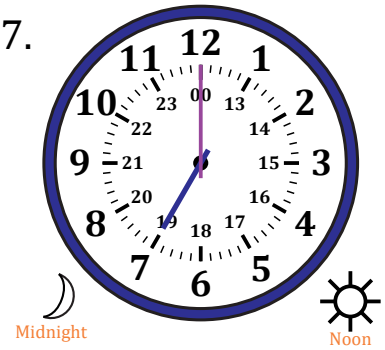

_____

8.
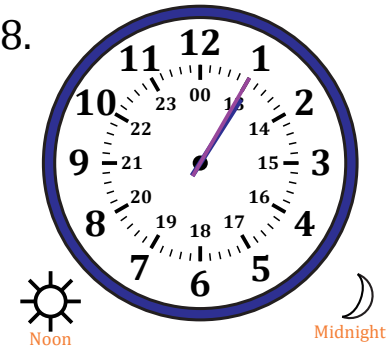

_____

9.
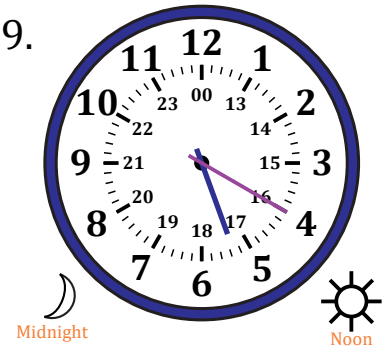

_____

10.
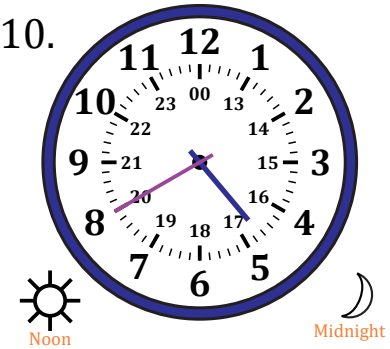

_____

11.
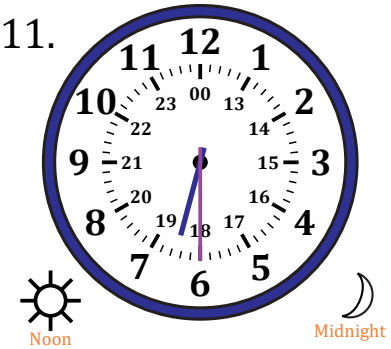

_____

12.
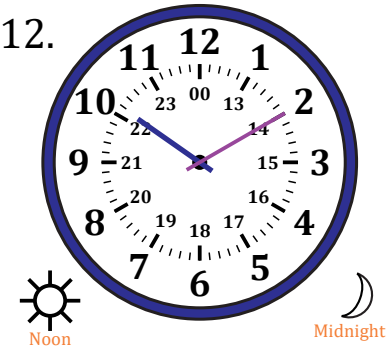

_____

Reading Time on Analog Clocks (H) Answers

Name: _____ Date: _____

Read each time and write it in the space under the clock.

1. 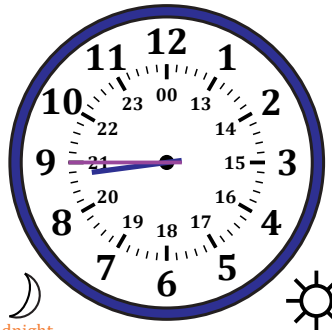

08:45

2. 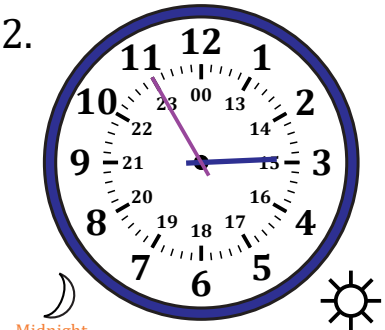

02:55

3. 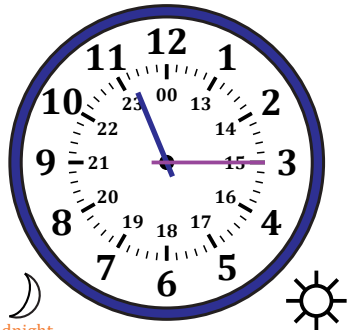

11:15

4. 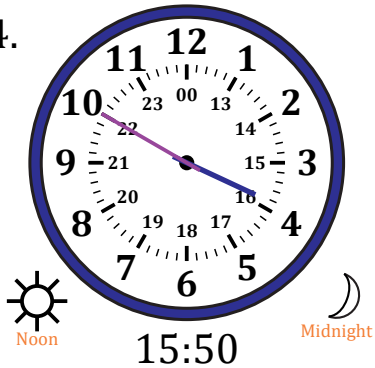

15:50

5. 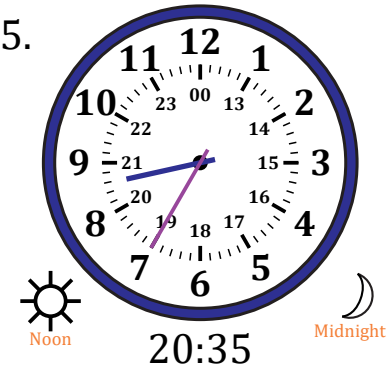

20:35

6. 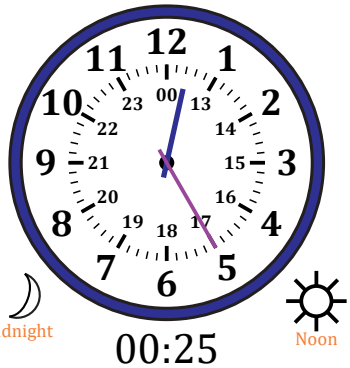

00:25

7. 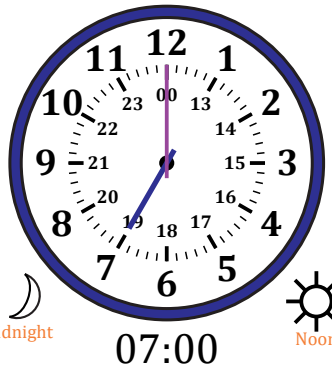

07:00

8. 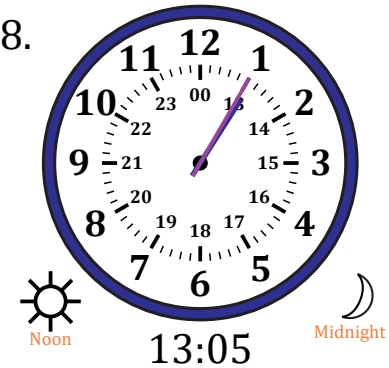

13:05

9. 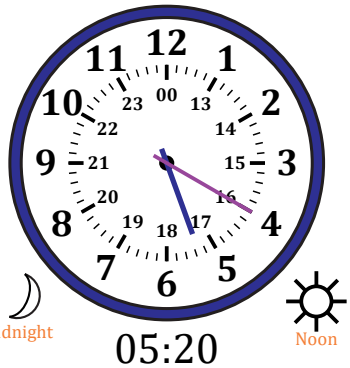

05:20

10. 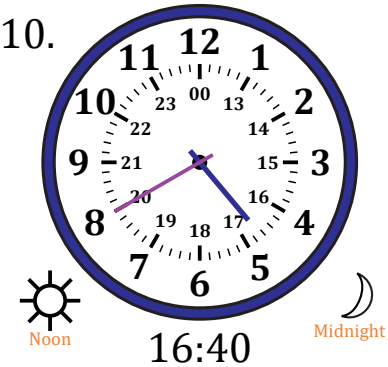

16:40

11. 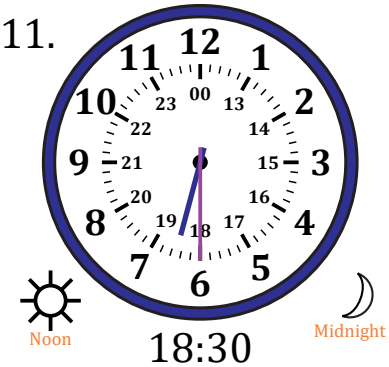

18:30

12. 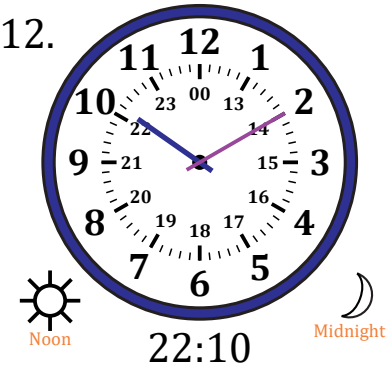

22:10

Reading Time on Analog Clocks (I)

Name: _____ Date: _____

Read each time and write it in the space under the clock.

1.
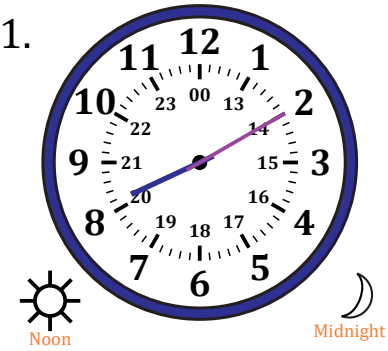

_____

2.
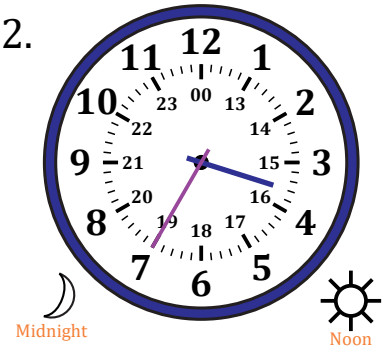

_____

3.
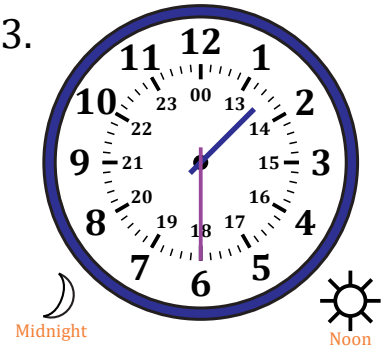

_____

4.
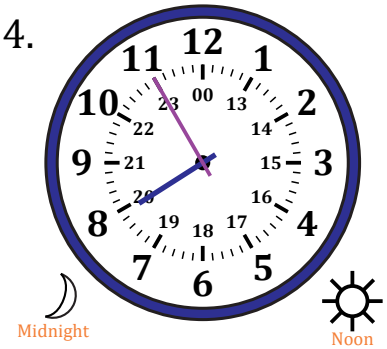

_____

5.
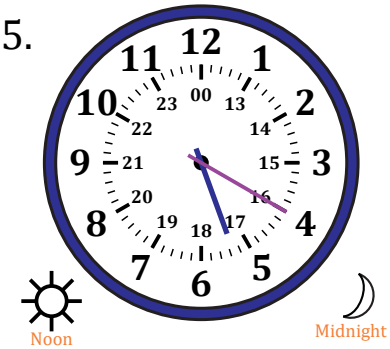

_____

6.
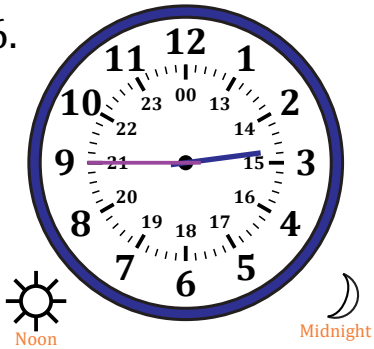

_____

7.
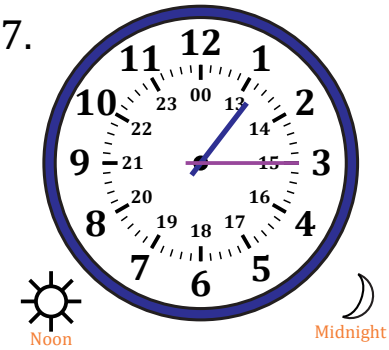

_____

8.
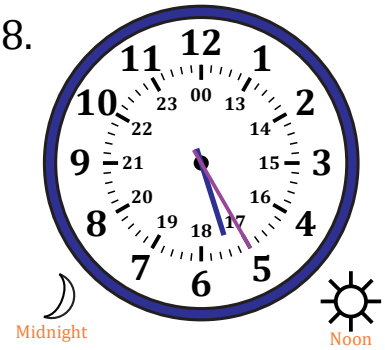

_____

9.
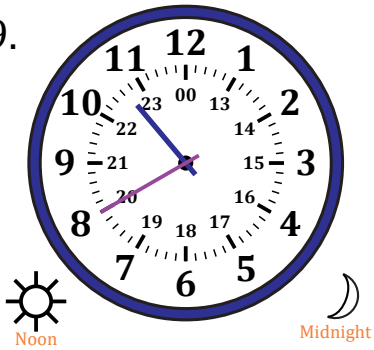

_____

10.
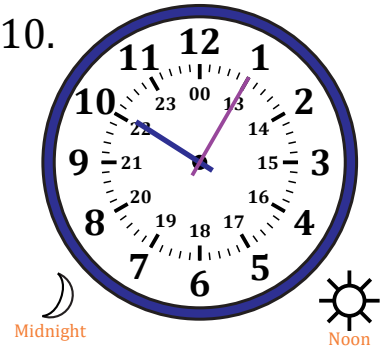

_____

11.
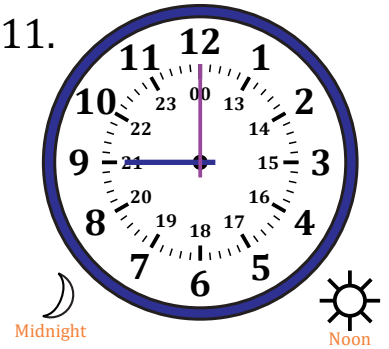

_____

12.
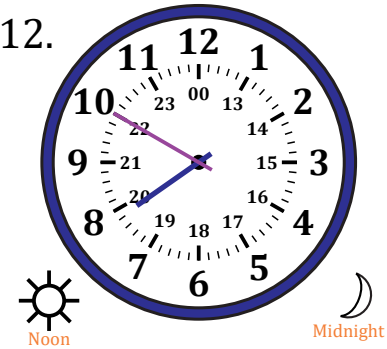

_____

Reading Time on Analog Clocks (I) Answers

Name: _____ Date: _____

Read each time and write it in the space under the clock.

1. 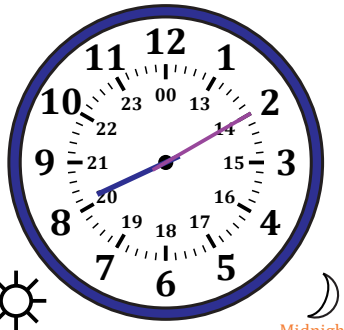

20:10

2. 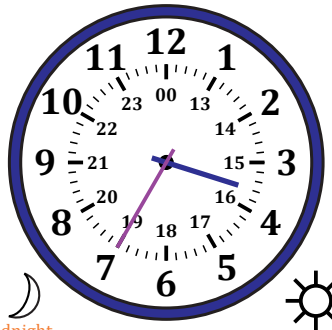

03:35

3. 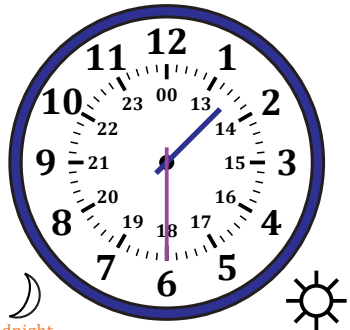

01:30

4. 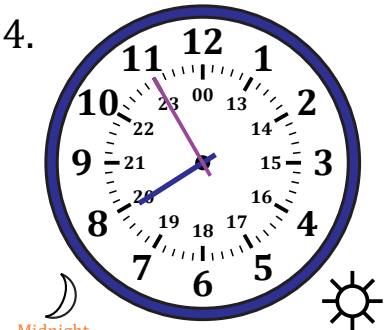

07:55

5. 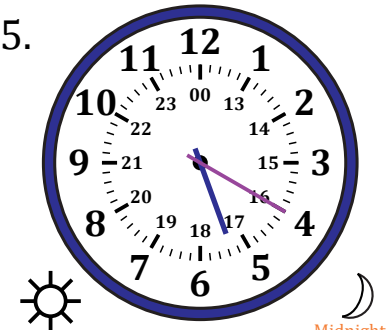

17:20

6. 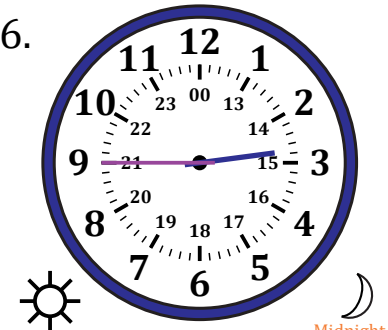

14:45

7. 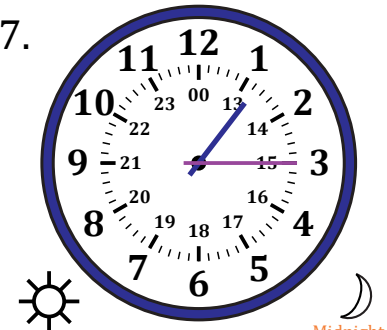

13:15

8. 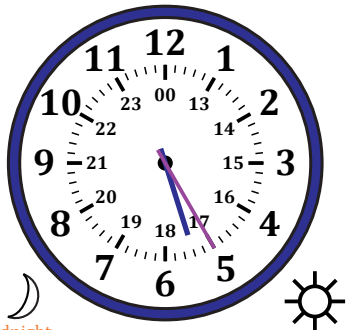

05:25

9. 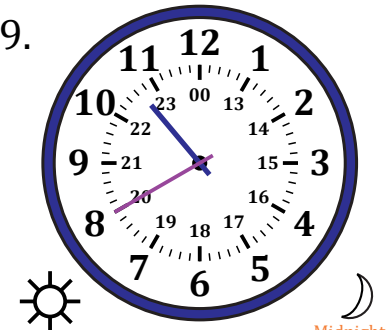

22:40

10. 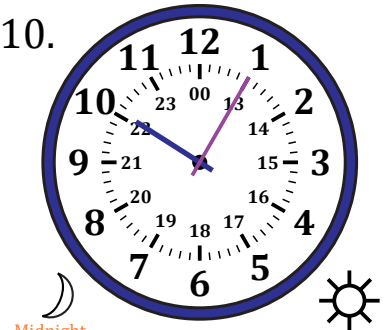

10:05

11. 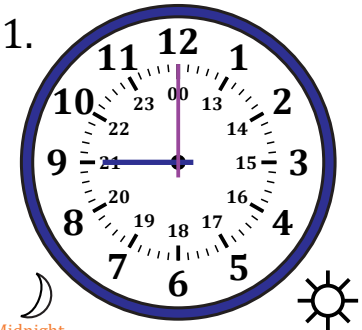

09:00

12. 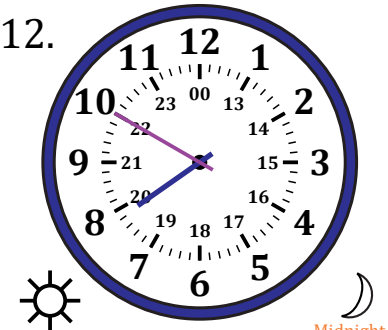

19:50

Reading Time on Analog Clocks (J)

Name: _____ Date: _____

Read each time and write it in the space under the clock.

1.
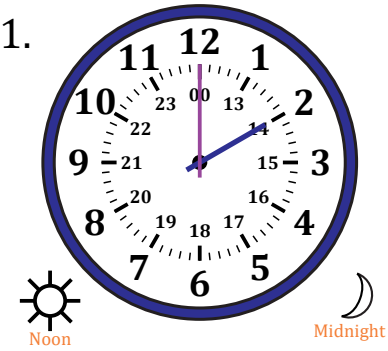

_____

2.
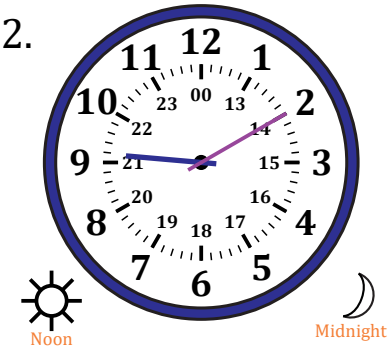

_____

3.
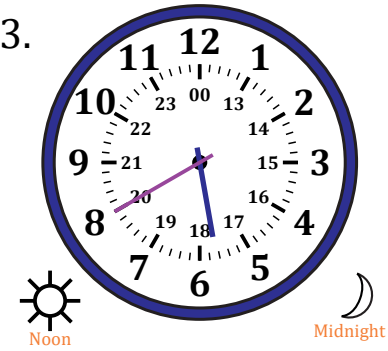

_____

4.
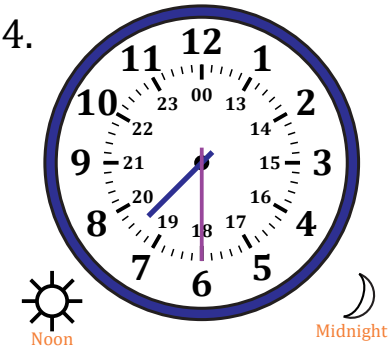

_____

5.
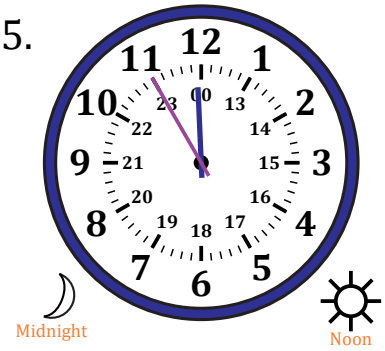

_____

6.
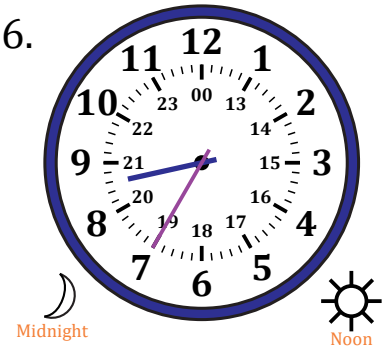

_____

7.
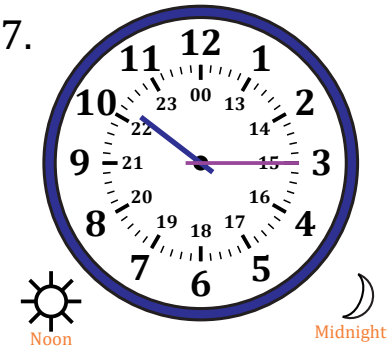

_____

8.
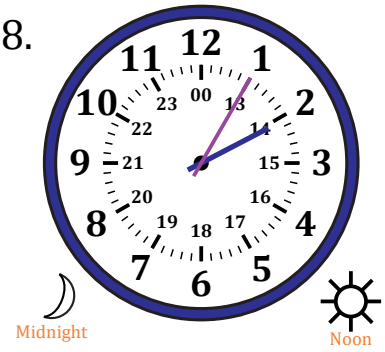

_____

9.
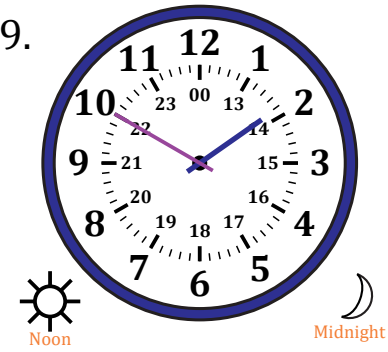

_____

10.
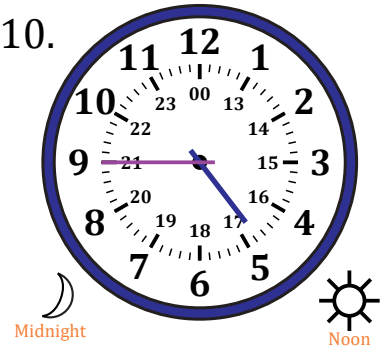

_____

11.
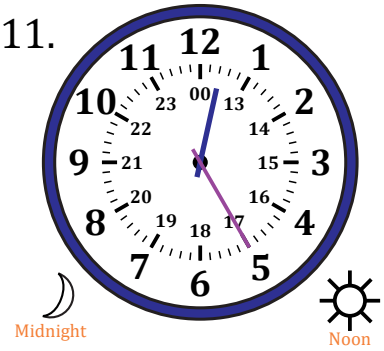

_____

12.
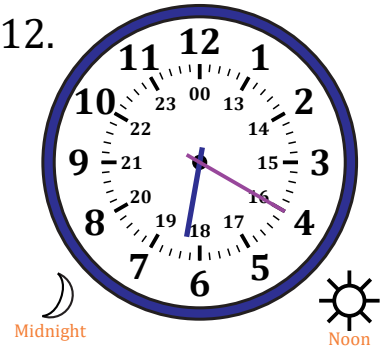

_____

Reading Time on Analog Clocks (J) Answers

Name: _____ Date: _____

Read each time and write it in the space under the clock.

1. 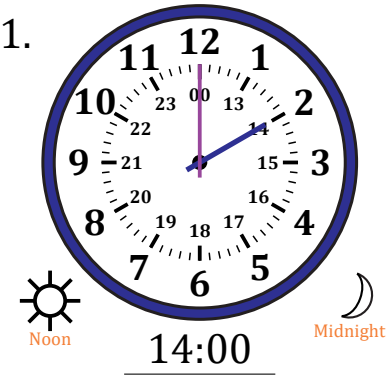

14:00

2. 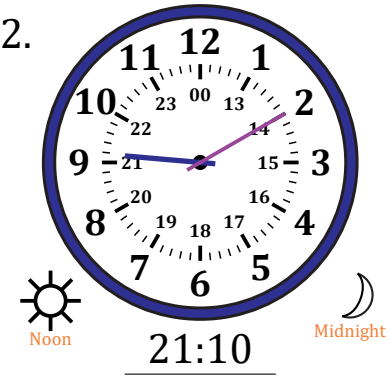

21:10

3. 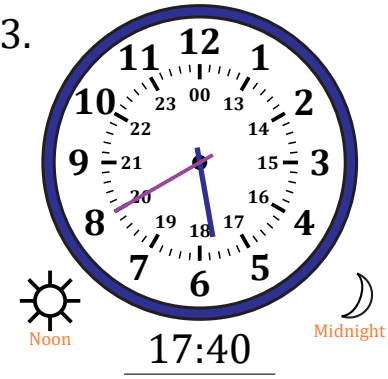

17:40

4. 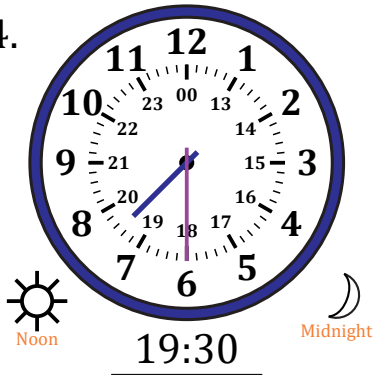

19:30

5. 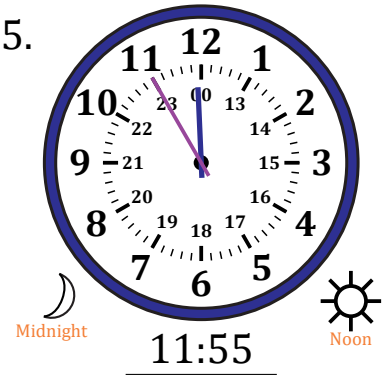

11:55

6. 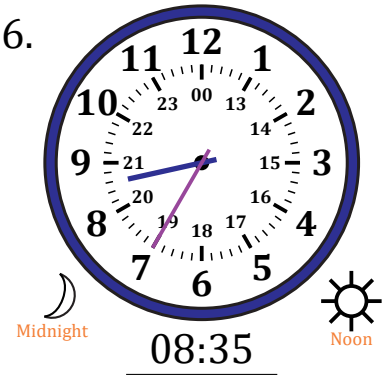

08:35

7. 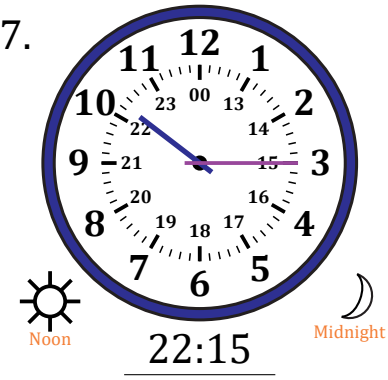

22:15

8. 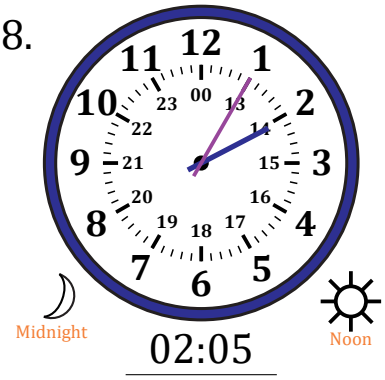

02:05

9. 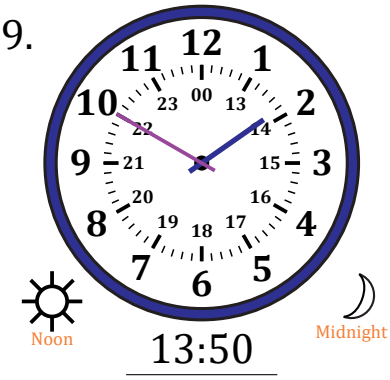

13:50

10. 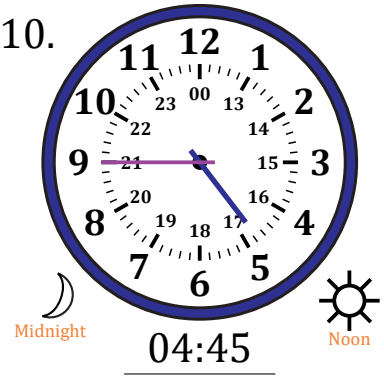

04:45

11. 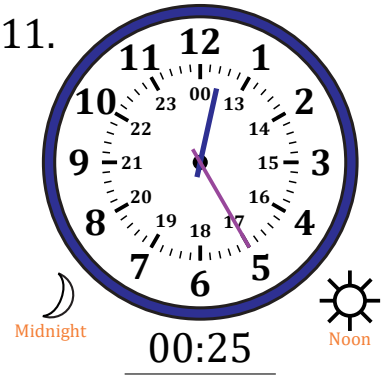

00:25

12. 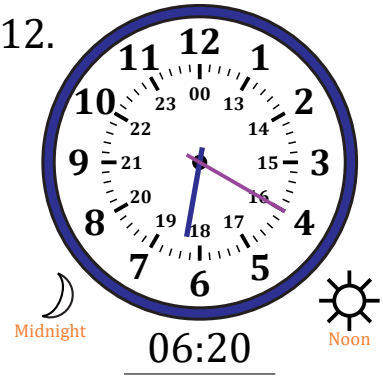

06:20