Reading Time on Analog Clocks (E)

Name: _____ Date: _____

Read each time and write it in the space under the clock.

1.

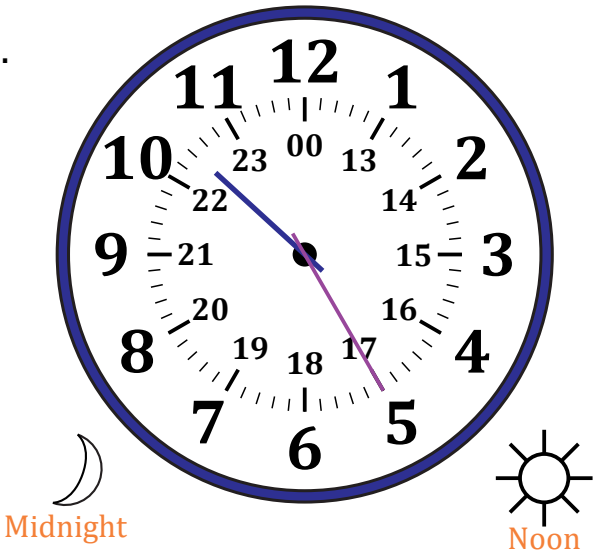

_____

2.

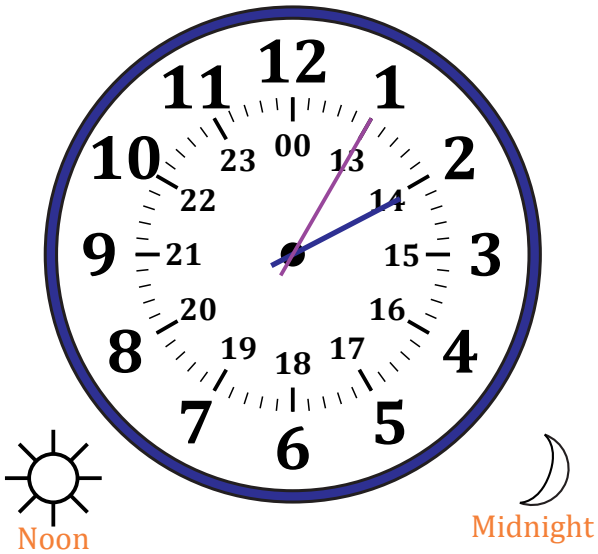

_____

3.

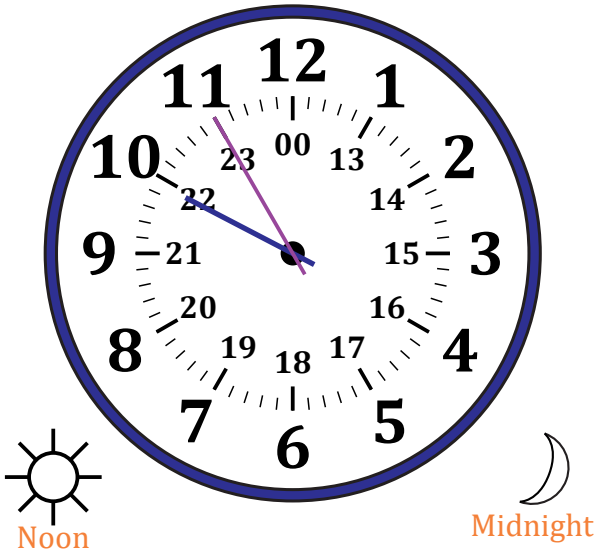

_____

4.

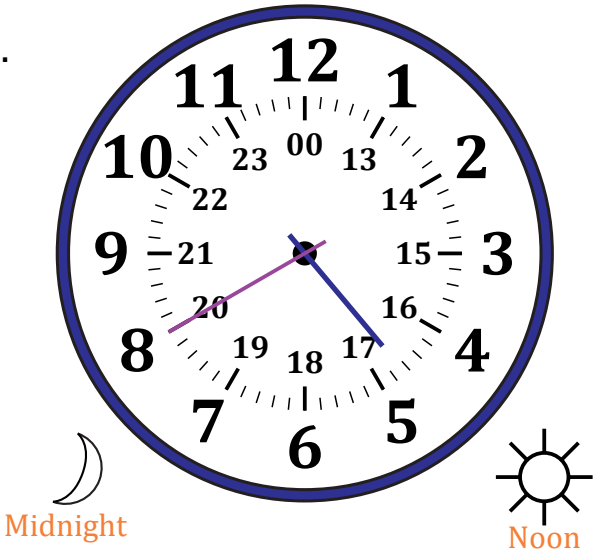

_____

Reading Time on Analog Clocks (E) Answers

Name: _____ Date: _____

Read each time and write it in the space under the clock.

1.

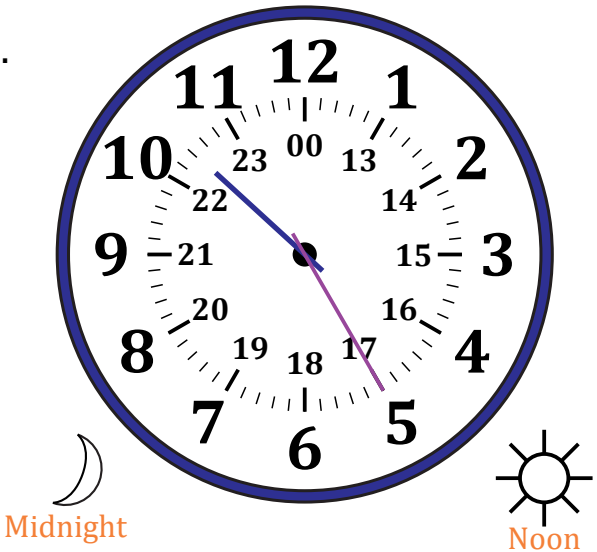

10:25

2.

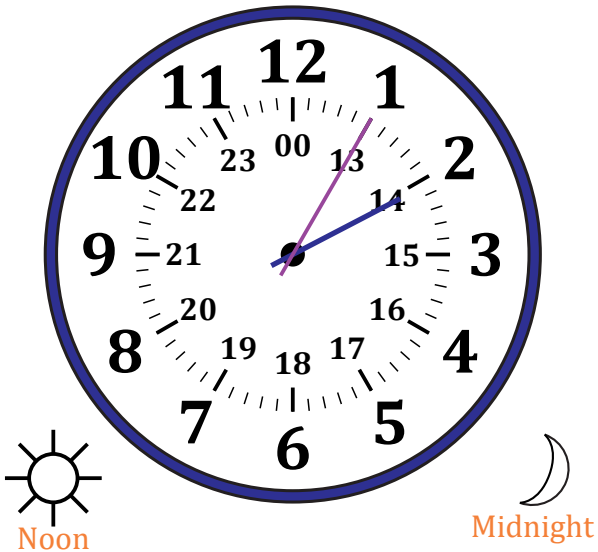

14:05

3.

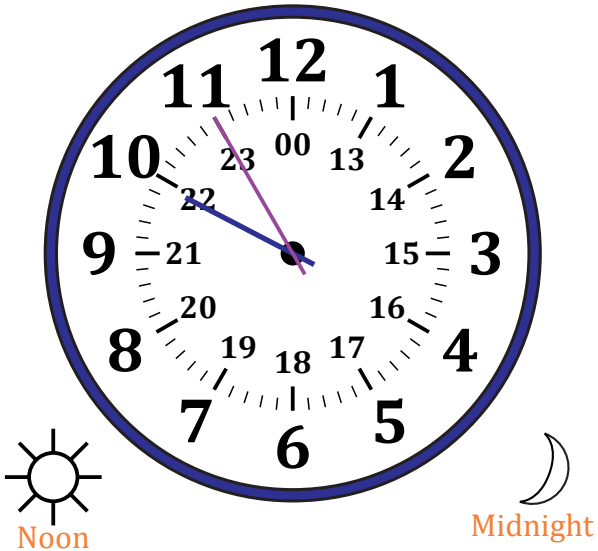

21:55

4.

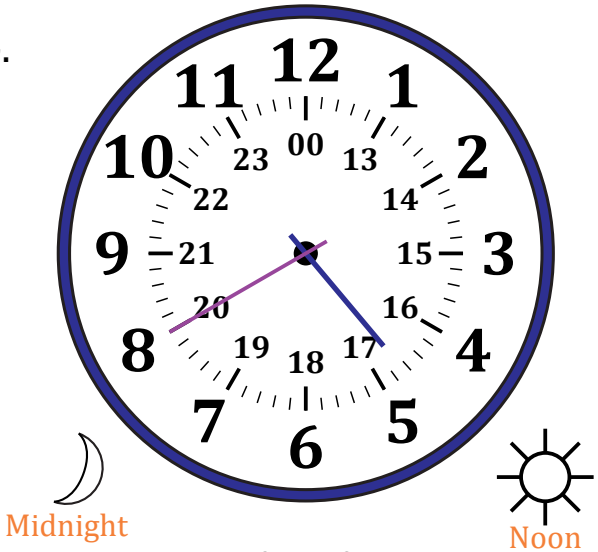

04:40