Reading Time on Analog Clocks (I)

Name: _____ Date: _____

Read each time and write it in the space under the clock.

1.

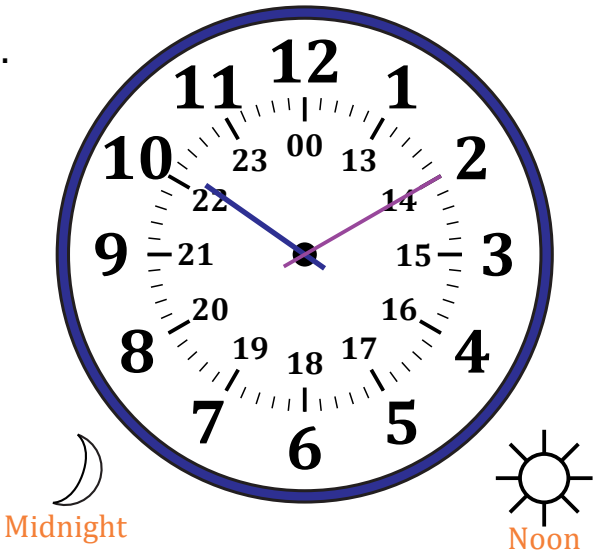

_____

2.

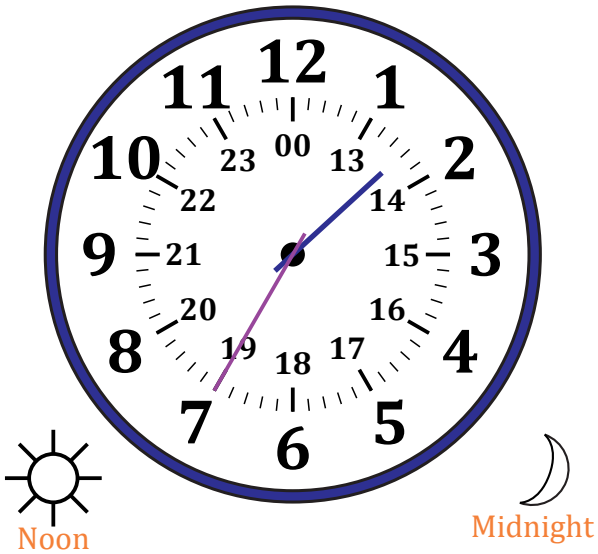

_____

3.

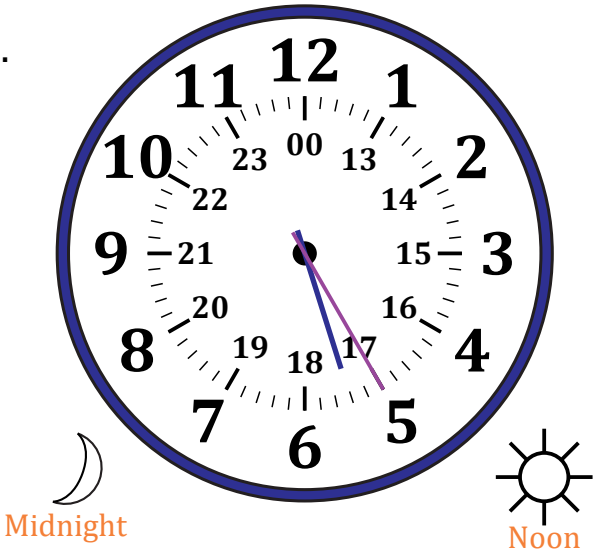

_____

4.

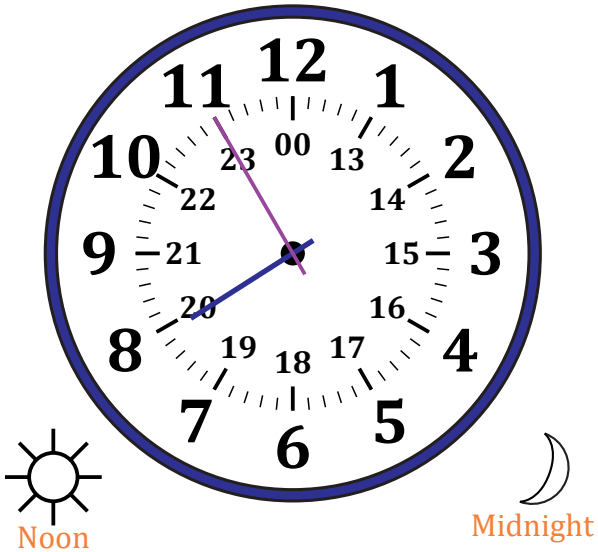

_____

Reading Time on Analog Clocks (I) Answers

Name: _____ Date: _____

Read each time and write it in the space under the clock.

1.

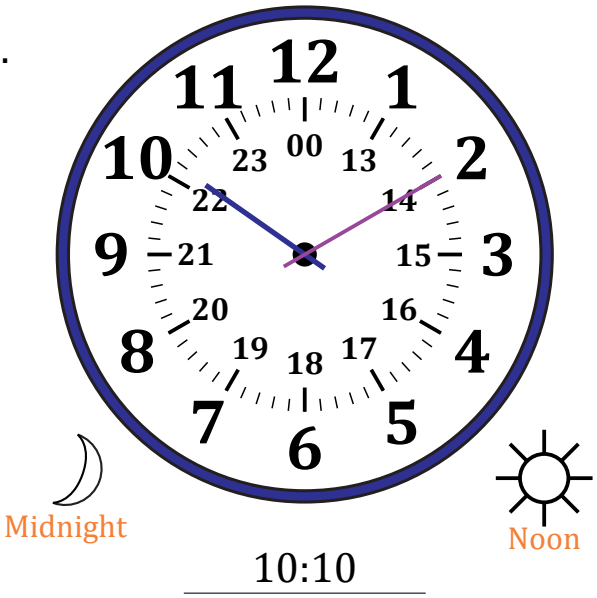

10:10

2.

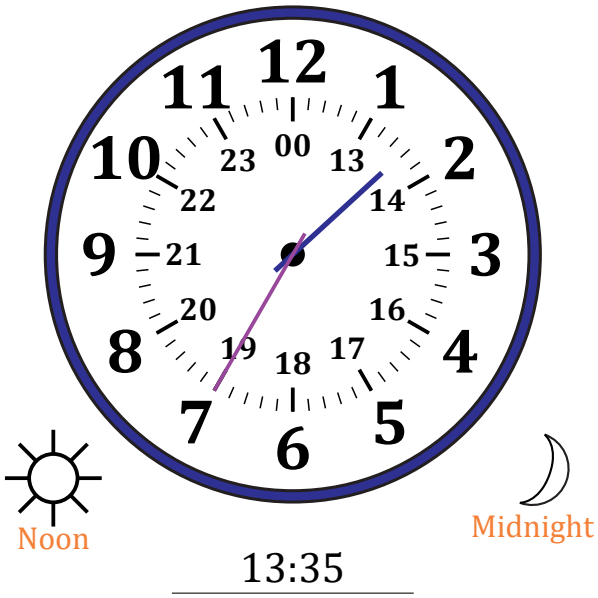

13:35

3.

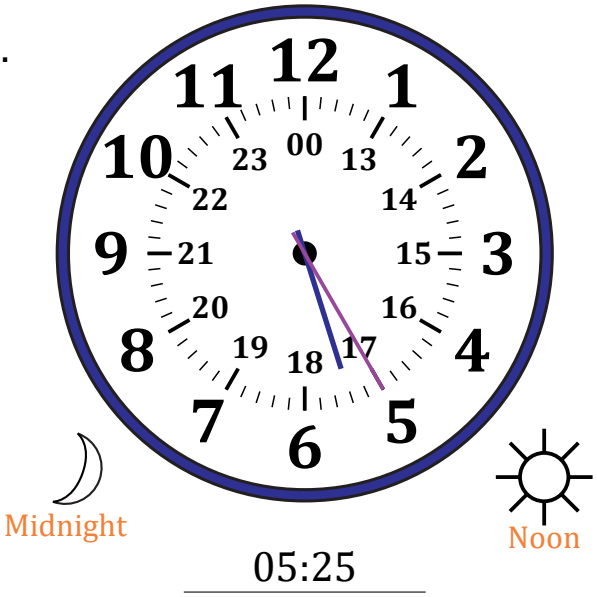

05:25

4.

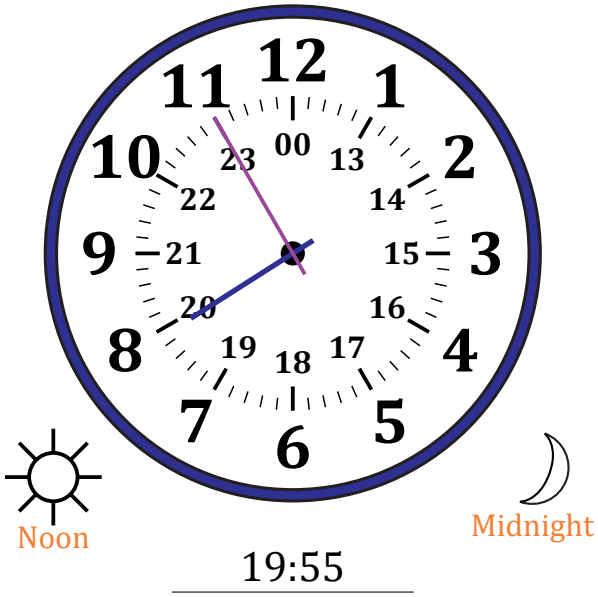

19:55