Reading Time on Analog Clocks (A)

Name: _____ Date: _____

Read each time and write it in the space under the clock.

1.
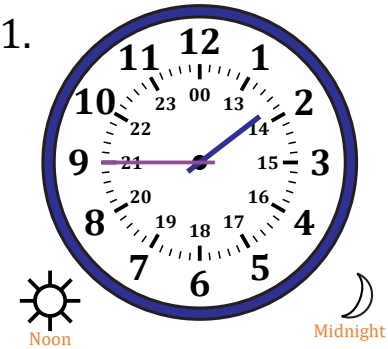

_____

2.
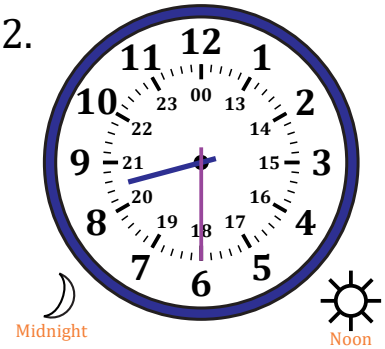

_____

3.
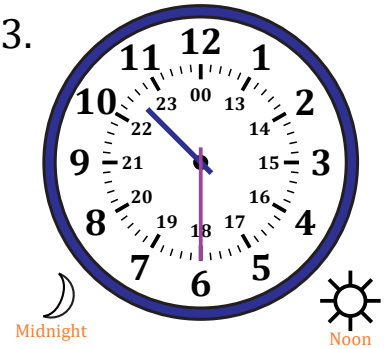

_____

4.
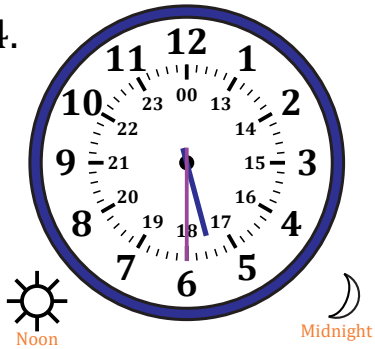

_____

5.
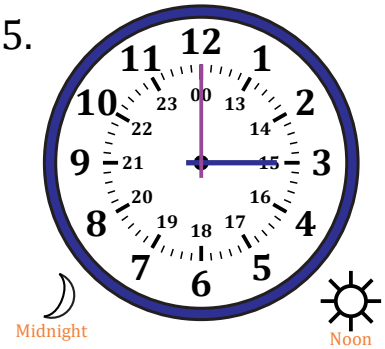

_____

6.
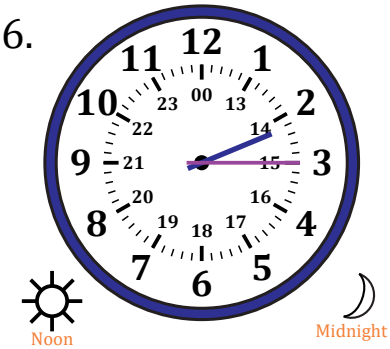

_____

7.
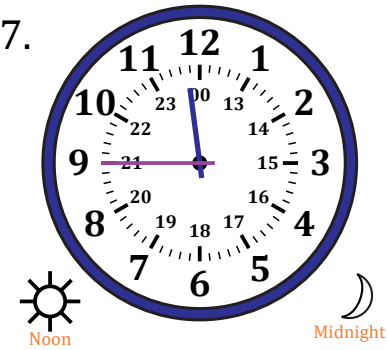

_____

8.
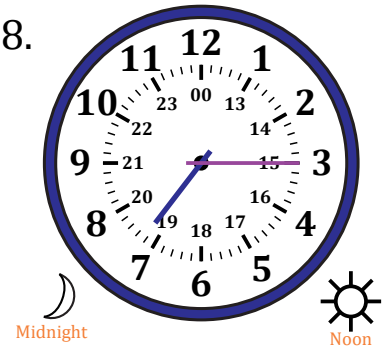

_____

9.
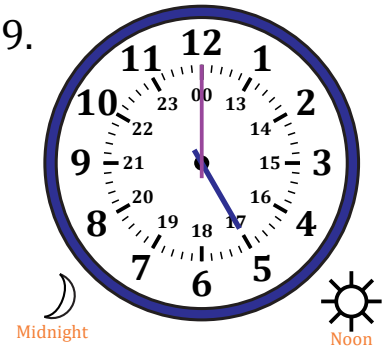

_____

10.
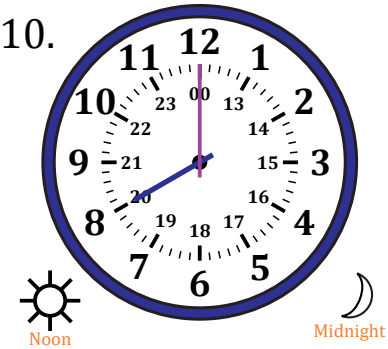

_____

11.
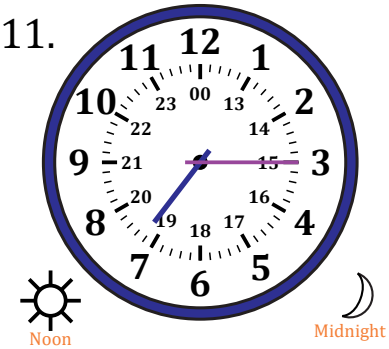

_____

12.
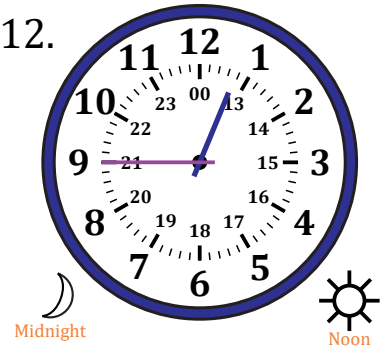

_____

Reading Time on Analog Clocks (A) Answers

Name: _____ Date: _____

Read each time and write it in the space under the clock.

1. 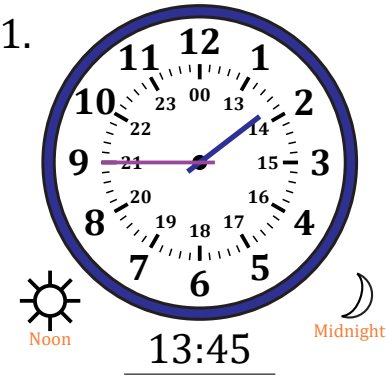

13:45

2. 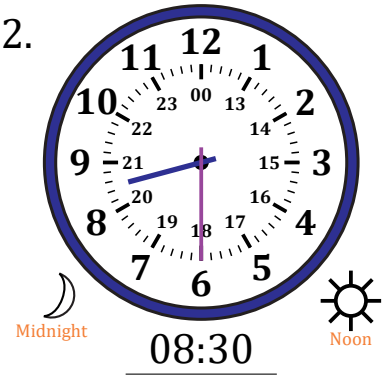

08:30

3. 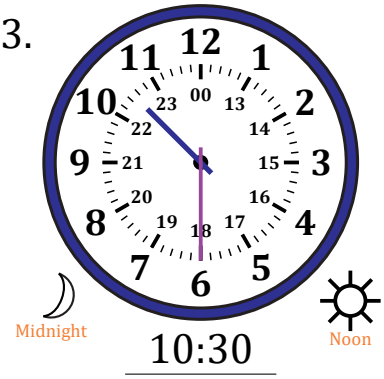

10:30

4. 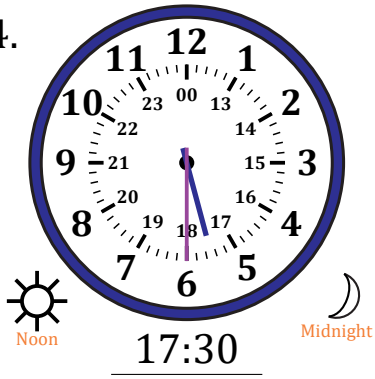

17:30

5. 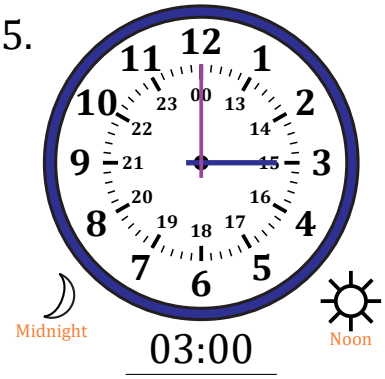

03:00

6. 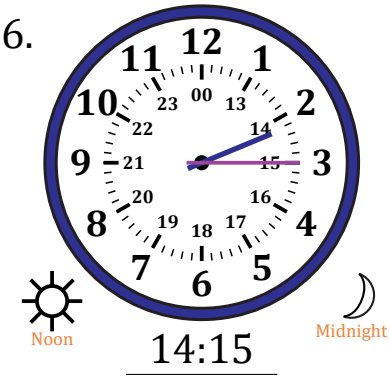

14:15

7. 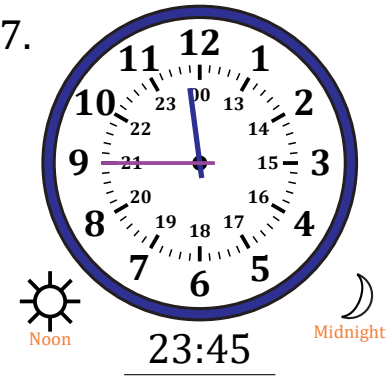

23:45

8. 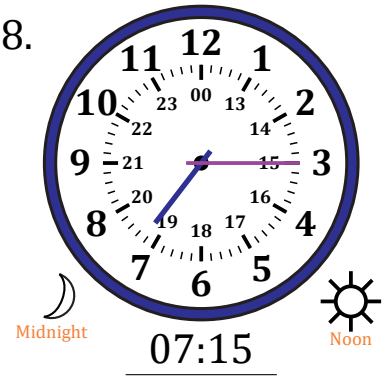

07:15

9. 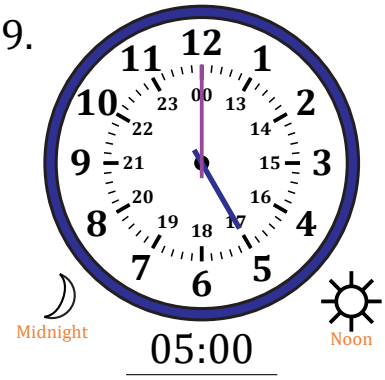

05:00

10. 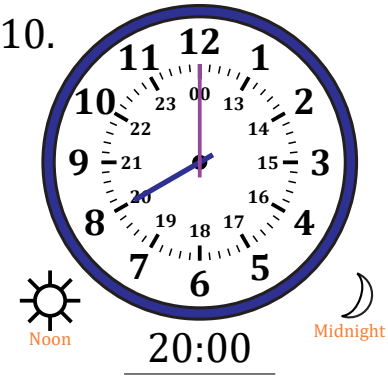

20:00

11. 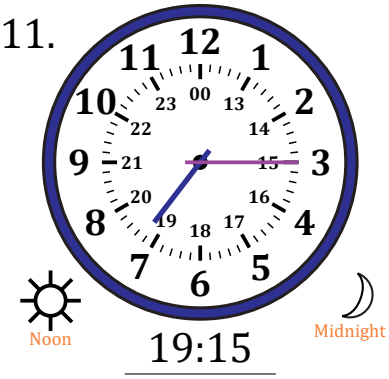

19:15

12. 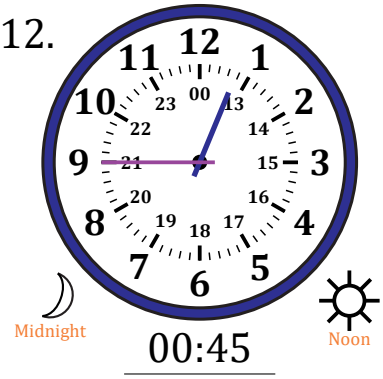

00:45