Reading Time on Analog Clocks (C)

Name: _____ Date: _____

Read each time and write it in the space under the clock.

1. 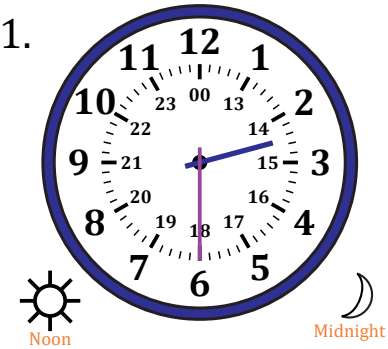

_____

2. 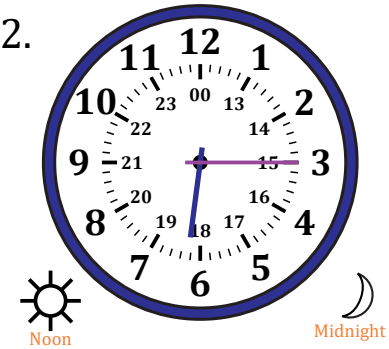

_____

3. 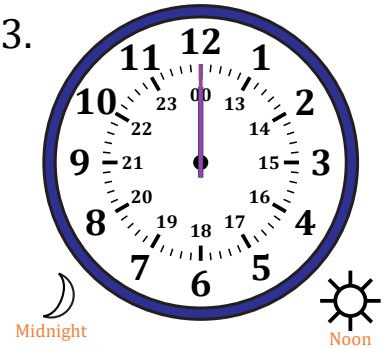

_____

4. 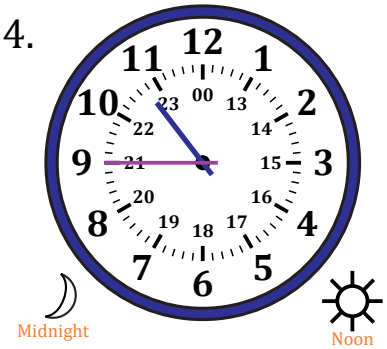

_____

5. 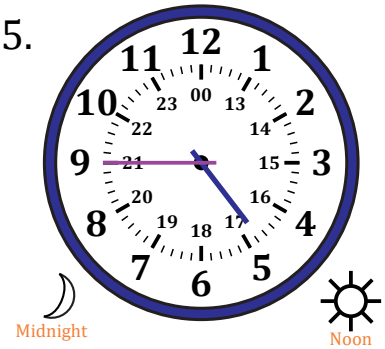

_____

6. 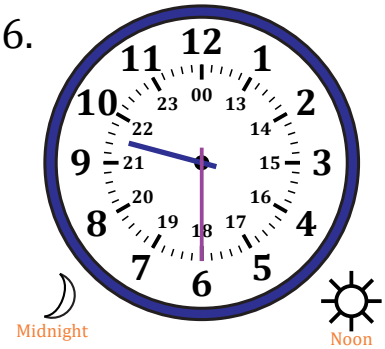

_____

7. 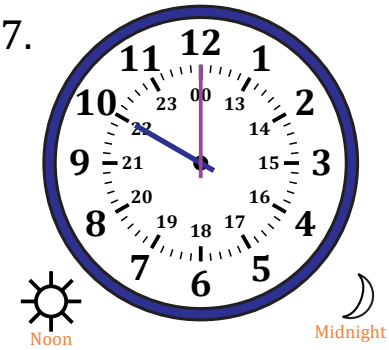

_____

8. 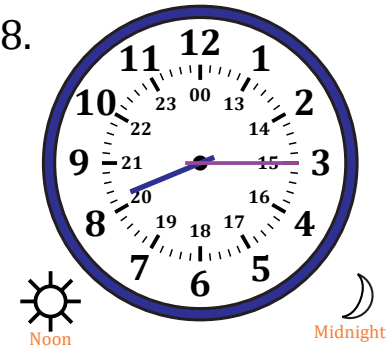

_____

9. 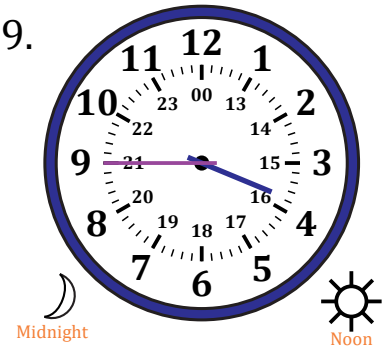

_____

10. 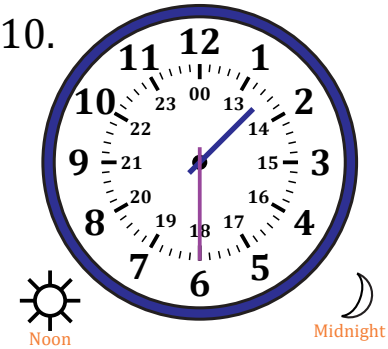

_____

11. 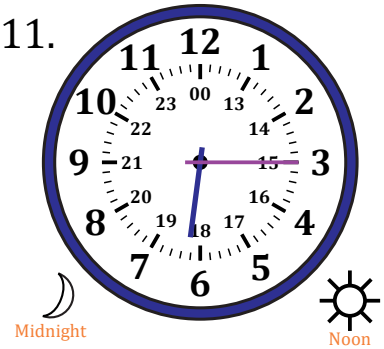

_____

12. 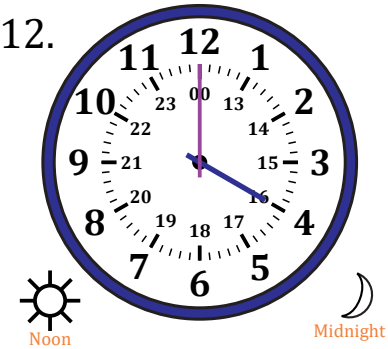

_____

Reading Time on Analog Clocks (C) Answers

Name: _____ Date: _____

Read each time and write it in the space under the clock.

1. 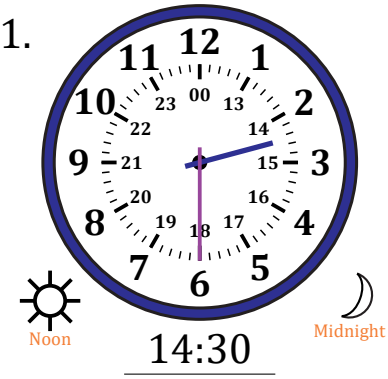

14:30

2. 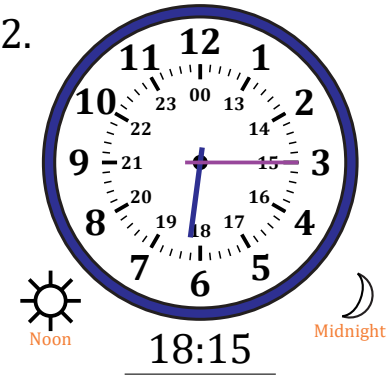

18:15

3. 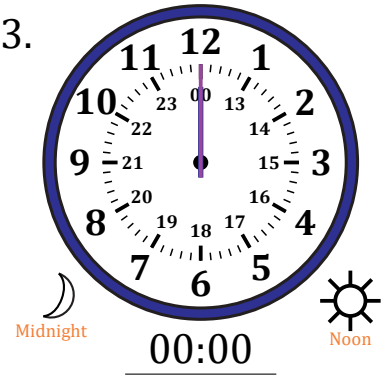

00:00

4. 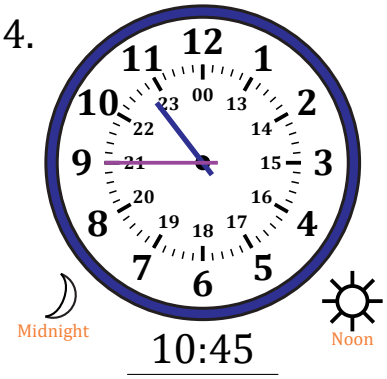

10:45

5. 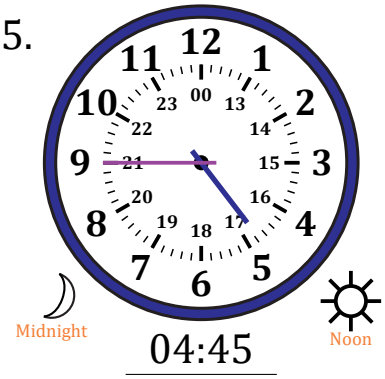

04:45

6. 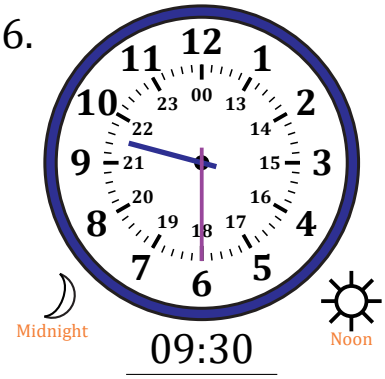

09:30

7. 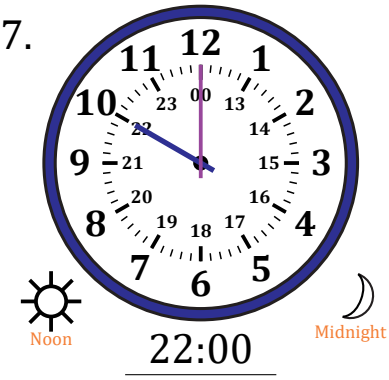

22:00

8. 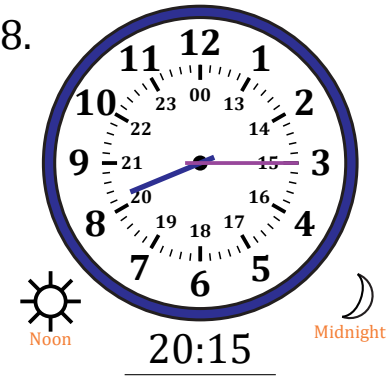

20:15

9. 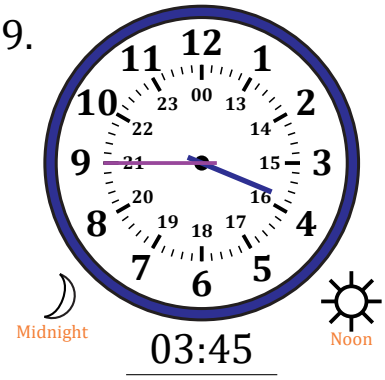

03:45

10. 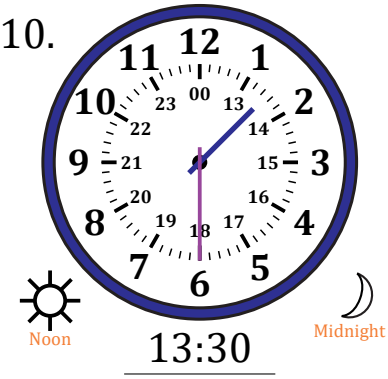

13:30

11. 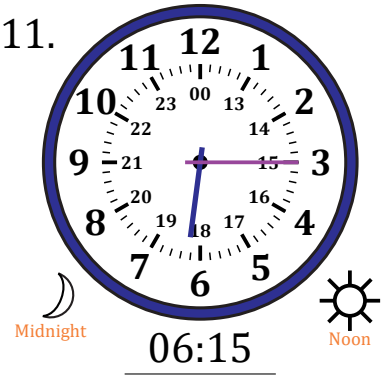

06:15

12. 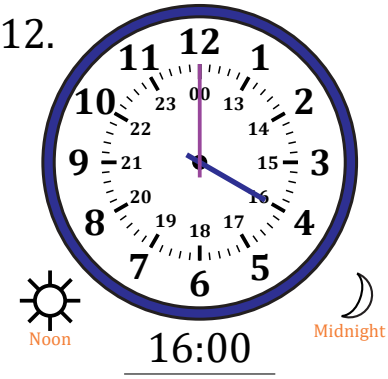

16:00