Reading Time on Analog Clocks (D)

Name: _____ Date: _____

Read each time and write it in the space under the clock.

1.
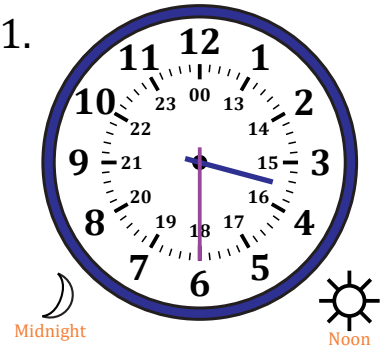

_____

2.
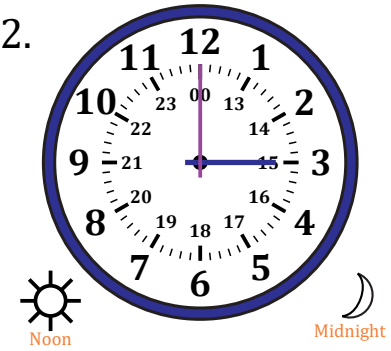

_____

3.
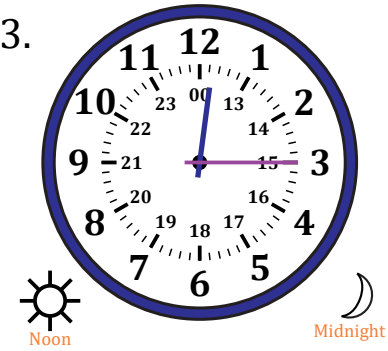

_____

4.
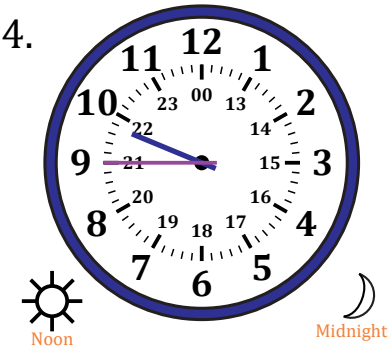

_____

5.
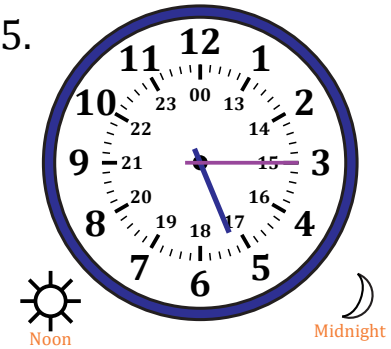

_____

6.
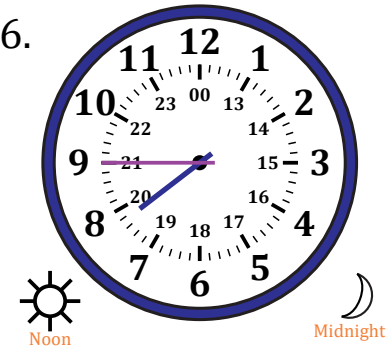

_____

7.
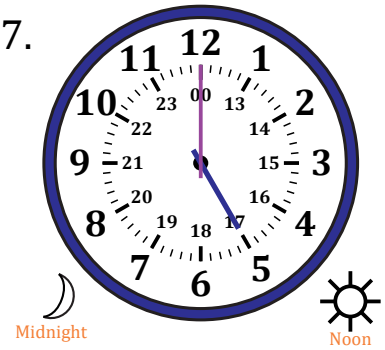

_____

8.
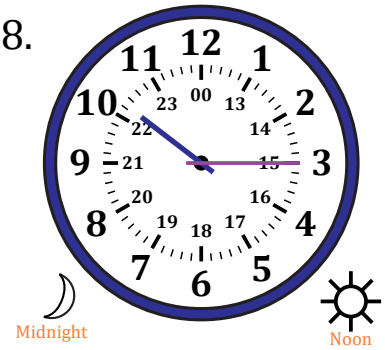

_____

9.
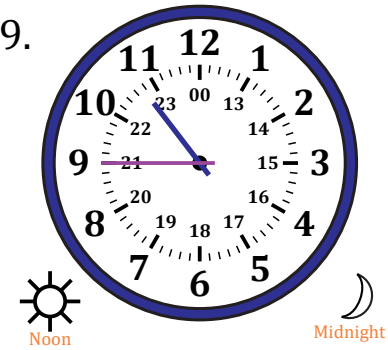

_____

10.
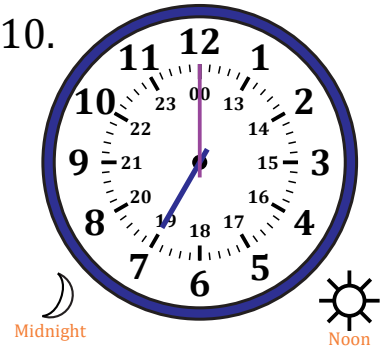

_____

11.
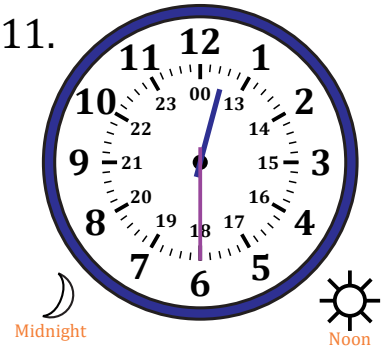

_____

12.
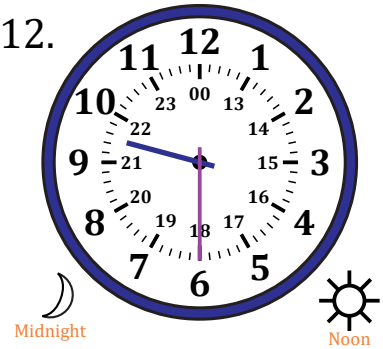

_____

Reading Time on Analog Clocks (D) Answers

Name: _____ Date: _____

Read each time and write it in the space under the clock.

1. 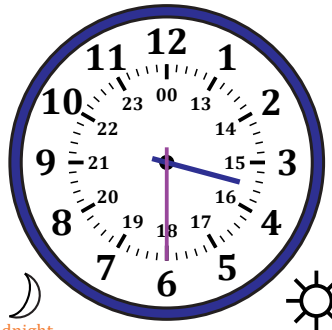

03:30

2. 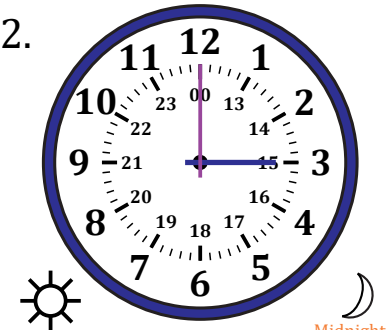

15:00

3. 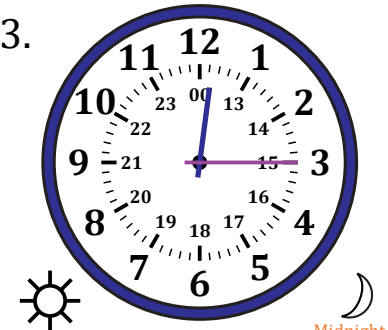

12:15

4. 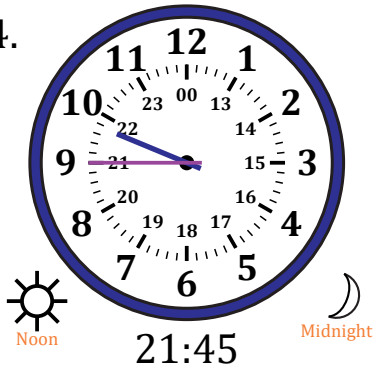

21:45

5. 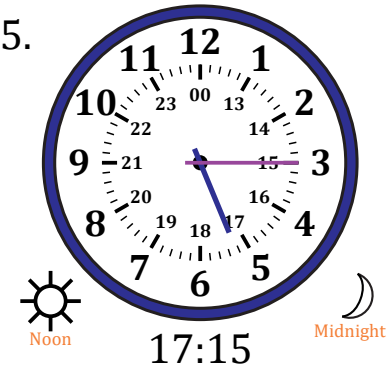

17:15

6. 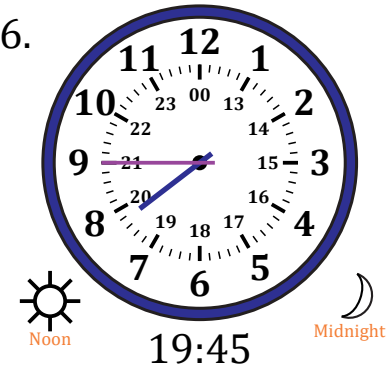

19:45

7. 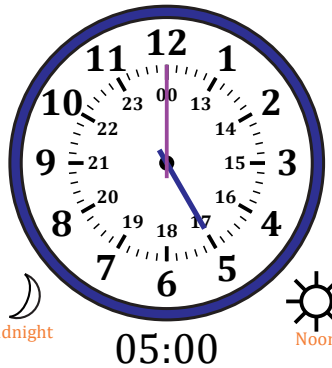

05:00

8. 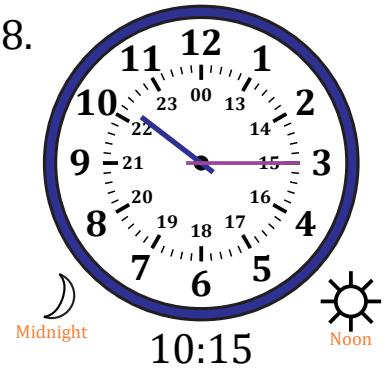

10:15

9. 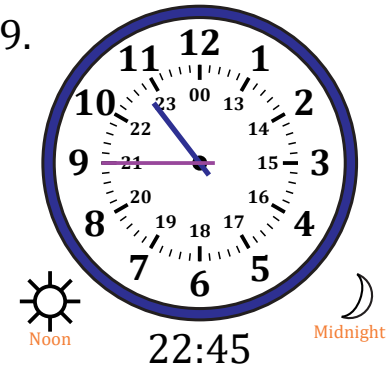

22:45

10. 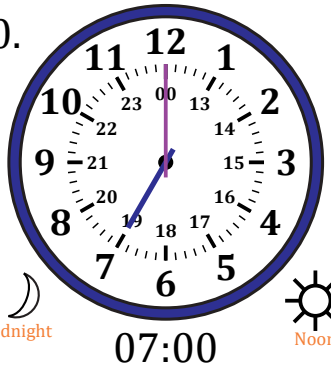

07:00

11. 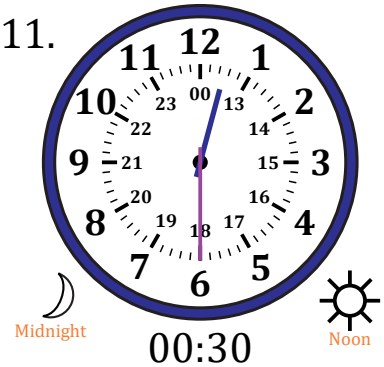

00:30

12. 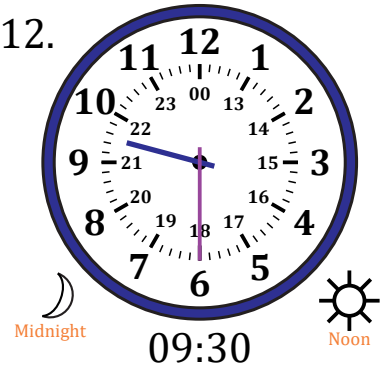

09:30