Reading Time on Analog Clocks (F)

Name: _____ Date: _____

Read each time and write it in the space under the clock.

1.
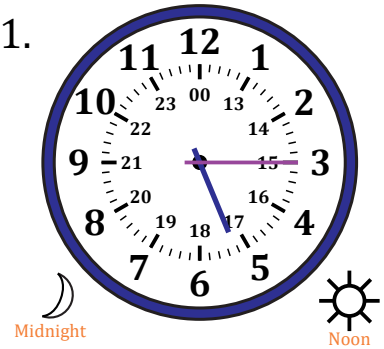

_____

2.
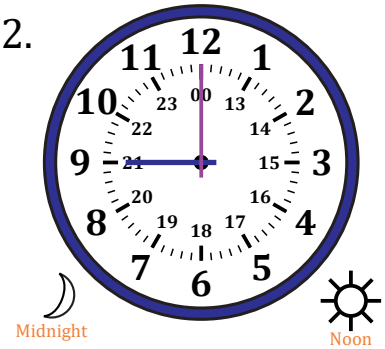

_____

3.
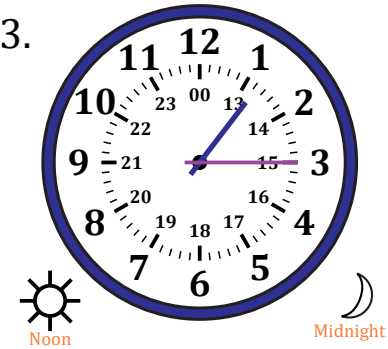

_____

4.
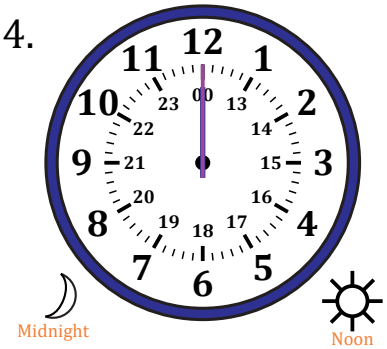

_____

5.
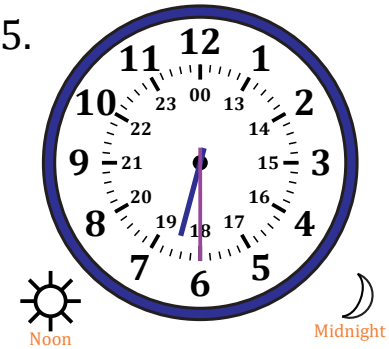

_____

6.
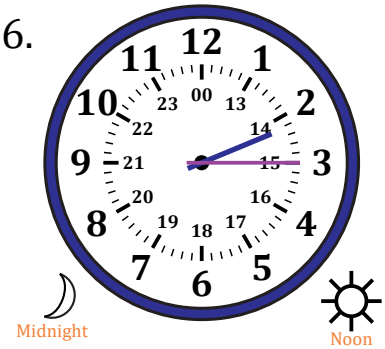

_____

7.
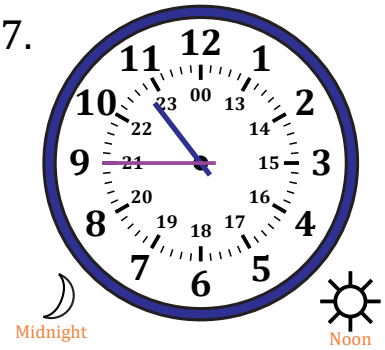

_____

8.
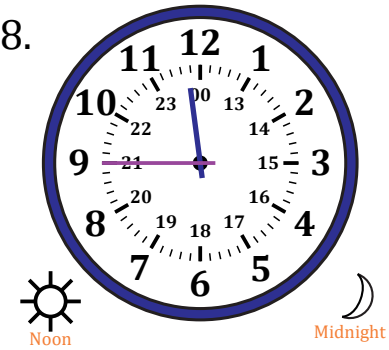

_____

9.
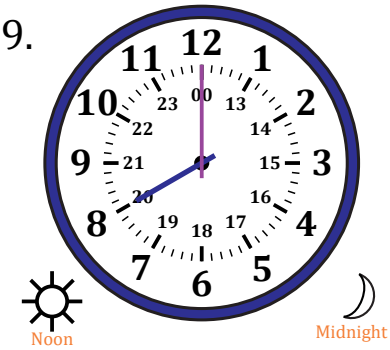

_____

10.
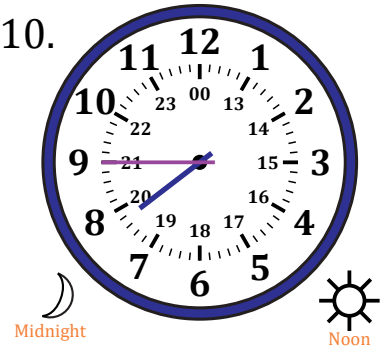

_____

11.
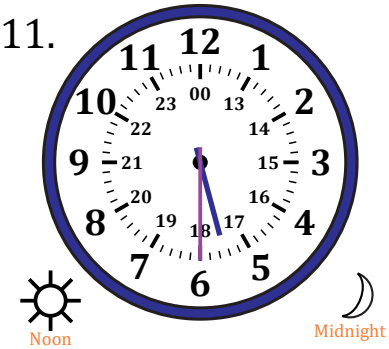

_____

12.
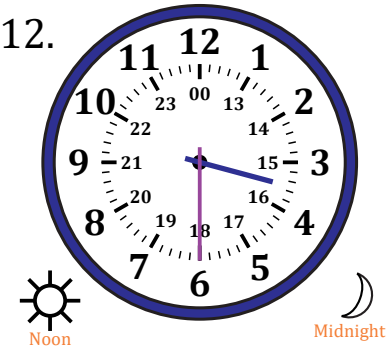

_____

Reading Time on Analog Clocks (F) Answers

Name: _____ Date: _____

Read each time and write it in the space under the clock.

1. 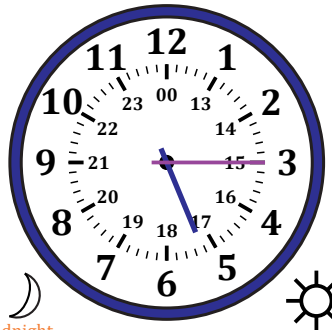

05:15

2. 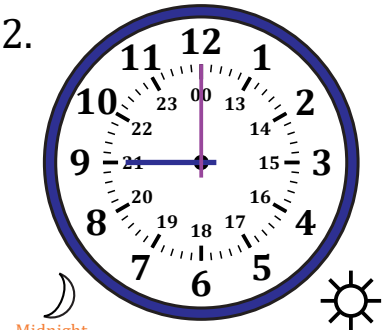

09:00

3. 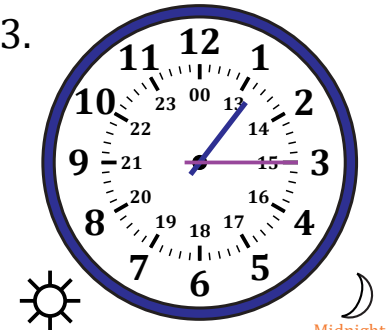

13:15

4. 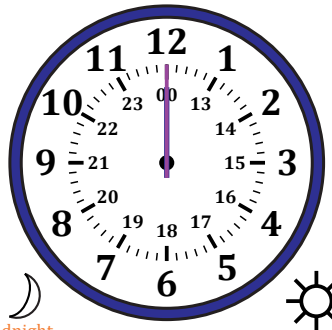

00:00

5. 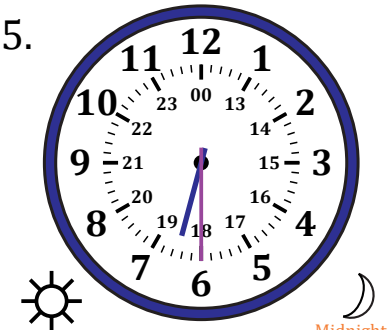

18:30

6. 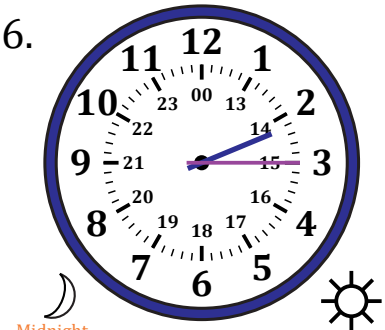

02:15

7. 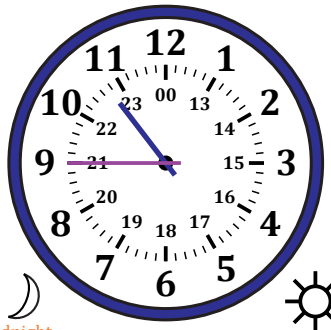

10:45

8. 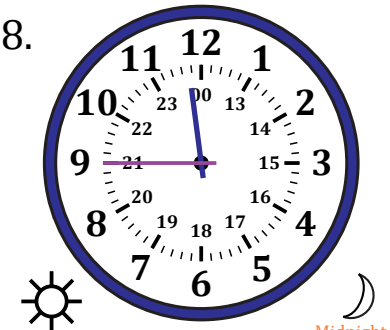

23:45

9. 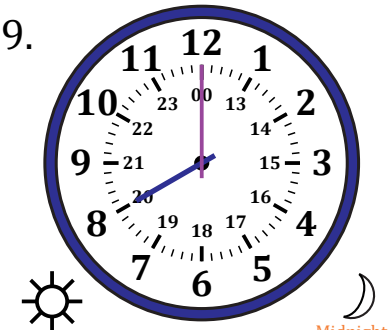

20:00

10. 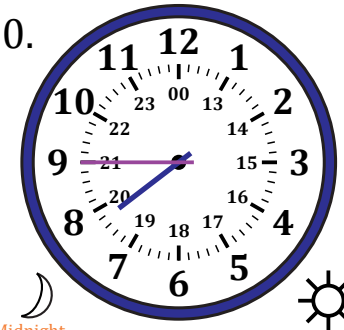

07:45

11. 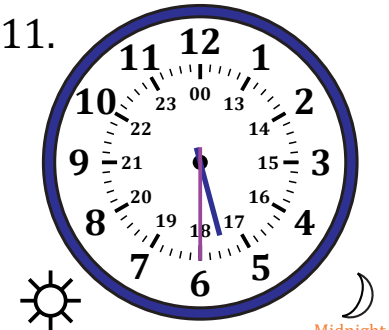

17:30

12. 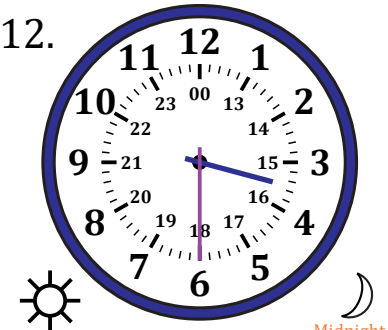

15:30