Reading Time on Analog Clocks (G)

Name: _____ Date: _____

Read each time and write it in the space under the clock.

1.
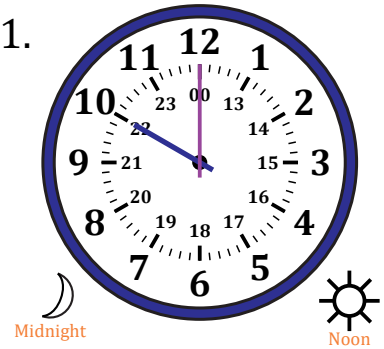

_____

2.
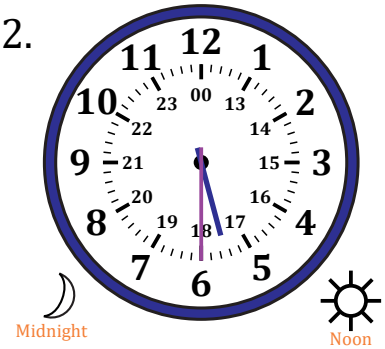

_____

3.
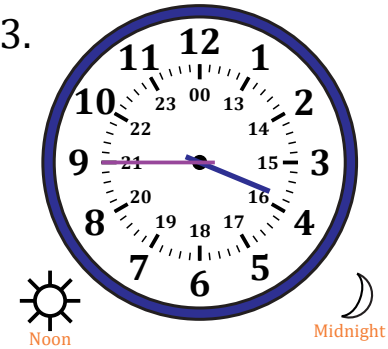

_____

4.
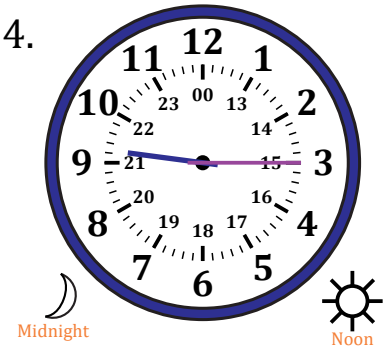

_____

5.
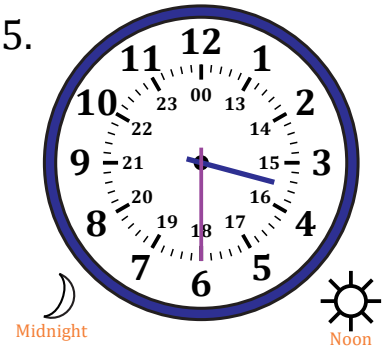

_____

6.
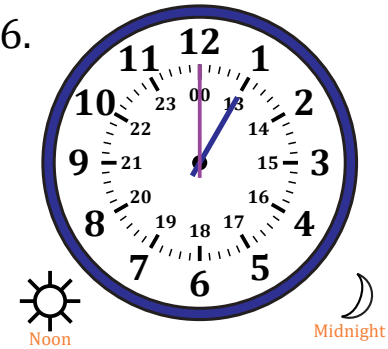

_____

7.
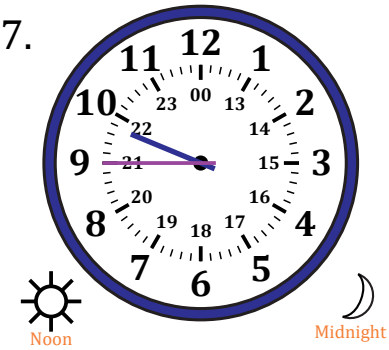

_____

8.
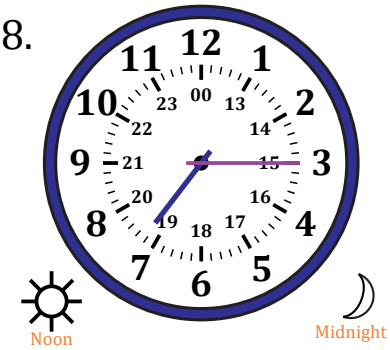

_____

9.
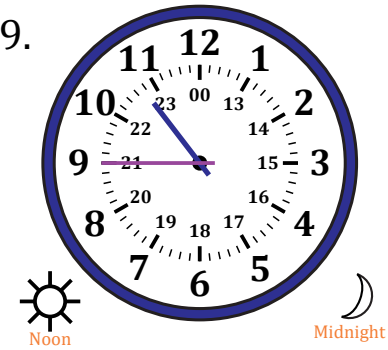

_____

10.
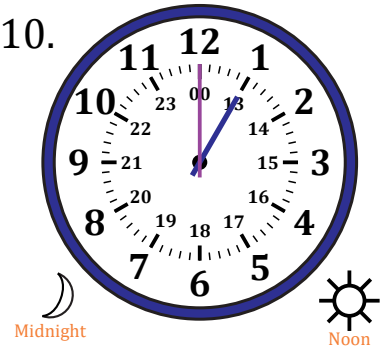

_____

11.
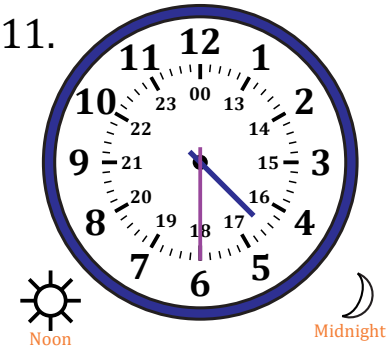

_____

12.
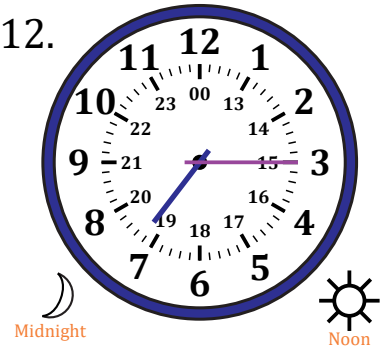

_____

Reading Time on Analog Clocks (G) Answers

Name: _____ Date: _____

Read each time and write it in the space under the clock.

1. 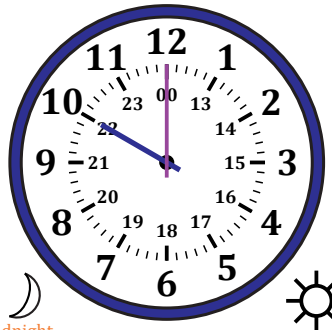

10:00

2. 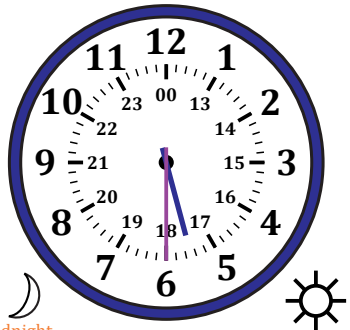

05:30

3. 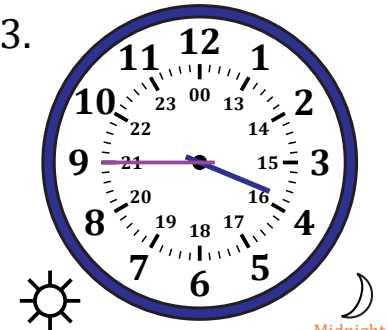

15:45

4. 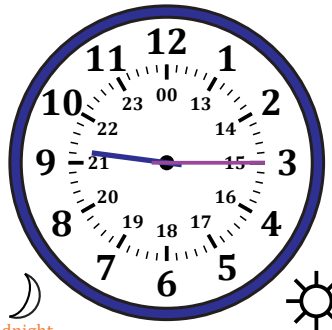

09:15

5. 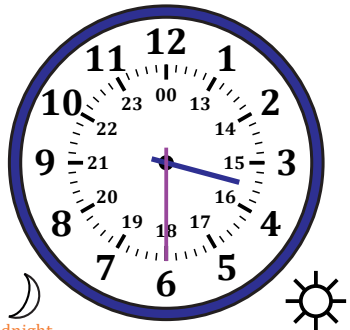

03:30

6. 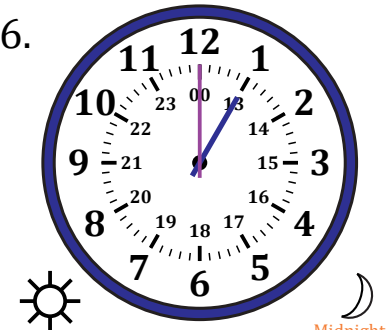

13:00

7. 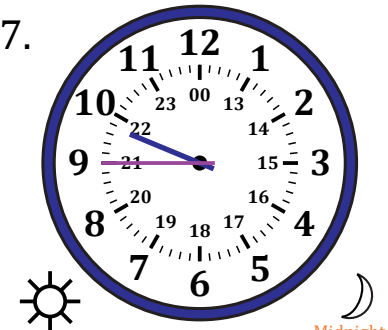

21:45

8. 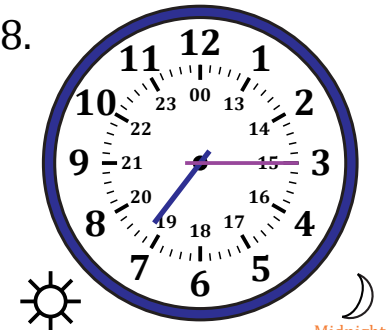

19:15

9. 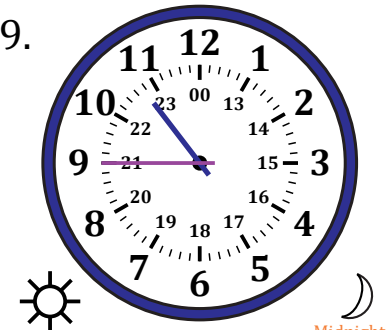

22:45

10. 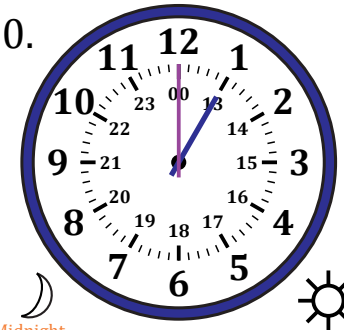

01:00

11. 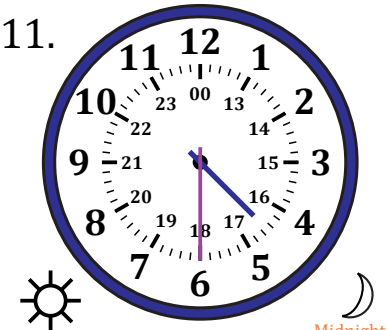

16:30

12. 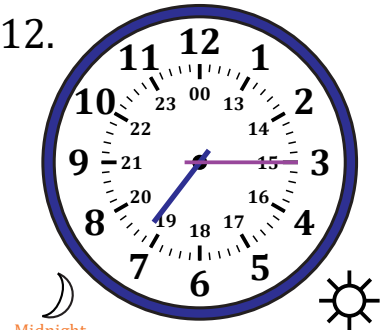

07:15