Reading Time on Analog Clocks (A)

Name: _____ Date: _____

Read each time and write it in the space under the clock.

1.
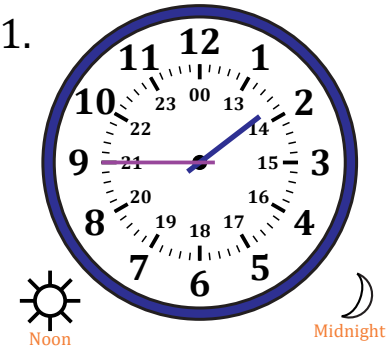

_____

2.
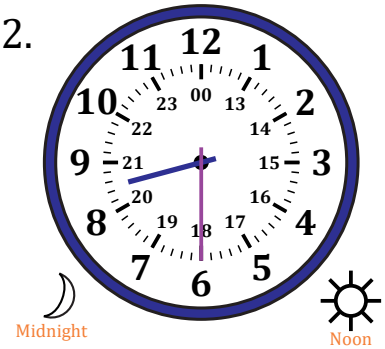

_____

3.
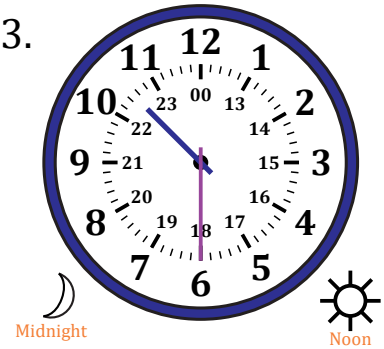

_____

4.
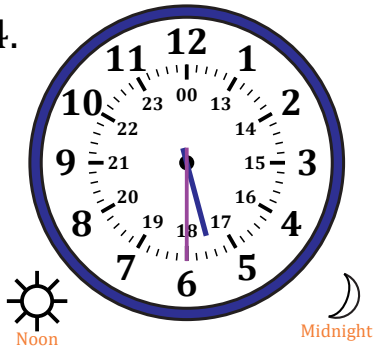

_____

5.
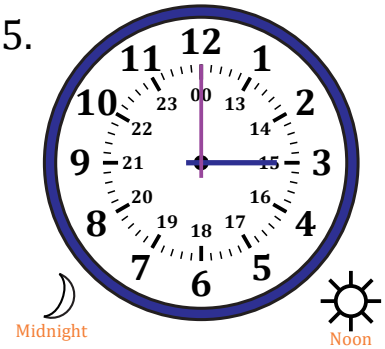

_____

6.
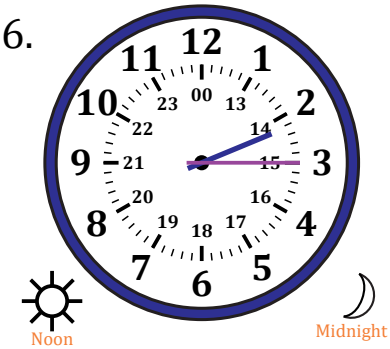

_____

7.
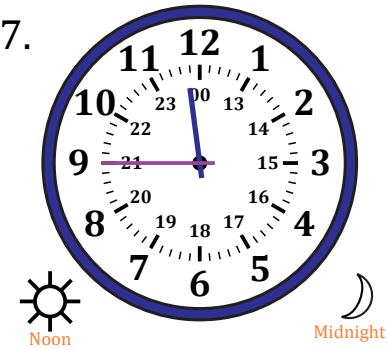

_____

8.
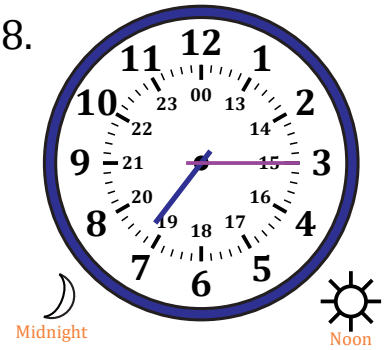

_____

9.
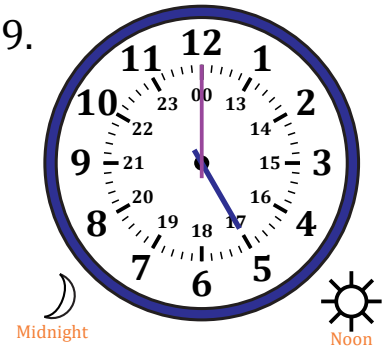

_____

10.
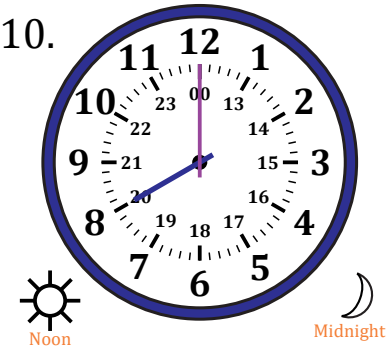

_____

11.
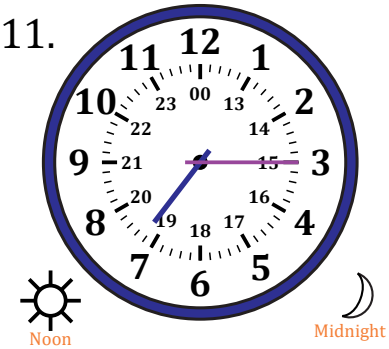

_____

12.
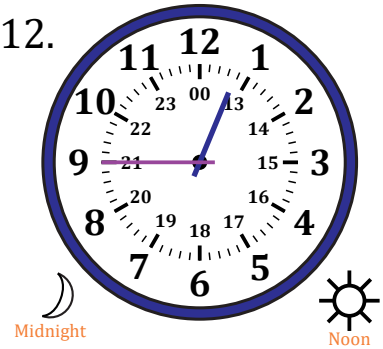

_____

Reading Time on Analog Clocks (A) Answers

Name: _____ Date: _____

Read each time and write it in the space under the clock.

1. 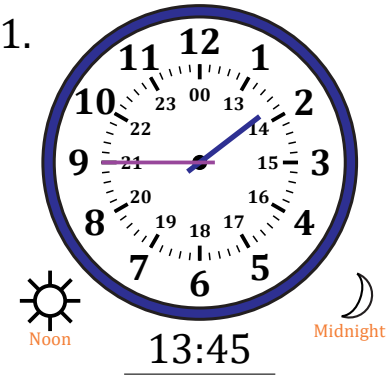

13:45

2. 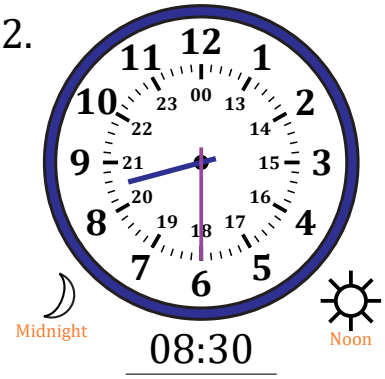

08:30

3. 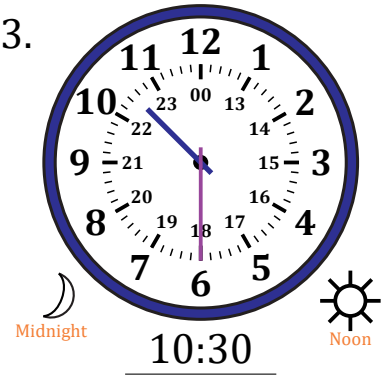

10:30

4. 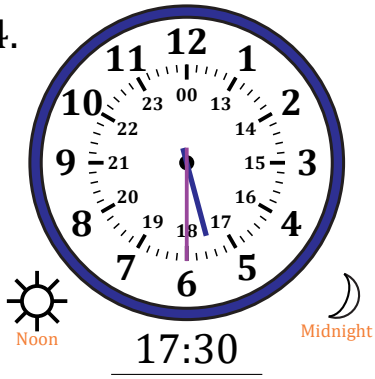

17:30

5. 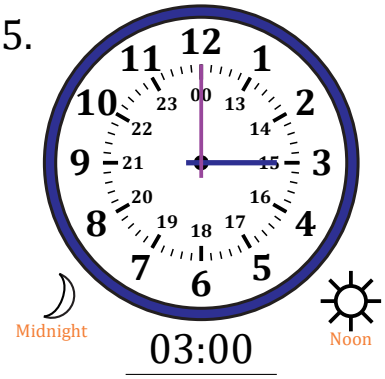

03:00

6. 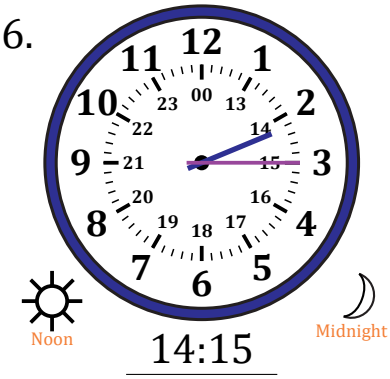

14:15

7. 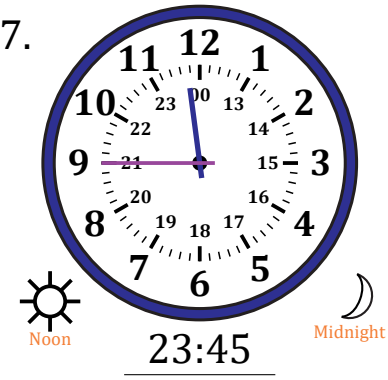

23:45

8. 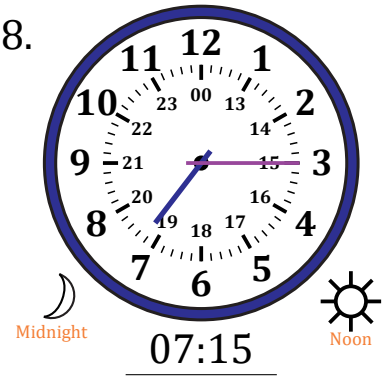

07:15

9. 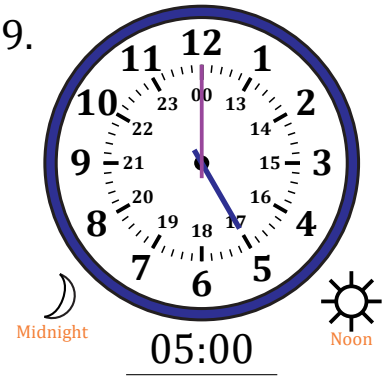

05:00

10. 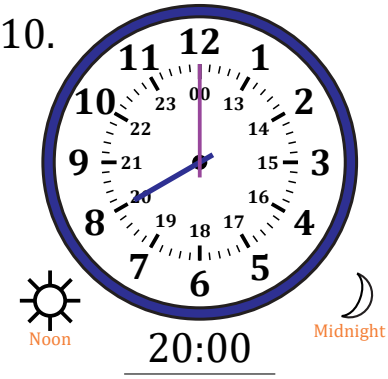

20:00

11. 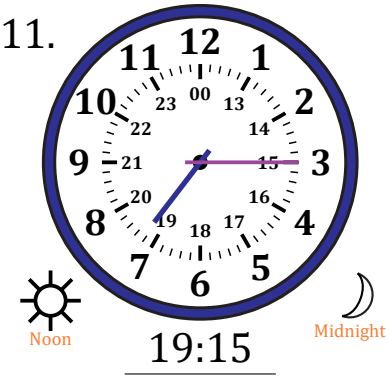

19:15

12. 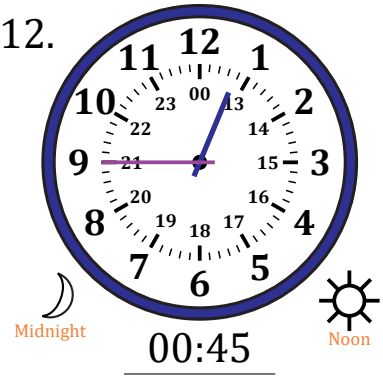

00:45

Reading Time on Analog Clocks (B)

Name: _____ Date: _____

Read each time and write it in the space under the clock.

1.
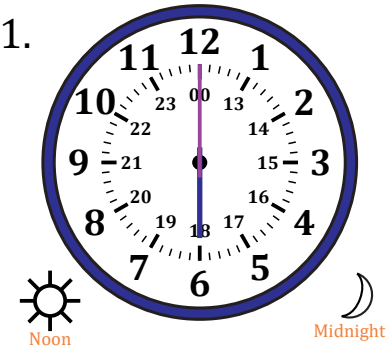

_____

2.
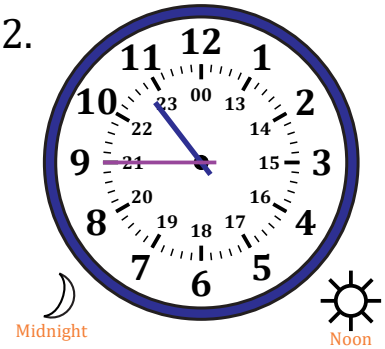

_____

3.
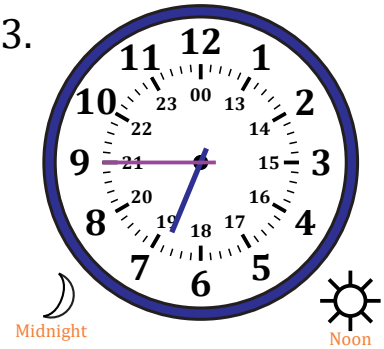

_____

4.
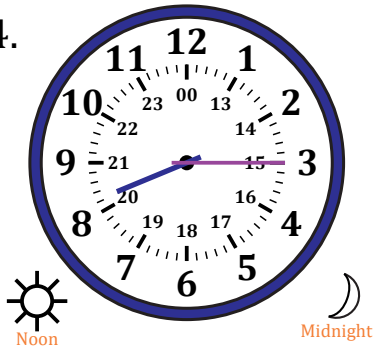

_____

5.
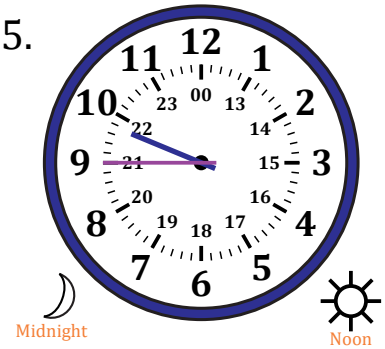

_____

6.
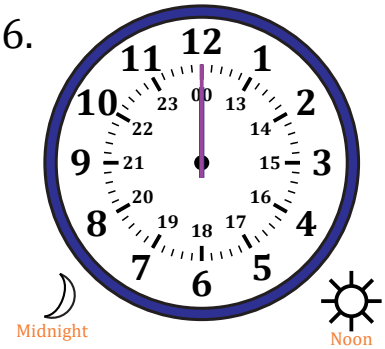

_____

7.
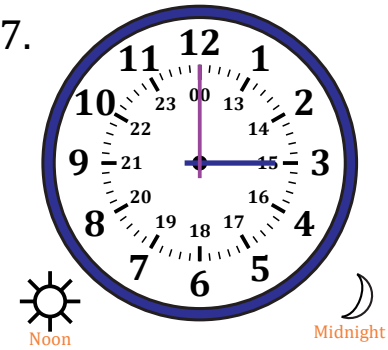

_____

8.
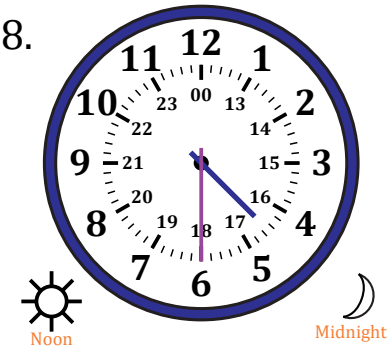

_____

9.
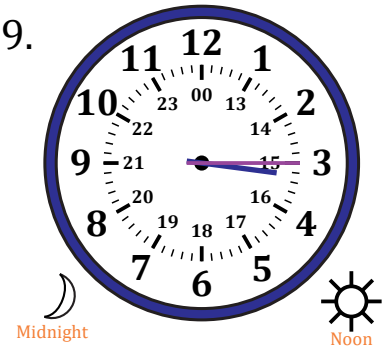

_____

10.
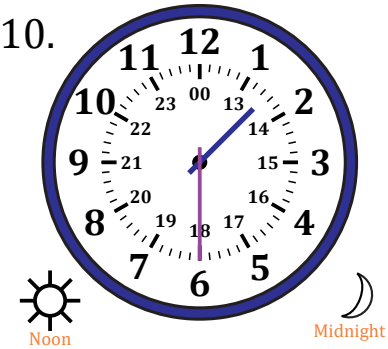

_____

11.
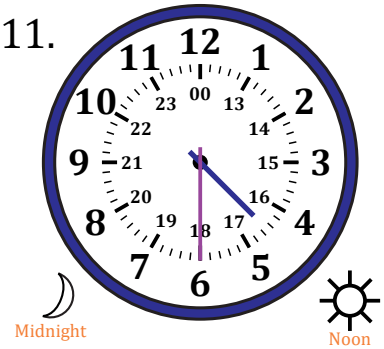

_____

12.
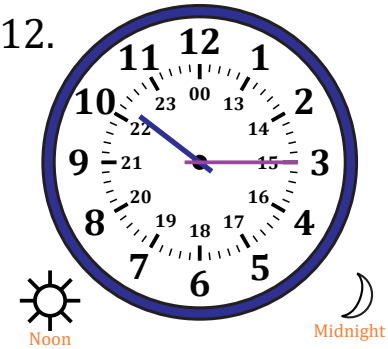

_____

Reading Time on Analog Clocks (B) Answers

Name: _____ Date: _____

Read each time and write it in the space under the clock.

1. 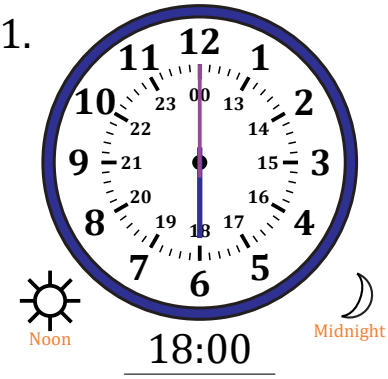

18:00

2. 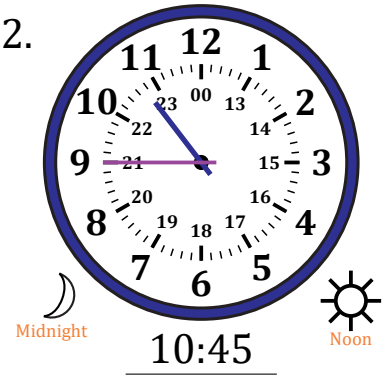

10:45

3. 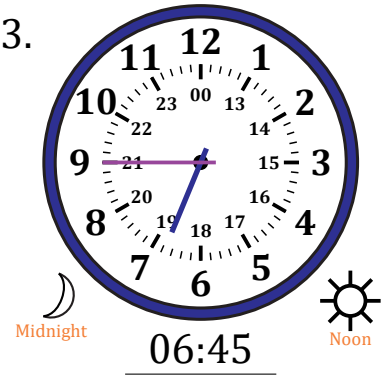

06:45

4. 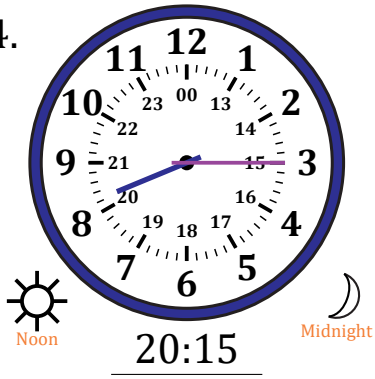

20:15

5. 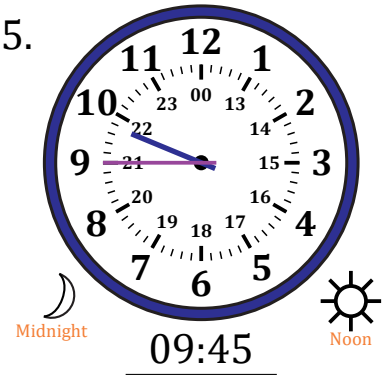

09:45

6. 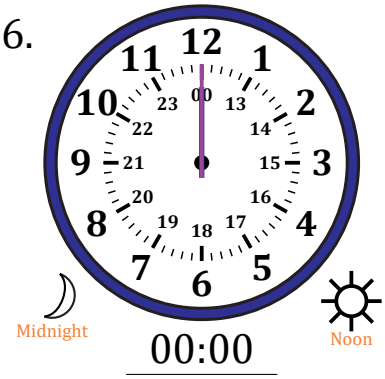

00:00

7. 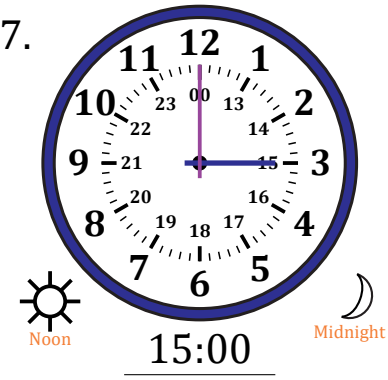

15:00

8. 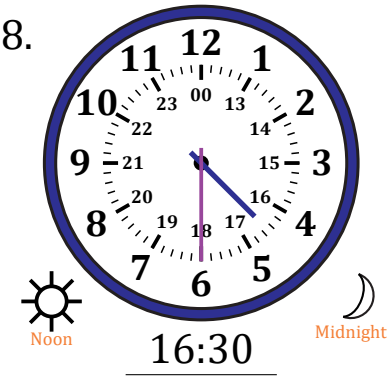

16:30

9. 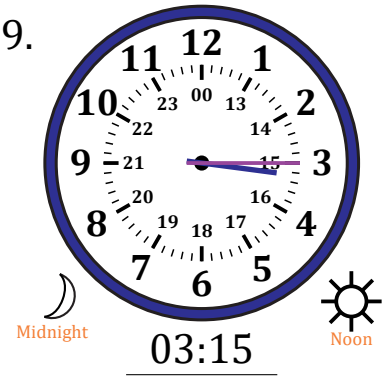

03:15

10. 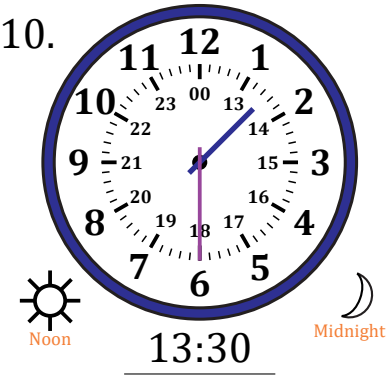

13:30

11. 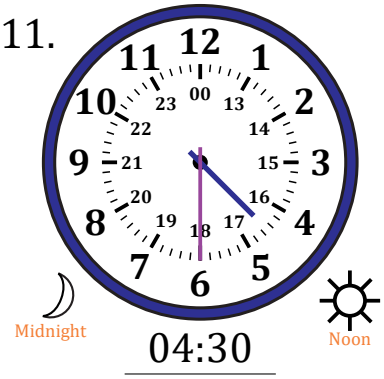

04:30

12. 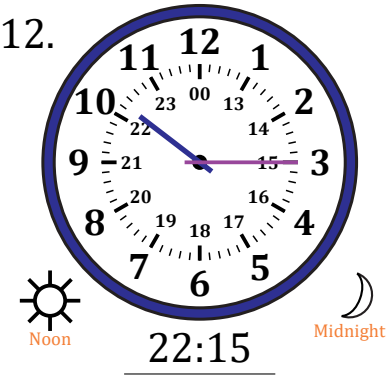

22:15

Reading Time on Analog Clocks (C)

Name: _____ Date: _____

Read each time and write it in the space under the clock.

1. 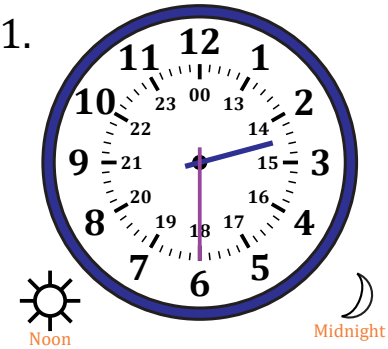

_____

2. 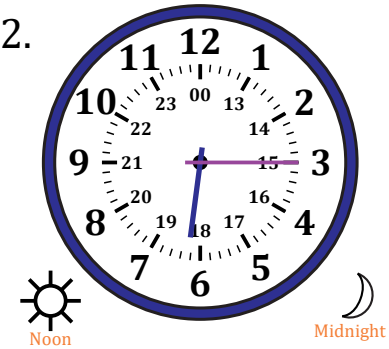

_____

3. 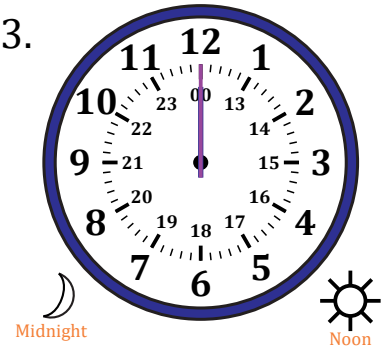

_____

4. 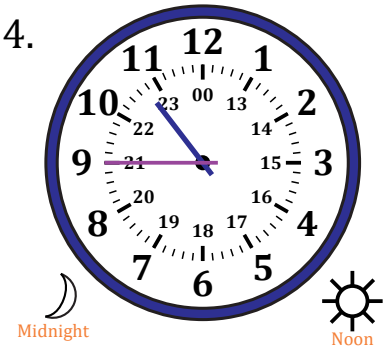

_____

5. 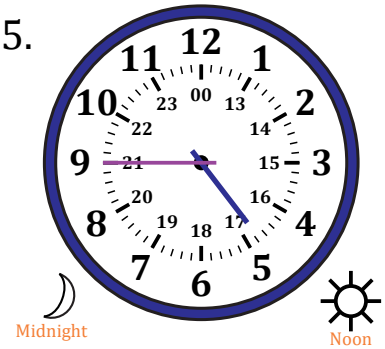

_____

6. 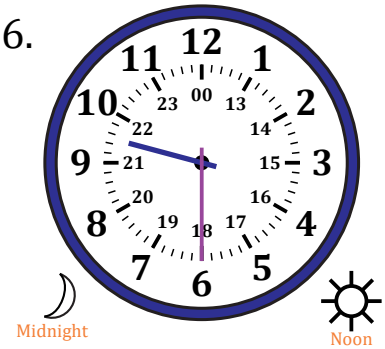

_____

7. 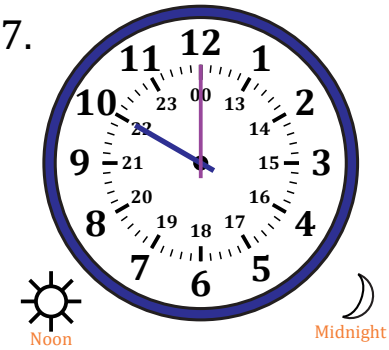

_____

8. 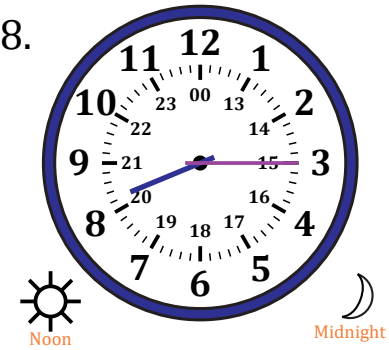

_____

9. 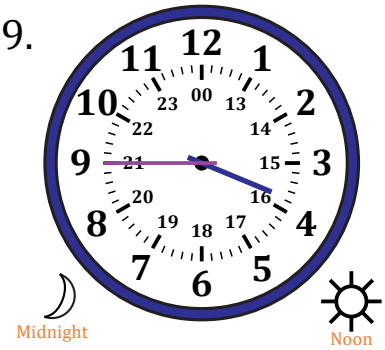

_____

10. 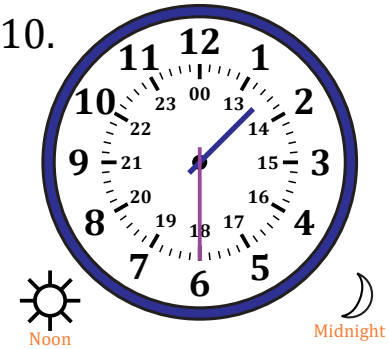

_____

11. 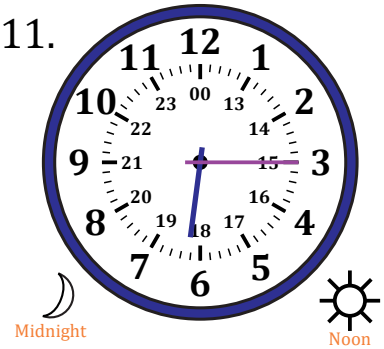

_____

12. 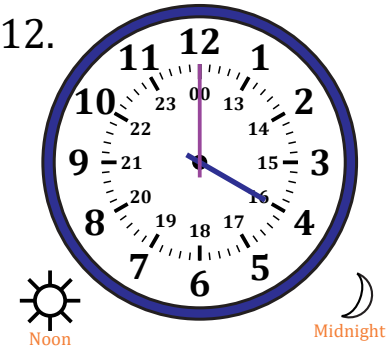

_____

Reading Time on Analog Clocks (C) Answers

Name: _____ Date: _____

Read each time and write it in the space under the clock.

1. 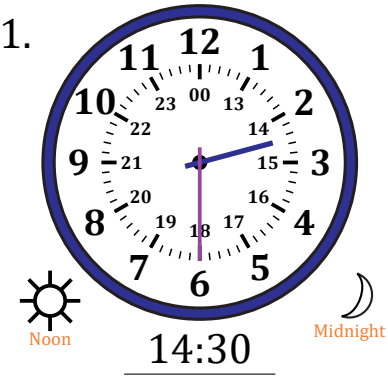

14:30

2. 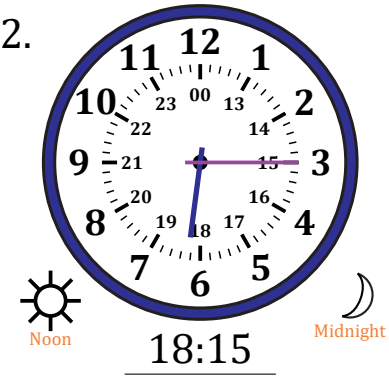

18:15

3. 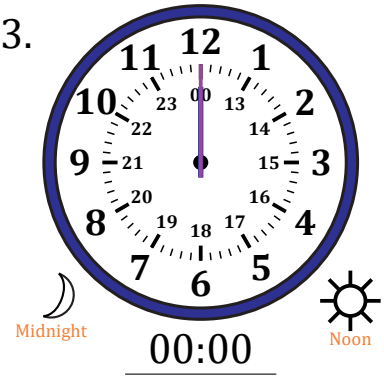

00:00

4. 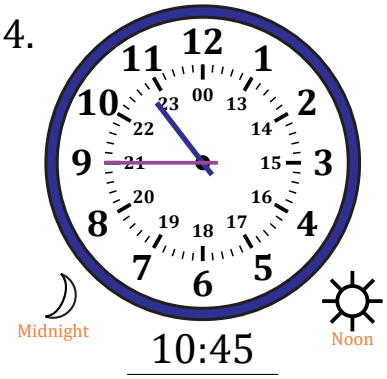

10:45

5. 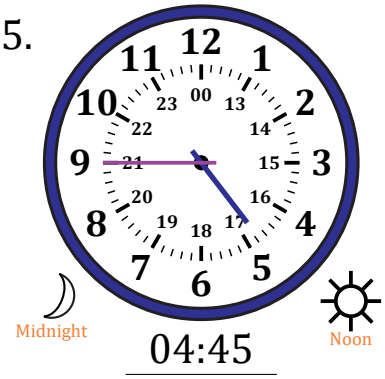

04:45

6. 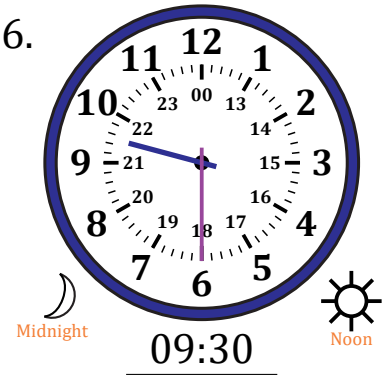

09:30

7. 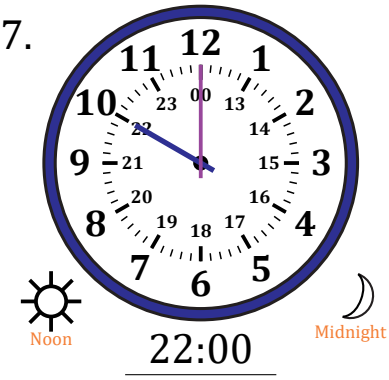

22:00

8. 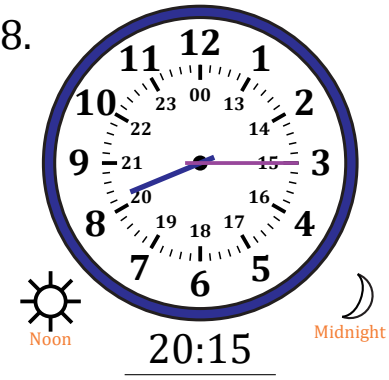

20:15

9. 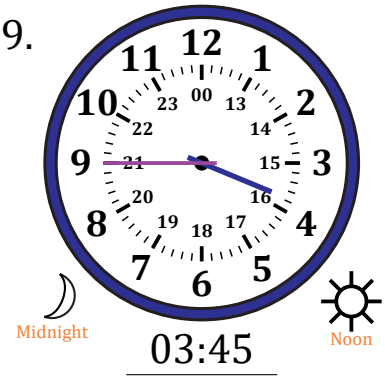

03:45

10. 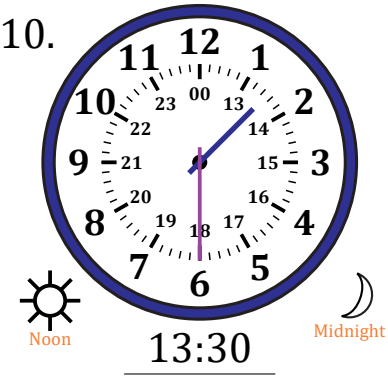

13:30

11. 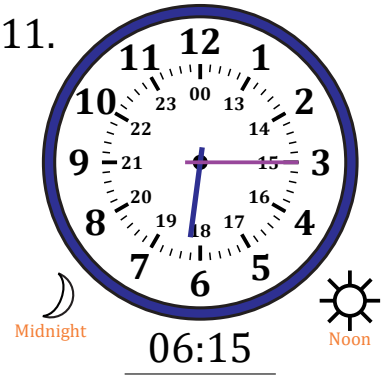

06:15

12. 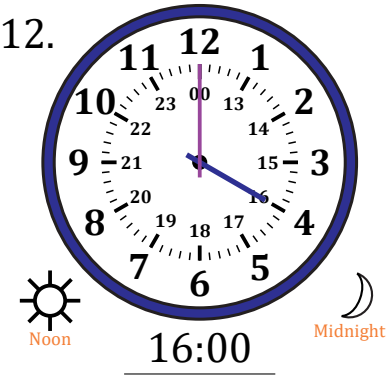

16:00

Reading Time on Analog Clocks (D)

Name: _____ Date: _____

Read each time and write it in the space under the clock.

1.
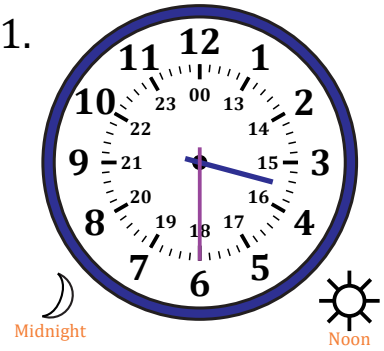

_____

2.
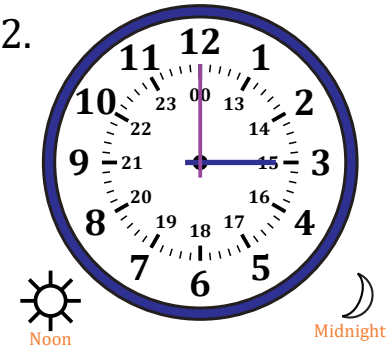

_____

3.
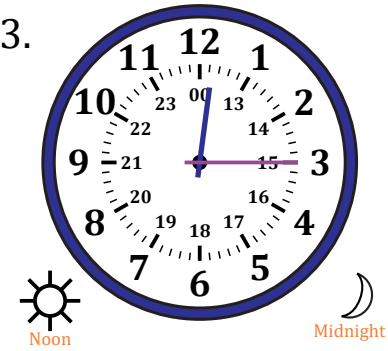

_____

4.
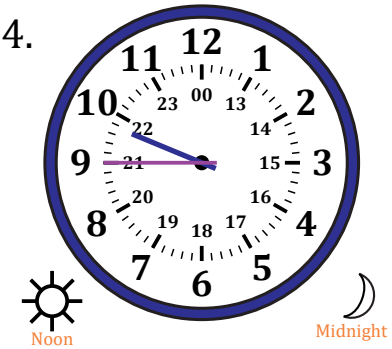

_____

5.
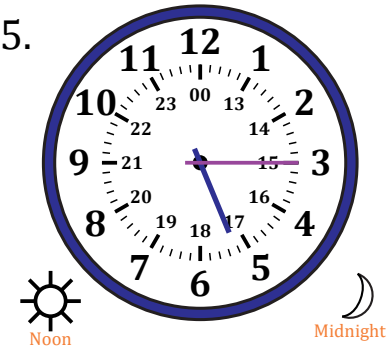

_____

6.
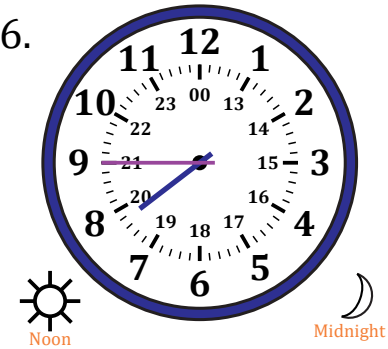

_____

7.
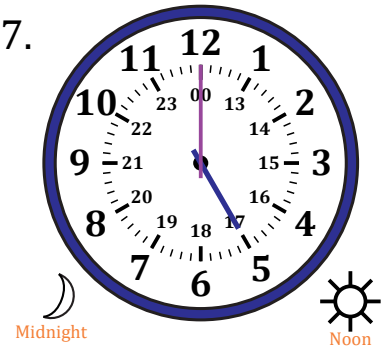

_____

8.
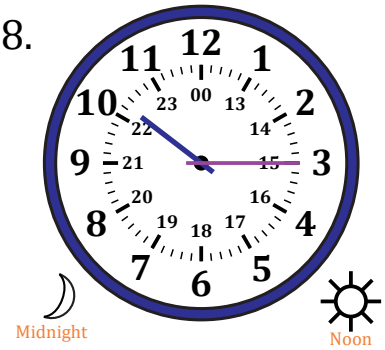

_____

9.
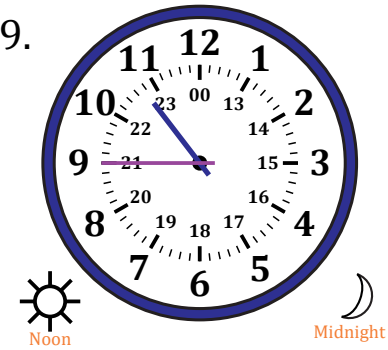

_____

10.
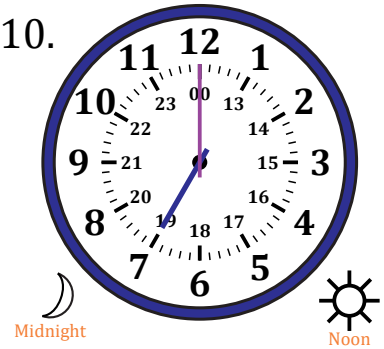

_____

11.
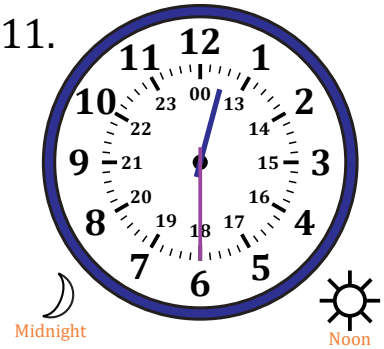

_____

12.
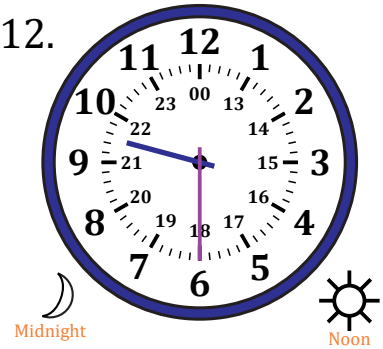

_____

Reading Time on Analog Clocks (D) Answers

Name: _____ Date: _____

Read each time and write it in the space under the clock.

1. 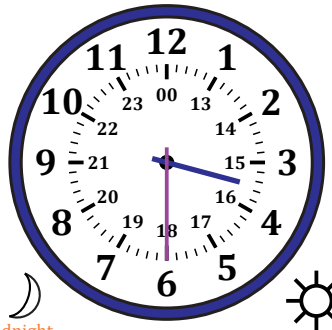

03:30

2. 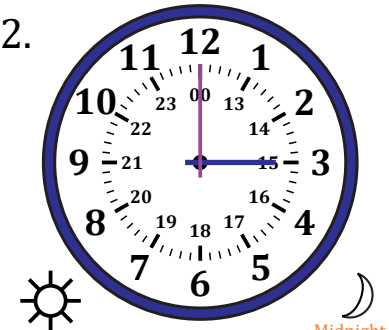

15:00

3. 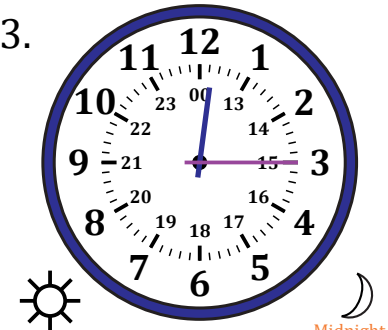

12:15

4. 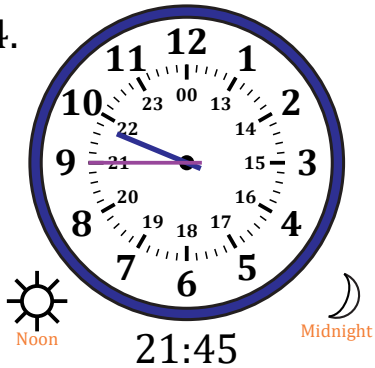

21:45

5. 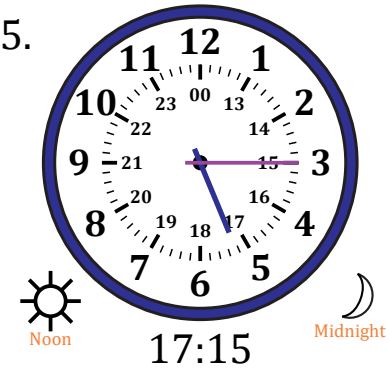

17:15

6. 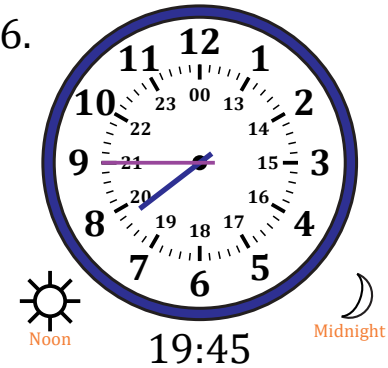

19:45

7. 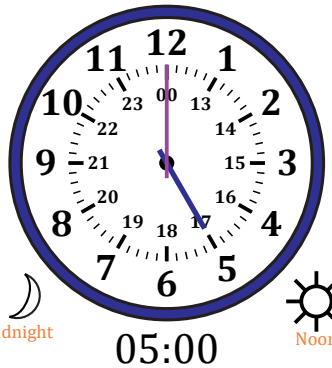

05:00

8. 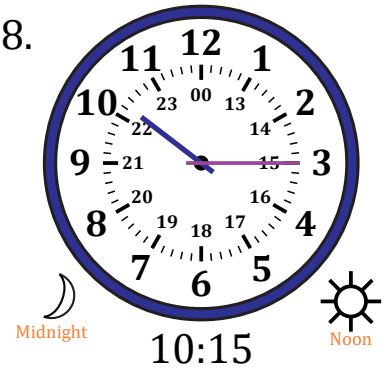

10:15

9. 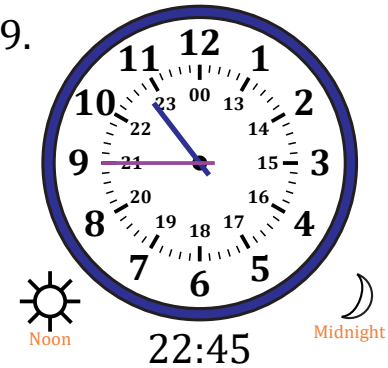

22:45

10. 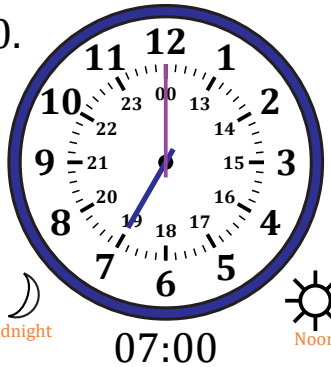

07:00

11. 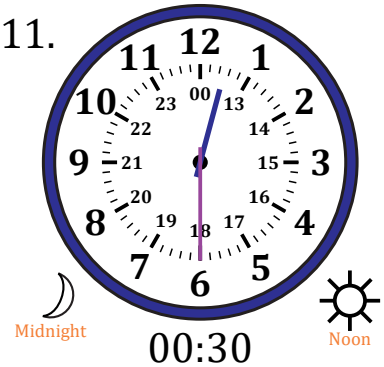

00:30

12. 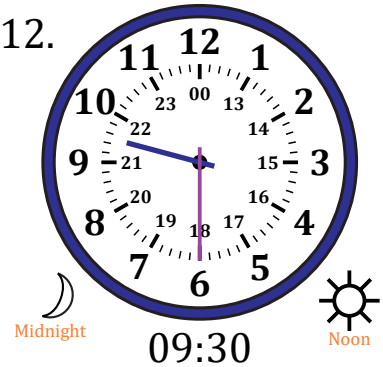

09:30

Reading Time on Analog Clocks (E)

Name: _____ Date: _____

Read each time and write it in the space under the clock.

1.
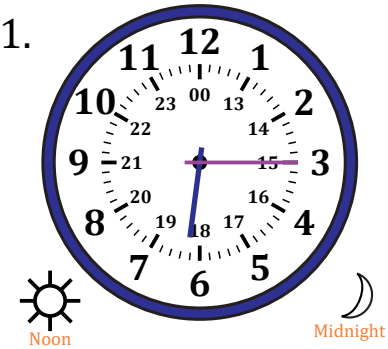

_____

2.
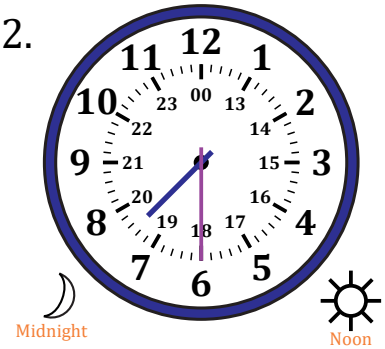

_____

3.
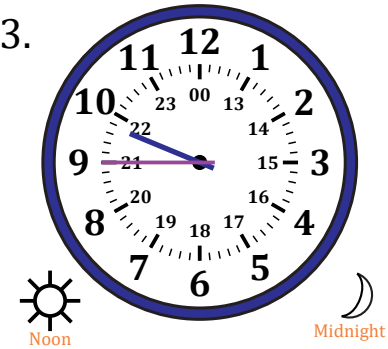

_____

4.
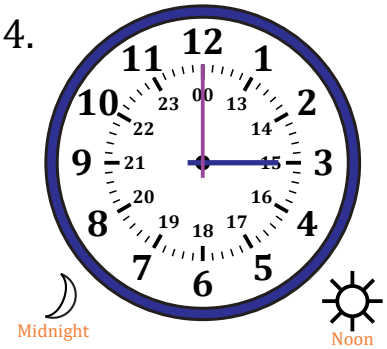

_____

5.
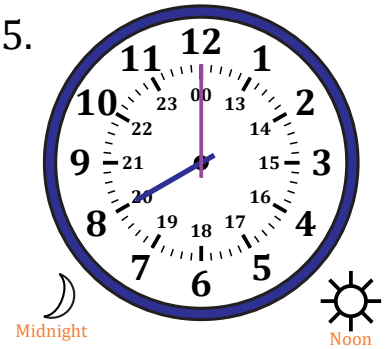

_____

6.
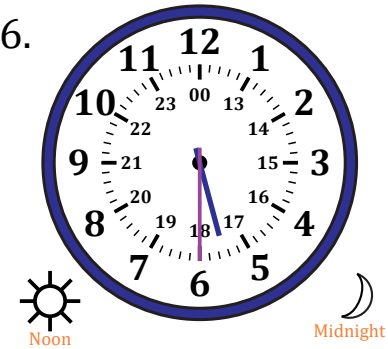

_____

7.
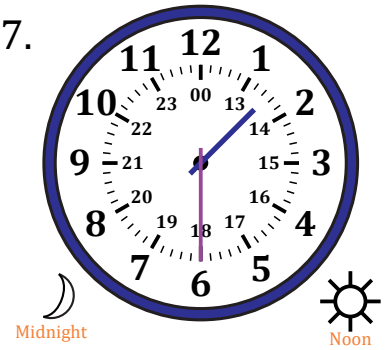

_____

8.
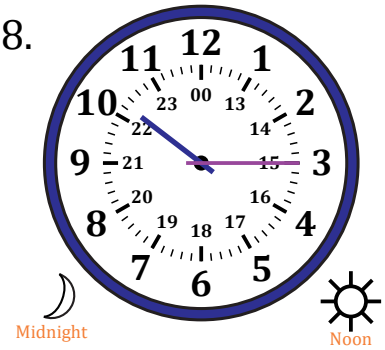

_____

9.
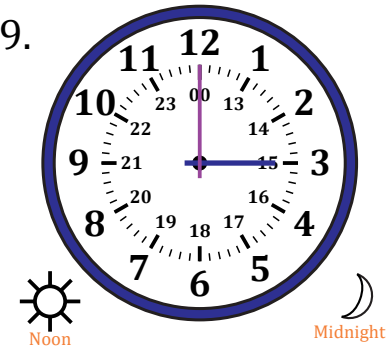

_____

10.
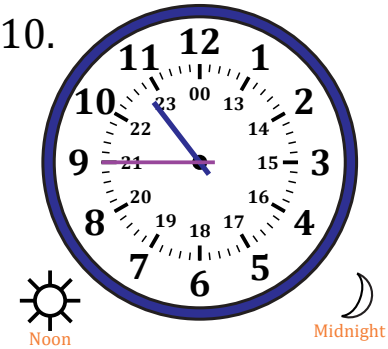

_____

11.
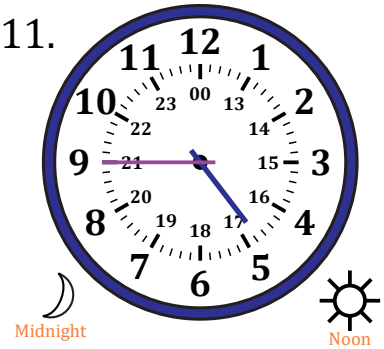

_____

12.
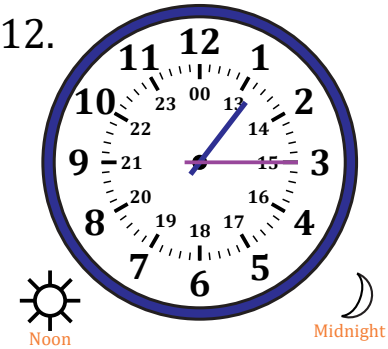

_____

Reading Time on Analog Clocks (E) Answers

Name: _____ Date: _____

Read each time and write it in the space under the clock.

1. 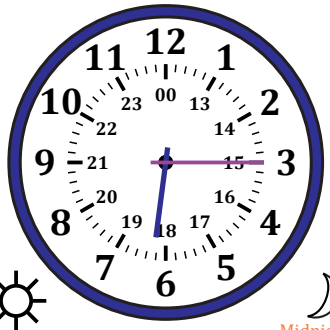

18:15

2. 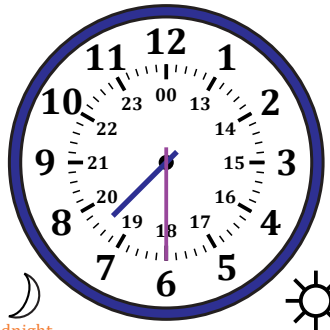

07:30

3. 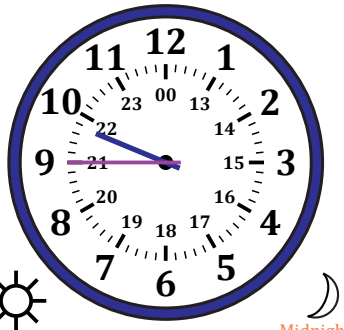

21:45

4. 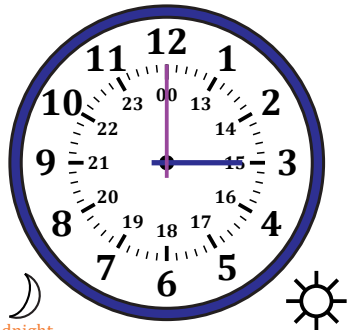

03:00

5. 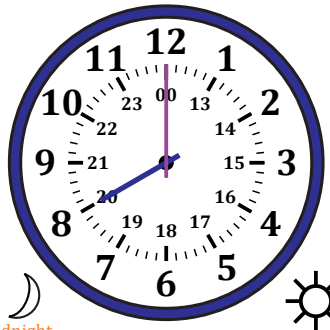

08:00

6. 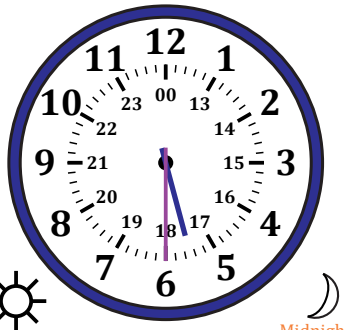

17:30

7. 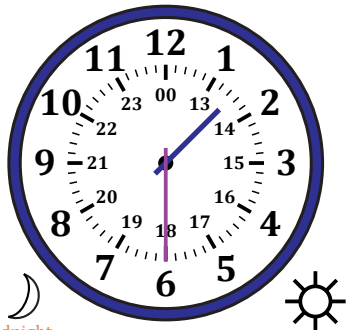

01:30

8. 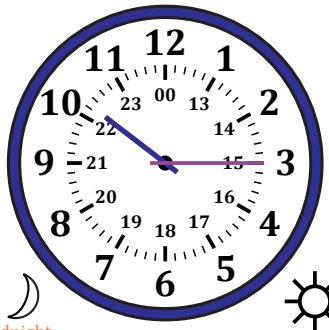

10:15

9. 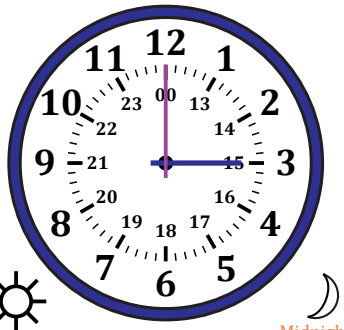

15:00

10. 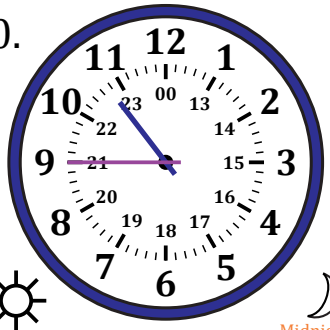

22:45

11. 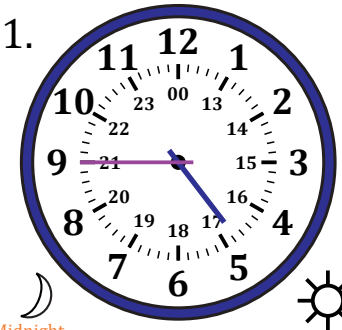

04:45

12. 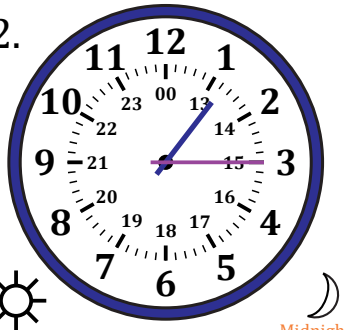

13:15

Reading Time on Analog Clocks (F)

Name: _____ Date: _____

Read each time and write it in the space under the clock.

1.
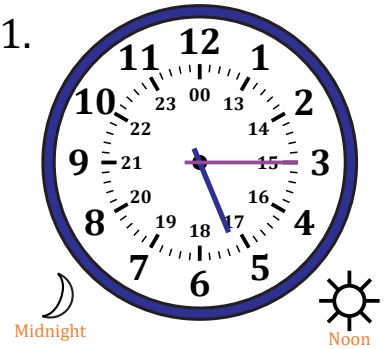

_____

2.
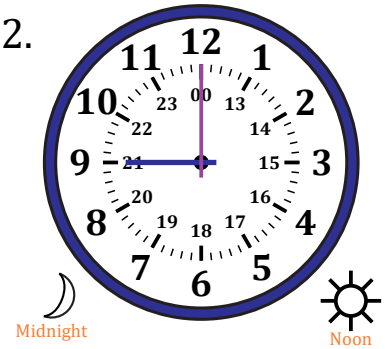

_____

3.
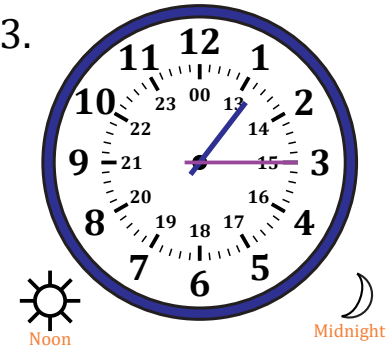

_____

4.
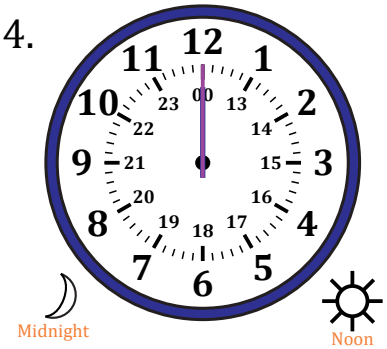

_____

5.
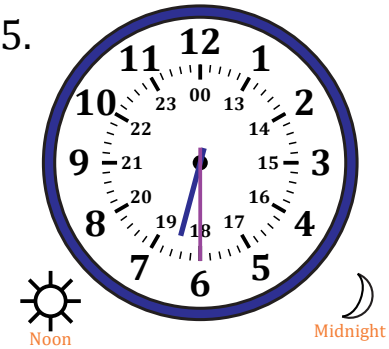

_____

6.
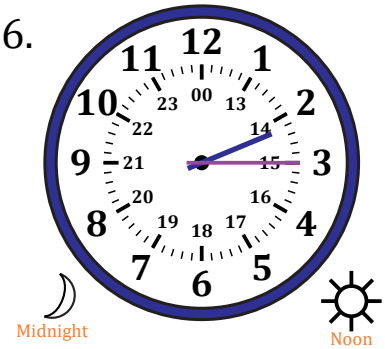

_____

7.
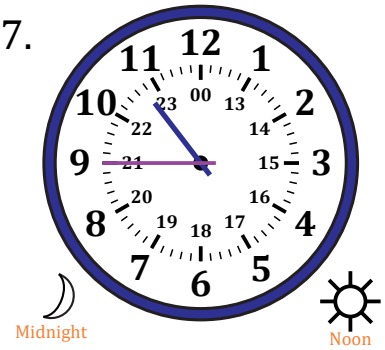

_____

8.
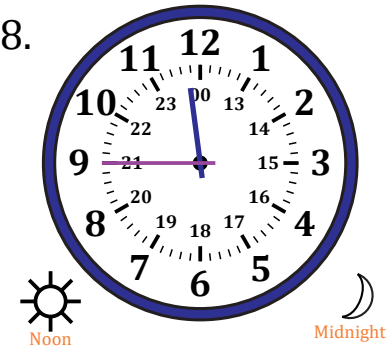

_____

9.
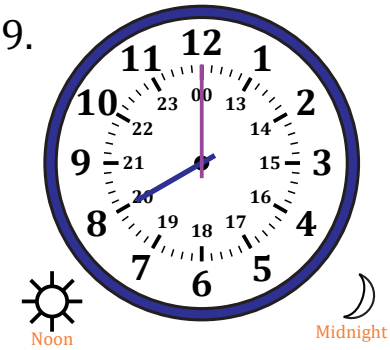

_____

10.
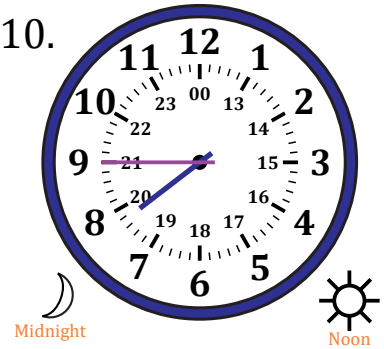

_____

11.
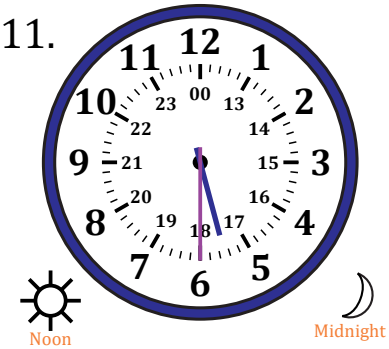

_____

12.
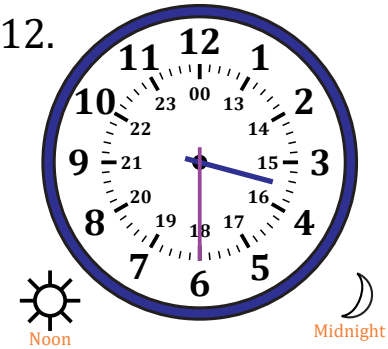

_____

Reading Time on Analog Clocks (F) Answers

Name: _____ Date: _____

Read each time and write it in the space under the clock.

1. 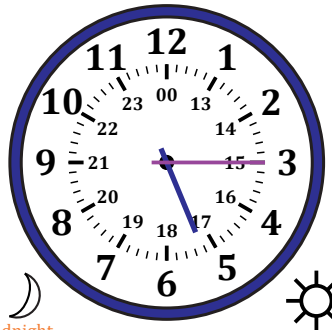

05:15

2. 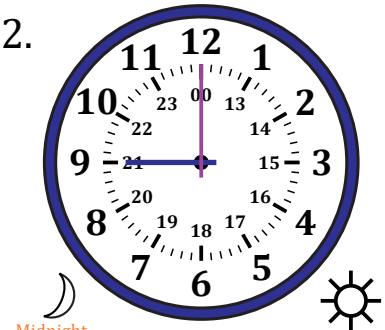

09:00

3. 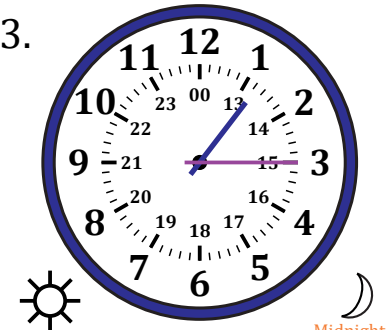

13:15

4. 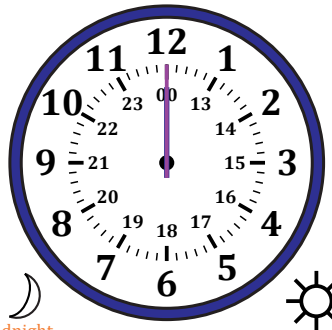

00:00

5. 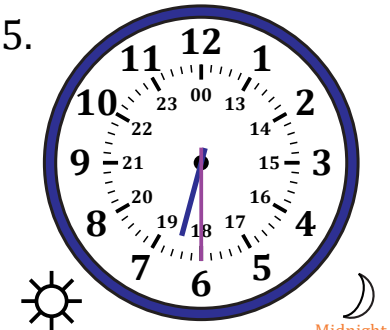

18:30

6. 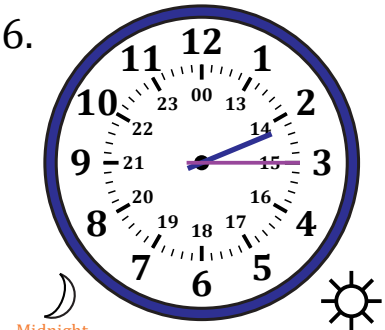

02:15

7. 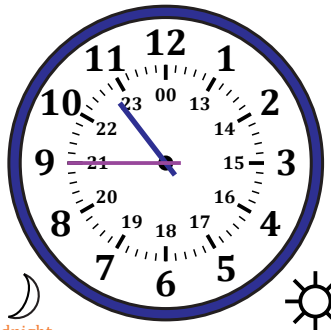

10:45

8. 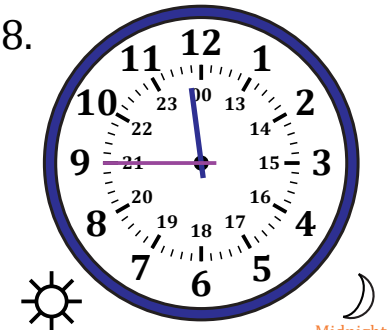

23:45

9. 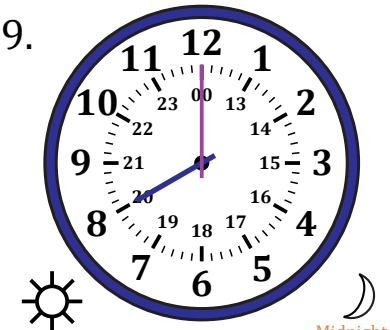

20:00

10. 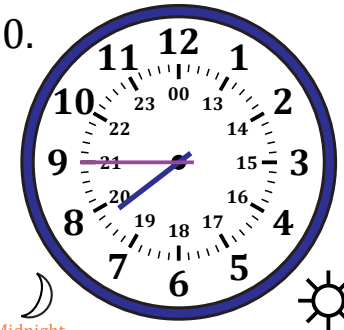

07:45

11. 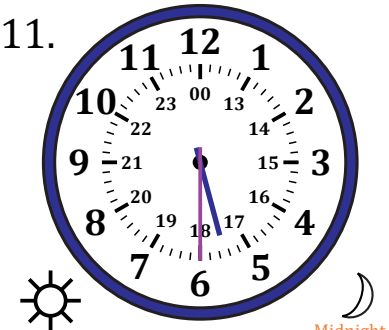

17:30

12. 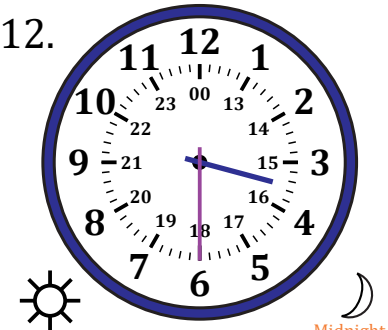

15:30

Reading Time on Analog Clocks (G)

Name: _____ Date: _____

Read each time and write it in the space under the clock.

1.
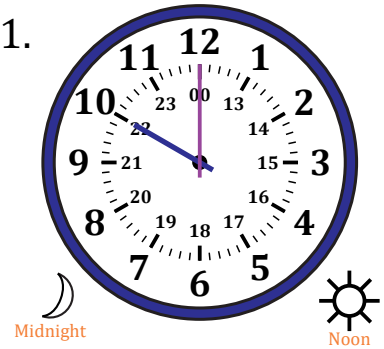

_____

2.
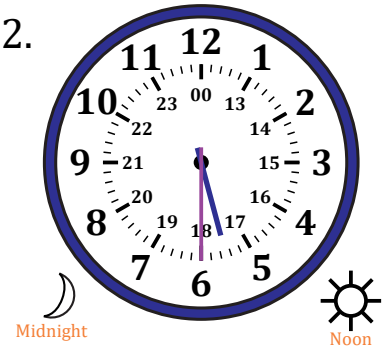

_____

3.
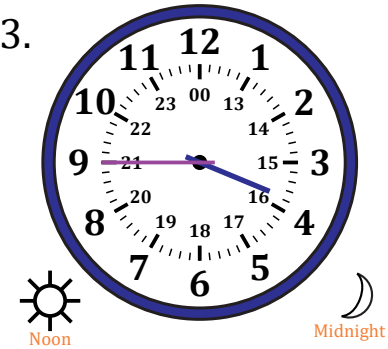

_____

4.
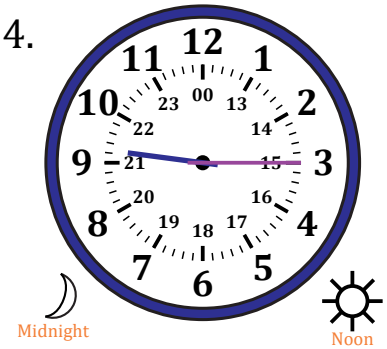

_____

5.
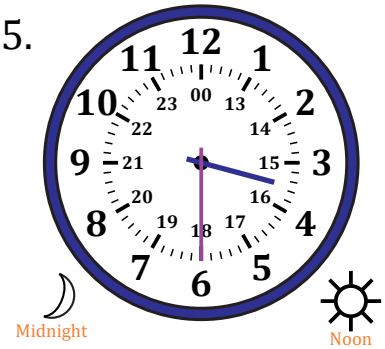

_____

6.
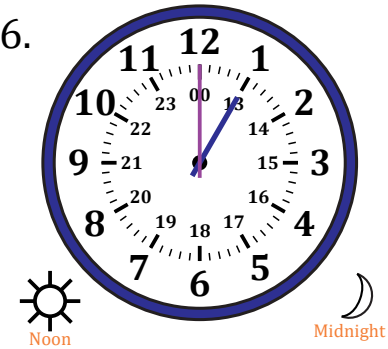

_____

7.
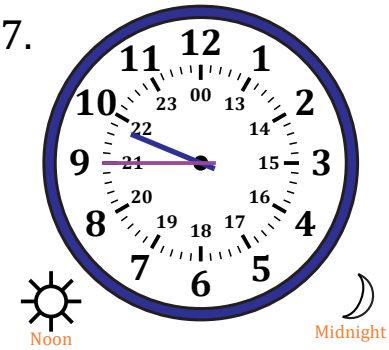

_____

8.
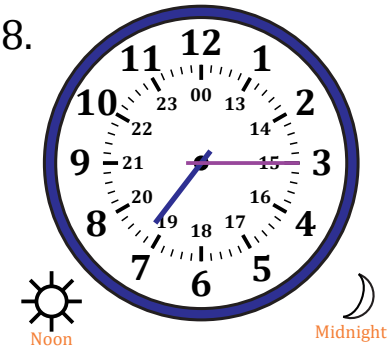

_____

9.
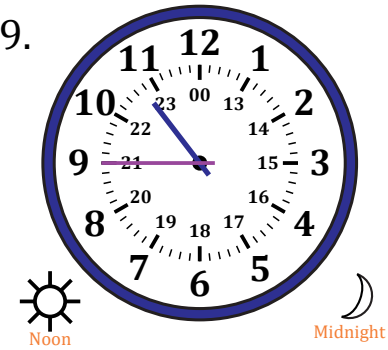

_____

10.
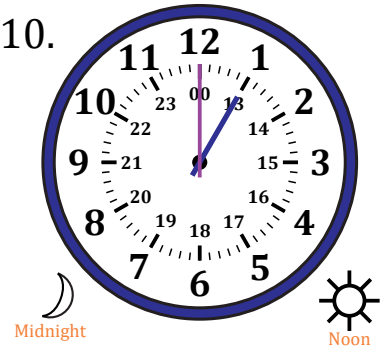

_____

11.
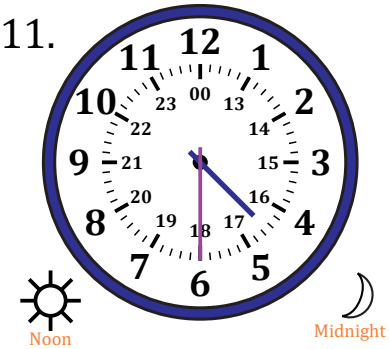

_____

12.
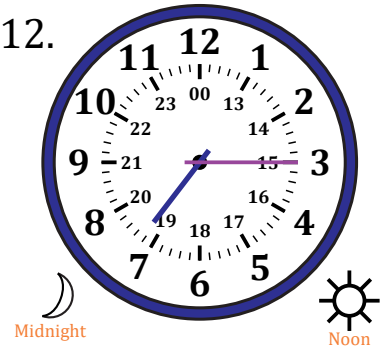

_____

Reading Time on Analog Clocks (G) Answers

Name: _____ Date: _____

Read each time and write it in the space under the clock.

1. 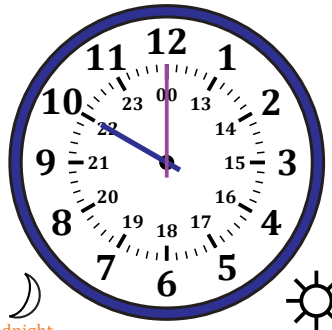

10:00

2. 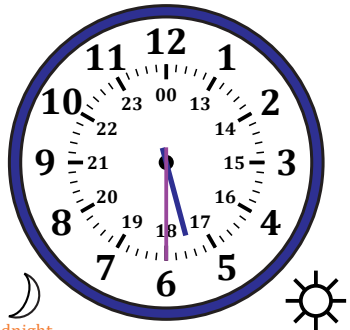

05:30

3. 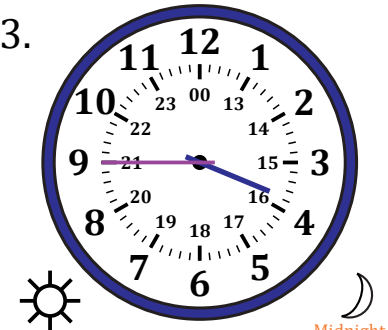

15:45

4. 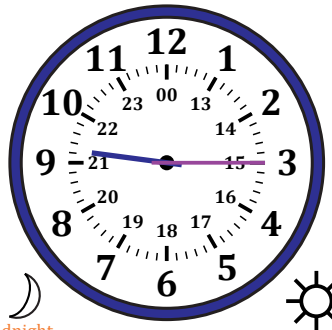

09:15

5. 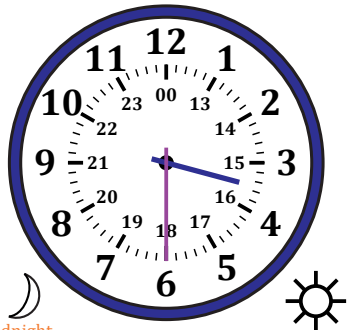

03:30

6. 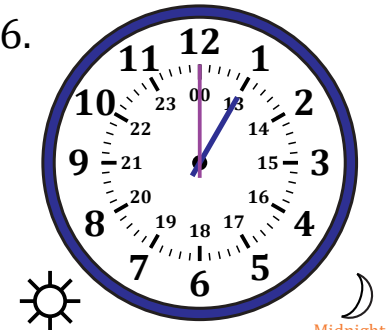

13:00

7. 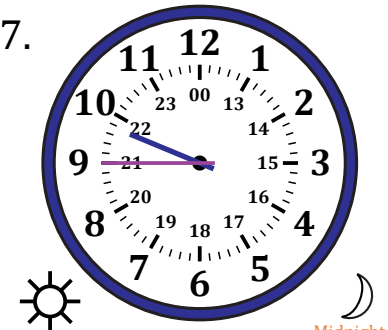

21:45

8. 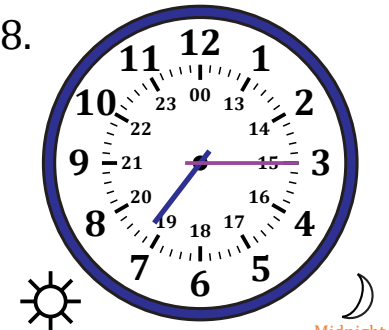

19:15

9. 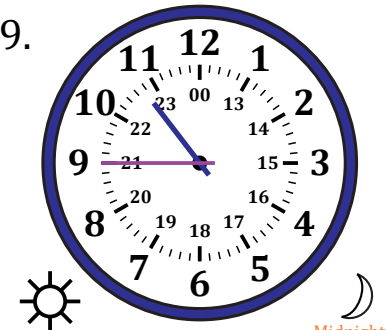

22:45

10. 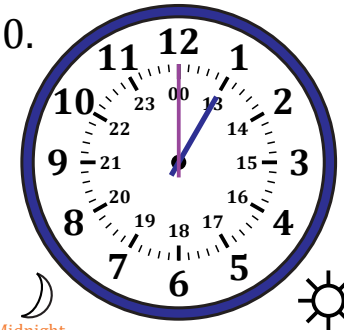

01:00

11. 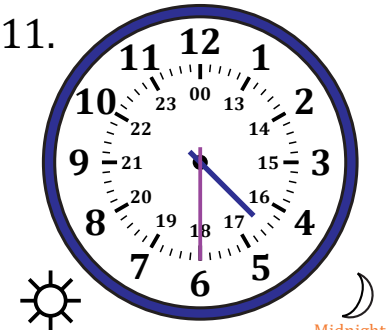

16:30

12. 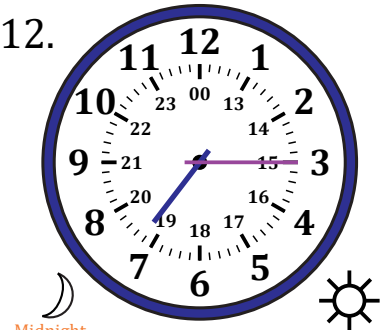

07:15

Reading Time on Analog Clocks (H)

Name: _____ Date: _____

Read each time and write it in the space under the clock.

1.
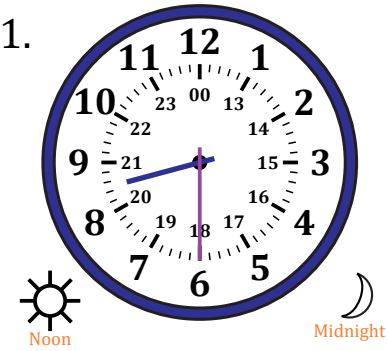

_____

2.
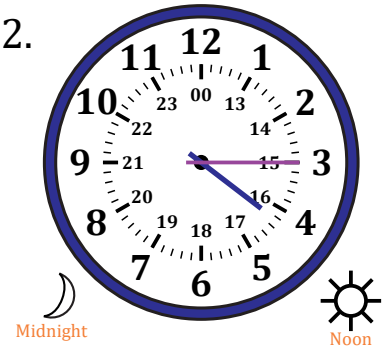

_____

3.
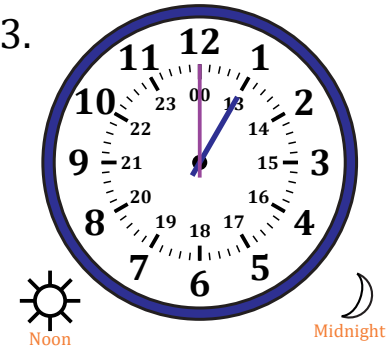

_____

4.
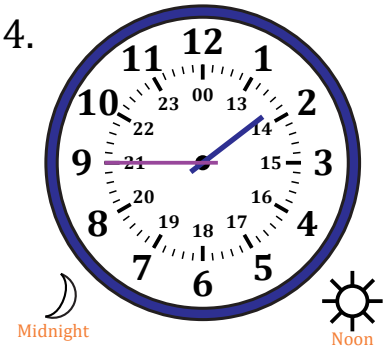

_____

5.
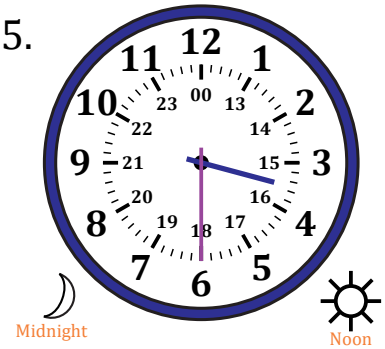

_____

6.
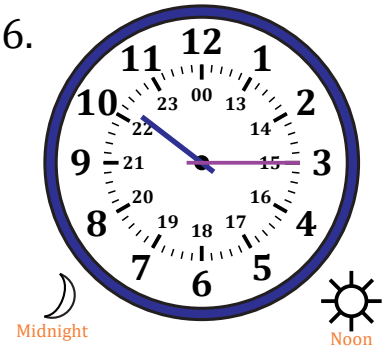

_____

7.
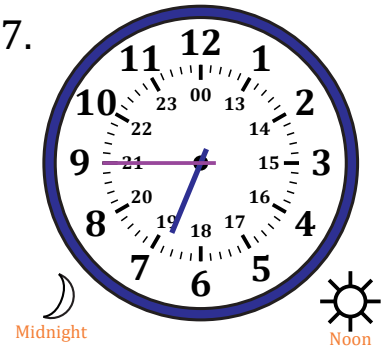

_____

8.
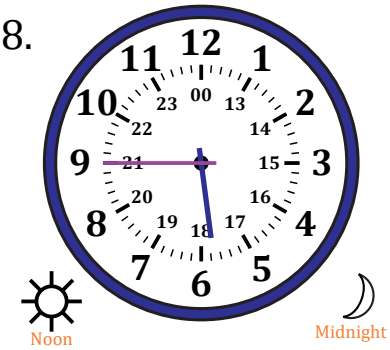

_____

9.
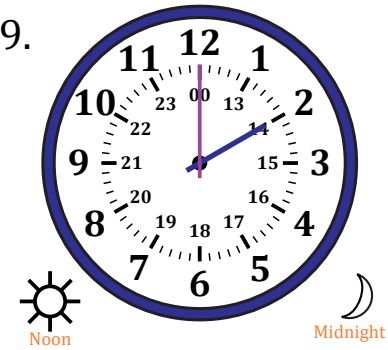

_____

10.
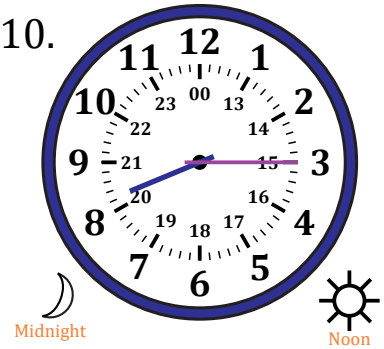

_____

11.
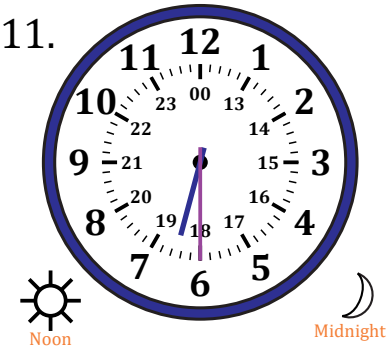

_____

12.
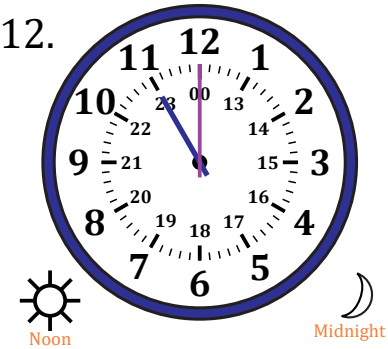

_____

Reading Time on Analog Clocks (H) Answers

Name: _____ Date: _____

Read each time and write it in the space under the clock.

1. 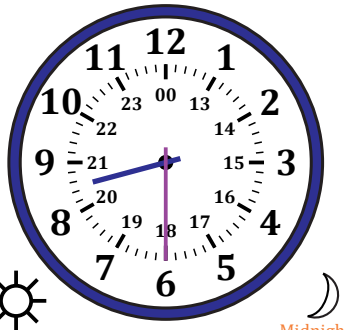

20:30

2. 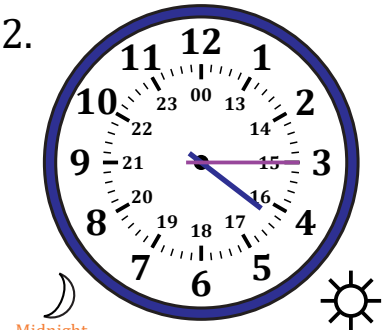

04:15

3. 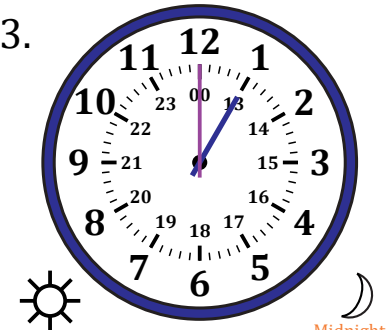

13:00

4. 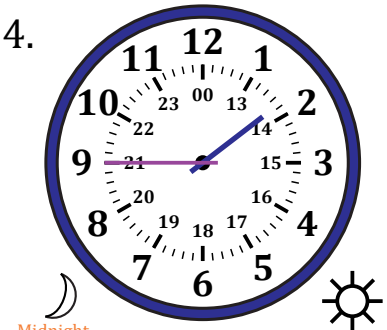

01:45

5. 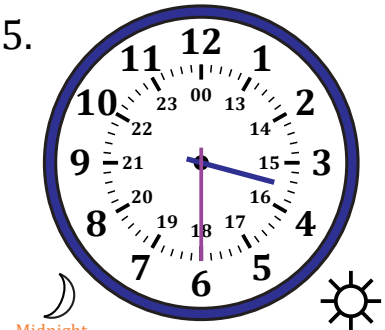

03:30

6. 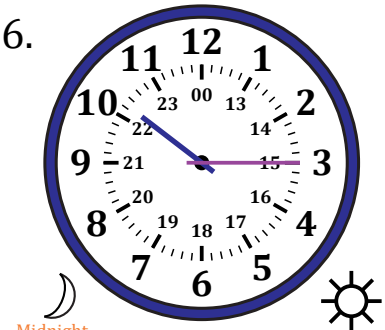

10:15

7. 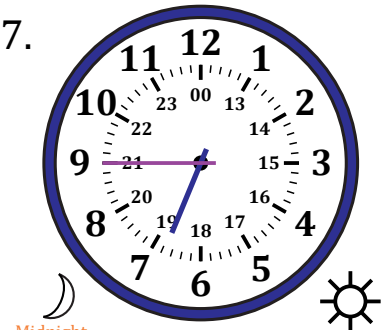

06:45

8. 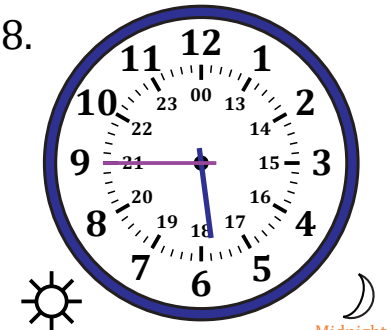

17:45

9. 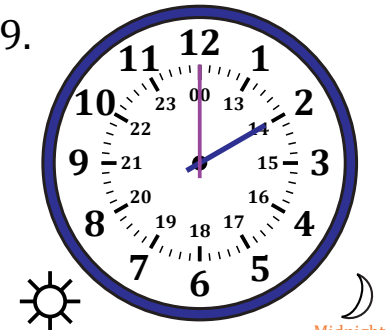

14:00

10. 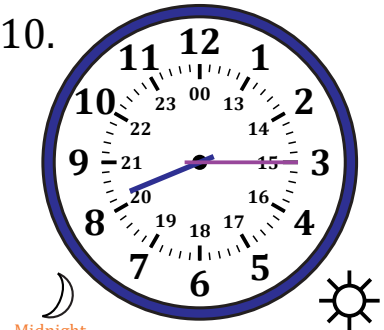

08:15

11. 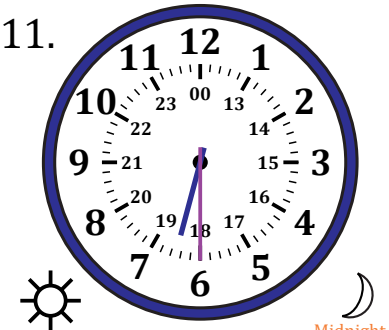

18:30

12. 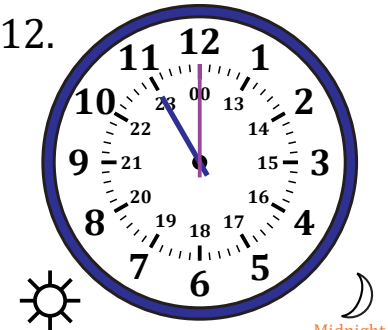

23:00

Reading Time on Analog Clocks (I)

Name: _____ Date: _____

Read each time and write it in the space under the clock.

1.
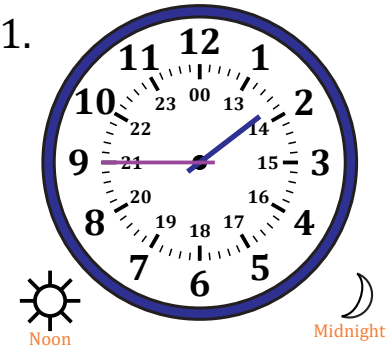

_____

2.
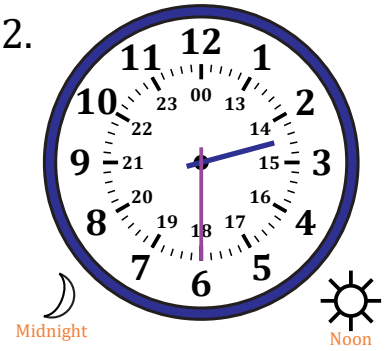

_____

3.
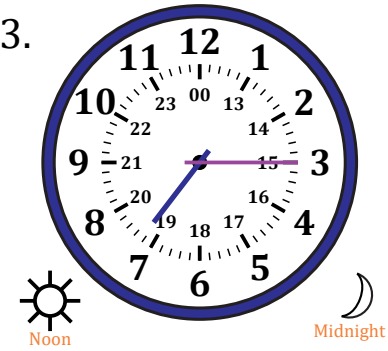

_____

4.
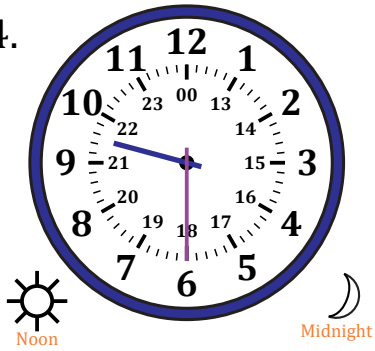

_____

5.
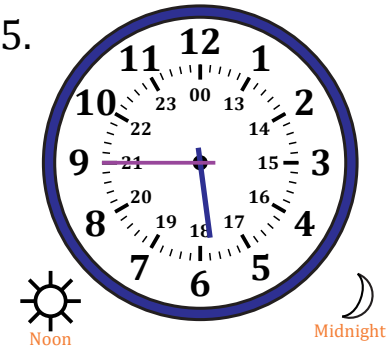

_____

6.
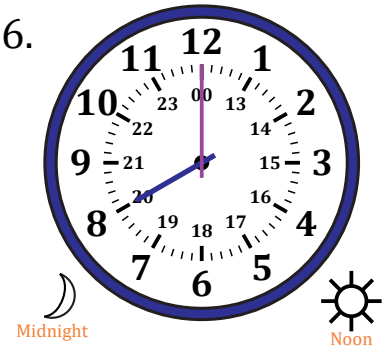

_____

7.
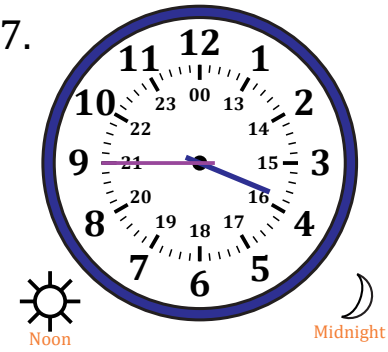

_____

8.
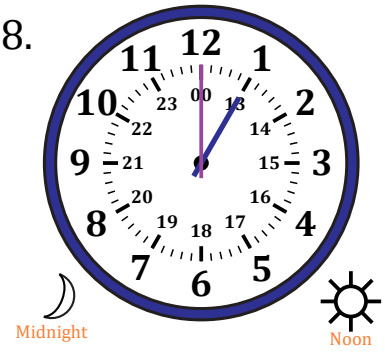

_____

9.
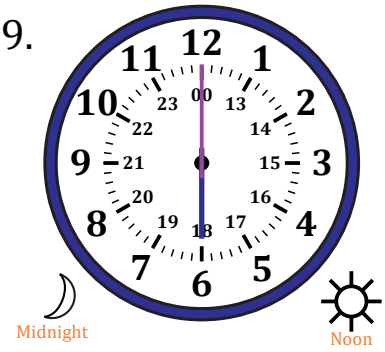

_____

10.
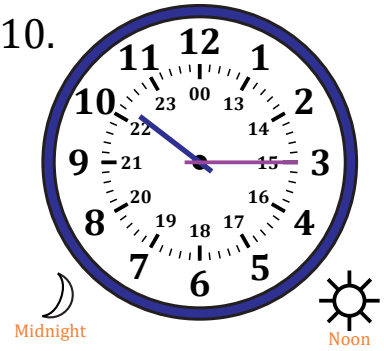

_____

11.
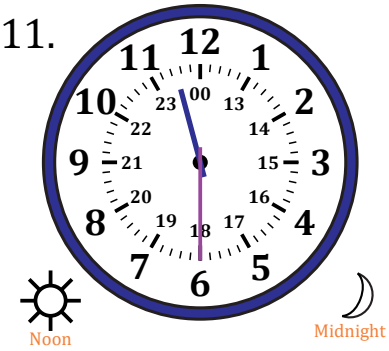

_____

12.
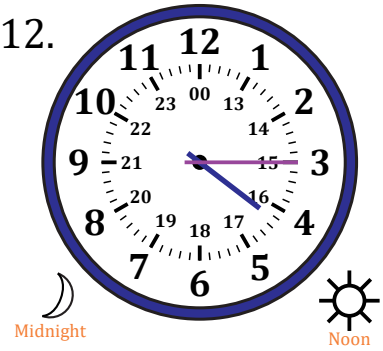

_____

Reading Time on Analog Clocks (I) Answers

Name: _____ Date: _____

Read each time and write it in the space under the clock.

1. 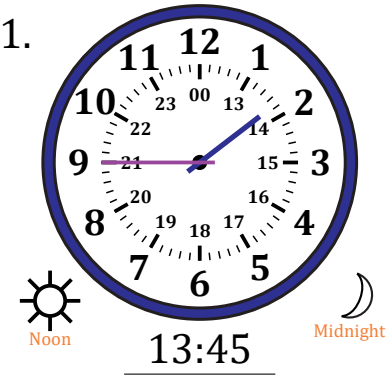

13:45

2. 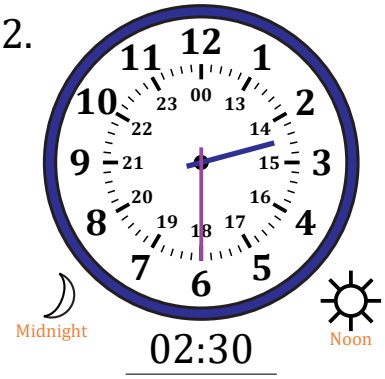

02:30

3. 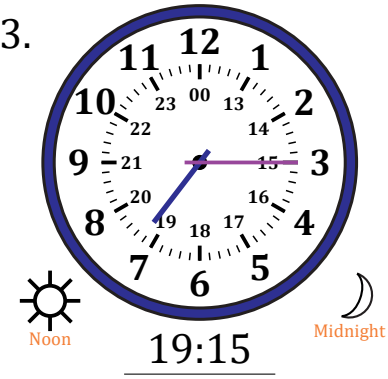

19:15

4. 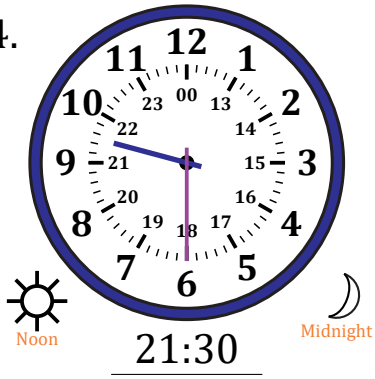

21:30

5. 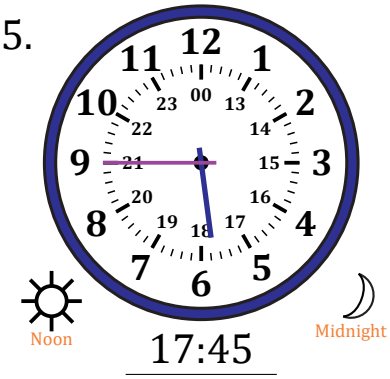

17:45

6. 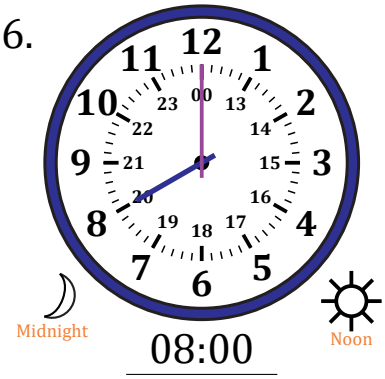

08:00

7. 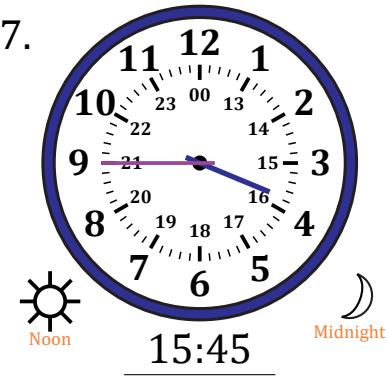

15:45

8. 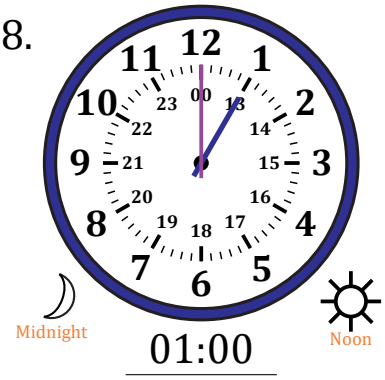

01:00

9. 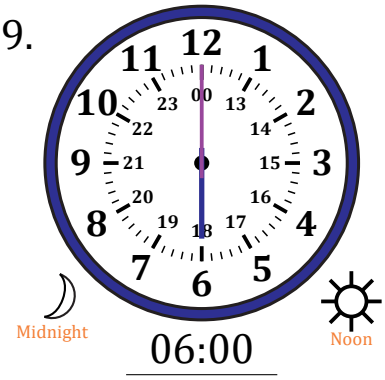

06:00

10. 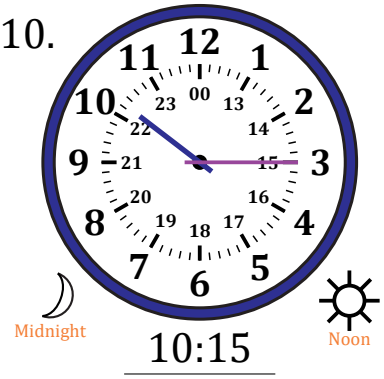

10:15

11. 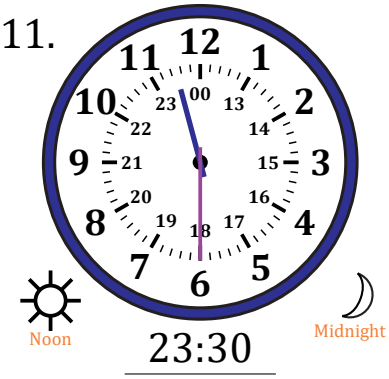

23:30

12. 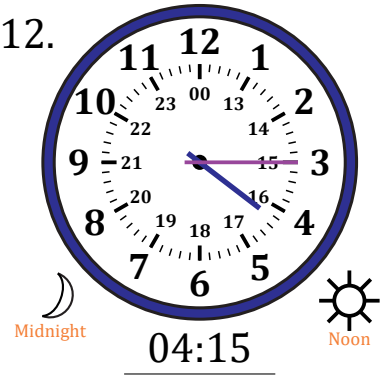

04:15

Reading Time on Analog Clocks (J)

Name: _____ Date: _____

Read each time and write it in the space under the clock.

1.
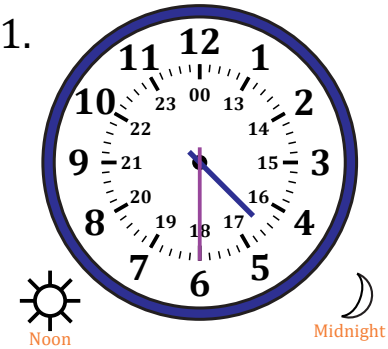

_____

2.
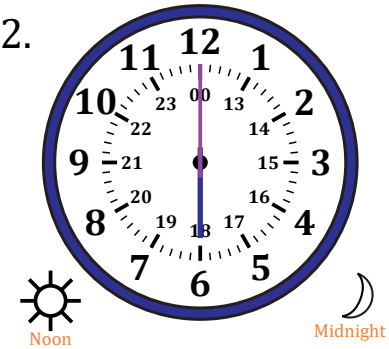

_____

3.
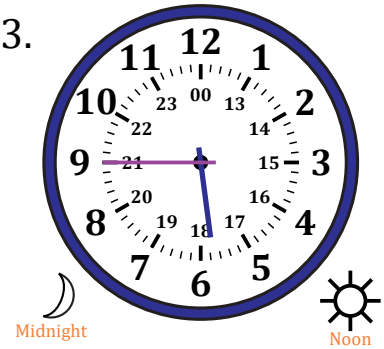

_____

4.
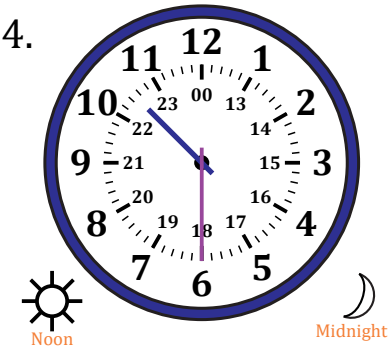

_____

5.
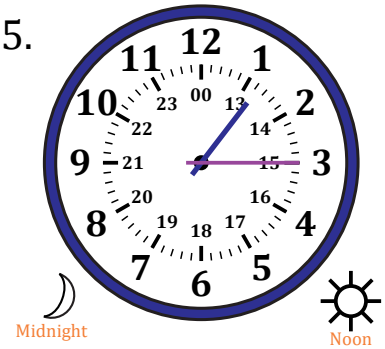

_____

6.
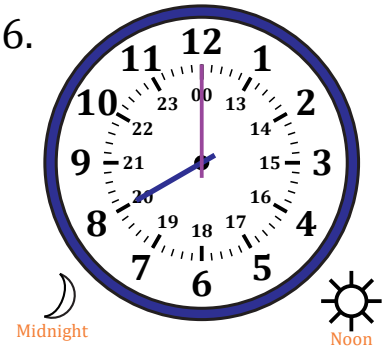

_____

7.
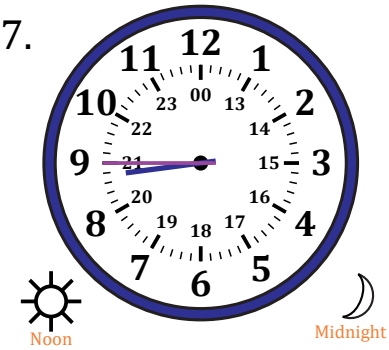

_____

8.
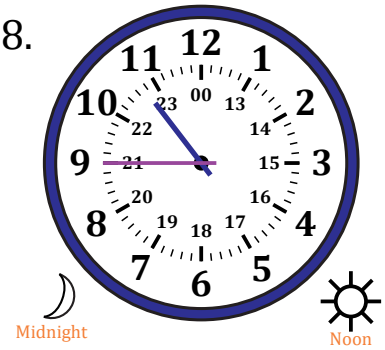

_____

9.
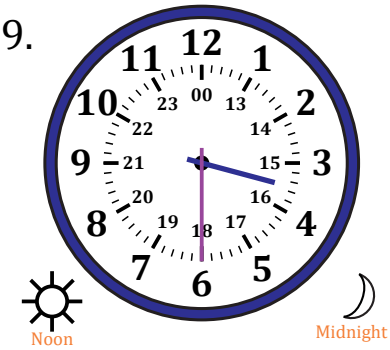

_____

10.
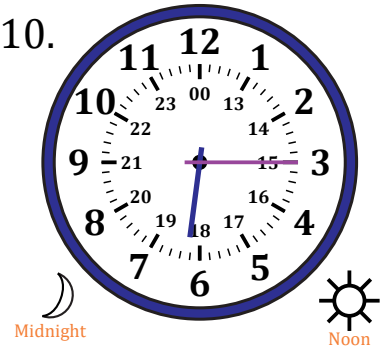

_____

11.
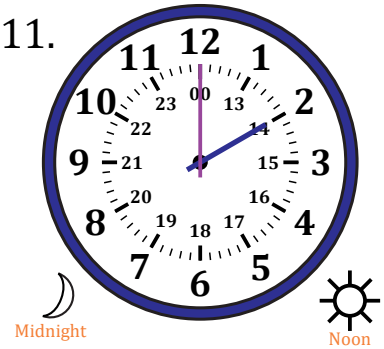

_____

12.
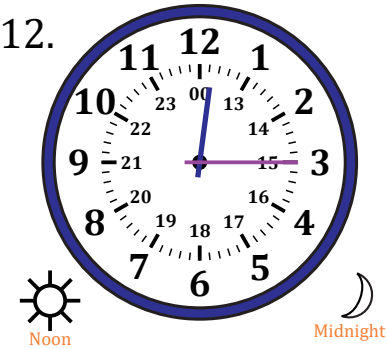

_____

Reading Time on Analog Clocks (J) Answers

Name: _____ Date: _____

Read each time and write it in the space under the clock.

1. 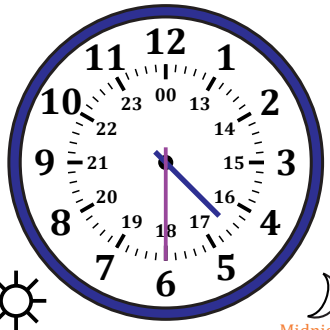

16:30

2. 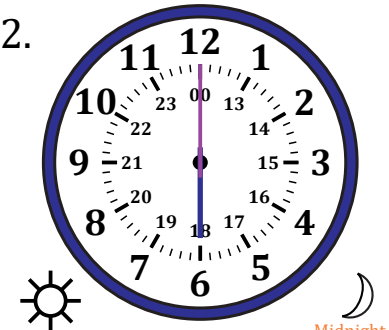

18:00

3. 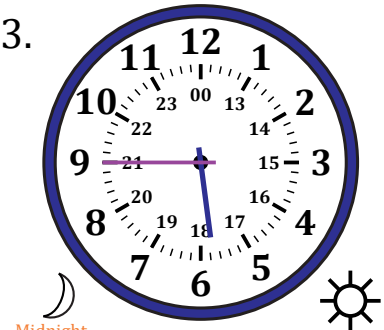

05:45

4. 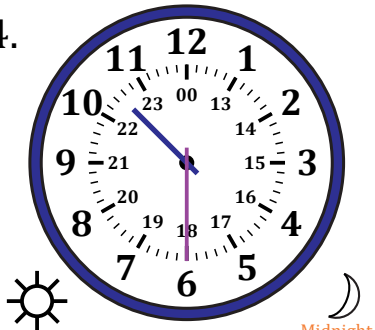

22:30

5. 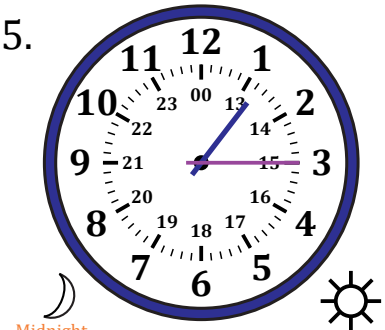

01:15

6. 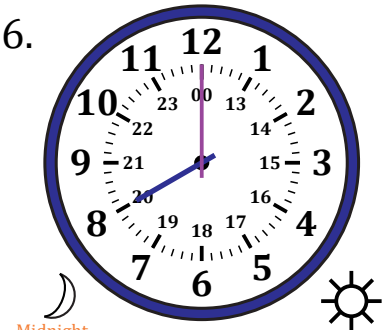

08:00

7. 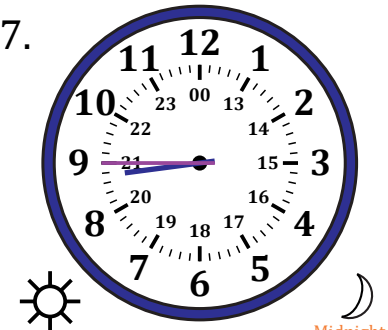

20:45

8. 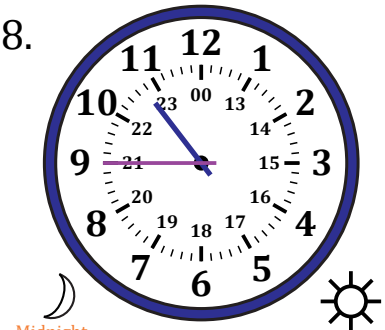

10:45

9. 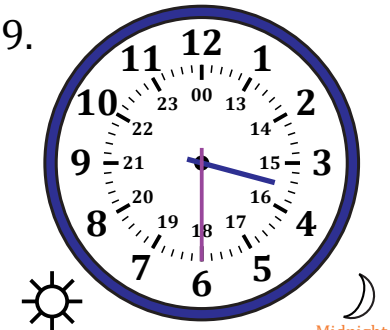

15:30

10. 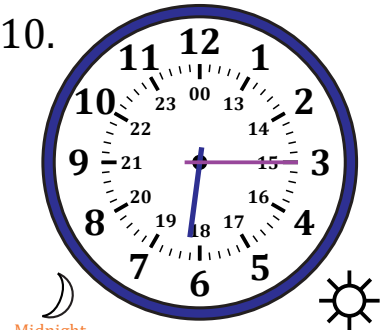

06:15

11. 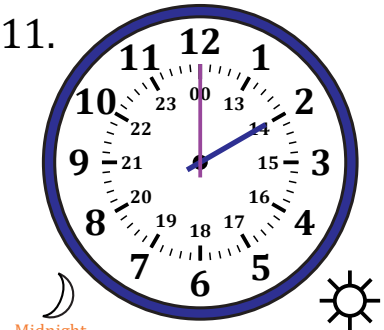

02:00

12. 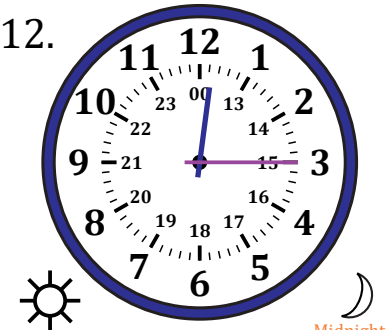

12:15