Reading Time on Analog Clocks (H)

Name: _____ Date: _____

Read each time and write it in the space under the clock.

1.
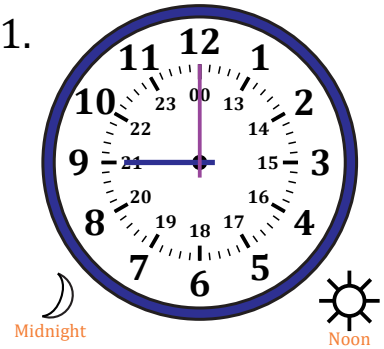

_____

2.
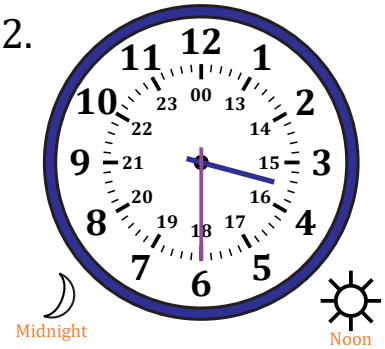

_____

3.
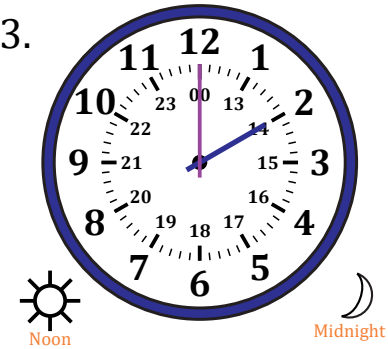

_____

4.
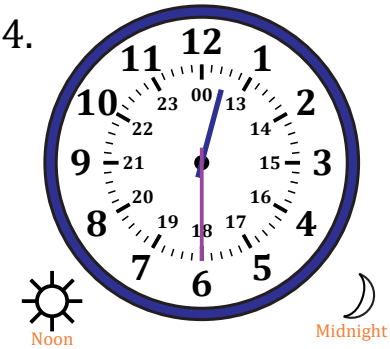

_____

5.
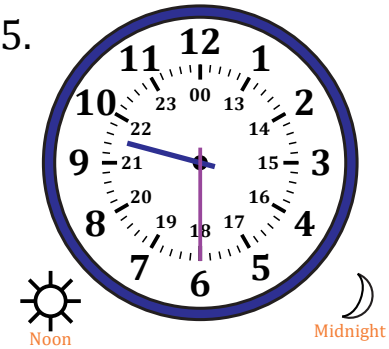

_____

6.
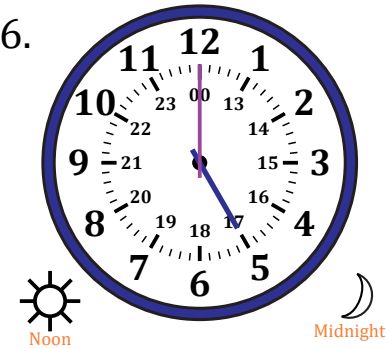

_____

7.
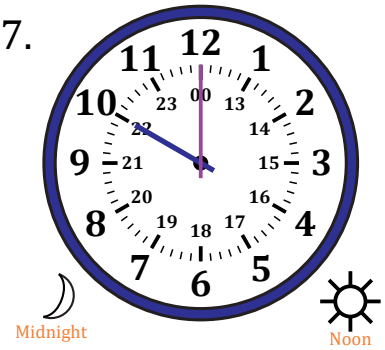

_____

8.
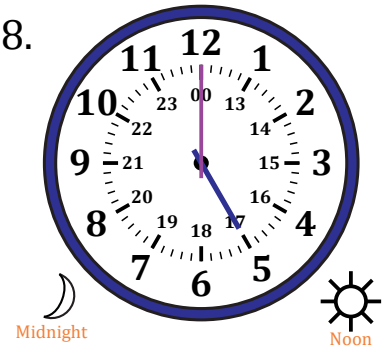

_____

9.
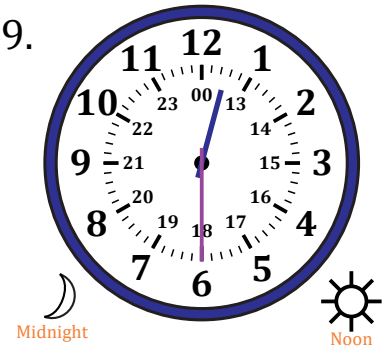

_____

10.
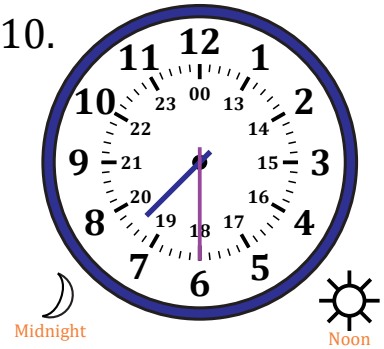

_____

11.
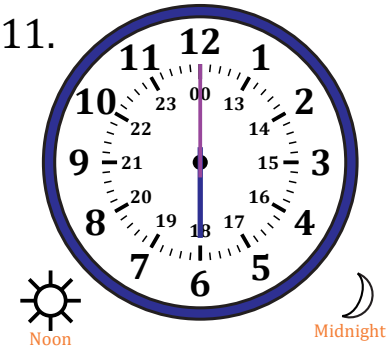

_____

12.
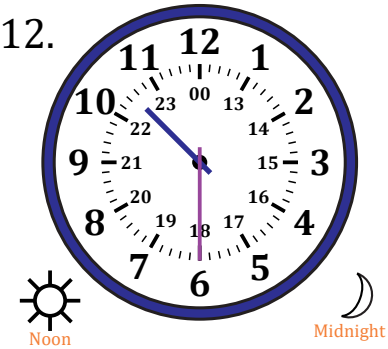

_____

Reading Time on Analog Clocks (H) Answers

Name: _____ Date: _____

Read each time and write it in the space under the clock.

1. 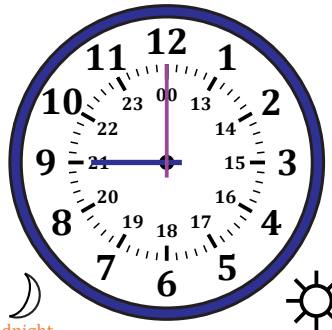

09:00

2. 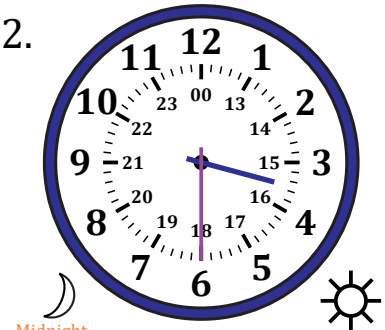

03:30

3. 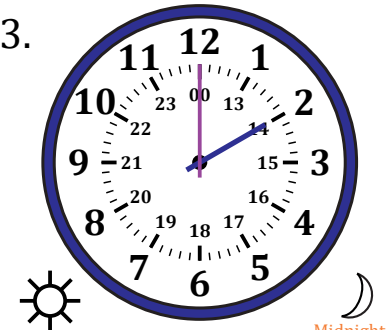

14:00

4. 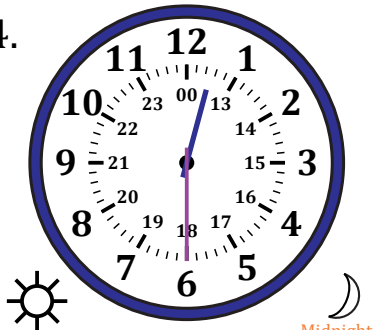

12:30

5. 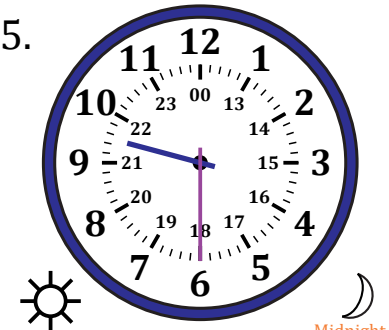

21:30

6. 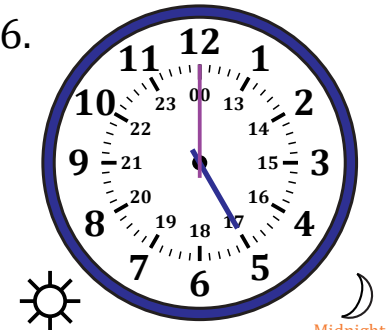

17:00

7. 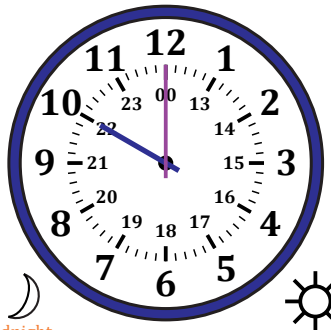

10:00

8. 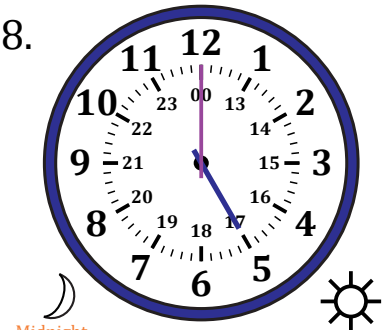

05:00

9. 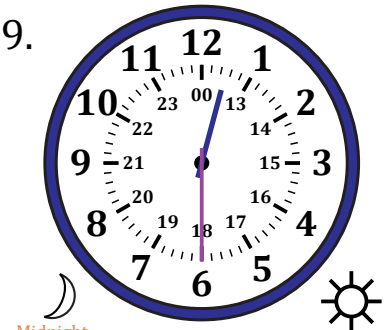

00:30

10. 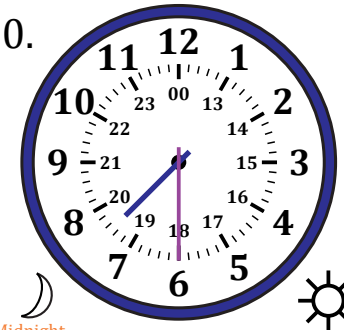

07:30

11. 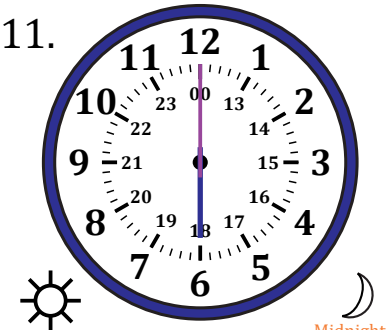

18:00

12. 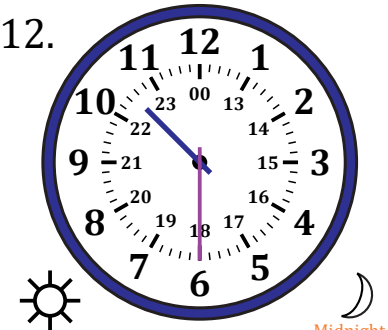

22:30