Reading Time on Analog Clocks (A)

Name: _____ Date: _____

Read each time and write it in the space under the clock.

1.
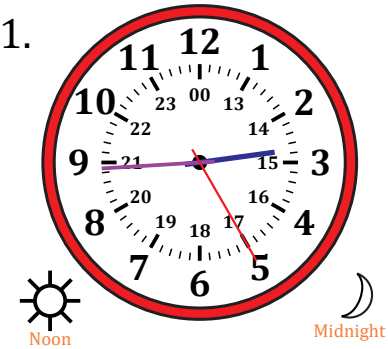

_____

2.
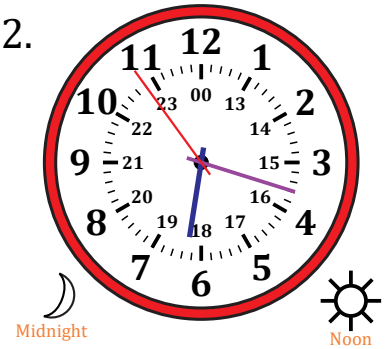

_____

3.
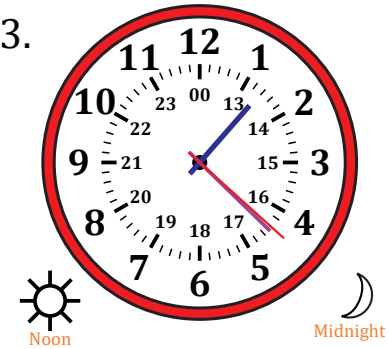

_____

4.
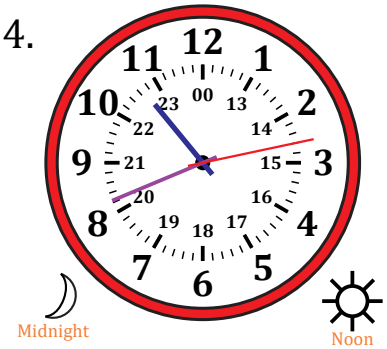

_____

5.
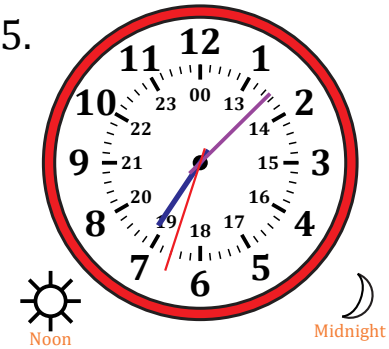

_____

6.
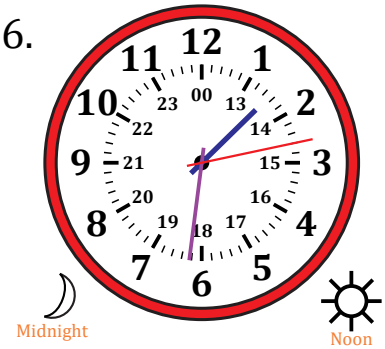

_____

7.
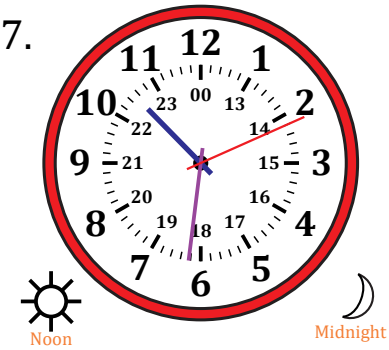

_____

8.
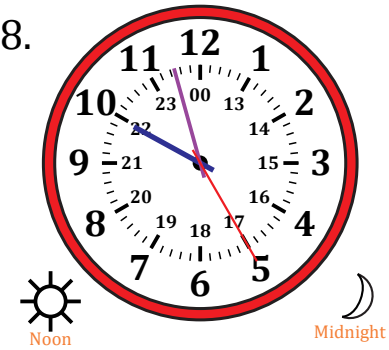

_____

9.
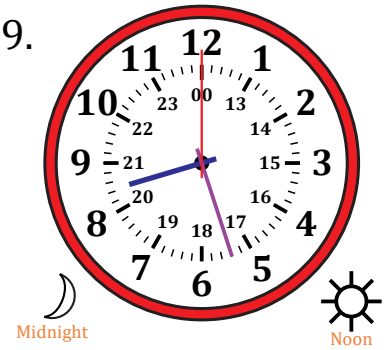

_____

10.
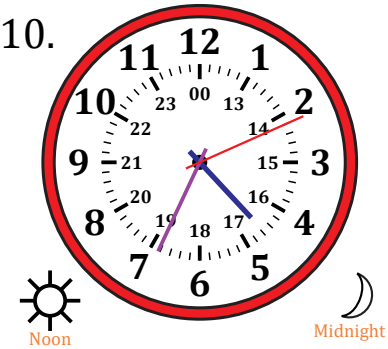

_____

11.
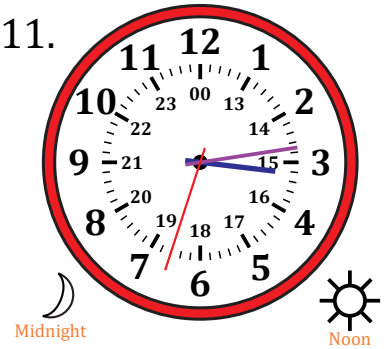

_____

12.
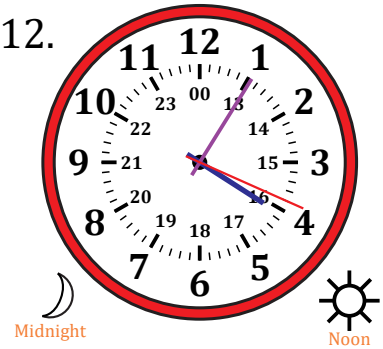

_____

Reading Time on Analog Clocks (A) Answers

Name: _____ Date: _____

Read each time and write it in the space under the clock.

1. 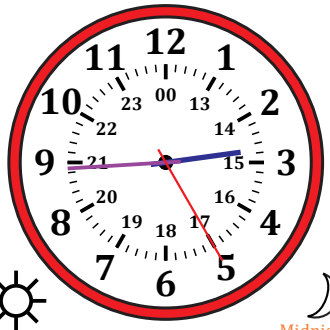

14:44:25

2. 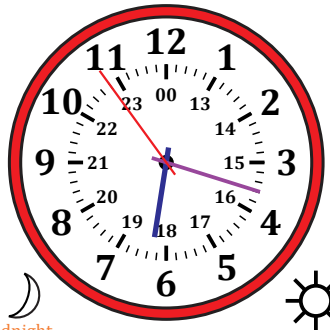

06:17:54

3. 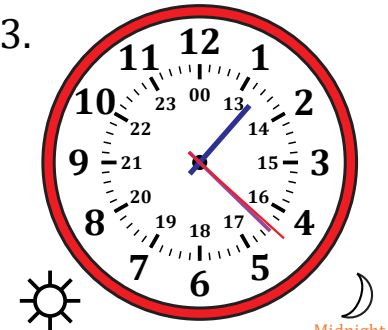

13:22:22

4. 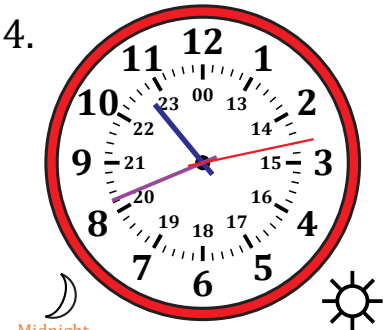

10:41:13

5. 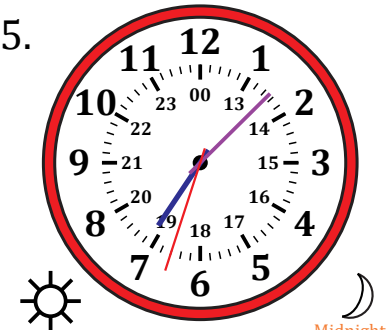

19:07:33

6. 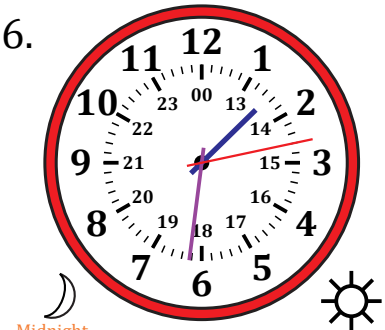

01:31:13

7. 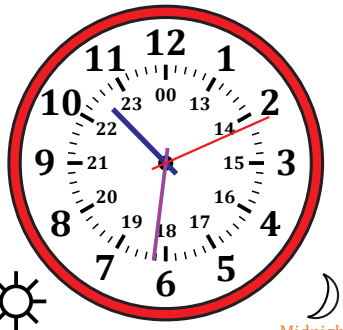

22:31:11

8. 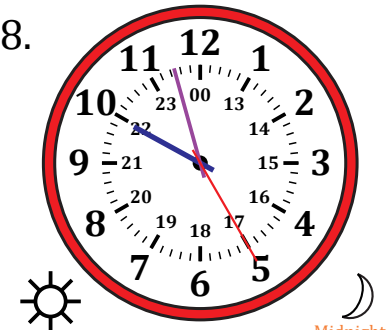

21:57:25

9. 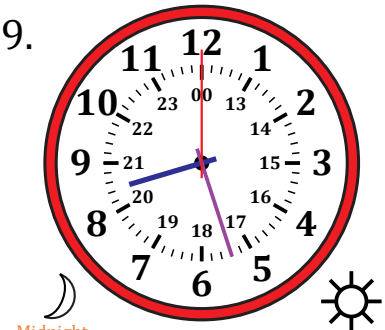

08:27:00

10. 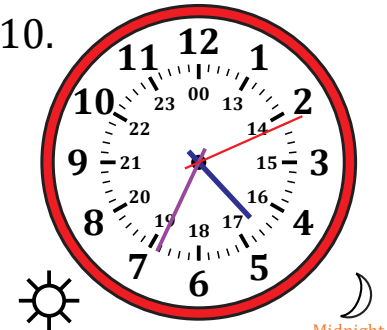

16:34:11

11. 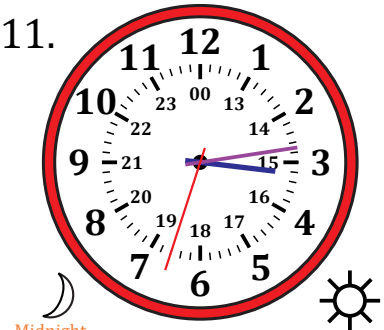

03:13:33

12. 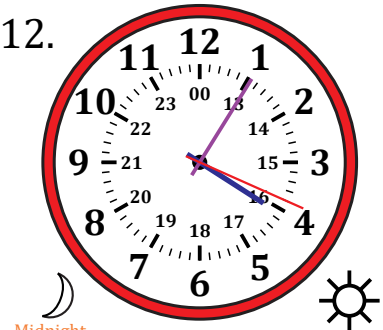

04:05:19