# Reading Time on Analog Clocks (H)

Name: _____ Date: _____

Read each time and write it in the space under the clock.

1.
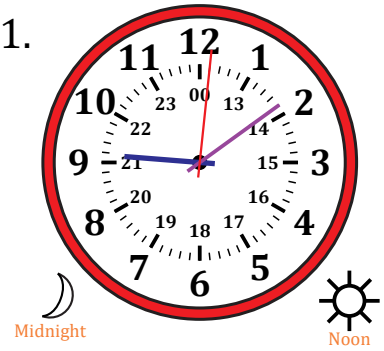

_____

2.
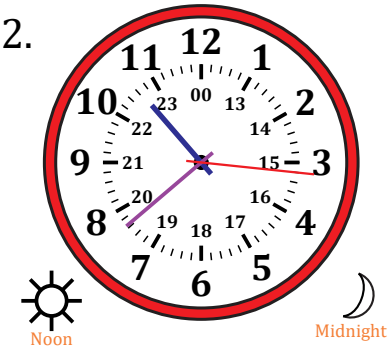

_____

3.
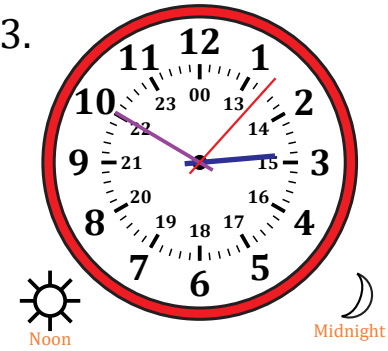

_____

4.
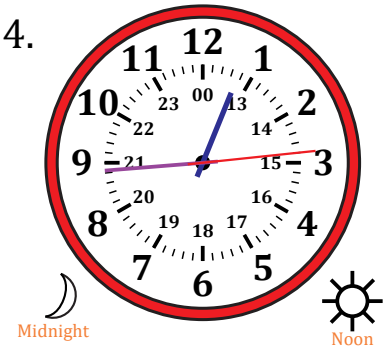

_____

5.
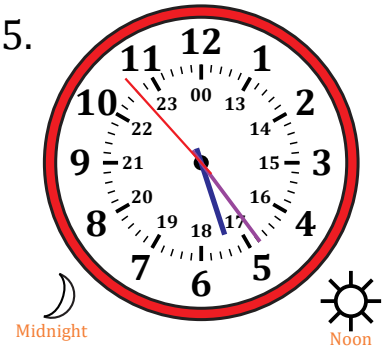

_____

6.
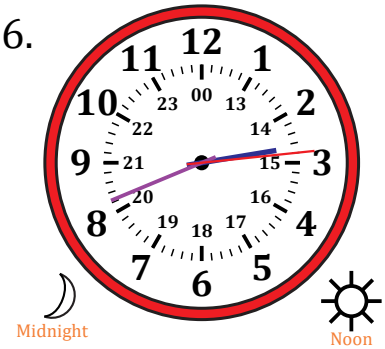

_____

7.
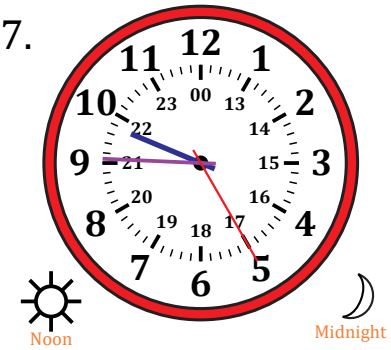

_____

8.
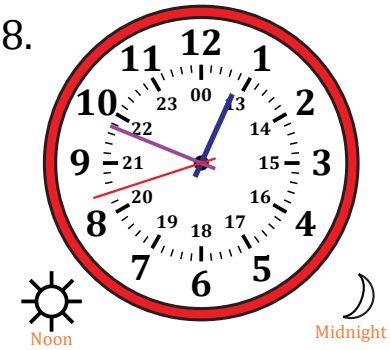

_____

9.
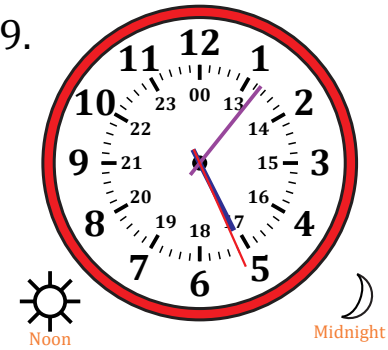

_____

10.
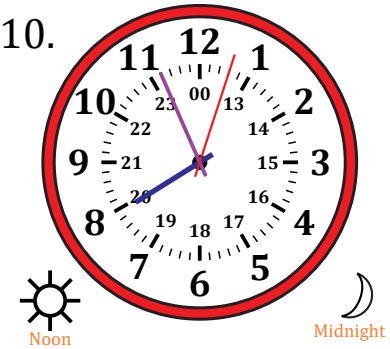

_____

11.
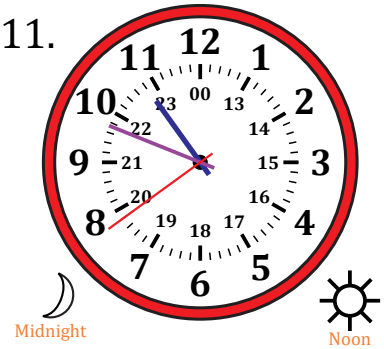

_____

12.
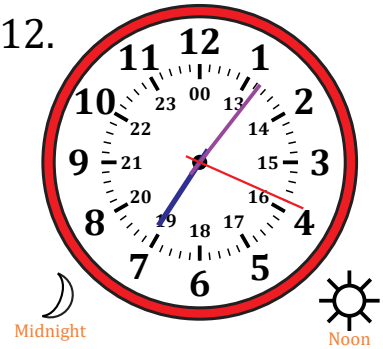

_____

# Reading Time on Analog Clocks (H) Answers

Name: _____ Date: _____

Read each time and write it in the space under the clock.

1. 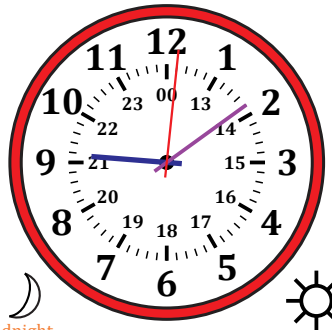

09:09:01

2. 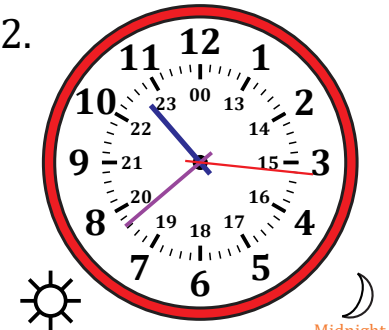

22:38:16

3. 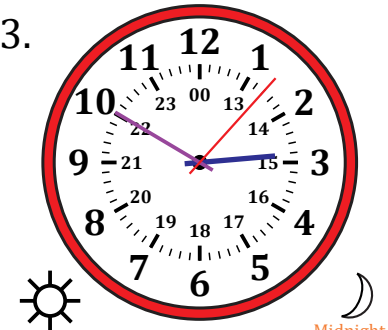

14:50:07

4. 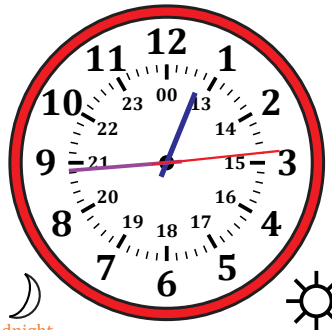

00:44:14

5. 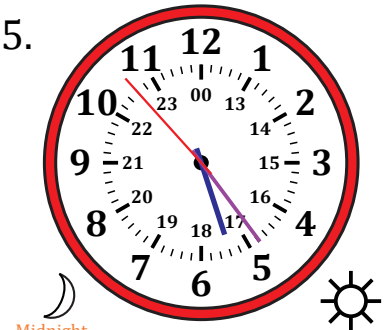

05:23:53

6. 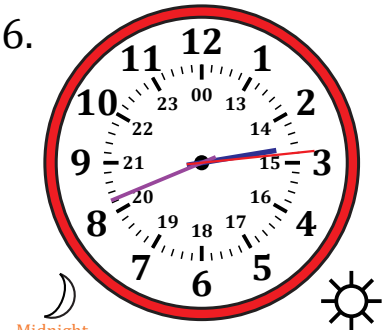

02:41:14

7. 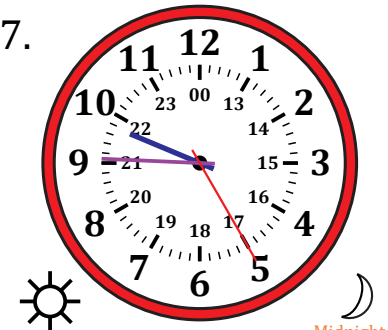

21:45:25

8. 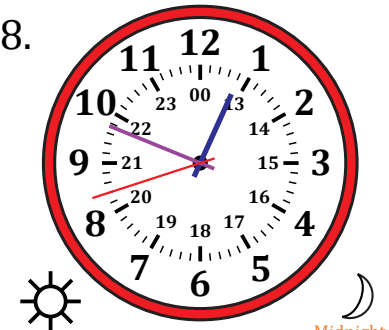

12:48:42

9. 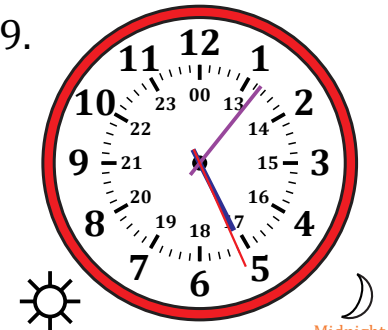

17:06:26

10. 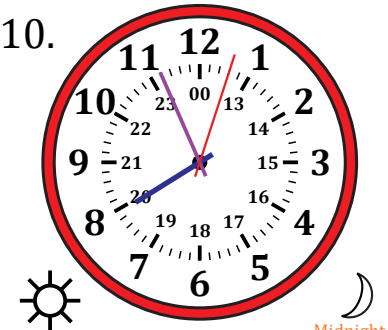

19:56:03

11. 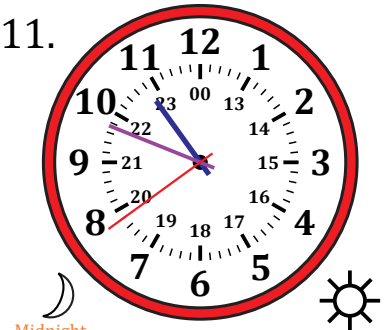

10:48:39

12. 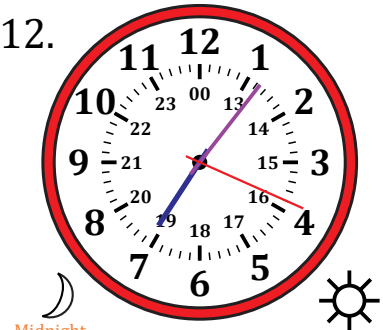

07:06:19