Reading Time on Analog Clocks (J)

Name: _____ Date: _____

Read each time and write it in the space under the clock.

1.
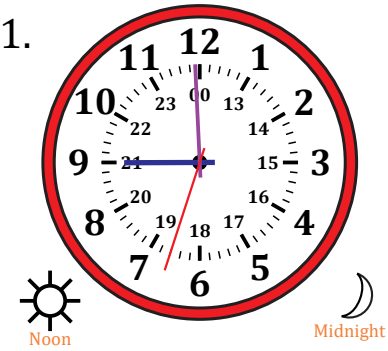

_____

2.
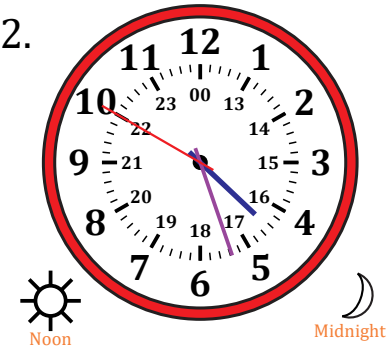

_____

3.
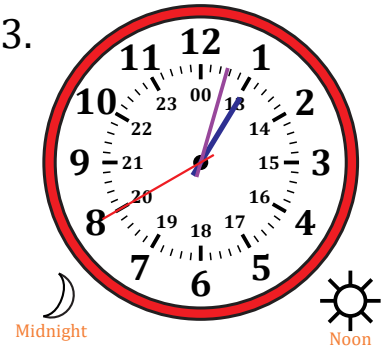

_____

4.
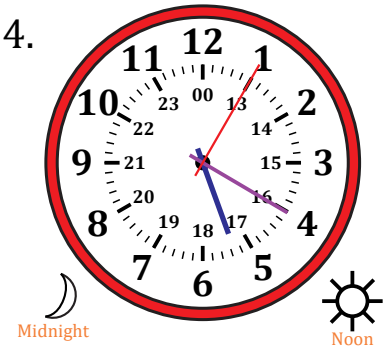

_____

5.
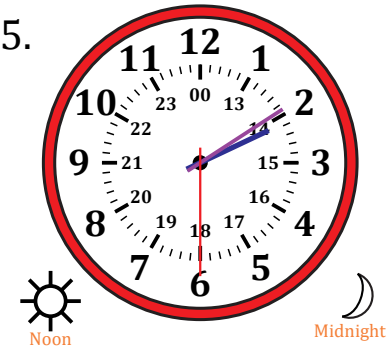

_____

6.
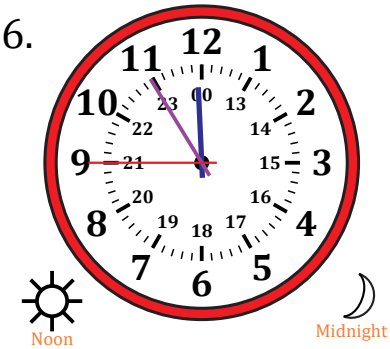

_____

7.
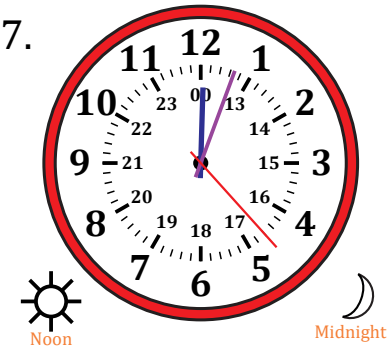

_____

8.
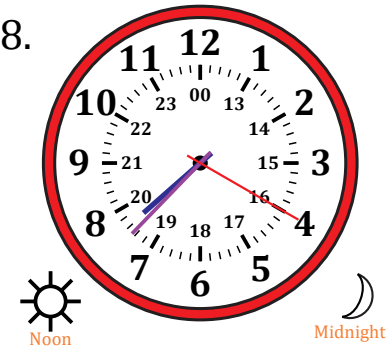

_____

9.
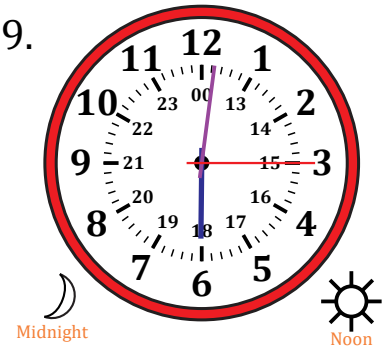

_____

10.
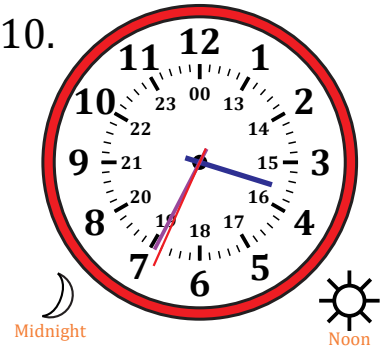

_____

11.
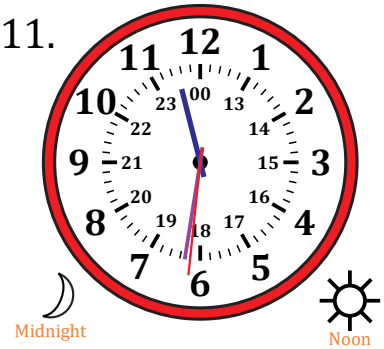

_____

12.
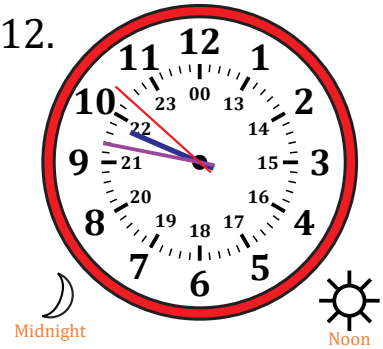

_____

Reading Time on Analog Clocks (J) Answers

Name: _____ Date: _____

Read each time and write it in the space under the clock.

1. 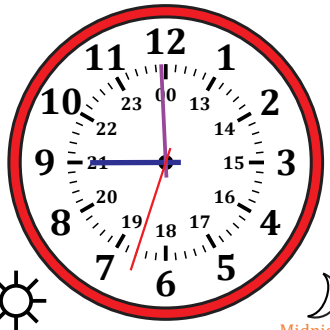

20:59:33

2. 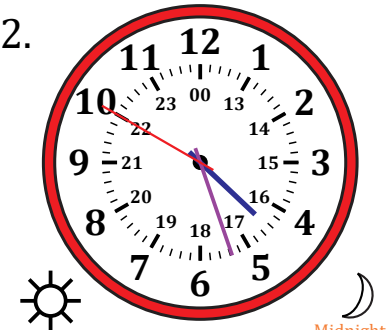

16:26:50

3. 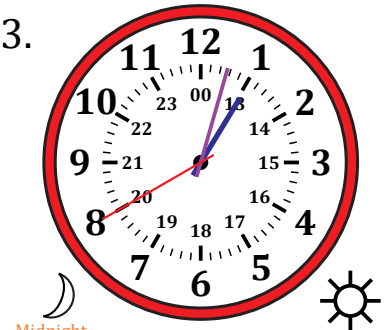

01:02:40

4. 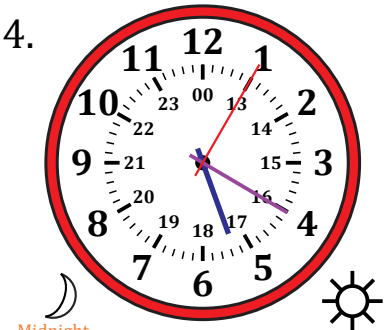

05:20:05

5. 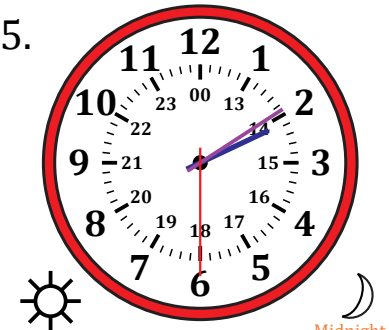

14:09:30

6. 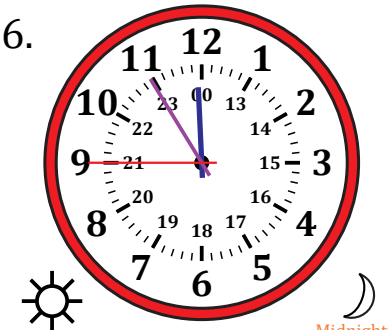

23:54:45

7. 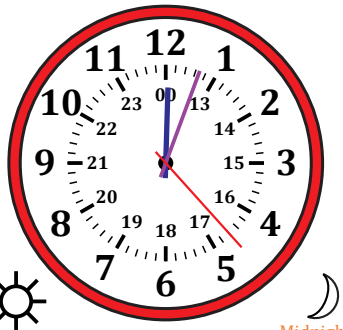

12:03:23

8. 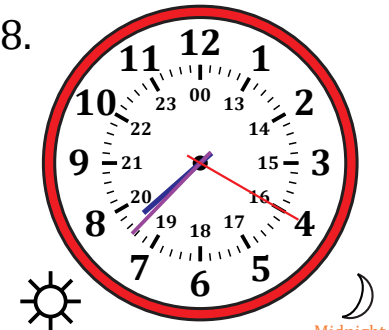

19:37:20

9. 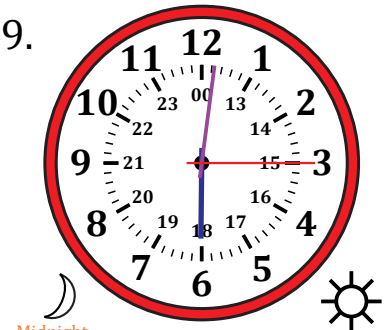

06:01:15

10. 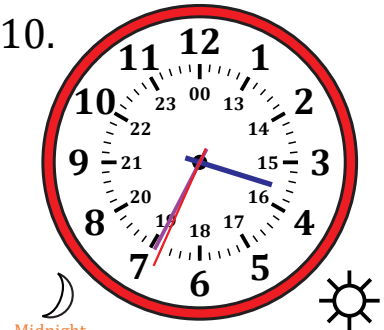

03:34:34

11. 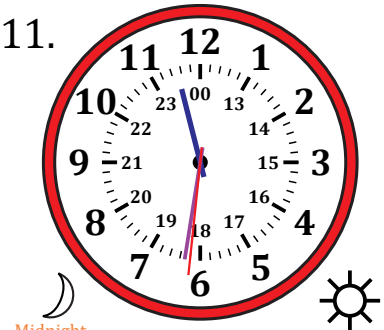

11:31:31

12. 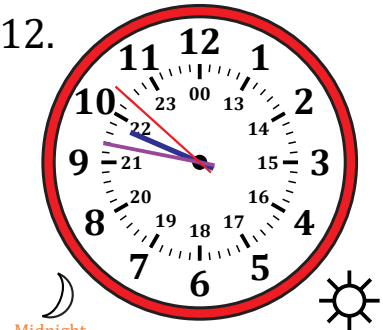

09:46:52