Reading Time on Analog Clocks (A)

Name: _____ Date: _____

Read each time and write it in the space under the clock.

1.
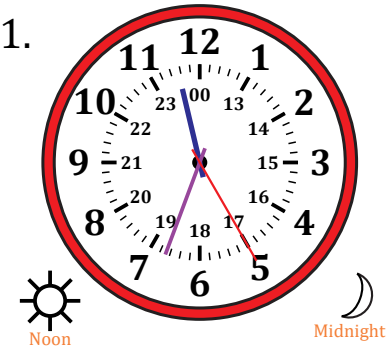

_____

2.
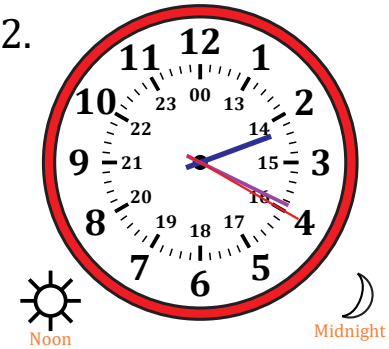

_____

3.
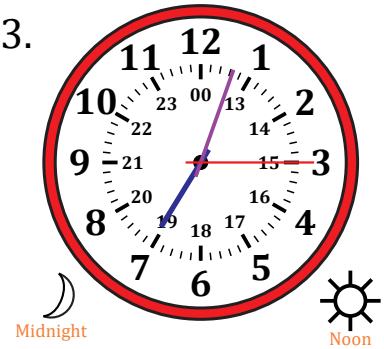

_____

4.
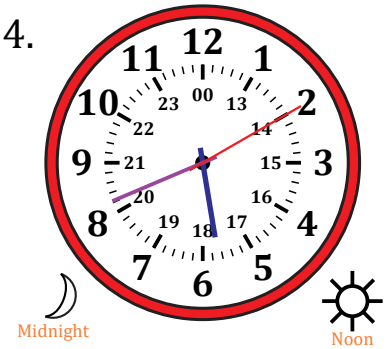

_____

5.
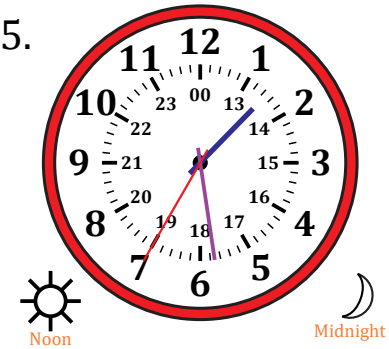

_____

6.
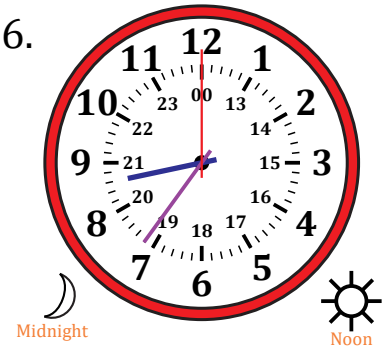

_____

7.
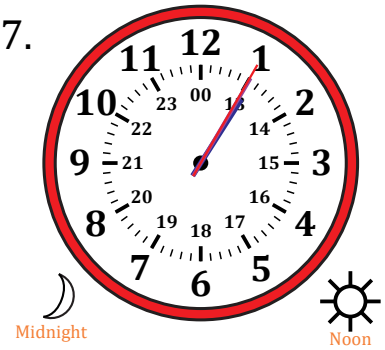

_____

8.
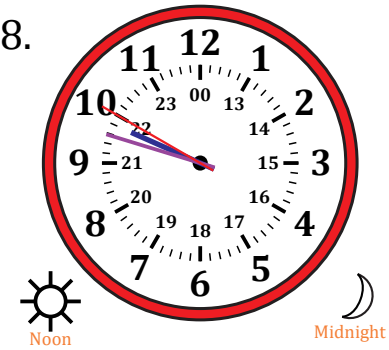

_____

9.
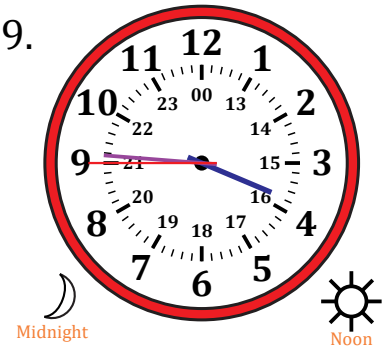

_____

10.
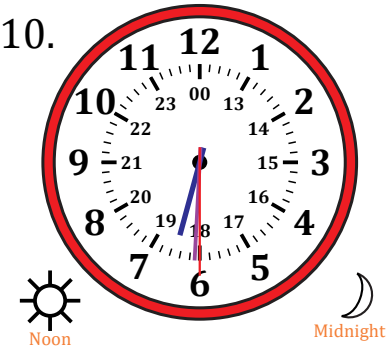

_____

11.
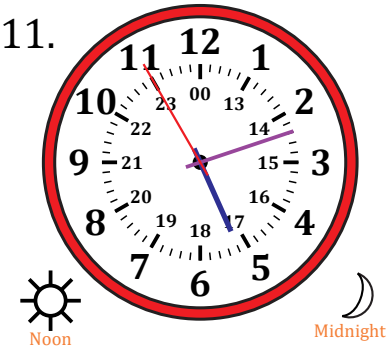

_____

12.
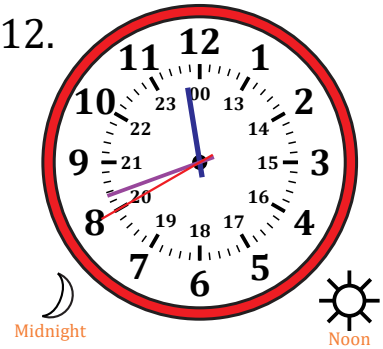

_____

Reading Time on Analog Clocks (A) Answers

Name: _____ Date: _____

Read each time and write it in the space under the clock.

1.
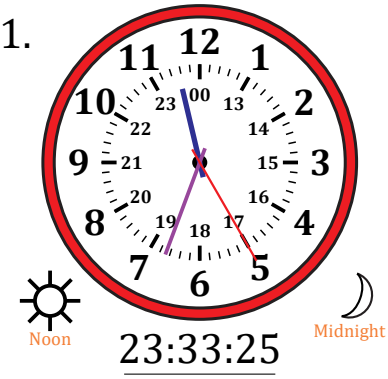

23:33:25

2.
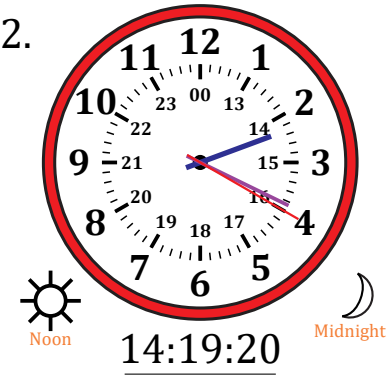

14:19:20

3.
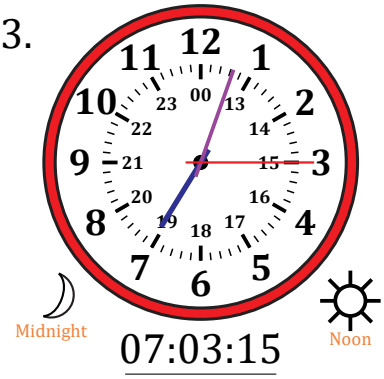

07:03:15

4.
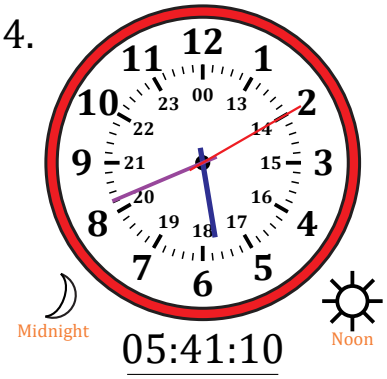

05:41:10

5.
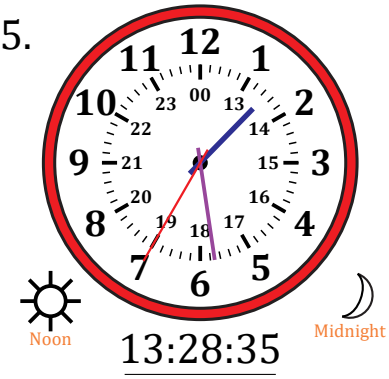

13:28:35

6.
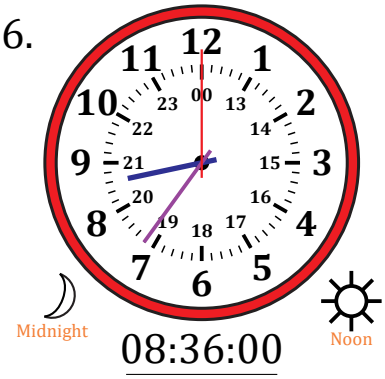

08:36:00

7.
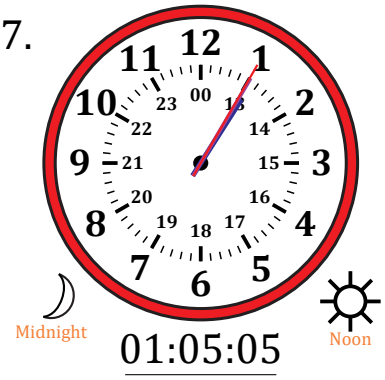

01:05:05

8.
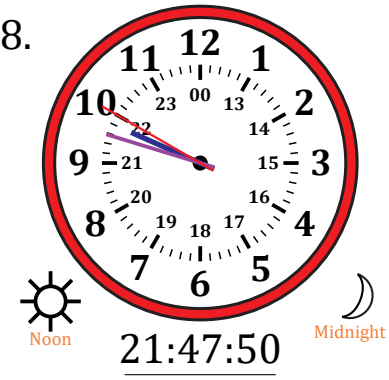

21:47:50

9.
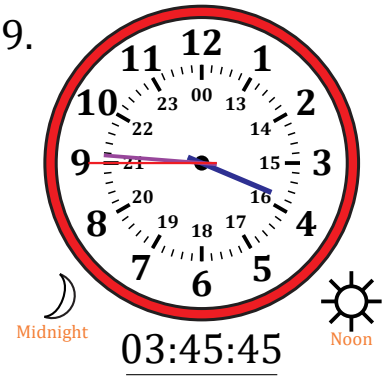

03:45:45

10.
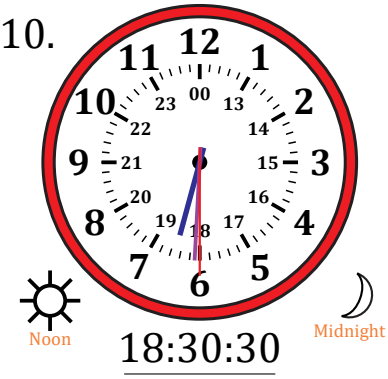

18:30:30

11.
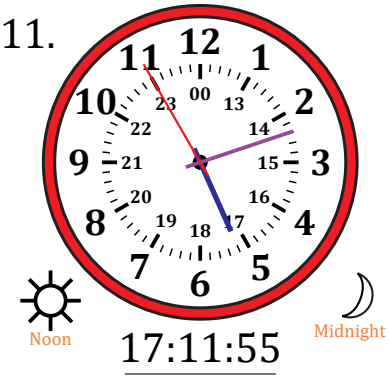

17:11:55

12.
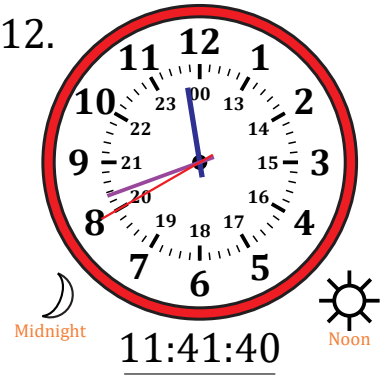

11:41:40