Reading Time on Analog Clocks (E)

Name: _____ Date: _____

Read each time and write it in the space under the clock.

1. 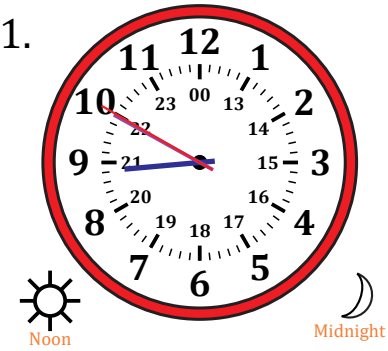

_____

2. 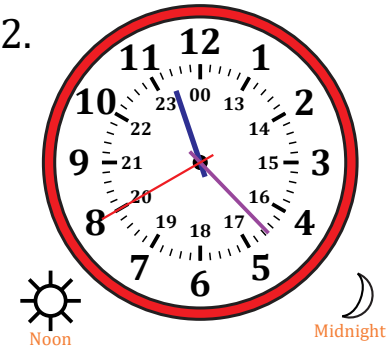

_____

3. 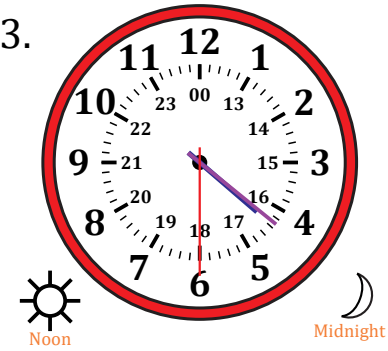

_____

4. 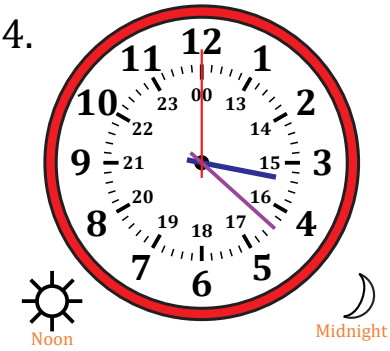

_____

5. 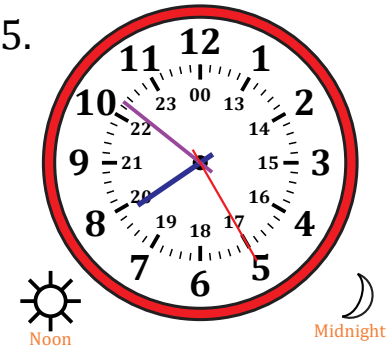

_____

6. 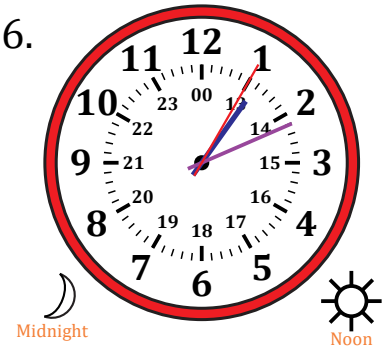

_____

7. 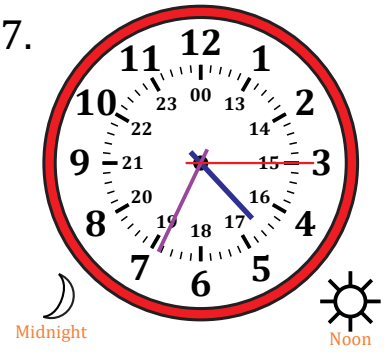

_____

8. 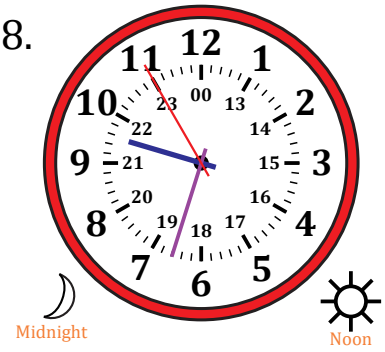

_____

9. 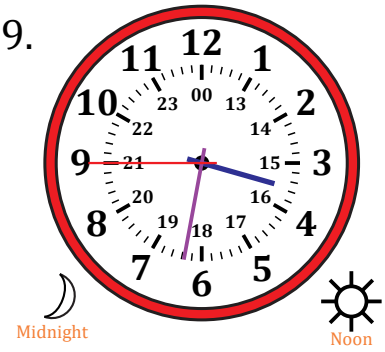

_____

10. 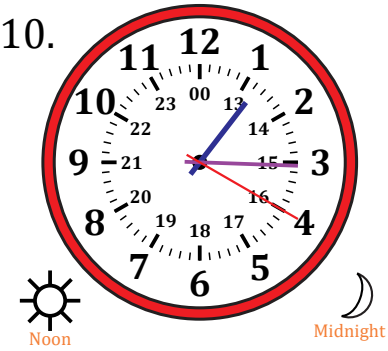

_____

11. 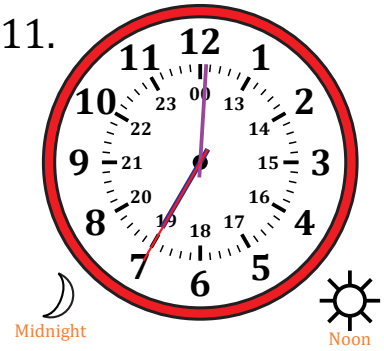

_____

12. 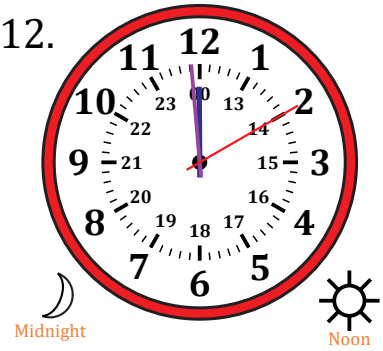

_____

Reading Time on Analog Clocks (E) Answers

Name: _____ Date: _____

Read each time and write it in the space under the clock.

1. 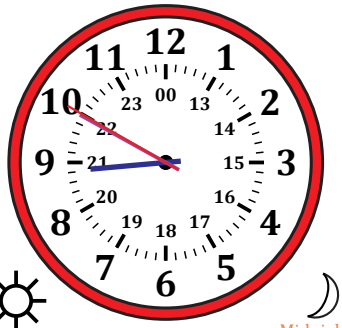

20:49:50

2. 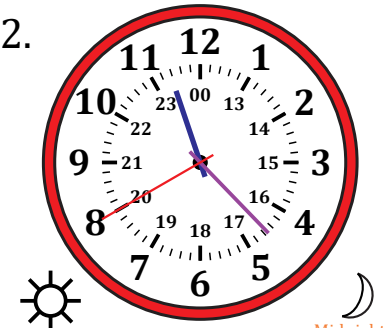

23:22:40

3. 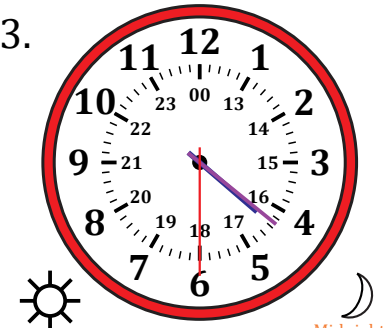

16:21:30

4. 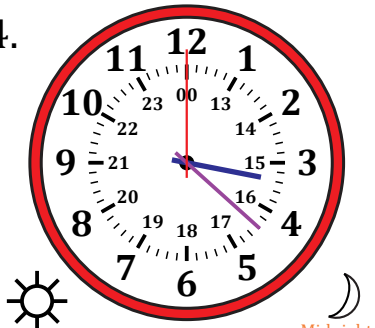

15:22:00

5. 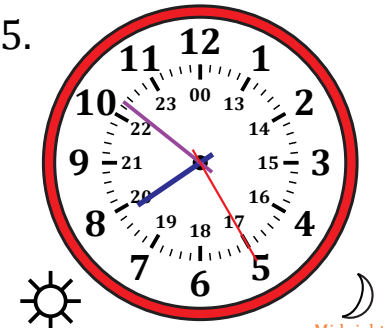

19:51:25

6. 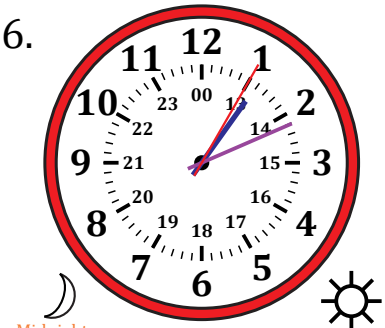

01:11:05

7. 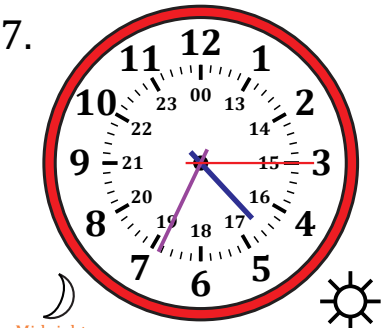

04:34:15

8. 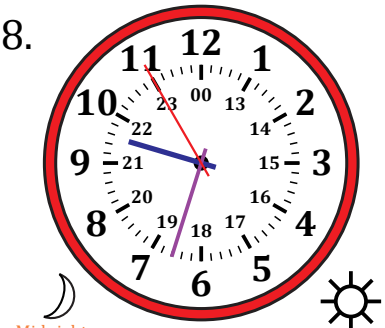

09:32:55

9. 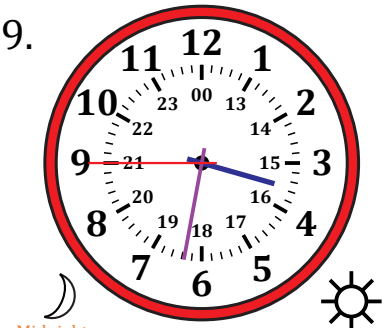

03:31:45

10. 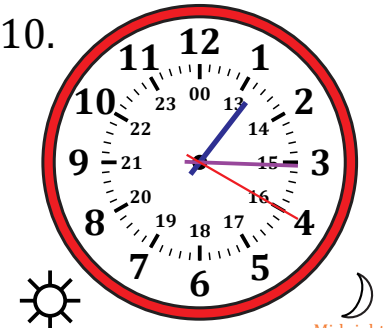

13:15:20

11. 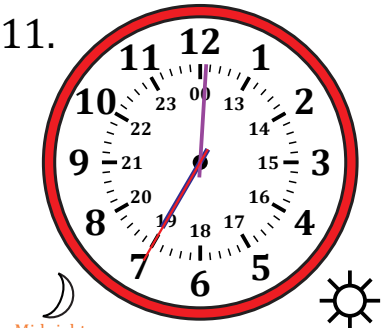

07:00:35

12. 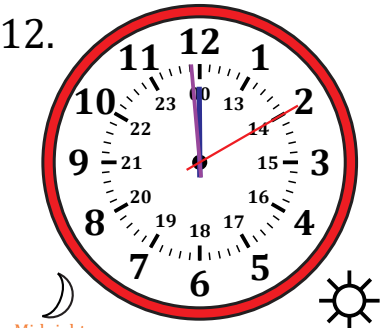

11:59:10