# Reading Time on Analog Clocks (A)

Name: _____ Date: _____

Read each time and write it in the space under the clock.

1.

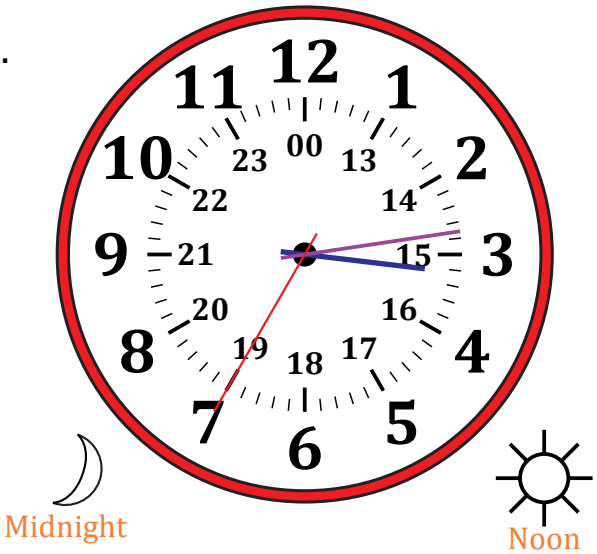


_____

2.

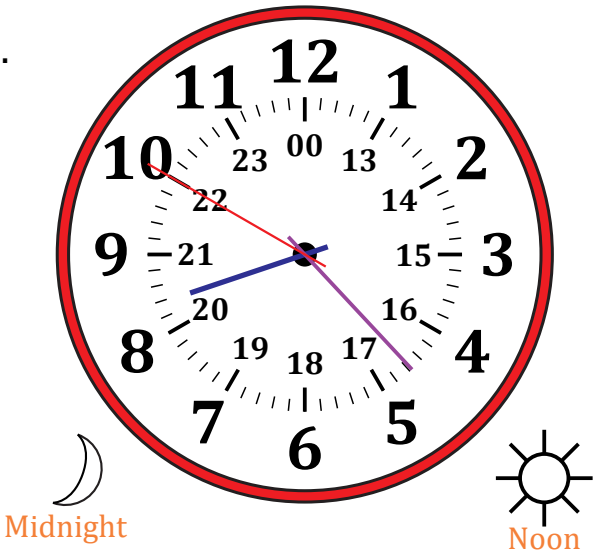


_____

3.

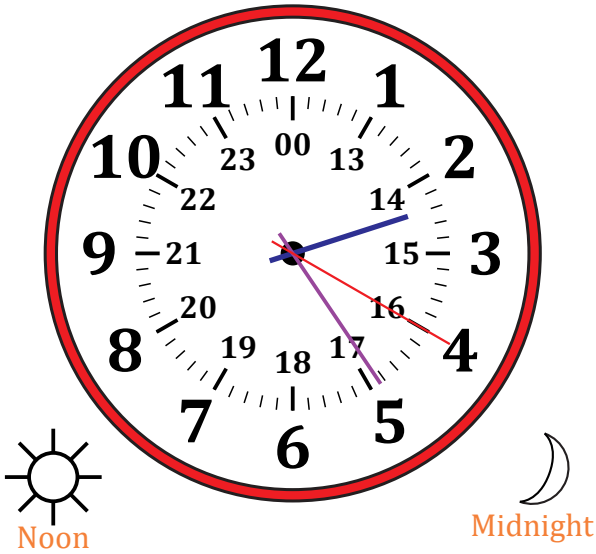


_____

4.

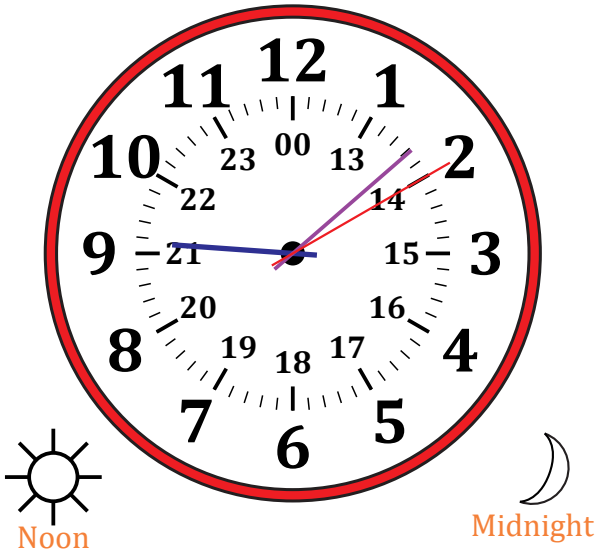


_____

# Reading Time on Analog Clocks (A) Answers

Name: _____ Date: _____

Read each time and write it in the space under the clock.

1.

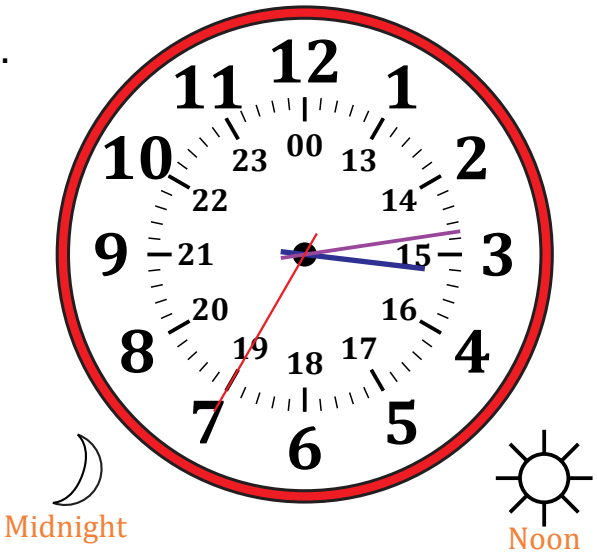


03:13:35

2.

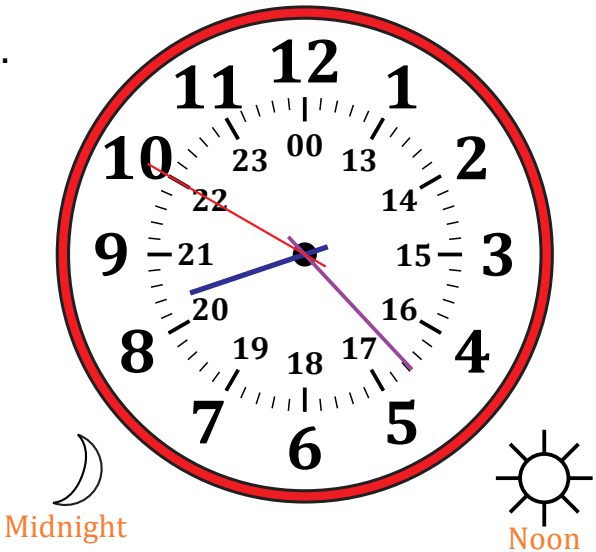


08:22:50

3.

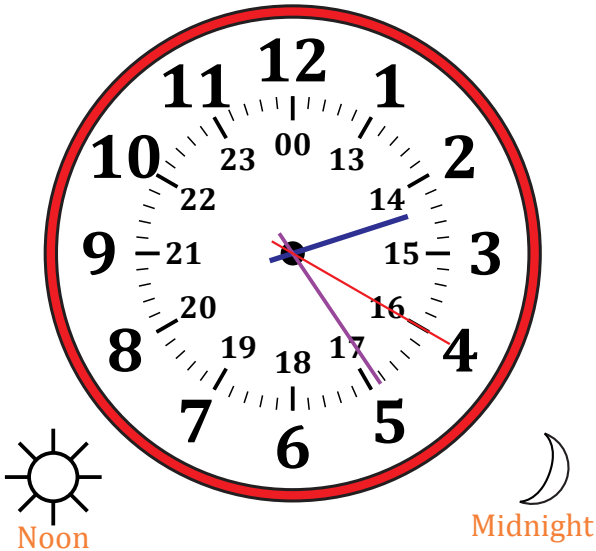


14:24:20

4.

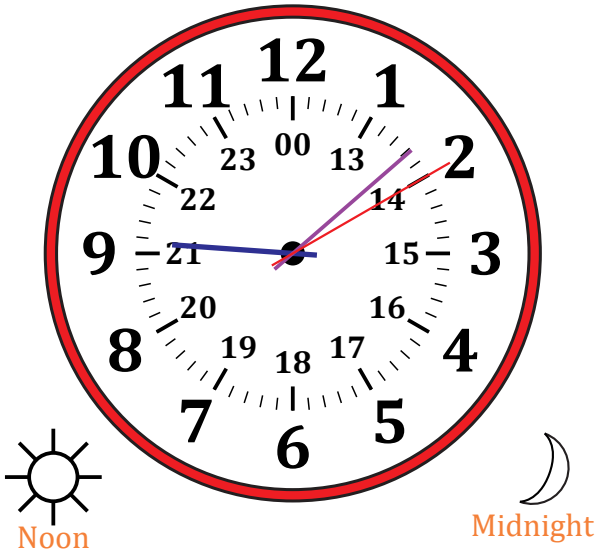


21:08:10