Reading Time on Analog Clocks (D)

Name: _____ Date: _____

Read each time and write it in the space under the clock.

1.
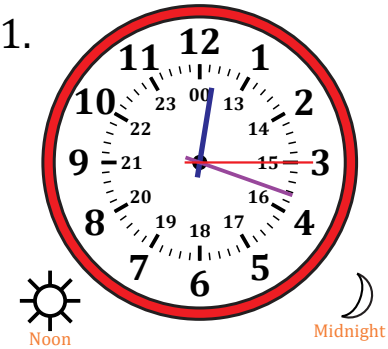

_____

2.
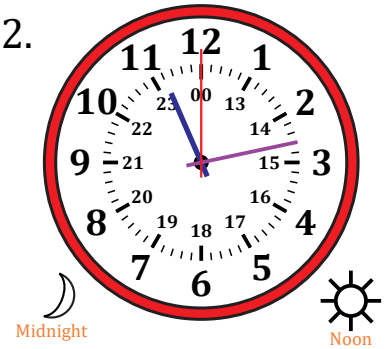

_____

3.
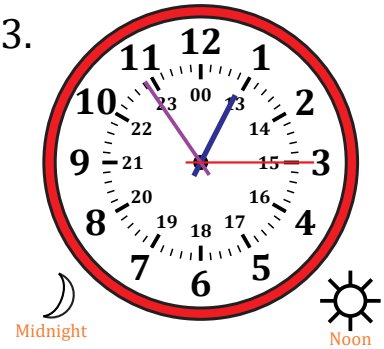

_____

4.
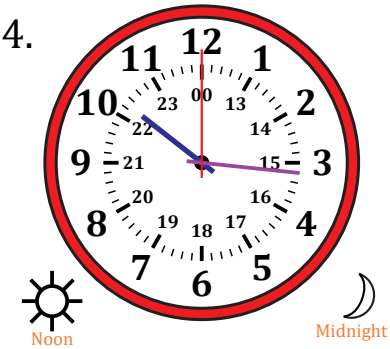

_____

5.
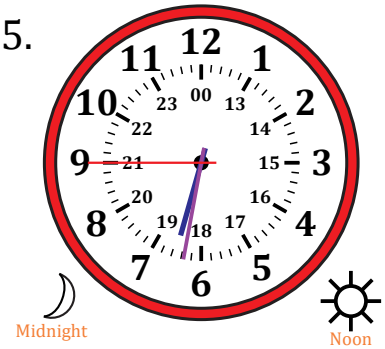

_____

6.
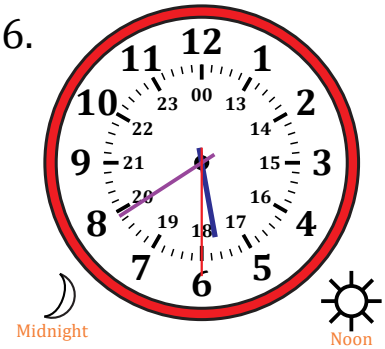

_____

7.
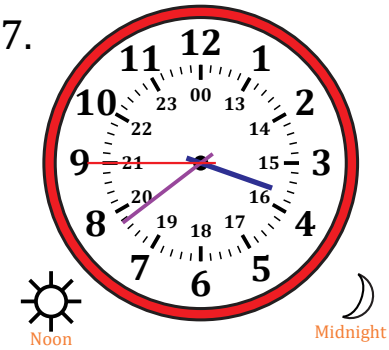

_____

8.
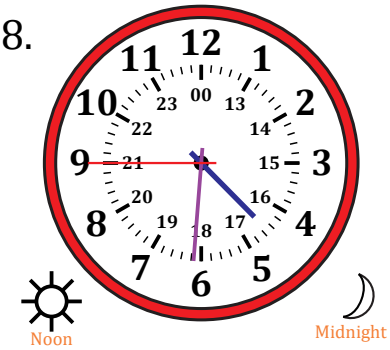

_____

9.
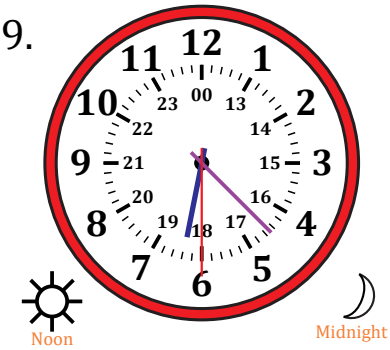

_____

10.
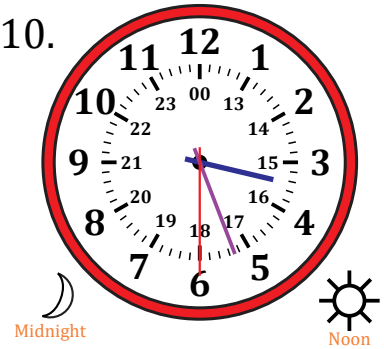

_____

11.
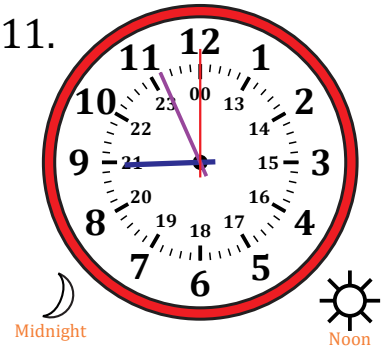

_____

12.
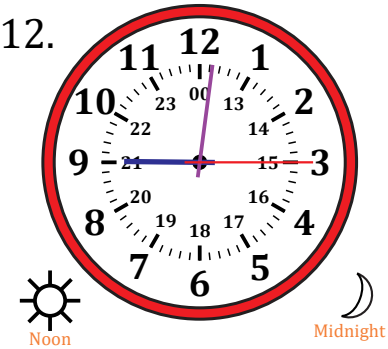

_____

Reading Time on Analog Clocks (D) Answers

Name: _____ Date: _____

Read each time and write it in the space under the clock.

1.
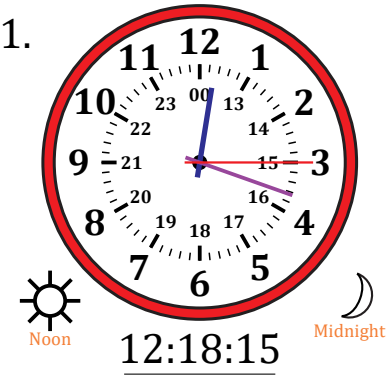

12:18:15

2.
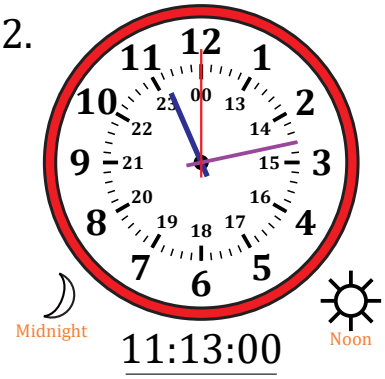

11:13:00

3.
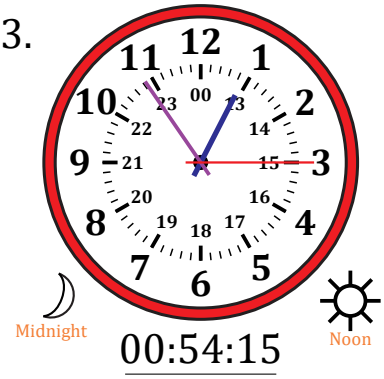

00:54:15

4.
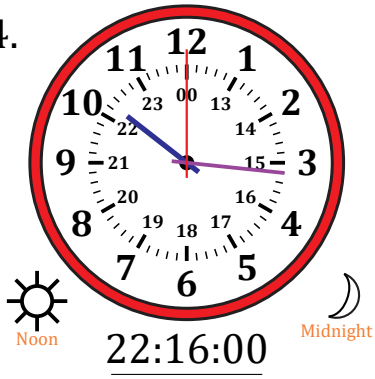

22:16:00

5.
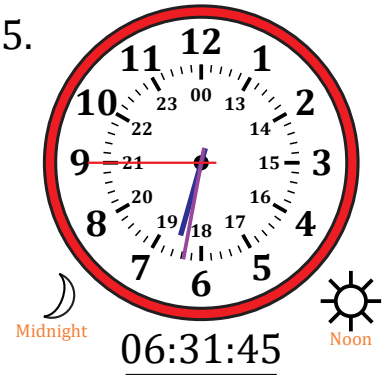

06:31:45

6.
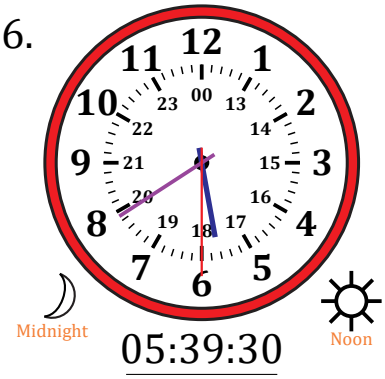

05:39:30

7.
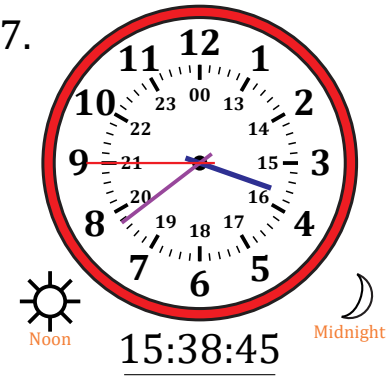

15:38:45

8.
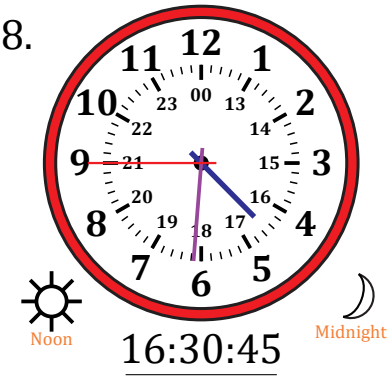

16:30:45

9.
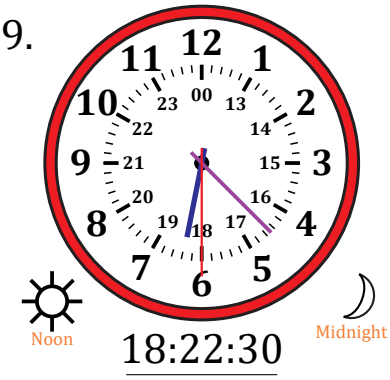

18:22:30

10.
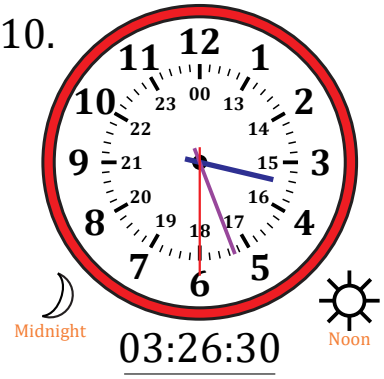

03:26:30

11.
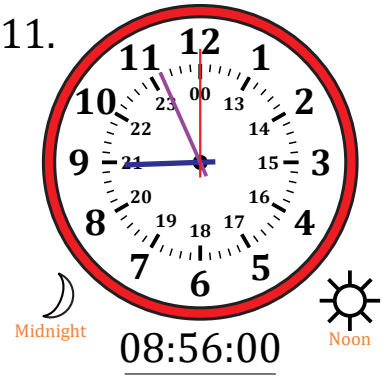

08:56:00

12.
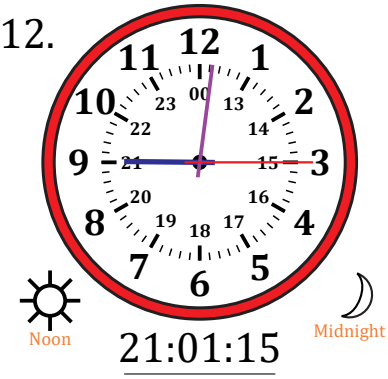

21:01:15