Reading Time on Analog Clocks (G)

Name: _____ Date: _____

Read each time and write it in the space under the clock.

1.
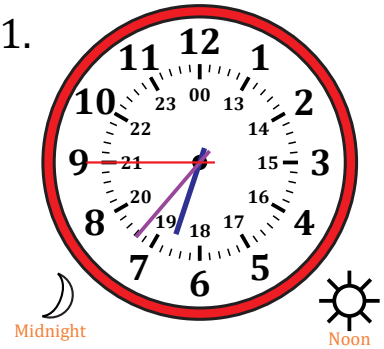

_____

2.
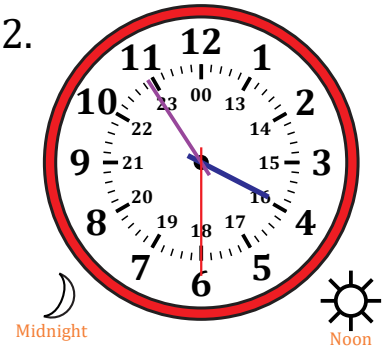

_____

3.
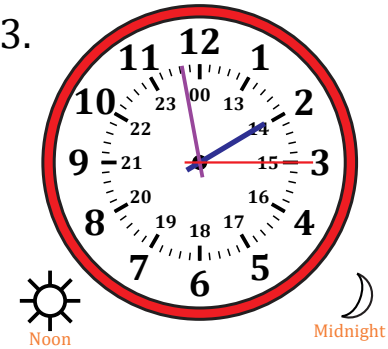

_____

4.
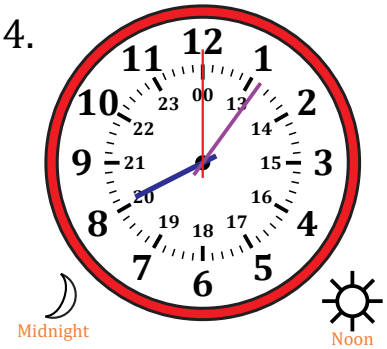

_____

5.
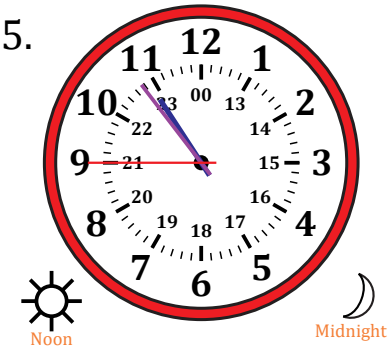

_____

6.
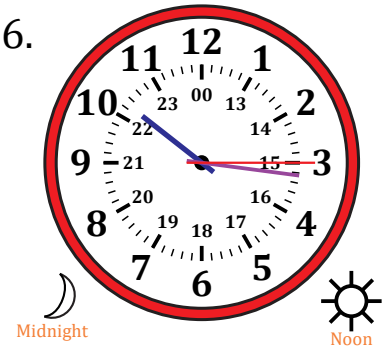

_____

7.
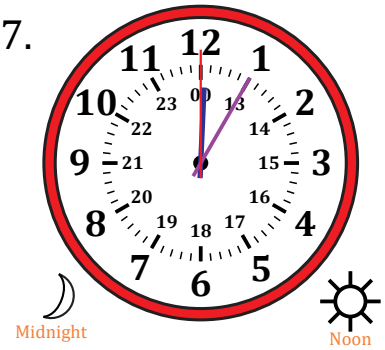

_____

8.
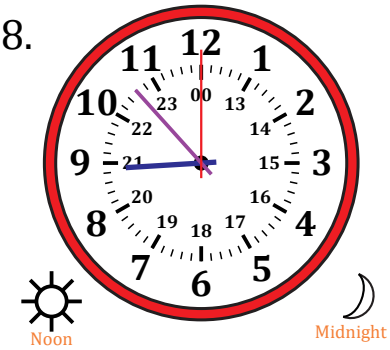

_____

9.
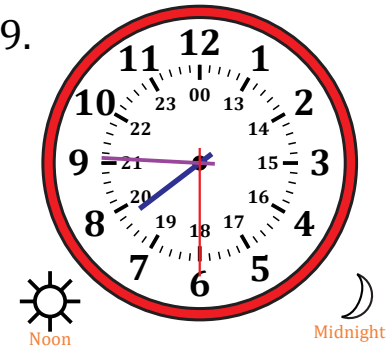

_____

10.
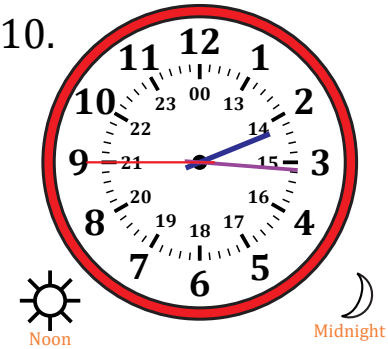

_____

11.
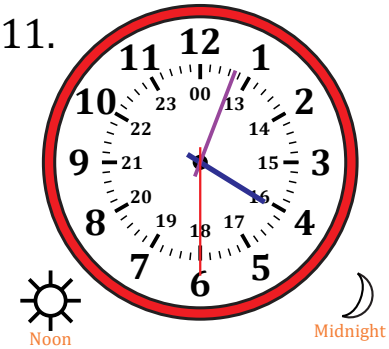

_____

12.
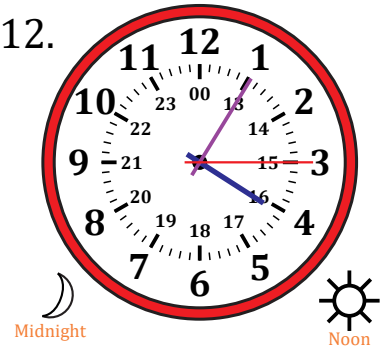

_____

Reading Time on Analog Clocks (G) Answers

Name: _____ Date: _____

Read each time and write it in the space under the clock.

1. 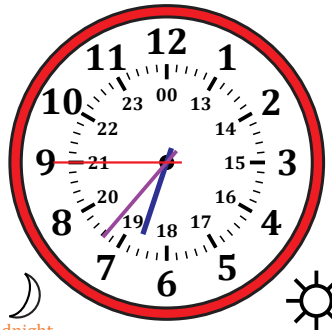

06:36:45

2. 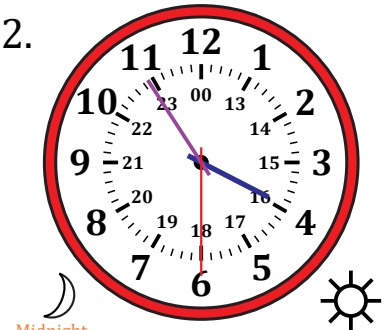

03:54:30

3. 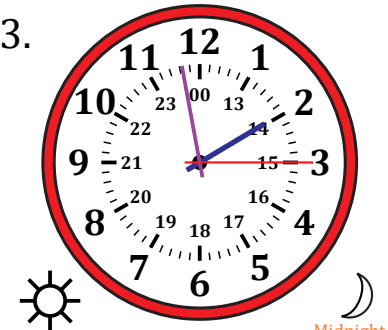

13:58:15

4. 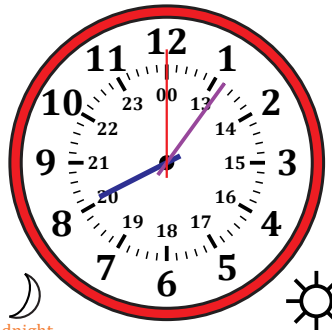

08:06:00

5. 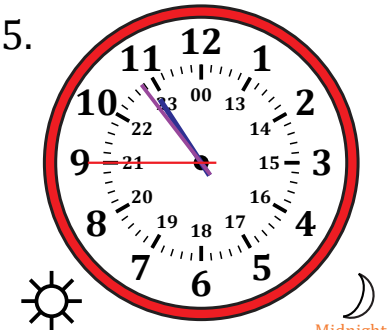

22:53:45

6. 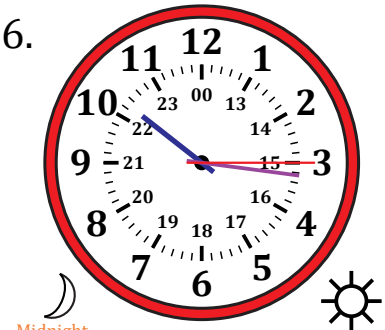

10:16:15

7. 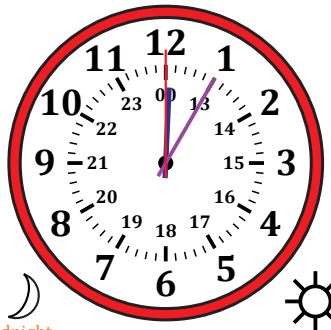

00:05:00

8. 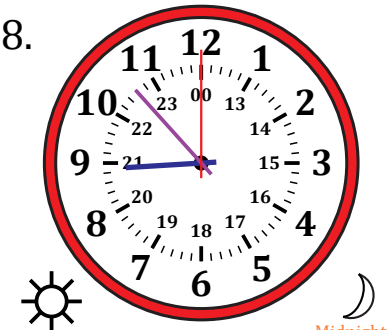

20:53:00

9. 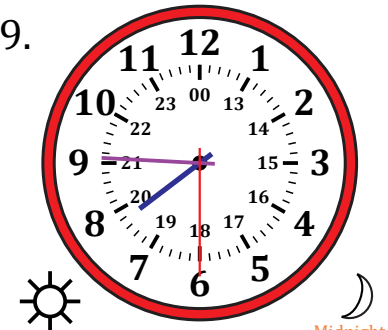

19:45:30

10. 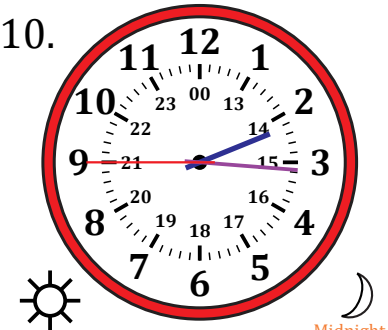

14:15:45

11. 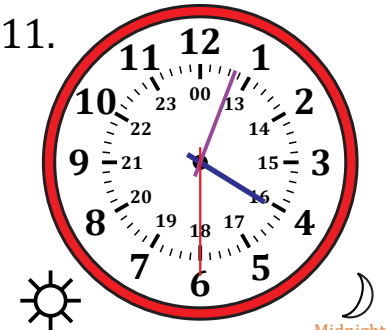

16:03:30

12. 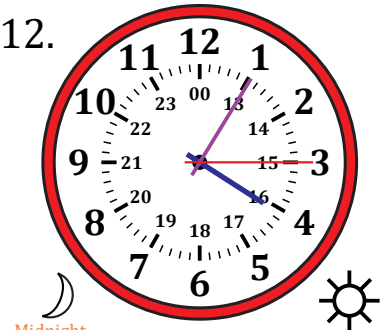

04:05:15