Reading Time on Analog Clocks (H)

Name: _____ Date: _____

Read each time and write it in the space under the clock.

1.
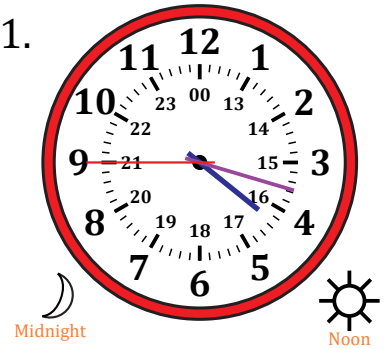

_____

2.
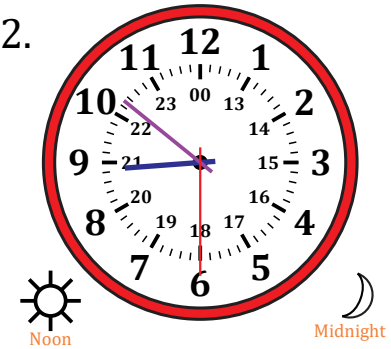

_____

3.
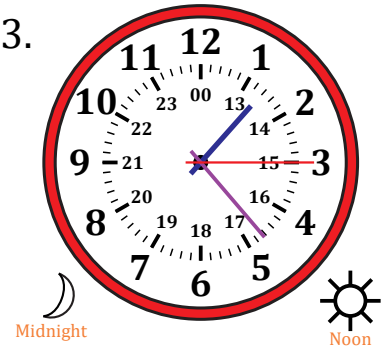

_____

4.
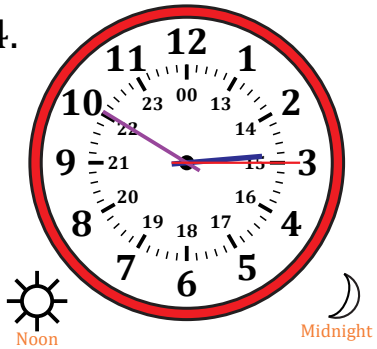

_____

5.
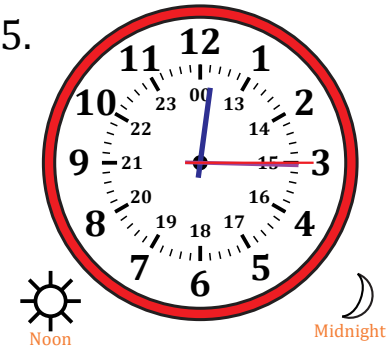

_____

6.
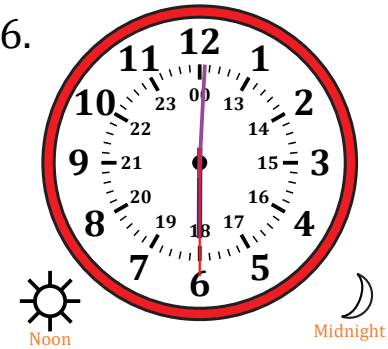

_____

7.
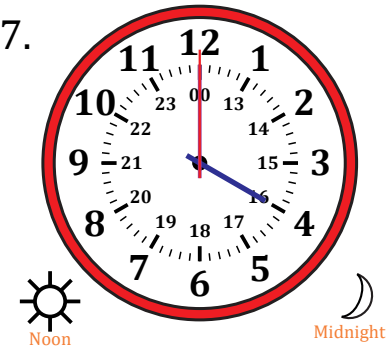

_____

8.
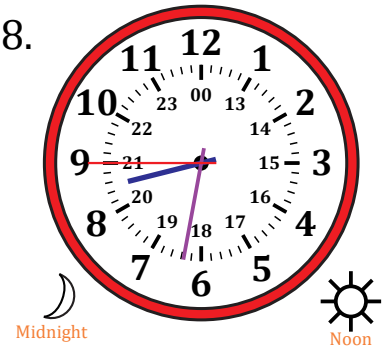

_____

9.
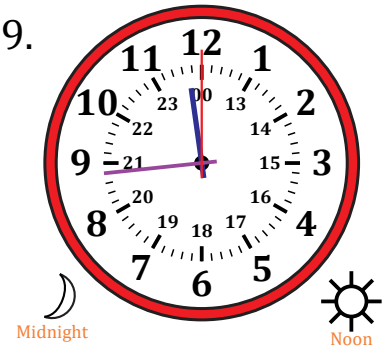

_____

10.
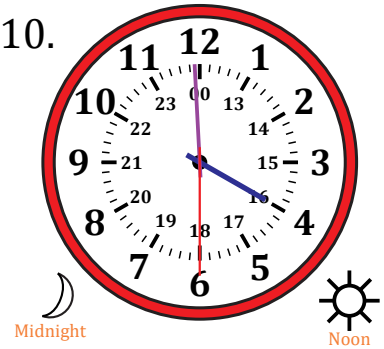

_____

11.
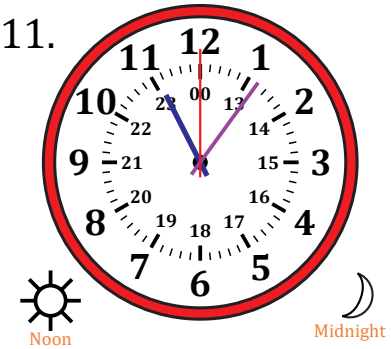

_____

12.
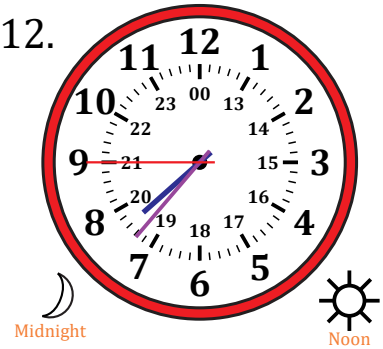

_____

Reading Time on Analog Clocks (H) Answers

Name: _____ Date: _____

Read each time and write it in the space under the clock.

1. 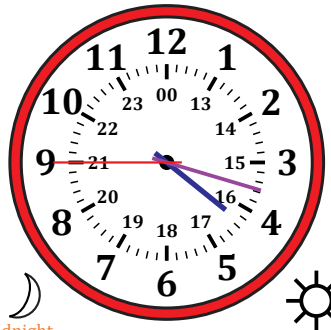

04:17:45

2. 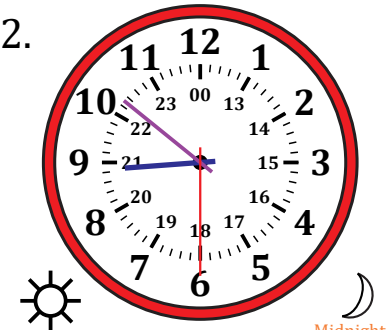

20:51:30

3. 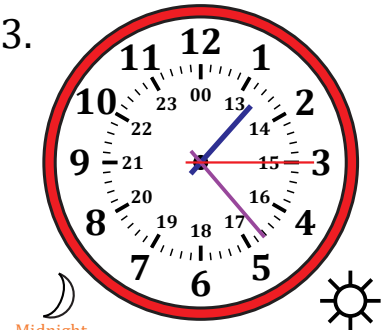

01:23:15

4. 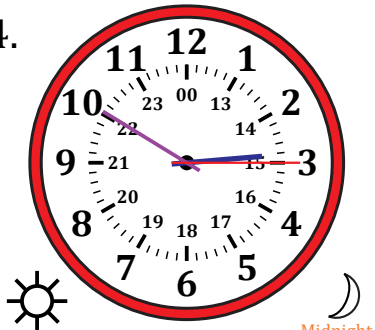

14:50:15

5. 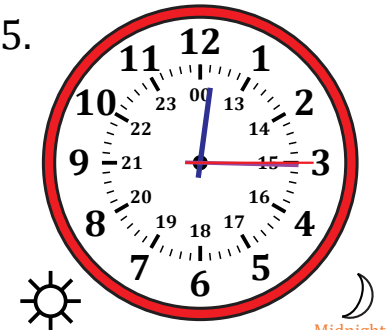

12:15:15

6. 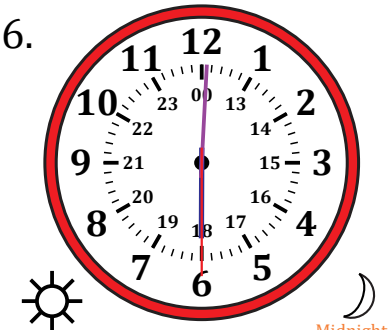

18:00:30

7. 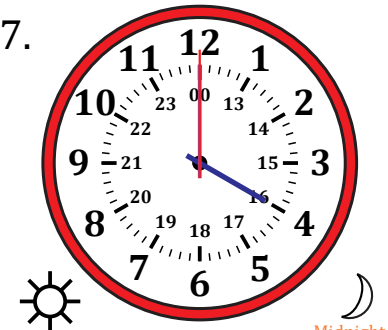

16:00:00

8. 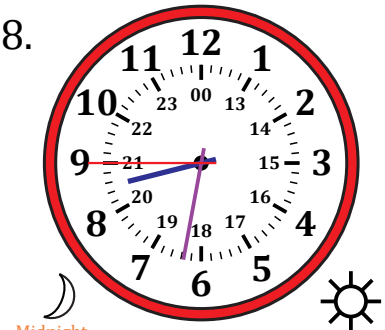

08:31:45

9. 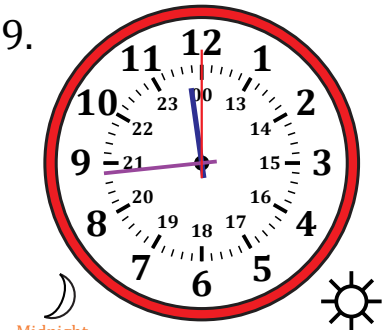

11:44:00

10. 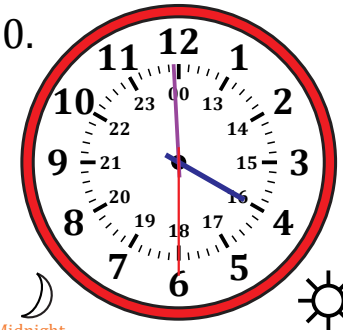

03:59:30

11. 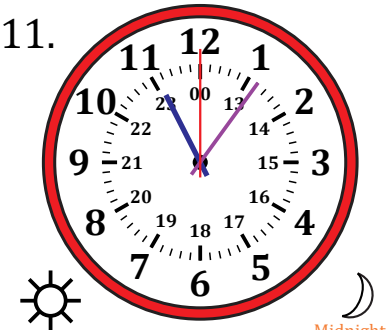

23:06:00

12. 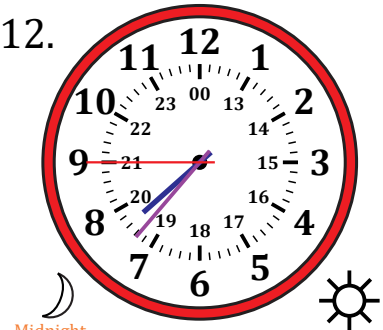

07:36:45