Reading Time on Analog Clocks (A)

Name: _____ Date: _____

Read each time and write it in the space under the clock.

1.
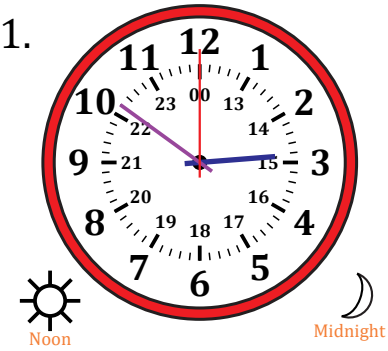

_____

2.
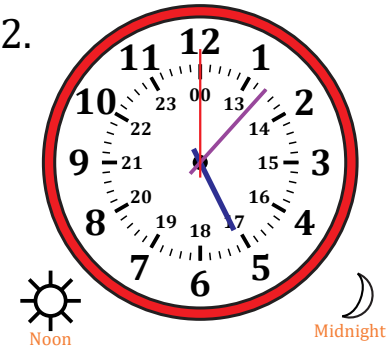

_____

3.
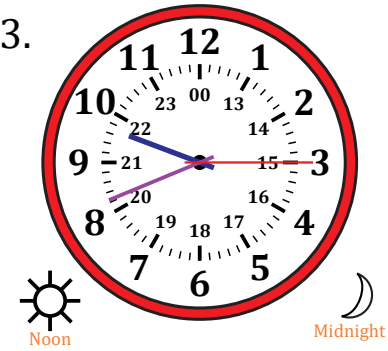

_____

4.
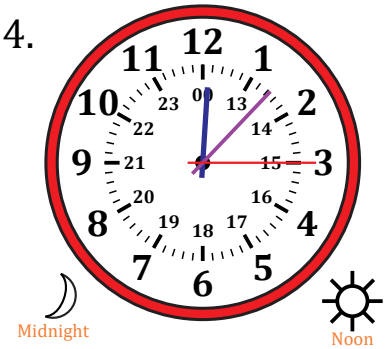

_____

5.
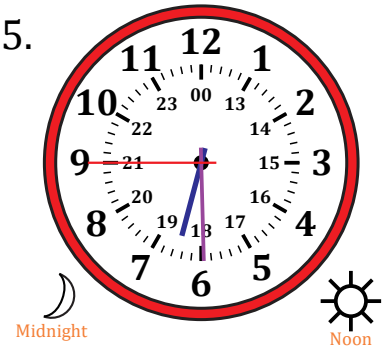

_____

6.
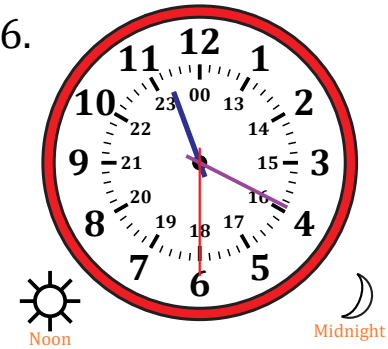

_____

7.
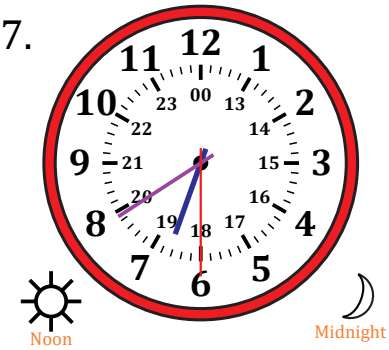

_____

8.
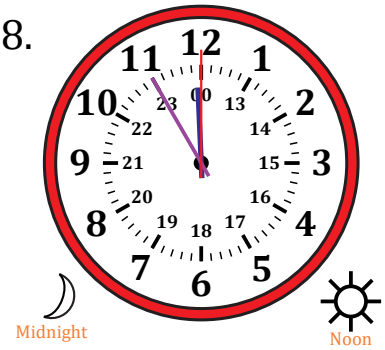

_____

9.
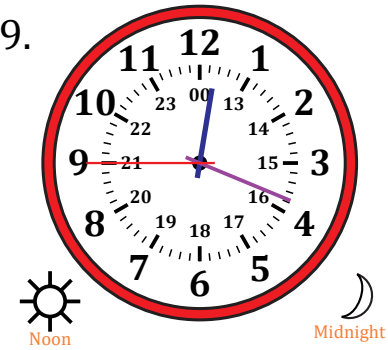

_____

10.
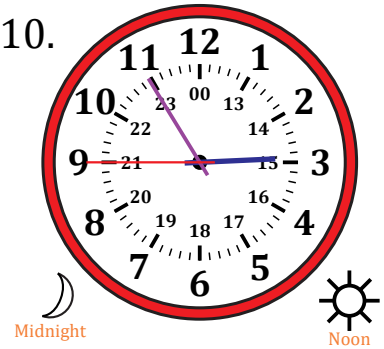

_____

11.
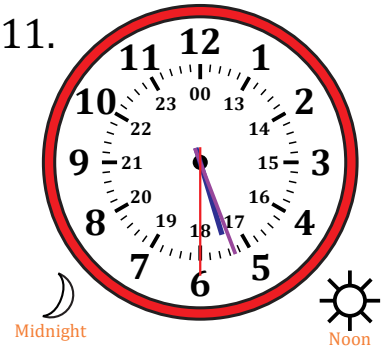

_____

12.
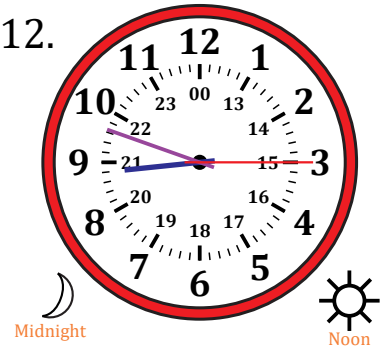

_____

Reading Time on Analog Clocks (A) Answers

Name: _____ Date: _____

Read each time and write it in the space under the clock.

1. 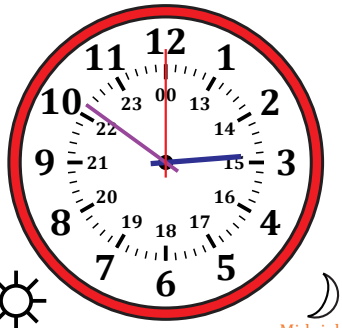

14:51:00

2. 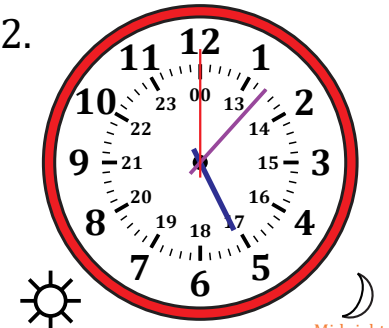

17:07:00

3. 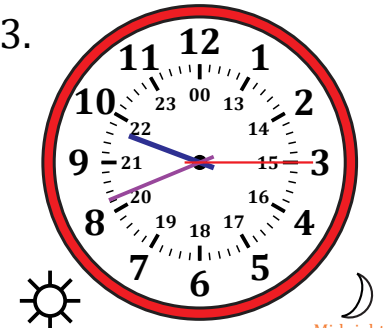

21:41:15

4. 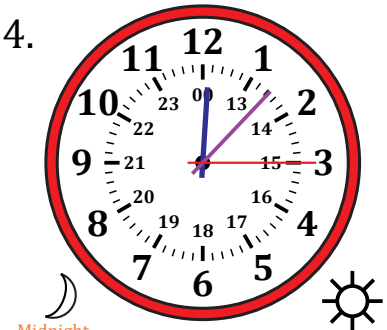

00:07:15

5. 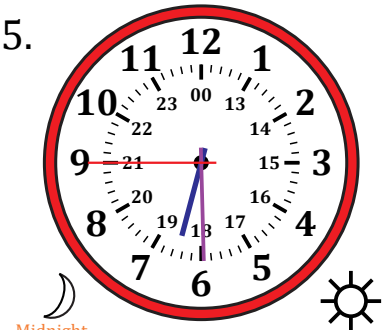

06:29:45

6. 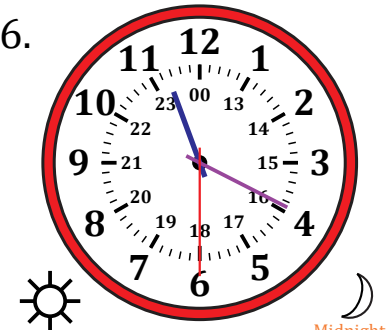

23:19:30

7. 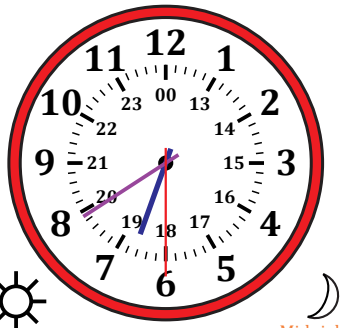

18:39:30

8. 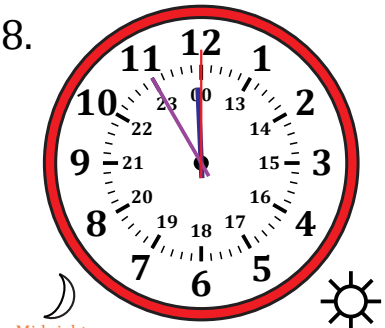

11:55:00

9. 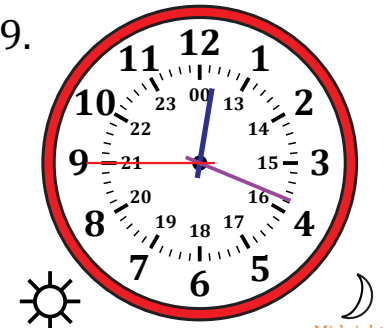

12:18:45

10. 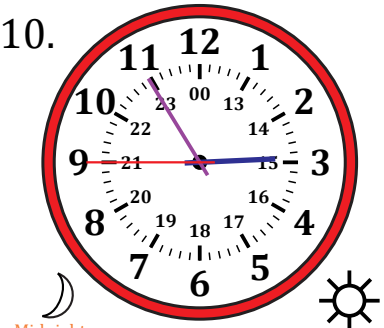

02:54:45

11. 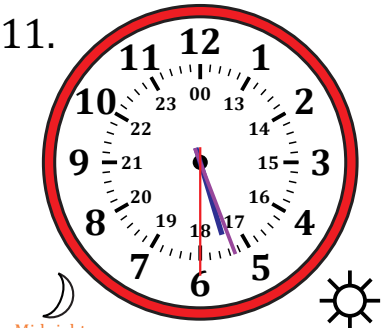

05:26:30

12. 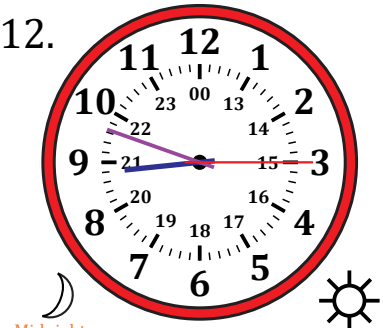

08:48:15

Reading Time on Analog Clocks (B)

Name: _____ Date: _____

Read each time and write it in the space under the clock.

1.
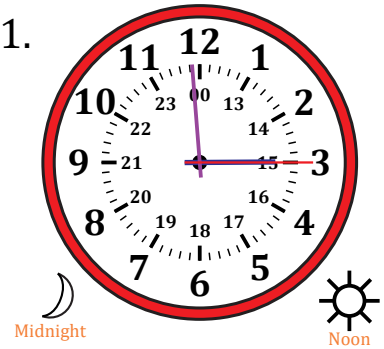

_____

2.
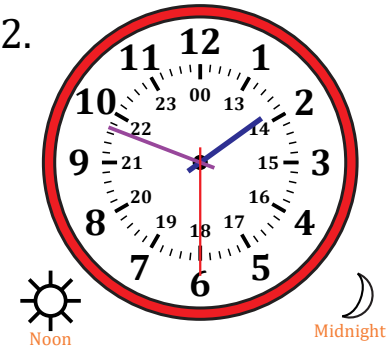

_____

3.
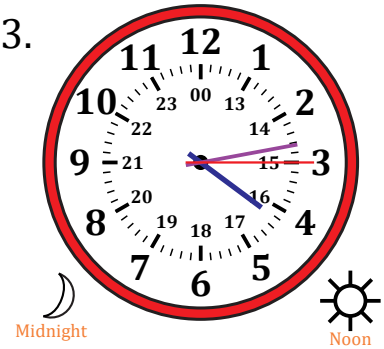

_____

4.
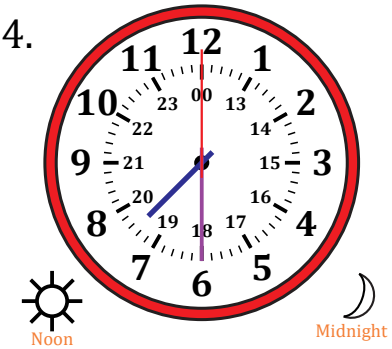

_____

5.
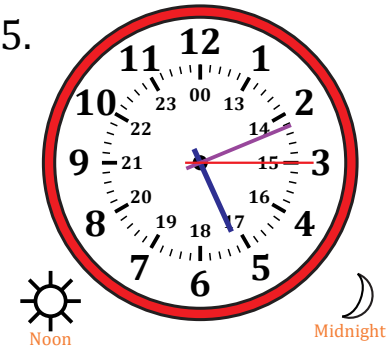

_____

6.
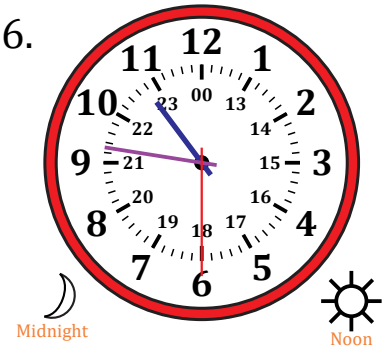

_____

7.
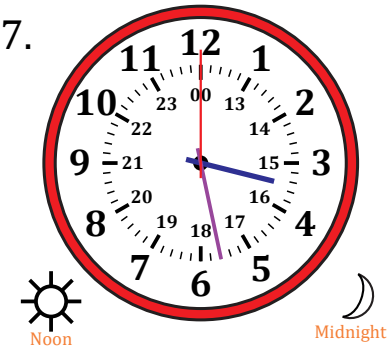

_____

8.
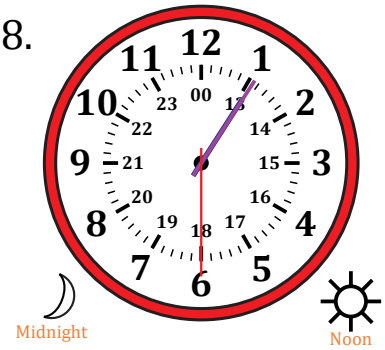

_____

9.
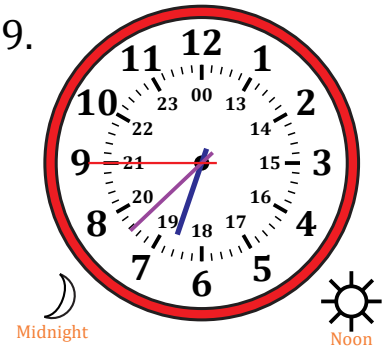

_____

10.
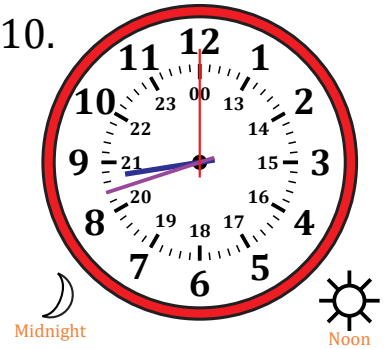

_____

11.
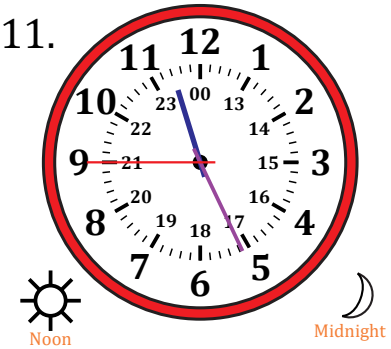

_____

12.
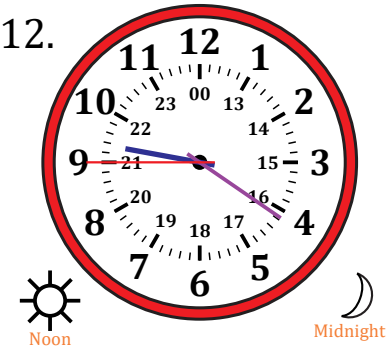

_____

Reading Time on Analog Clocks (B) Answers

Name: _____ Date: _____

Read each time and write it in the space under the clock.

1. 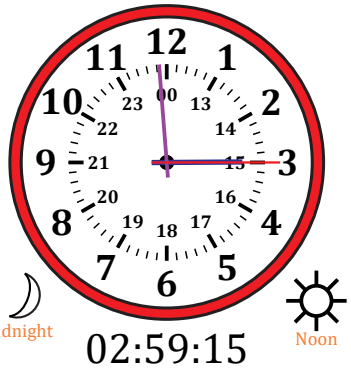

02:59:15

2. 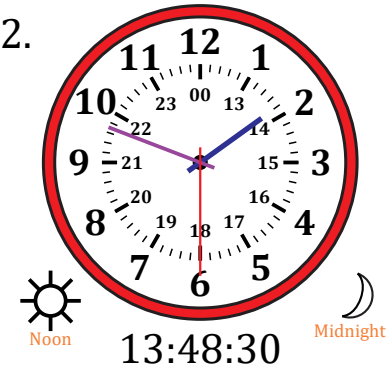

13:48:30

3. 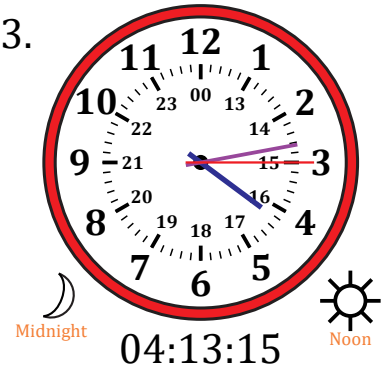

04:13:15

4. 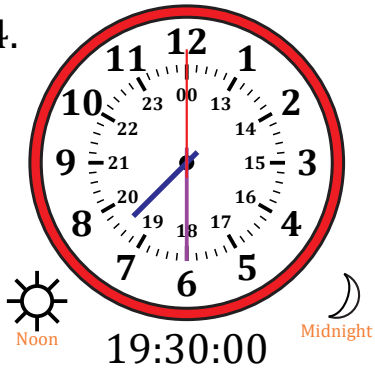

19:30:00

5. 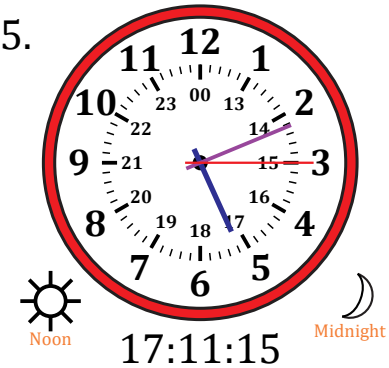

17:11:15

6. 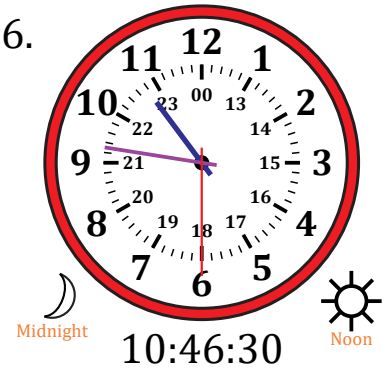

10:46:30

7. 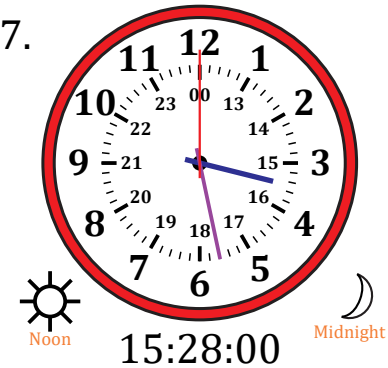

15:28:00

8. 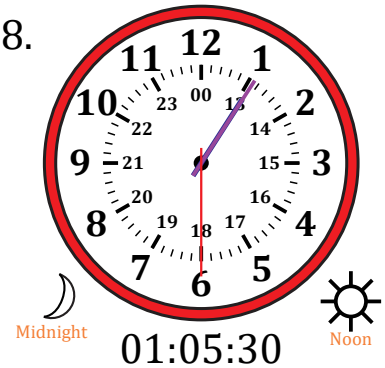

01:05:30

9. 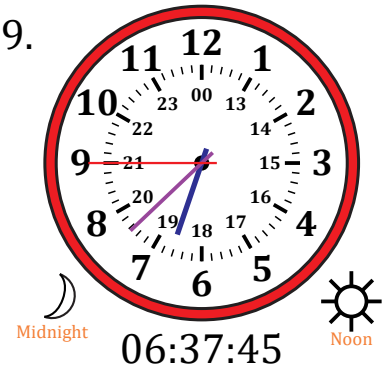

06:37:45

10. 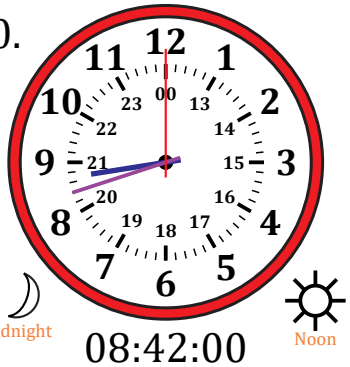

08:42:00

11. 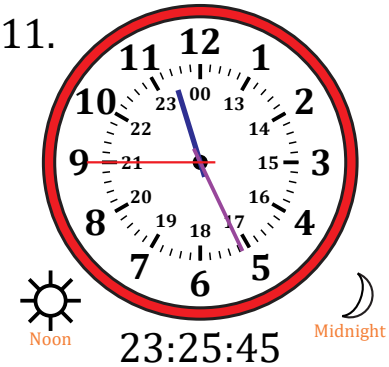

23:25:45

12. 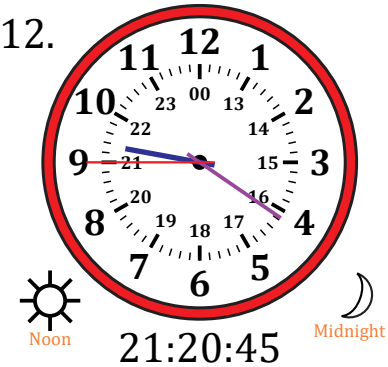

21:20:45

Reading Time on Analog Clocks (C)

Name: _____ Date: _____

Read each time and write it in the space under the clock.

1.
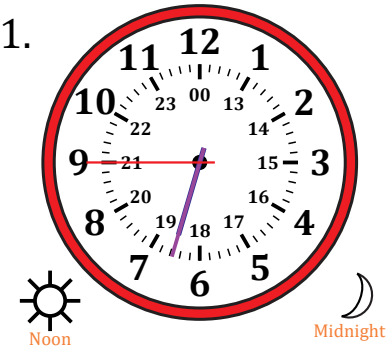

_____

2.
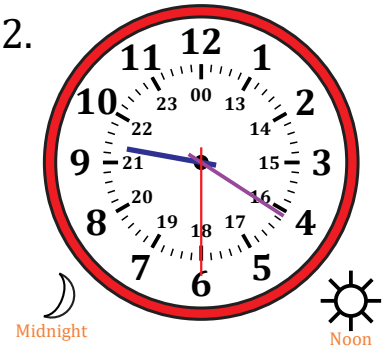

_____

3.
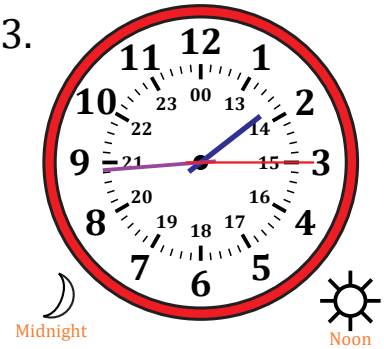

_____

4.
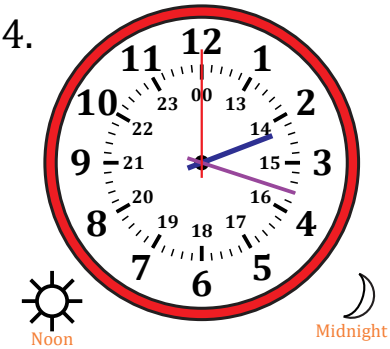

_____

5.
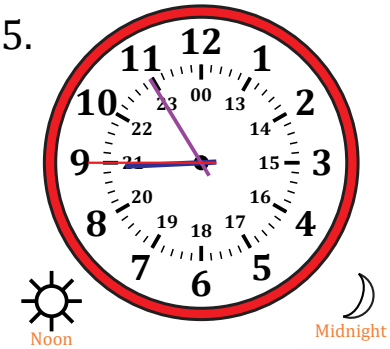

_____

6.
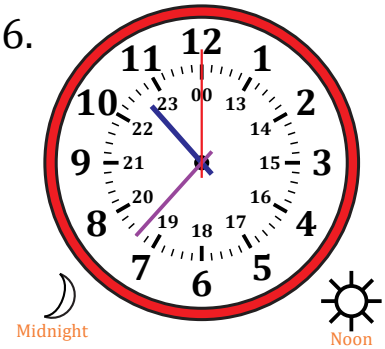

_____

7.
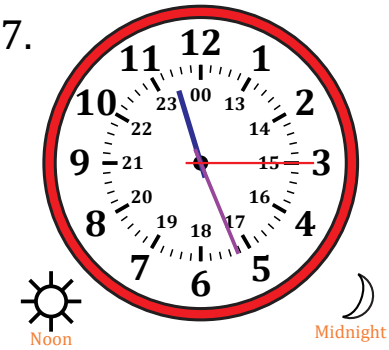

_____

8.
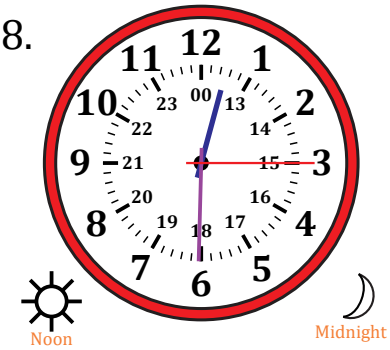

_____

9.
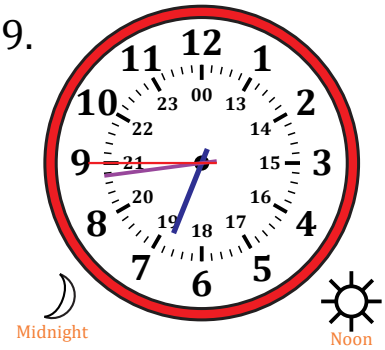

_____

10.
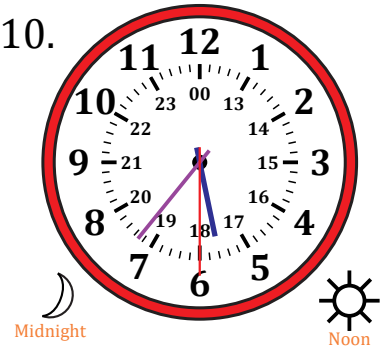

_____

11.
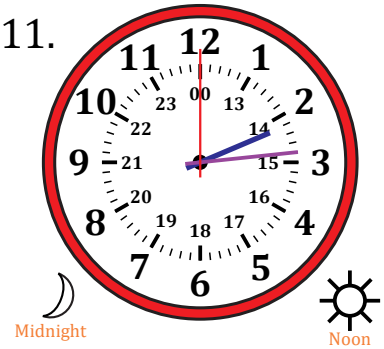

_____

12.
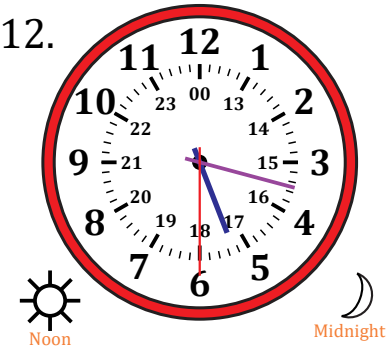

_____

Reading Time on Analog Clocks (C) Answers

Name: _____ Date: _____

Read each time and write it in the space under the clock.

1. 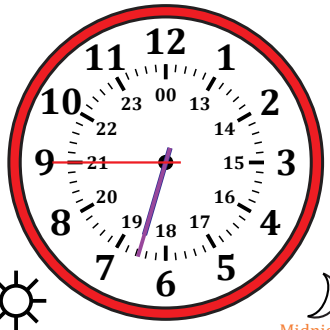

18:32:45

2. 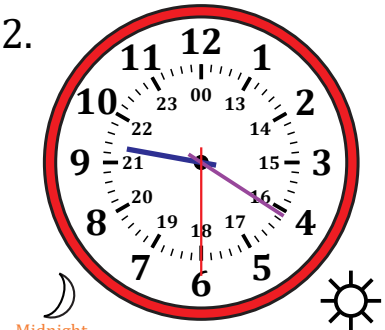

09:20:30

3. 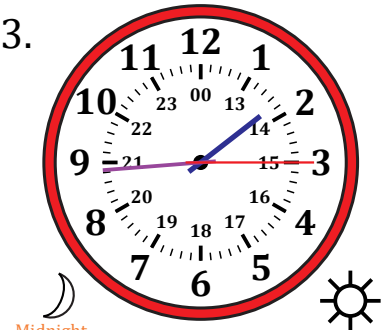

01:44:15

4. 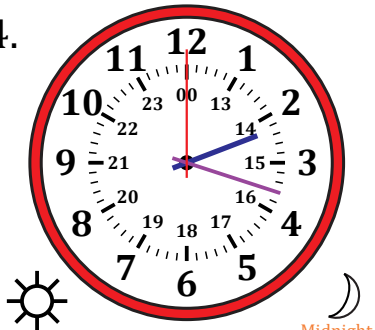

14:18:00

5. 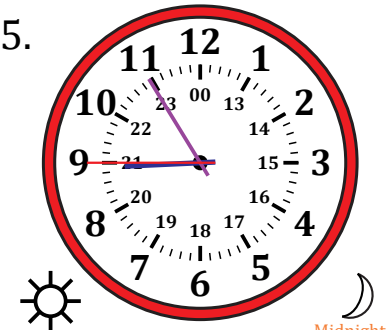

20:54:45

6. 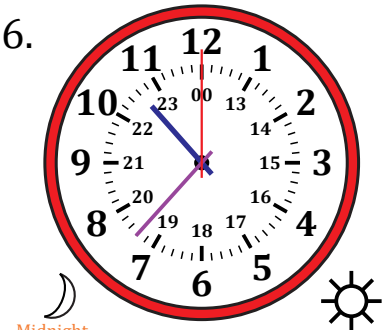

10:37:00

7. 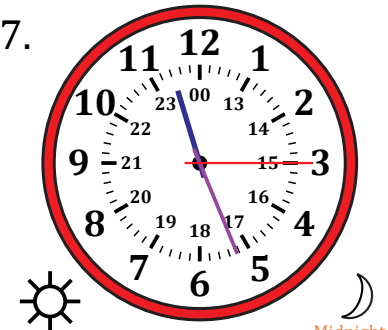

23:26:15

8. 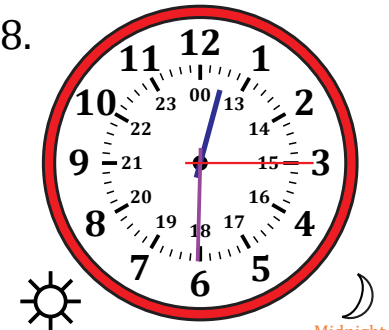

12:30:15

9. 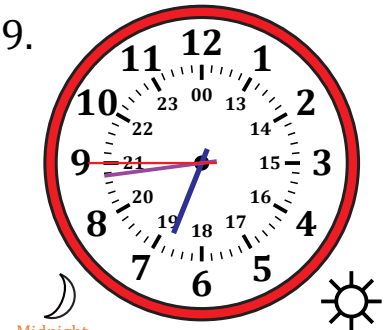

06:43:45

10. 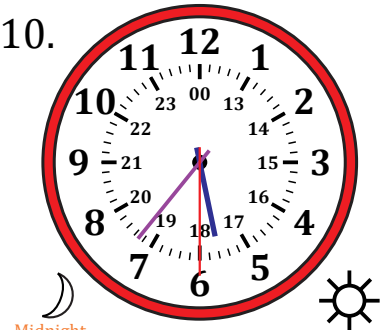

05:36:30

11. 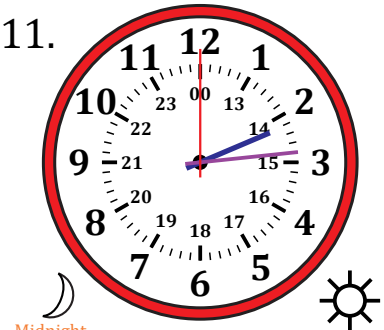

02:14:00

12. 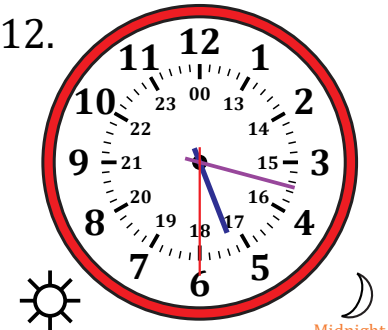

17:17:30

Reading Time on Analog Clocks (D)

Name: _____ Date: _____

Read each time and write it in the space under the clock.

1.
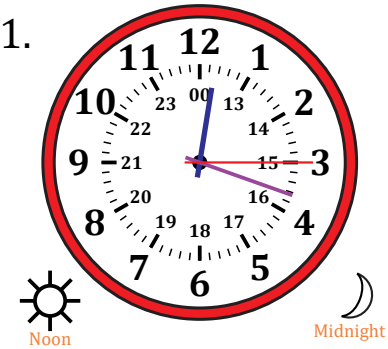

_____

2.
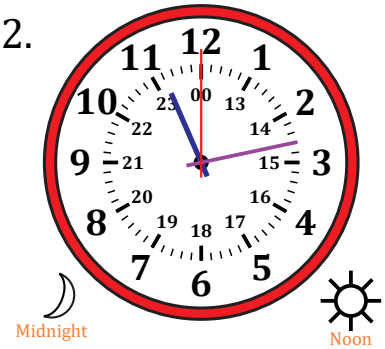

_____

3.
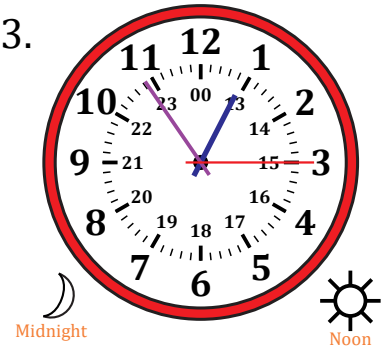

_____

4.
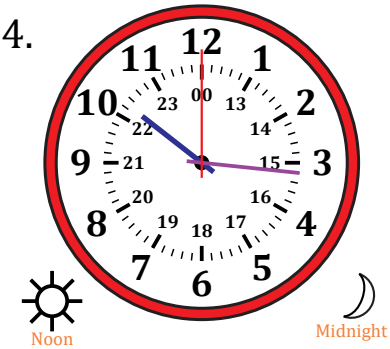

_____

5.
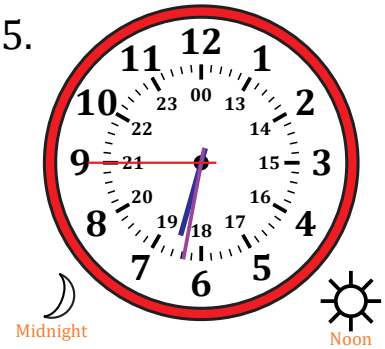

_____

6.
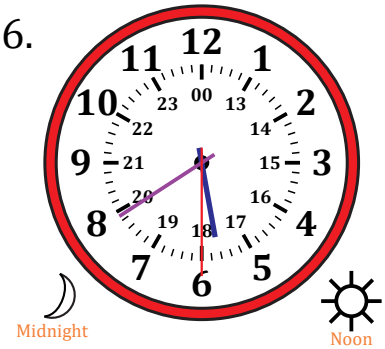

_____

7.
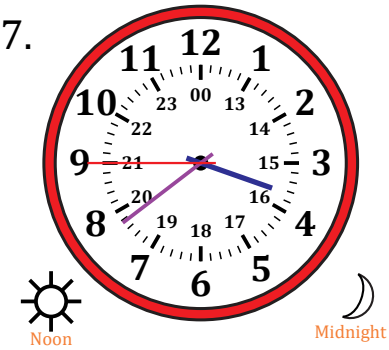

_____

8.
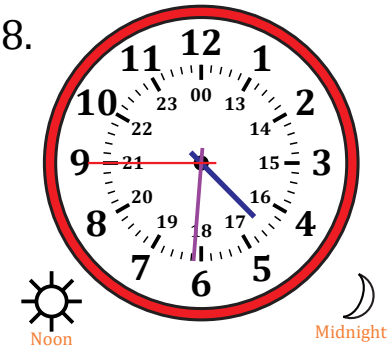

_____

9.
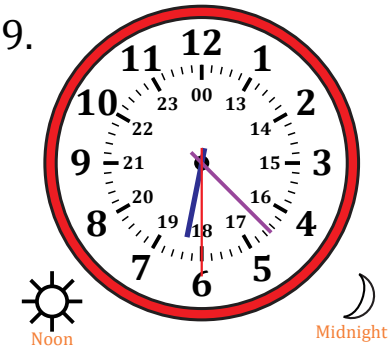

_____

10.
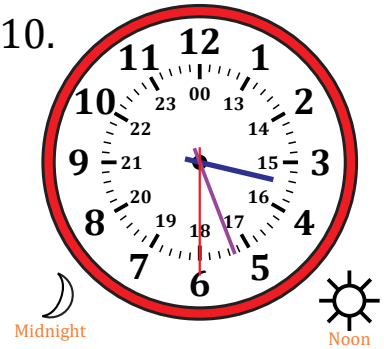

_____

11.
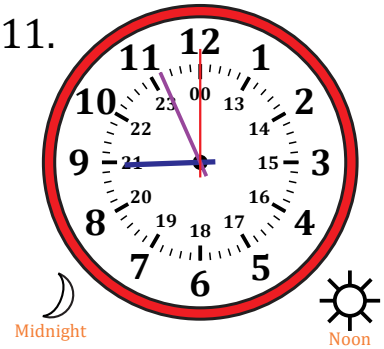

_____

12.
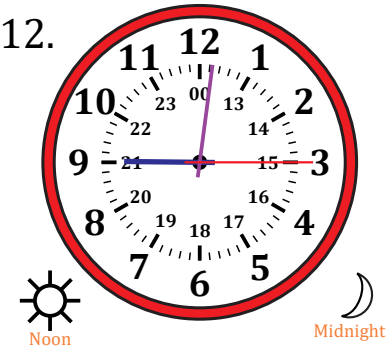

_____

Reading Time on Analog Clocks (D) Answers

Name: _____ Date: _____

Read each time and write it in the space under the clock.

1.
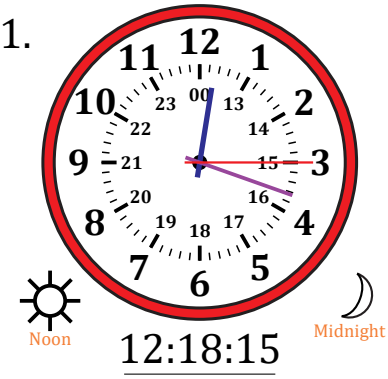

12:18:15

2.
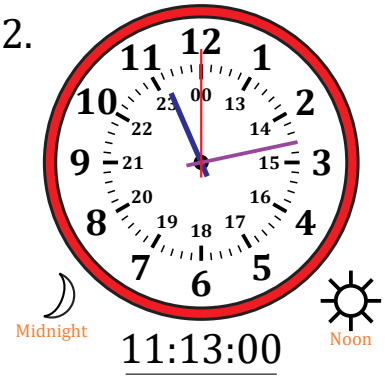

11:13:00

3.
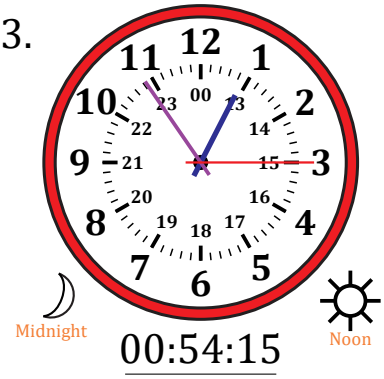

00:54:15

4.
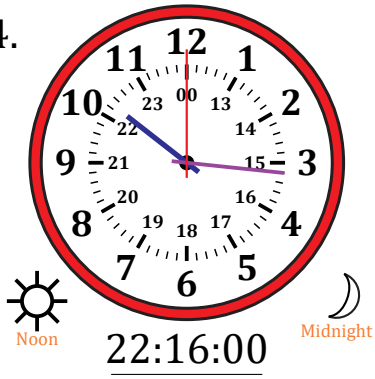

22:16:00

5.
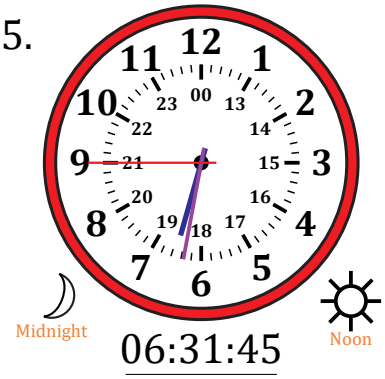

06:31:45

6.
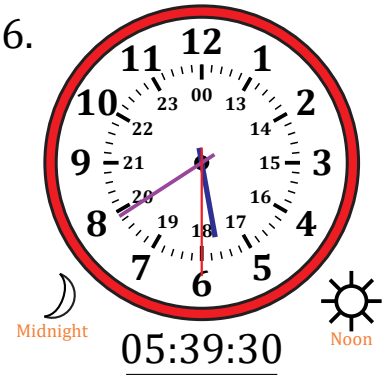

05:39:30

7.
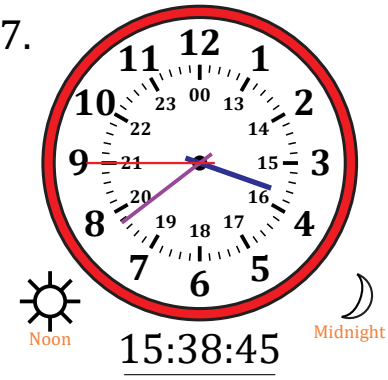

15:38:45

8.
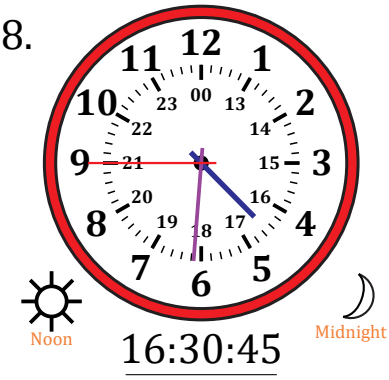

16:30:45

9.
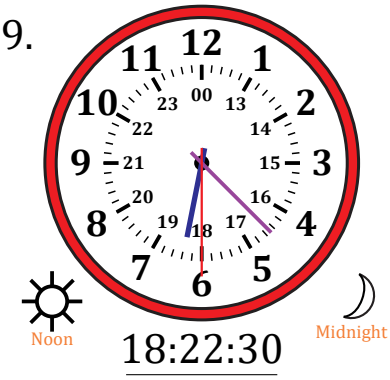

18:22:30

10.
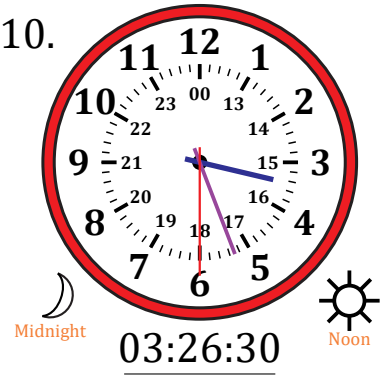

03:26:30

11.
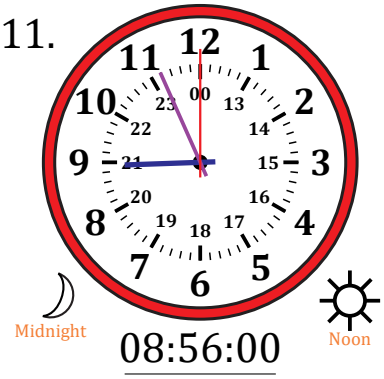

08:56:00

12.
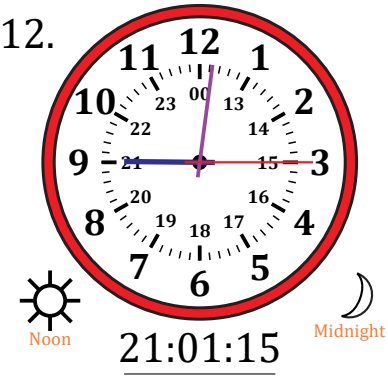

21:01:15

Reading Time on Analog Clocks (E)

Name: _____ Date: _____

Read each time and write it in the space under the clock.

1.
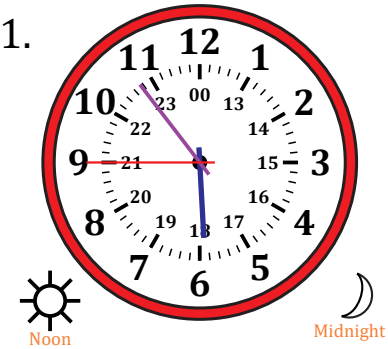

_____

2.
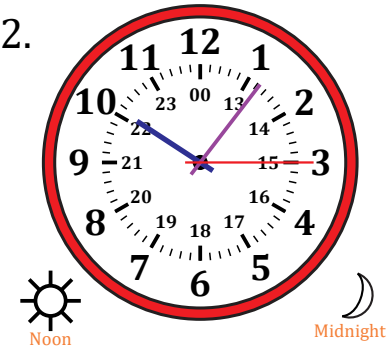

_____

3.
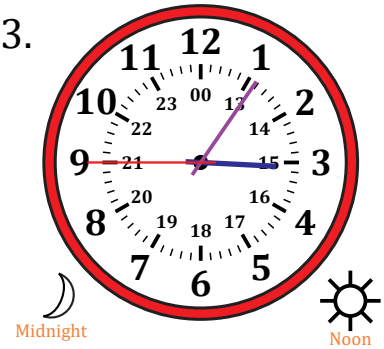

_____

4.
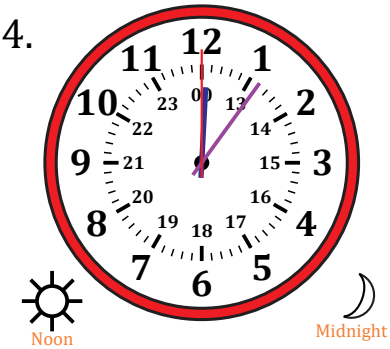

_____

5.
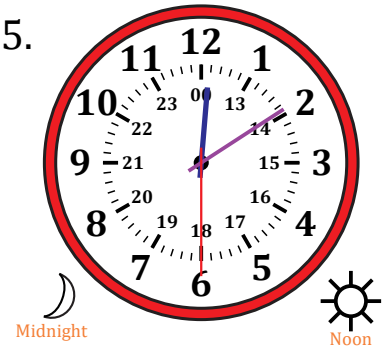

_____

6.
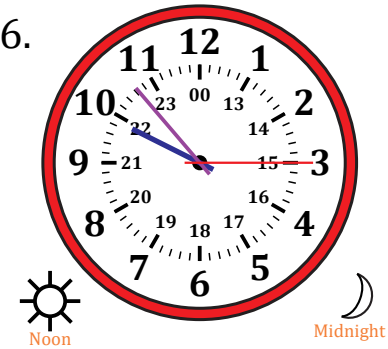

_____

7.
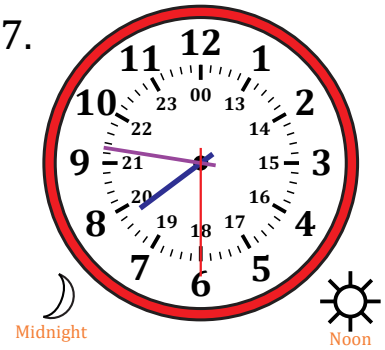

_____

8.
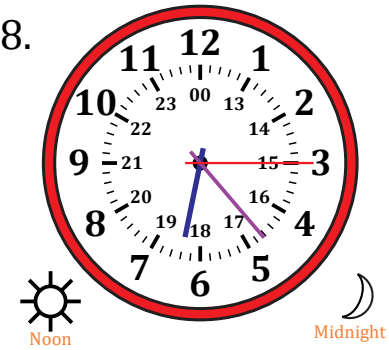

_____

9.
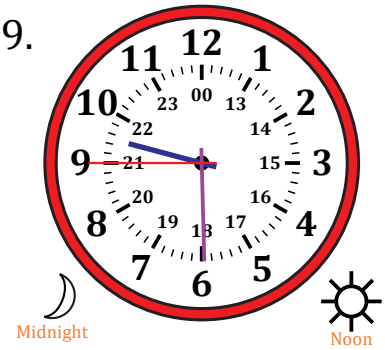

_____

10.
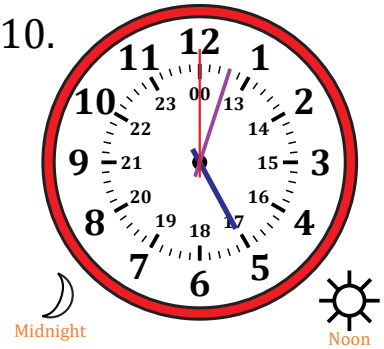

_____

11.
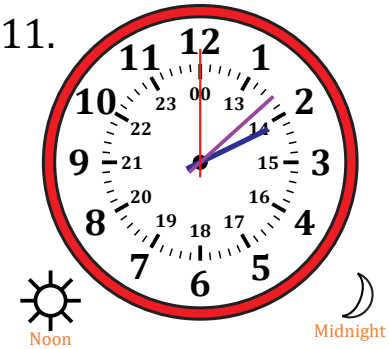

_____

12.
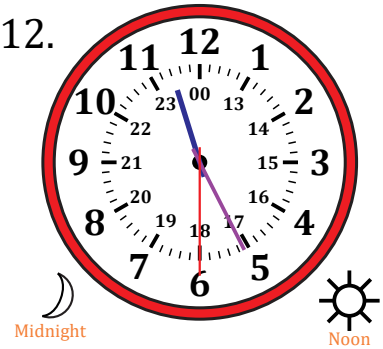

_____

Reading Time on Analog Clocks (E) Answers

Name: _____ Date: _____

Read each time and write it in the space under the clock.

1. 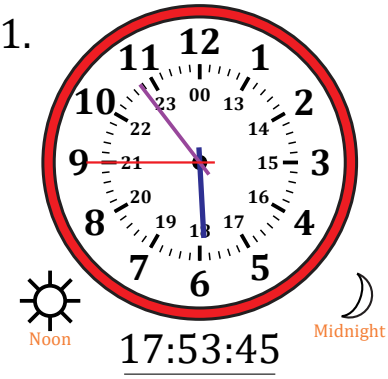

17:53:45

2. 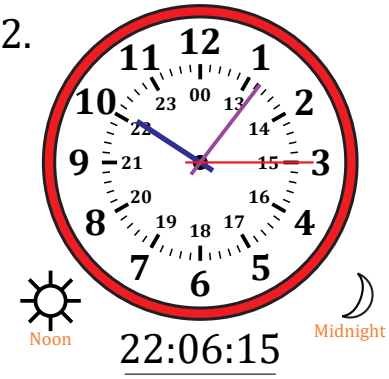

22:06:15

3. 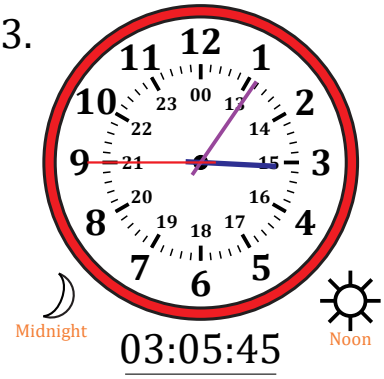

03:05:45

4. 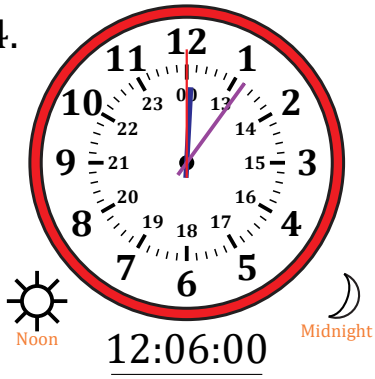

12:06:00

5. 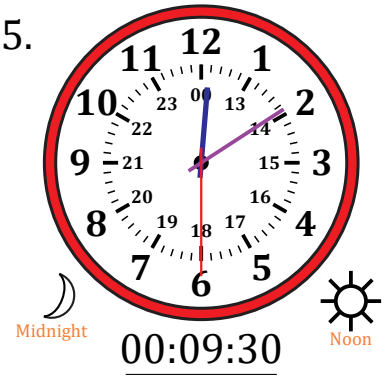

00:09:30

6. 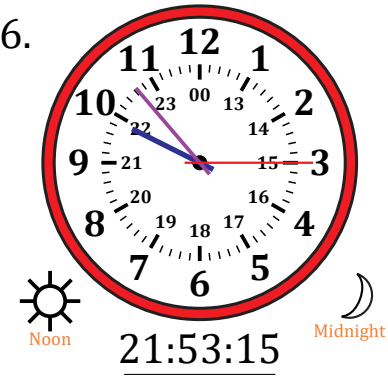

21:53:15

7. 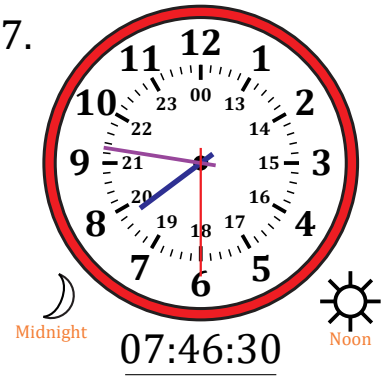

07:46:30

8. 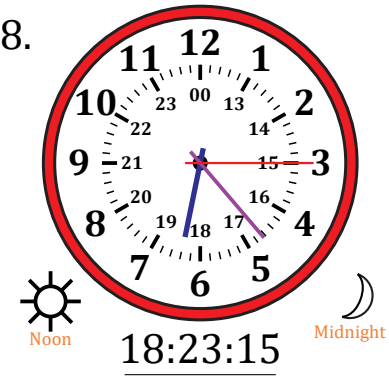

18:23:15

9. 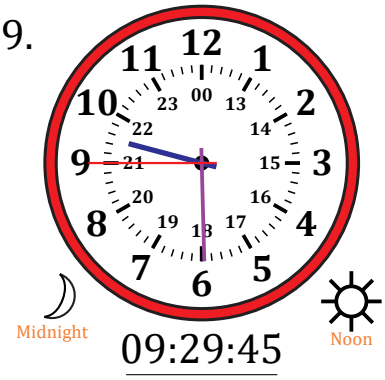

09:29:45

10. 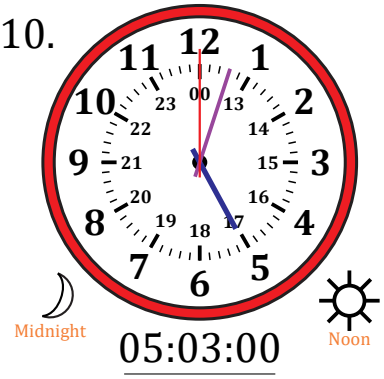

05:03:00

11. 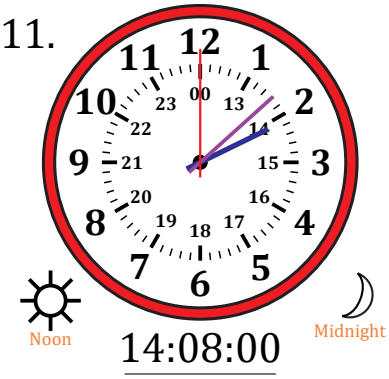

14:08:00

12. 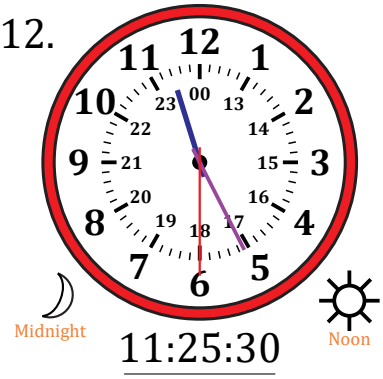

11:25:30

Reading Time on Analog Clocks (F)

Name: _____ Date: _____

Read each time and write it in the space under the clock.

1.
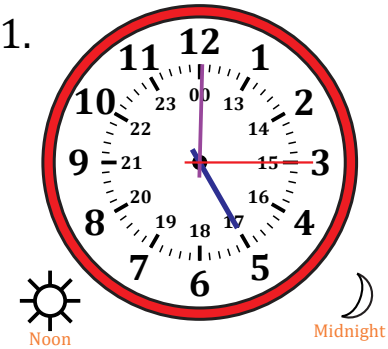

_____

2.
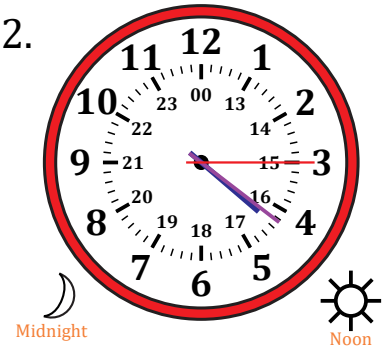

_____

3.
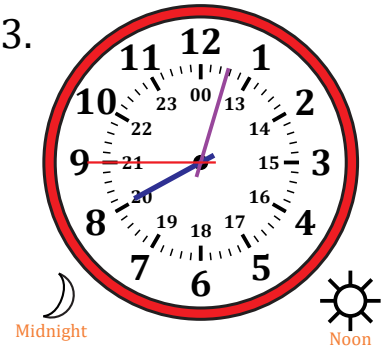

_____

4.
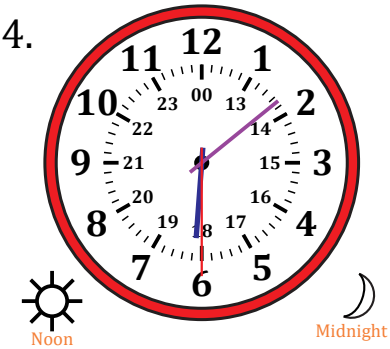

_____

5.
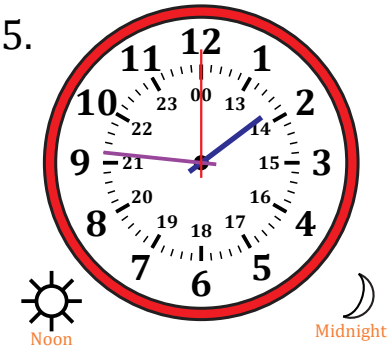

_____

6.
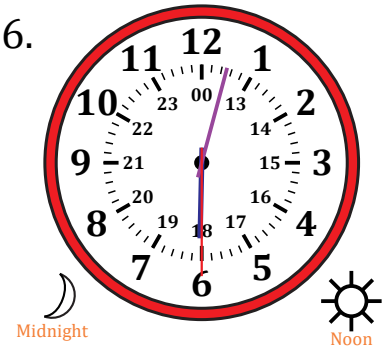

_____

7.
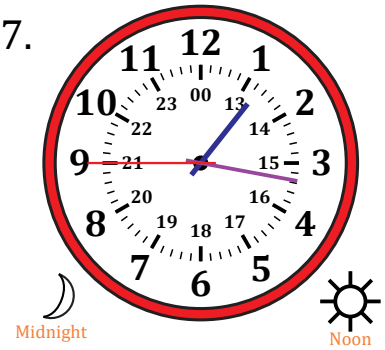

_____

8.
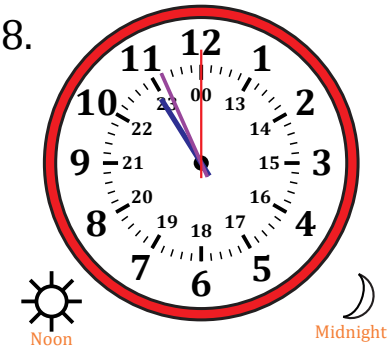

_____

9.
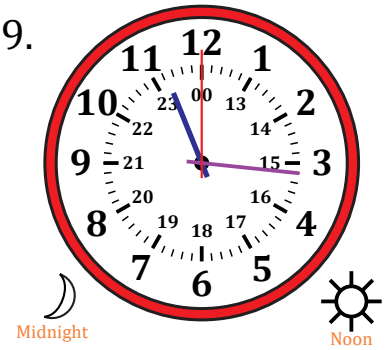

_____

10.
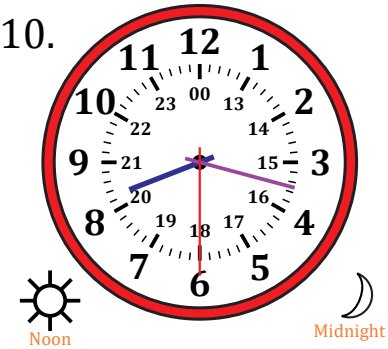

_____

11.
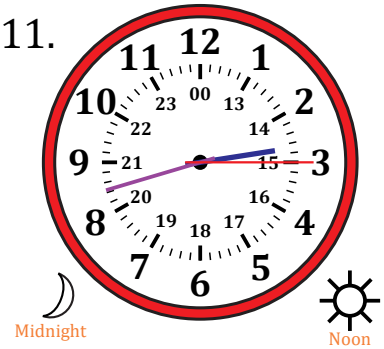

_____

12.
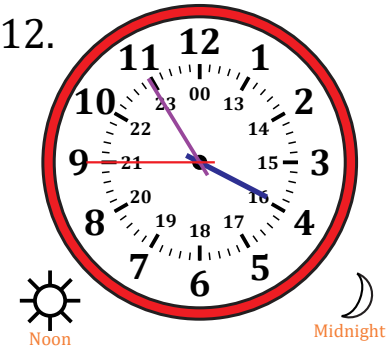

_____

Reading Time on Analog Clocks (F) Answers

Name: _____ Date: _____

Read each time and write it in the space under the clock.

1. 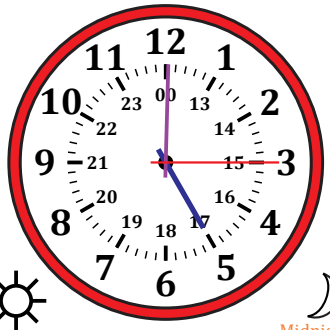

17:00:15

2. 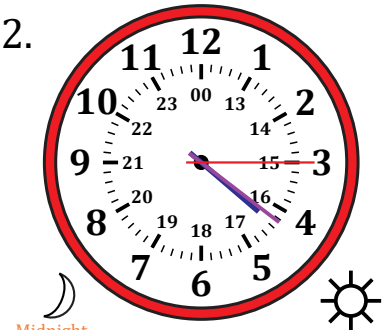

04:21:15

3. 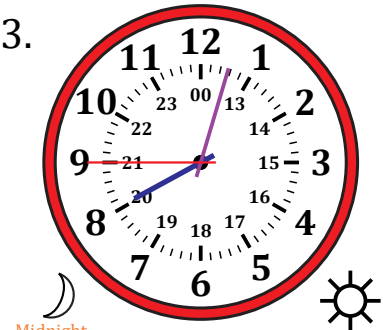

08:02:45

4. 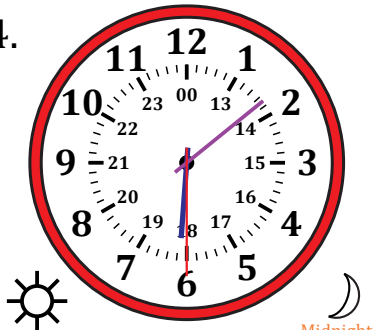

18:08:30

5. 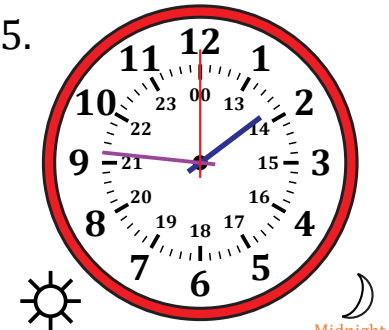

13:46:00

6. 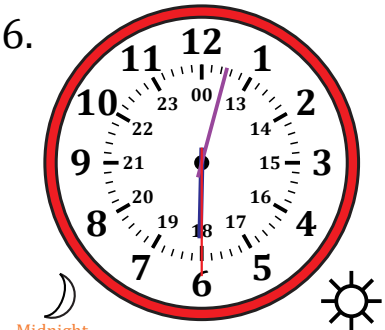

06:02:30

7. 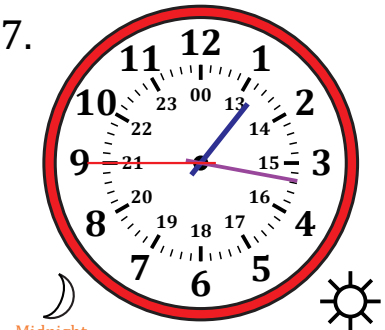

01:16:45

8. 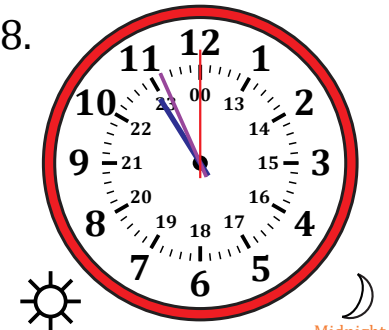

22:56:00

9. 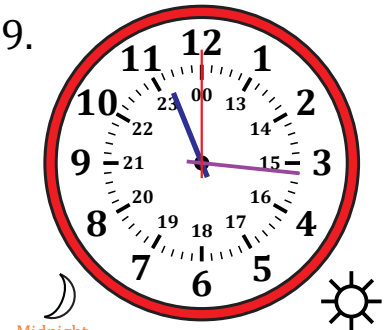

11:16:00

10. 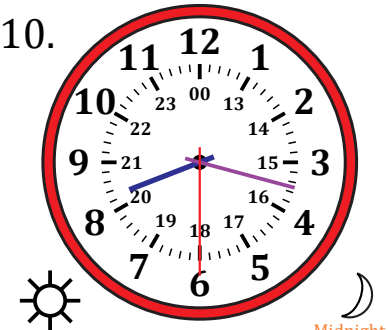

20:17:30

11. 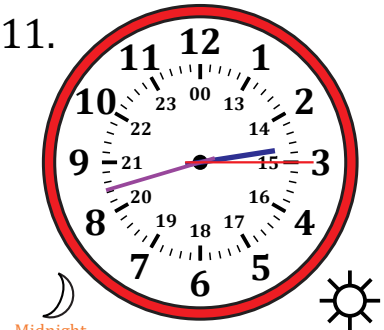

02:42:15

12. 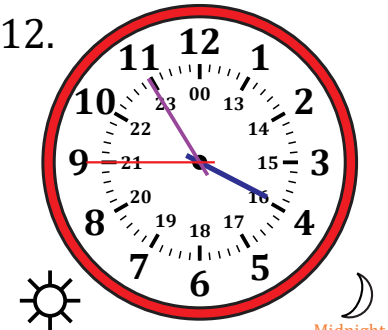

15:54:45

Reading Time on Analog Clocks (G)

Name: _____ Date: _____

Read each time and write it in the space under the clock.

1.
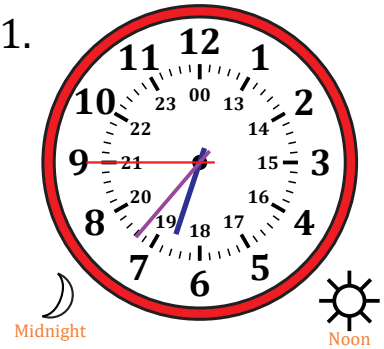

_____

2.
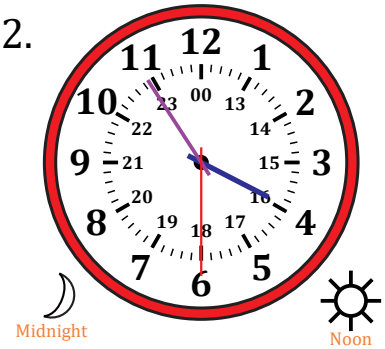

_____

3.
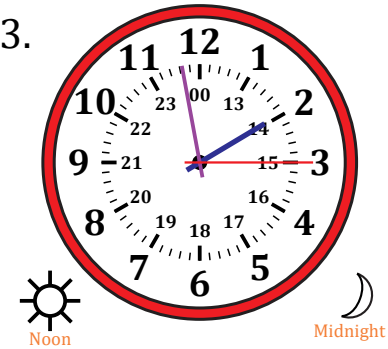

_____

4.
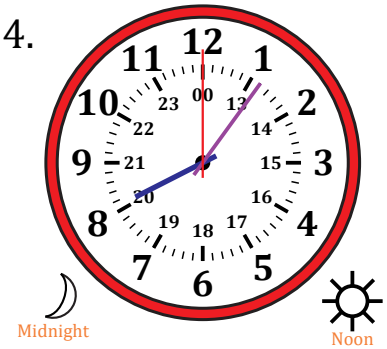

_____

5.
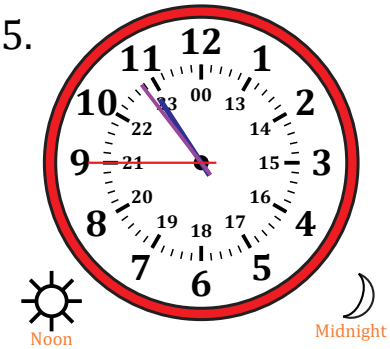

_____

6.
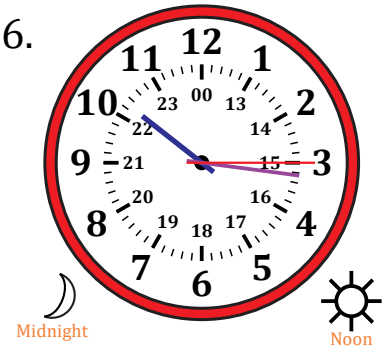

_____

7.
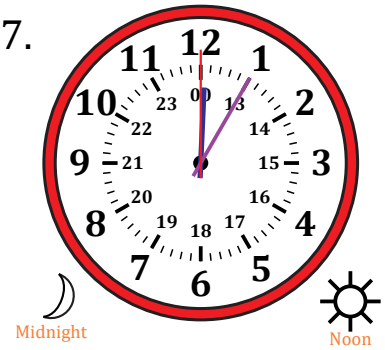

_____

8.
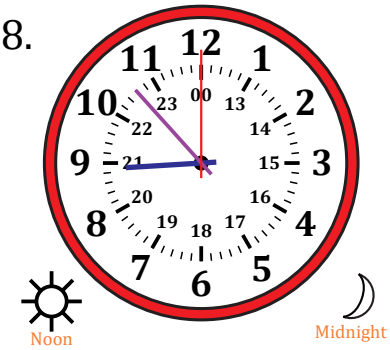

_____

9.
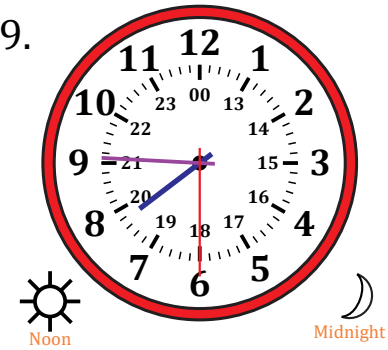

_____

10.
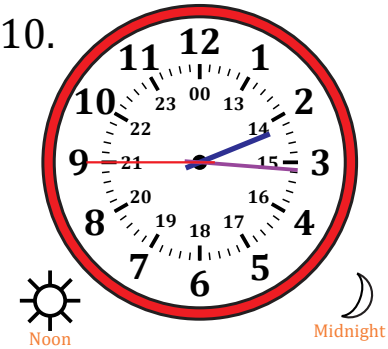

_____

11.
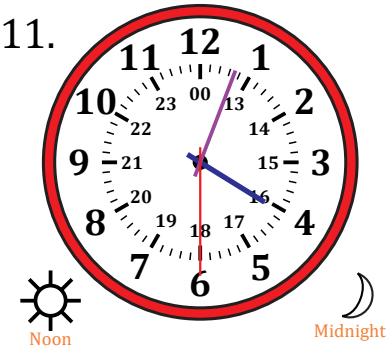

_____

12.
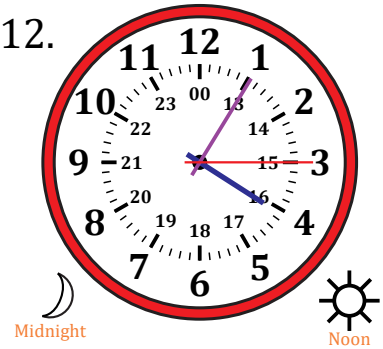

_____

Reading Time on Analog Clocks (G) Answers

Name: _____ Date: _____

Read each time and write it in the space under the clock.

1. 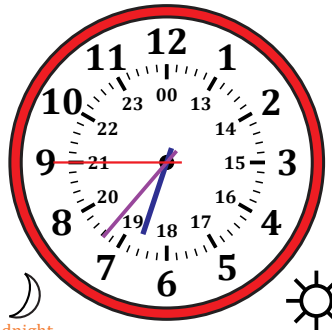

06:36:45

2. 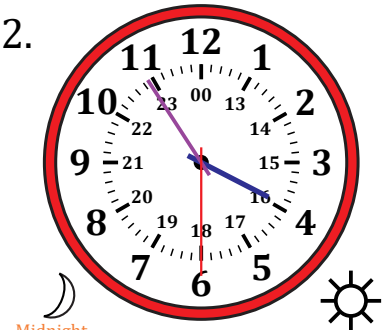

03:54:30

3. 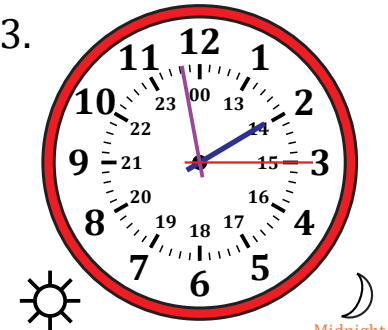

13:58:15

4. 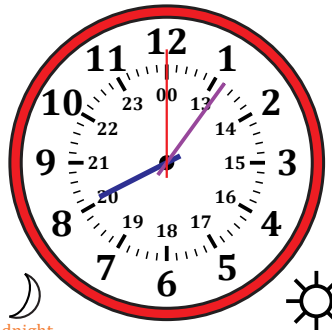

08:06:00

5. 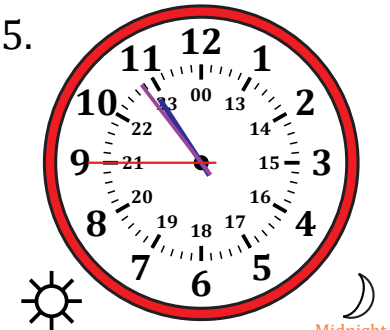

22:53:45

6. 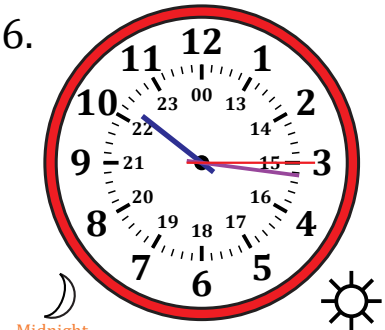

10:16:15

7. 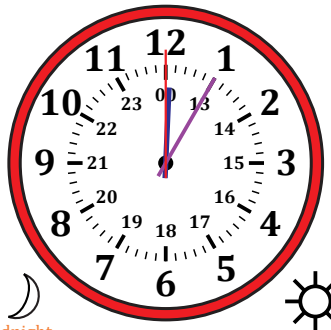

00:05:00

8. 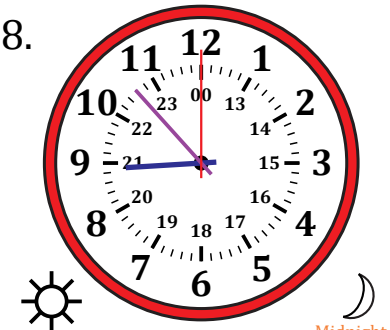

20:53:00

9. 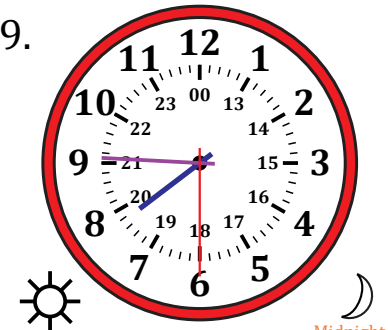

19:45:30

10. 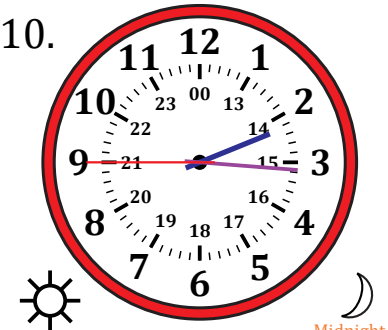

14:15:45

11. 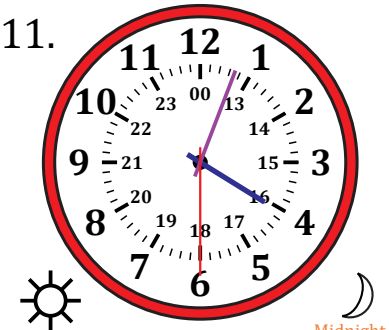

16:03:30

12. 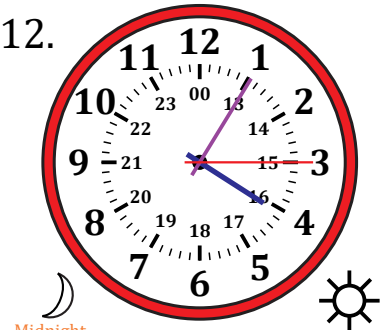

04:05:15

Reading Time on Analog Clocks (H)

Name: _____ Date: _____

Read each time and write it in the space under the clock.

1.
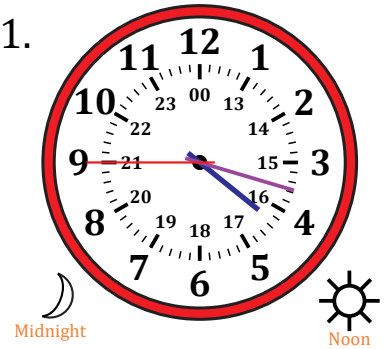

_____

2.
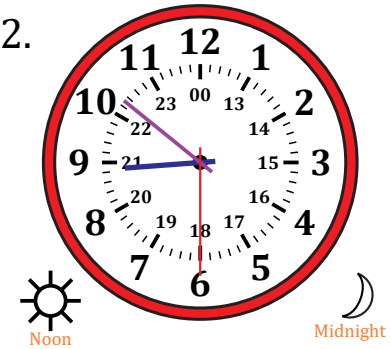

_____

3.
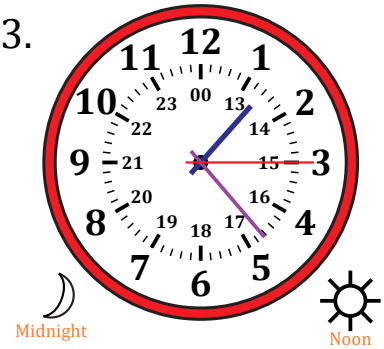

_____

4.
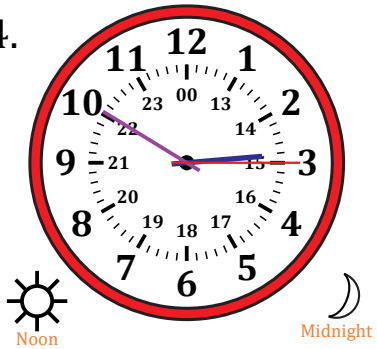

_____

5.
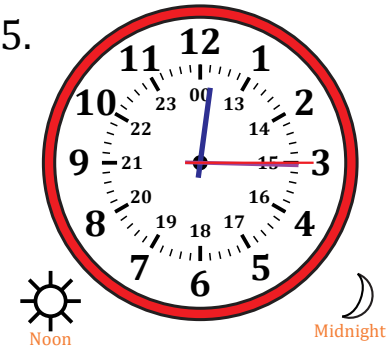

_____

6.
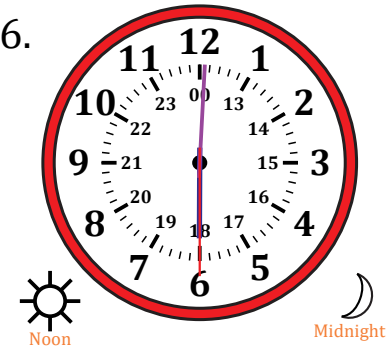

_____

7.
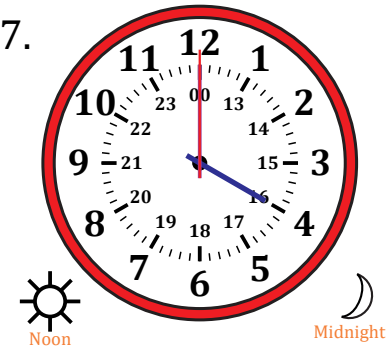

_____

8.
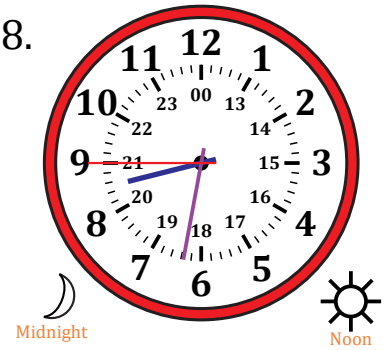

_____

9.
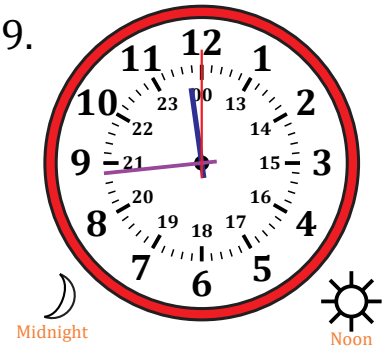

_____

10.
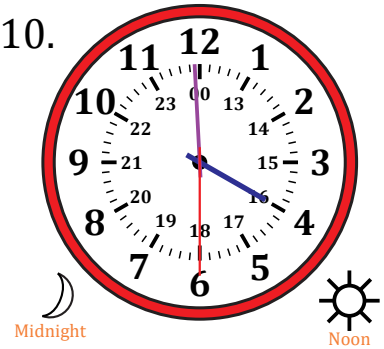

_____

11.
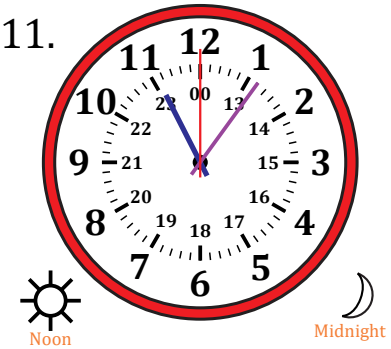

_____

12.
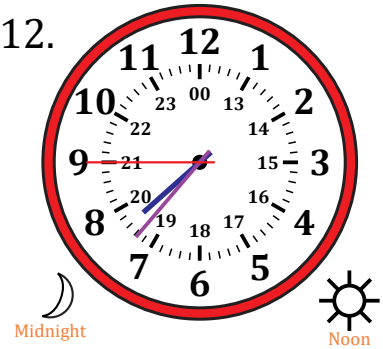

_____

Reading Time on Analog Clocks (H) Answers

Name: _____ Date: _____

Read each time and write it in the space under the clock.

1. 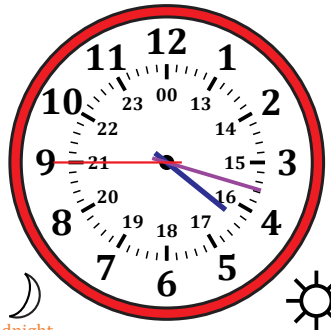

04:17:45

2. 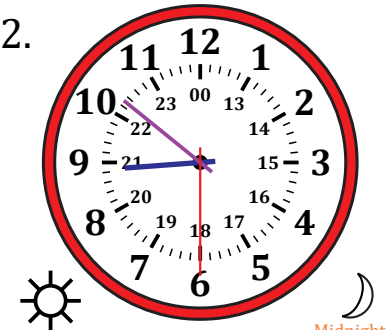

20:51:30

3. 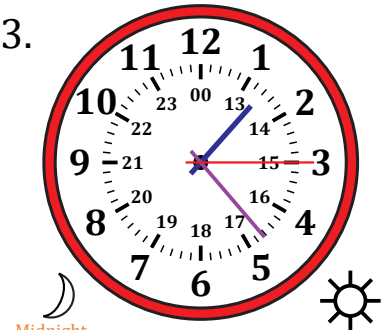

01:23:15

4. 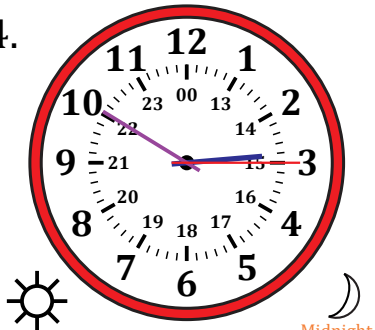

14:50:15

5. 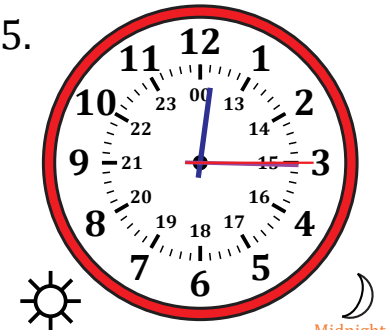

12:15:15

6. 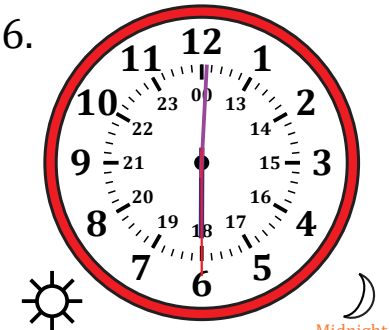

18:00:30

7. 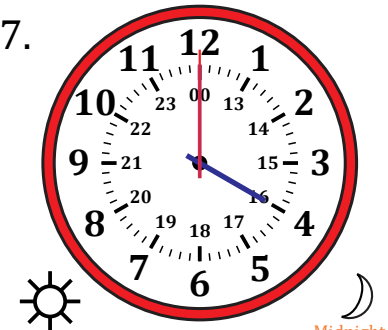

16:00:00

8. 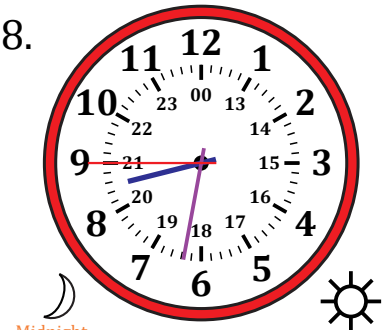

08:31:45

9. 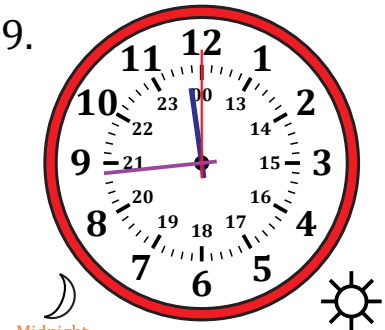

11:44:00

10. 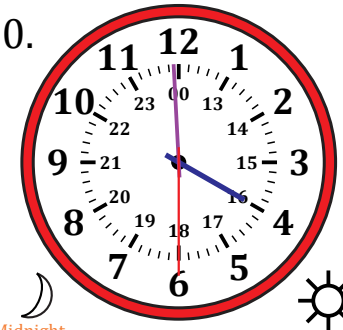

03:59:30

11. 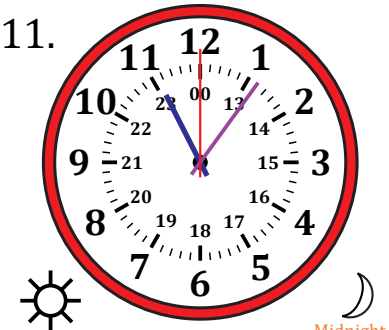

23:06:00

12. 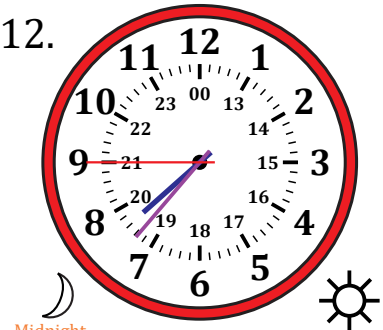

07:36:45

Reading Time on Analog Clocks (I)

Name: _____ Date: _____

Read each time and write it in the space under the clock.

1.
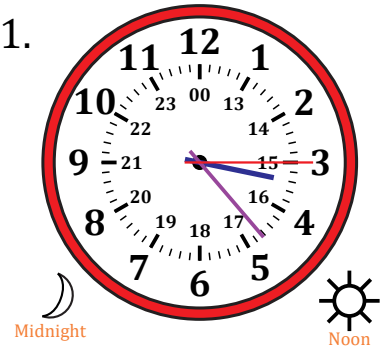

_____

2.
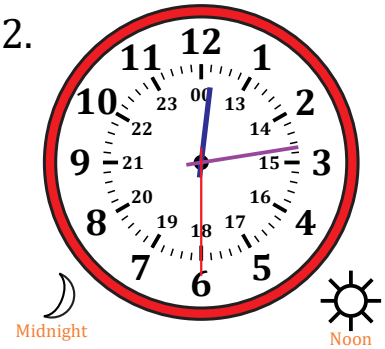

_____

3.
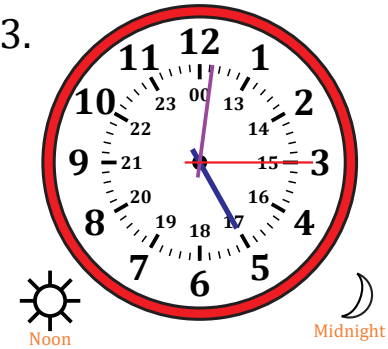

_____

4.
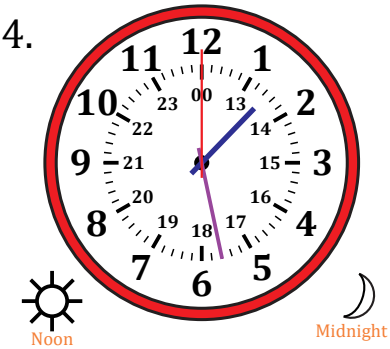

_____

5.
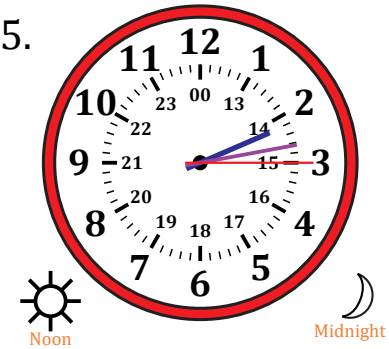

_____

6.
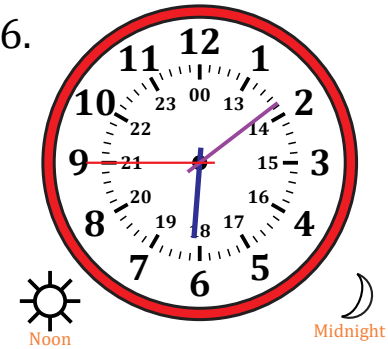

_____

7.
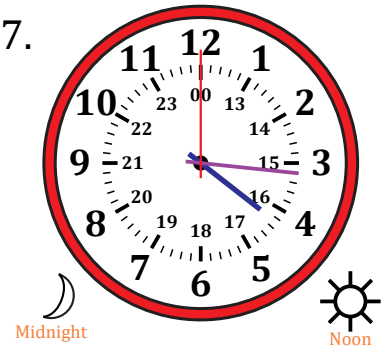

_____

8.
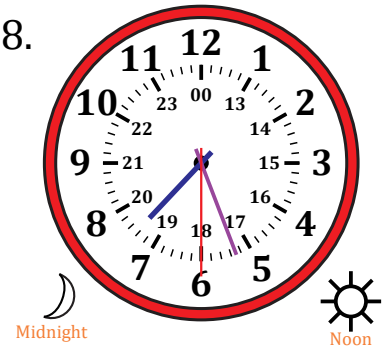

_____

9.
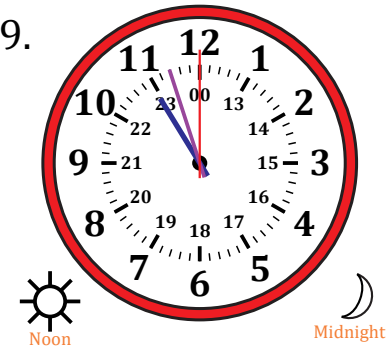

_____

10.
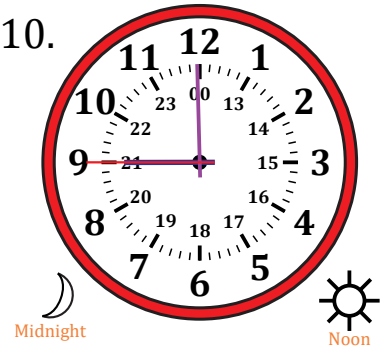

_____

11.
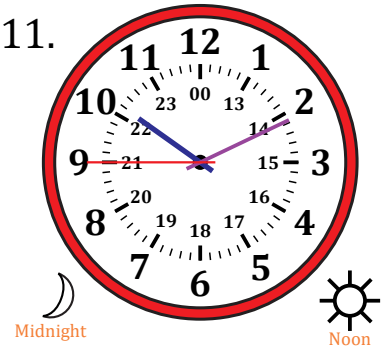

_____

12.
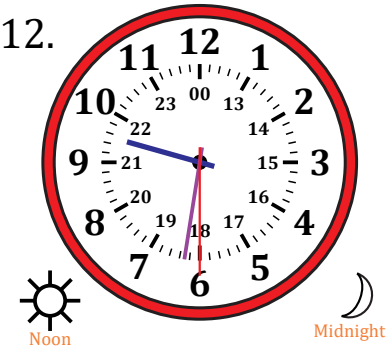

_____

Reading Time on Analog Clocks (I) Answers

Name: _____ Date: _____

Read each time and write it in the space under the clock.

1. 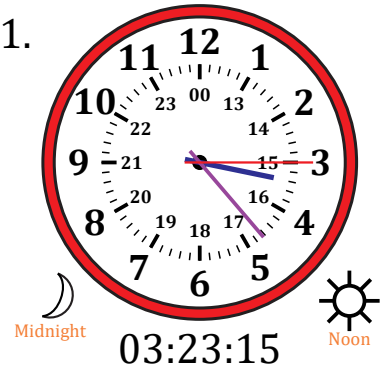

03:23:15

2. 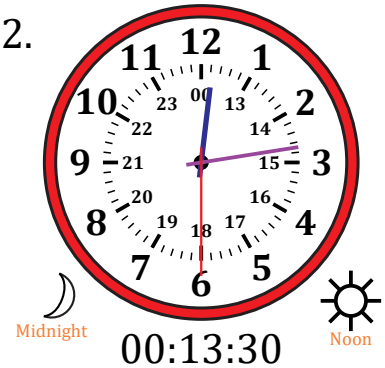

00:13:30

3. 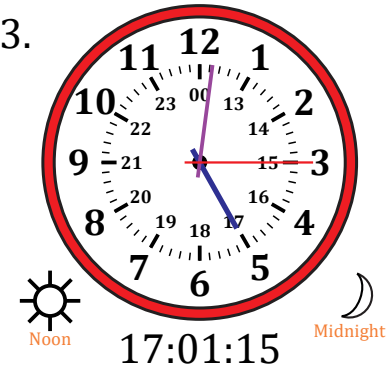

17:01:15

4. 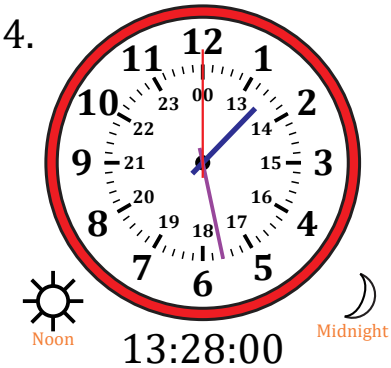

13:28:00

5. 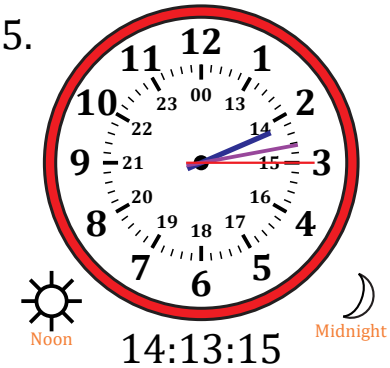

14:13:15

6. 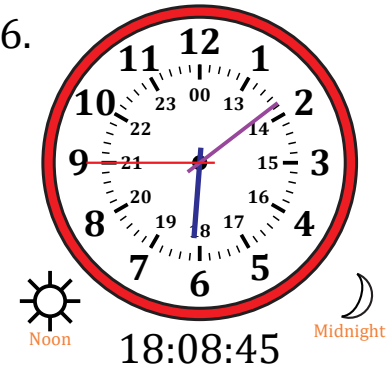

18:08:45

7. 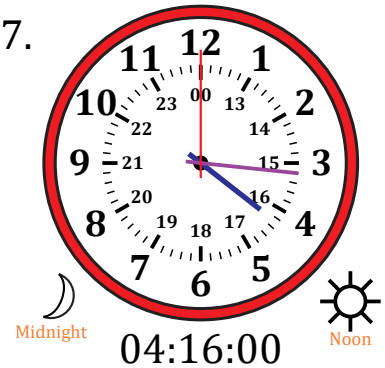

04:16:00

8. 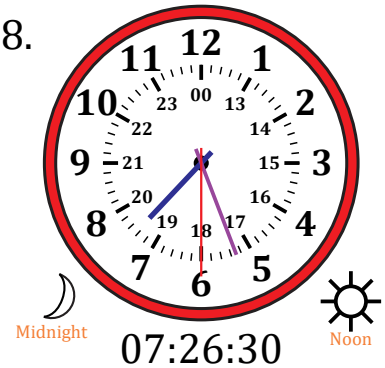

07:26:30

9. 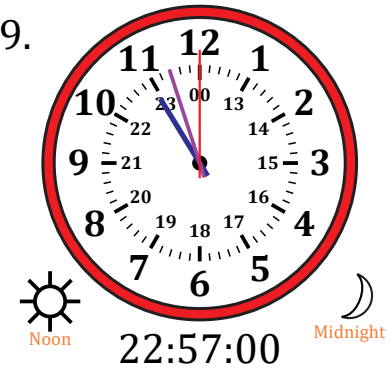

22:57:00

10. 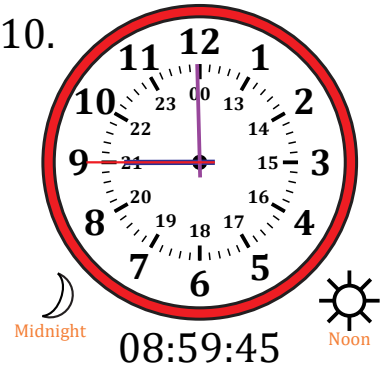

08:59:45

11. 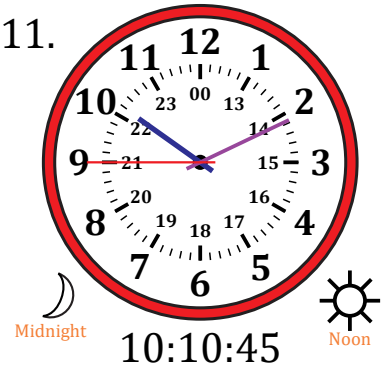

10:10:45

12. 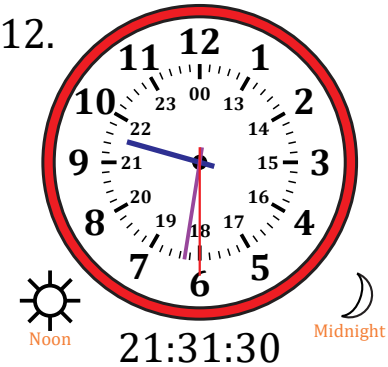

21:31:30

Reading Time on Analog Clocks (J)

Name: _____ Date: _____

Read each time and write it in the space under the clock.

1.
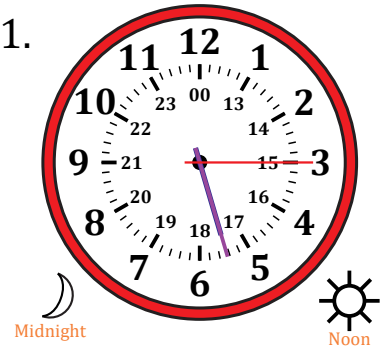

_____

2.
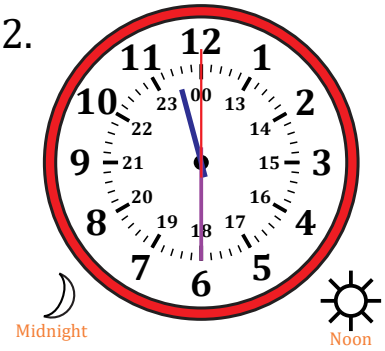

_____

3.
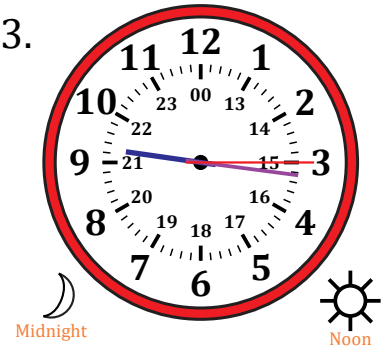

_____

4.
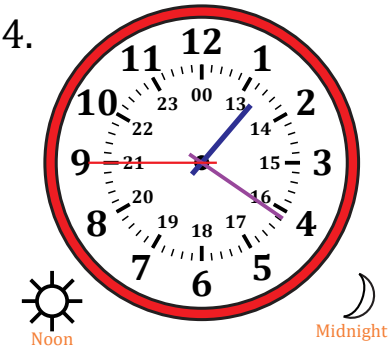

_____

5.
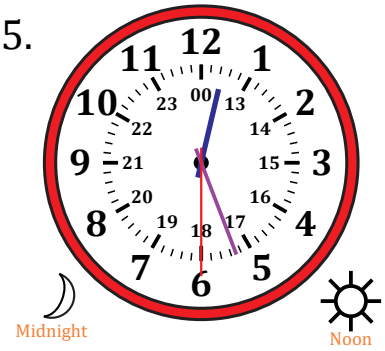

_____

6.
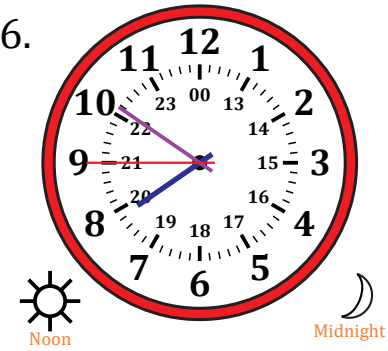

_____

7.
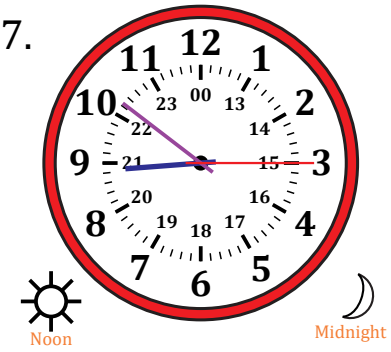

_____

8.
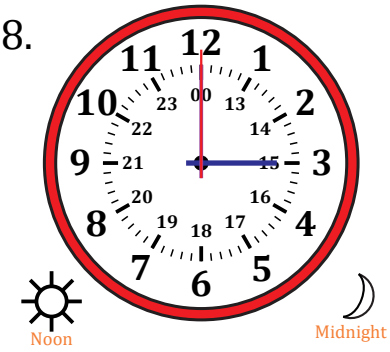

_____

9.
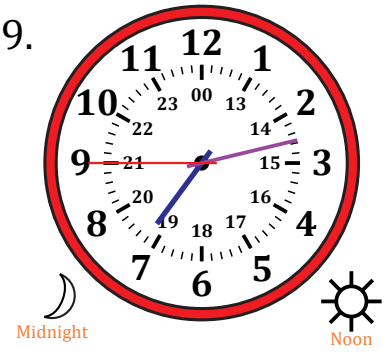

_____

10.
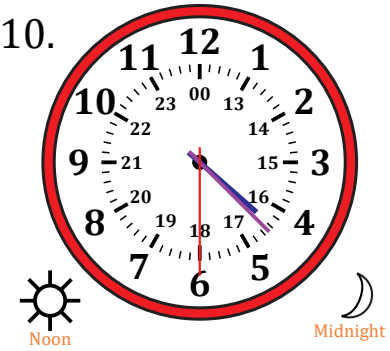

_____

11.
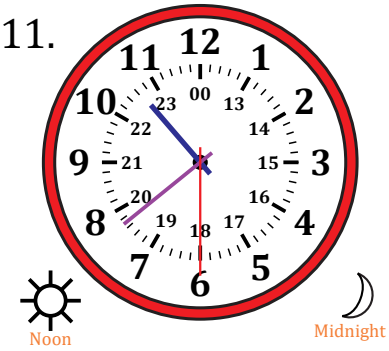

_____

12.
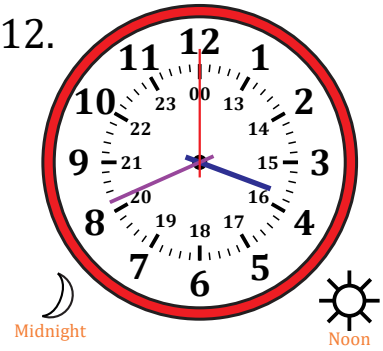

_____

Reading Time on Analog Clocks (J) Answers

Name: _____ Date: _____

Read each time and write it in the space under the clock.

1. 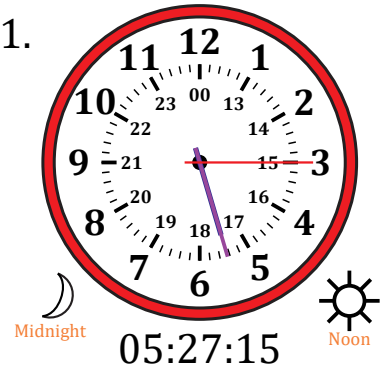

05:27:15

2. 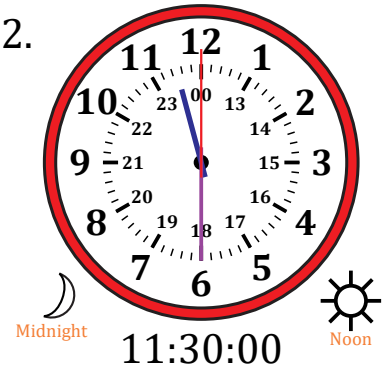

11:30:00

3. 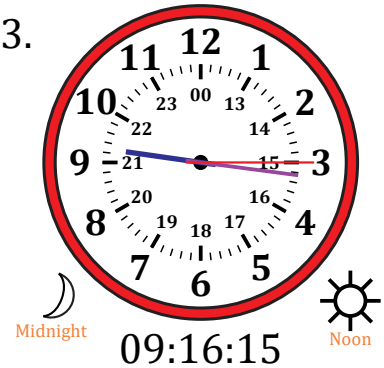

09:16:15

4. 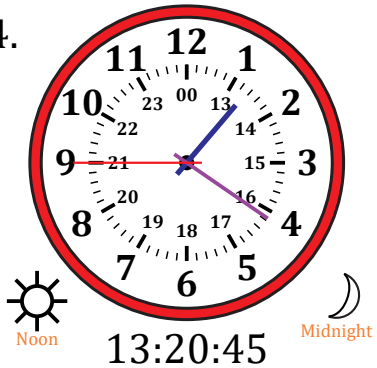

13:20:45

5. 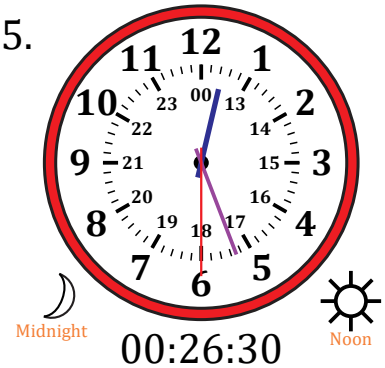

00:26:30

6. 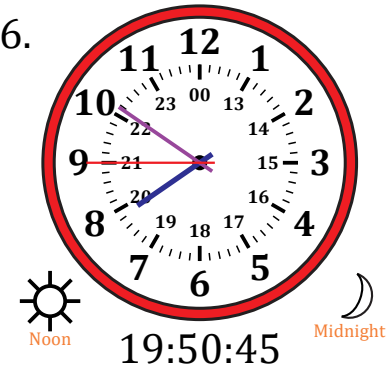

19:50:45

7. 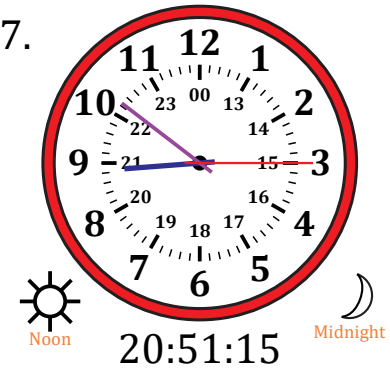

20:51:15

8. 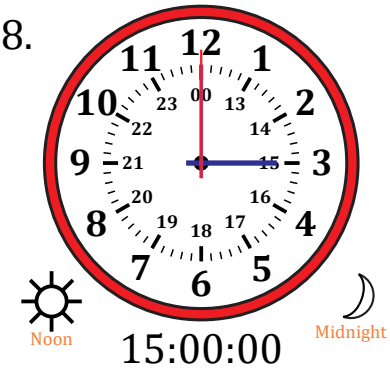

15:00:00

9. 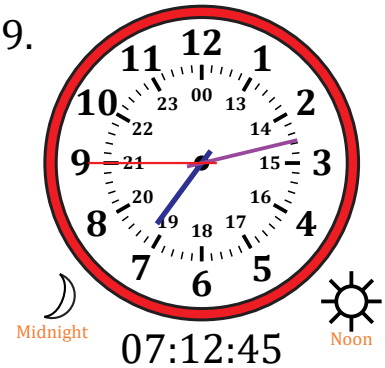

07:12:45

10. 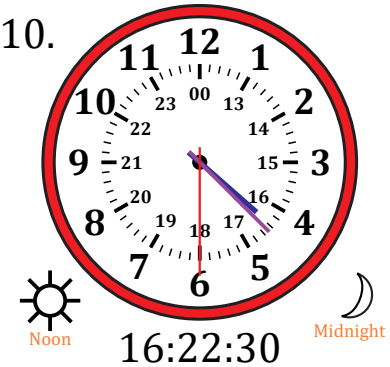

16:22:30

11. 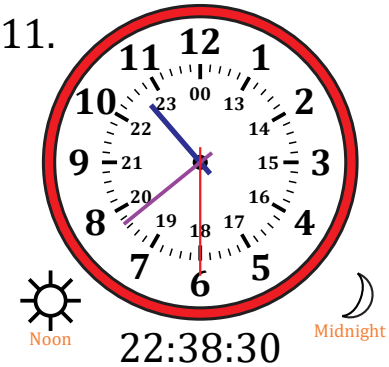

22:38:30

12. 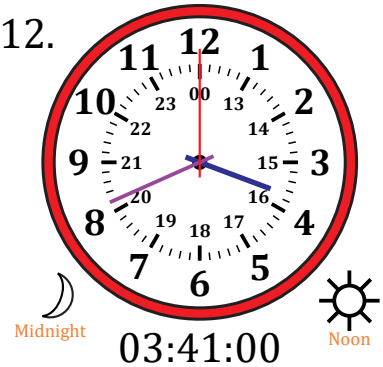

03:41:00