Reading Time on Analog Clocks (A)

Name: _____ Date: _____

Read each time and write it in the space under the clock.

1.
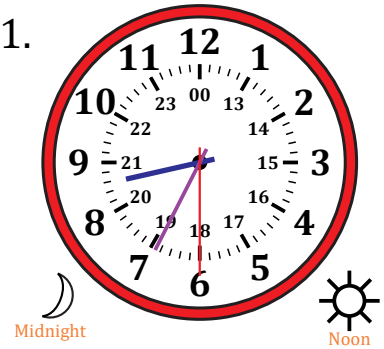

_____

2.
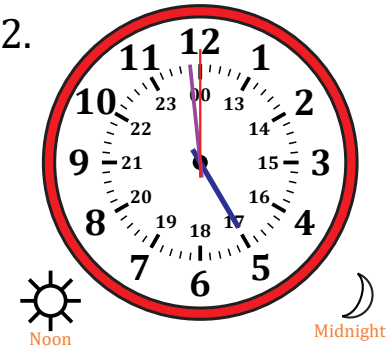

_____

3.
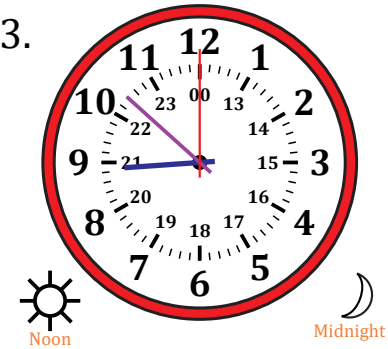

_____

4.
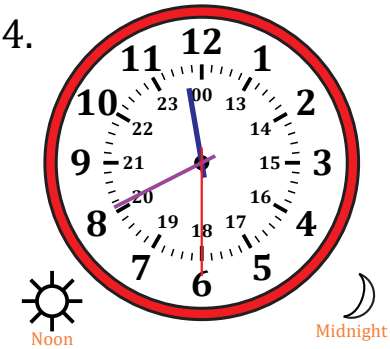

_____

5.
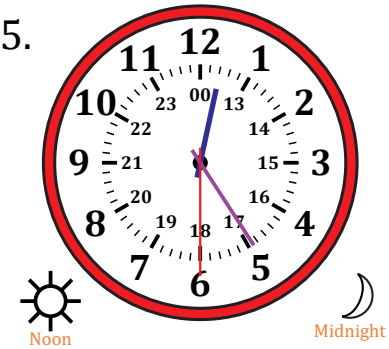

_____

6.
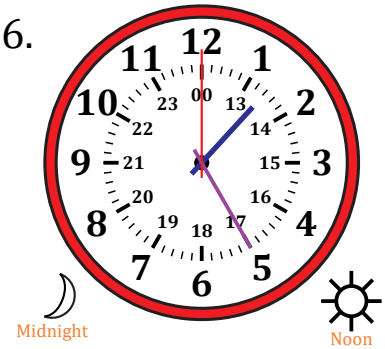

_____

7.
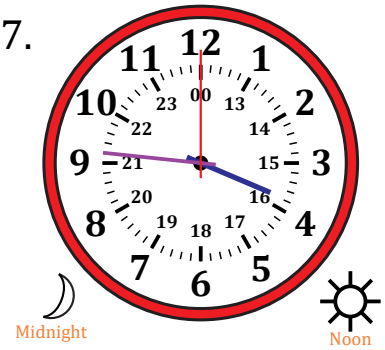

_____

8.
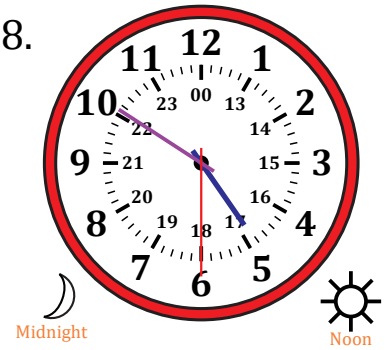

_____

9.
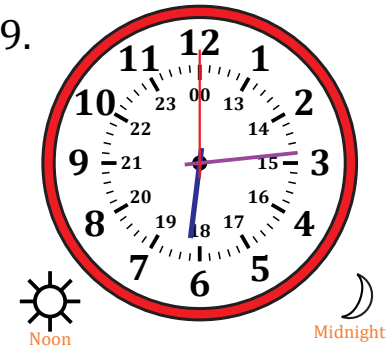

_____

10.
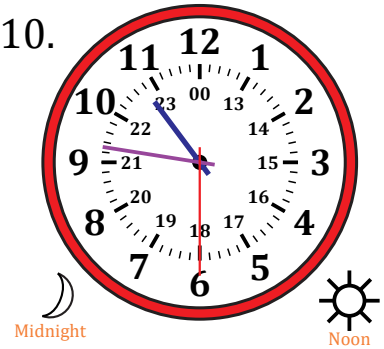

_____

11.
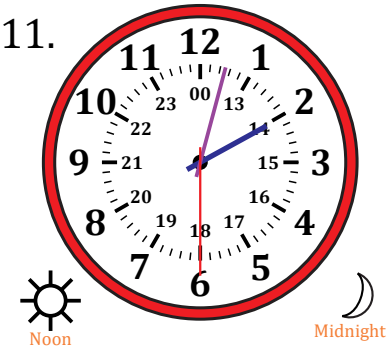

_____

12.
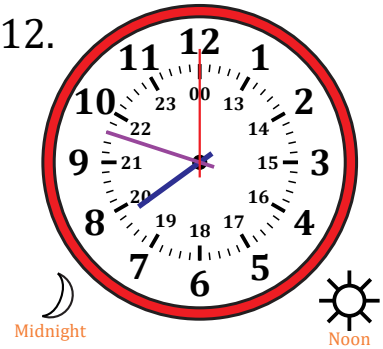

_____

Reading Time on Analog Clocks (A) Answers

Name: _____ Date: _____

Read each time and write it in the space under the clock.

1. 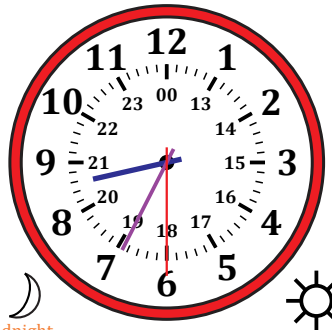

08:34:30

2. 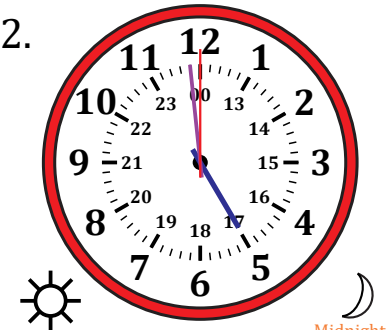

16:59:00

3. 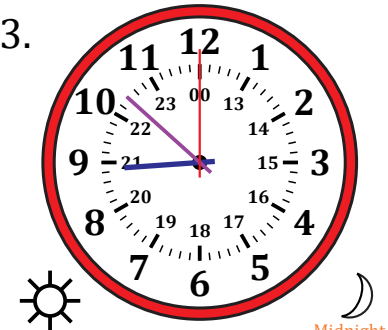

20:52:00

4. 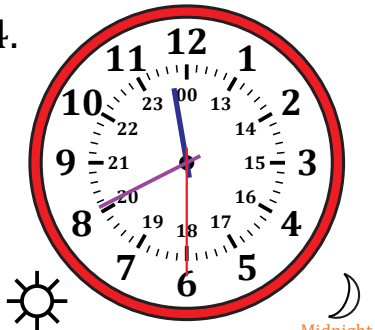

23:40:30

5. 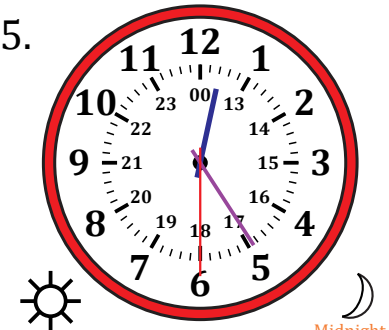

12:24:30

6. 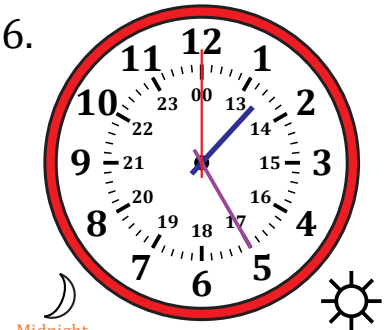

01:25:00

7. 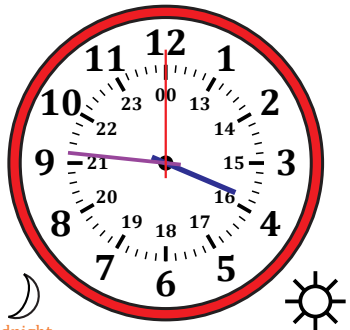

03:46:00

8. 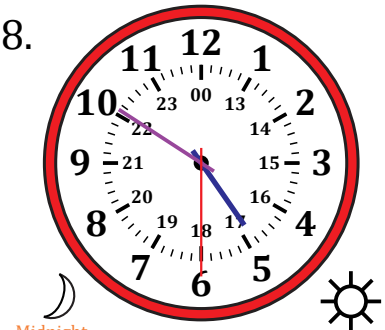

04:50:30

9. 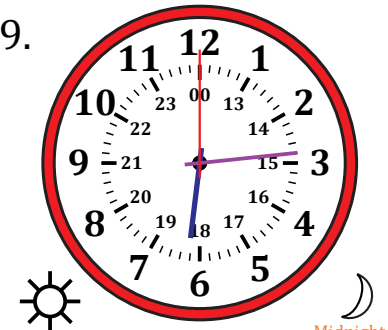

18:14:00

10. 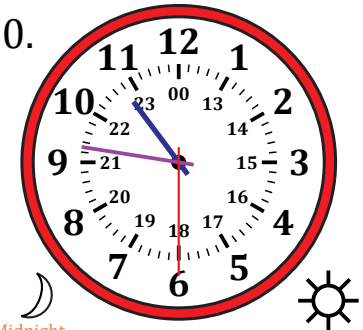

10:46:30

11. 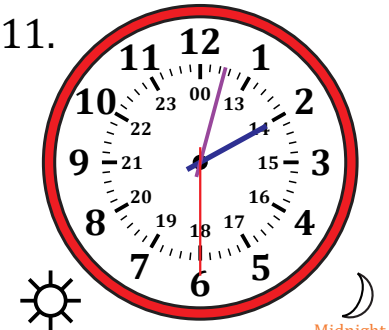

14:02:30

12. 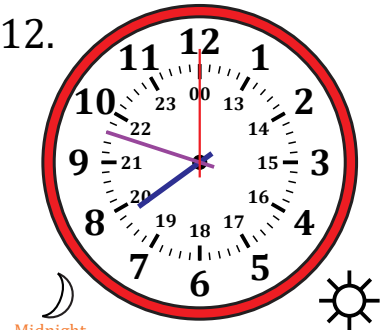

07:48:00