Reading Time on Analog Clocks (C)

Name: _____ Date: _____

Read each time and write it in the space under the clock.

1.
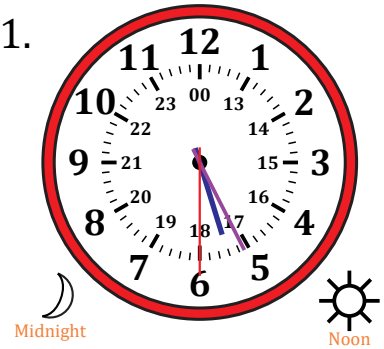

_____

2.
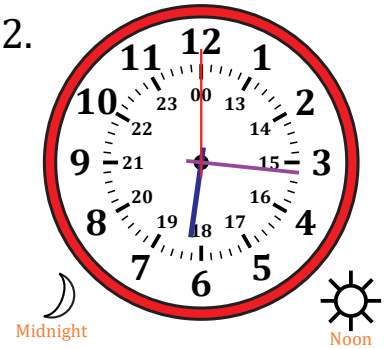

_____

3.
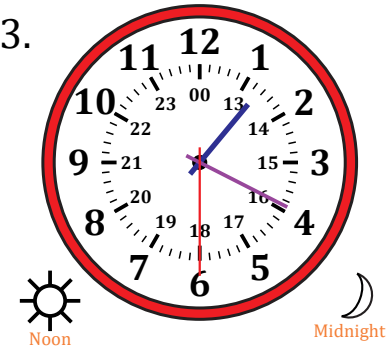

_____

4.
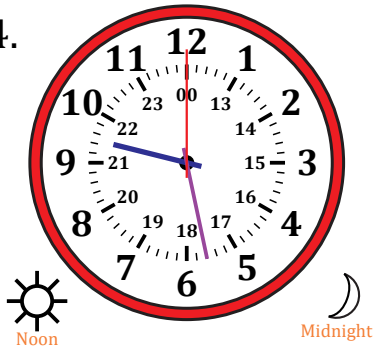

_____

5.
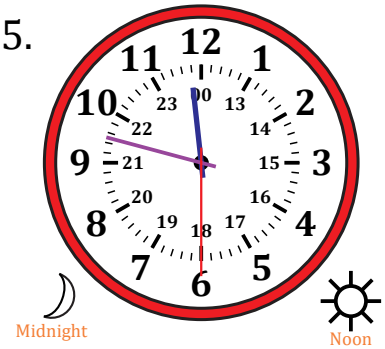

_____

6.
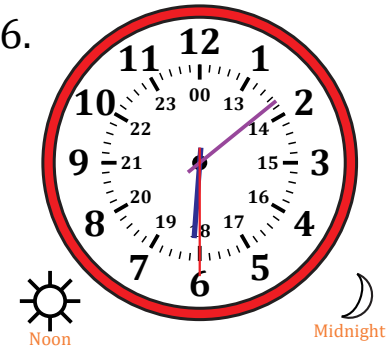

_____

7.
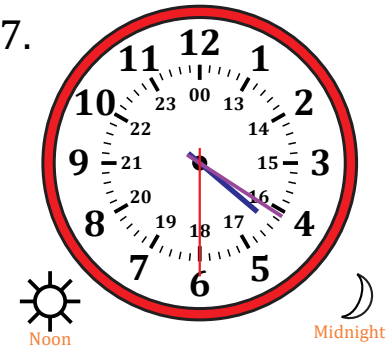

_____

8.
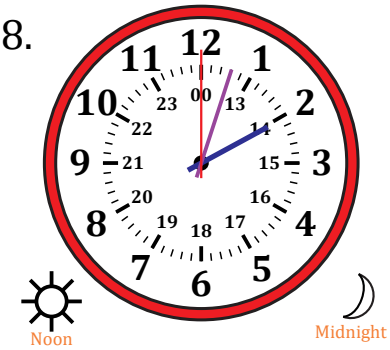

_____

9.
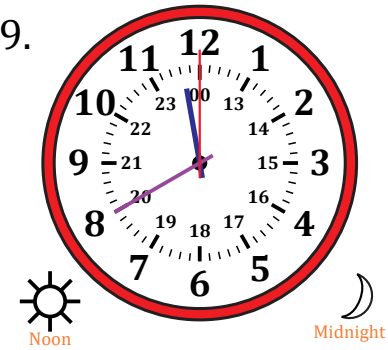

_____

10.
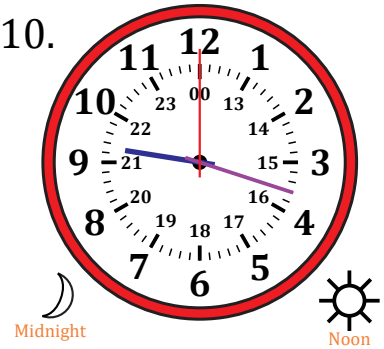

_____

11.
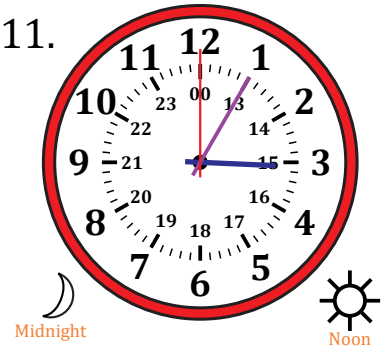

_____

12.
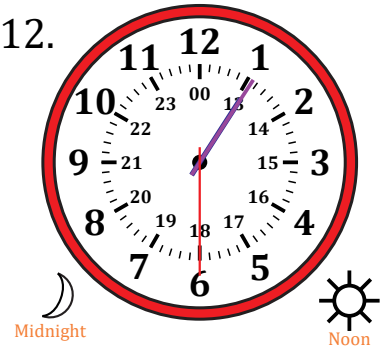

_____

Reading Time on Analog Clocks (C) Answers

Name: _____ Date: _____

Read each time and write it in the space under the clock.

1. 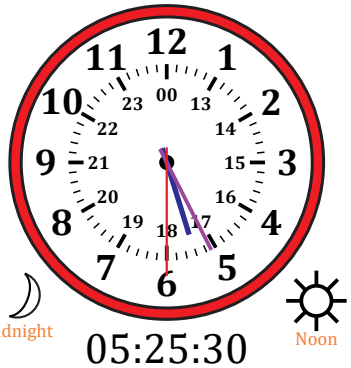

05:25:30

2. 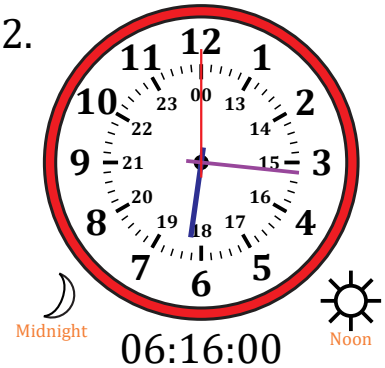

06:16:00

3. 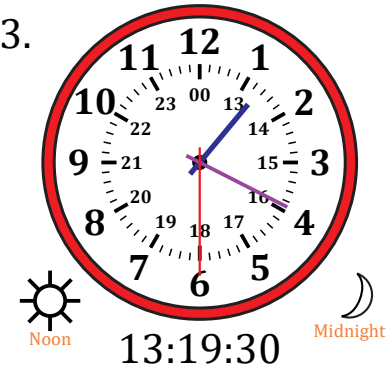

13:19:30

4. 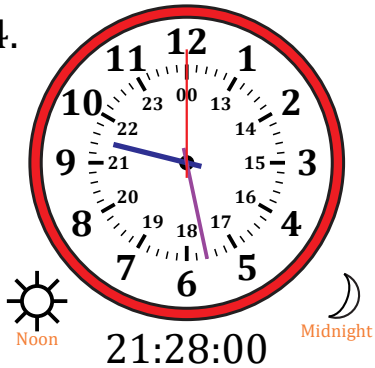

21:28:00

5. 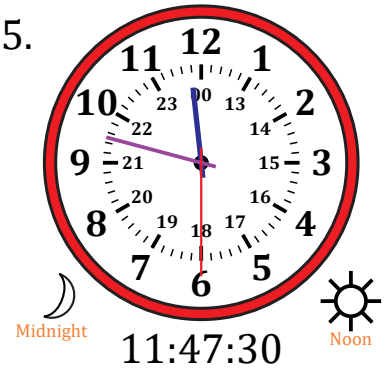

11:47:30

6. 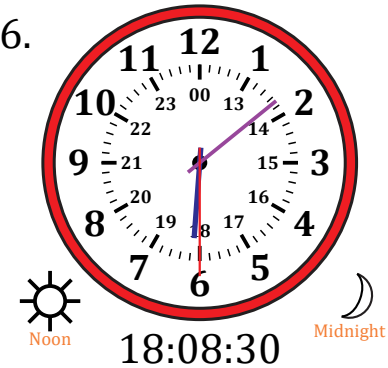

18:08:30

7. 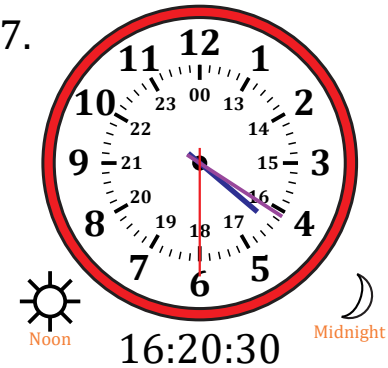

16:20:30

8. 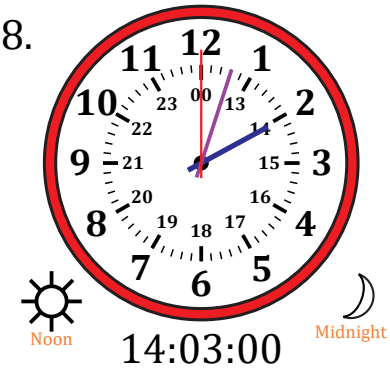

14:03:00

9. 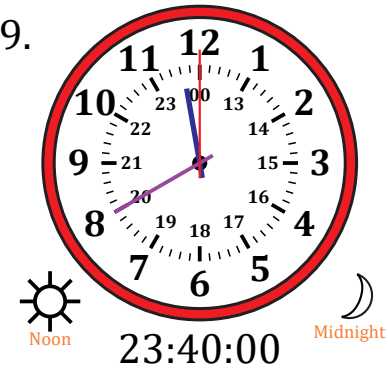

23:40:00

10. 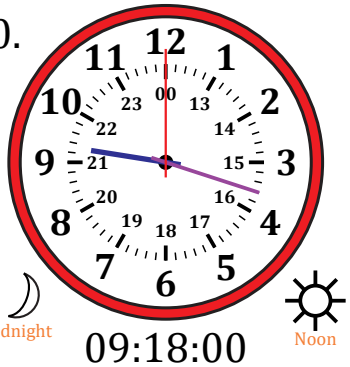

09:18:00

11. 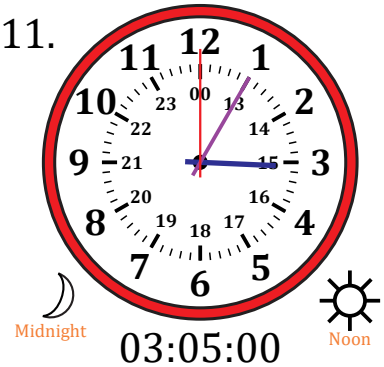

03:05:00

12. 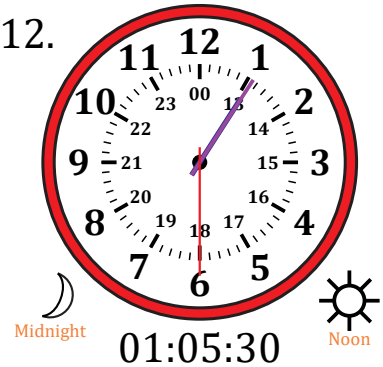

01:05:30