Reading Time on Analog Clocks (A)

Name: _____ Date: _____

Read each time and write it in the space under the clock.

1.
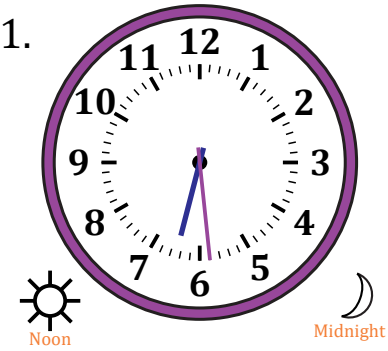

_____

2.
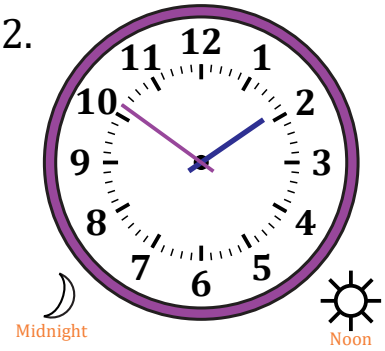

_____

3.
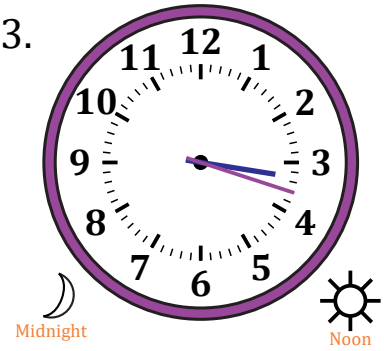

_____

4.
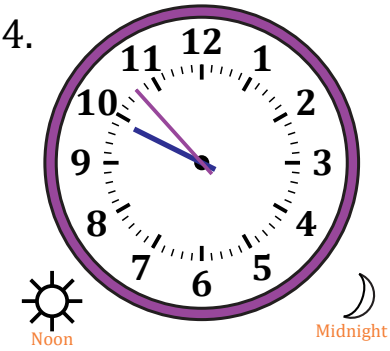

_____

5.
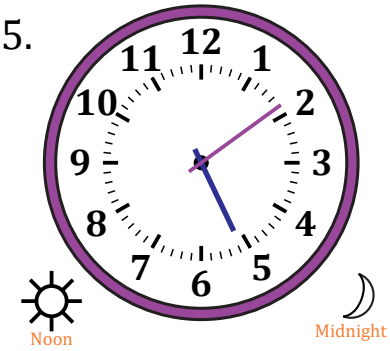

_____

6.
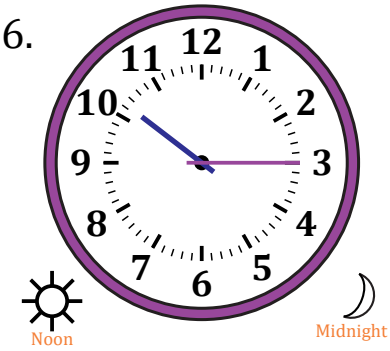

_____

7.
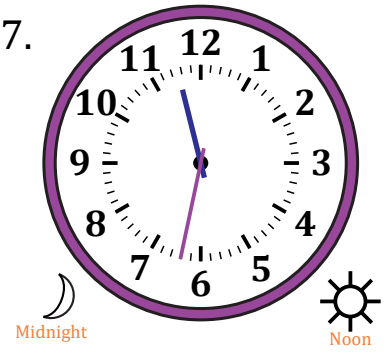

_____

8.
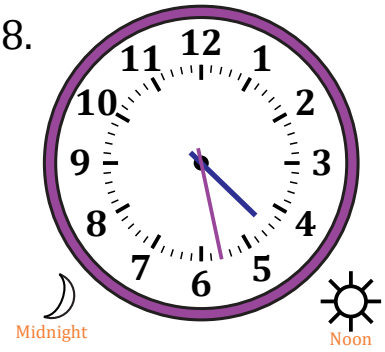

_____

9.
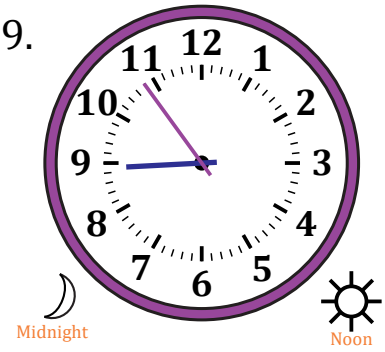

_____

10.
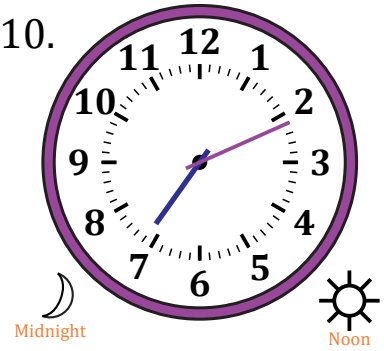

_____

11.
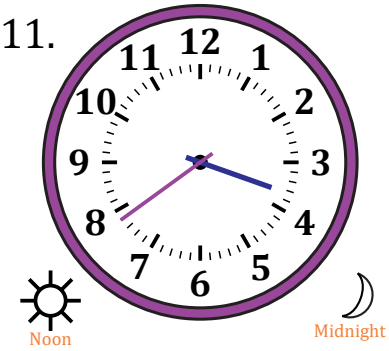

_____

12.
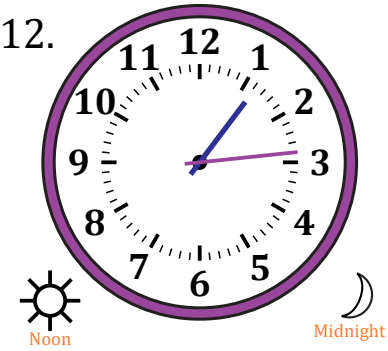

_____

Reading Time on Analog Clocks (A) Answers

Name: _____ Date: _____

Read each time and write it in the space under the clock.

1. 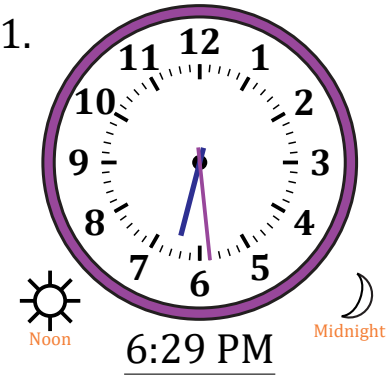

6:29 PM

2. 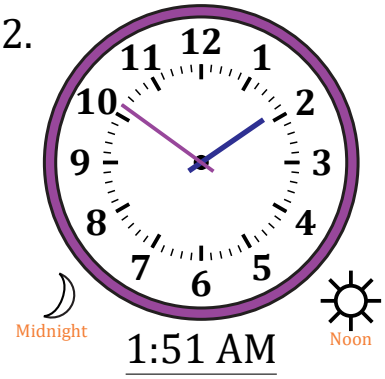

1:51 AM

3. 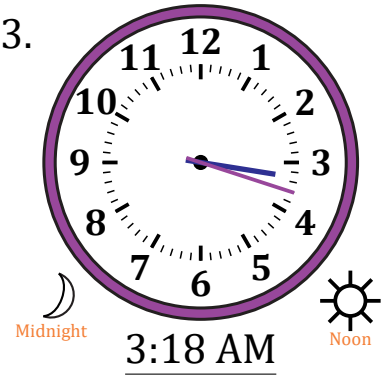

3:18 AM

4. 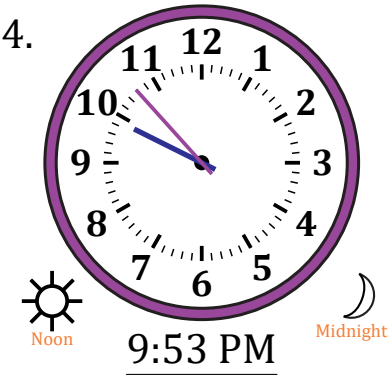

9:53 PM

5. 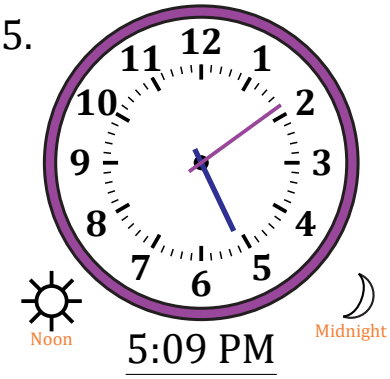

5:09 PM

6. 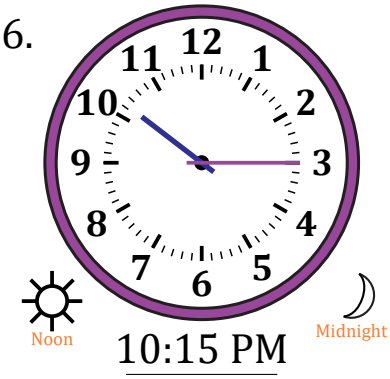

10:15 PM

7. 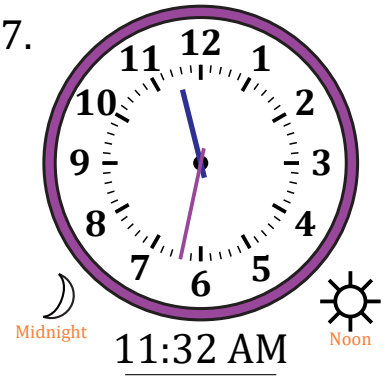

11:32 AM

8. 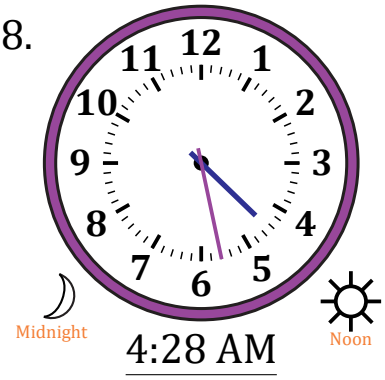

4:28 AM

9. 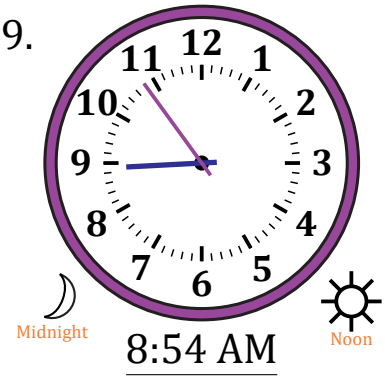

8:54 AM

10. 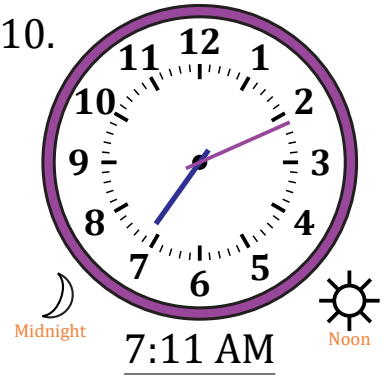

7:11 AM

11. 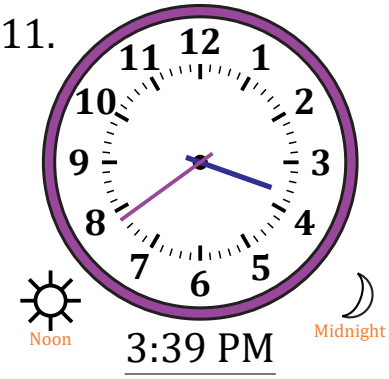

3:39 PM

12. 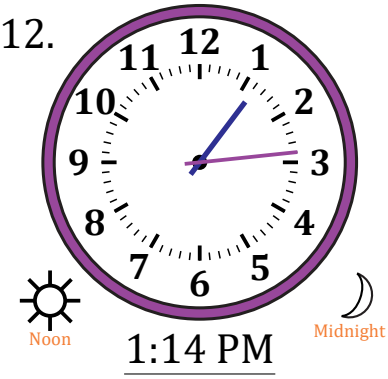

1:14 PM