Reading Time on Analog Clocks (D)

Name: _____ Date: _____

Read each time and write it in the space under the clock.

1. 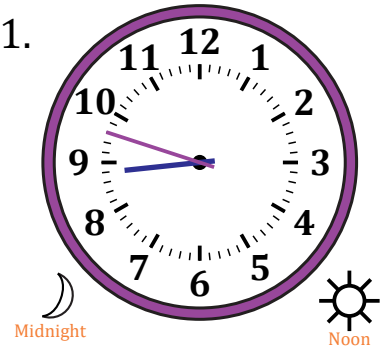

_____

2. 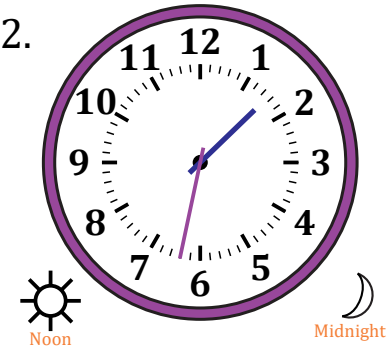

_____

3. 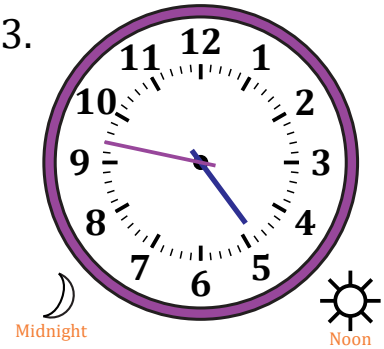

_____

4. 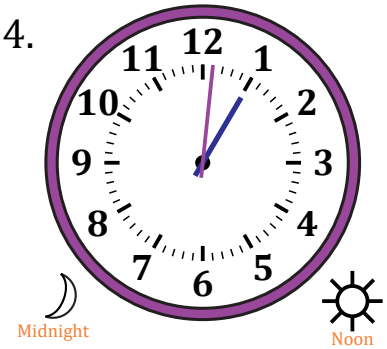

_____

5. 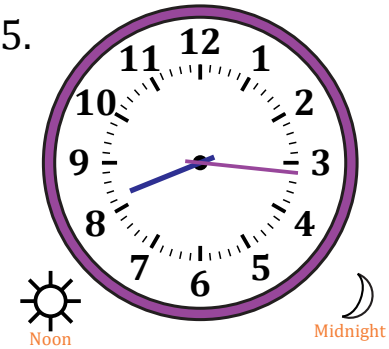

_____

6. 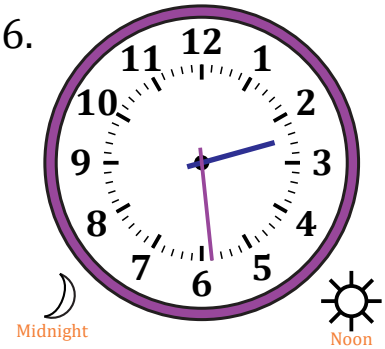

_____

7. 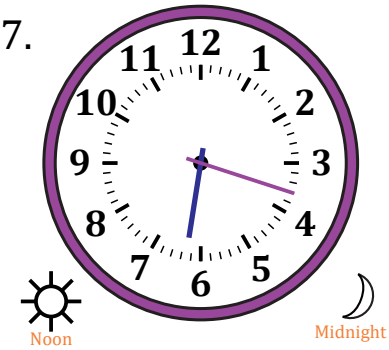

_____

8. 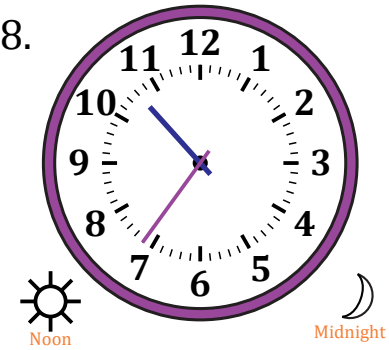

_____

9. 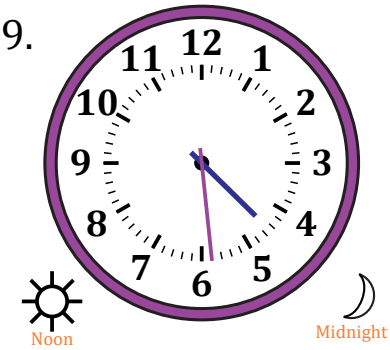

_____

10. 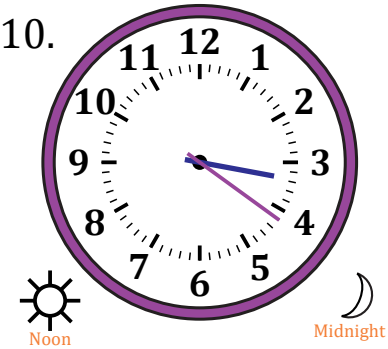

_____

11. 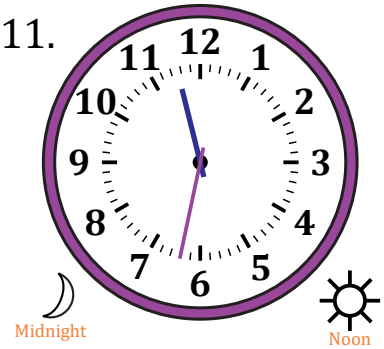

_____

12. 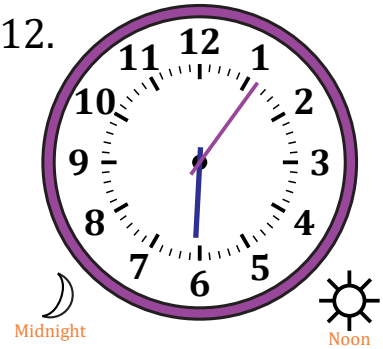

_____

Reading Time on Analog Clocks (D) Answers

Name: _____ Date: _____

Read each time and write it in the space under the clock.

1. 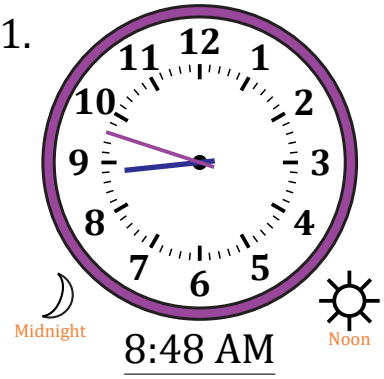

8:48 AM

2. 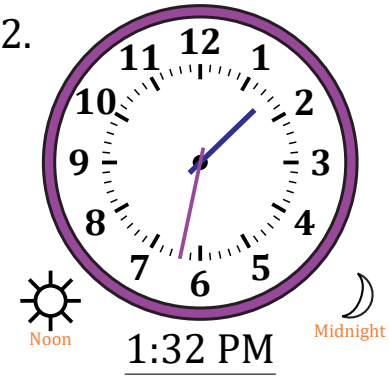

1:32 PM

3. 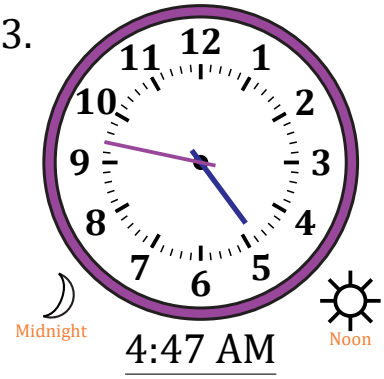

4:47 AM

4. 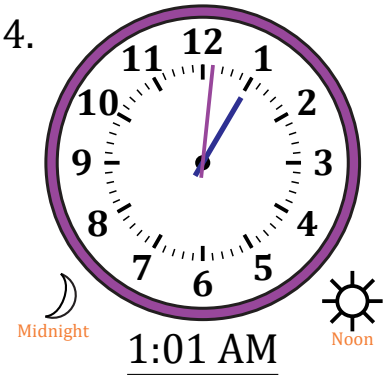

1:01 AM

5. 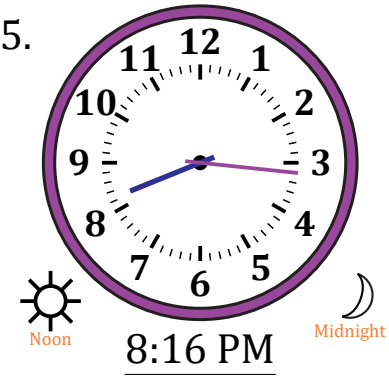

8:16 PM

6. 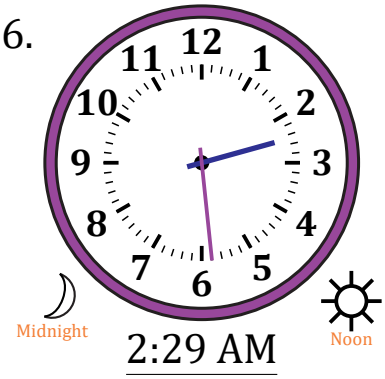

2:29 AM

7. 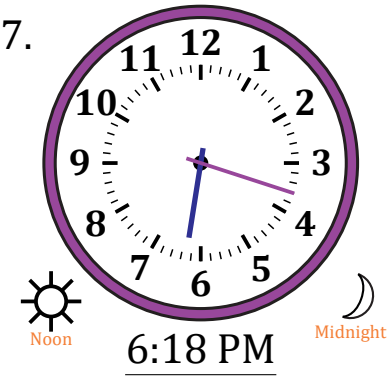

6:18 PM

8. 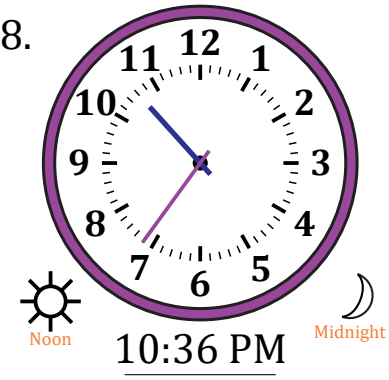

10:36 PM

9. 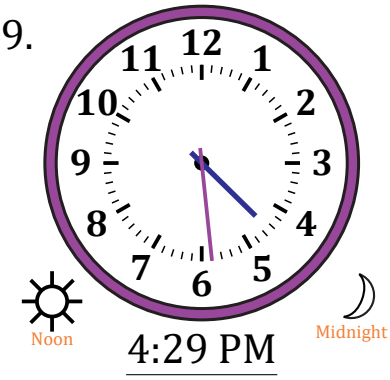

4:29 PM

10. 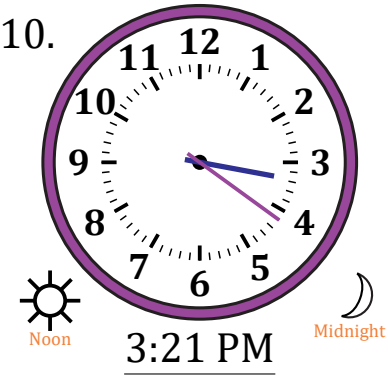

3:21 PM

11. 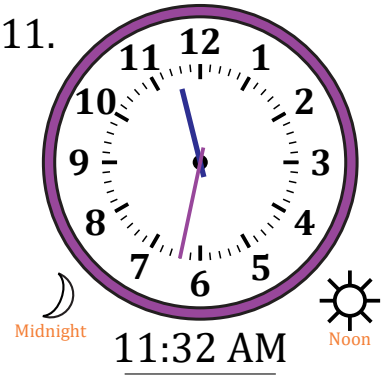

11:32 AM

12. 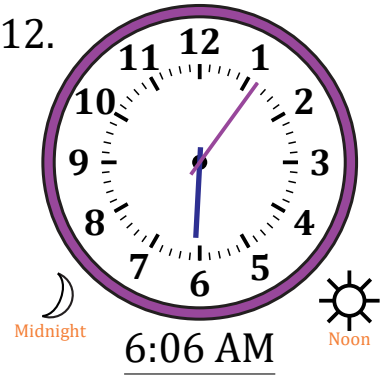

6:06 AM