Reading Time on Analog Clocks (F)

Name: _____ Date: _____

Read each time and write it in the space under the clock.

1.
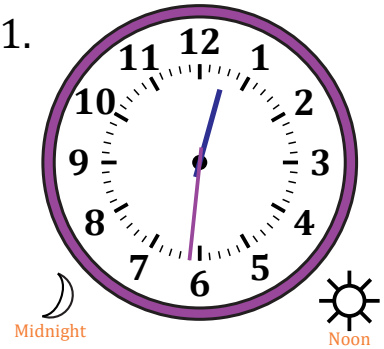

_____

2.
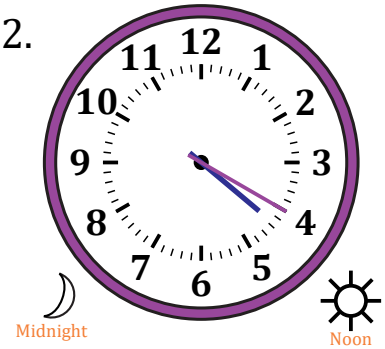

_____

3.
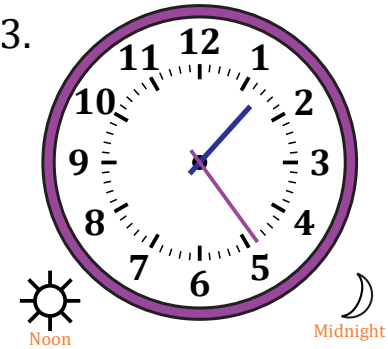

_____

4.
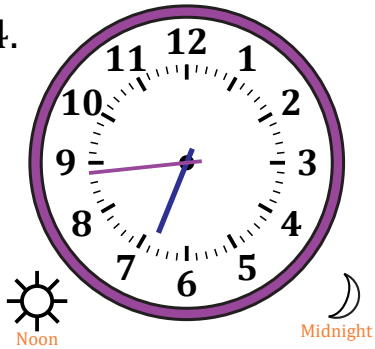

_____

5.
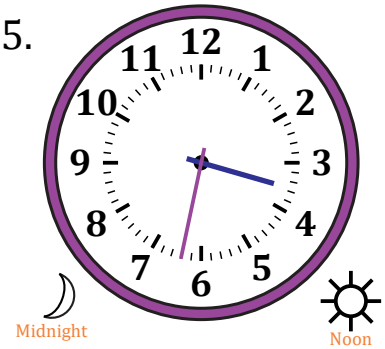

_____

6.
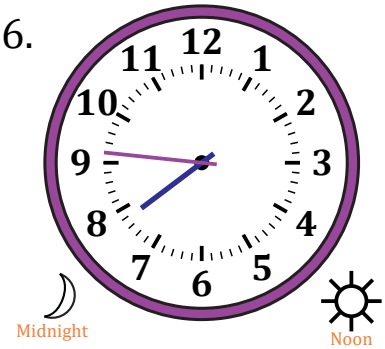

_____

7.
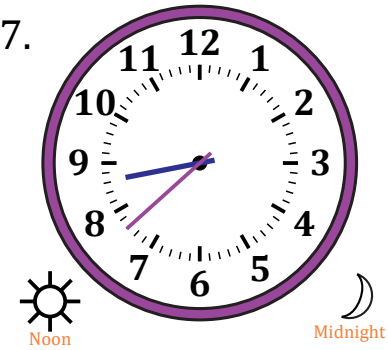

_____

8.
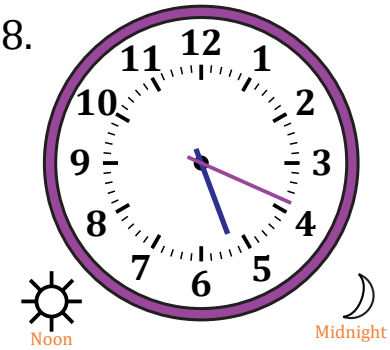

_____

9.
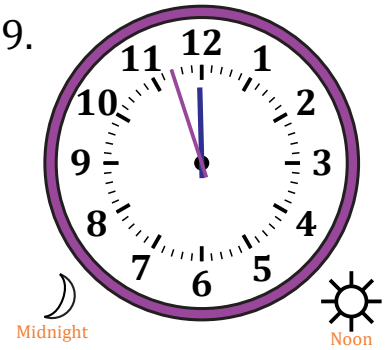

_____

10.
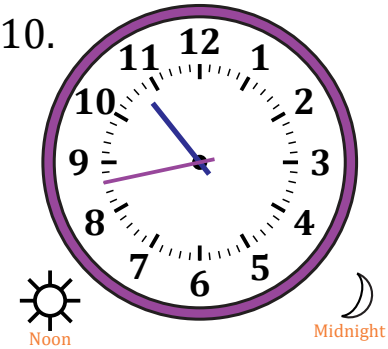

_____

11.
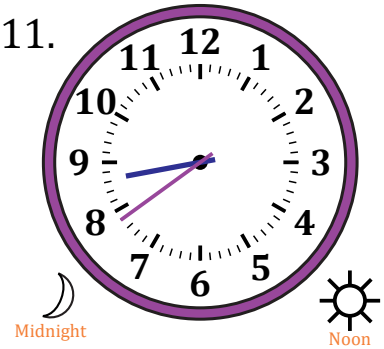

_____

12.
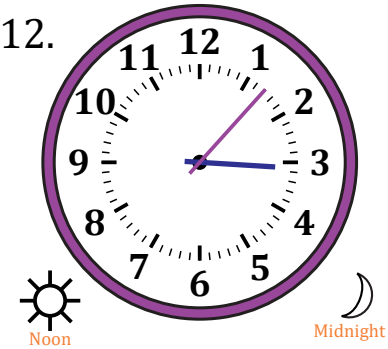

_____

Reading Time on Analog Clocks (F) Answers

Name: _____ Date: _____

Read each time and write it in the space under the clock.

1. 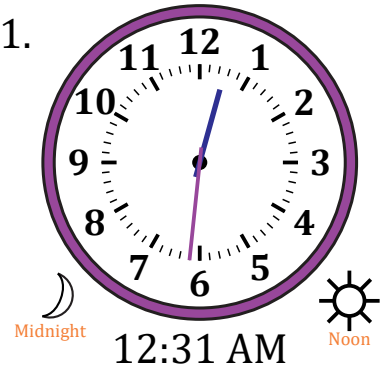

12:31 AM

2. 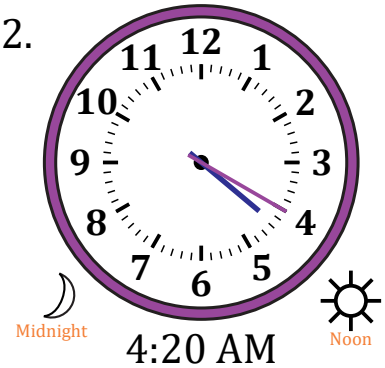

4:20 AM

3. 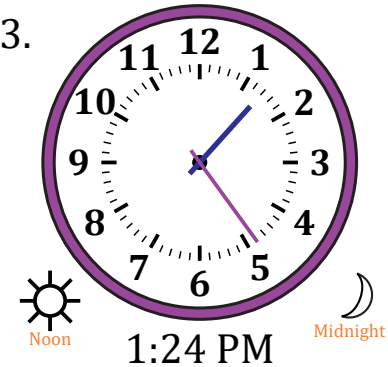

1:24 PM

4. 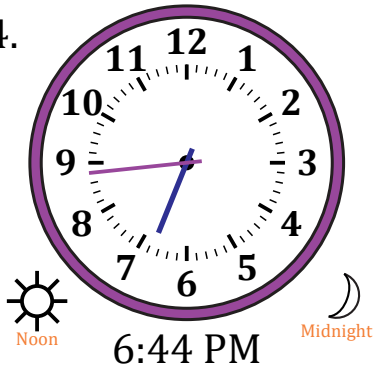

6:44 PM

5. 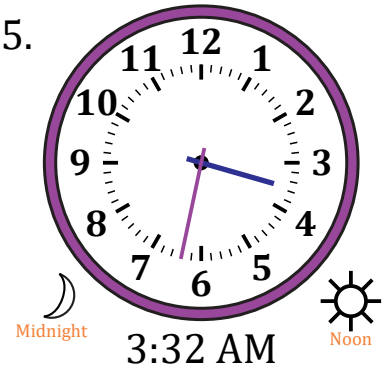

3:32 AM

6. 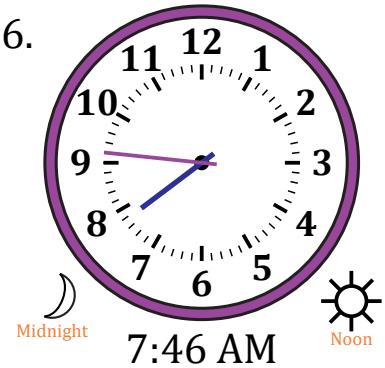

7:46 AM

7. 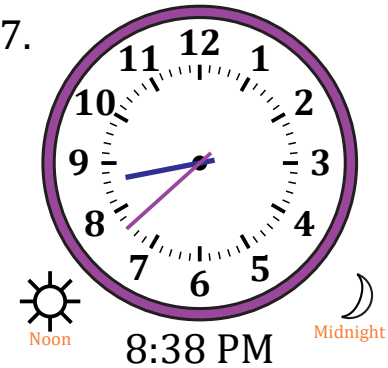

8:38 PM

8. 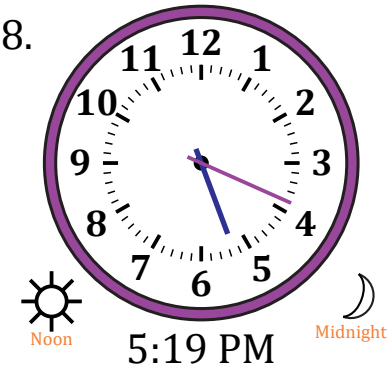

5:19 PM

9. 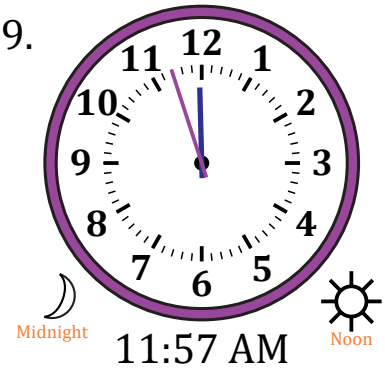

11:57 AM

10. 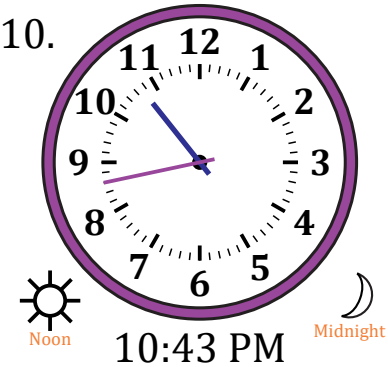

10:43 PM

11. 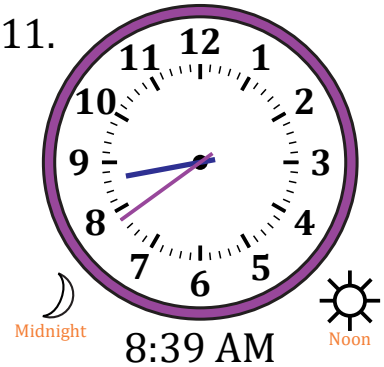

8:39 AM

12. 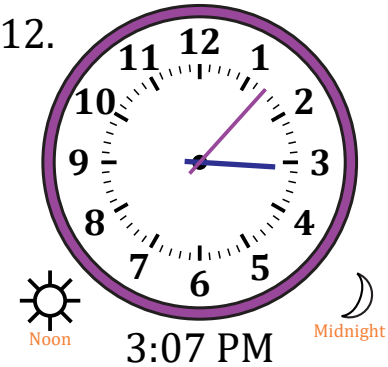

3:07 PM