Reading Time on Analog Clocks (H)

Name: _____ Date: _____

Read each time and write it in the space under the clock.

1.
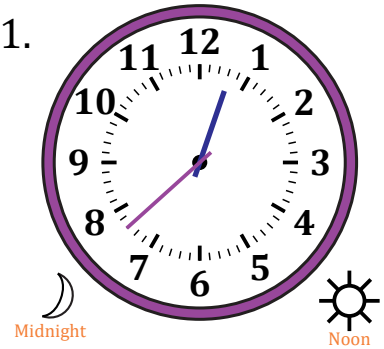

_____

2.
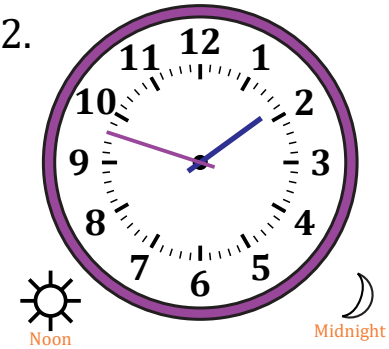

_____

3.
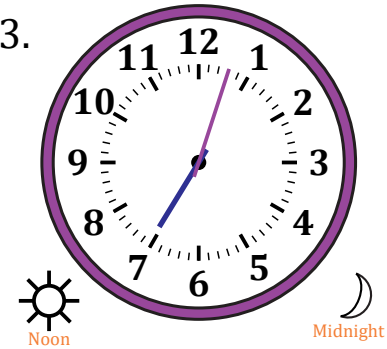

_____

4.
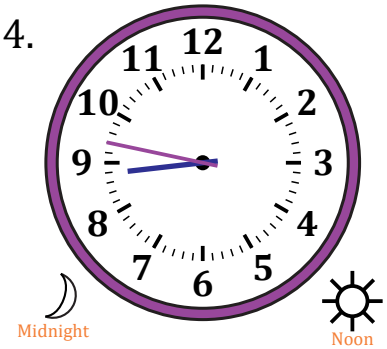

_____

5.
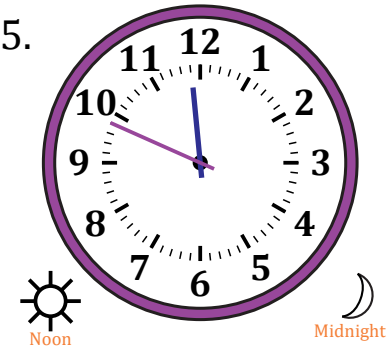

_____

6.
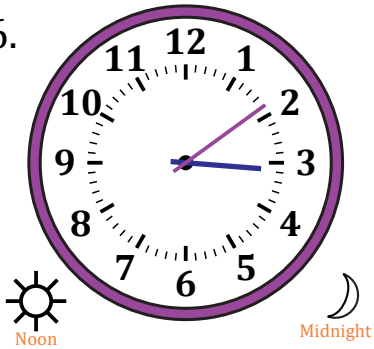

_____

7.
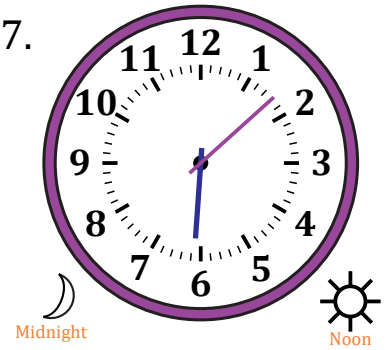

_____

8.
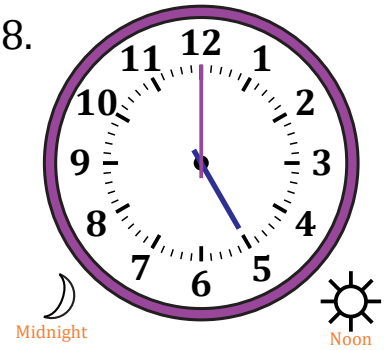

_____

9.
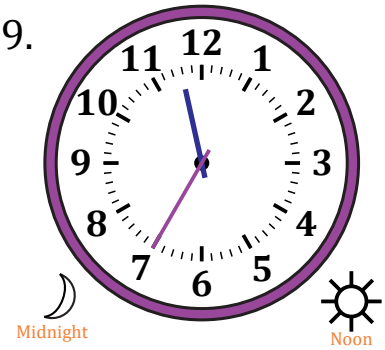

_____

10.
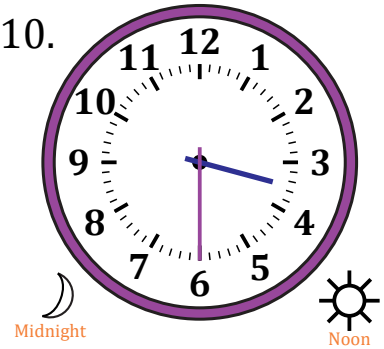

_____

11.
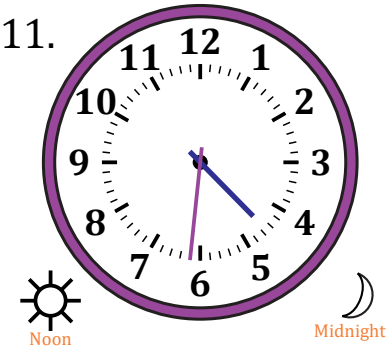

_____

12.
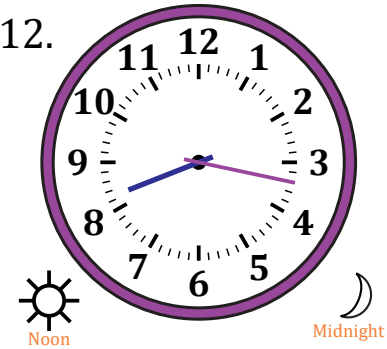

_____

Reading Time on Analog Clocks (H) Answers

Name: _____ Date: _____

Read each time and write it in the space under the clock.

1. 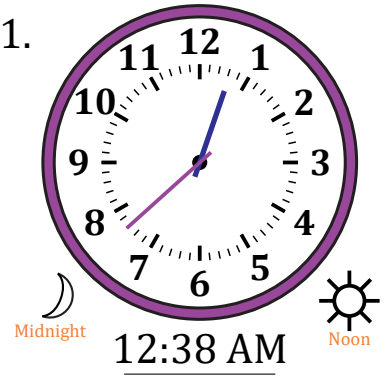

12:38 AM

2. 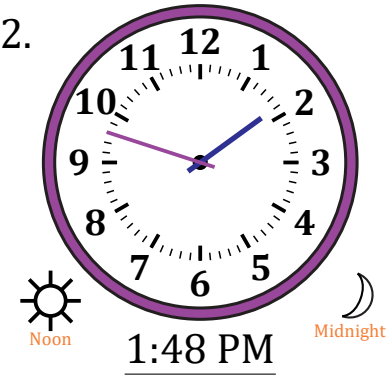

1:48 PM

3. 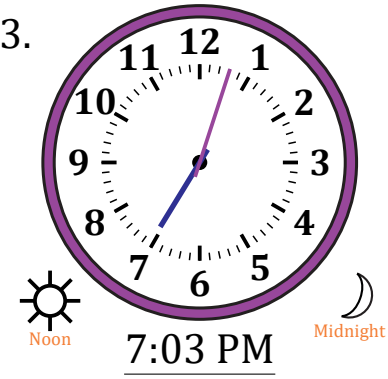

7:03 PM

4. 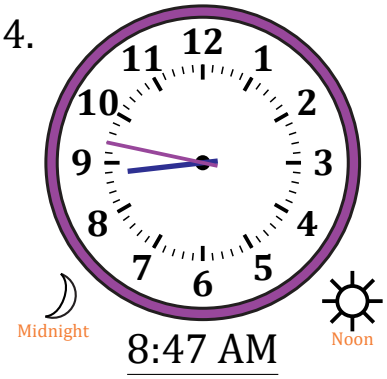

8:47 AM

5. 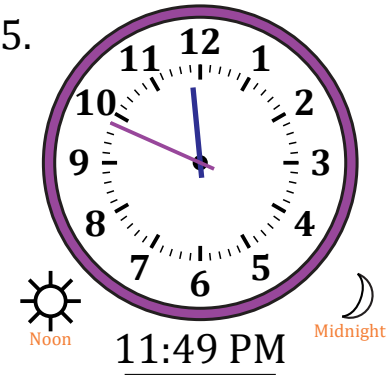

11:49 PM

6. 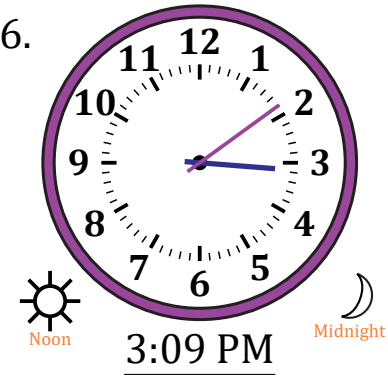

3:09 PM

7. 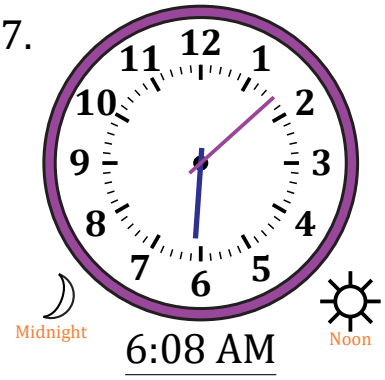

6:08 AM

8. 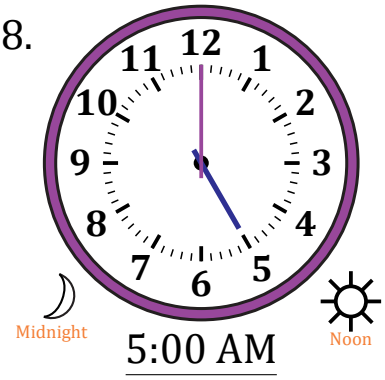

5:00 AM

9. 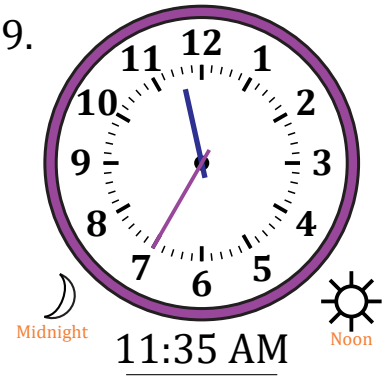

11:35 AM

10. 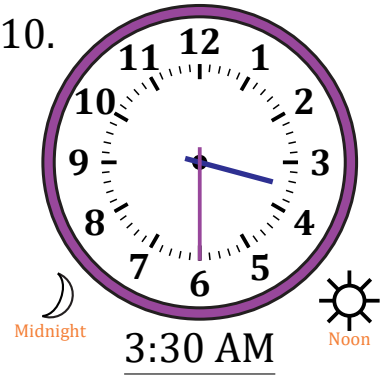

3:30 AM

11. 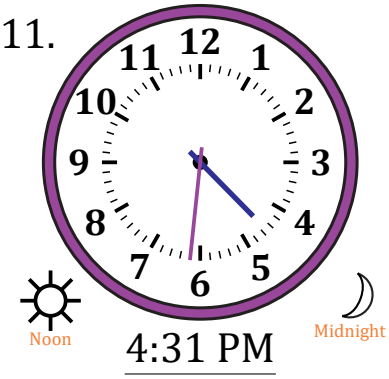

4:31 PM

12. 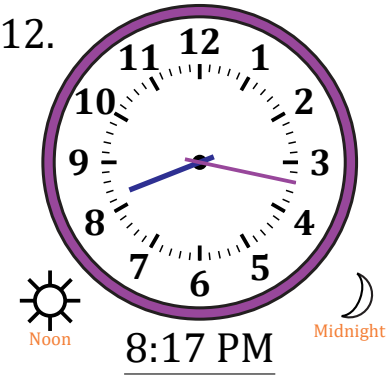

8:17 PM