Reading Time on Analog Clocks (I)

Name: _____ Date: _____

Read each time and write it in the space under the clock.

1.
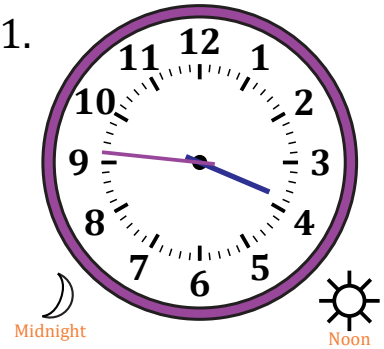

_____

2.
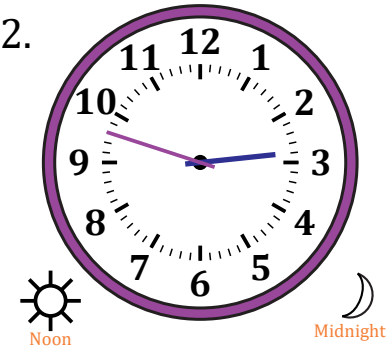

_____

3.
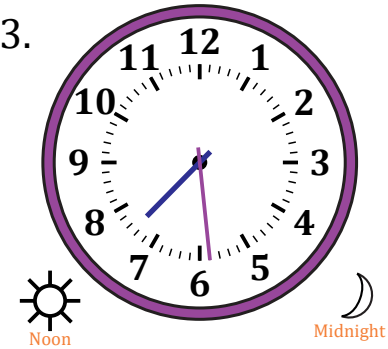

_____

4.
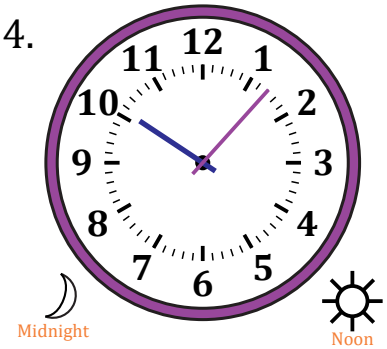

_____

5.
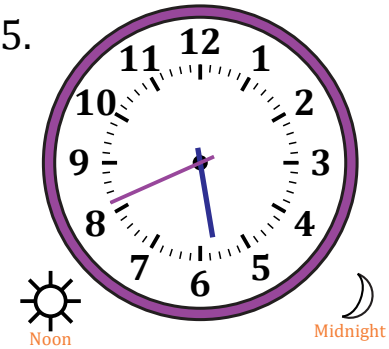

_____

6.
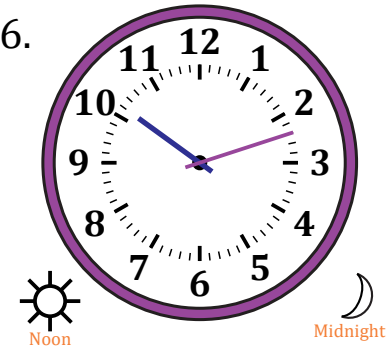

_____

7.
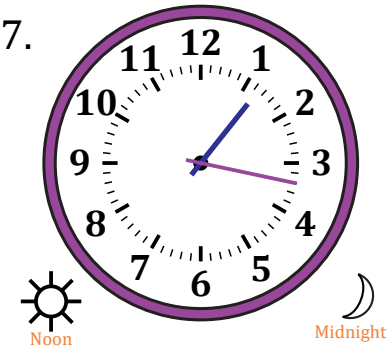

_____

8.
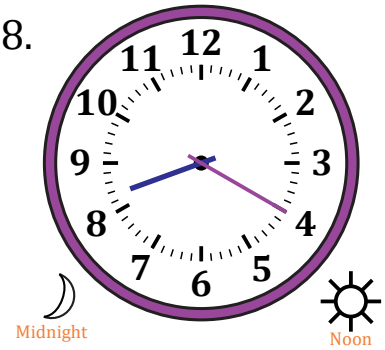

_____

9.
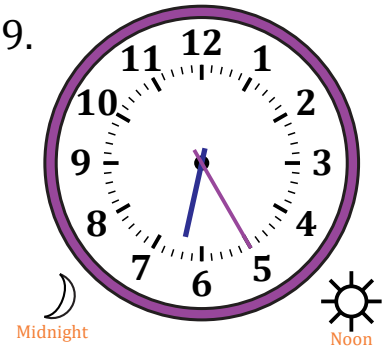

_____

10.
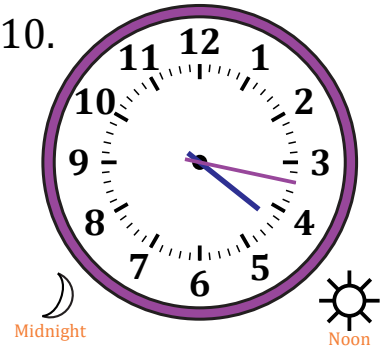

_____

11.
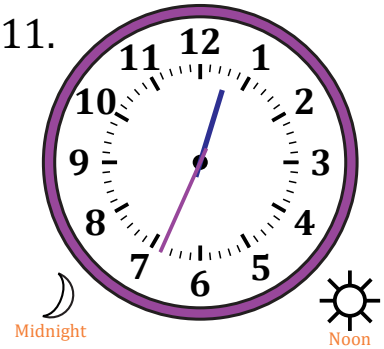

_____

12.
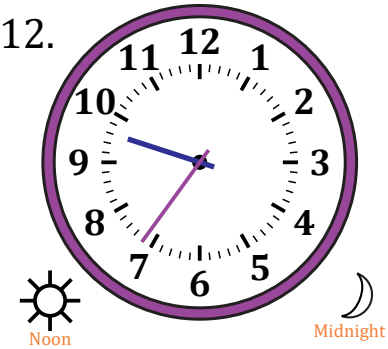

_____

Reading Time on Analog Clocks (I) Answers

Name: _____ Date: _____

Read each time and write it in the space under the clock.

1. 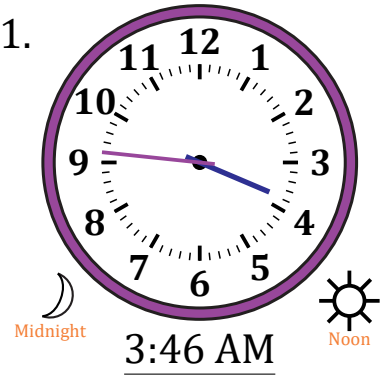

3:46 AM

2. 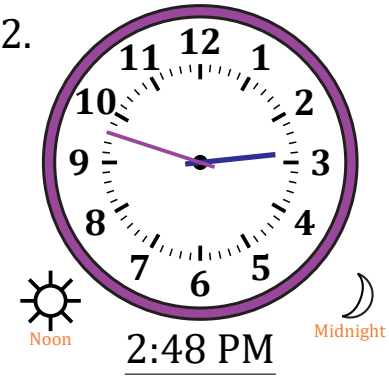

2:48 PM

3. 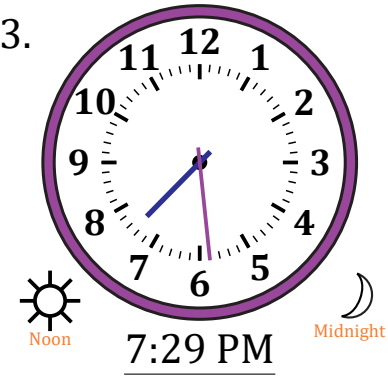

7:29 PM

4. 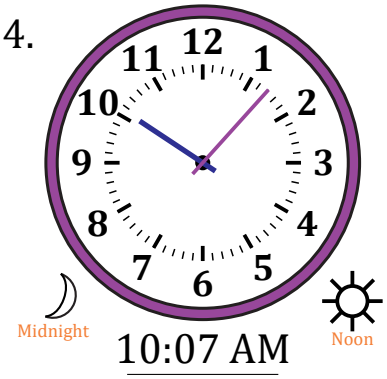

10:07 AM

5. 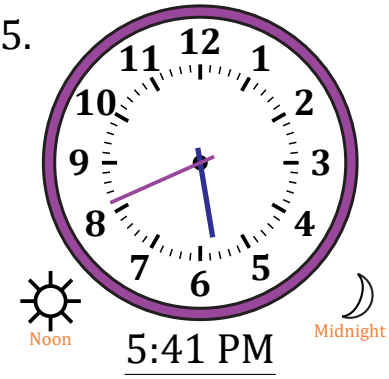

5:41 PM

6. 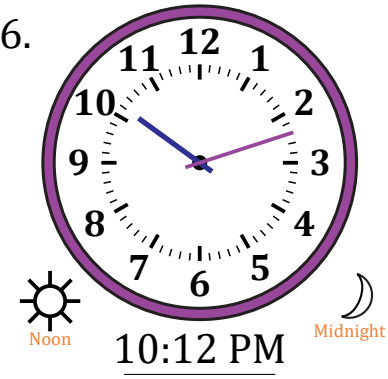

10:12 PM

7. 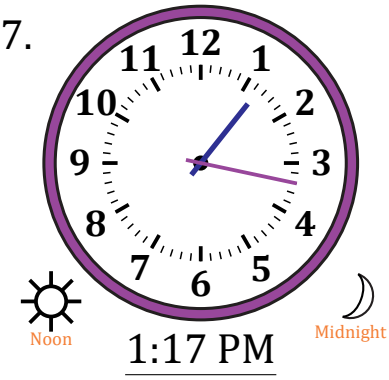

1:17 PM

8. 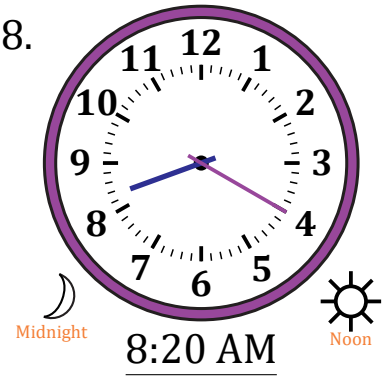

8:20 AM

9. 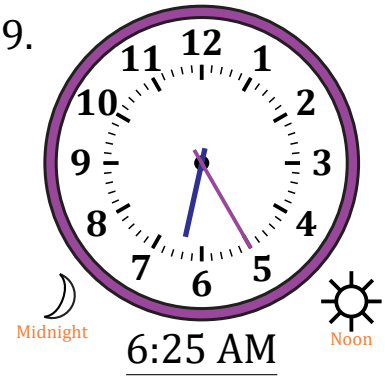

6:25 AM

10. 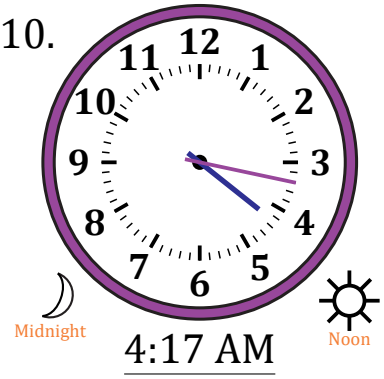

4:17 AM

11. 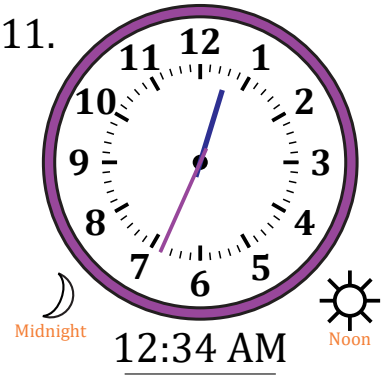

12:34 AM

12. 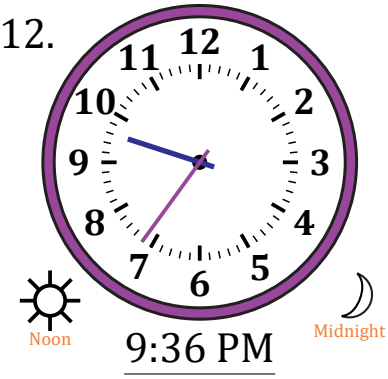

9:36 PM