Reading Time on Analog Clocks (A)

Name: _____ Date: _____

Read each time and write it in the space under the clock.

1.
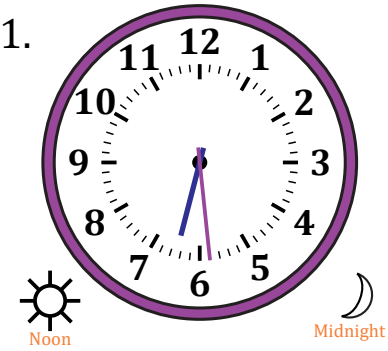

_____

2.
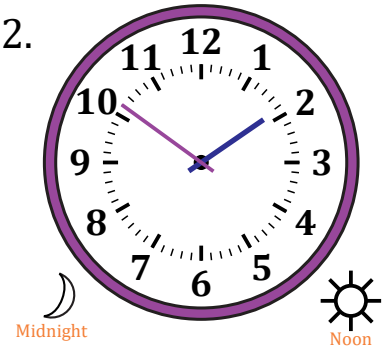

_____

3.
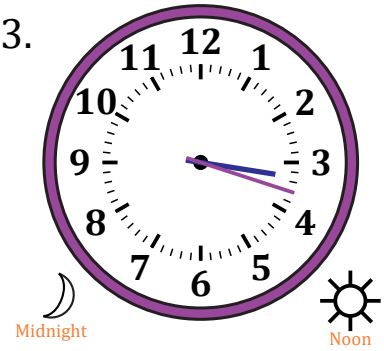

_____

4.
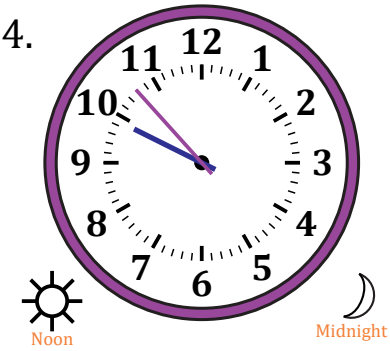

_____

5.
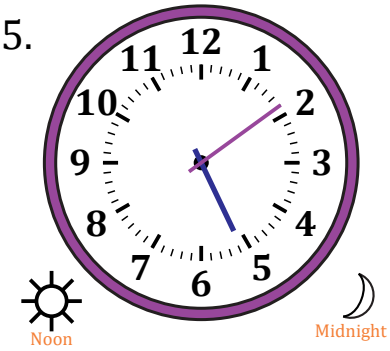

_____

6.
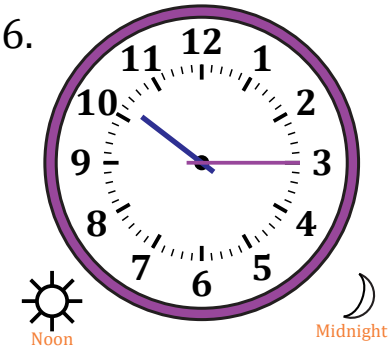

_____

7.
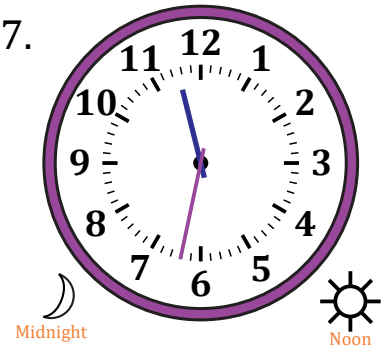

_____

8.
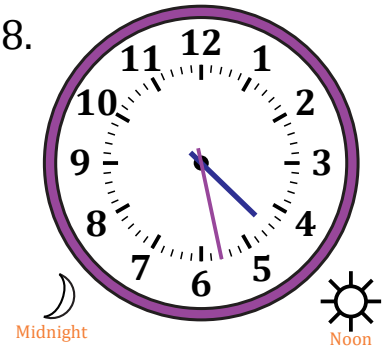

_____

9.
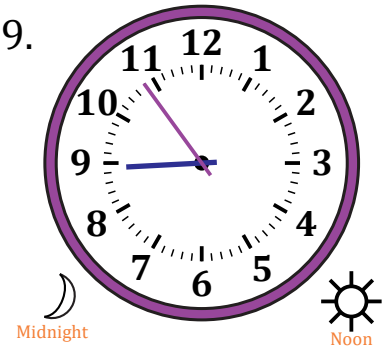

_____

10.
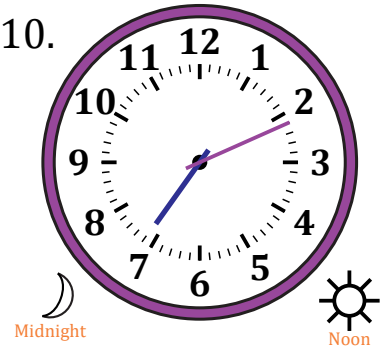

_____

11.
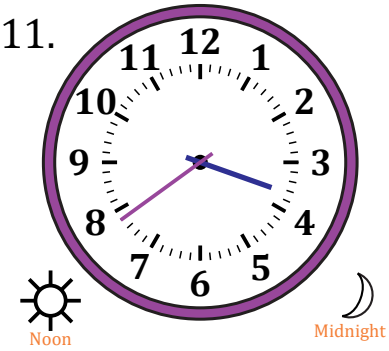

_____

12.
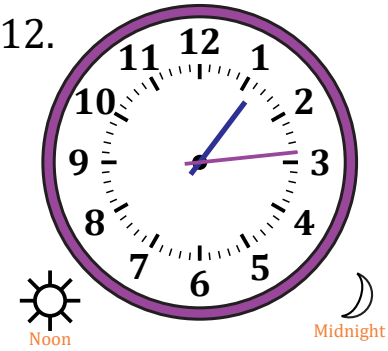

_____

Reading Time on Analog Clocks (A) Answers

Name: _____ Date: _____

Read each time and write it in the space under the clock.

1. 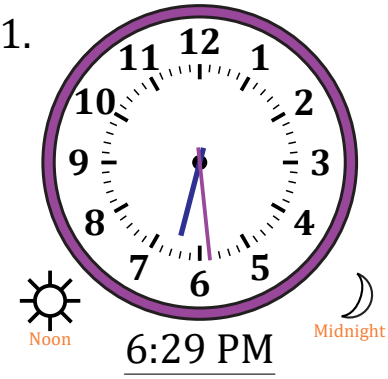

6:29 PM

2. 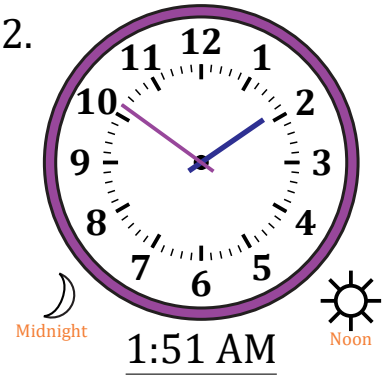

1:51 AM

3. 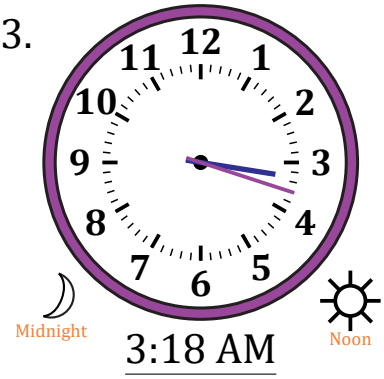

3:18 AM

4. 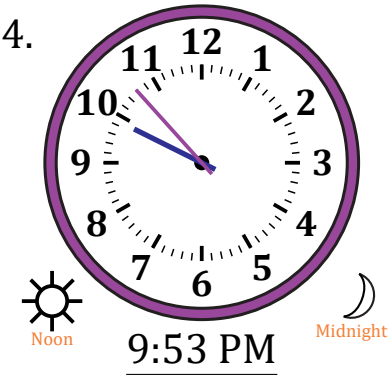

9:53 PM

5. 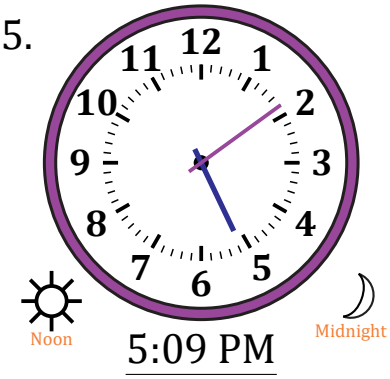

5:09 PM

6. 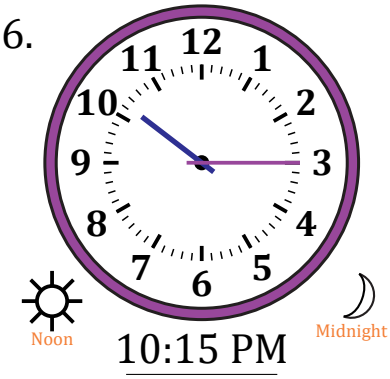

10:15 PM

7. 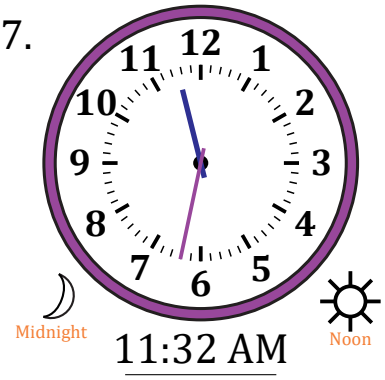

11:32 AM

8. 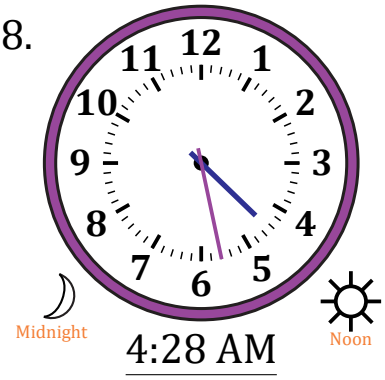

4:28 AM

9. 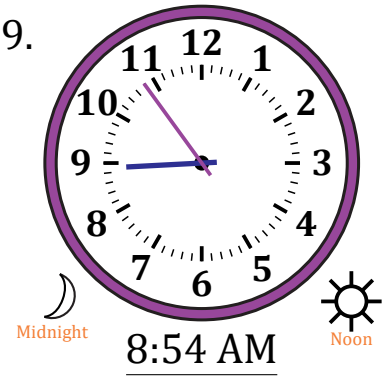

8:54 AM

10. 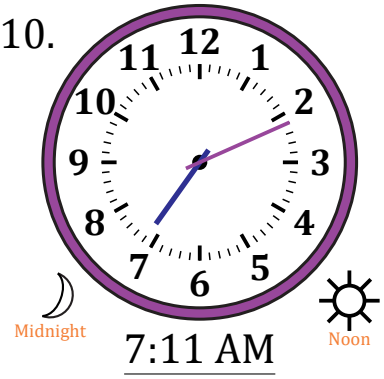

7:11 AM

11. 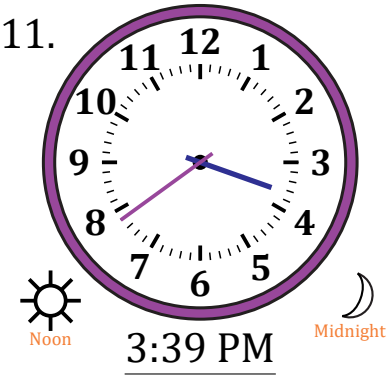

3:39 PM

12. 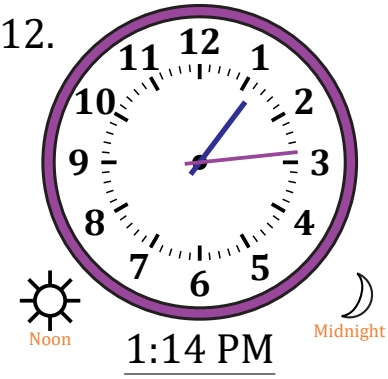

1:14 PM

Reading Time on Analog Clocks (B)

Name: _____ Date: _____

Read each time and write it in the space under the clock.

1. 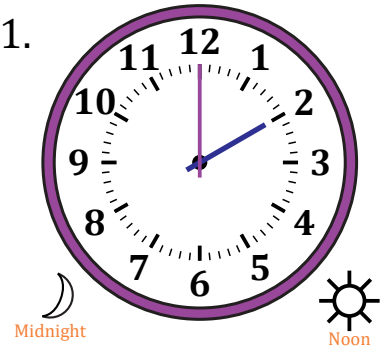

_____

2. 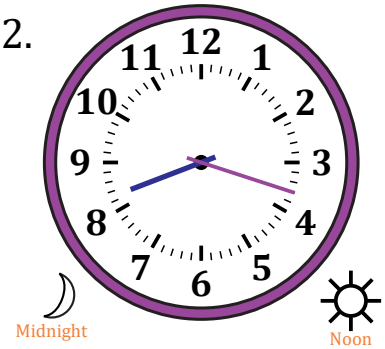

_____

3. 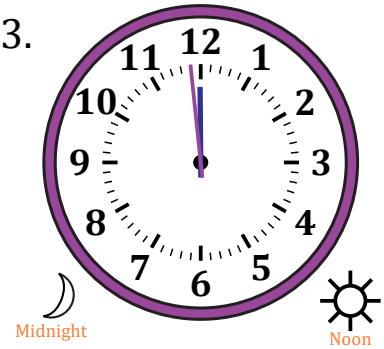

_____

4. 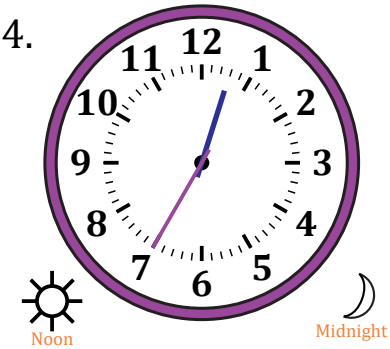

_____

5. 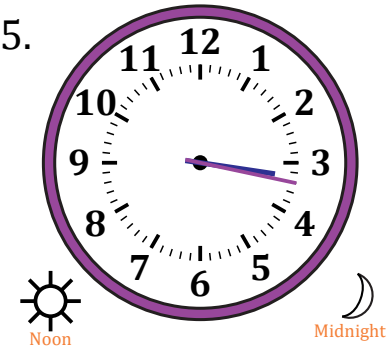

_____

6. 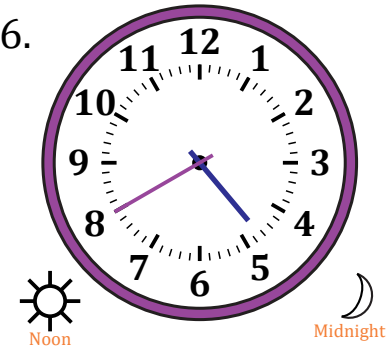

_____

7. 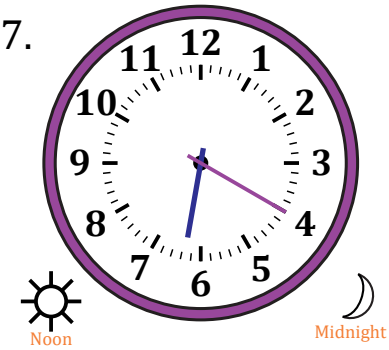

_____

8. 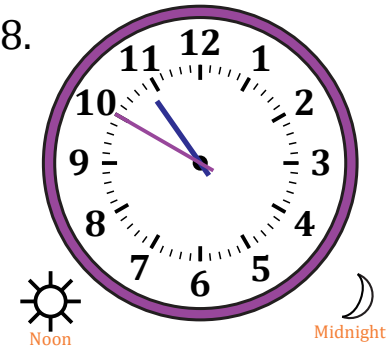

_____

9. 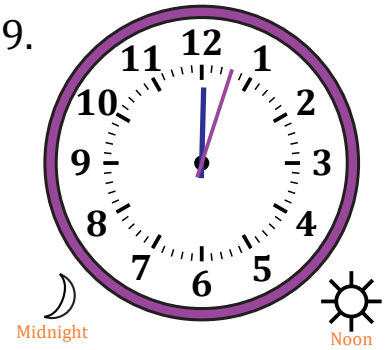

_____

10. 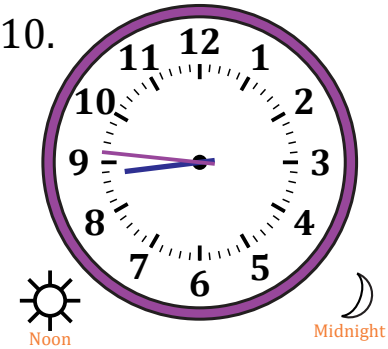

_____

11. 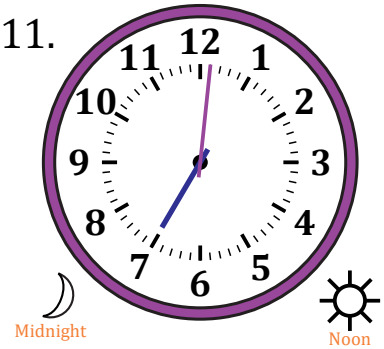

_____

12. 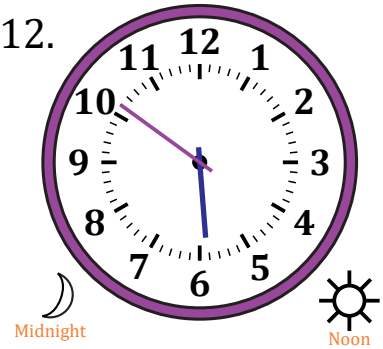

_____

Reading Time on Analog Clocks (B) Answers

Name: _____ Date: _____

Read each time and write it in the space under the clock.

1. 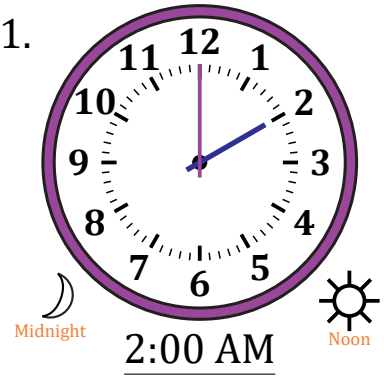

2:00 AM

2. 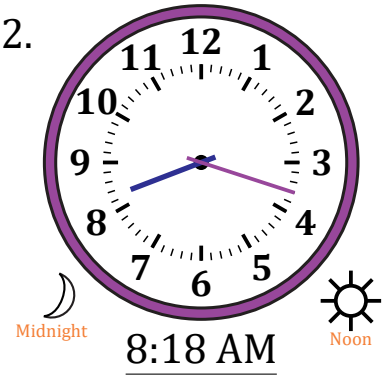

8:18 AM

3. 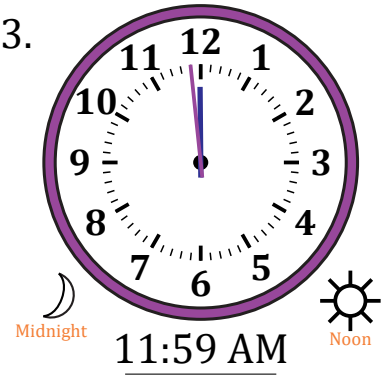

11:59 AM

4. 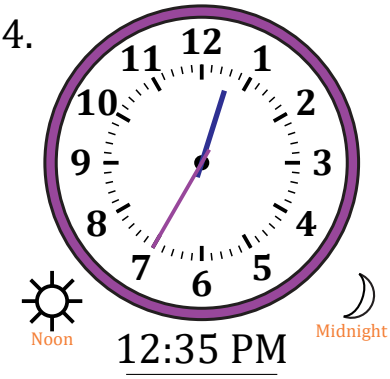

12:35 PM

5. 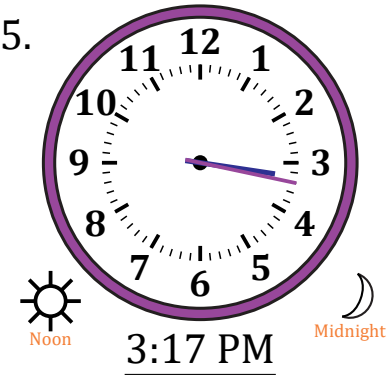

3:17 PM

6. 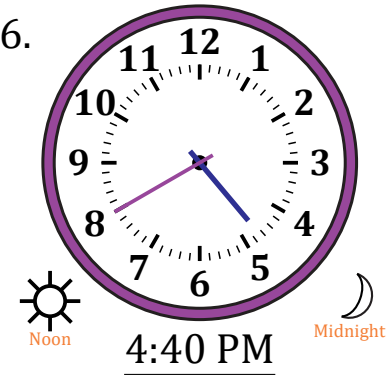

4:40 PM

7. 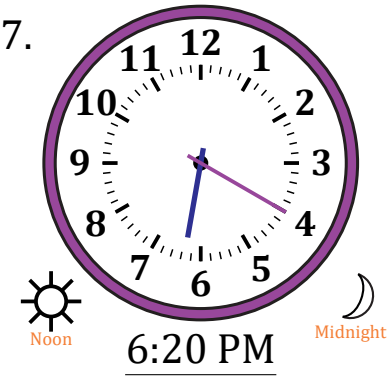

6:20 PM

8. 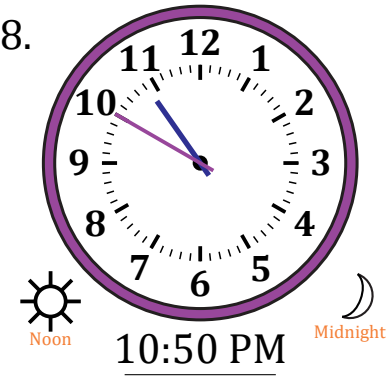

10:50 PM

9. 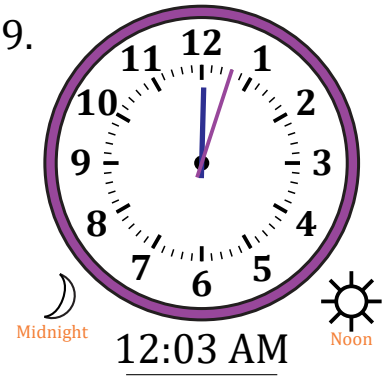

12:03 AM

10. 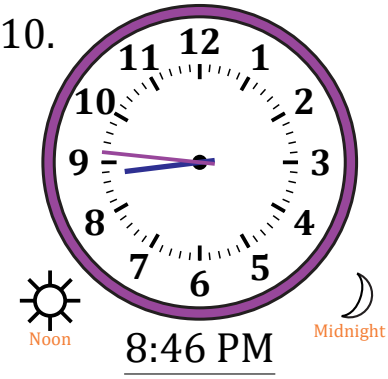

8:46 PM

11. 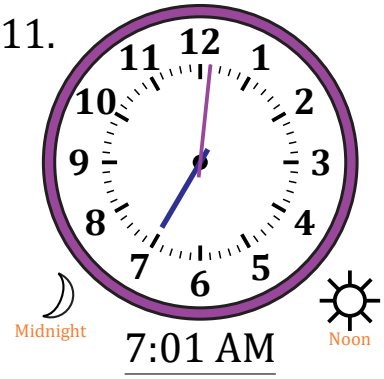

7:01 AM

12. 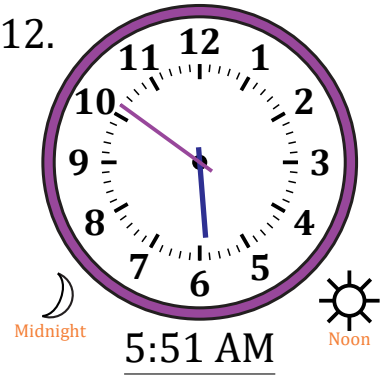

5:51 AM

Reading Time on Analog Clocks (C)

Name: _____ Date: _____

Read each time and write it in the space under the clock.

1.
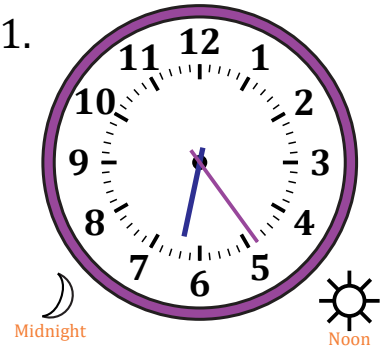

_____

2.
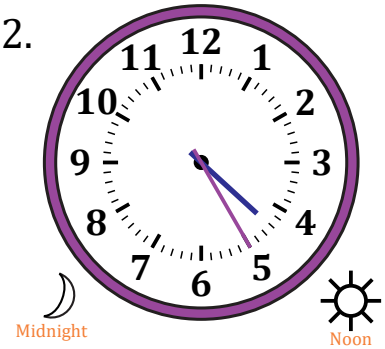

_____

3.
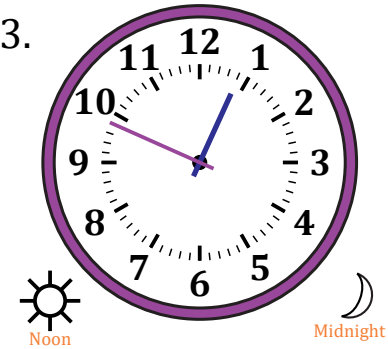

_____

4.
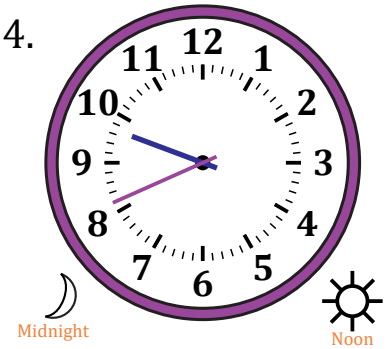

_____

5.
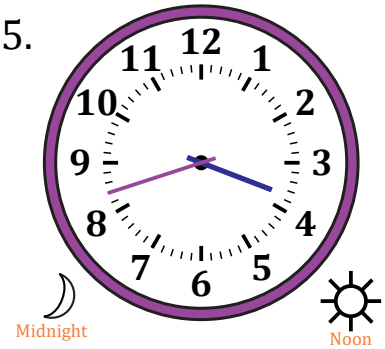

_____

6.
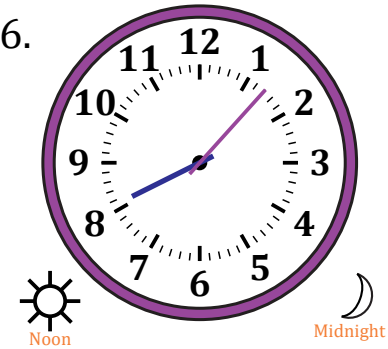

_____

7.
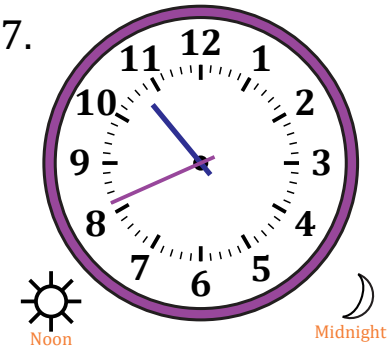

_____

8.
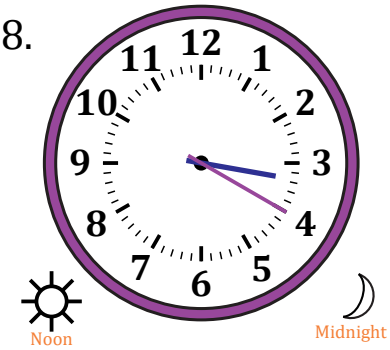

_____

9.
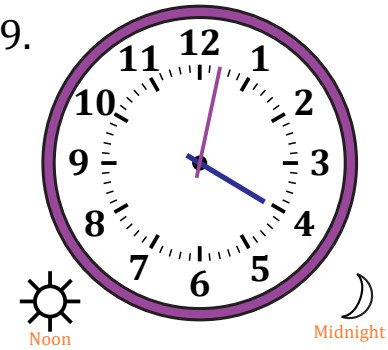

_____

10.
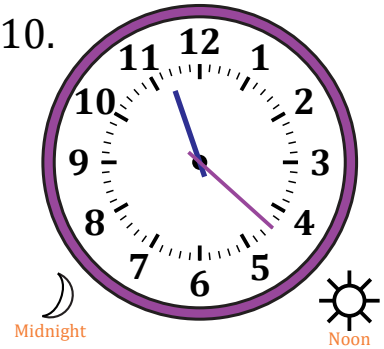

_____

11.
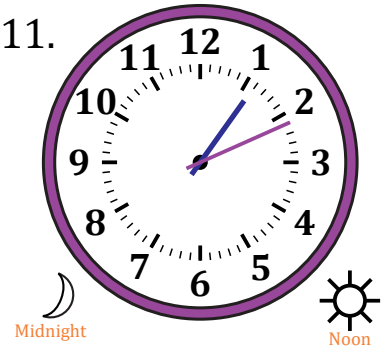

_____

12.
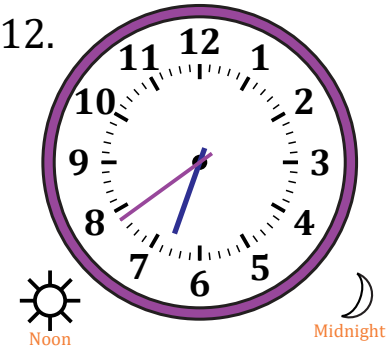

_____

Reading Time on Analog Clocks (C) Answers

Name: _____ Date: _____

Read each time and write it in the space under the clock.

1. 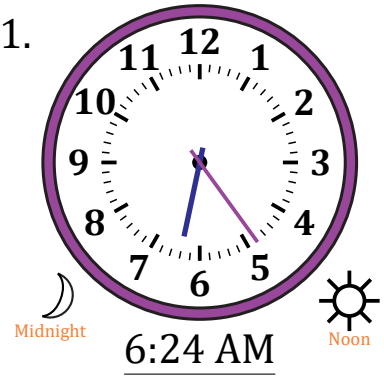

6:24 AM

2. 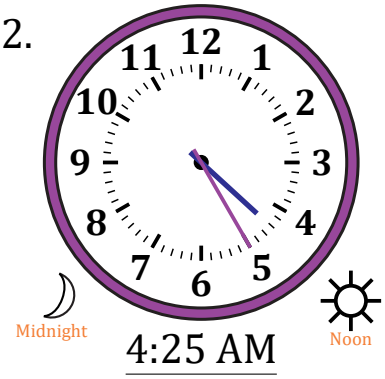

4:25 AM

3. 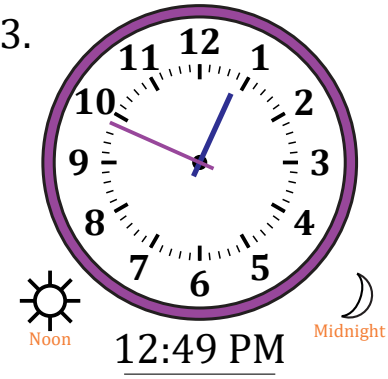

12:49 PM

4. 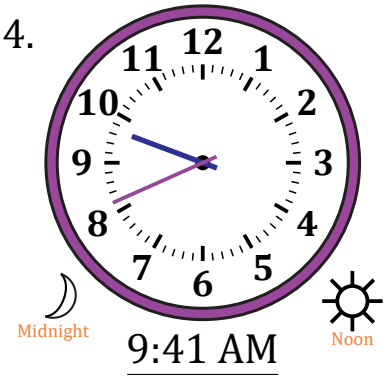

9:41 AM

5. 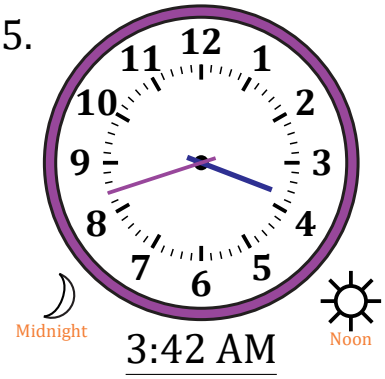

3:42 AM

6. 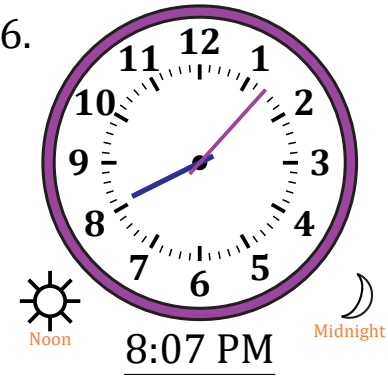

8:07 PM

7. 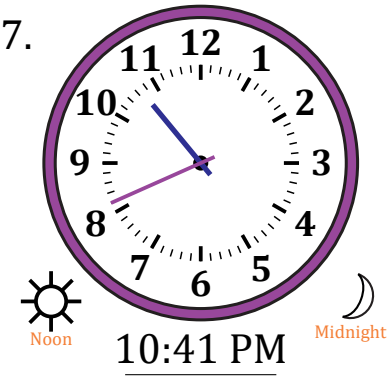

10:41 PM

8. 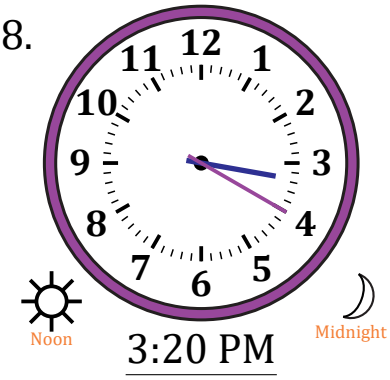

3:20 PM

9. 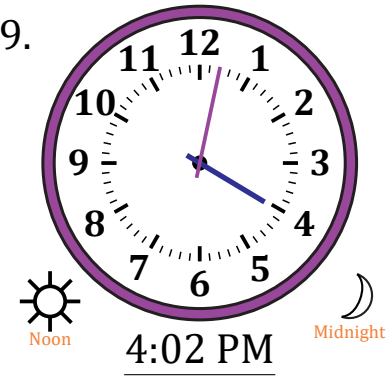

4:02 PM

10. 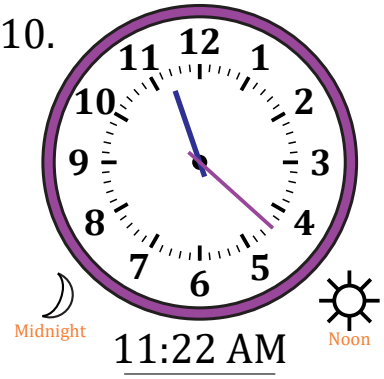

11:22 AM

11. 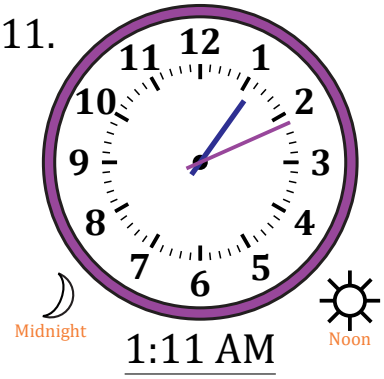

1:11 AM

12. 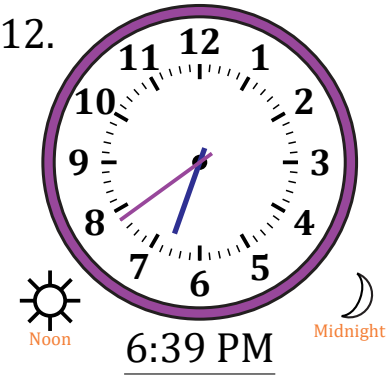

6:39 PM

Reading Time on Analog Clocks (D)

Name: _____ Date: _____

Read each time and write it in the space under the clock.

1. 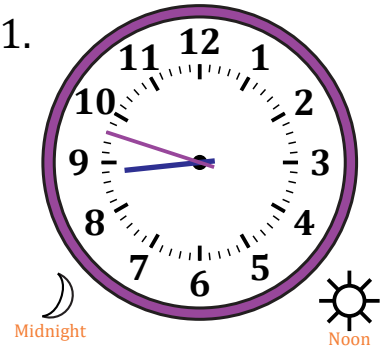

_____

2. 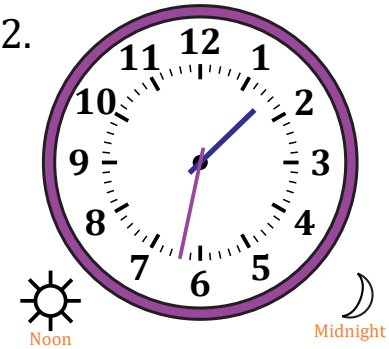

_____

3. 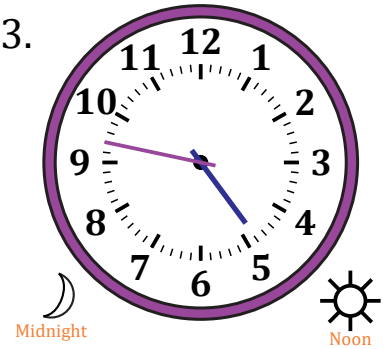

_____

4. 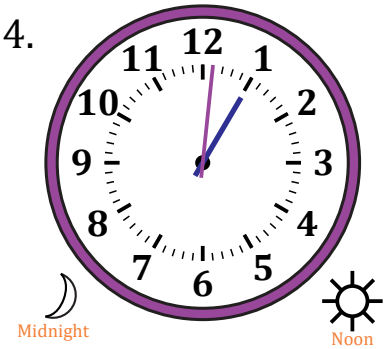

_____

5. 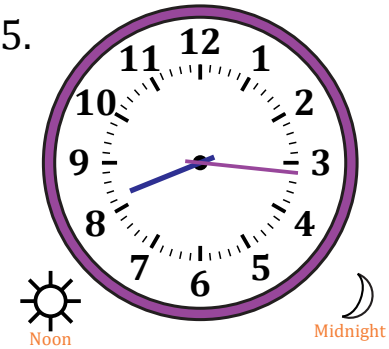

_____

6. 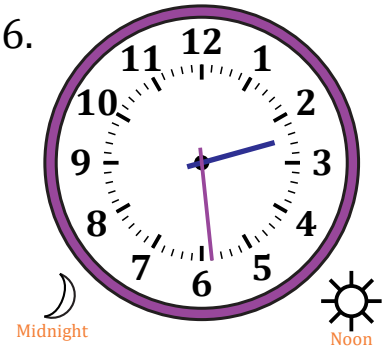

_____

7. 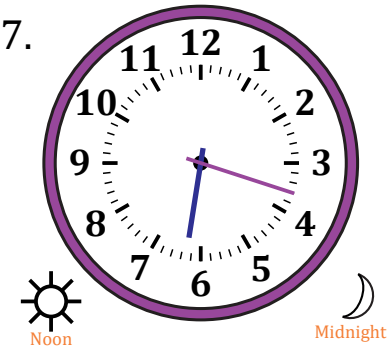

_____

8. 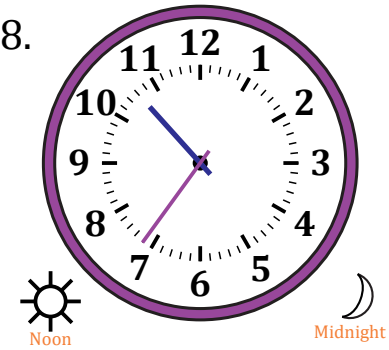

_____

9. 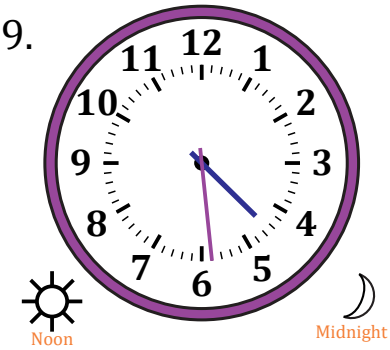

_____

10. 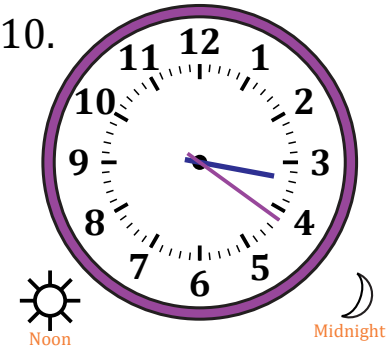

_____

11. 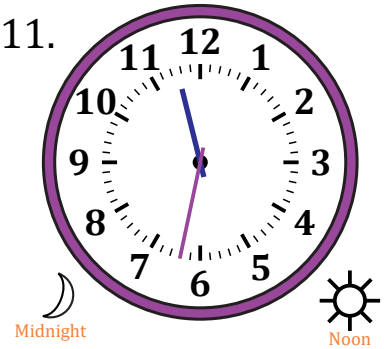

_____

12. 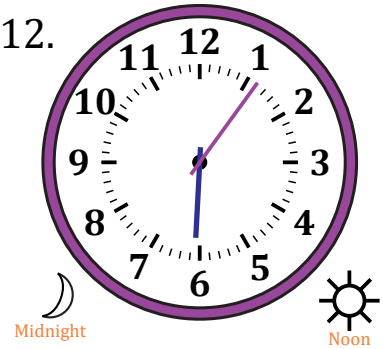

_____

Reading Time on Analog Clocks (D) Answers

Name: _____ Date: _____

Read each time and write it in the space under the clock.

1. 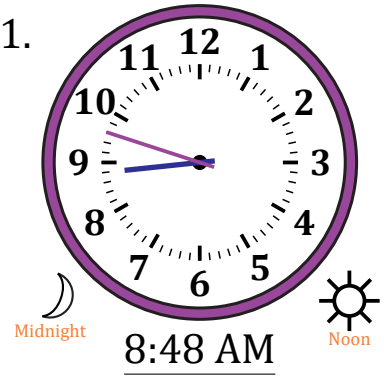

8:48 AM

2. 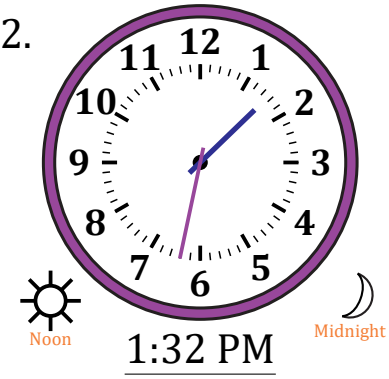

1:32 PM

3. 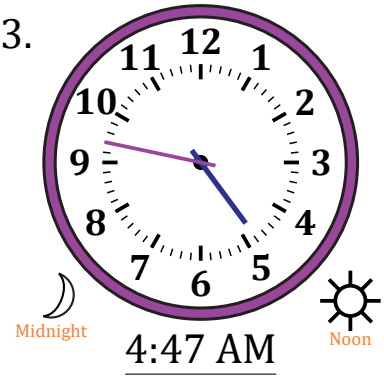

4:47 AM

4. 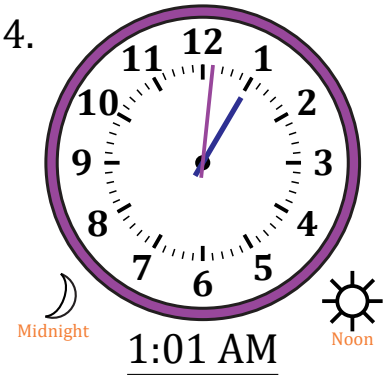

1:01 AM

5. 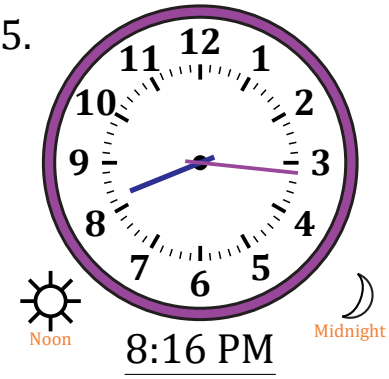

8:16 PM

6. 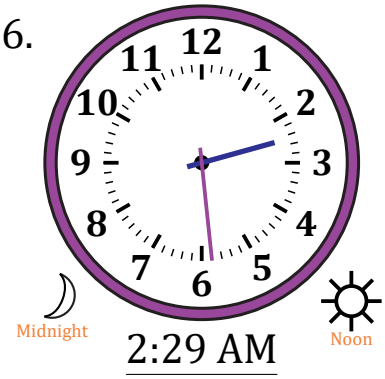

2:29 AM

7. 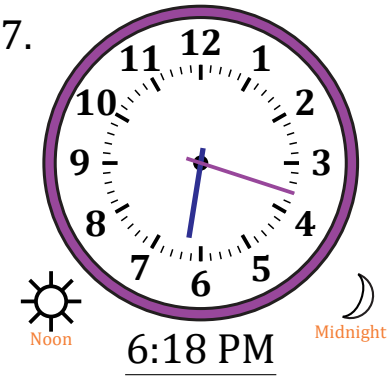

6:18 PM

8. 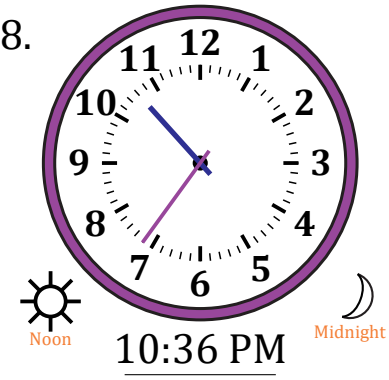

10:36 PM

9. 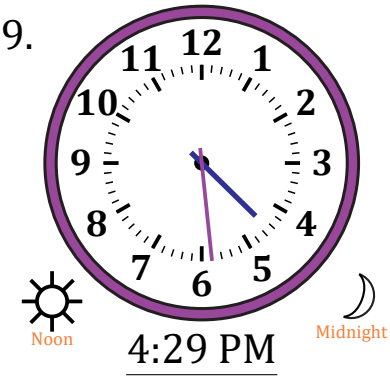

4:29 PM

10. 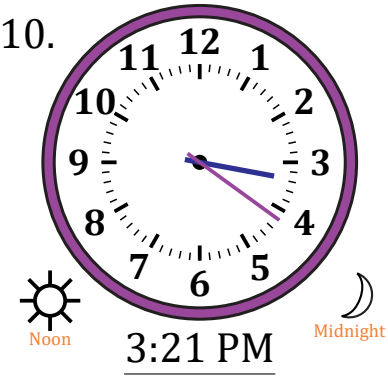

3:21 PM

11. 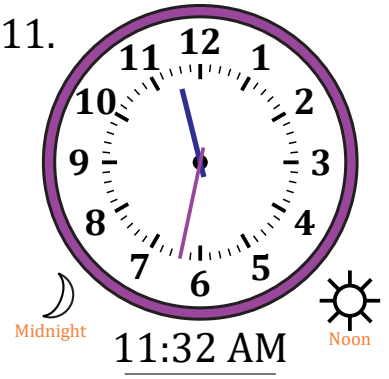

11:32 AM

12. 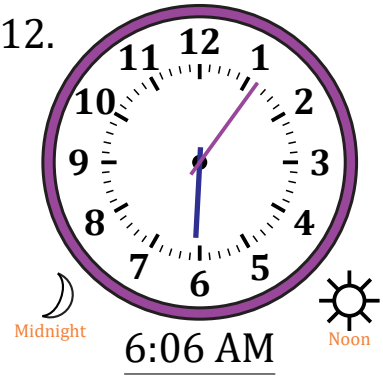

6:06 AM

Reading Time on Analog Clocks (E)

Name: _____ Date: _____

Read each time and write it in the space under the clock.

1.
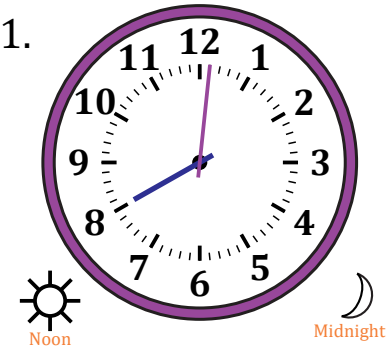

_____

2.
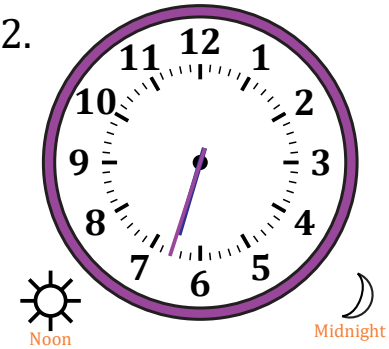

_____

3.
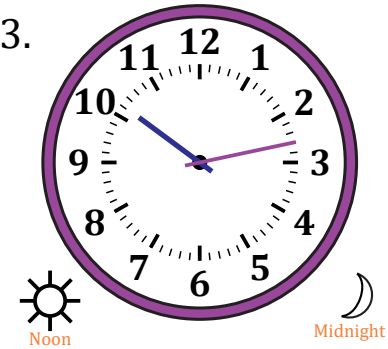

_____

4.
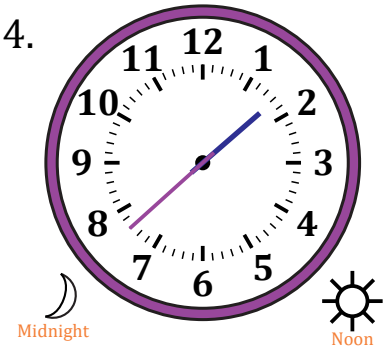

_____

5.
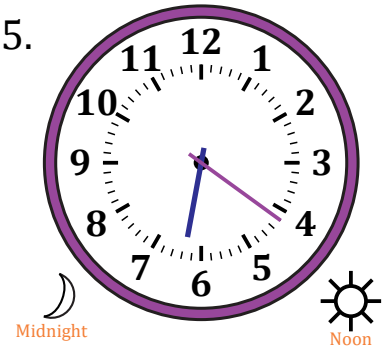

_____

6.
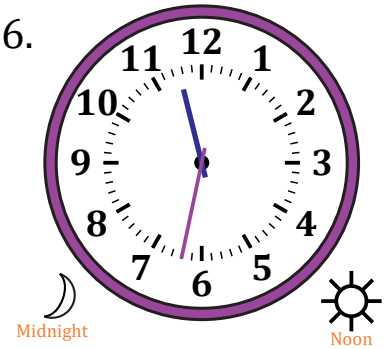

_____

7.
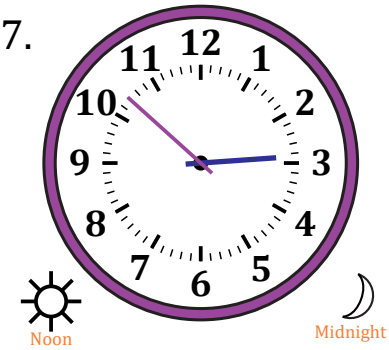

_____

8.
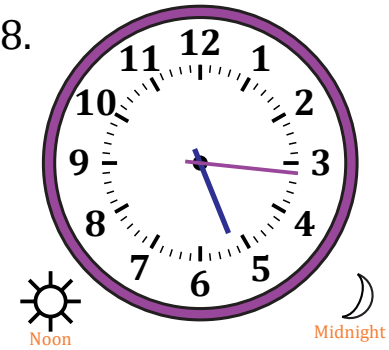

_____

9.
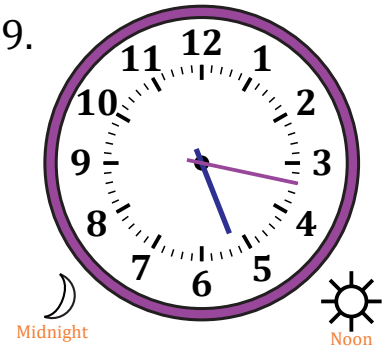

_____

10.
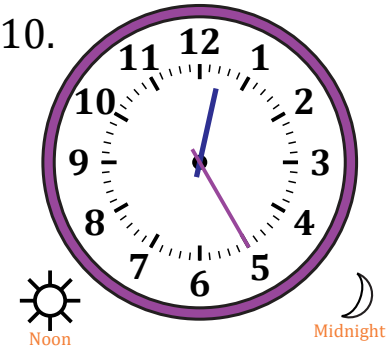

_____

11.
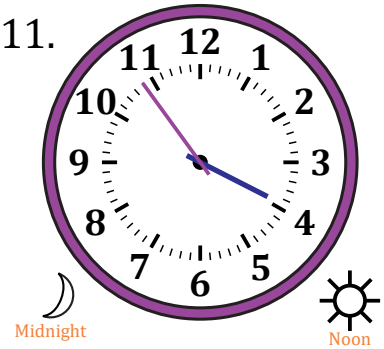

_____

12.
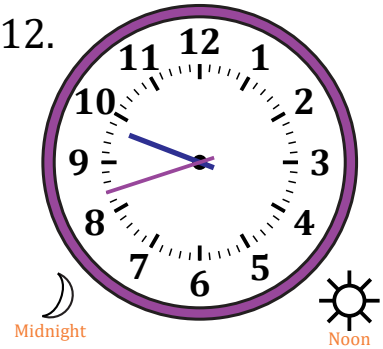

_____

Reading Time on Analog Clocks (E) Answers

Name: _____ Date: _____

Read each time and write it in the space under the clock.

1. 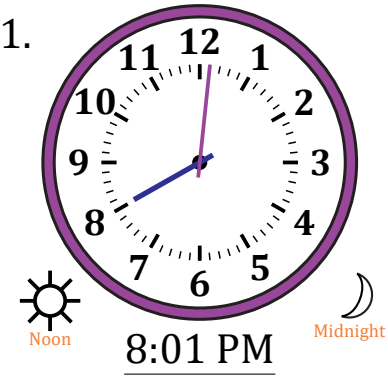

8:01 PM

2. 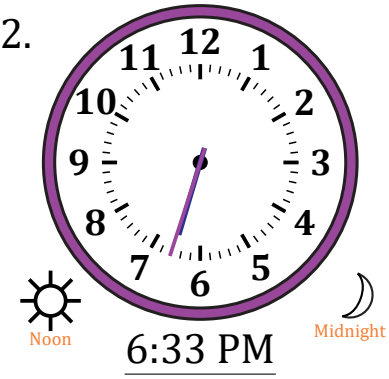

6:33 PM

3. 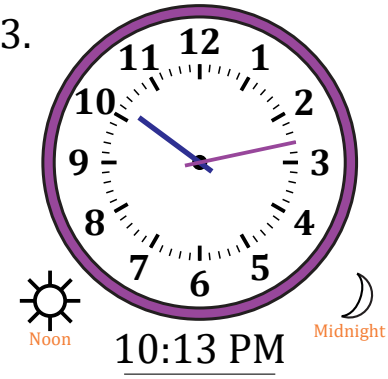

10:13 PM

4. 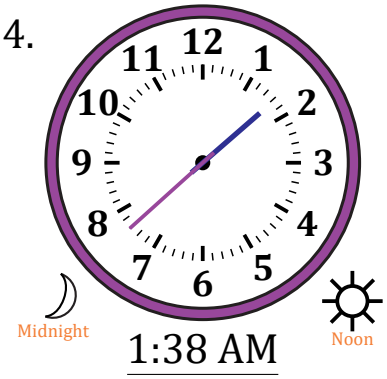

1:38 AM

5. 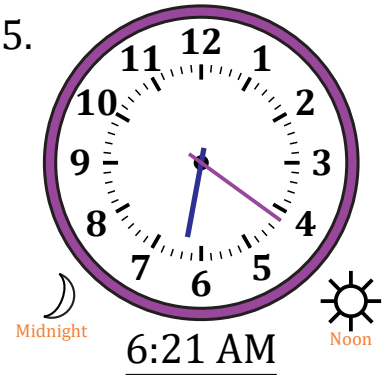

6:21 AM

6. 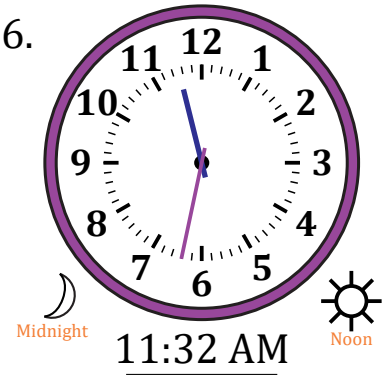

11:32 AM

7. 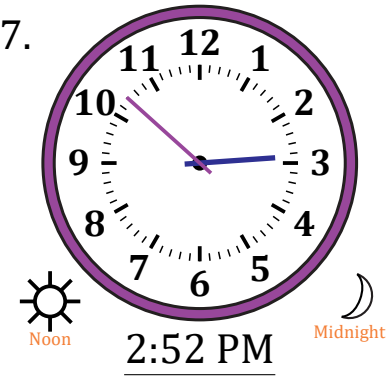

2:52 PM

8. 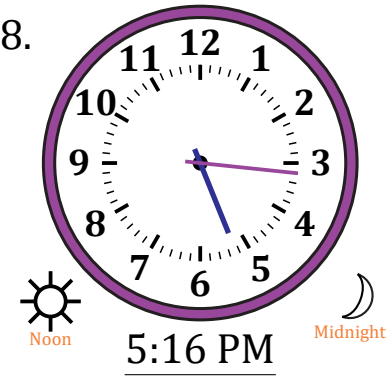

5:16 PM

9. 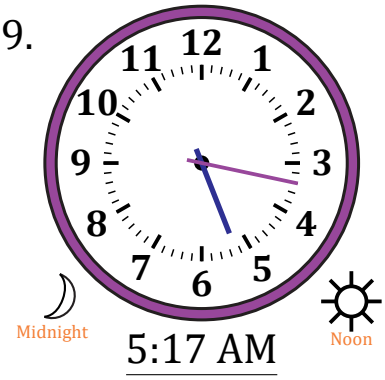

5:17 AM

10. 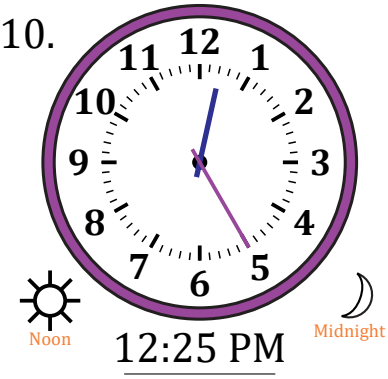

12:25 PM

11. 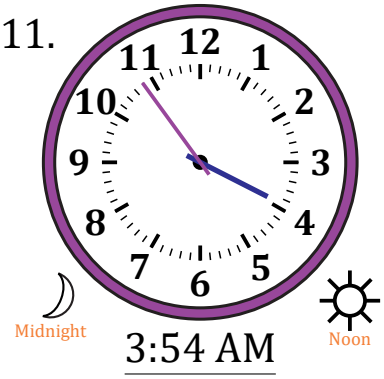

3:54 AM

12. 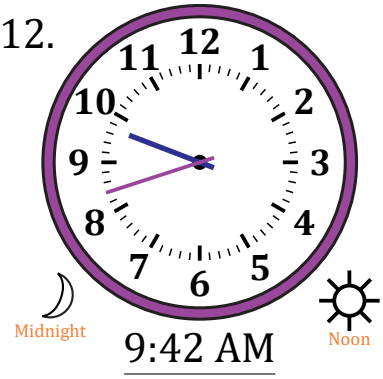

9:42 AM

Reading Time on Analog Clocks (F)

Name: _____ Date: _____

Read each time and write it in the space under the clock.

1.
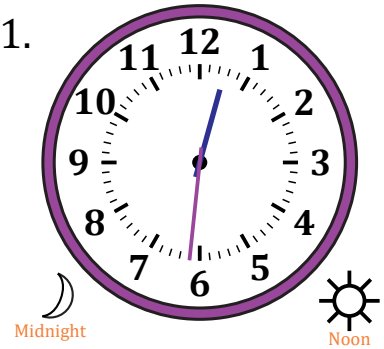

_____

2.
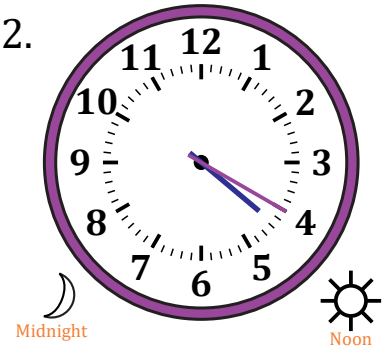

_____

3.
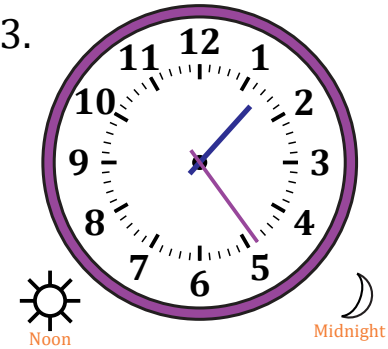

_____

4.
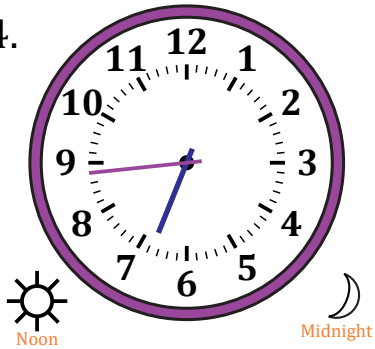

_____

5.
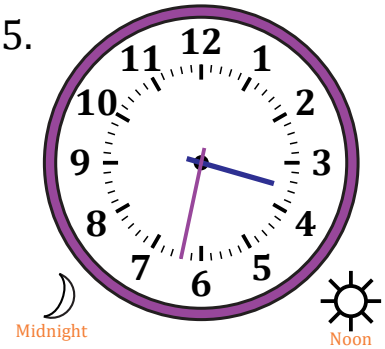

_____

6.
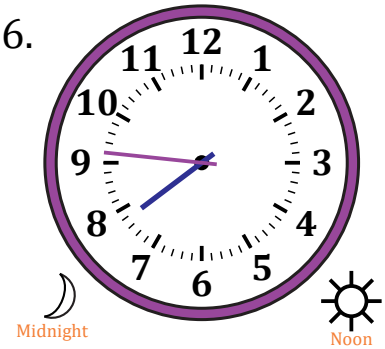

_____

7.
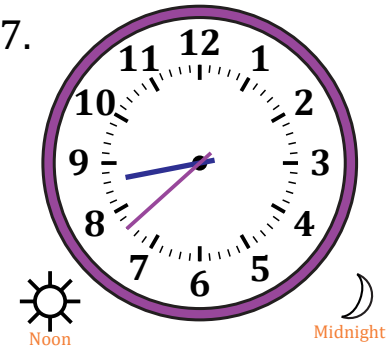

_____

8.
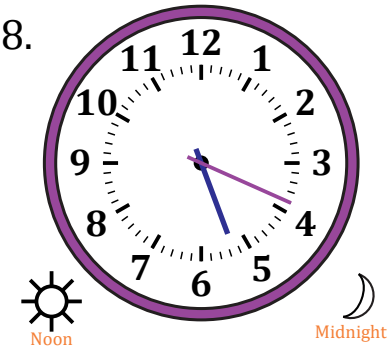

_____

9.
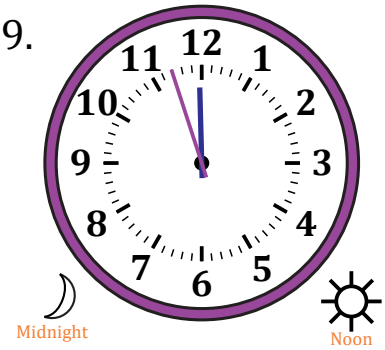

_____

10.
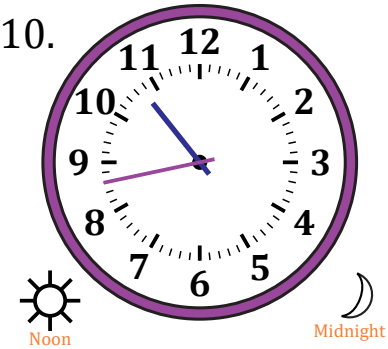

_____

11.
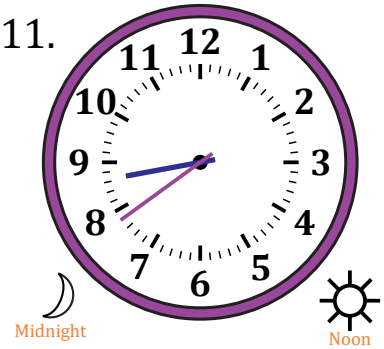

_____

12.
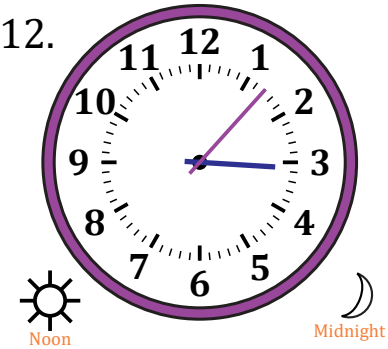

_____

Reading Time on Analog Clocks (F) Answers

Name: _____ Date: _____

Read each time and write it in the space under the clock.

1. 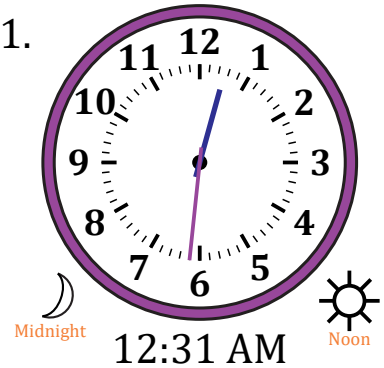

12:31 AM

2. 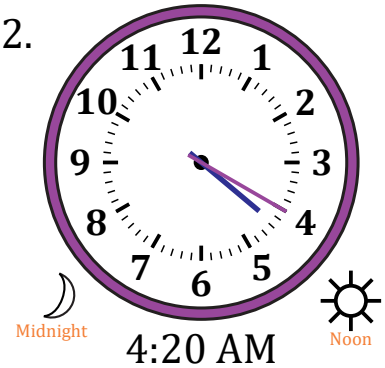

4:20 AM

3. 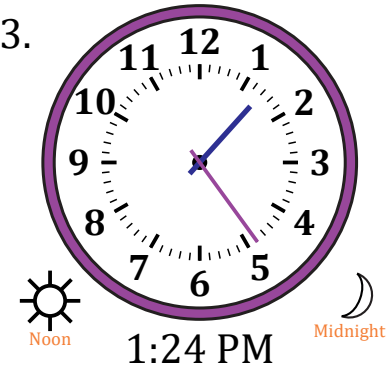

1:24 PM

4. 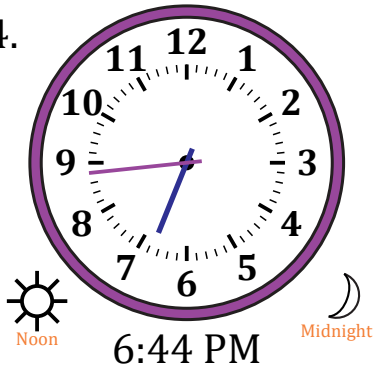

6:44 PM

5. 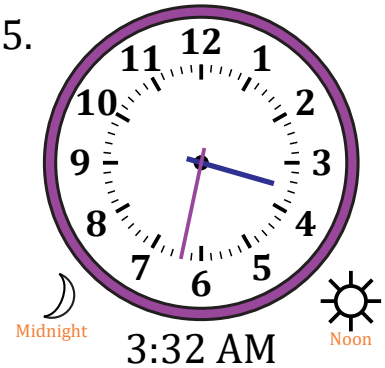

3:32 AM

6. 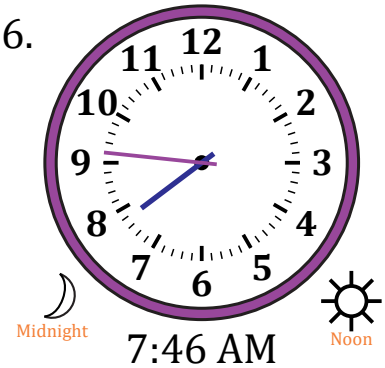

7:46 AM

7. 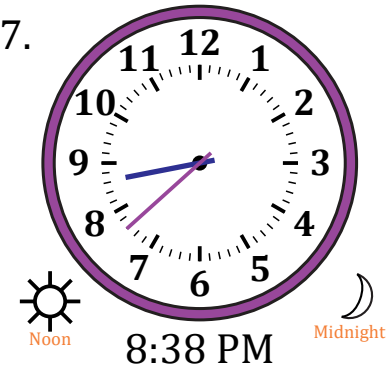

8:38 PM

8. 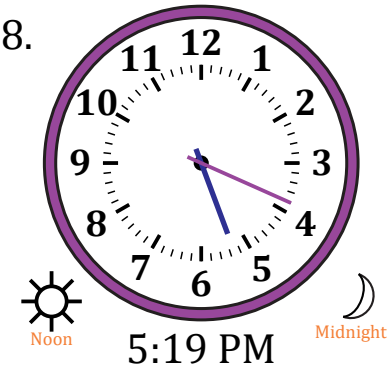

5:19 PM

9. 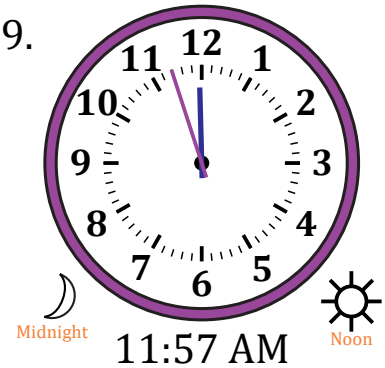

11:57 AM

10. 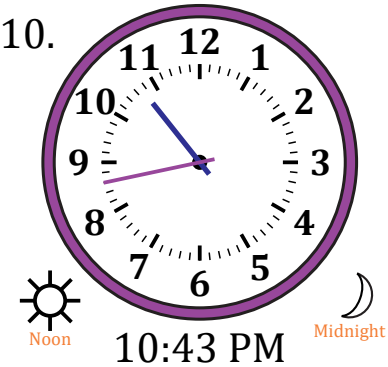

10:43 PM

11. 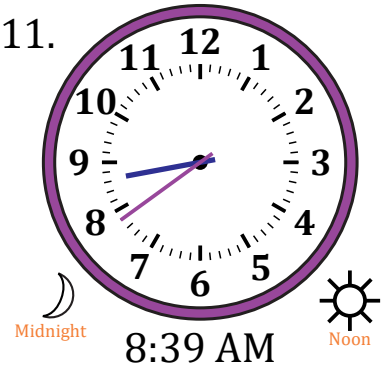

8:39 AM

12. 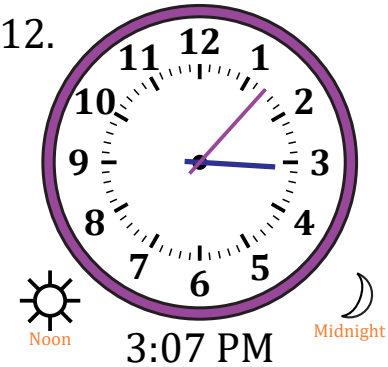

3:07 PM

Reading Time on Analog Clocks (G)

Name: _____ Date: _____

Read each time and write it in the space under the clock.

1. 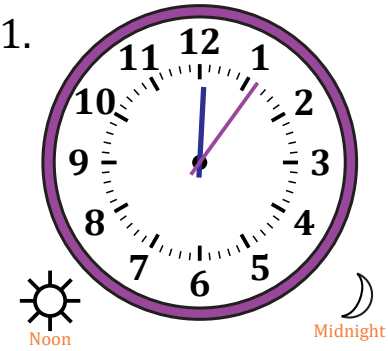

_____

2. 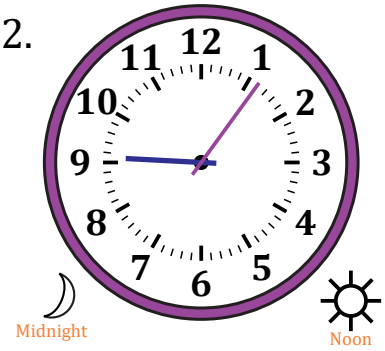

_____

3. 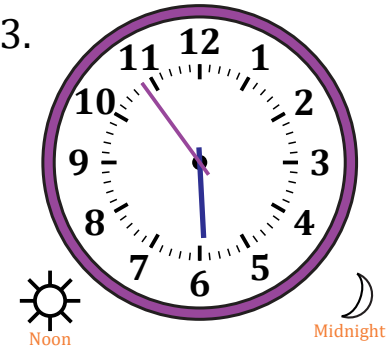

_____

4. 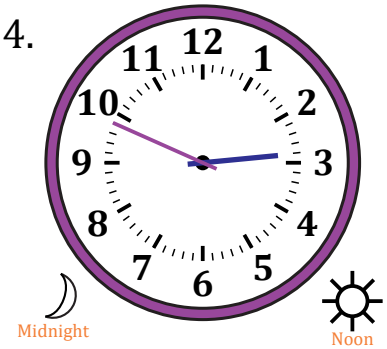

_____

5. 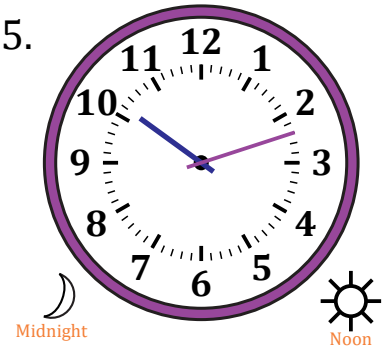

_____

6. 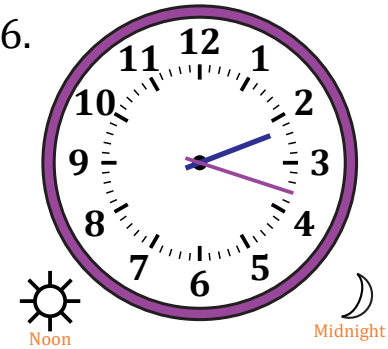

_____

7. 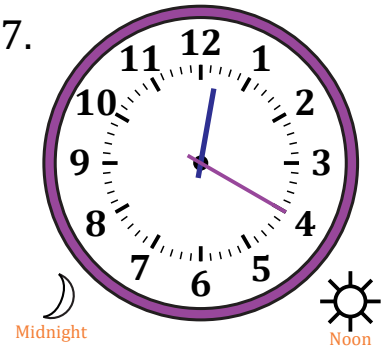

_____

8. 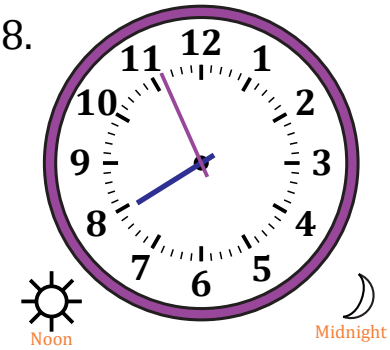

_____

9. 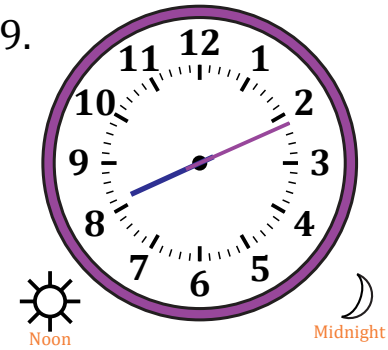

_____

10. 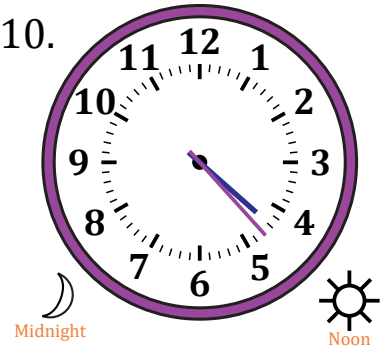

_____

11. 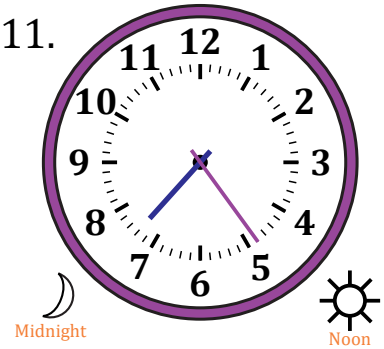

_____

12. 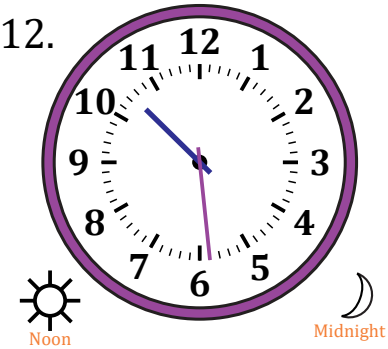

_____

Reading Time on Analog Clocks (G) Answers

Name: _____ Date: _____

Read each time and write it in the space under the clock.

1. 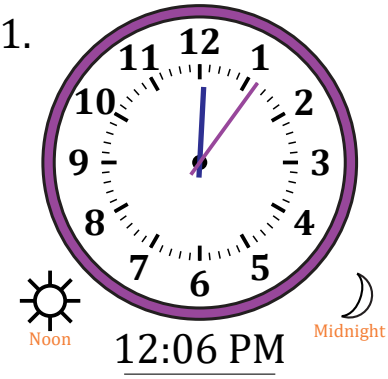

12:06 PM

2. 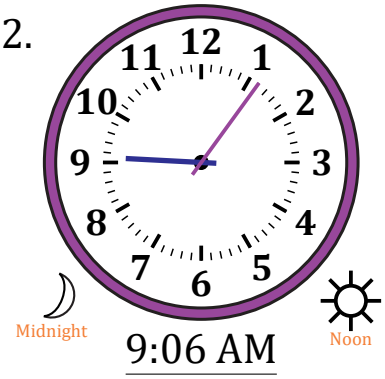

9:06 AM

3. 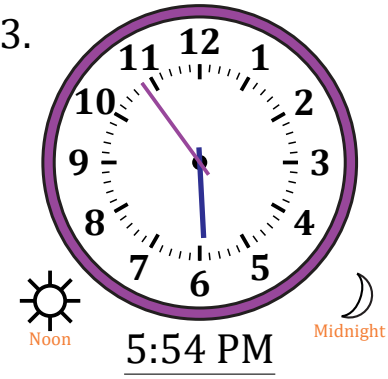

5:54 PM

4. 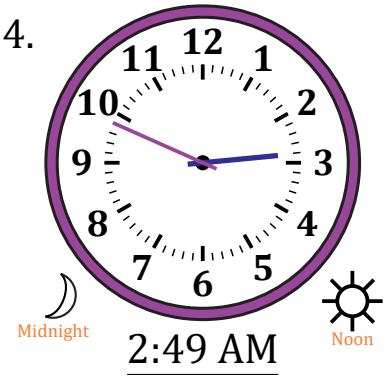

2:49 AM

5. 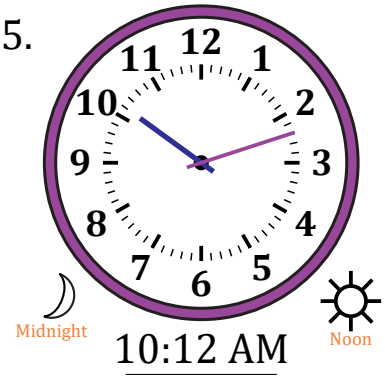

10:12 AM

6. 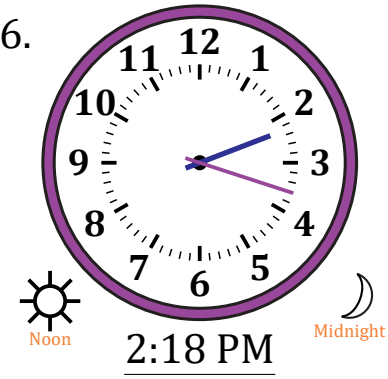

2:18 PM

7. 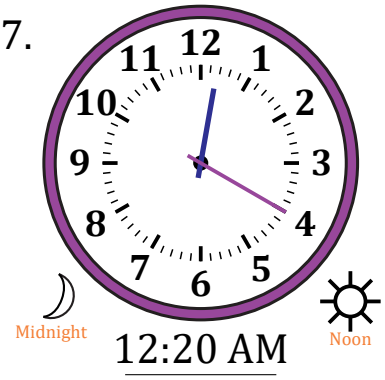

12:20 AM

8. 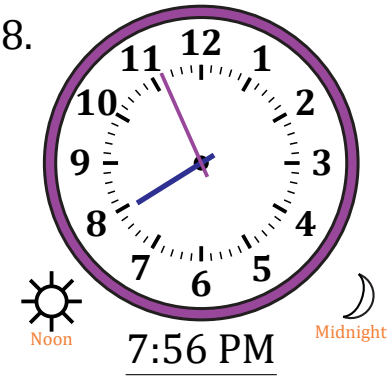

7:56 PM

9. 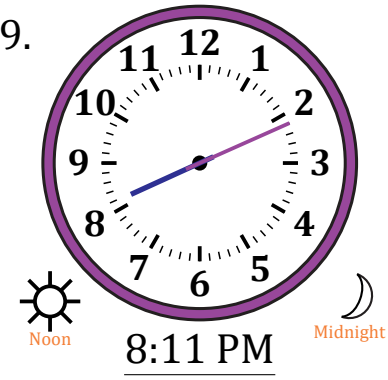

8:11 PM

10. 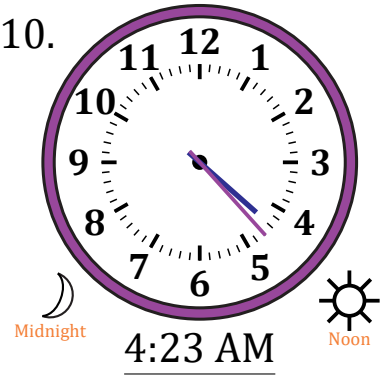

4:23 AM

11. 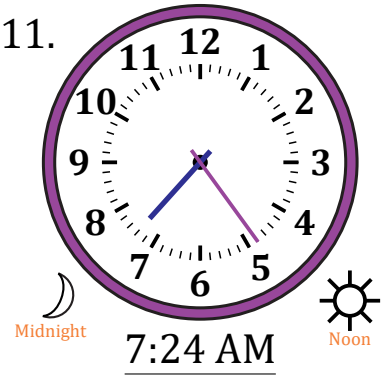

7:24 AM

12. 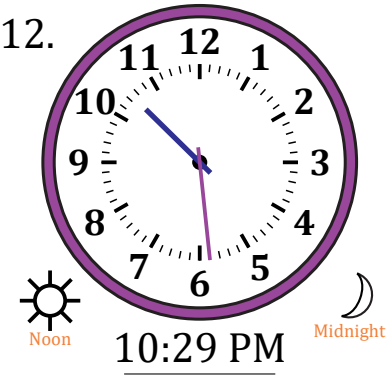

10:29 PM

Reading Time on Analog Clocks (H)

Name: _____ Date: _____

Read each time and write it in the space under the clock.

1.
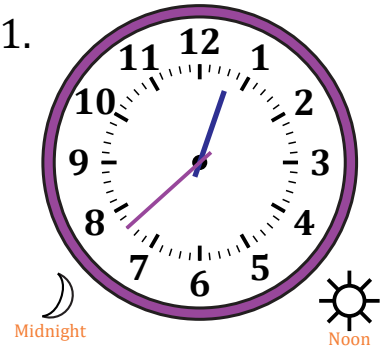

_____

2.
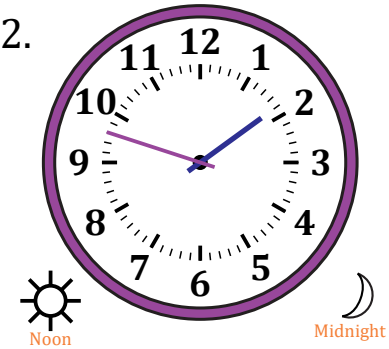

_____

3.
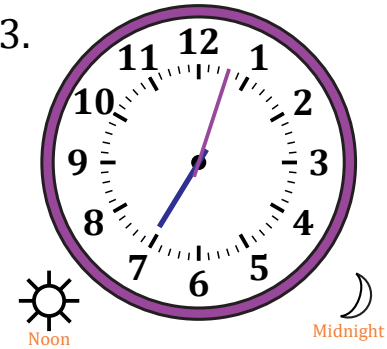

_____

4.
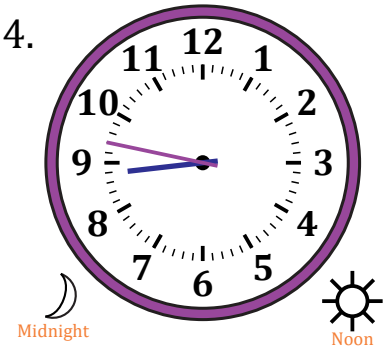

_____

5.
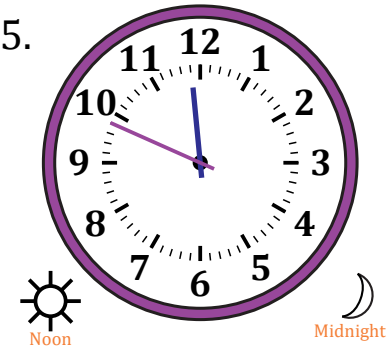

_____

6.
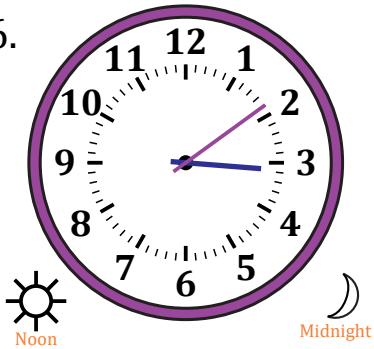

_____

7.
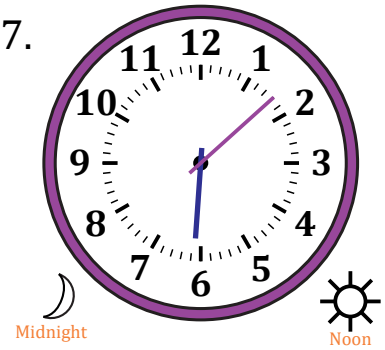

_____

8.
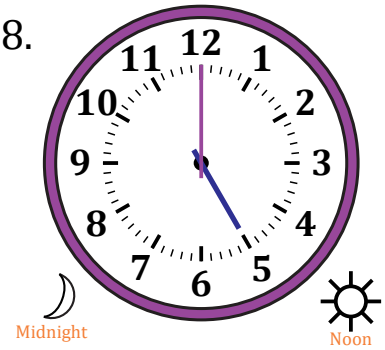

_____

9.
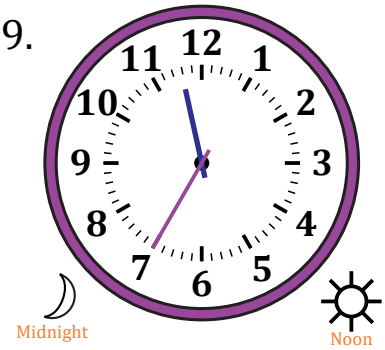

_____

10.
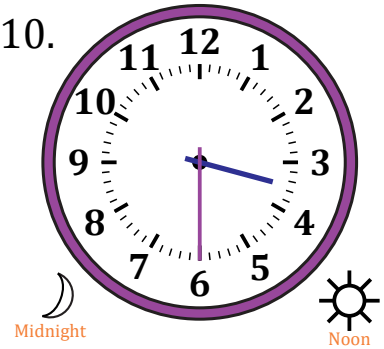

_____

11.
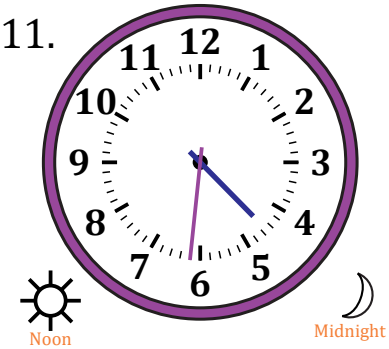

_____

12.
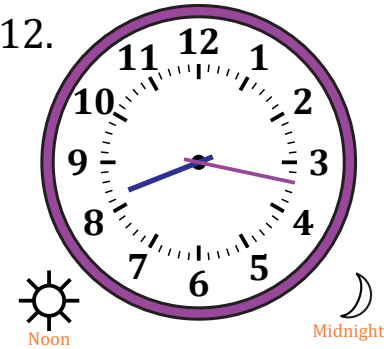

_____

Reading Time on Analog Clocks (H) Answers

Name: _____ Date: _____

Read each time and write it in the space under the clock.

1. 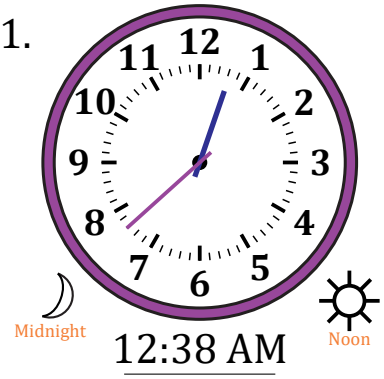

12:38 AM

2. 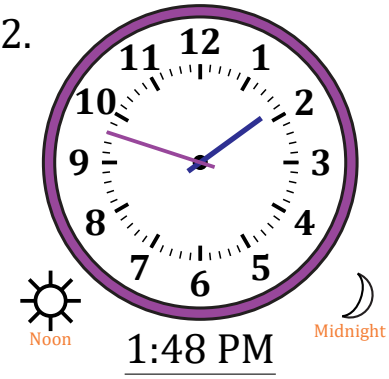

1:48 PM

3. 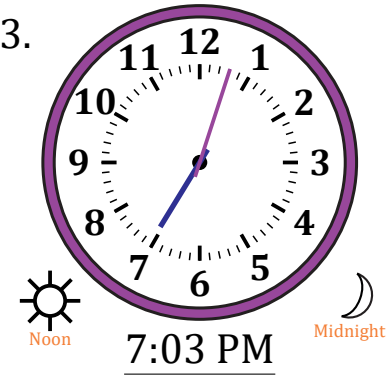

7:03 PM

4. 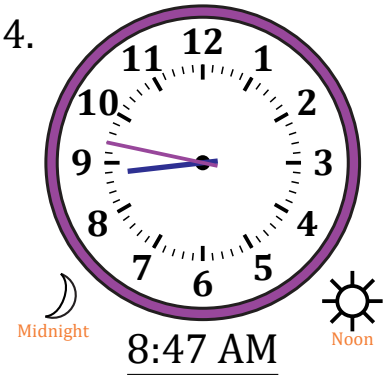

8:47 AM

5. 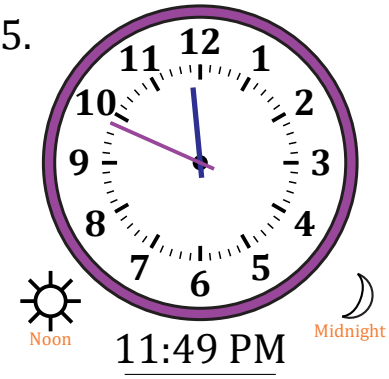

11:49 PM

6. 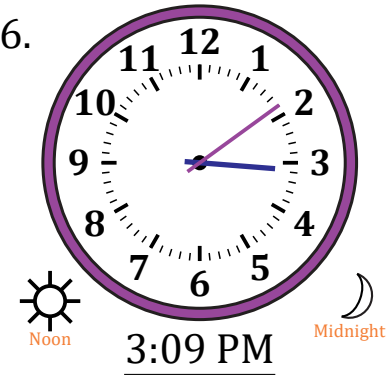

3:09 PM

7. 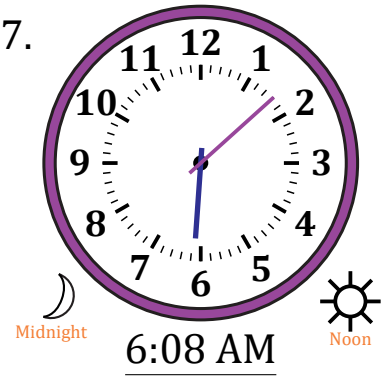

6:08 AM

8. 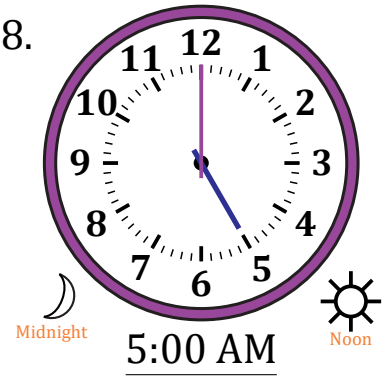

5:00 AM

9. 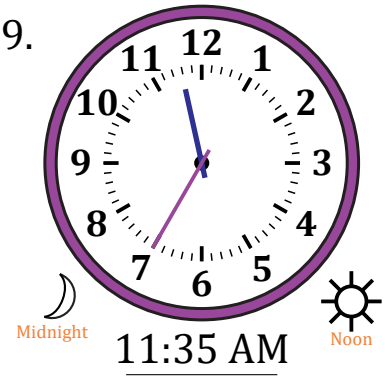

11:35 AM

10. 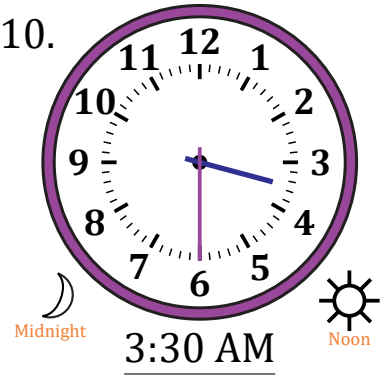

3:30 AM

11. 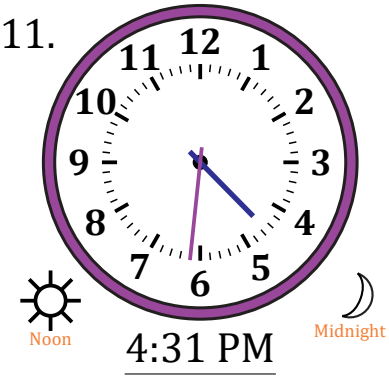

4:31 PM

12. 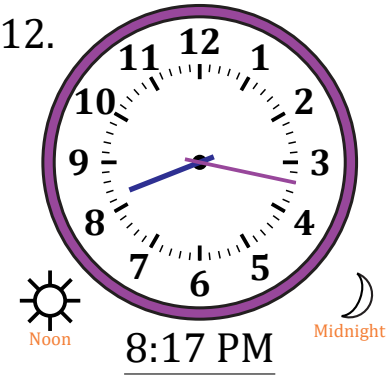

8:17 PM

Reading Time on Analog Clocks (I)

Name: _____ Date: _____

Read each time and write it in the space under the clock.

1.
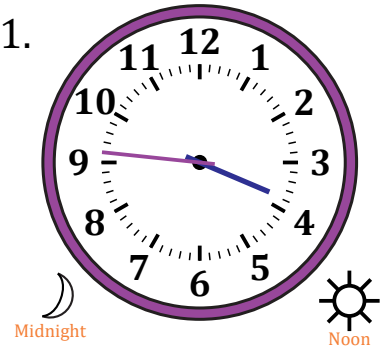

_____

2.
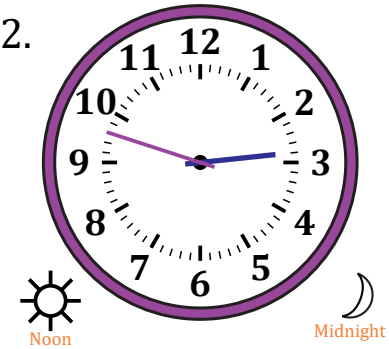

_____

3.
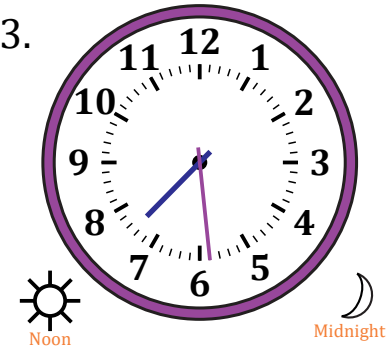

_____

4.
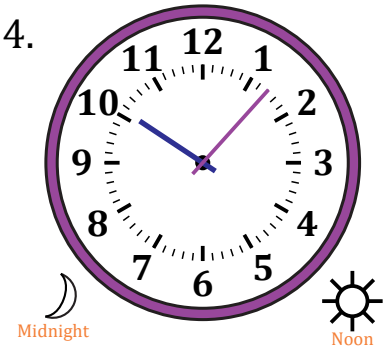

_____

5.
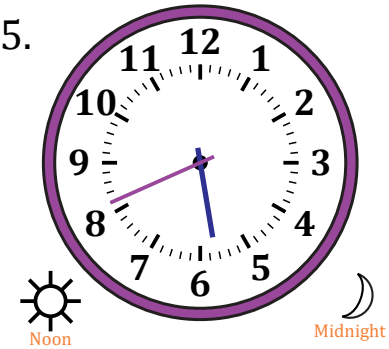

_____

6.
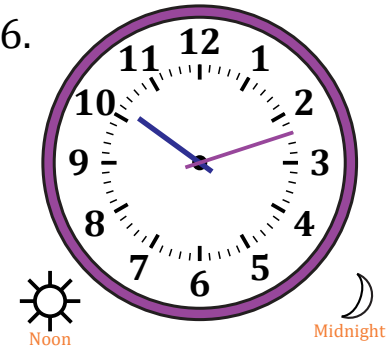

_____

7.
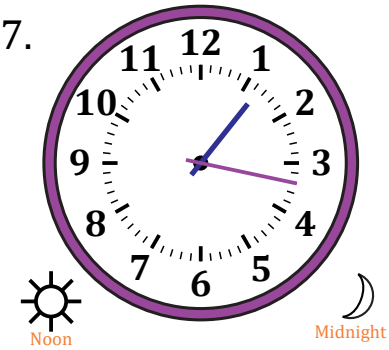

_____

8.
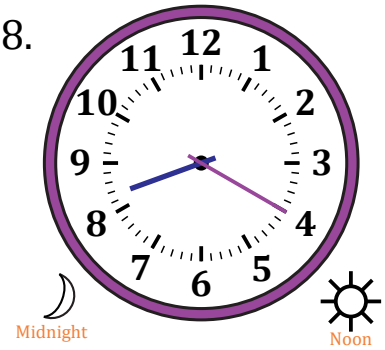

_____

9.
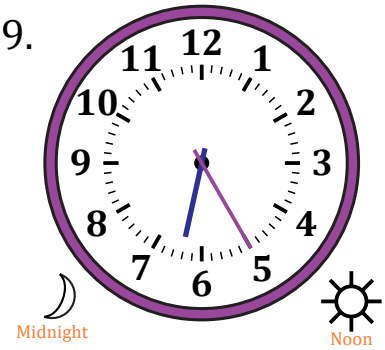

_____

10.
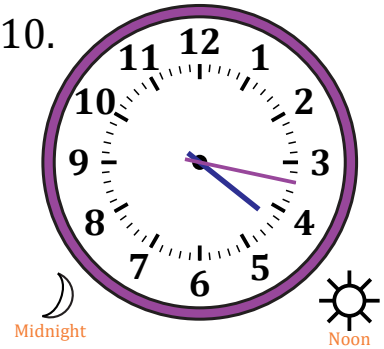

_____

11.
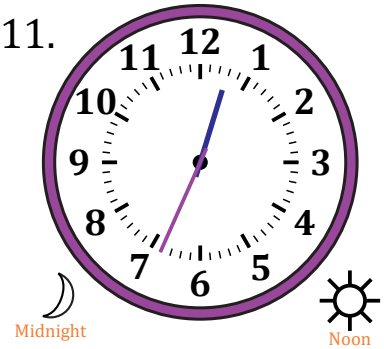

_____

12.
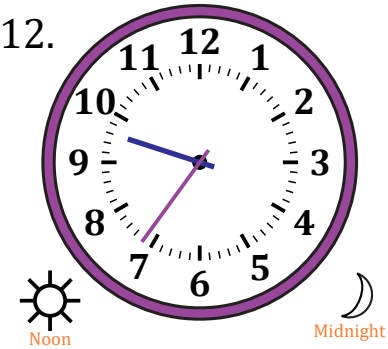

_____

Reading Time on Analog Clocks (I) Answers

Name: _____ Date: _____

Read each time and write it in the space under the clock.

1. 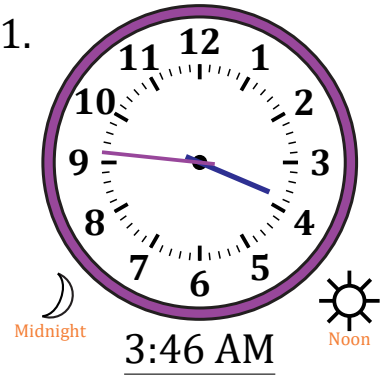

3:46 AM

2. 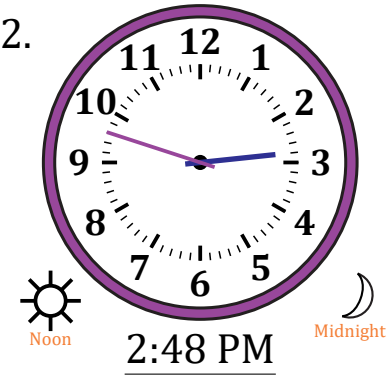

2:48 PM

3. 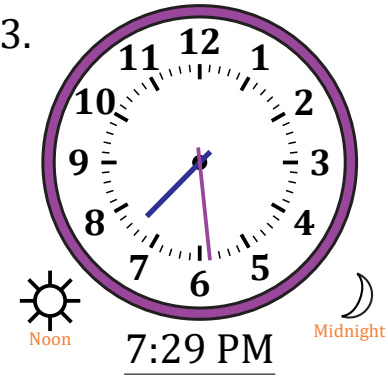

7:29 PM

4. 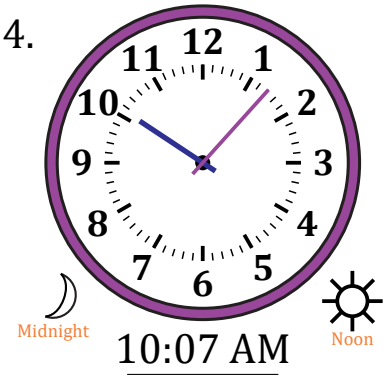

10:07 AM

5. 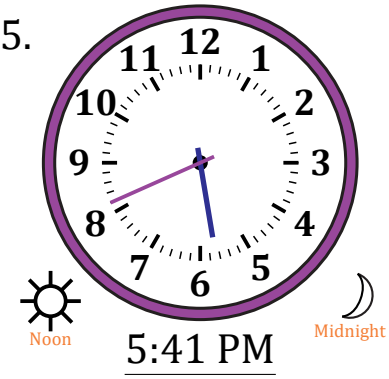

5:41 PM

6. 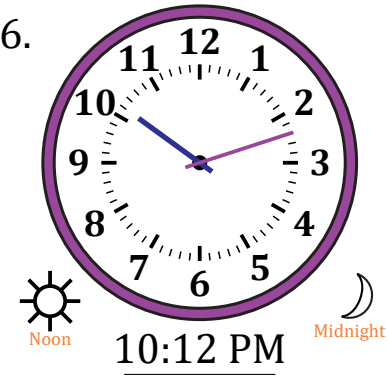

10:12 PM

7. 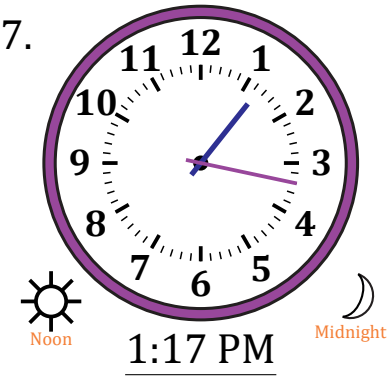

1:17 PM

8. 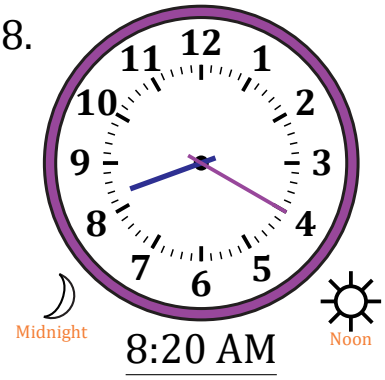

8:20 AM

9. 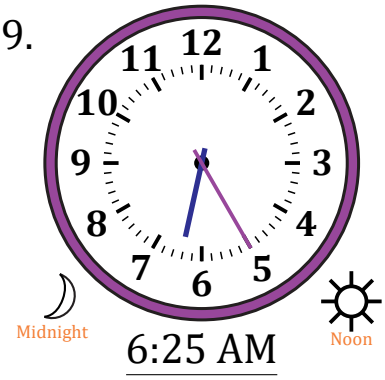

6:25 AM

10. 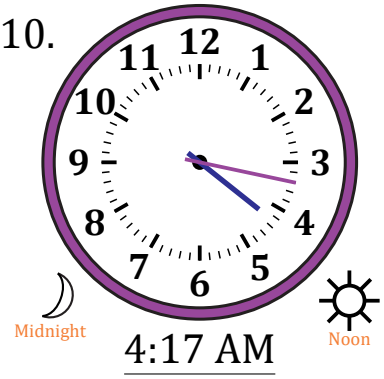

4:17 AM

11. 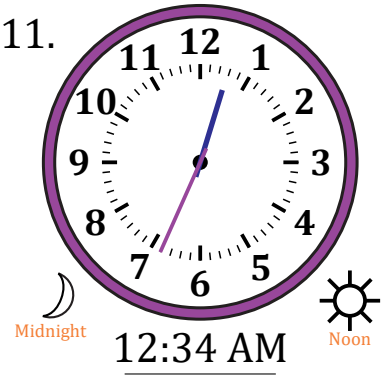

12:34 AM

12. 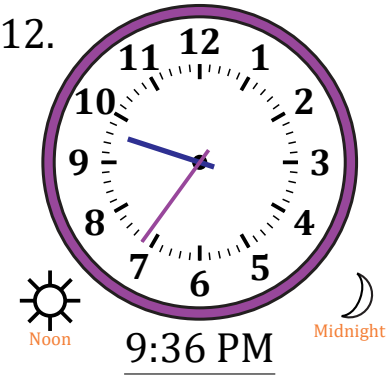

9:36 PM

Reading Time on Analog Clocks (J)

Name: _____ Date: _____

Read each time and write it in the space under the clock.

1.
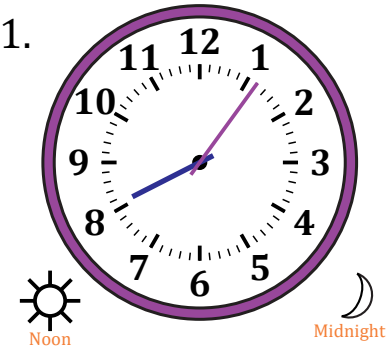

_____

2.
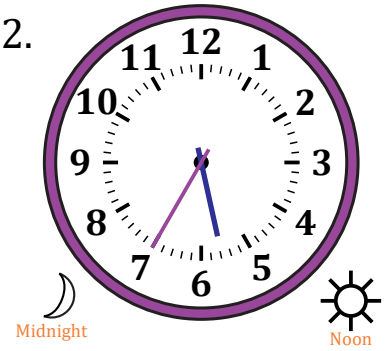

_____

3.
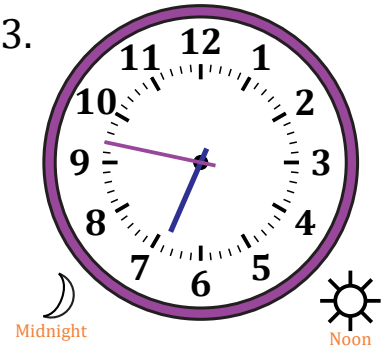

_____

4.
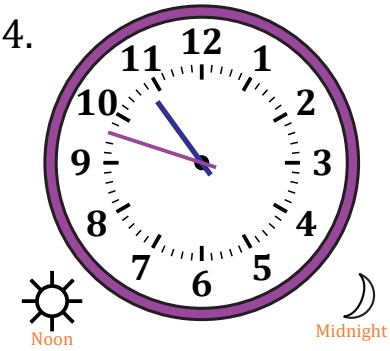

_____

5.
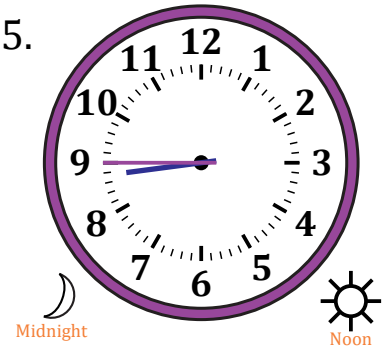

_____

6.
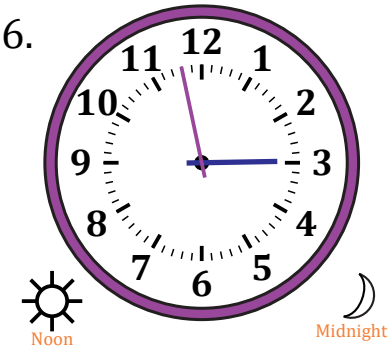

_____

7.
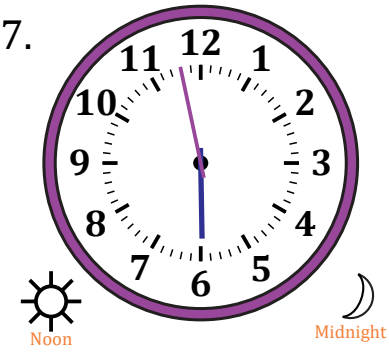

_____

8.
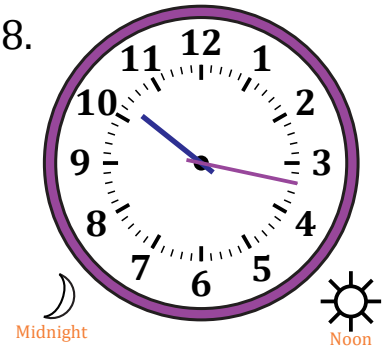

_____

9.
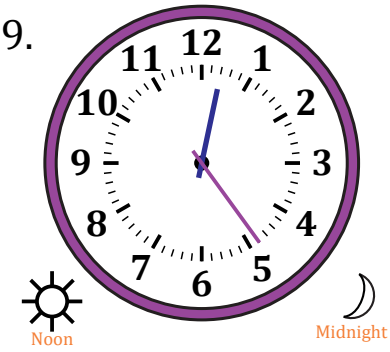

_____

10.
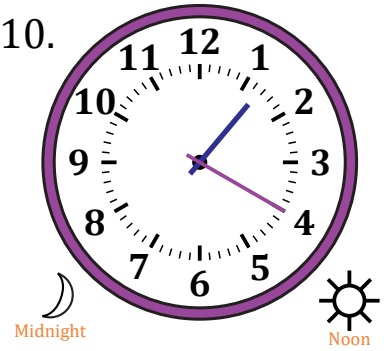

_____

11.
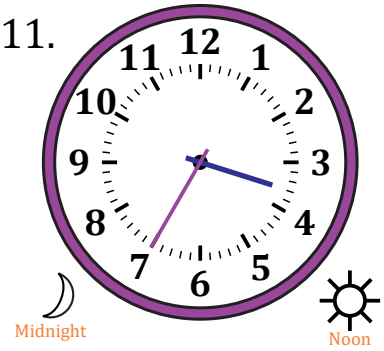

_____

12.
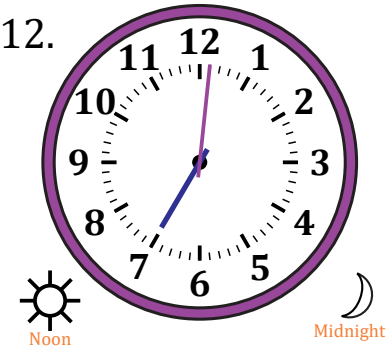

_____

Reading Time on Analog Clocks (J) Answers

Name: _____ Date: _____

Read each time and write it in the space under the clock.

1. 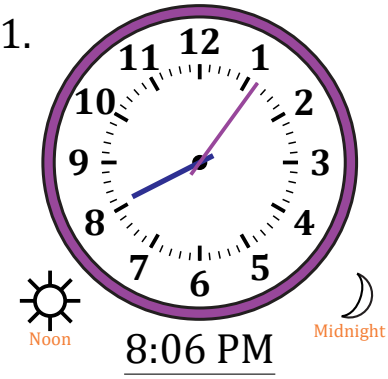

8:06 PM

2. 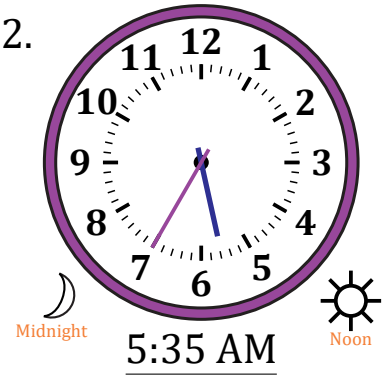

5:35 AM

3. 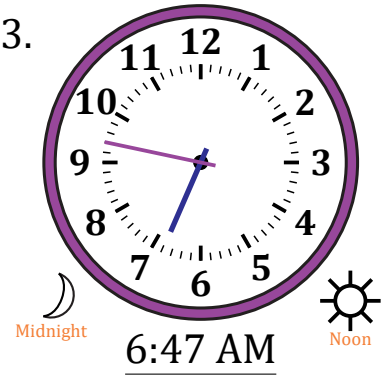

6:47 AM

4. 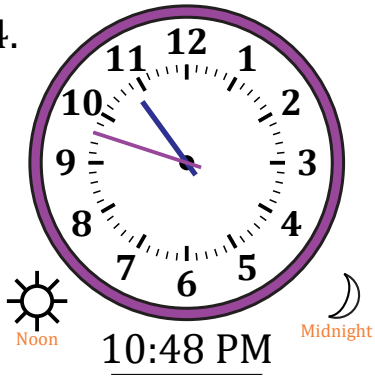

10:48 PM

5. 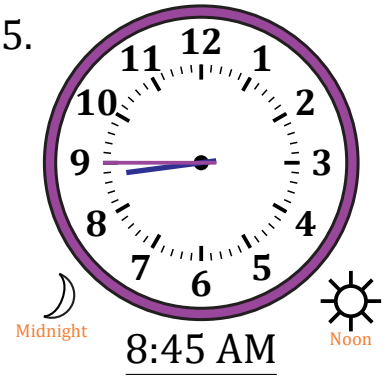

8:45 AM

6. 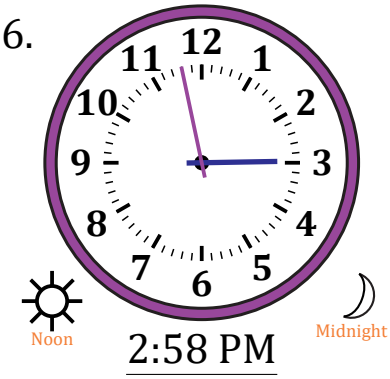

2:58 PM

7. 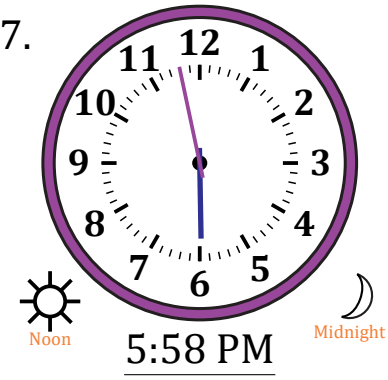

5:58 PM

8. 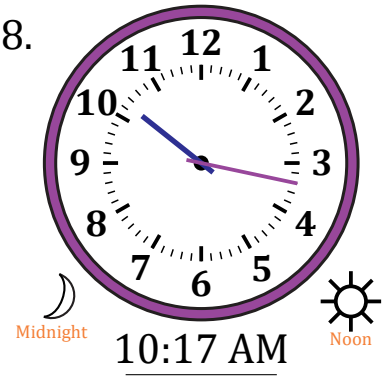

10:17 AM

9. 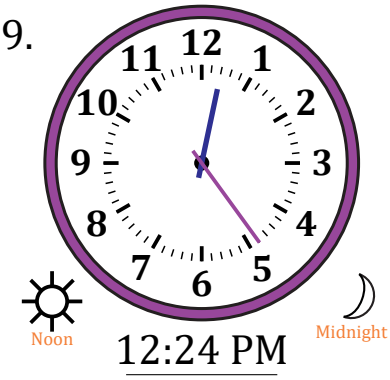

12:24 PM

10. 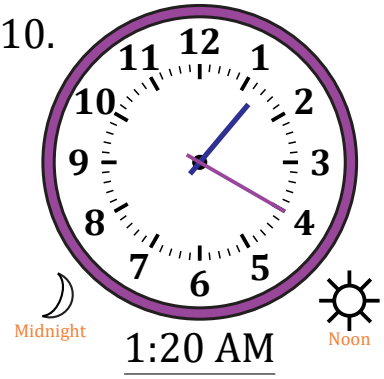

1:20 AM

11. 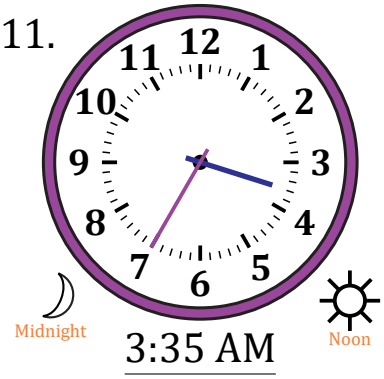

3:35 AM

12. 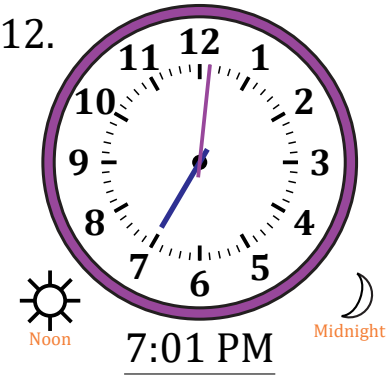

7:01 PM