Reading Time on Analog Clocks (B)

Name: _____ Date: _____

Read each time and write it in the space under the clock.

1.

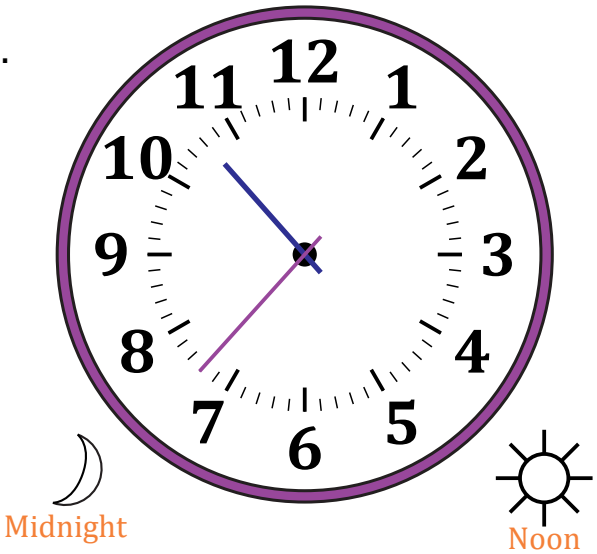

_____

2.

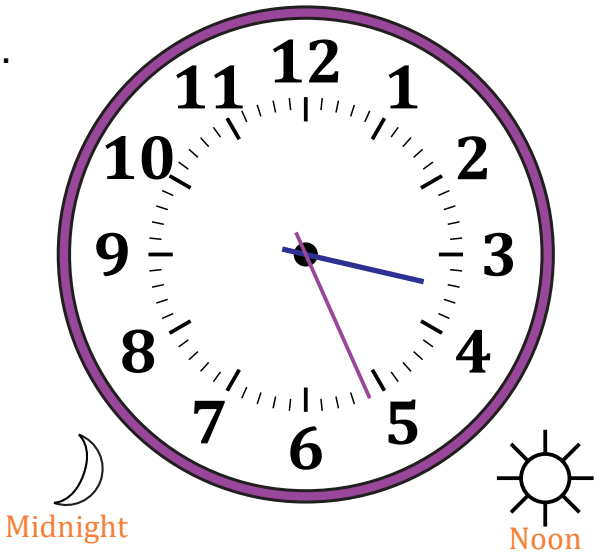

_____

3.

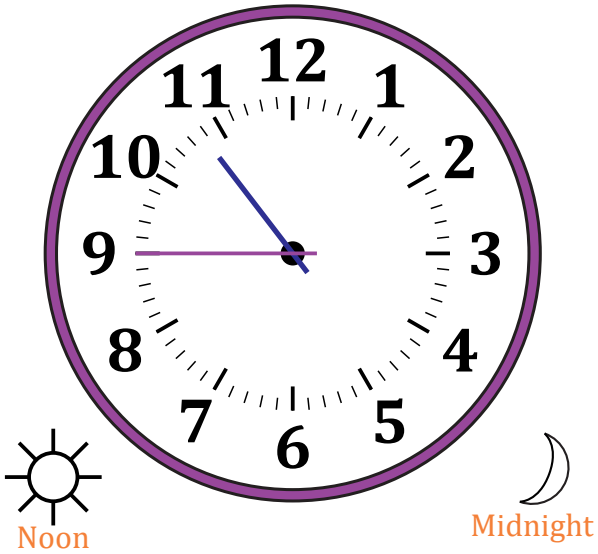

_____

4.

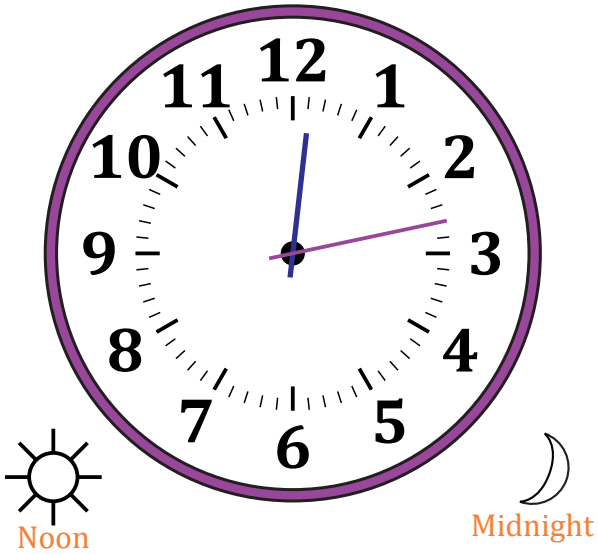

_____

Reading Time on Analog Clocks (B) Answers

Name: _____ Date: _____

Read each time and write it in the space under the clock.

1.

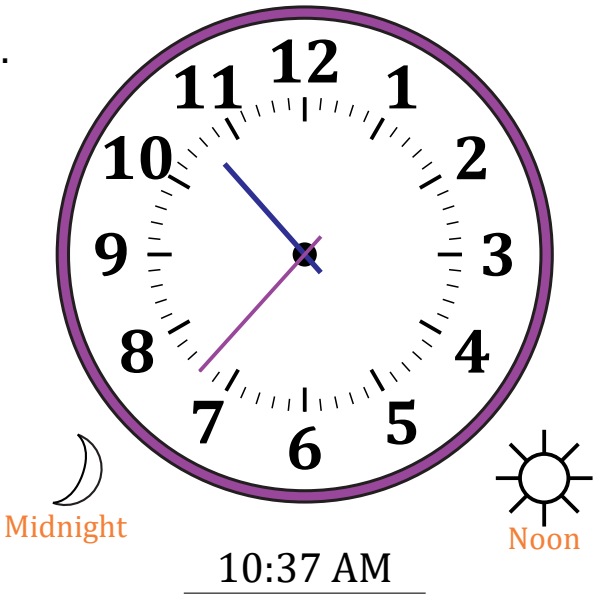

10:37 AM

2.

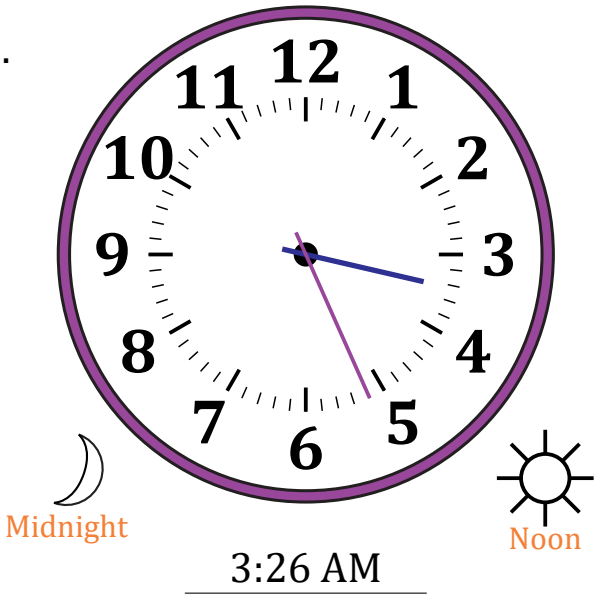

3:26 AM

3.

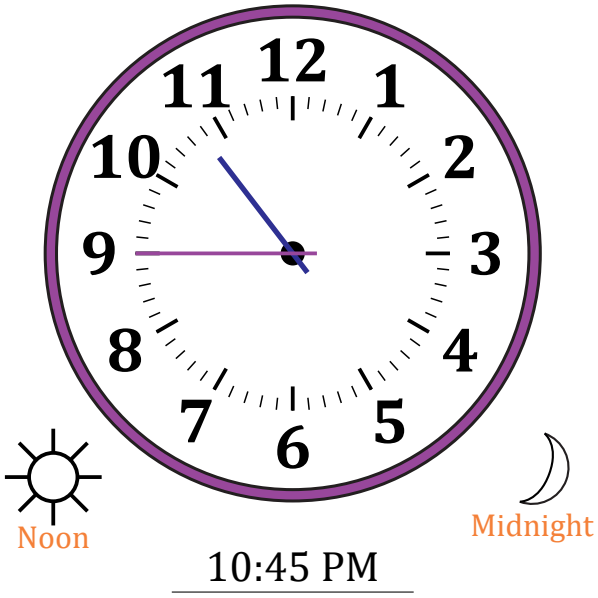

10:45 PM

4.

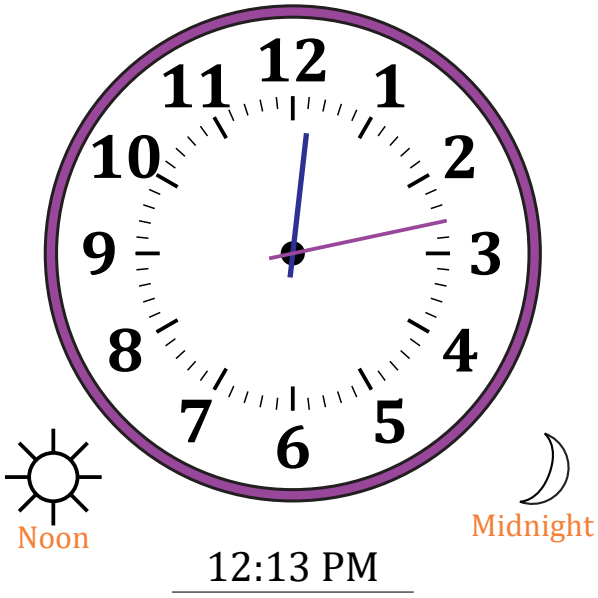

12:13 PM