# Reading Time on Analog Clocks (J)

Name: _____ Date: _____

Read each time and write it in the space under the clock.

1.

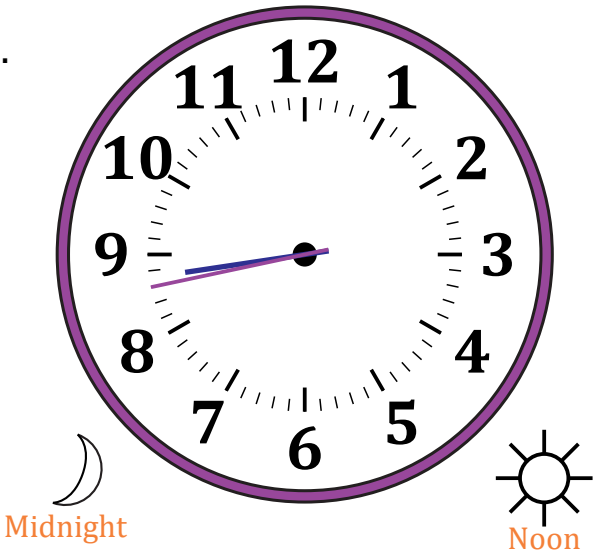


_____

2.

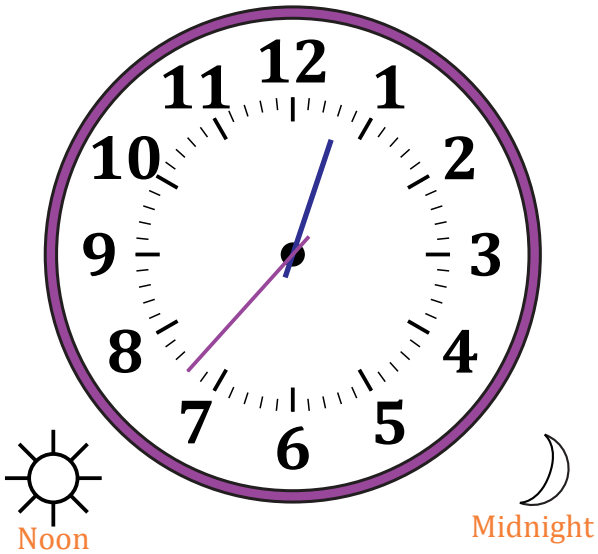


_____

3.

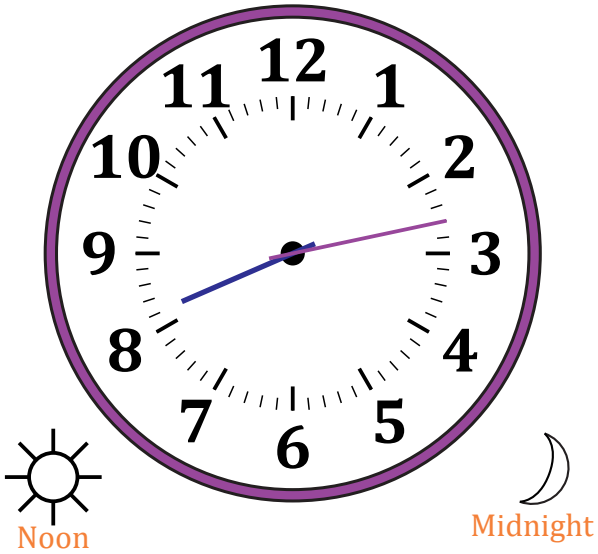


_____

4.

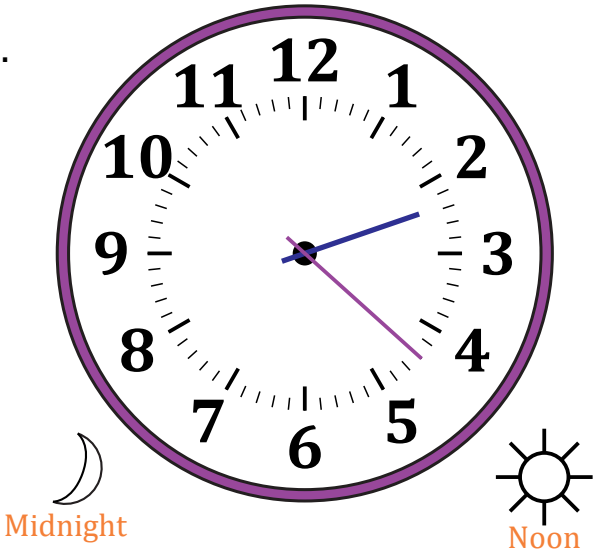


_____